www.PapaCambridge.com

UNIVERSITY OF CAMBRIDGE INTERNATIONAL EXAMINATIONS
International General Certificate of Secondary Education

GEOGRAPHY **0460/22**

Paper 2 **October/November 2010**

INSERT

1 hour 30 minutes

READ THESE INSTRUCTIONS FIRST

This Insert contains Photographs A and B for Question 3 and Fig. 6 for Question 4.

This document consists of **4** printed pages.

DC (SM/SW) 23252/4
© UCLES 2010

UNIVERSITY *of* CAMBRIDGE
International Examinations

Photograph A for Question 3

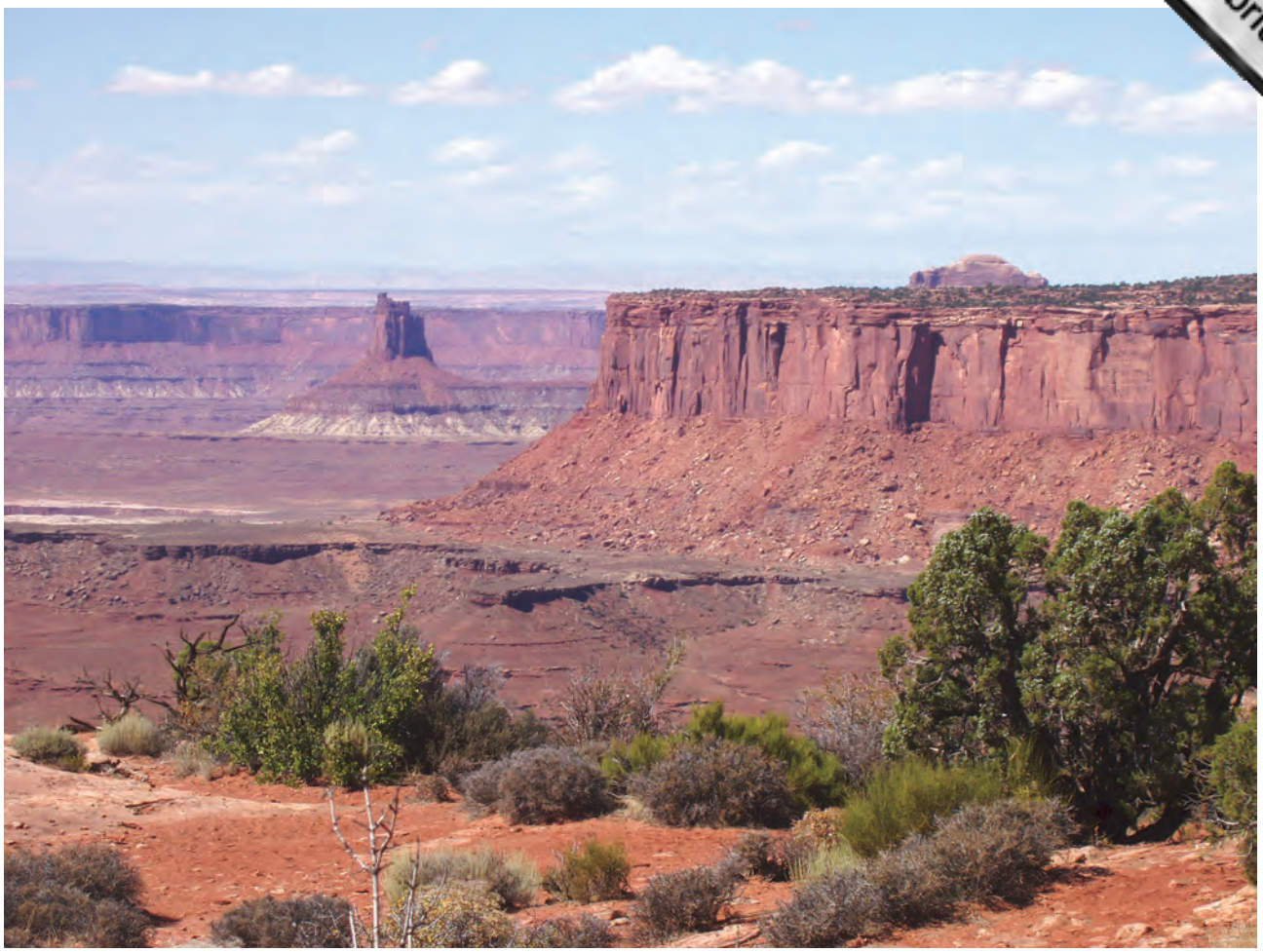

www.PapaCambridge.com

Photograph B for Question 3

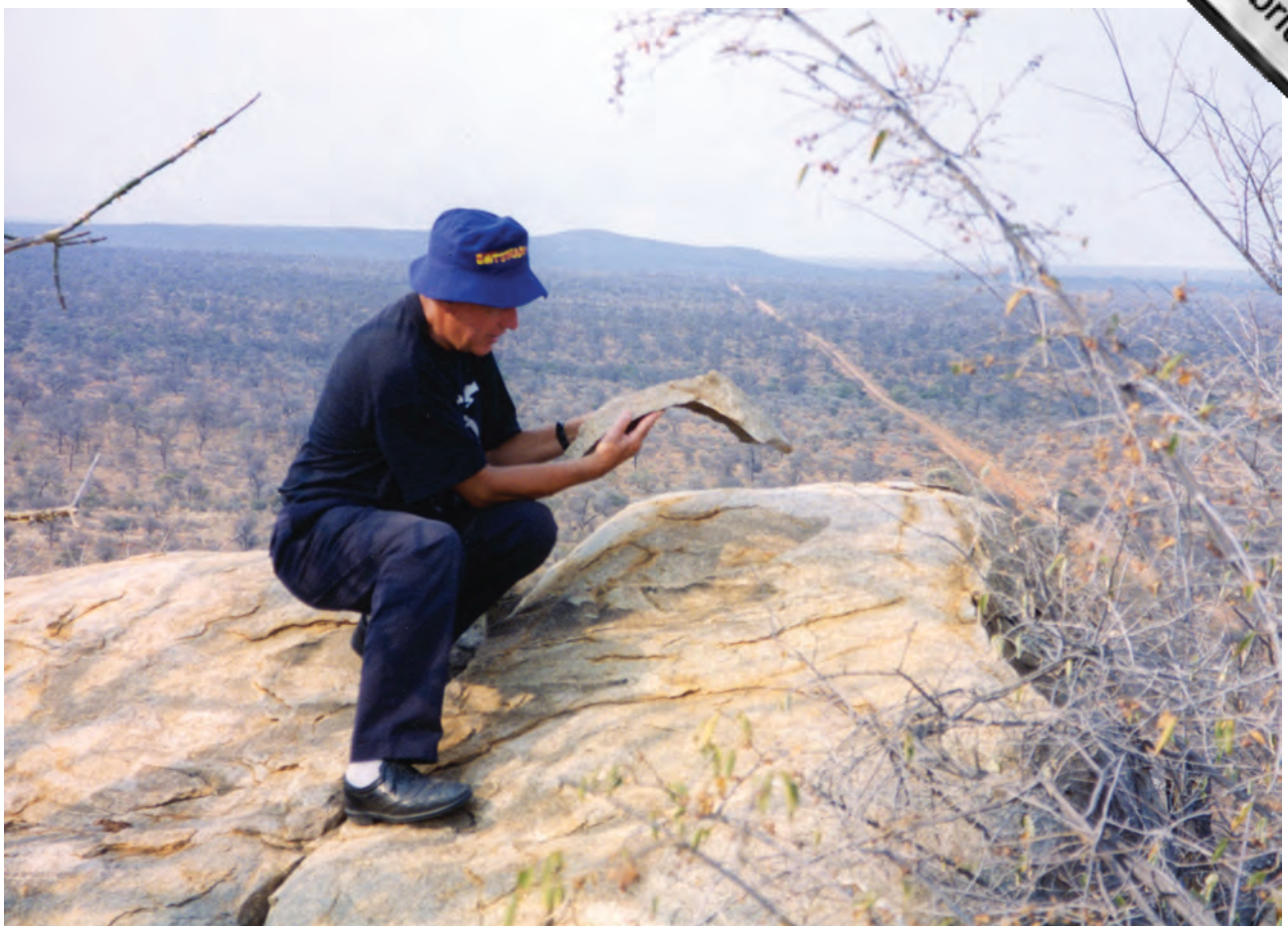

www.PapaCambridge.com

Fig. 6 for Question 4

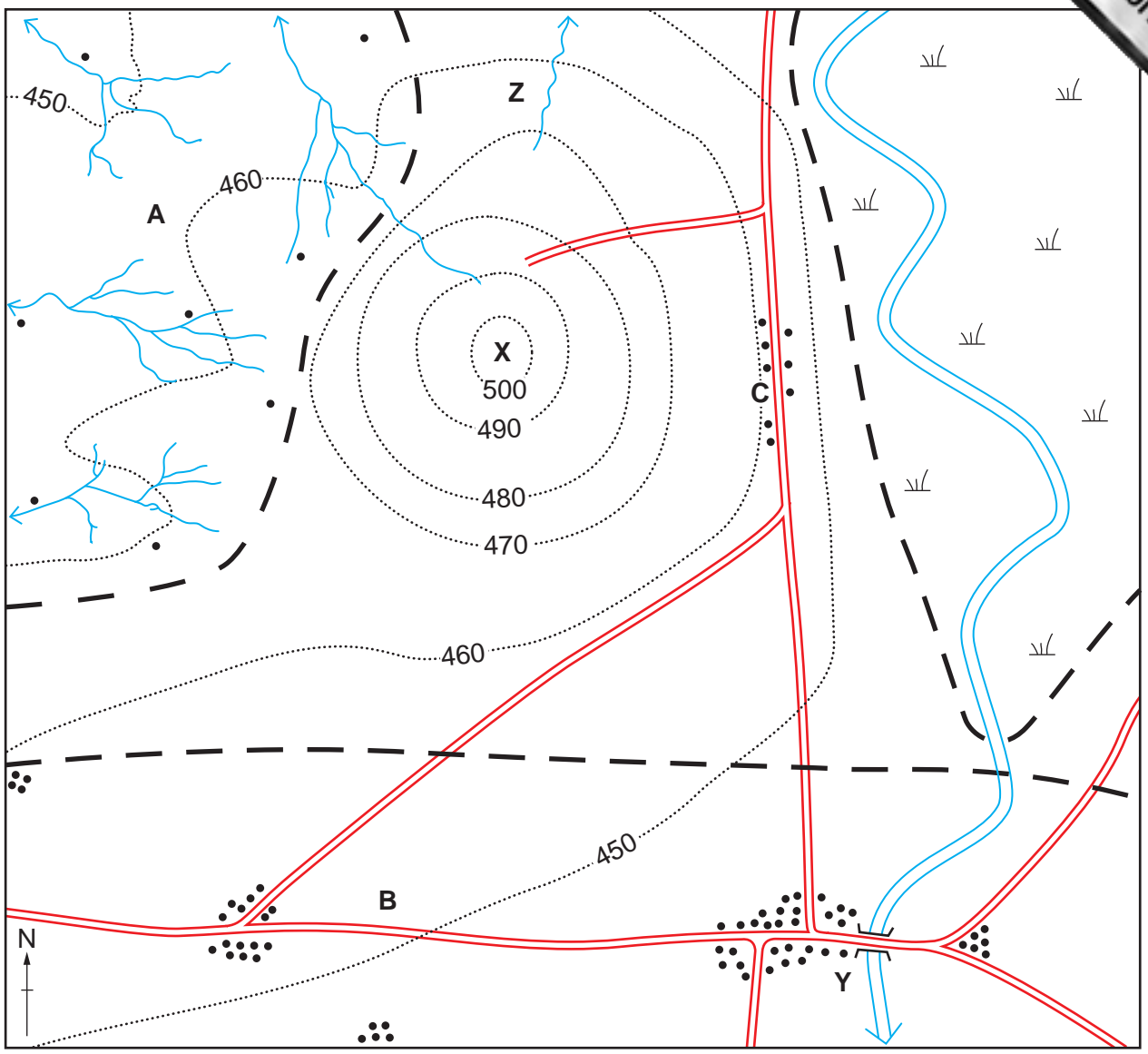

0 1
km

Key

- river
- stream
- marsh
- road with bridge
- building
- boundaries of areas **A**, **B** and marsh
- 470 contour with height in metres

www.PapaCambridge.com