A-level
GEOGRAPHY

Paper 1 Physical Geography

7037/1

Insert

[Turn over]

BLANK PAGE

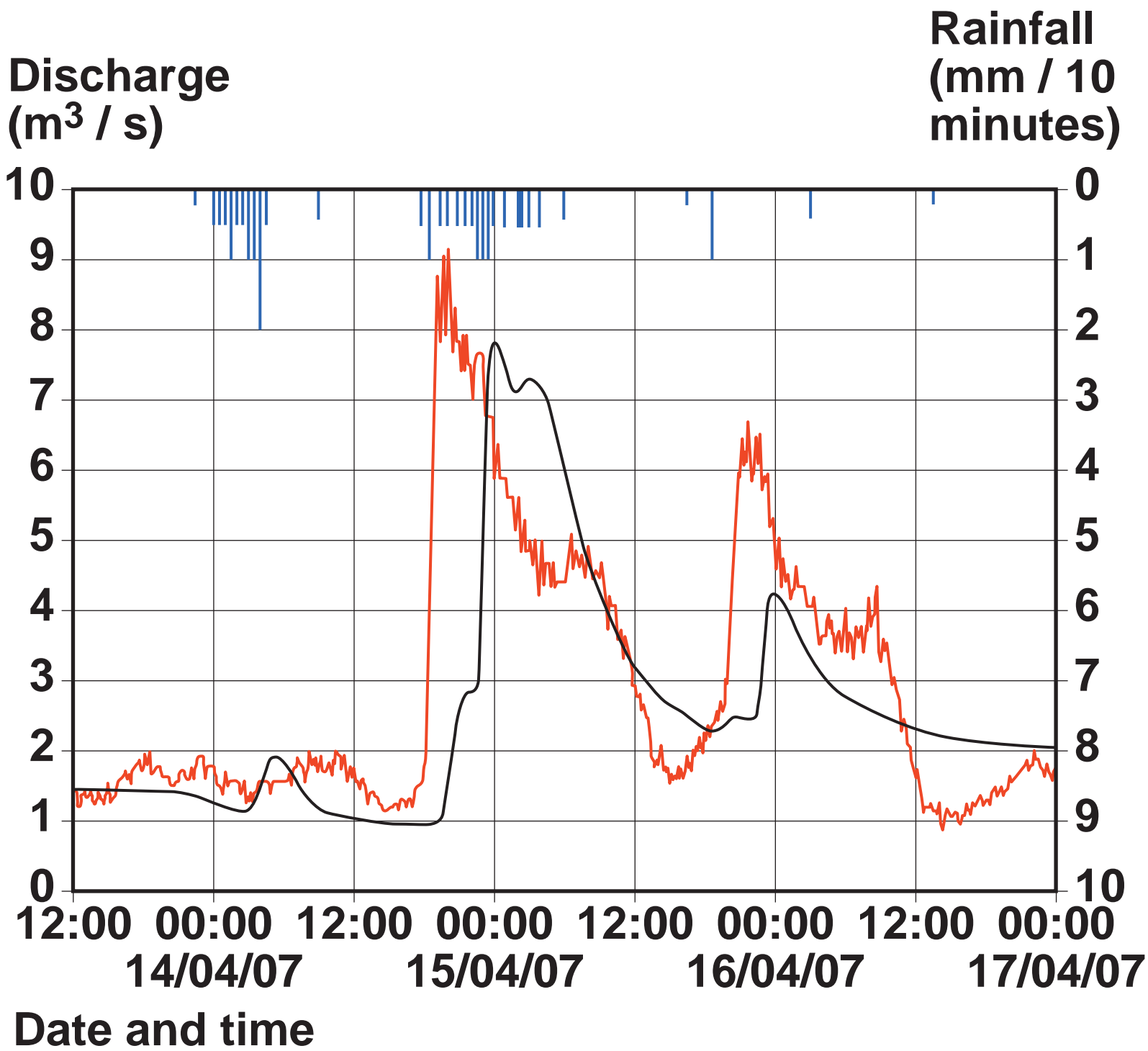

FIGURE 1 – For use with Question 1

KEY

Measured hydrograph

Simulated hydrograph

Rainfall

[Turn over]

FIGURE 2a – For use with Question 1

Changing vegetation cover in the Taguibo Watershed, from 1976 to 2001, and how the area could be rehabilitated with natural vegetation

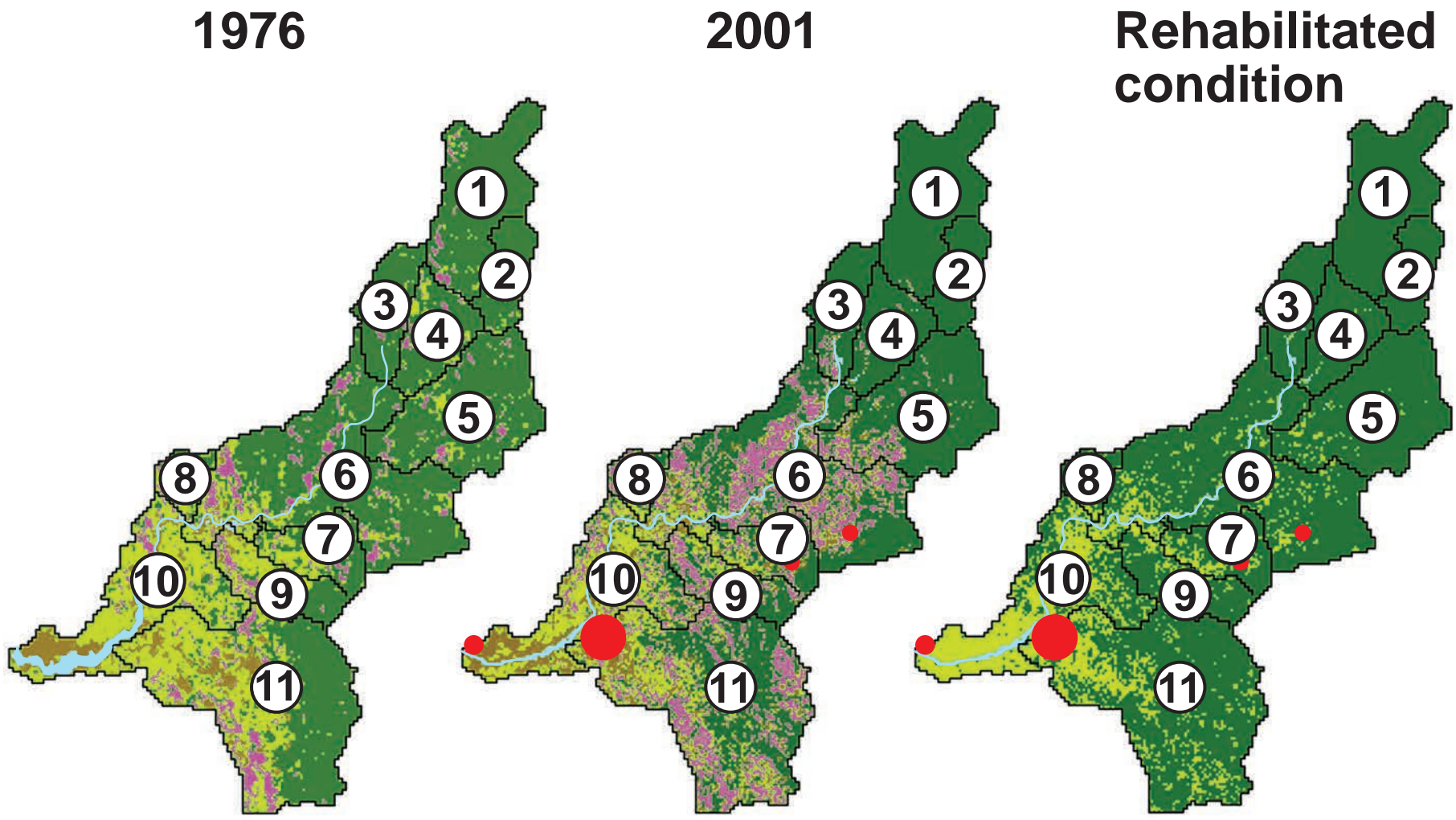

KEY

① Zones within the watershed

Bare soil
Built-up
Water
Forest
Grassland
Mixed vegetation

N

0 5 km

FIGURE 2b – For use with Question 1

Possible impact of a storm in 2007 on runoff volume in the Taguibo Watershed for each situation shown in FIGURE 2a

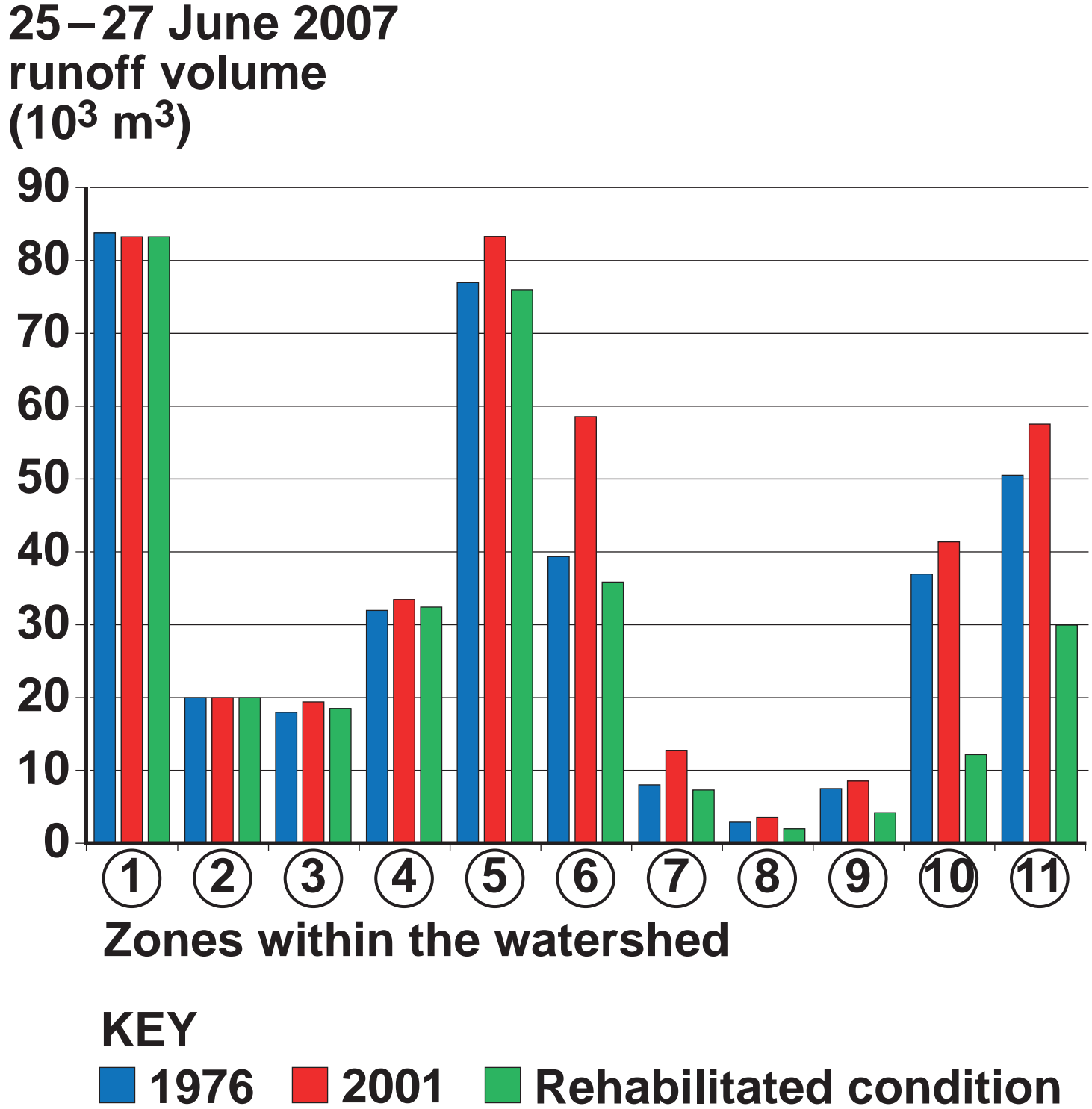

[Turn over]

FIGURE 3a – For use with Question 2

Primary productivity in five study areas of Northern China at different stages of aeolian desertification

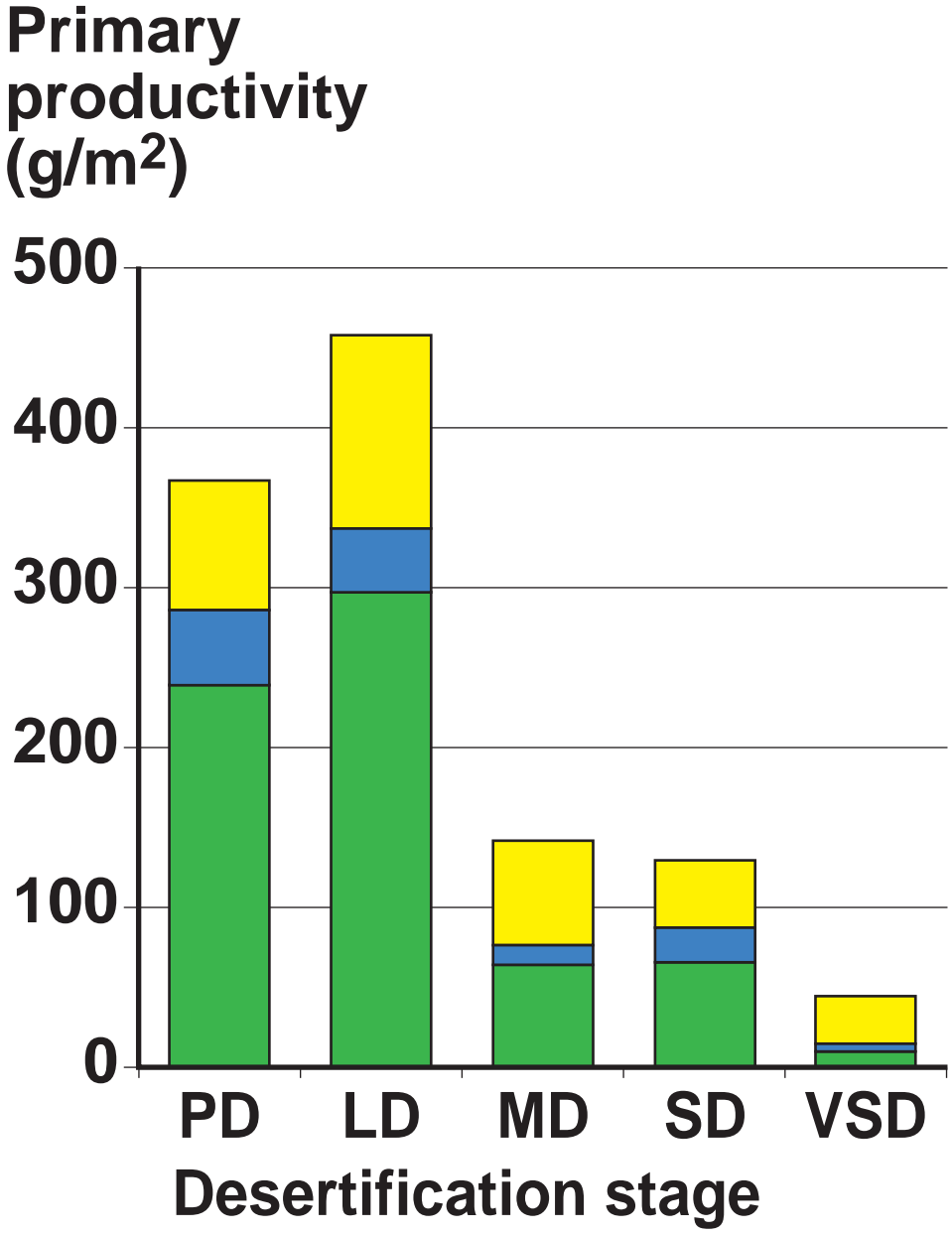

KEY

- Above ground
- Litter layer
- Below ground

PD Potential for desertification
LD Light desertification
MD Moderate desertification
SD Severe desertification
VSD Very severe desertification

FIGURE 3b – For use with Question 2

Percentages of soil particle size in the same five study areas

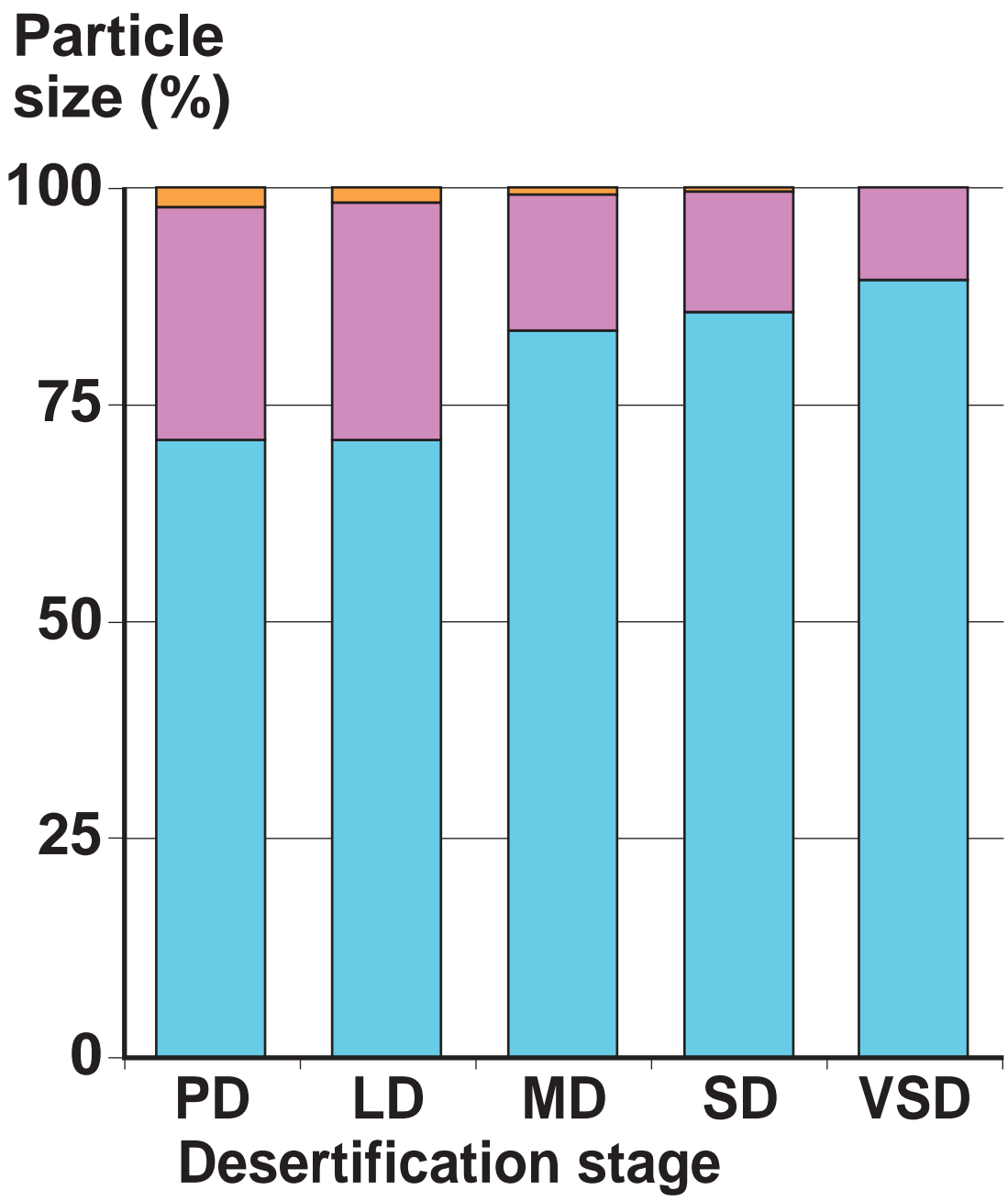

KEY

- Clay and silt
- Fine sand
- Coarse sand

PD Potential for desertification
LD Light desertification
MD Moderate desertification
SD Severe desertification
VSD Very severe desertification

[Turn over]

FIGURE 4 – For use with Question 2

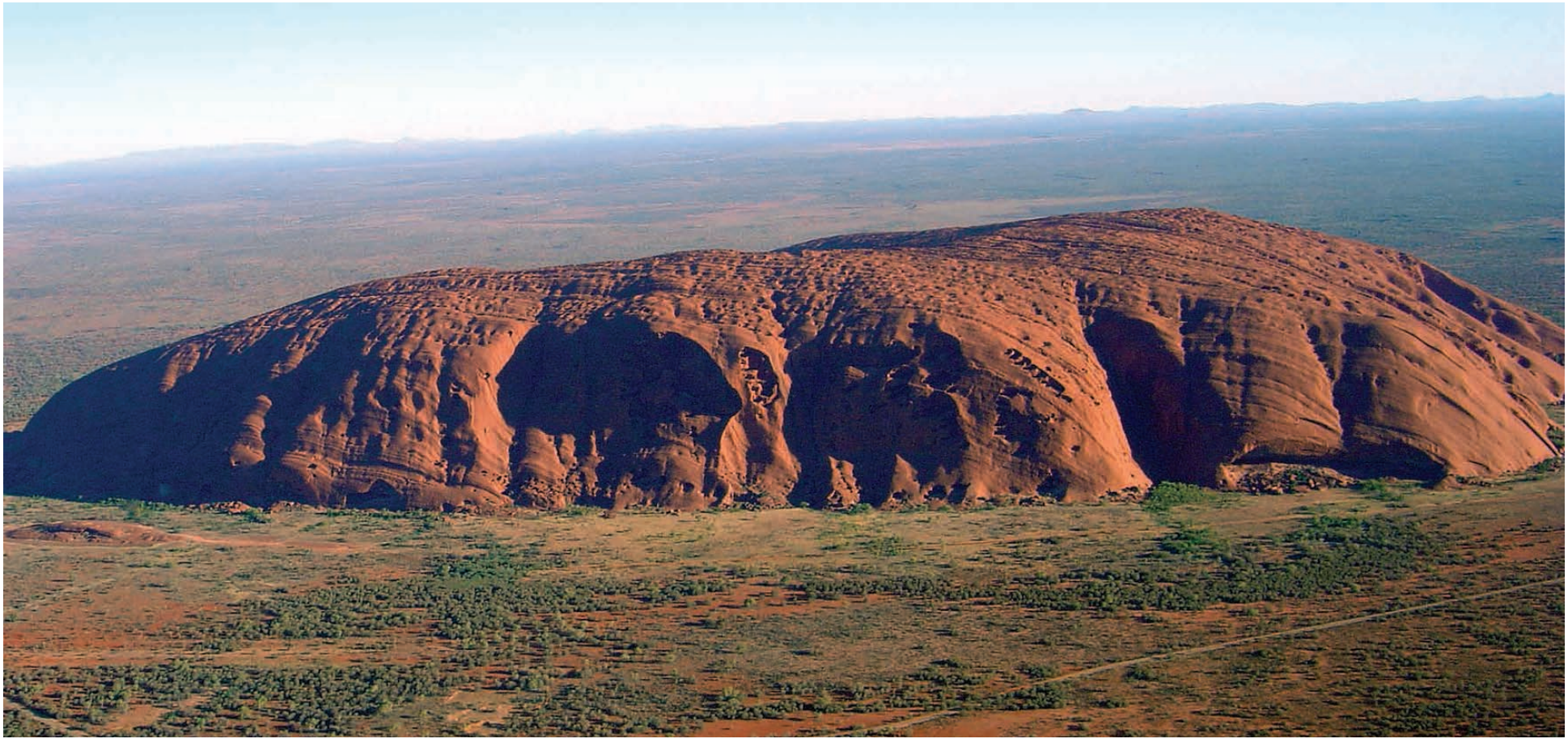

Note: Uluru is one of Australia's most recognisable natural landmarks. The sandstone formation stands 348 m high, rising 863 m above sea level, with most of its bulk lying underground. It has a total circumference of 9.4 km. Uluru is dominantly composed of coarse-grained sandstone and other rock fragments including basalt and granite.

FIGURE 5 – For use with Question 3

Distribution of beach erosion and accretion from 1984 to 2016

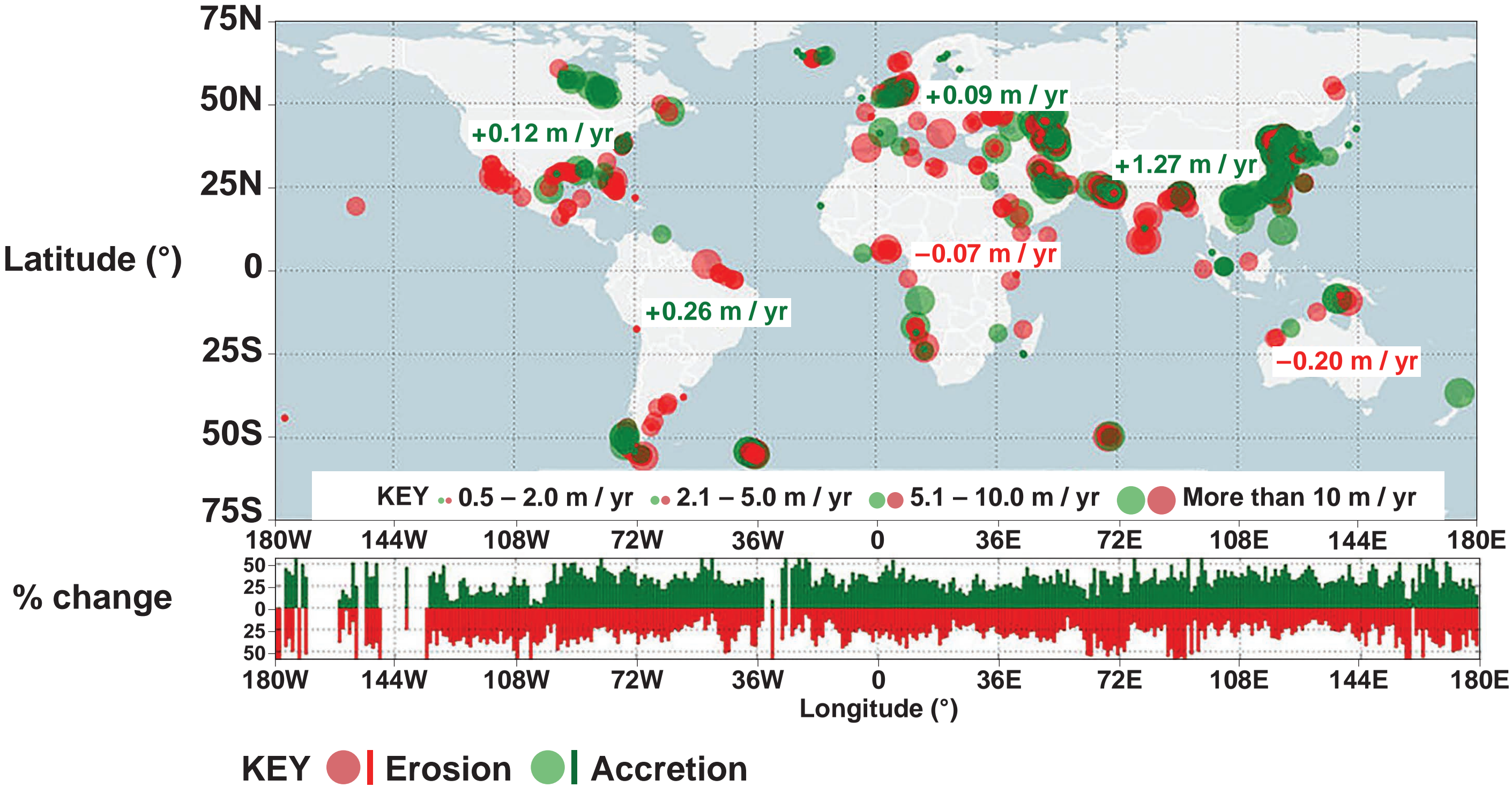

The bar graph beneath the map presents the relative occurrence of eroding and accreting sandy shorelines per degree of longitude. The numbers presented on the map represent the average change rate for all sandy shorelines per continent.

[Turn over]

FIGURE 6 – For use with Question 3

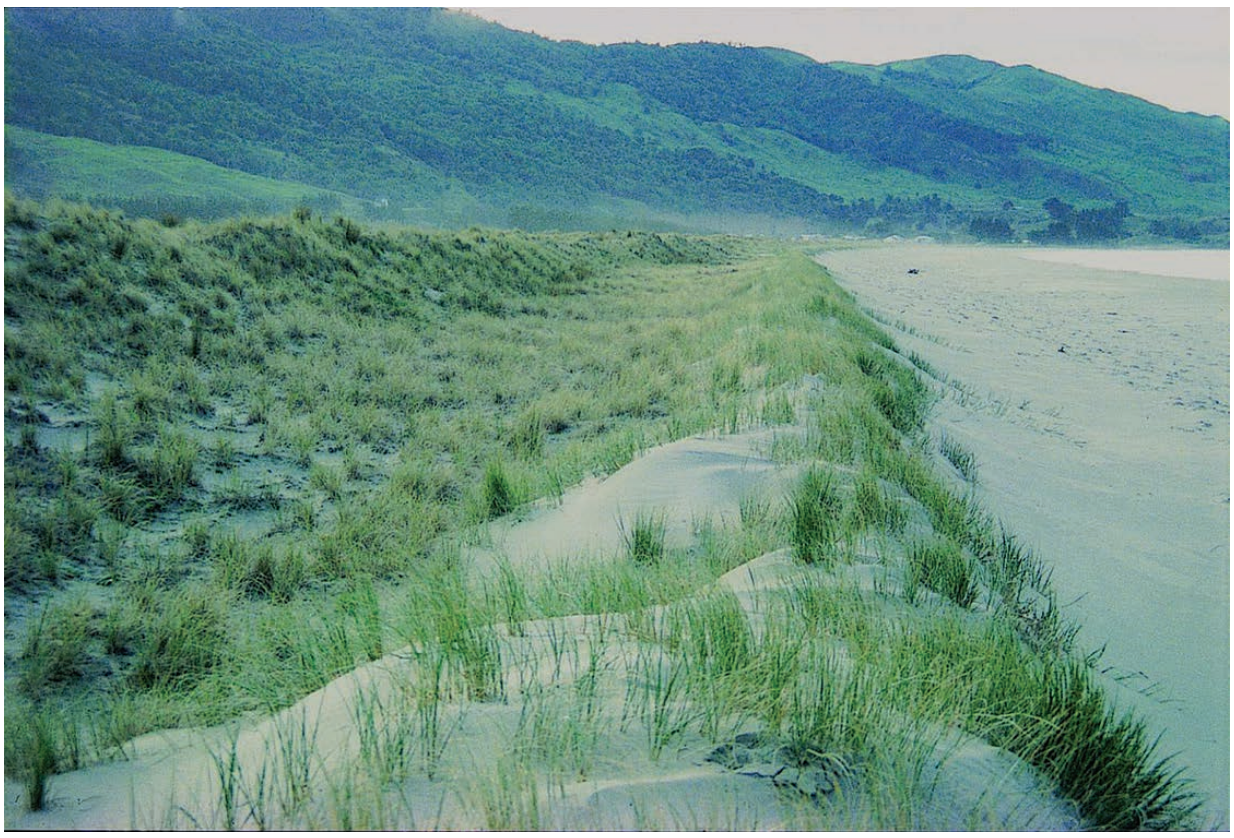

Note: In New Zealand, there is a variety of coastal dune landforms. The dunes in FIGURE 6 are relatively small shore-parallel foredunes located immediately behind the beach. Dunes can be made up of a variety of surface dune types. They can form hills and ridges which can rise to a hundred metres or more above the shoreline and represent long-term accumulations of large volumes of sand.

BLANK PAGE

[Turn over]

FIGURE 7a – For use with Question 4

Number of days where ablation exceeded accumulation

Greenland cumulative melt days 1 January–31 December 2017

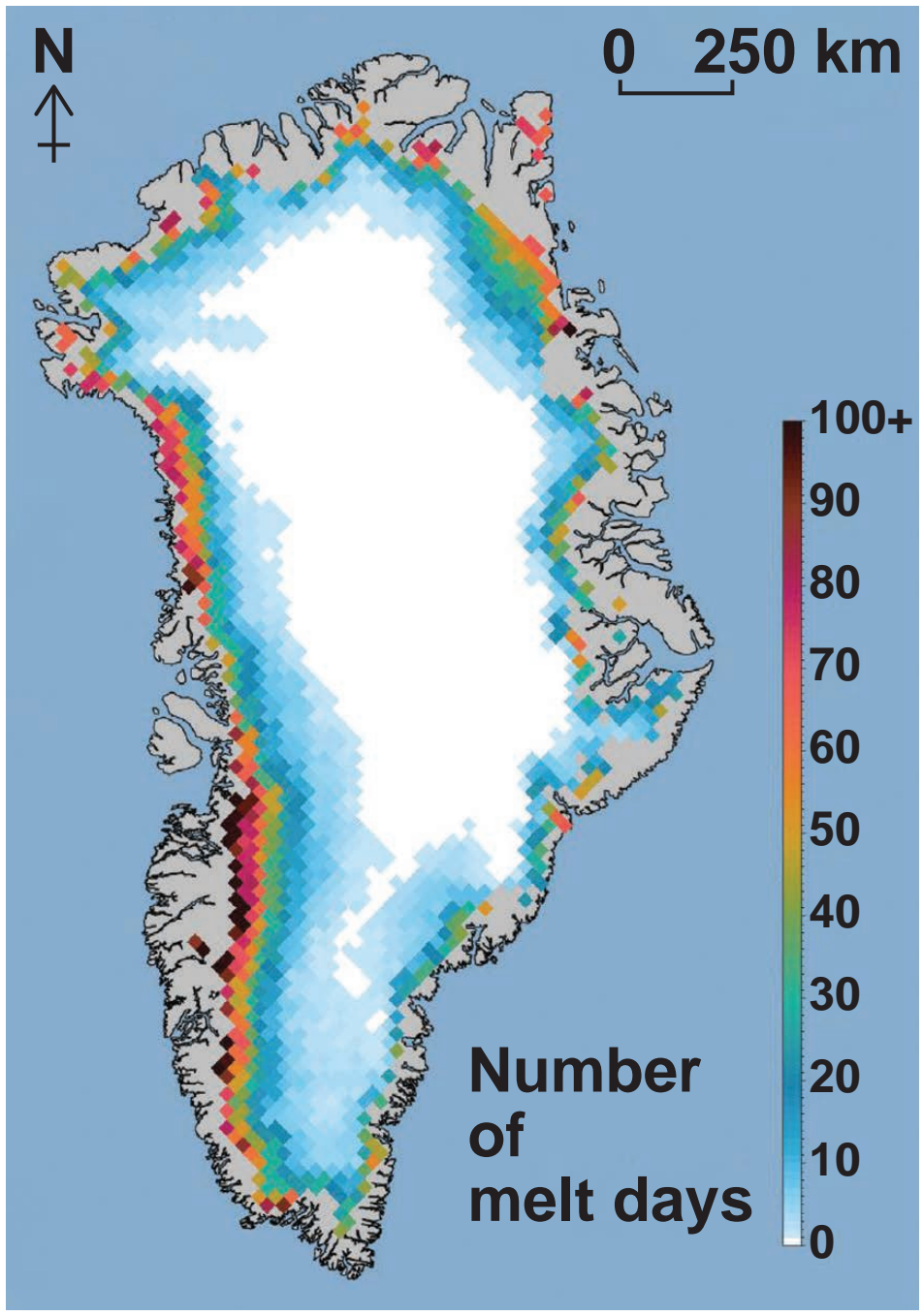

FIGURE 7b – For use with Question 4

Number of melting days difference from the 1981–2010 average

Greenland melt day anomaly 1 January – 31 December 2017

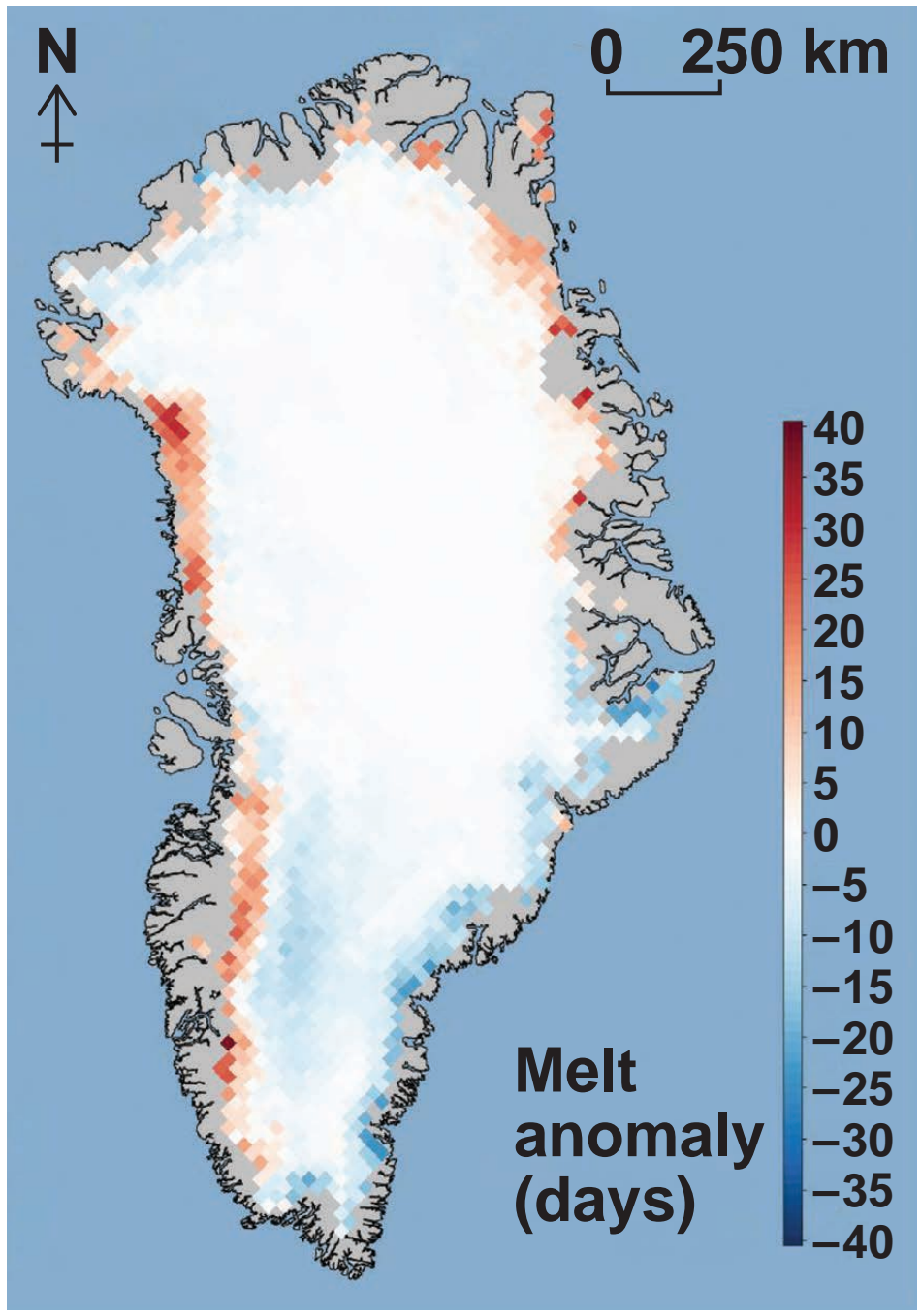

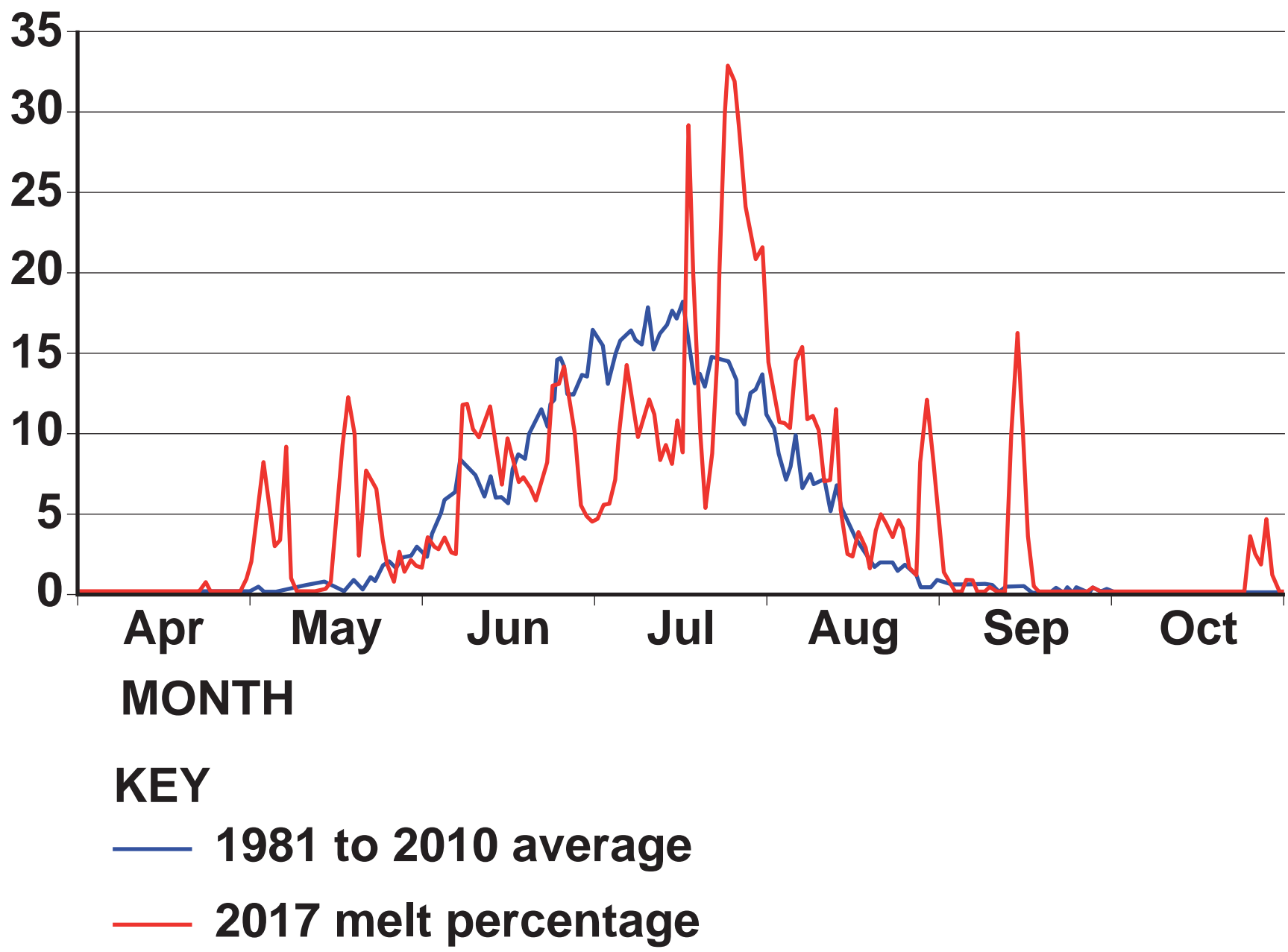

FIGURE 7c – For use with Question 4

Percentage of Greenland ice sheet experiencing melting in 2017, compared to 1981–2010 median

Greenland melt extent, 2017

[Turn over]

FIGURE 8 – For use with Question 4

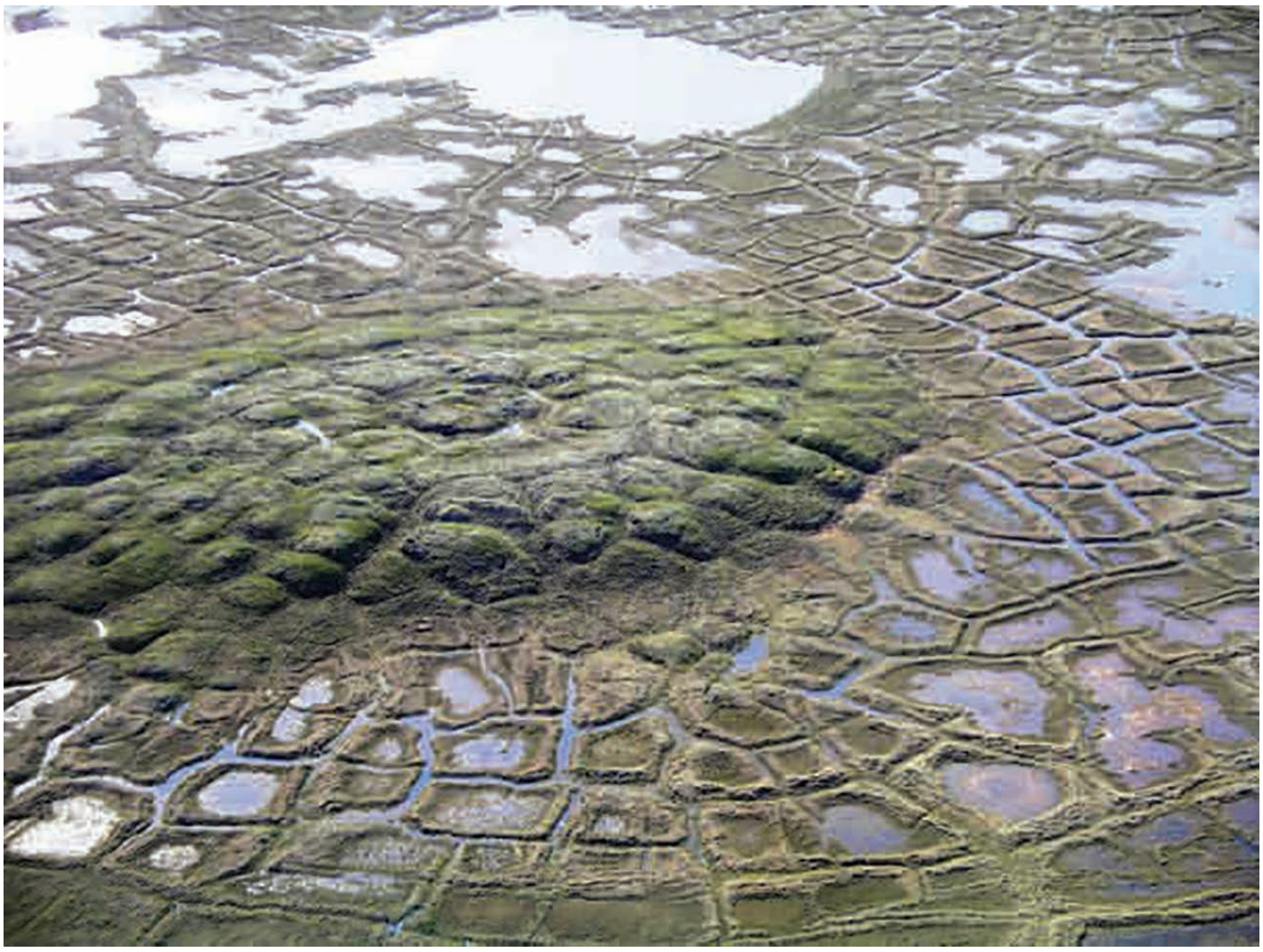

Note: The aerial photograph was taken in late summer, near Tuktoyaktuk. It shows a largely flat area, in a coastal region near the Beaufort Sea in the Canadian Arctic. The mound in the image rises up to 36 metres above sea level. Local climate has had a powerful impact on the landscape, which is characterised by a high water table and the presence of numerous lakes.

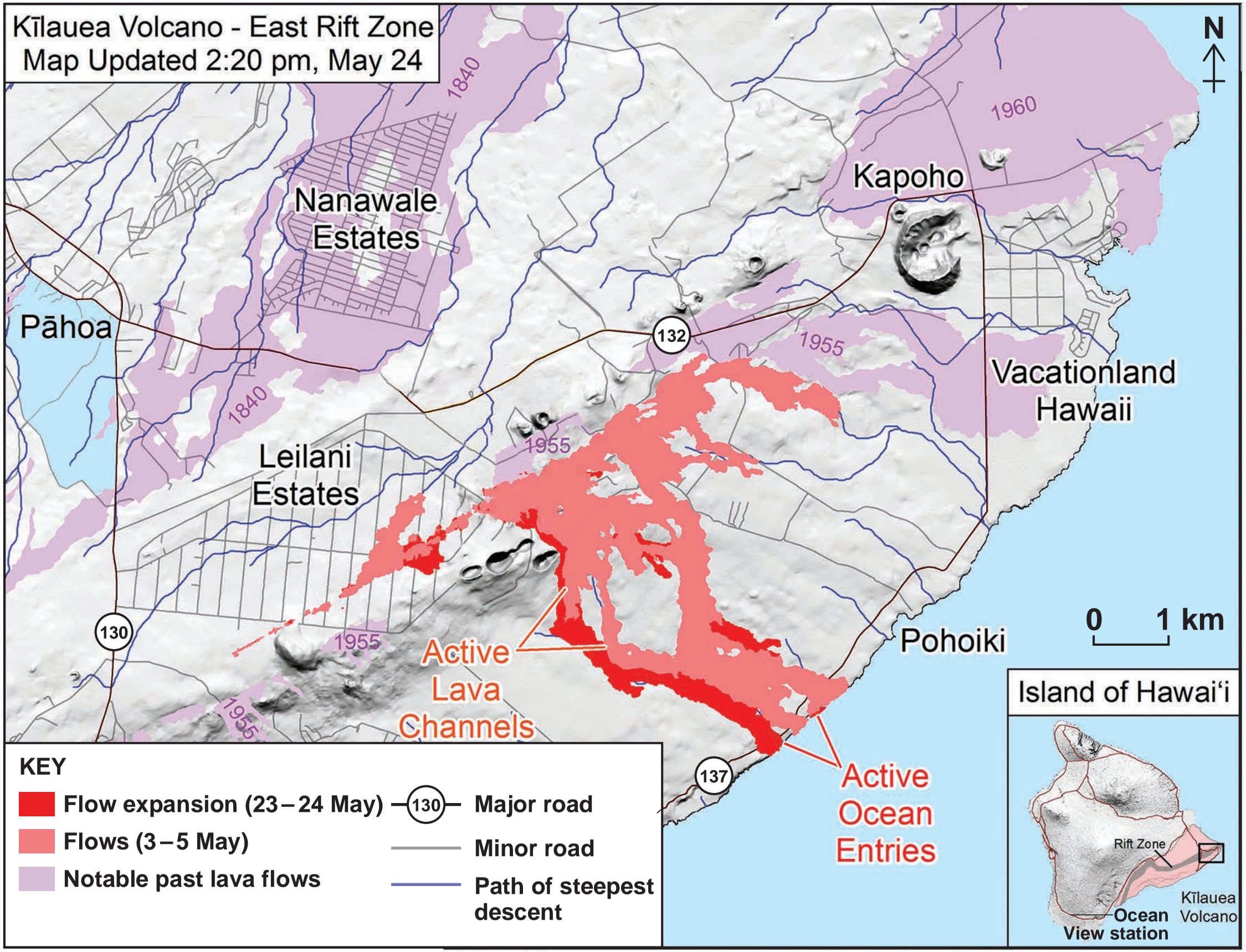

FIGURE 9a – For use with Question 5

Data related to the eruption of Kīlauea Volcano, 24 May 2018

[Turn over]

FIGURE 9b – For use with Question 5

Satellite image of the eruption of Kīlauea Volcano, 24 May 2018

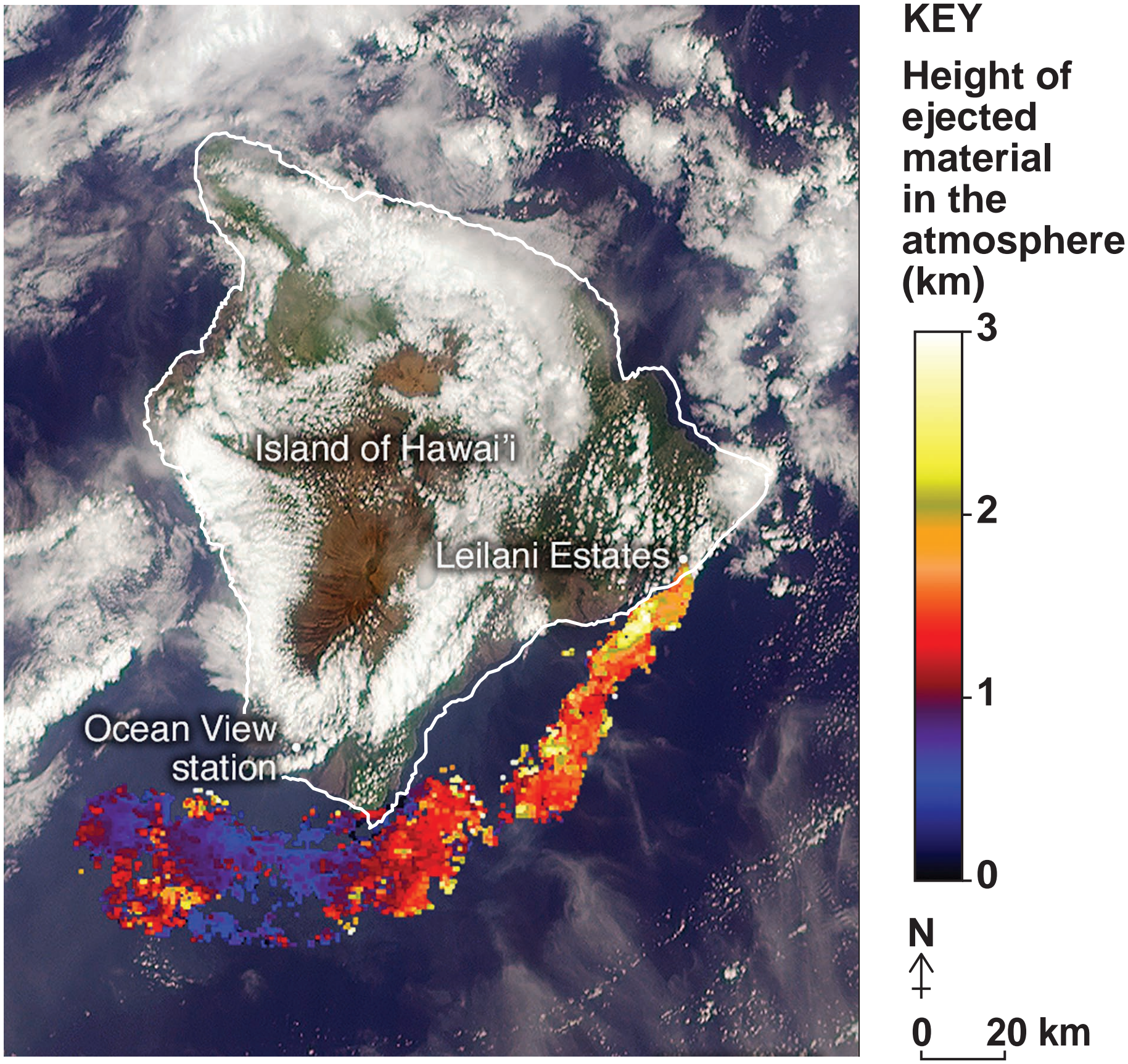

FIGURE 10 – For use with Question 5

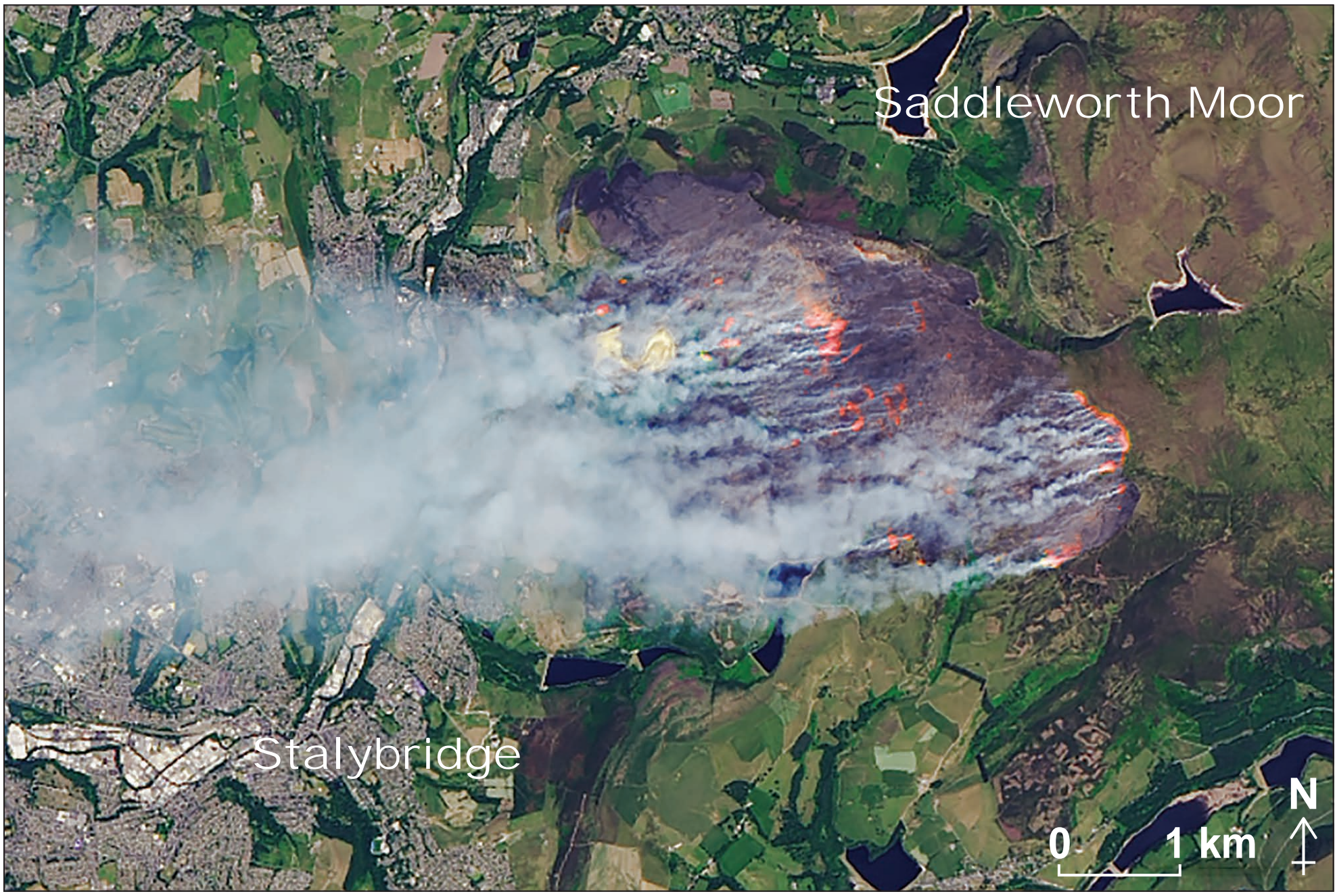

Note: Saddleworth Moor is an upland area north east of Manchester. The soils are composed of peat. In June 2018, there was a heatwave which was accompanied by virtually no rain and a dry wind for several weeks. Around 150 soldiers and firefighters were called in to tackle the blaze. The blaze lasted for weeks and may have been started deliberately.

[Turn over]

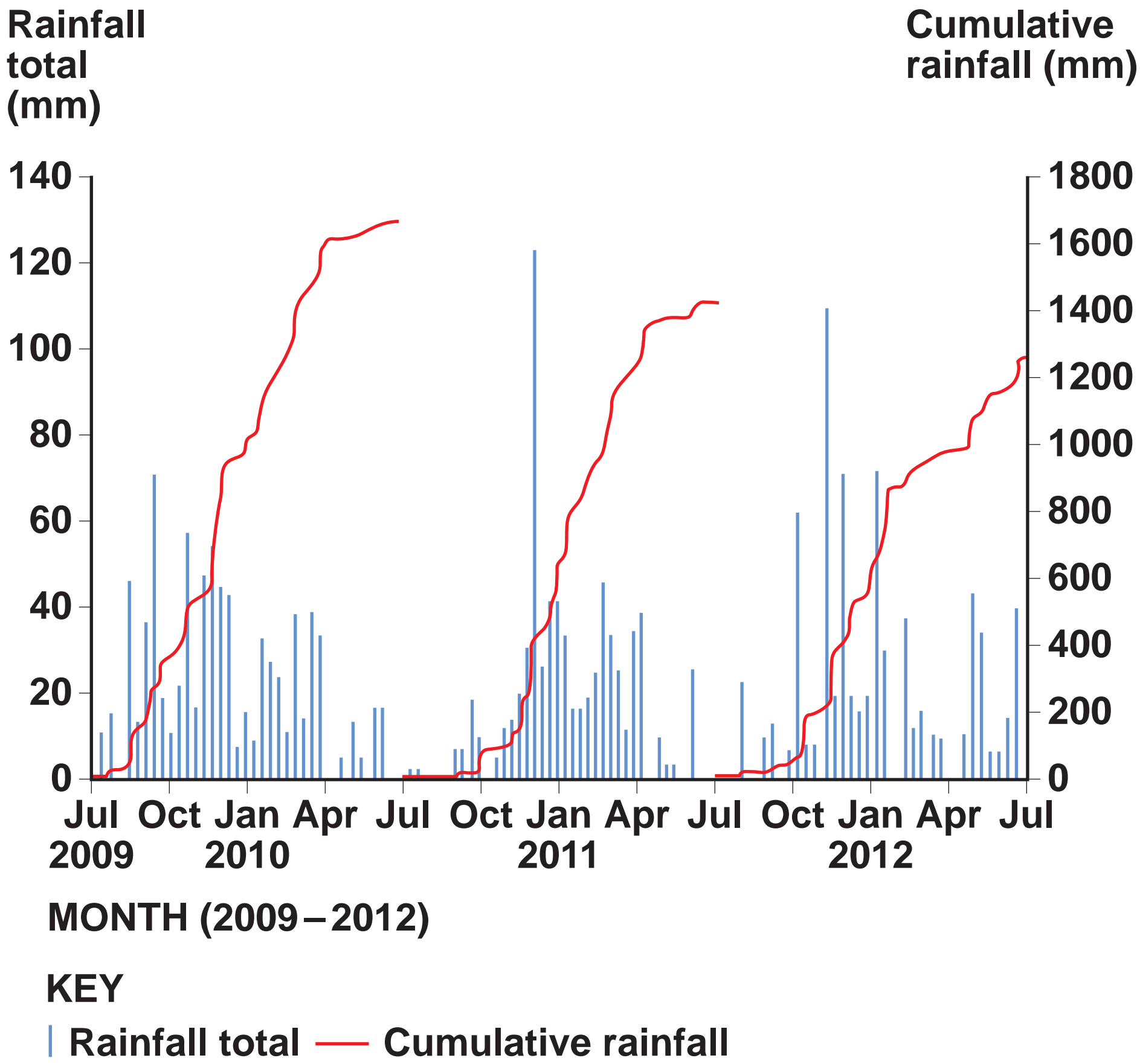

FIGURE 11a – For use with Question 6

Rainfall totals and cumulative rainfall in a woodland savanna (cerrado), south-east Brazil, 2009–2012

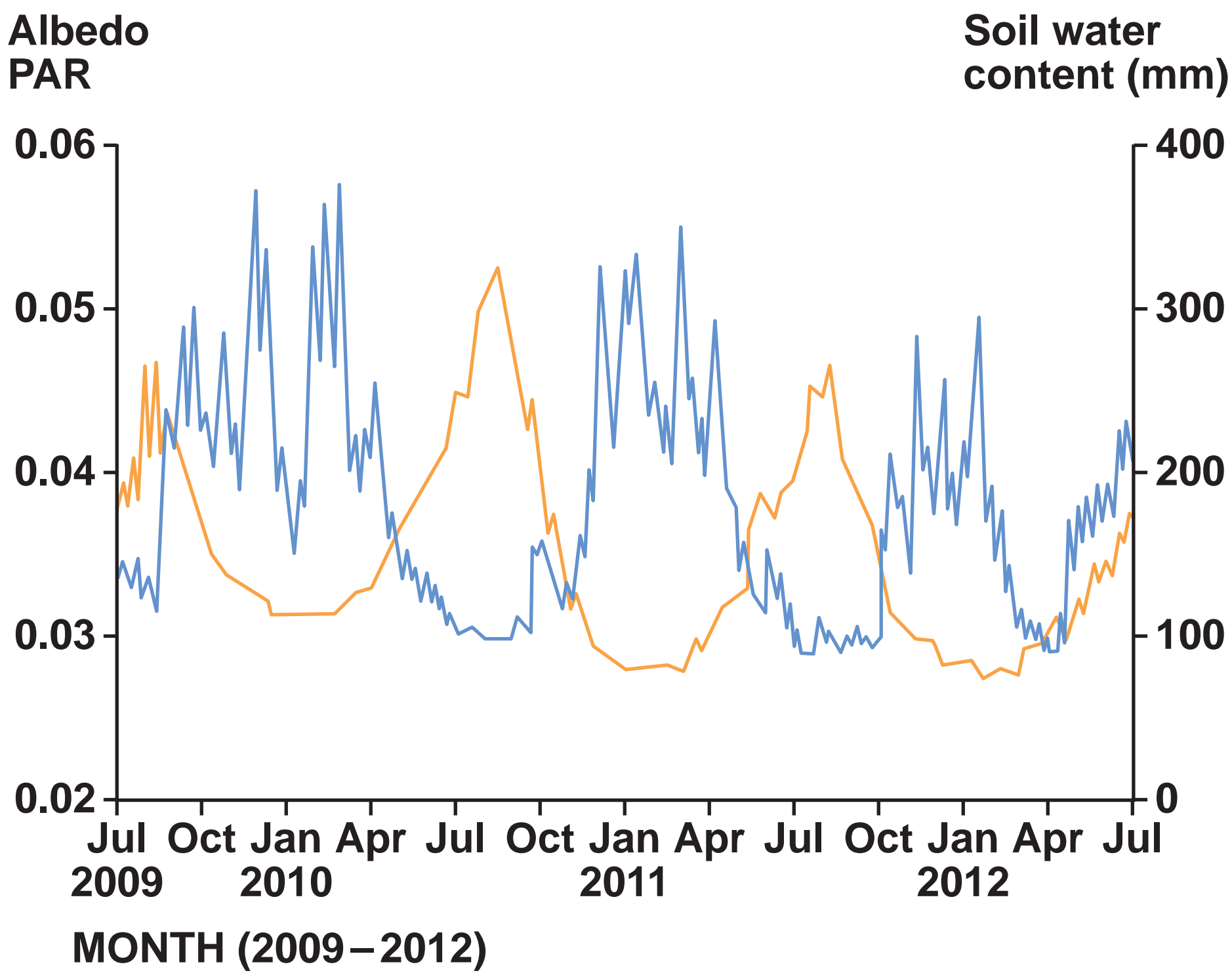

FIGURE 11b – For use with Question 6

Relationship between albedo and soil water content over the same time period and same area as in FIGURE 11a

Note: Albedo PAR is a measure of the reflectivity of a surface. Darker surfaces absorb sunlight and warm up. Lighter surfaces reflect the sun's energy and stay cooler. A lower PAR score indicates a darker surface and vice versa.

[Turn over]

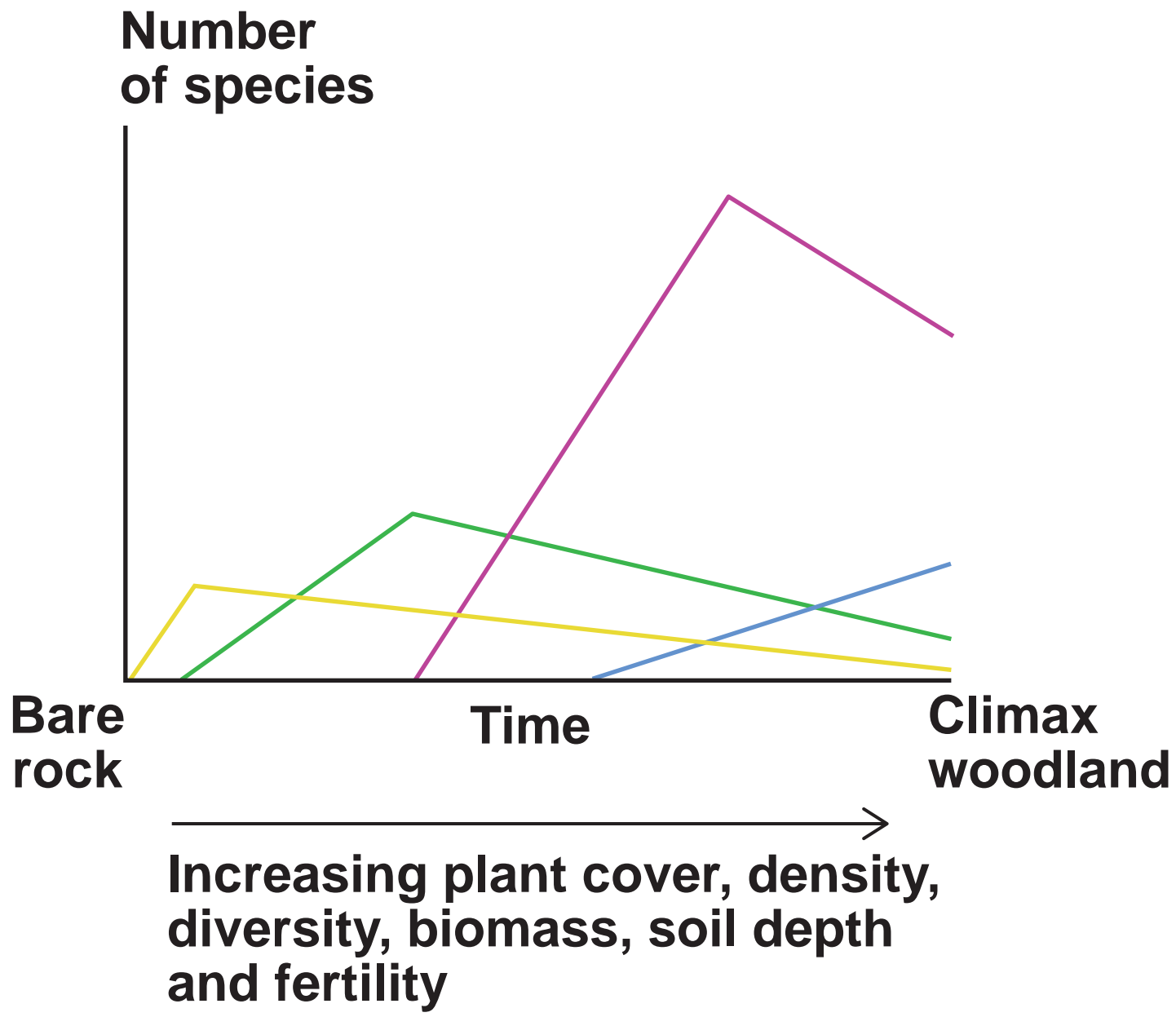

FIGURE 12a – For use with Question 6

Vegetation succession in moorland environments in the UK

KEY

- Lichens
- Mosses and grasses
- Heathers
- Trees

FIGURE 12b – For use with Question 6

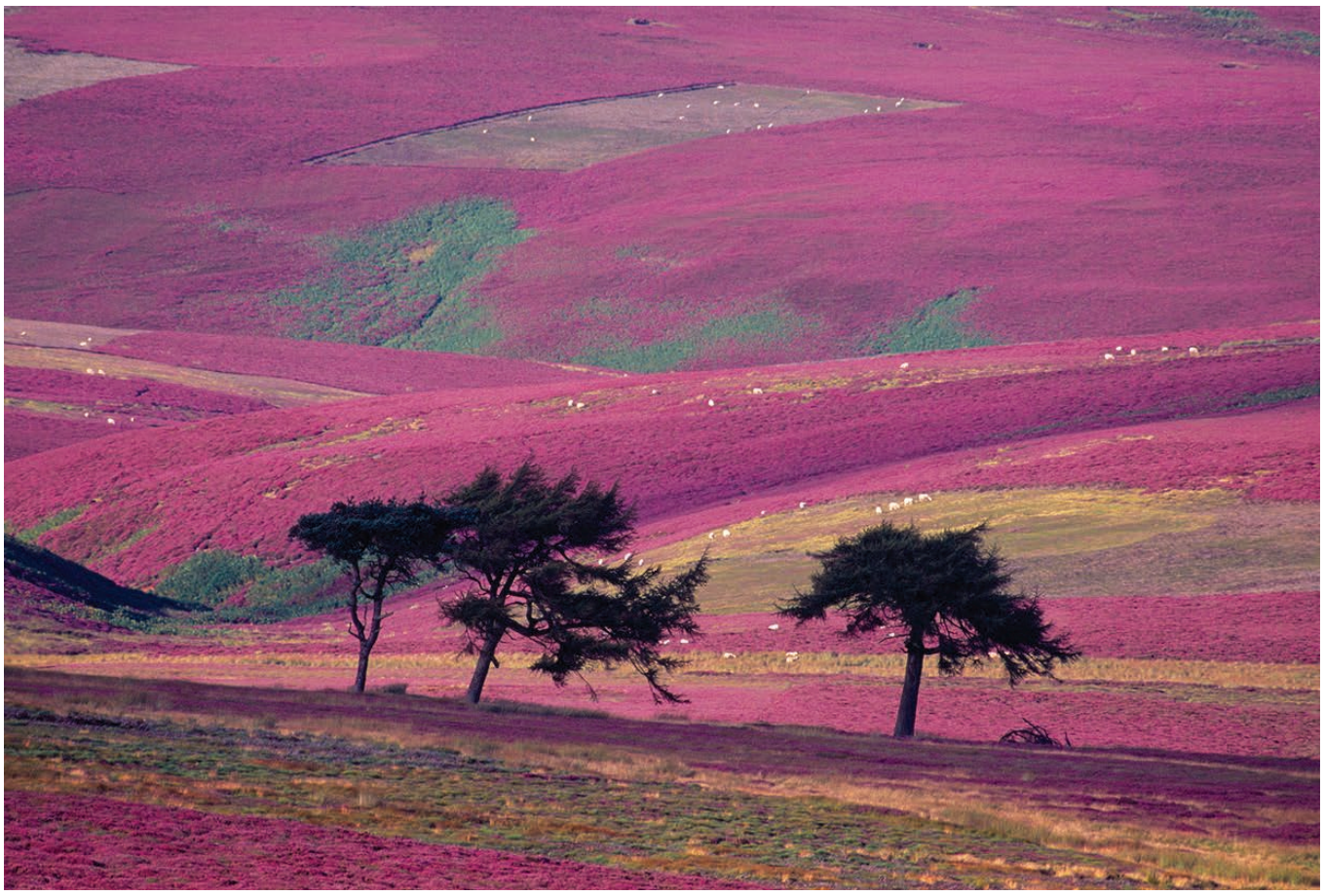

Moorland landscape in the UK

END OF SOURCES

BLANK PAGE

Copyright information

For confidentiality purposes, from the November 2015 examination series, acknowledgements of third-party copyright material are published in a separate booklet rather than including them on the examination paper or support materials. This booklet is published after each examination series and is available for free download from www.aqa.org.uk after the live examination series.

Permission to reproduce all copyright material has been applied for. In some cases, efforts to contact copyright-holders may have been unsuccessful and AQA will be happy to rectify any omissions of acknowledgements. If you have any queries please contact the Copyright Team, AQA, Stag Hill House, Guildford, GU2 7XJ.

Copyright © 2019 AQA and its licensors. All rights reserved.