A

AQA

Surname _____

Other Names _____

Centre Number _____

Candidate Number _____

Candidate Signature _____

Level 3 Certificate/Extended Certificate

APPLIED SCIENCE

Unit 1 Key Concepts in Science
Section A – Biology

ASC1/B

Tuesday 11 June 2019 Afternoon

Time allowed: 1 hour 30 minutes. You are advised to spend approximately 30 minutes on this section.

At the top of the page, write your surname and other names, your centre number, your candidate number and add your signature.

[Turn over]

For this paper you must have:
- **a calculator**
- **Formulae Sheet.**

INSTRUCTIONS

- **Use black ink or black ball-point pen.**
- **Answer ALL questions in each section.**
- **You must answer the questions in the spaces provided. Do not write on blank pages.**
- **If you need extra space for your answer(s), use the lined pages at the end of this book. Write the question number against your answer(s).**
- **Do all rough work in this book. Cross through any work you do not want to be marked.**

INFORMATION

- You will be provided with a copy of the Formulae Sheet.
- There are three sections in this paper:
  SECTION A – Biology
  SECTION B – Chemistry
  SECTION C – Physics.
- The marks for questions are shown in brackets.
- The maximum mark for this paper is 60 and the maximum mark for this section is 20.

ADVICE

Read each question carefully.

DO NOT TURN OVER UNTIL TOLD TO DO SO

SECTION A – BIOLOGY

Answer ALL questions in this section.

0 1

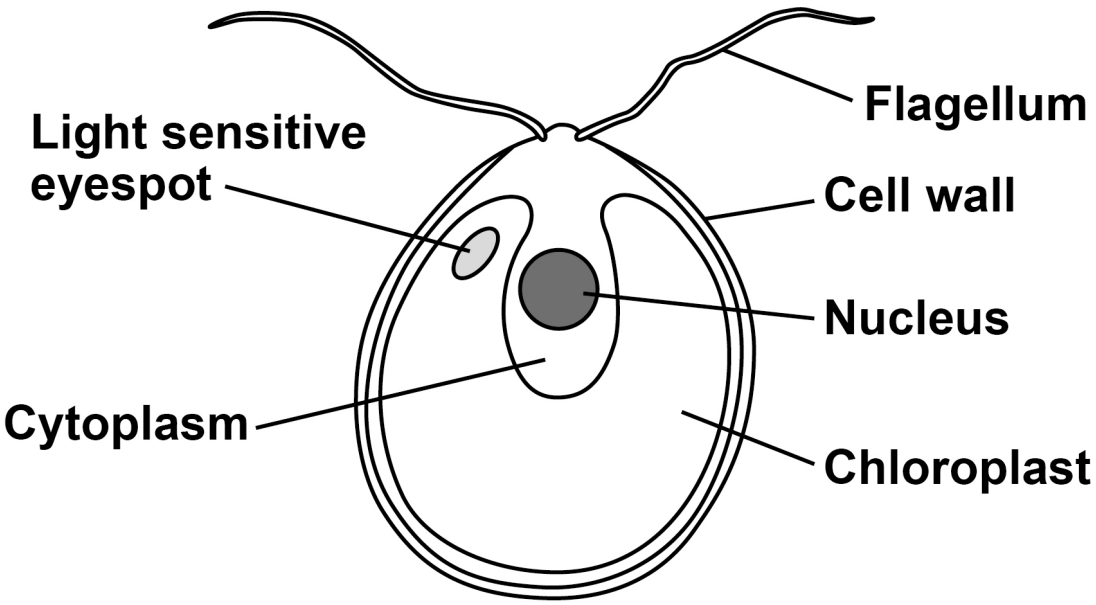

FIGURE 1

Biologists study cell structure.

FIGURE 1 shows an algal cell.

0 1 . 1 **Give TWO features shown in FIGURE 1 that you would find in plant cells but NOT in animal cells. [2 marks]**

1 _____

_____

2 _____

_____

0 1 . 2 **What is the function of the flagellum?**
[1 mark]

_____

_____

_____

0 1 . 3 **The algal cell in FIGURE 1 can photosynthesise.**

Water molecules are split during the light-dependent stage of photosynthesis.

What are the water molecules split into?

Tick (✓) ONE box. [1 mark]

☐ **Carbohydrate and carbon dioxide**

☐ **Carbon and oxygen**

☐ **Carbon dioxide and oxygen**

☐ **Hydrogen and oxygen**

BLANK PAGE

0 1 . 4 **The cell in FIGURE 1, on page 4, is eukaryotic.**

Give TWO ways that prokaryotic cells are different from eukaryotic cells. [2 marks]

1 _____

_____

_____

2 _____

_____

_____

[Turn over]

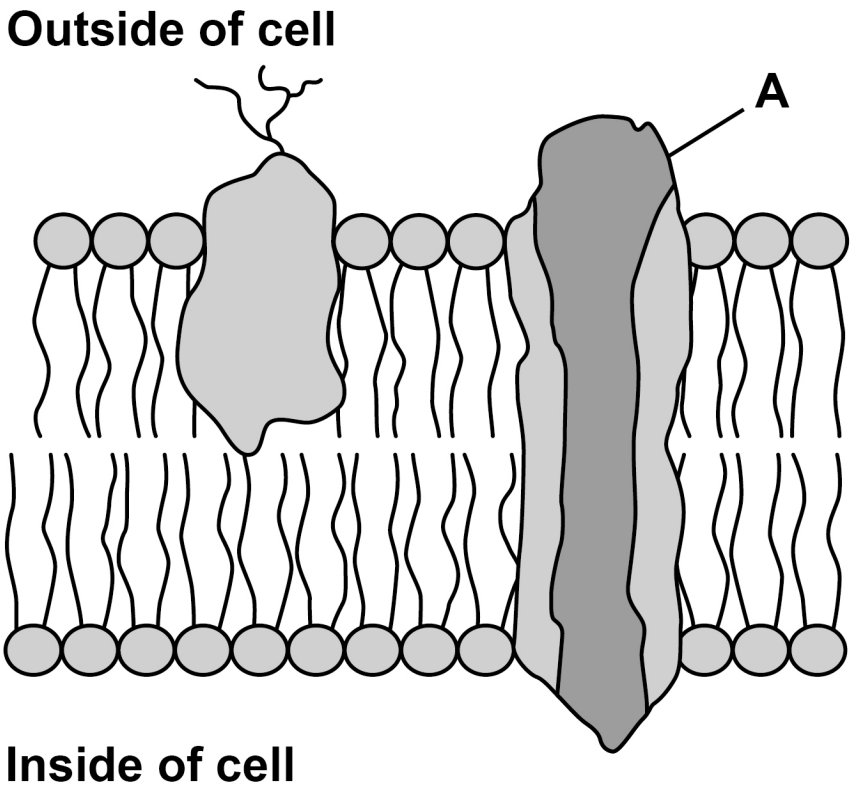

FIGURE 2

FIGURE 2 shows a section of a cell membrane.

0 1 . 5 What are the functions of A in FIGURE 2?

Tick (✓) TWO boxes. [2 marks]

- [ ] **To allow active transport.**
- [ ] **To allow facilitated diffusion.**
- [ ] **To carry out respiration.**
- [ ] **To control the movement of oxygen.**
- [ ] **To hold the bilayers together.**

8

0 2 **Osmoregulation controls the water content of blood. Controlling water in the blood helps to keep the concentration of the blood within narrow limits.**

Antidiuretic hormone (ADH) is a hormone used in osmoregulation.

0 2 . 1 **Which part of the brain monitors the concentration of the blood? [1 mark]**

_____

_____

0 2 . 2 **Which organ releases ADH?**

Tick (✓) ONE box. [1 mark]

- [ ] **Adrenal gland**
- [ ] **Liver**
- [ ] **Pancreas**
- [ ] **Pituitary gland**

0 2 . 3 **Some brain tumours can cause very high levels of ADH secretion.**

Suggest ONE symptom of very high levels of ADH secretion. [1 mark]

_____

_____

_____

[Turn over]

ADH affects the functions of the kidney.

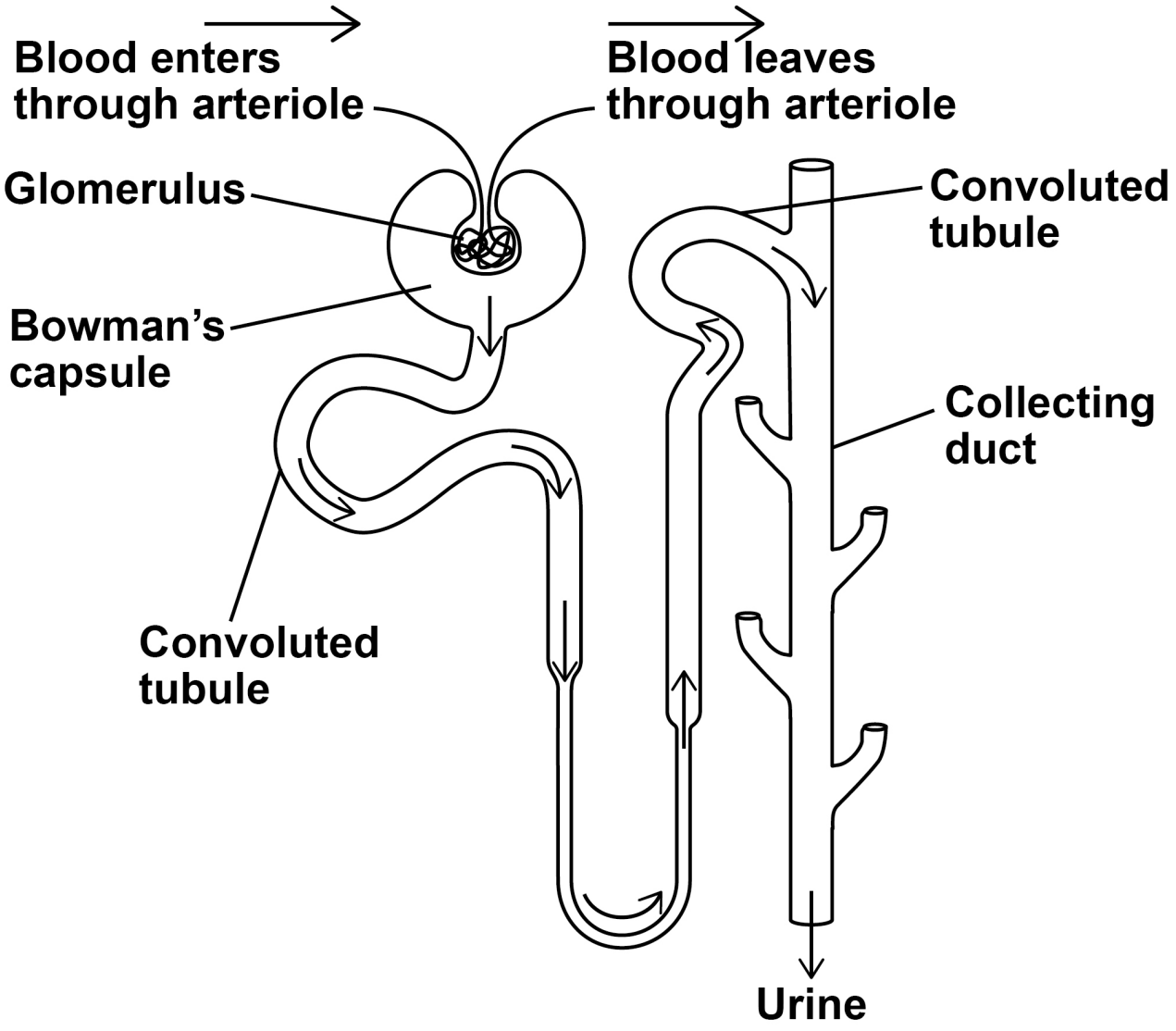

FIGURE 3

FIGURE 3 shows a kidney nephron.

0 2 . 4 **Describe what happens in the Bowman's capsule. [2 marks]**

[Turn over]

BLANK PAGE

0 2 . 5 **Describe what happens in the convoluted tubule to make urine. [3 marks]**

[Turn over]

0 2 . 6 **A woman goes to the doctor because she is thirsty all the time.**

The doctor tests the woman for diabetes using a fasting glucose test.

Describe how to do a fasting glucose test.
[2 marks]

0 2 . 7 **Give TWO other tests the doctor could use to test for diabetes. [2 marks]**

1 _____

_____

_____

2 _____

_____

_____

12

END OF QUESTIONS

Additional page, if required.

Write the question numbers in the left-hand margin.

Additional page, if required.

Write the question numbers in the left-hand margin.

Additional page, if required.

Write the question numbers in the left-hand margin.

Additional page, if required.

Write the question numbers in the left-hand margin.

BLANK PAGE

For Examiner's Use	
Question	Mark
1	
2	
TOTAL	

Copyright information

For confidentiality purposes, from the November 2015 examination series, acknowledgements of third-party copyright material are published in a separate booklet rather than including them on the examination paper or support materials. This booklet is published after each examination series and is available for free download from www.aqa.org.uk after the live examination series.

Permission to reproduce all copyright material has been applied for. In some cases, efforts to contact copyright-holders may have been unsuccessful and AQA will be happy to rectify any omissions of acknowledgements. If you have any queries please contact the Copyright Team, AQA, Stag Hill House, Guildford, GU2 7XJ.

Copyright © 2019 AQA and its licensors. All rights reserved.