Please write clearly in block capitals.

Centre number | | | | | | Candidate number | | | | |

Surname _____

Forename(s) _____

Candidate signature _____

Level 3 Certificate / Extended Certificate
APPLIED SCIENCE

Unit 3 Science in the Modern World

Thursday 14 June 2018 Morning Time allowed: 1 hour 30 minutes

Materials

For this paper you must have:
- a clean copy of pre-release **Sources A**, **B**, **C** and **D**
- a calculator.

Instructions
- Use black ink or black ball-point pen.
- Answer **all** questions.
- You must answer the questions in the spaces provided. Do not write outside the box around each page or on blank pages.
- Do all rough work in this book. Cross through any work you do not want to be marked.

Information
- You will be provided with copies of pre-release **Sources A**, **B**, **C** and **D**.
- There are two sections in this paper – **Section A** and **Section B**.
- You should answer all questions in each section.
- You should spend approximately 1 hour on **Section A** and 30 minutes on **Section B**.
- The marks for question are in brackets.
- The maximum mark for this paper is 60.

Advice

Read each question carefully.

For Examiner's Use	
Question	Mark
1	
2	
3	
4	
5	
6	
7	
8	
9	
10	
11	
12	
TOTAL	

Do not write outside the box

Section A

Answer **all** questions in this section

0 1 **Source A** describes the Chernobyl accident. The Chernobyl accident occurred during tests on the Chernobyl 4 reactor in April 1986.

0 1 . 1 State the **two** main reasons for the accident according to **Source A**.

[2 marks]

1 _____

_____

2 _____

_____

0 1 . 2 Give **two** reasons why the information in **Source A** is likely to be more valid than information from a newspaper article.

[2 marks]

1 _____

_____

2 _____

_____

4

Do not write outside the box

0 2 An exclusion zone was set up immediately following the accident. Thousands of local residents were relocated. In the years that followed, this exclusion zone was extended and more people relocated.

Use **Source A** to answer the following questions.

0 2 . 1 Calculate the percentage increase in the size of the exclusion zone after it had been extended.

[1 mark]

Percentage increase = _____

0 2 . 2 Extending the exclusion zone helped to protect people.

Give **one** reason why the exclusion zone helped to protect people.

[1 mark]

_____

_____

0 2 . 3 **Source A** implies that the extension of the exclusion zone might **not** have been necessary.

Give **one** reason why.

[1 mark]

_____

_____

3

Turn over ►

Do not write outside the box

0 3 Experts carried out several studies to assess the effects of the Chernobyl accident on the contaminated areas.

0 3 . 1 One of the experts may have been a toxicologist.

Suggest **one** role of a toxicologist in studies of the Chernobyl accident.

[1 mark]

_____

_____

_____

0 3 . 2 Why was it difficult to assess the effects of the accident on the health of the local people?

Use information from **Source A**.

[1 mark]

_____

_____

_____

0 3 . 3 How did the experts assess the effects of the accident on the health of the local people?

[1 mark]

_____

_____

_____

3

Do not write outside the box

0 4 **Source B** states: 'thousands of children, even those born 30 years after Chernobyl, still have to drink radioactively contaminated milk'.

0 4 . 1 Many people are reluctant to believe that this statement is true.

Give **one** reason why.

[1 mark]

_____

_____

0 4 . 2 Explain why thousands of children in the area around Chernobyl may still be drinking radioactive milk.

Use information from **Source A**.

[3 marks]

_____

_____

_____

_____

_____

_____

0 4 . 3 Give **one** way to reduce exposure to radioactivity for residents in the areas worst affected by the Chernobyl accident.

Use information from **Source B**.

[1 mark]

_____

_____

5

Do not write outside the box

0 5 Use **Source C** to answer the following questions.

0 5 . 1 Suggest who the target audience for **Source C** might be.

[1 mark]

0 5 . 2 Discuss how effectively **Source C** engages its target audience.

[2 marks]

0 5 . 3 Give **one** reason why the information in **Source C** might **not** be valid.

[1 mark]

4

Do not write outside the box

0 6 **Source C** reports that biologists have found animals thriving in the exclusion zone around Chernobyl.

0 6 . 1 Suggest why animals are thriving in the exclusion zone.

[1 mark]

_____

_____

0 6 . 2 Suggest **two** roles of a biologist in the University of Georgia study referred to in **Source C**.

[2 marks]

1 _____

_____

2 _____

_____

3

Turn over for the next question

Do not write outside the box

0 7 **Source D** describes how a new steel shelter has been built to encase Chernobyl reactor 4. The steel shelter has replaced the original concrete sarcophagus.

0 7 . 1 Suggest **two** roles of a material scientist in the design and construction of the new steel shelter.

[2 marks]

1 _____

_____

2 _____

_____

0 7 . 2 One improvement of the new steel shelter is that it is more durable compared with the original sarcophagus. This means it will last longer.

Give **two** other improvements of the new steel shelter compared with the original sarcophagus.

For each improvement, give a reason why the improvement is better.

[4 marks]

Improvement 1 _____

_____

Reason _____

_____

Improvement 2 _____

_____

Reason _____

_____

6

Do not write outside the box

0 8 Some of the sources may have been peer reviewed.

Describe the process of peer review.

[3 marks]

3

Turn over for the next question

Do not write outside the box

0 9 The diagram in **Source A** shows the main environmental pathways of human radiation exposure.

Discuss how different groups of people affected by the Chernobyl accident were exposed to radiation **and** the consequences of exposure to radiation.

Use the diagram in **Source A** and evidence from **Sources A**, **B**, **C** and **D** in your answer.

The Quality of Written Communication will be assessed in your answer.

[9 marks]

Do not write outside the box

Extra space

9

Do not write outside the box

There are no questions printed on this page

DO NOT WRITE ON THIS PAGE
ANSWER IN THE SPACES PROVIDED

Do not write outside the box

Section B

Answer **all** questions in this section

1 0 Nuclear power plays an increasingly important role in providing energy for our modern world. In 2017, over 11% of the total electricity generated worldwide was from 449 nuclear reactors in 30 countries around the world. There were also 60 new nuclear reactors being built in 15 countries.

1 0 . 1 Suggest **two** reasons why nuclear power is becoming increasingly important as an energy source.

[2 marks]

1 _____

_____

_____

2 _____

_____

_____

1 0 . 2 Calculate the percentage of total electricity generated worldwide which will be provided by nuclear power when all the new reactors are built.

For this question assume that all nuclear reactors provide an equal amount of electricity.

[3 marks]

Total electricity generated = _____ %

5

Turn over ►

Do not write outside the box

1 1

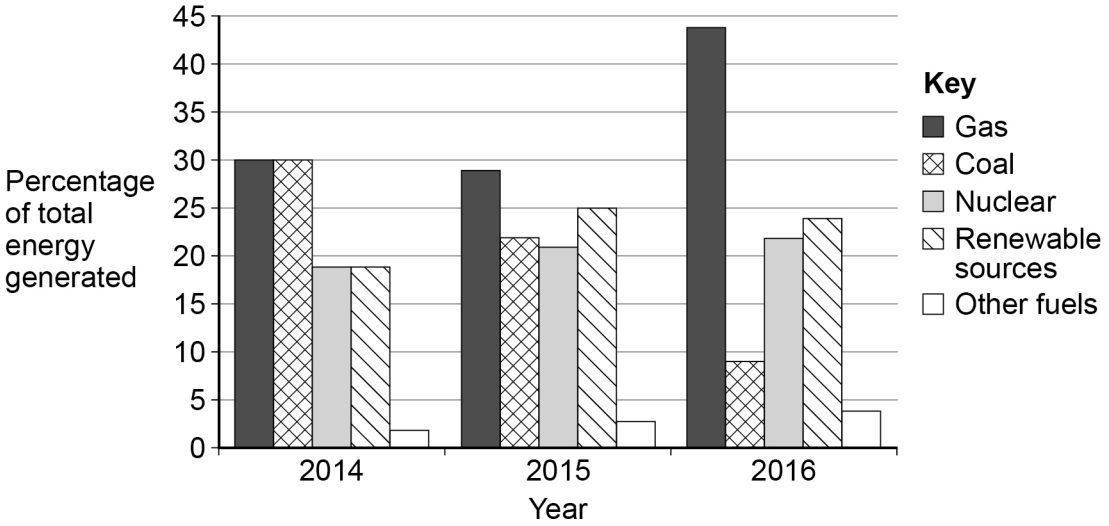

Figure 1

Electricity generation in UK between 2014 and 2016

Figure 1 represents data for electricity generation in the UK.

1 1 . 1 Suggest **two** reasons why scientists might use a chart such as **Figure 1** to represent data for electricity generation.

[2 marks]

1 _____

_____

_____

2 _____

_____

_____

1 1 . 2 Give **three** examples of 'renewable sources'.

[3 marks]

1 _____

_____

2 _____

_____

3 _____

_____

Do not write outside the box

1 1 . 3 The use of energy from renewable sources in 2016 was lower in the UK than it was in 2015.

Suggest **three** reasons why the use of energy from renewable sources was lower in 2016.

[3 marks]

1 _____

_____

2 _____

_____

3 _____

_____

8

Turn over for the next question

Do not write outside the box

1 2 **Table 1** shows data for energy generated by nuclear power in different countries in 2016.

Table 1

Country	Energy from nuclear power / billion kWh	Percentage of total energy generated	Number of reactors	Approximate area of country / million km^2
USA	805.3	19.7	99	9.6
France	384.0	72.3	58	0.7
China	210.5	3.6	36	9.6
South Korea	154.3	30.3	25	0.1
Canada	97.4	15.6	19	10.0
Ukraine	81.0	52.3	15	0.6
UK	65.1	21.2	15	0.2

Use the data in **Table 1** to answer the following questions.

1 2 . 1 Which country relied more on nuclear power in 2016 than any other country?

[1 mark]

_____

1 2 . 2 Give **one** piece of evidence from **Table 1** to support your answer to Question **12.1**.

[1 mark]

_____

_____

_____

Do not write outside the box

1 2 . 3 The USA and China have approximately the same area in millions of km^2.

Compare the USA's and China's use of nuclear power to generate energy.

Use data from **Table 1**.

[3 marks]

_____

_____

_____

_____

_____

_____

_____

_____

_____

1 2 . 4 Calculate the total electrical energy generated in the UK in 2016 to the nearest billion kWh.

[2 marks]

Total electrical energy generated = _____ billion kWh

7

END OF QUESTIONS

Do not write outside the box

There are no questions printed on this page

DO NOT WRITE ON THIS PAGE
ANSWER IN THE SPACES PROVIDED

Do not write outside the box

There are no questions printed on this page

DO NOT WRITE ON THIS PAGE
ANSWER IN THE SPACES PROVIDED

Do not write outside the box

There are no questions printed on this page

DO NOT WRITE ON THIS PAGE
ANSWER IN THE SPACES PROVIDED

Copyright information

For confidentiality purposes, from the November 2015 examination series, acknowledgements of third party copyright material will be published in a separate booklet rather than including them on the examination paper or support materials. This booklet is published after each examination series and is available for free download from www.aqa.org.uk after the live examination series.

Permission to reproduce all copyright material has been applied for. In some cases, efforts to contact copyright-holders may have been unsuccessful and AQA will be happy to rectify any omissions of acknowledgements. If you have any queries please contact the Copyright Team, AQA, Stag Hill House, Guildford, GU2 7XJ.

Copyright © 2018 AQA and its licensors. All rights reserved.