AQA

SPECIMEN MATERIAL

# ENTRY LEVEL CERTIFICATE MATHEMATICS

# 5930/6

Externally set assignment

Component 6 – Measures

Specimen 2015 Time allowed: 45 minutes

**Materials**

**For this paper you must have:**

- a pen
- a pencil
- a ruler

You may use a calculator.

20 counters should be made available for each candidate.

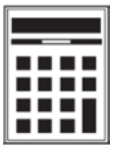

**Instructions**

- Use black ink or black ball-point pen. Draw diagrams in pencil.
- Fill in the boxes at the bottom of this page.
- Answer **all** questions.
- You must answer the questions in the space provided. Do not write outside the box around each page or on blank pages.
- Do all rough work in this book. Cross through any work that you do not want to be marked.

**Information**

- The marks for questions are shown in brackets.
- The maximum mark for this paper is 30
- You are expected to use a calculator where appropriate.

**Advice**

- In all calculations, show clearly how you worked out your answer.

Please write clearly, in block capitals.

Centre number ☐☐☐☐☐ Candidate number ☐☐☐☐

Surname

Forename(s)

Candidate signature _____

Answer **all** questions in the spaces provided.

**1**

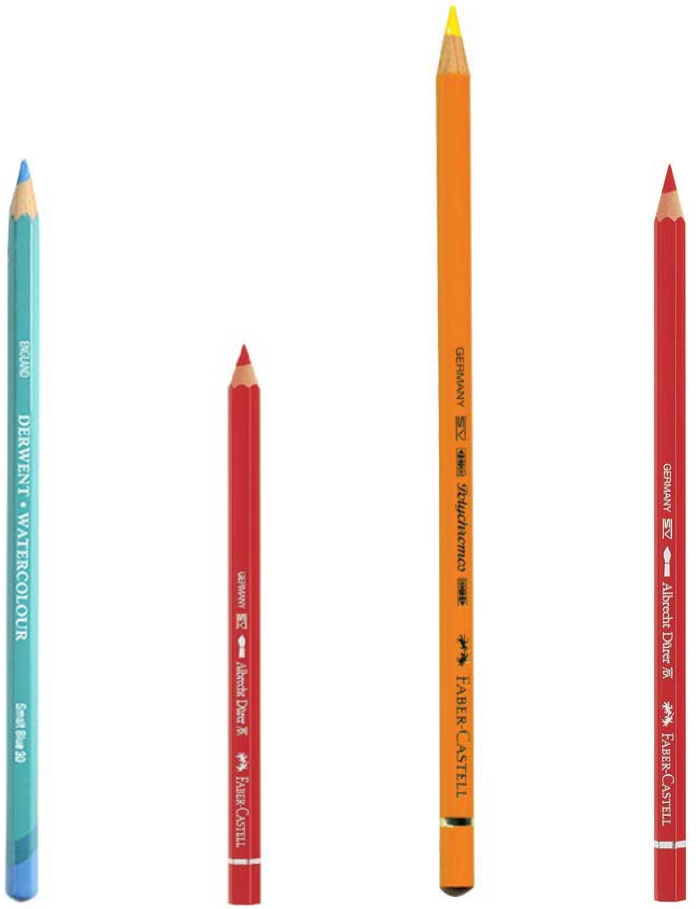

Look at the pencils.

A B C D

**1 (a)** Which is the **longest** pencil?

**[1 mark]**

_____

**1 (b)** Which two pencils are the same length?

**[1 mark]**

_____ and _____

**2** Which is **heavier**?

Tick (✓) your answer.

**[1 mark]**

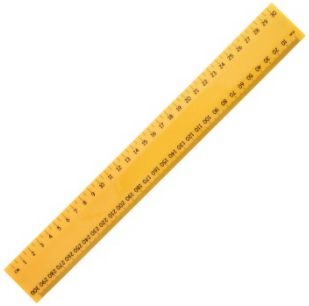

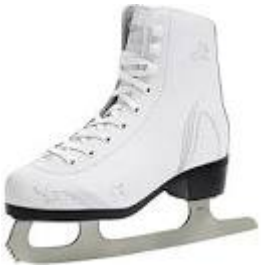

**3** Which jug could hold the most water?

Tick (✓) your answer.

**[1 mark]**

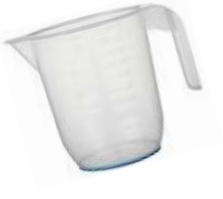

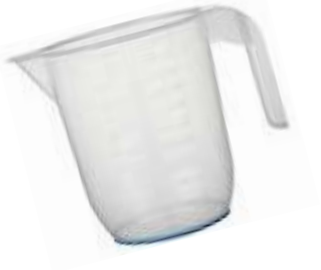

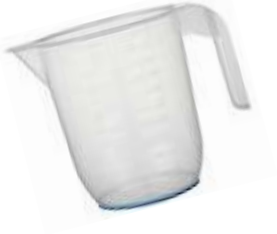

**4**

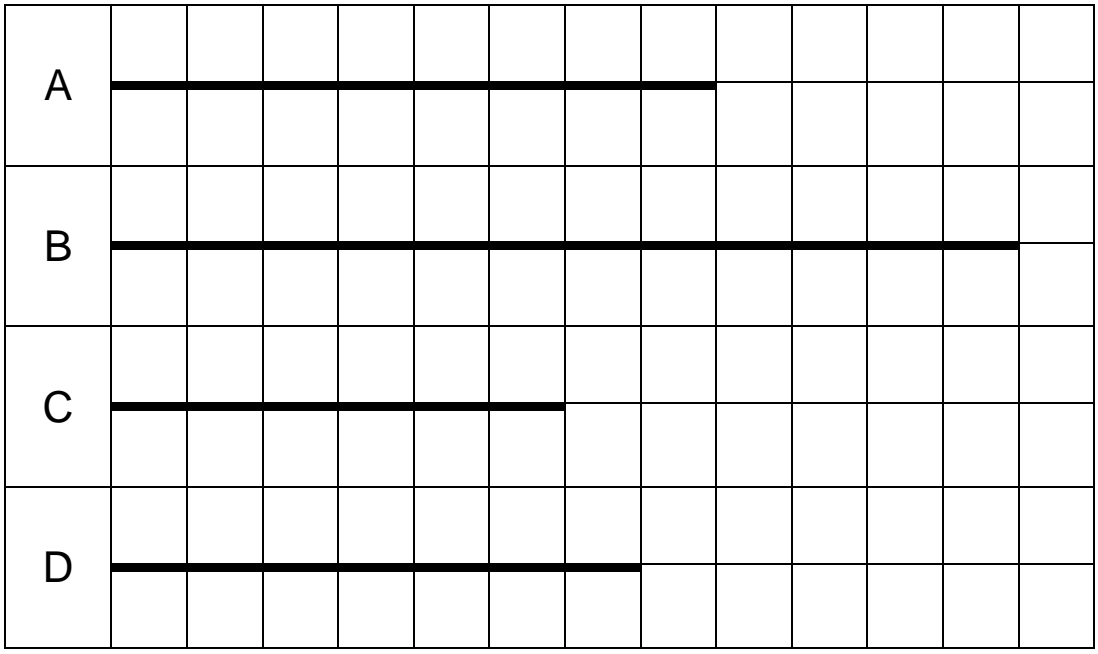

Look at the centimetre grid.

**4 (a)** How long is line A?

**[1 mark]**

_____ cm

**4 (b)** How long is line B?

**[1 mark]**

_____ cm

**4 (c)** Which is the shortest line?

**[1 mark]**

_____

**5**

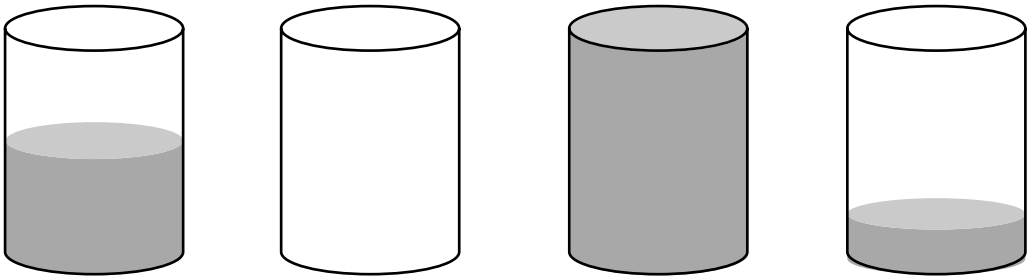

Look at the containers.

A B C D

**5 (a)** Which container is full?

**[1 mark]**

**5 (b)** Which container is half full?

**[1 mark]**

**5 (c)** Which container is **less** than half full?

**[1 mark]**

**6** Choose from the units in the box to complete the following.

| cm | g | ml | kg | km |
|---|---|---|---|---|

**6 (a)** My foot is 28 _____ long.

**[1 mark]**

**6 (b)** My bag of crisps weighs 28 _____

**[1 mark]**

**6 (c)** My carton of drink holds 200 _____ of juice.

**[1 mark]**

**7** Look at the following measures.

6 cm 94 cm 13 cm 30 cm

Write the measures in order, starting with the smallest.

**[1 mark]**

_____

**8** Measure, in millimetres, the length of each line.

**[1 mark]**

**8 (a)**

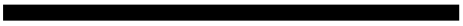

_____ mm

**[1 mark]**

**8 (b)**

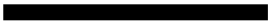

_____ mm

**9** Estimate how much water a large bucket will hold.

Tick (✓) the correct answer.

**[1 mark]**

| 50 ml | 5 litres |
|---|---|
| ☐ | ☐ |

**10** Estimate the weight of a mouse.

Tick (✓) the correct answer.

**[1 mark]**

| 50 grams | 2 kg |
|---|---|
| ☐ | ☐ |

**11** Draw a line $7\frac{1}{2}$ cm long.

**[1 mark]**

**12** Look at the vehicles.

Tick (✓) the one which would be 10 m long.

**[1 mark]**

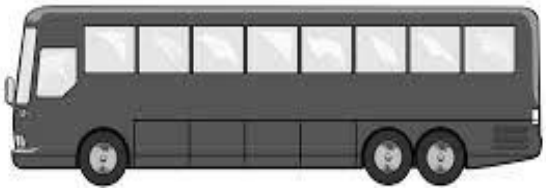

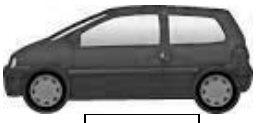

**13** Write 3500g in kg

**[1 mark]**

_____ kg

**14** Amy buys the following items.

**2 kg of apples** **1.25 kg of grapes**

**1.5 kg of potatoes** **0.5 kg of strawberries**

Her shopping bag can hold up to 5kg.

Will Amy need another bag?

Show how you decide.

**[3 marks]**

_____

_____

_____

**15** Look at the list.

42 mm 3 cm 1.4 m 135 cm

Which is the **longest** ?

**[1 mark]**

**16**

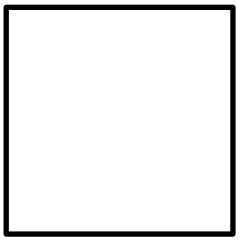

Measure the perimeter of the square in centimetres.

**[1 mark]**

cm

**17** Which of the following would you use to weigh an apple?

Tick (✓) your answer.

**[1 mark]**

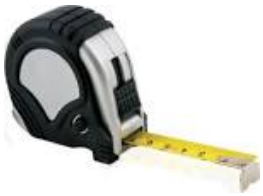

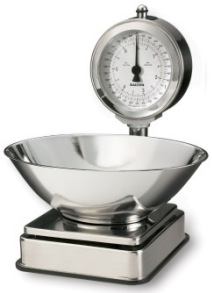

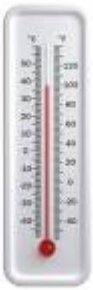

**18**

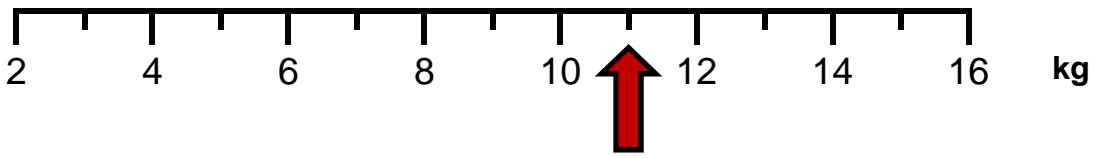

Write down the weight shown by the arrow.

**[1 mark]**

_____ kg

**19** Look at the temperatures.

Which is the **warmest** temperature?

Tick (✓) your answer

**[1 mark]**

| 1°C | –5°C | 3°C | –1°C |
|---|---|---|---|
| ☐ | ☐ | ☐ | ☐ |

**20**

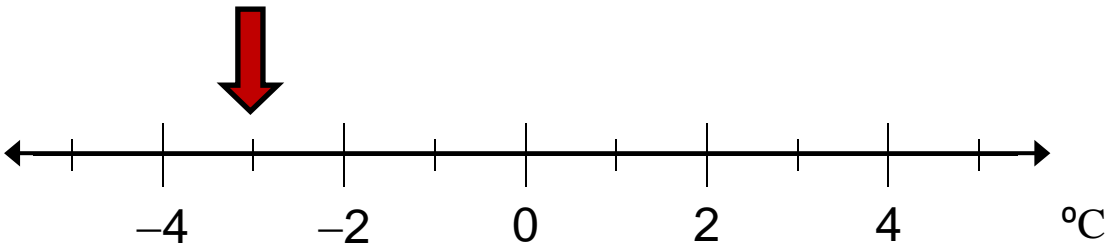

Write down the temperature shown on the scale.

**[1 mark]**

_____ °C

**END OF QUESTIONS**

**There are no questions printed on this page**

**DO NOT WRITE ON THIS PAGE**
**ANSWER IN THE SPACES PROVIDED**

Copyright © 2015 AQA and its licensors. All rights reserved.