A

AQA

Surname _____

Other Names _____

Centre Number _____

Candidate Number _____

Candidate Signature _____

I declare this is my own work.

GCSE
CHEMISTRY

F

Foundation Tier Paper 1

8462/1F

Thursday 14 May 2020 Morning

Time allowed: 1 hour 45 minutes

At the top of the page, write your surname and other names, your centre number, your candidate number and add your signature.

[Turn over]

JUN2084621F01

For this paper you must have:
- **a ruler**
- **a scientific calculator**
- **the periodic table (enclosed).**

INSTRUCTIONS

- **Use black ink or black ball-point pen.**
- **Pencil should only be used for drawing.**
- **Answer ALL questions in the spaces provided. Do not write on blank pages.**
- **If you need extra space for your answer(s), use the lined pages at the end of this book. Write the question number against your answer(s).**
- **Do all rough work in this book. Cross through any work you do not want to be marked.**
- **In all calculations, show clearly how you work out your answer.**

INFORMATION

- **The maximum mark for this paper is 100.**
- **The marks for questions are shown in brackets.**
- **You are expected to use a calculator where appropriate.**
- **You are reminded of the need for good English and clear presentation in your answers.**

DO NOT TURN OVER UNTIL TOLD TO DO SO

0 1

This question is about the elements in Group 7 of the periodic table.

TABLE 1 shows the melting points and boiling points of some of the elements.

TABLE 1

Element	Melting point in °C	Boiling point in °C
Fluorine	–220	–188
Chlorine	–101	–35
Bromine	–7	59

0 1 . 1

What is the state of bromine at 100 °C?

Use TABLE 1. [1 mark]

Tick (✓) ONE box.

☐ **Gas**

☐ **Liquid**

☐ **Solid**

[Turn over]

REPEAT OF TABLE 1

Element	Melting point in °C	Boiling point in °C
Fluorine	–220	–188
Chlorine	–101	–35
Bromine	–7	59

0 1 . 2

What temperature does chlorine gas condense at to form a liquid?

Use TABLE 1. [1 mark]

Temperature = _____ °C

0 1 . 3

Complete the sentences. [2 marks]

Going down Group 7 the melting points

_____.

This is because the size of the molecules increases so the intermolecular forces

_____.

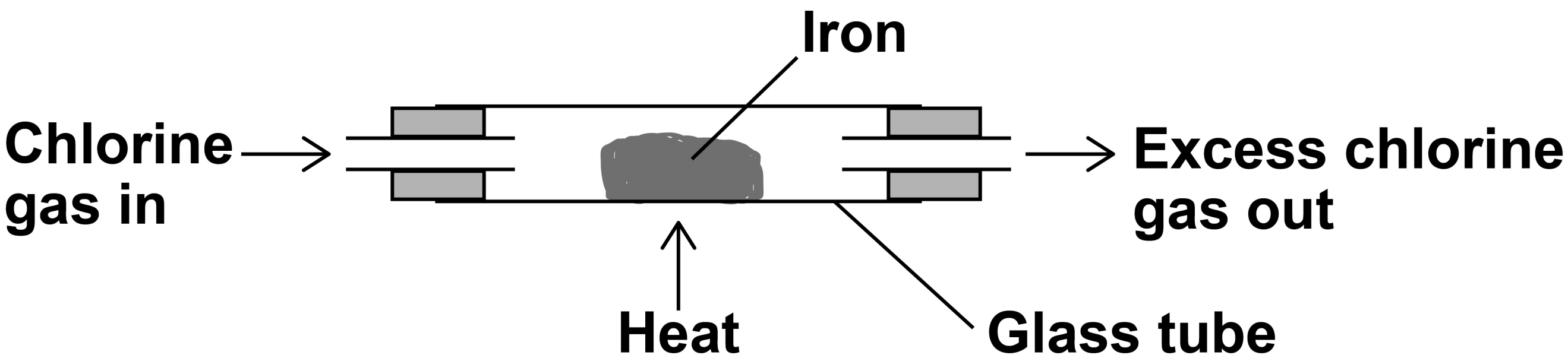

FIGURE 1

A teacher investigated the reaction of iron with chlorine.

FIGURE 1 shows the apparatus used.

0 1 . 4

Why did the teacher do the investigation in a fume cupboard? [1 mark]

Tick (✓) ONE box.

☐ **Chlorine gas is coloured.**

☐ **Chlorine gas is flammable.**

☐ **Chlorine gas is toxic.**

0 1 . 5

The word equation for the reaction is:

iron + chlorine ⟶ iron chloride

Iron chloride is a solid.

The teacher weighed the glass tube and contents:

- **before the reaction**
- **after the reaction.**

What happened to the mass of the glass tube and contents during the reaction?

Give ONE reason for your answer.
[2 marks]

The mass of the glass tube and contents

_____ .

Reason _____

_____

_____

[Turn over]

The teacher repeated the investigation with bromine gas and with iodine gas.

TABLE 2 shows the results.

TABLE 2

ELEMENT	OBSERVATION
Chlorine	Iron burns vigorously with an orange glow
Bromine	Iron burns with an orange glow
Iodine	Iron slowly turns darker

0 1 . 6

Fluorine is above chlorine in Group 7.

Predict what you would observe when fluorine gas reacts with iron.

Use TABLE 2. [1 mark]

_____

_____

_____

0 1 . 7

Balance the equation for the reaction between iron and bromine. [1 mark]

2 Fe + _____ Br_2 $\longrightarrow$ 2 $FeBr_3$

[Turn over]

0 1 . 8

Calculate the relative formula mass (M_r) of $FeBr_3$

Relative atomic masses (A_r):

Fe = 56 Br = 80 [2 marks]

Relative formula mass (M_r) =

11

BLANK PAGE

[Turn over]

0 2

This question is about models of the atom.

0 2 . 1

Atoms were first thought to be tiny spheres that could not be divided.

Which particle was discovered to change this model of the atom? [1 mark]

Tick (✓) ONE box.

- [ ] **Electron**
- [ ] **Neutron**
- [ ] **Proton**

0 2 . 2

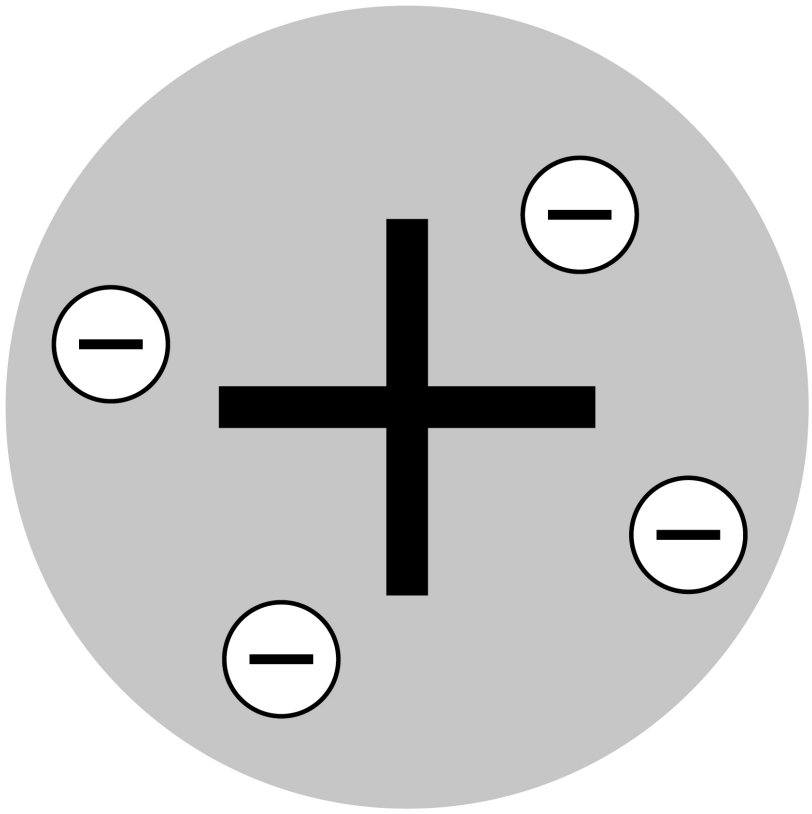

FIGURE 2

FIGURE 2 shows another model of the atom.

What is the name of this model of the atom? [1 mark]

[Turn over]

0 2 . 3

A scientist fired particles at gold atoms.

Some of these particles were scattered.

The results led to a different model of the atom.

Which type of particle was fired at the gold atoms? [1 mark]

Tick (✓) ONE box.

- [ ] **Alpha**
- [ ] **Electron**
- [ ] **Neutron**
- [ ] **Proton**

0 2 . 4

Which scientist first suggested that electrons orbit the nucleus at specific distances? [1 mark]

Tick (✓) ONE box.

- [ ] **Bohr**
- [ ] **Chadwick**
- [ ] **Mendeleev**

[Turn over]

0 2 . 5

The model of the atom used today has three subatomic particles:

- **electrons**
- **neutrons**
- **protons.**

Complete the sentences. [3 marks]

Atoms of the same element have the same atomic number because they have the same number of _____.

Atoms of the same element can have different mass numbers because they have different numbers of _____.

Atoms have no overall charge because they have the same number of _____ and _____.

[Turn over]

0 2 . 6

The radius of a nucleus is approximately 1×10^{-14} m

The radius of an atom is approximately 1×10^{-10} m

A teacher uses a ball of radius 1 cm to represent the nucleus.

What could represent the atom on the same scale? [1 mark]

Tick (✓) ONE box on the opposite page.

- [ ] A ball of radius 10 cm
- [ ] A sports arena of radius 100 m
- [ ] An island of radius 10 km
- [ ] A planet of radius 1000 km

8

[Turn over]

BLANK PAGE

0 3

This question is about chemical reactions and energy.

Hydrogen reacts with oxygen to produce water.

This reaction releases energy.

0 3 . 1

Complete the word equation for the reaction. [1 mark]

hydrogen + oxygen → _____

0 3 . 2

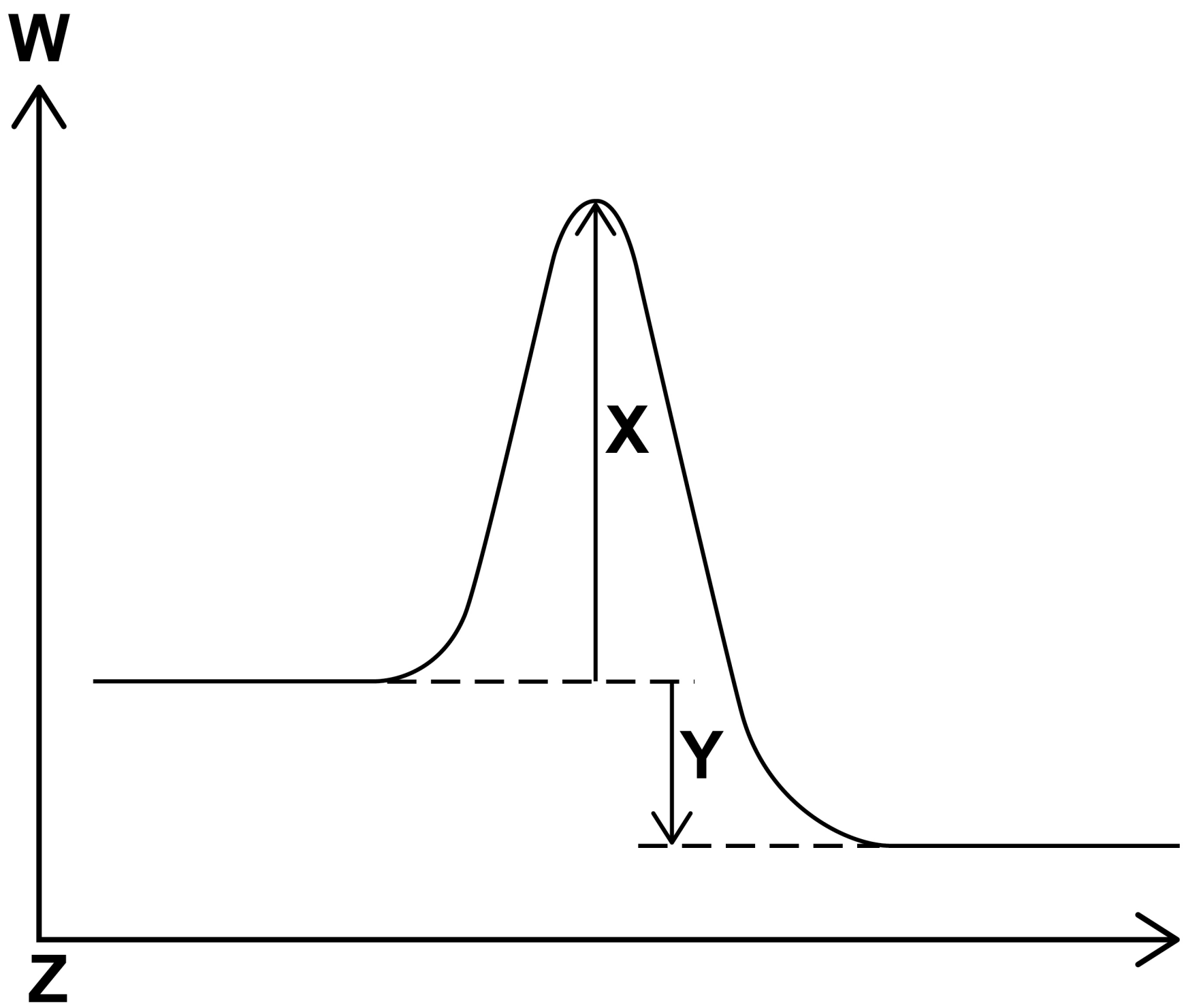

FIGURE 3

FIGURE 3 shows a reaction profile for the reaction between hydrogen and oxygen.

What do the labels W, X, Y and Z represent?

Choose answers from the list. [4 marks]

- **activation energy**
- **energy**
- **overall energy change**
- **products**
- **progress of reaction**
- **reactants**

W _____

X _____

Y _____

Z _____

[Turn over]

0 3 . 3

The reaction between hydrogen and oxygen is used in a hydrogen fuel cell.

What is the reason for using this reaction in a fuel cell? [1 mark]

Tick (✓) ONE box.

- [ ] **To produce a change of state**
- [ ] **To produce a potential difference**
- [ ] **To produce a temperature change**

BLANK PAGE

[Turn over]

0 3 . 4

A student investigated the voltage produced by a chemical cell.

The student used different metals as the electrodes in the cell.

The metals used were:

- **copper**
- **iron**
- **magnesium**

Which TWO metal electrodes would produce the greatest voltage when used in the chemical cell?

Give ONE reason for your answer.
[2 marks]

Metals _____ **and** _____

Reason _____

_____

_____

[Turn over]

8

0 4

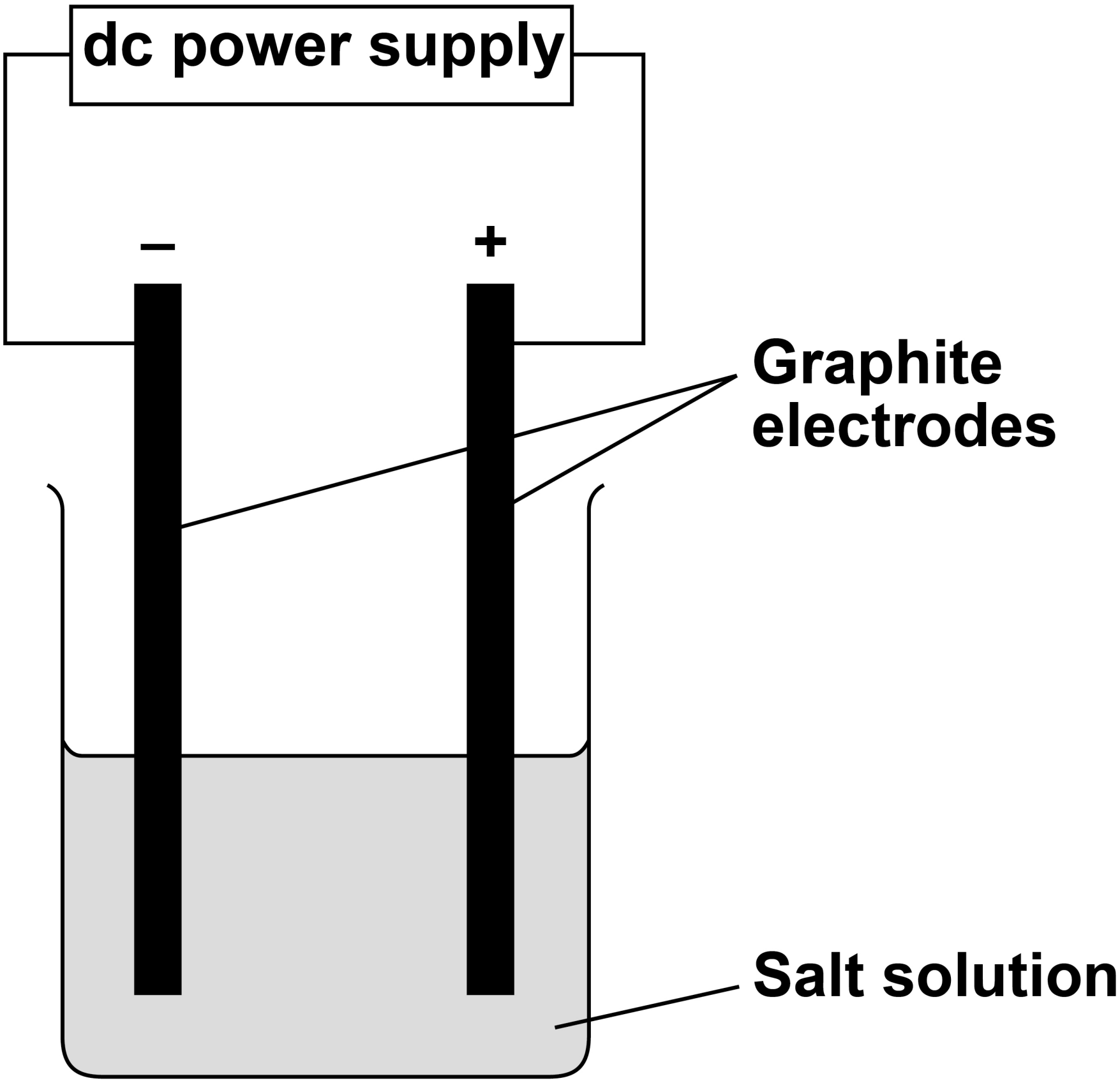

FIGURE 4

This question is about electrolysis.

A student investigated the hypothesis:

‘The electrolysis of a salt solution produces a metal at the negative electrode and a gas at the positive electrode.’

FIGURE 4, on the opposite page, shows the apparatus used.

[Turn over]

BLANK PAGE

0 4 . 1

What observation would be made at each electrode if the hypothesis is correct? [2 marks]

Observation if metal produced at the negative electrode _____

_____

_____

Observation if gas produced at the positive electrode _____

_____

_____

[Turn over]

TABLE 3 shows the student's results.

TABLE 3

Salt solution	Product at the negative electrode	Product at the positive electrode
Copper chloride	Copper	Chlorine
Potassium nitrate	Hydrogen	Oxygen
Silver nitrate	Silver	Oxygen

0 4 . 2

Which salt solution in TABLE 3 does NOT match the student's hypothesis?

Give ONE reason why. [2 marks]

Salt solution _____

_____

Reason _____

_____

_____

[Turn over]

BLANK PAGE

0 4 . 3

Give TWO reasons why graphite is used for the electrodes. [2 marks]

1 _____

_____

_____

2 _____

_____

_____

[Turn over]

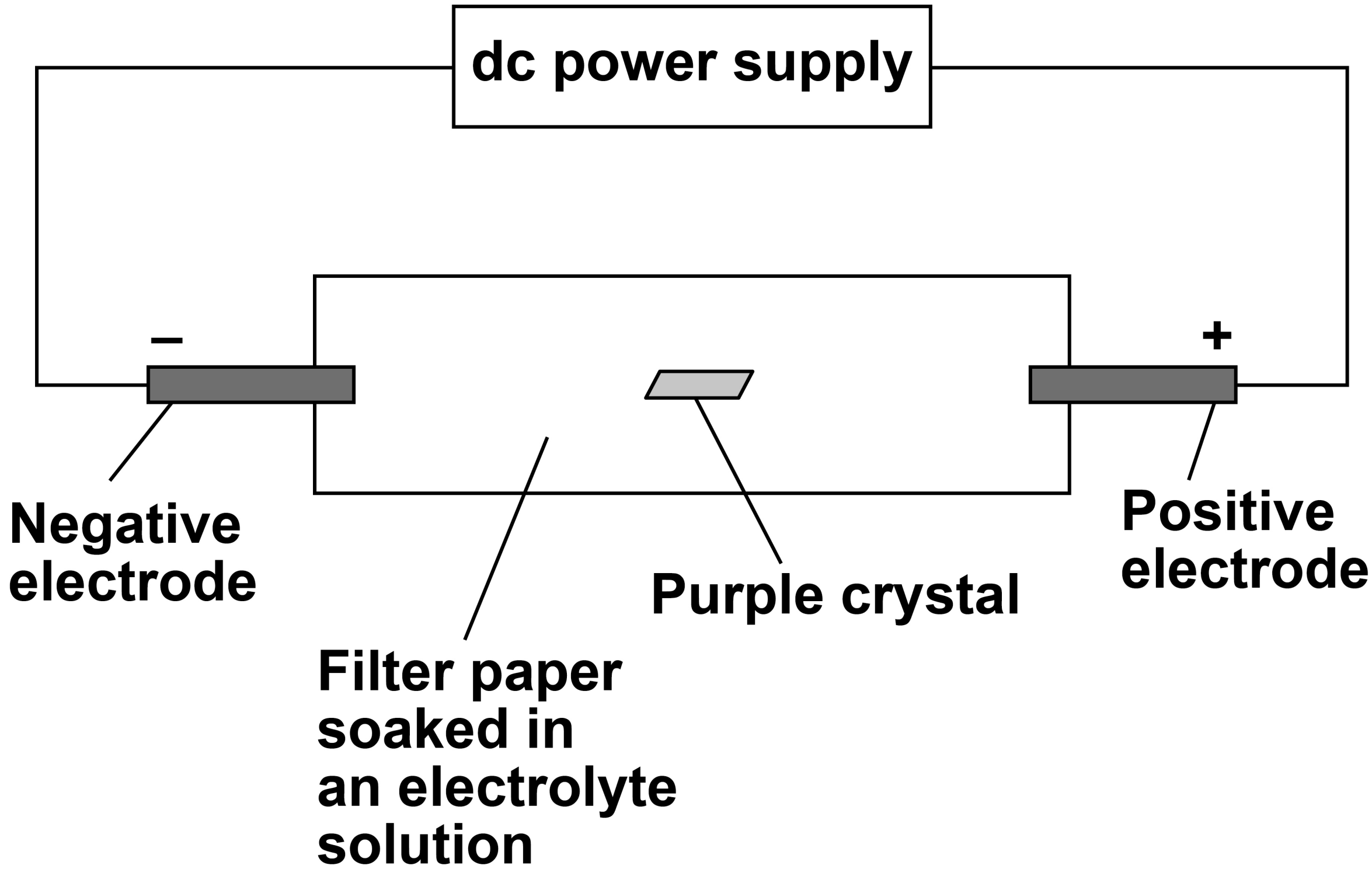

FIGURE 5

A different student investigated what happens during electrolysis.

FIGURE 5, on the opposite page, shows the apparatus.

[Turn over]

The purple crystal contained:

- colourless positive ions
- purple coloured negative ions.

The purple crystal dissolved in the electrolyte solution.

0 4 . 4

What happens to the purple coloured ions?

Give ONE reason for your answer. [2 marks]

Tick (✓) ONE box on the opposite page.

☐ The ions do not move.

☐ The ions move towards the negative electrode.

☐ The ions move towards the positive electrode.

Reason _____

_____

_____

[Turn over]

8

0 5

This question is about aluminium.

0 5 . 1

Aluminium is a metal.

On the opposite page, draw ONE line from each property of aluminium to the correct reason for that property.
[2 marks]

PROPERTY	REASON
	Aluminium has delocalised electrons
Conducts electricity	Aluminium has layers of atoms which can slide
	Aluminium has strong metallic bonds
High melting point	Aluminium has weak intermolecular forces
	Aluminium has a random arrangement of atoms

0 5 . 2

Aluminium can be used to make alloys.

What is meant by an 'alloy'? [1 mark]

Aluminium is extracted from bauxite.

Bauxite is a mixture which contains aluminium oxide.

0 5 . 3

Bauxite contains between 15% and 25% aluminium.

Aluminium oxide always contains 53% aluminium.

How does this show that bauxite is a mixture and NOT a compound? [1 mark]

0 5 . 4

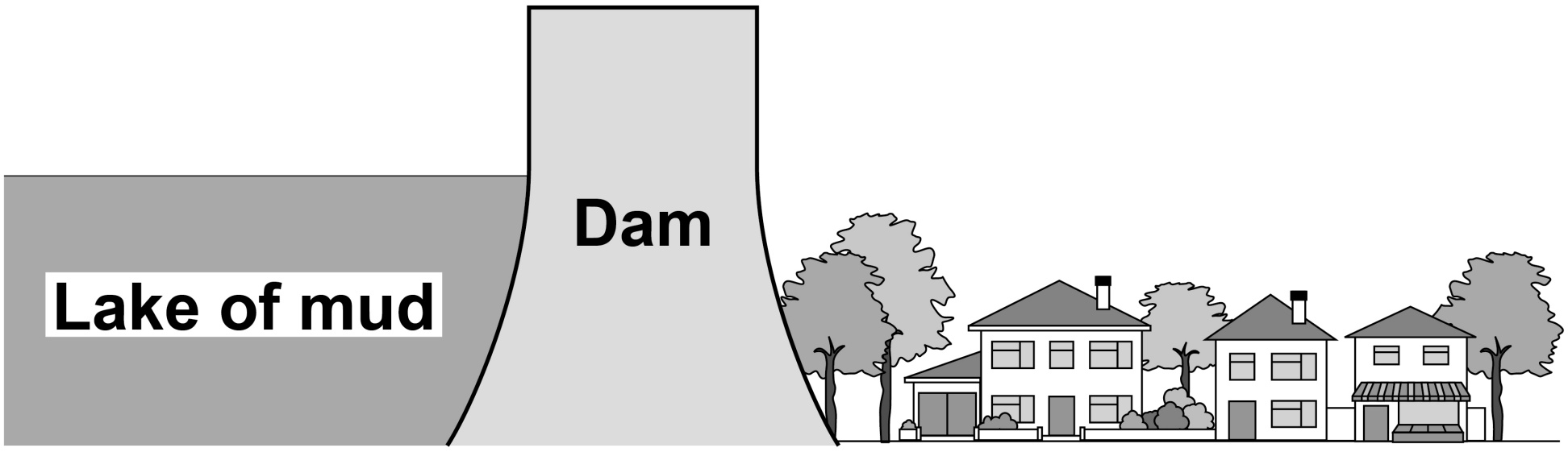

FIGURE 6

The waste material from the bauxite is stored in lakes of mud.

The lakes of mud are held in place by dams.

FIGURE 6 shows one of these lakes.

Suggest TWO possible problems with storing the waste material in lakes of mud. [2 marks]

1 _____

_____

2 _____

_____

_____

[Turn over]

Aluminium is extracted by electrolysis.

The aluminium oxide is mixed with cryolite and melted.

The mixture is then electrolysed.

0 5 . 5

The formula of cryolite is Na_3AlF_6

Give the total number of atoms in the formula. [1 mark]

Number of atoms = _____

0 5 . 6

What is the reason for adding cryolite to the aluminium oxide? [1 mark]

Tick (✓) ONE box.

- [ ] **To increase the amount of aluminium extracted**
- [ ] **To lower the melting point of the mixture**
- [ ] **To reduce the amount of aluminium oxide needed**

[Turn over]

0 5 . 7

Complete the sentences.

Choose answers from the list. [2 marks]

- **aluminium**
- **carbon**
- **fluorine**
- **oxygen**
- **sodium**

When the molten aluminium oxide and cryolite mixture is electrolysed the product at the positive electrode is

_____.

This product reacts with the positive electrode because the positive electrode is made of _____ .

0 5 . 8

A sample of bauxite contains 25% aluminium.

Calculate the maximum mass of aluminium that can be extracted from 300 000 kg of the sample of bauxite.

Give your answer in standard form.
[3 marks]

Maximum mass (in standard form) =

_____ kg

[Turn over]

13

0 6

This question is about citric acid.

FIGURE 7 represents one molecule of citric acid.

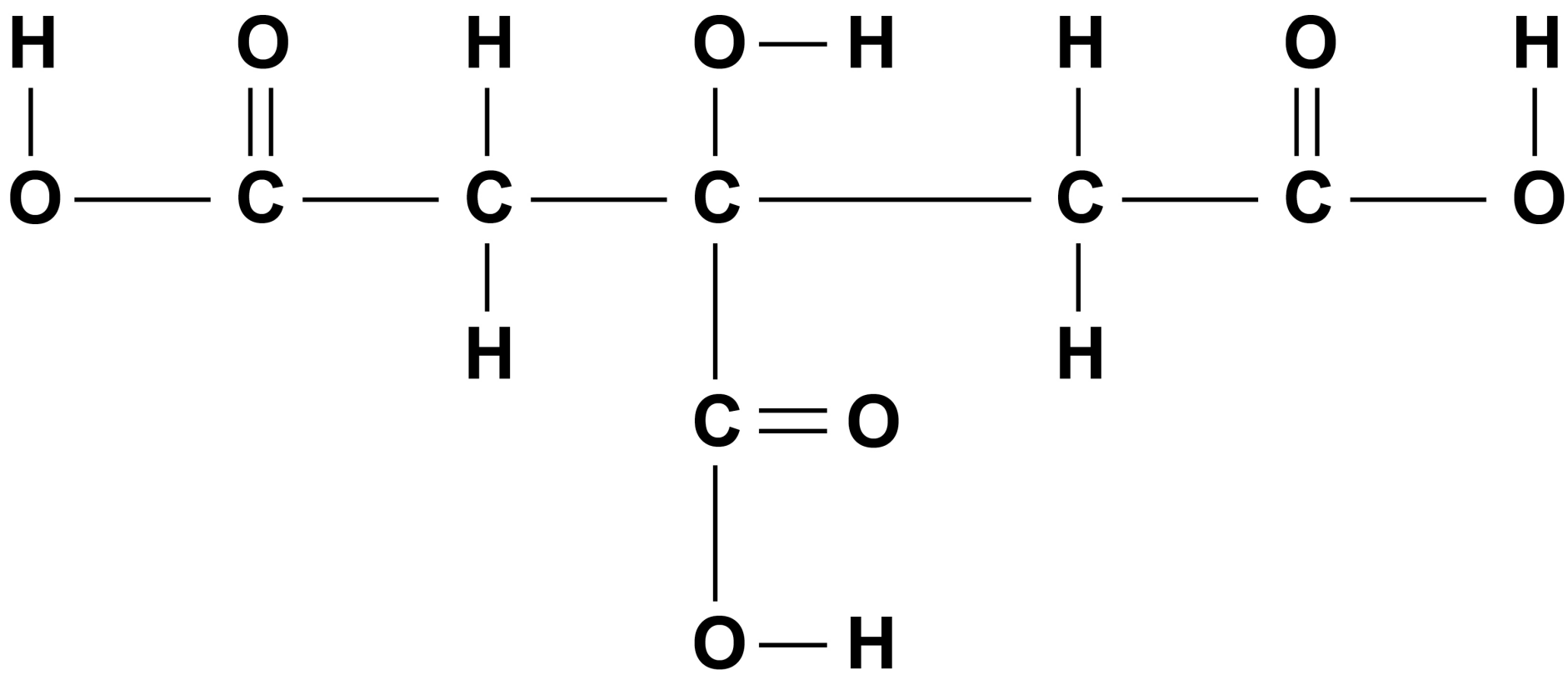

FIGURE 7

0 6 . 1

Complete the molecular formula of citric acid.

Use FIGURE 7. [1 mark]

C_6H _____ O _____

0 6 . 2

What type of bonding is shown in FIGURE 7? [1 mark]

Tick (✓) ONE box.

☐ **Covalent**

☐ **Ionic**

☐ **Metallic**

[Turn over]

0 6 . 3

FIGURE 8 shows two representations of one molecule of citric acid, A and B.

FIGURE 8

A

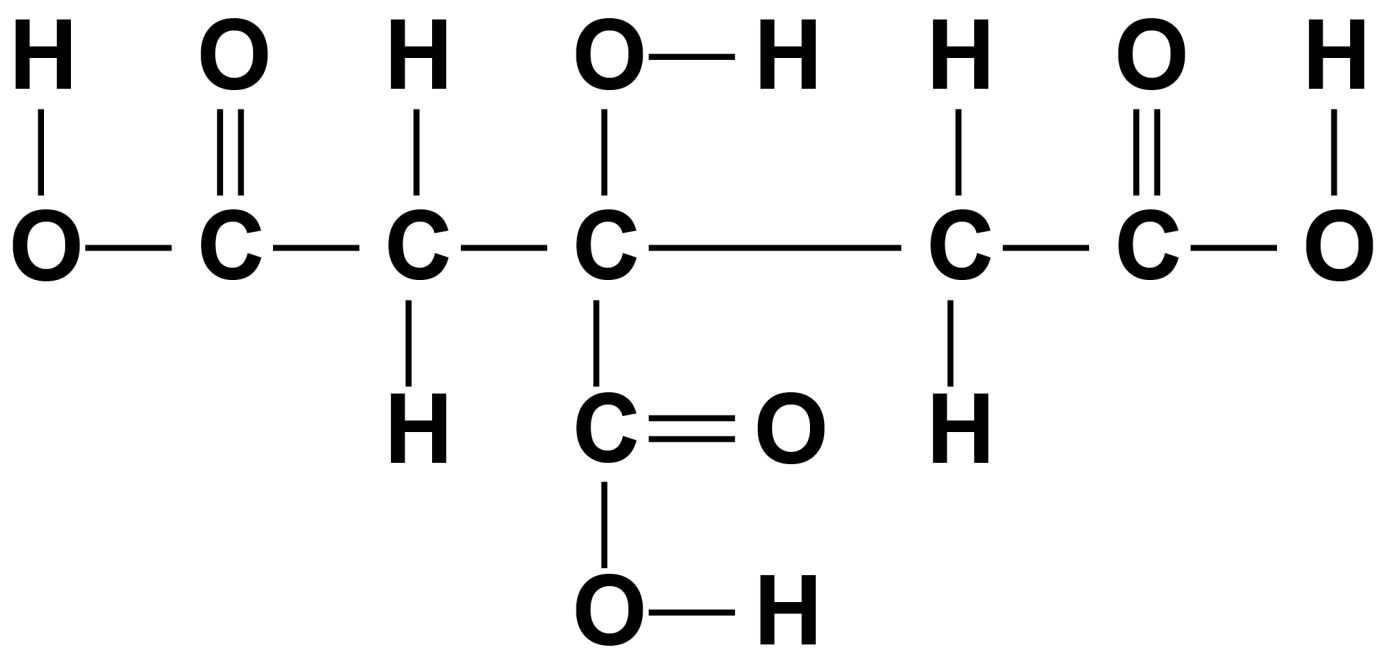

B

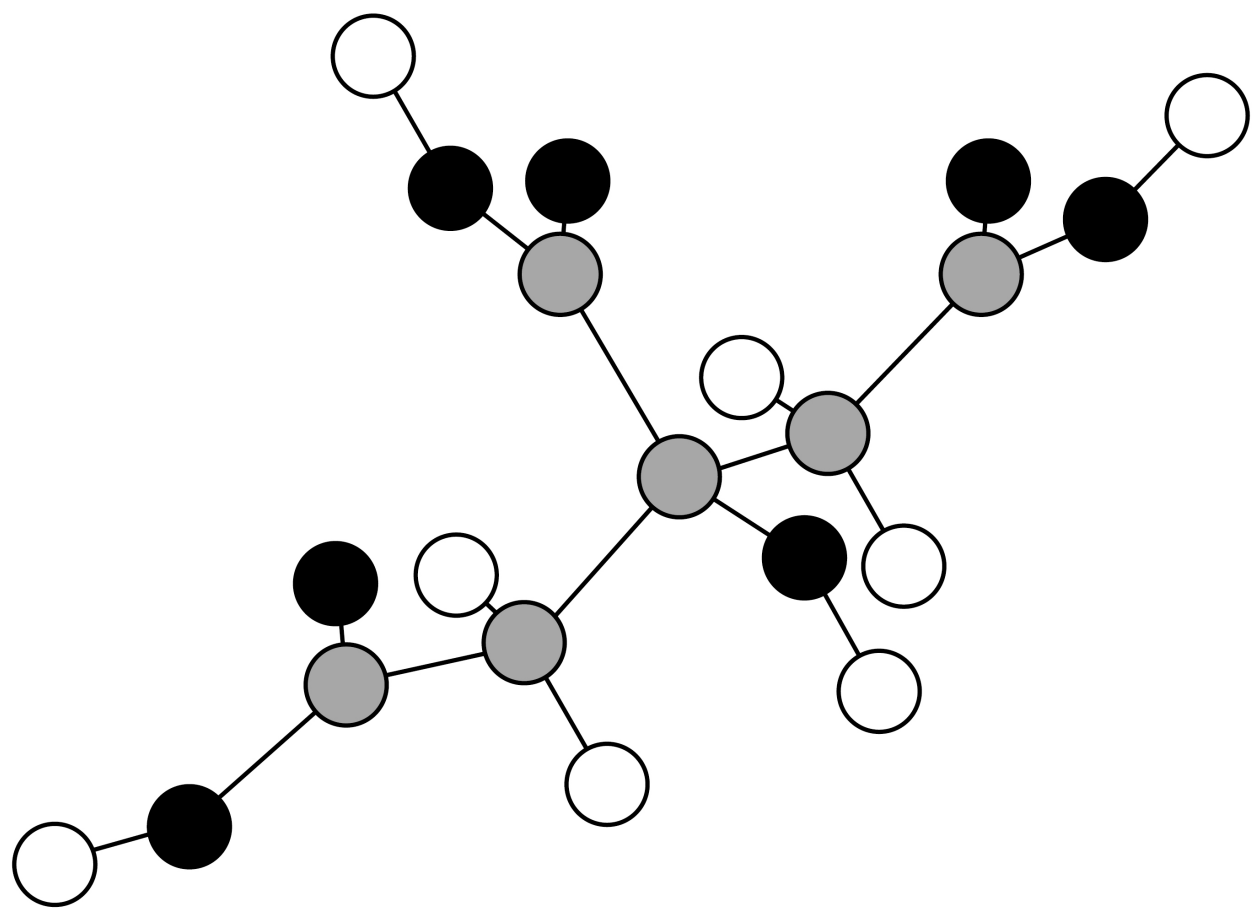

Give TWO advantages of representation A compared with representation B. [2 marks]

Advantages of A:

1 _____

_____

_____

2 _____

_____

_____

A student investigated the temperature change during the reaction between citric acid and sodium hydrogencarbonate solution.

Citric acid is a solid.

This is the method used.

1. **Pour 25 cm^3 of sodium hydrogencarbonate solution into a polystyrene cup.**
2. **Measure the temperature of the sodium hydrogencarbonate solution.**
3. **Add 0.25 g of citric acid to the cup.**
4. **Stir the solution.**
5. **Measure the temperature of the solution.**
6. **Repeat steps 3 to 5 until a total of 2.00 g of citric acid has been added.**

TABLE 4, on the opposite page shows some of the student's results.

TABLE 4

Mass of citric acid added in g	Temperature of solution in °C
0.00	22.6
0.25	22.2
0.50	21.8
0.75	21.4
1.00	21.0
1.25	20.6

0 6 . 4

How do the results in TABLE 4 show that the reaction is endothermic?
[1 mark]

_____

_____

_____

[Turn over]

0 6 . 5

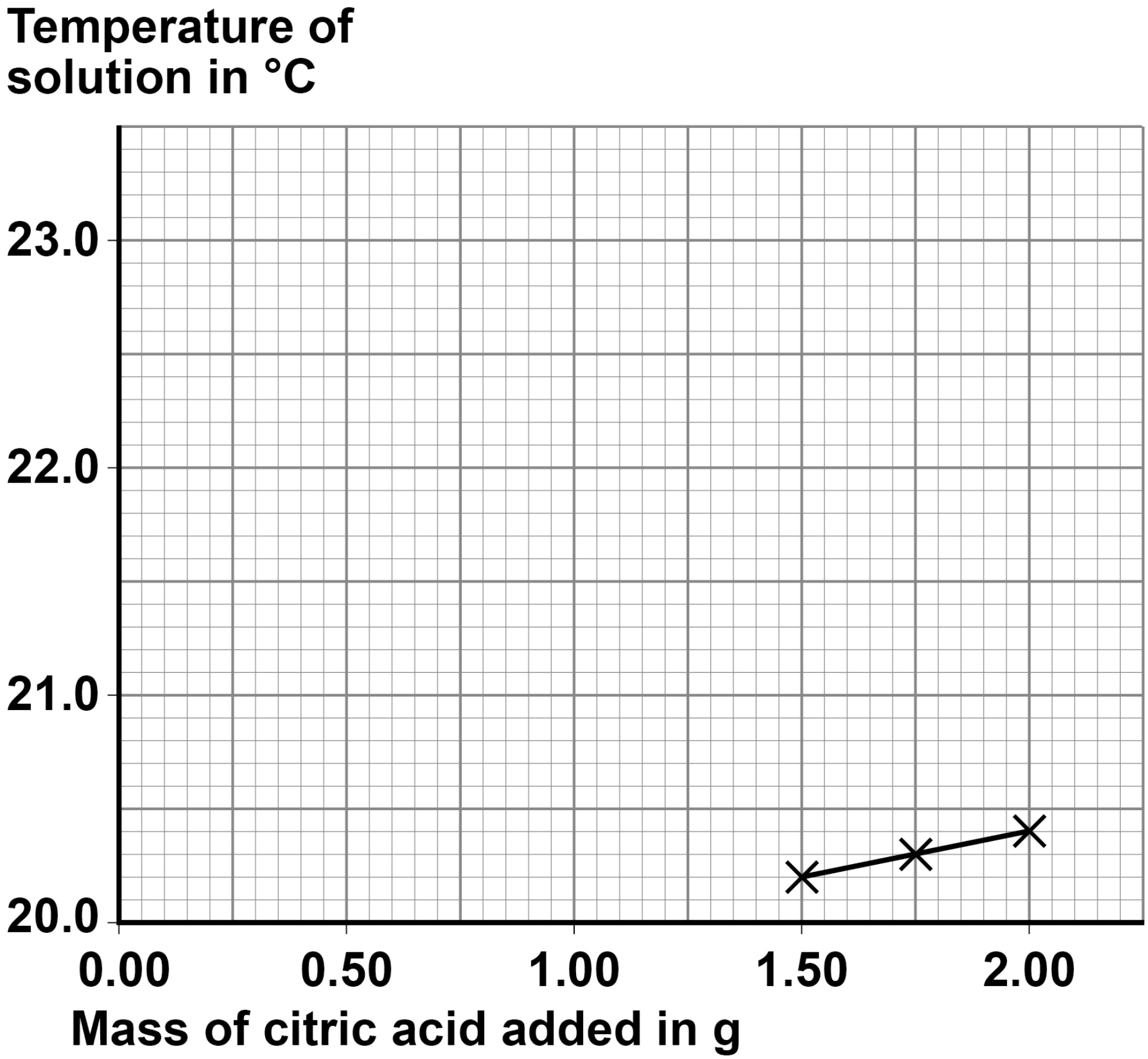

FIGURE 9

Three of the student's results are plotted on FIGURE 9, on the opposite page.

A line of best fit for these points is drawn.

Complete FIGURE 9.

You should:

- **plot the data from TABLE 4, on page 59, on FIGURE 9**
- **draw a line of best fit through the points you have plotted**
- **extend your line of best fit to meet the line of best fit already drawn on FIGURE 9.**

[4 marks]

[Turn over]

BLANK PAGE

0 6 . 6

Determine the overall temperature change for the reaction.

Use FIGURE 9, on page 61. [2 marks]

_____

_____

_____

Overall temperature change =

_____ **°C**

[Turn over]

0 6 . 7

What is the dependent variable in this investigation? [1 mark]

Tick (✓) ONE box.

- [ ] **Mass of citric acid**
- [ ] **Temperature of solution**
- [ ] **Volume of solution**

12

BLANK PAGE

[Turn over]

0 7

This question is about acids, bases and salts.

Zinc nitrate is a salt.

A student produces zinc nitrate using an acid and a base.

0 7 . 1

Which acid should the student use to produce zinc nitrate? [1 mark]

Tick (✓) ONE box.

- [ ] **Hydrochloric acid**
- [ ] **Nitric acid**
- [ ] **Sulfuric acid**

0 7 . 2

Which is a base the student could use to produce zinc nitrate? [1 mark]

Tick (✓) ONE box.

☐ **Zinc chloride**

☐ **Zinc oxide**

☐ **Zinc sulfate**

0 7 . 3

Name the salt with the formula $MgBr_2$ [1 mark]

_____

_____

A student investigated how pH changes during a titration.

This is the method used.

1. **Pour 25.0 cm^3 of hydrochloric acid into a beaker.**
2. **Measure the pH of the hydrochloric acid with a pH probe.**
3. **Add 1.0 cm^3 of sodium hydroxide solution from a burette.**
4. **Swirl the mixture.**
5. **Measure the pH of the mixture.**
6. **Repeat steps 3 to 5 until a total of 30.0 cm^3 of sodium hydroxide solution has been added.**

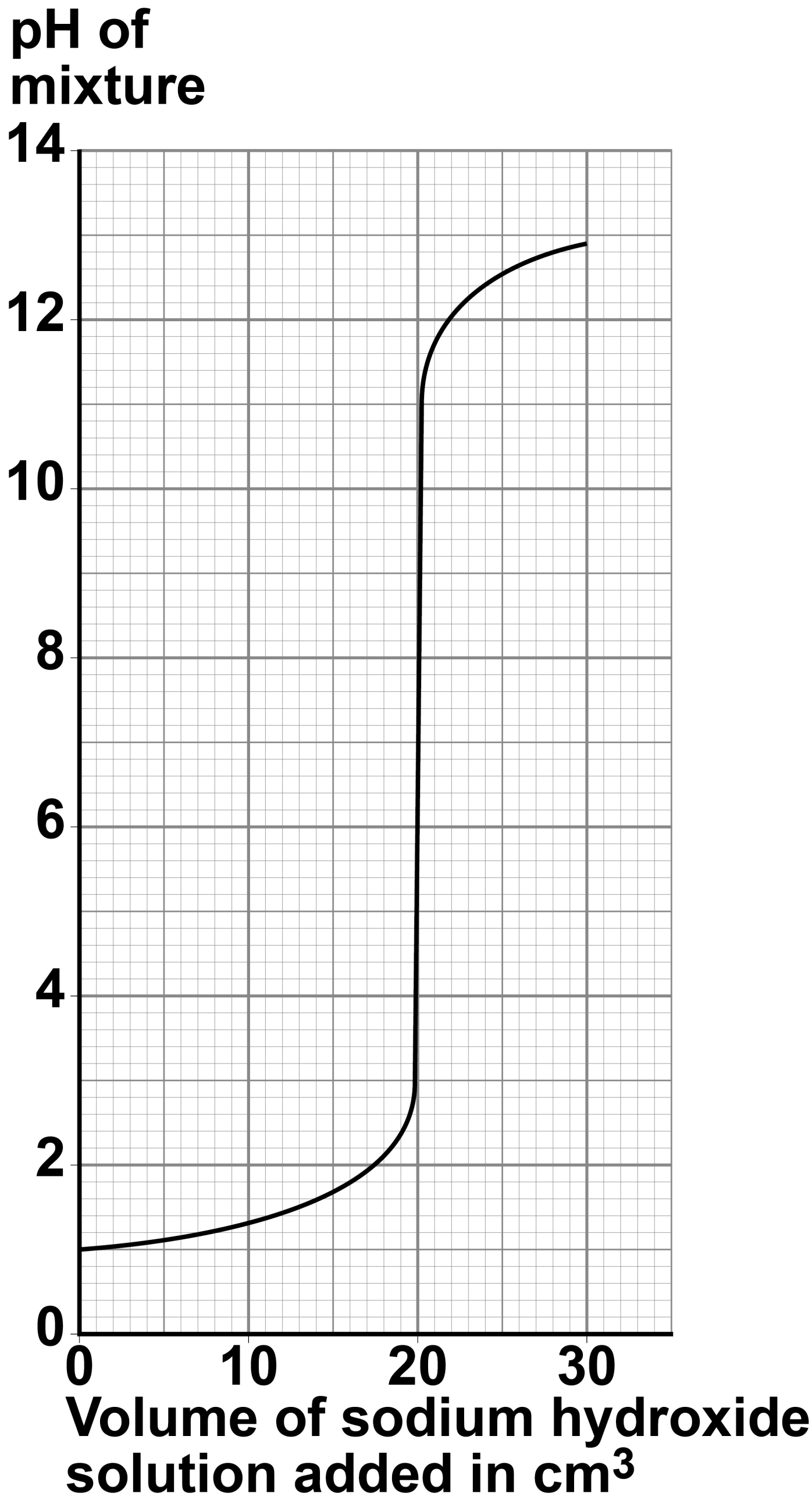

FIGURE 10

FIGURE 10, on page 70, shows the student's results.

BLANK PAGE

[Turn over]

pH of mixture
14
12
10
8
6
4
2
0
0
10
20
30
Volume of sodium hydroxide solution added in cm3

0 7 . 4

Describe how the pH of the mixture changes as sodium hydroxide solution is added to hydrochloric acid.

Use data from FIGURE 10, on the opposite page, in your answer.
[3 marks]

REPEAT OF FIGURE 10

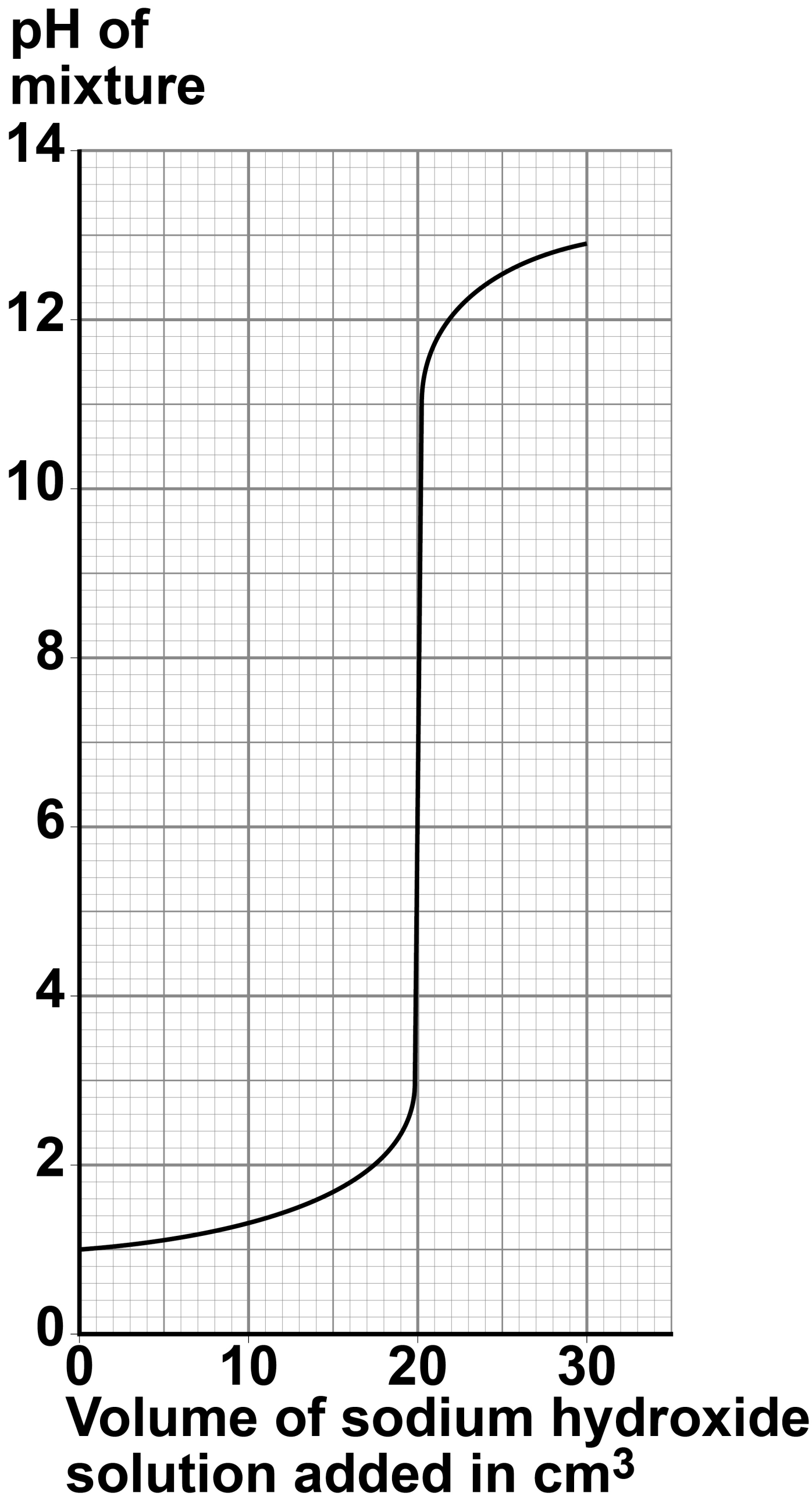

0 7 . 5

What volume of sodium hydroxide solution is needed to neutralise 25.0 cm^3 of hydrochloric acid?

Use FIGURE 10. [1 mark]

Volume = _____ cm^3

[Turn over]

0 7 . 6

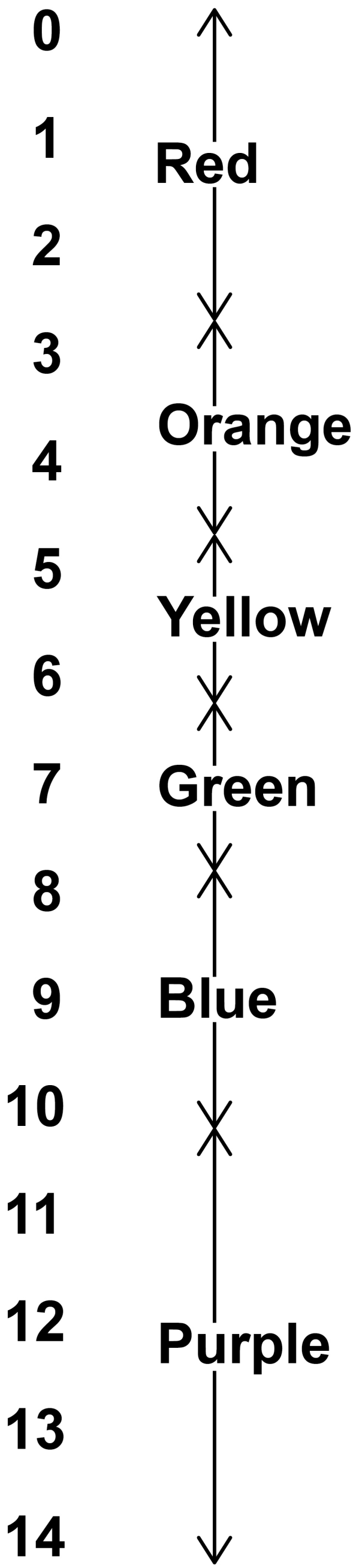

FIGURE 11

FIGURE 11, on the opposite page, shows the colour of universal indicator at different pH values.

The student could have used universal indicator instead of a pH probe.

Determine the colour of universal indicator when 10.0 cm^3 of sodium hydroxide solution has been added to 25.0 cm^3 of hydrochloric acid.

Use FIGURE 10 and FIGURE 11. [1 mark]

Colour = _____

[Turn over]

0 7 . 7

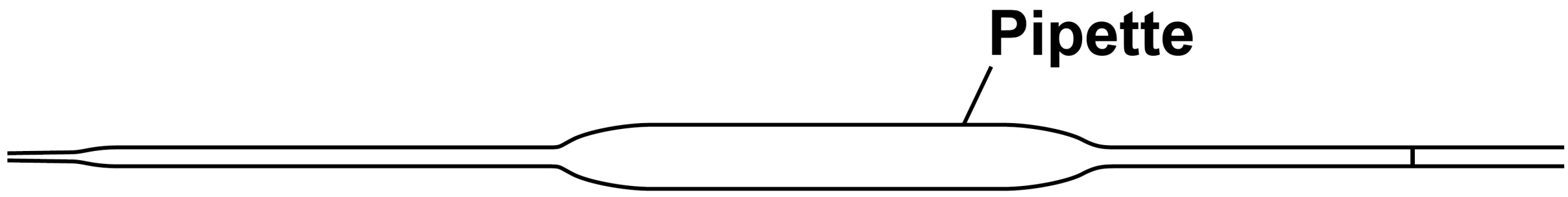

FIGURE 12

The student used a pipette to measure 25.0 cm^3 of hydrochloric acid.

FIGURE 12 shows a pipette.

The pipette is labelled 25.0 ± 0.06 cm^3

Calculate the percentage uncertainty in the volume measured using this pipette.

Use the equation:

$$\text{percentage uncertainty} = \frac{\text{uncertainty}}{\text{volume measured}} \times 100$$

[2 marks]

_____

_____

Percentage uncertainty = _____ %

[Turn over]

0 7 . 8

Give ONE advantage of using a pipette rather than using a measuring cylinder to measure the volume of hydrochloric acid.
[1 mark]

_____

_____

_____

11

0 8

This question is about structure and bonding.

0 8 . 1

Which TWO substances have intermolecular forces between particles? [2 marks]

Tick (✓) TWO boxes.

- [ ] **Diamond**
- [ ] **Magnesium**
- [ ] **Poly(ethene)**
- [ ] **Sodium chloride**
- [ ] **Water**

0 8 . 2

TABLE 5, on the opposite page, shows the structures of three compounds.

The diagrams are not drawn to scale.

TABLE 5

COMPOUND	STRUCTURE
Carbon dioxide	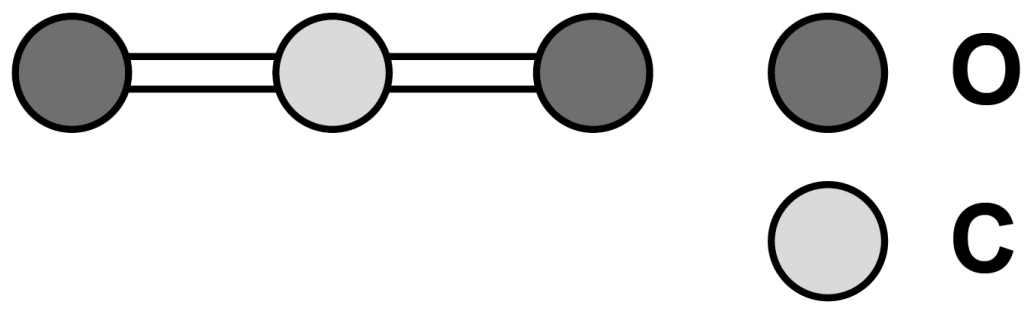
Magnesium oxide	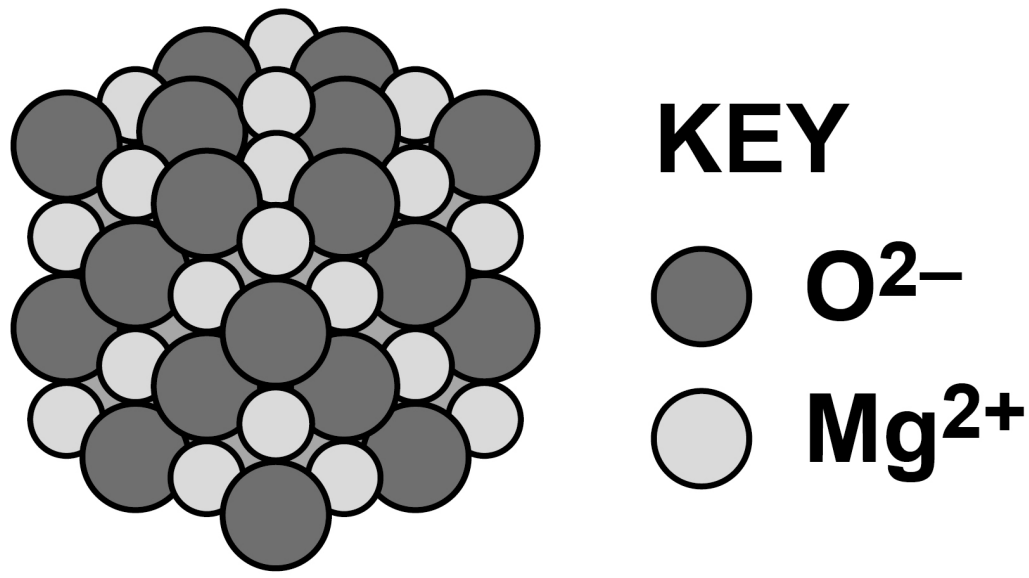
Silicon dioxide	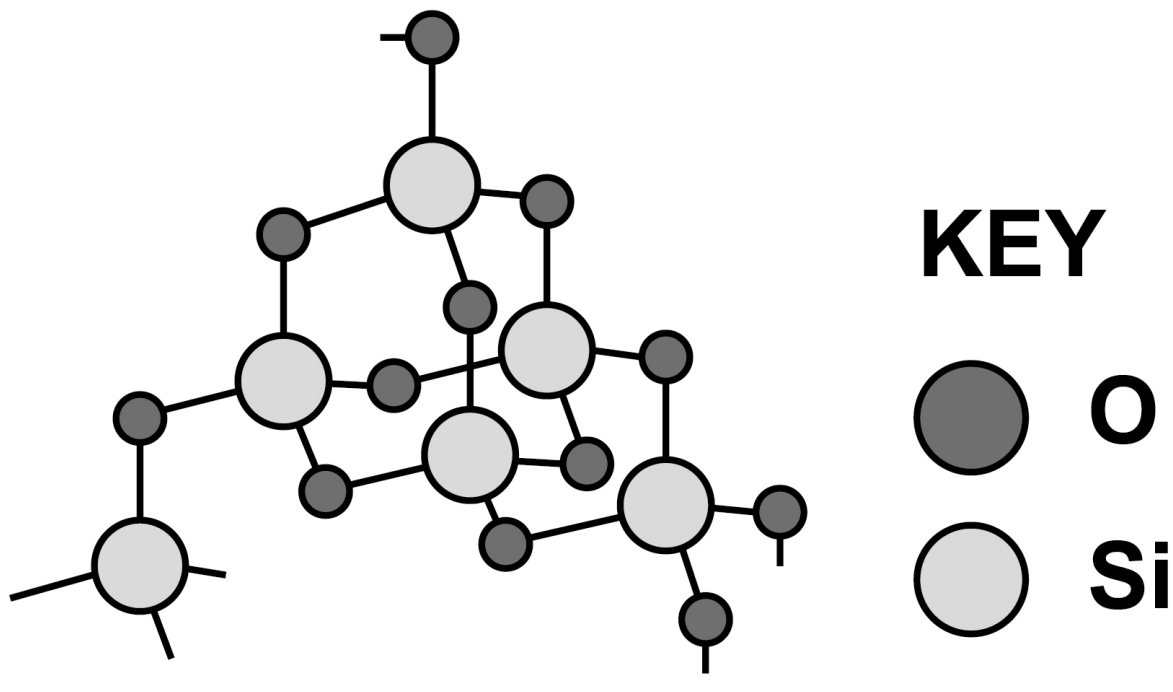

[Turn over]

BLANK PAGE

Compare the structure and bonding of the three compounds:

- **carbon dioxide**
- **magnesium oxide**
- **silicon dioxide.**

[6 marks]

8

0 9

This question is about metals and the reactivity series.

0 9 . 1

Which TWO statements are properties of most transition metals? [2 marks]

Tick (✓) TWO boxes.

- [ ] **They are soft metals.**
- [ ] **They form colourless compounds.**
- [ ] **They form ions with different charges.**
- [ ] **They have high melting points.**
- [ ] **They have low densities.**

0 9 . 2

A student added copper metal to colourless silver nitrate solution.

The student observed:

- **pale grey crystals forming**
- **the solution turning blue.**

Explain how these observations show that silver is less reactive than copper.
[3 marks]

[Turn over]

0 9 . 3

A student is given three metals, X, Y and Z to identify.

The metals are magnesium, iron and copper.

Plan an investigation to identify the three metals by comparing their reactions with dilute hydrochloric acid.

Your plan should give valid results.
[4 marks]

[Turn over]

0 9 . 4

Metal M has two isotopes.

TABLE 6 shows the mass numbers and percentage abundances of the isotopes.

TABLE 6

Mass number	Percentage abundance (%)
203	30
205	70

Calculate the relative atomic mass (A_r) of metal M.

Give your answer to 1 decimal place.
[2 marks]

Relative atomic mass (1 decimal place) =

11

1 0

This question is about silver iodide.

Silver iodide is produced in the reaction between silver nitrate solution and sodium iodide solution.

The equation for the reaction is:

$$AgNO_3(aq) + NaI(aq) \longrightarrow AgI(s) + NaNO_3(aq)$$

1 0 . 1

A student investigated the law of conservation of mass.

This is the method used.

1. **Pour silver nitrate solution into a beaker labelled A.**
2. **Pour sodium iodide solution into a beaker labelled B.**

3. Measure the masses of both beakers and their contents.
4. Pour the solution from beaker B into beaker A.
5. Measure the masses of both beakers and their contents again.

TABLE 7 shows the student's results.

TABLE 7

	Mass before mixing in g	Mass after mixing in g
Beaker A and contents	78.26	108.22
Beaker B and contents	78.50	48.54

[Turn over]

BLANK PAGE

Explain how the results demonstrate the law of conservation of mass.

You should use data from TABLE 7 in your answer. [2 marks]

1 0 . 2

Suggest how the student could separate the insoluble silver iodide from the mixture at the end of the reaction.
[1 mark]

_____

_____

_____

The student purified the separated silver iodide.

This is the method used.

1. **Rinse the silver iodide with distilled water.**
2. **Warm the silver iodide.**

1 0 . 3

Suggest ONE impurity that was removed by rinsing with water. [1 mark]

1 0 . 4

Suggest why the student warmed the silver iodide. [1 mark]

[Turn over]

10.5

Calculate the percentage atom economy for the production of silver iodide in this reaction.

The equation for the reaction is:

$$AgNO_3(aq) + NaI(aq) \longrightarrow AgI(s) + NaNO_3(aq)$$

Give your answer to 3 significant figures.

Relative formula masses (M_r):

$AgNO_3$ = 170 NaI = 150

AgI = 235 $NaNO_3$ = 85

[4 marks]

Percentage atom economy (3 significant figures) =

%

[Turn over]

1 0 . 6

Give ONE reason why reactions with a high atom economy are used in industry. [1 mark]

_____

_____

_____

END OF QUESTIONS

10

Additional page, if required.
Write the question numbers in the left-hand margin.

Additional page, if required.
Write the question numbers in the left-hand margin.

Additional page, if required.
Write the question numbers in the left-hand margin.

BLANK PAGE

For Examiner's Use	
Question	Mark
1	
2	
3	
4	
5	
6	
7	
8	
9	
10	
TOTAL	

Copyright information

For confidentiality purposes, all acknowledgements of third-party copyright material are published in a separate booklet. This booklet is published after each live examination series and is available for free download from www.aqa.org.uk.

Permission to reproduce all copyright material has been applied for. In some cases, efforts to contact copyright-holders may have been unsuccessful and AQA will be happy to rectify any omissions of acknowledgements. If you have any queries please contact the Copyright Team.

Copyright © 2020 AQA and its licensors. All rights reserved.