A

AQA

Surname _____

Other Names _____

Centre Number _____

Candidate Number _____

Candidate Signature _____

I declare this is my own work.

GCSE
COMBINED SCIENCE: SYNERGY

Foundation Tier Paper 1
Life and Environmental Sciences

F

8465/1F

Tuesday 12 May 2020 Afternoon

Time allowed: 1 hour 45 minutes

At the top of the page, write your surname and other names, your centre number, your candidate number and add your signature.

[Turn over]

JUN2084651F01

For this paper you must have:

- **a ruler**
- **a protractor**
- **a scientific calculator**
- **the periodic table (enclosed)**
- **the Physics Equations Sheet (enclosed).**

INSTRUCTIONS

- **Use black ink or black ball-point pen.**
- **Pencil should only be used for drawing.**
- **Answer ALL questions in the spaces provided. Do not write on blank pages.**
- **If you need extra space for your answer(s), use the lined pages at the end of this book. Write the question number against your answer(s).**

- **Do all rough work in this book. Cross through any work you do not want to be marked.**
- **In all calculations, show clearly how you work out your answer.**

INFORMATION

- **The maximum mark for this paper is 100.**
- **The marks for questions are shown in brackets.**
- **You are expected to use a calculator where appropriate.**
- **You are reminded of the need for good English and clear presentation in your answers.**

DO NOT TURN OVER UNTIL TOLD TO DO SO

0 1

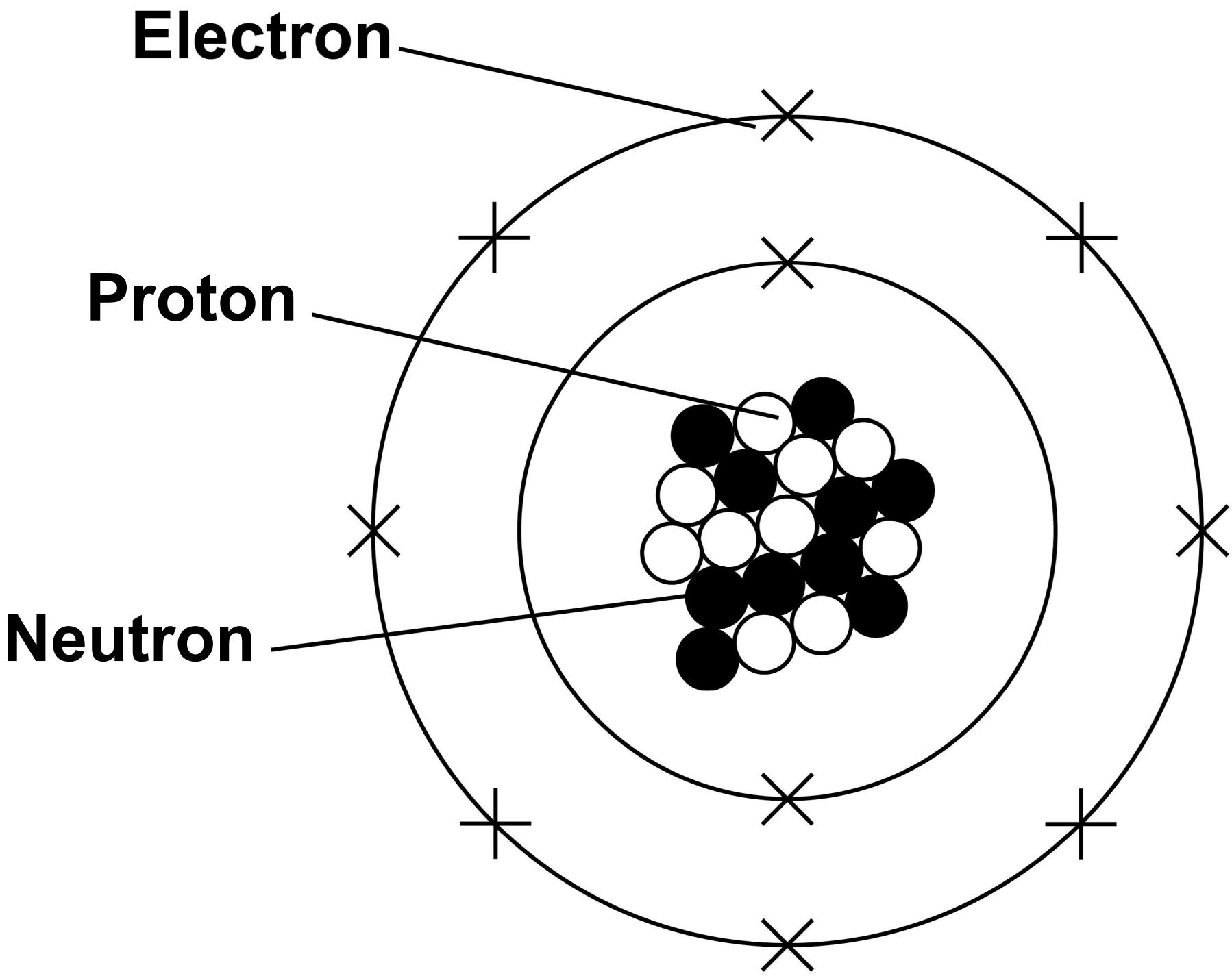

FIGURE 1

FIGURE 1 represents a neon atom.

0 1 . 1

What is the name of the centre of the atom? [1 mark]

Tick (✓) ONE box.

- [ ] **Energy level**
- [ ] **Isotope**
- [ ] **Nucleus**

[Turn over]

0 1 . 2

Which particle has a positive charge?
[1 mark]

Tick (✓) ONE box.

- [ ] **Electron**
- [ ] **Neutron**
- [ ] **Proton**

0 1 . 3

Which particle has the smallest mass?
[1 mark]

Tick (✓) ONE box.

☐ **Electron**

☐ **Neutron**

☐ **Proton**

[Turn over]

REPEAT OF FIGURE 1

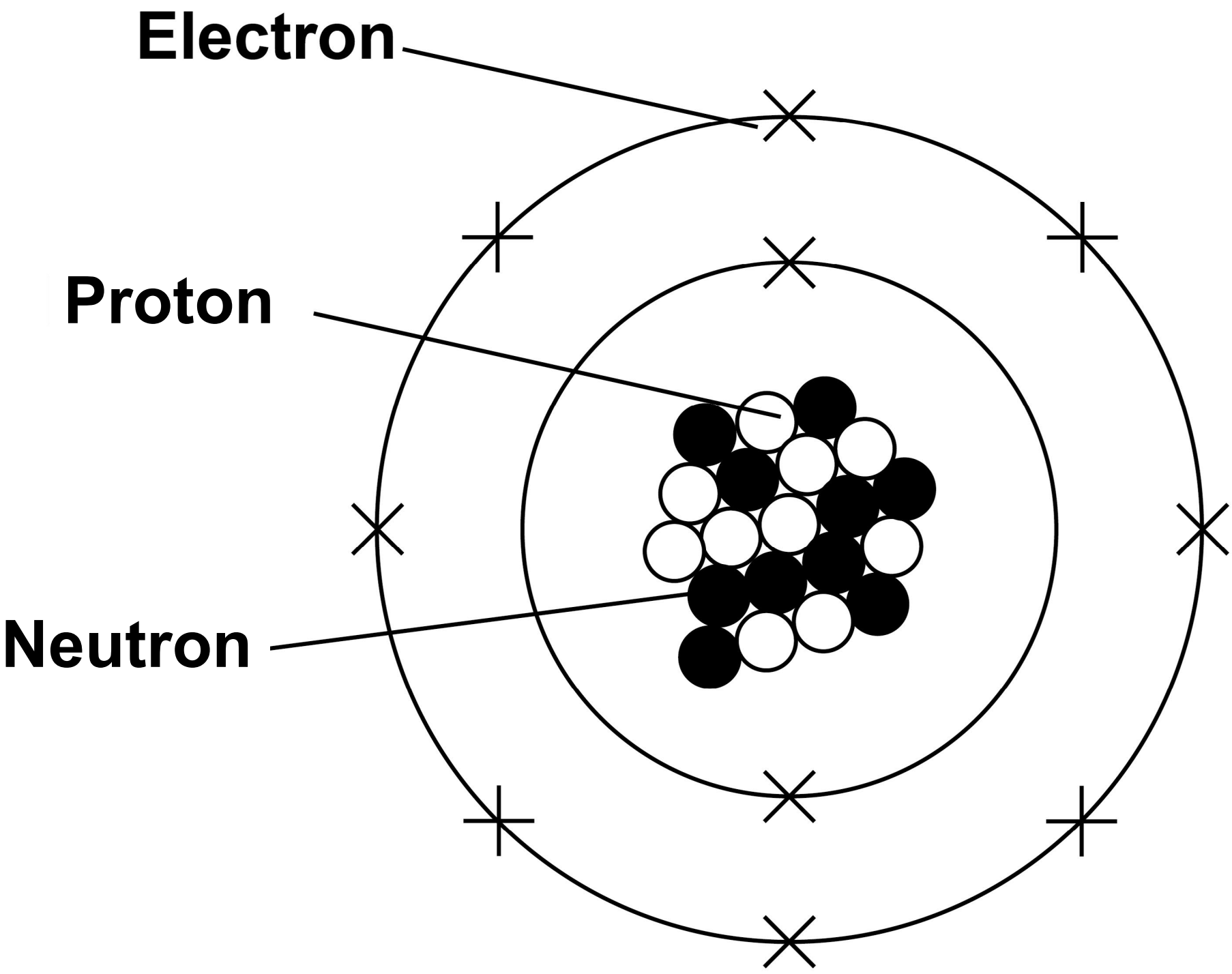

0 1 . 4

What is the electronic structure of neon?

Use FIGURE 1. [1 mark]

Tick (✓) ONE box.

- [ ] **2,8**
- [ ] **2,10**
- [ ] **2,8,20**
- [ ] **10,10,10**

[Turn over]

0 1 . 5

There are 18 particles of neon in every 1 000 000 particles of air.

Which equation shows how to calculate the percentage of neon particles in the air? [1 mark]

Tick (✓) ONE box.

☐ $\text{percentage} = \dfrac{18\ 000\ 000}{100} \times 100$

☐ $\text{percentage} = \dfrac{1\ 000\ 000}{18} \times 100$

☐ $\text{percentage} = \dfrac{18}{1\ 000\ 000} \times 100$

BLANK PAGE

[Turn over]

0 1 . 6

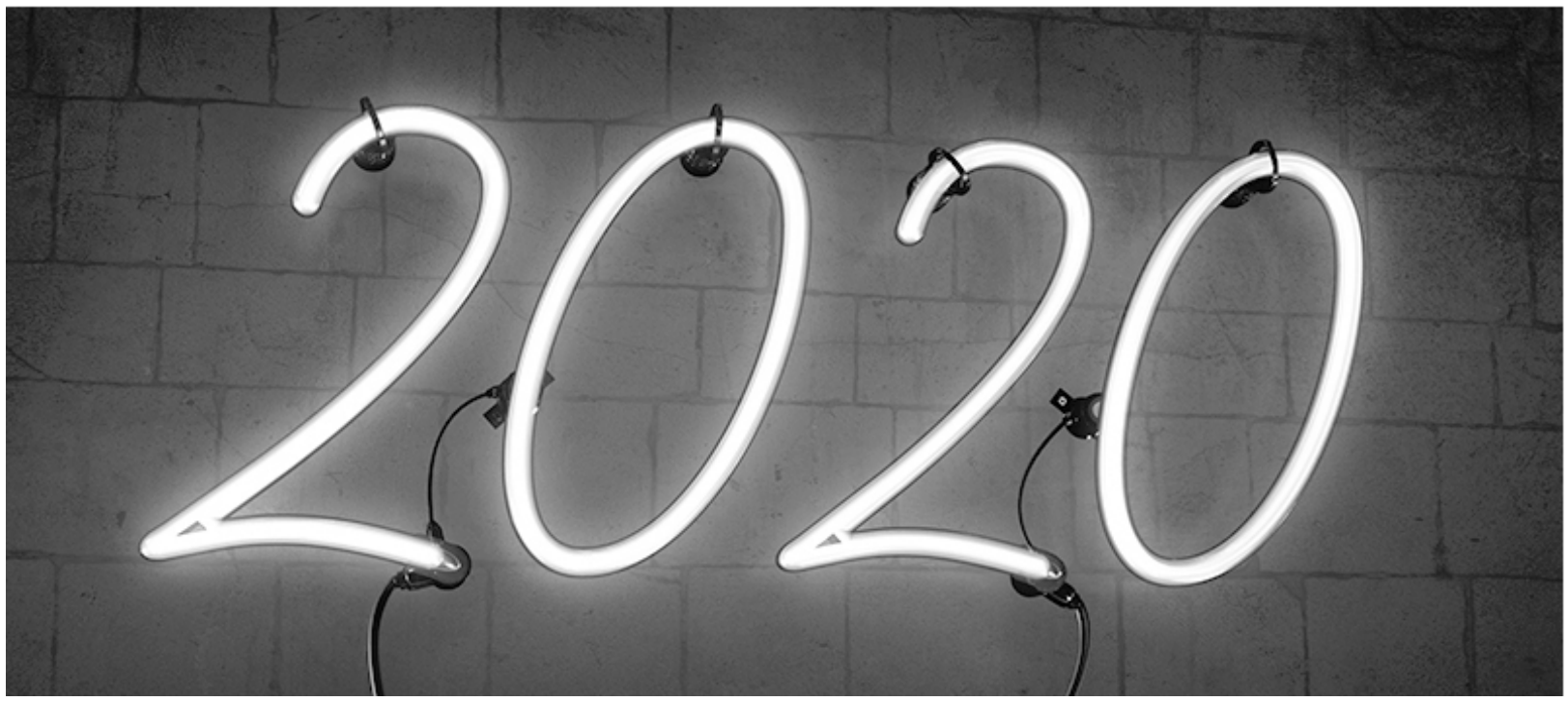

FIGURE 2

FIGURE 2 shows a sign containing neon. The sign is connected to an electrical supply.

The sign glows when the electrical supply is switched on.

What type of electromagnetic radiation is emitted by the neon atoms when the sign is switched on? [1 mark]

Tick (✓) ONE box.

- [ ] **Gamma rays**
- [ ] **Microwaves**
- [ ] **Radio waves**
- [ ] **Visible light**

[Turn over]

0 1 . 7

Some elements emit ultraviolet (UV) radiation when electricity is supplied.

Sun tanning beds emit UV radiation.

Give TWO health risks of exposure to UV radiation. [2 marks]

1 _____

_____

_____

2 _____

_____

_____

8

BLANK PAGE

[Turn over]

0 2

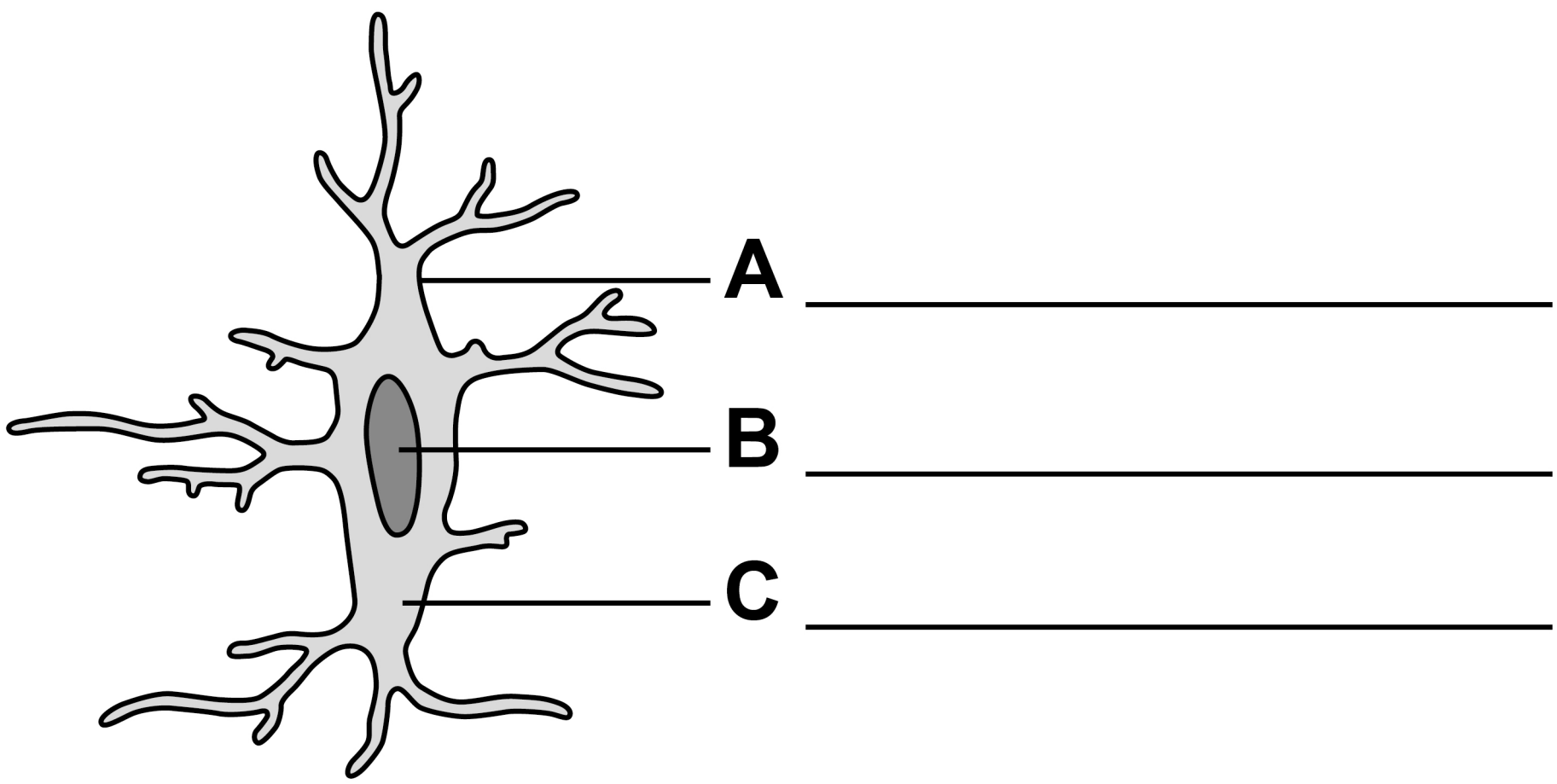

FIGURE 3

FIGURE 3 shows a human bone cell.

0 2 . 1

Label the cell structures A, B and C on FIGURE 3. [3 marks]

0 2 . 2

Which structure in the cell contains DNA?
[1 mark]

Tick (✓) ONE box.

☐ **A**

☐ **B**

☐ **C**

[Turn over]

0 2 . 3

A student used a microscope to view a cell.

The length of the image of the cell was 40 mm

The real length of the cell was 0.25 mm

Calculate the magnification of the image.

Use the equation:

$$\text{magnification} = \frac{\text{length of image}}{\text{length of real object}}$$

[2 marks]

Magnification = × _____

0 2 . 4

Root hair cells are found on the roots of plants.

Root hair cells do NOT photosynthesise.

Give ONE structure found in a leaf cell, but NOT in a root hair cell. [1 mark]

_____

_____

[Turn over]

0 2 . 5

Which TWO structures are found in plant cells but NOT in animal cells? [2 marks]

Tick (✓) TWO boxes.

- [ ] **Cell wall**
- [ ] **Mitochondria**
- [ ] **Permanent vacuole**
- [ ] **Plasmid**
- [ ] **Ribosome**

9

0 3

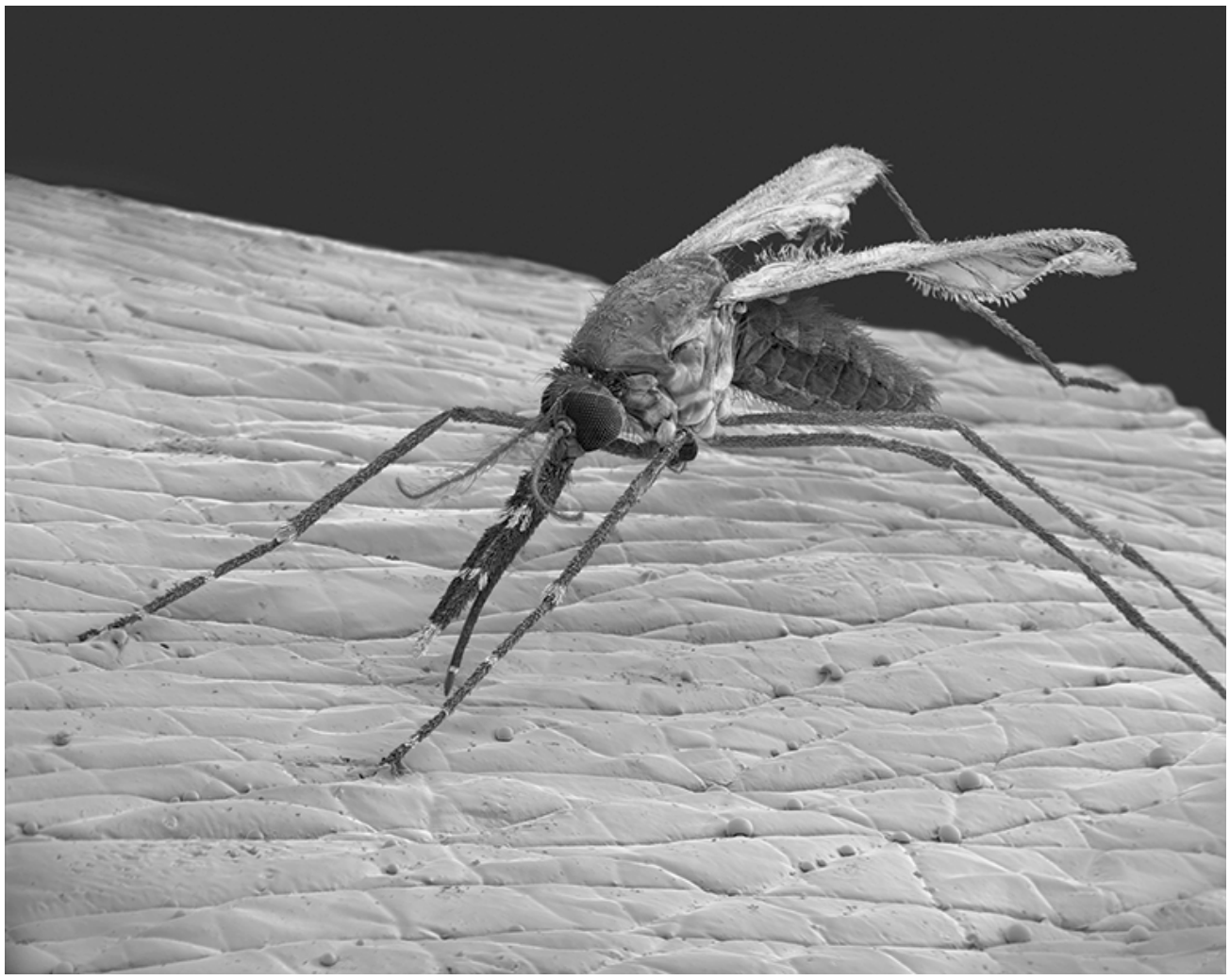

FIGURE 4

FIGURE 4 shows a mosquito on human skin.

Malaria is a communicable disease.

Mosquitos can transmit malaria when they bite.

[Turn over]

0 3 . 1

What is a communicable disease?
[1 mark]

Tick (✓) ONE box.

- [ ] **A disease caused by a faulty allele**
- [ ] **A disease caused by a pathogen**
- [ ] **A disease caused by obesity**

0 3 . 2

Humans have adaptations to defend the body against pathogens.

Draw ONE line from each body part to the adaptation that defends against pathogens. [3 marks]

BODY PART	ADAPTATION
	Has a large surface area
Skin	Is a physical barrier
Stomach	Produces acid to kill pathogens
Trachea	Secretes mucus to trap pathogens

0 3 . 3

What type of chemical is used to kill mosquitos? [1 mark]

Tick (✓) ONE box.

- [ ] **Fungicide**
- [ ] **Herbicide**
- [ ] **Pesticide**

Scientists are trying to reduce the number of people developing malaria by using genetically modified (GM) mosquitos.

0 3 . 4

Mosquitos have 6 chromosomes in each normal body cell.

How many chromosomes are in each egg cell from a mosquito? [1 mark]

Tick (✓) ONE box.

☐ 3

☐ 6

☐ 9

☐ 12

[Turn over]

0 3 . 5

Which statement describes genetic modification? [1 mark]

Tick (✓) ONE box.

- [ ] **A species evolving in two different areas**
- [ ] **Genes from one organism being transferred to another organism**
- [ ] **Male gametes and female gametes fusing during fertilisation**

0 3 . 6

GM mosquitos can be produced in large numbers in laboratories.

These GM mosquitos can be released to reduce the population of wild mosquitos.

What is ONE advantage of using GM technology to reduce the population of wild mosquitos? [1 mark]

Tick (✓) ONE box.

- [ ] **Decreases the use of chemicals to kill mosquitos**
- [ ] **Genes may spread to other insects**
- [ ] **Has unknown impacts on the mosquito food web**
- [ ] **The high cost of GM technology**

[Turn over]

8

0 4

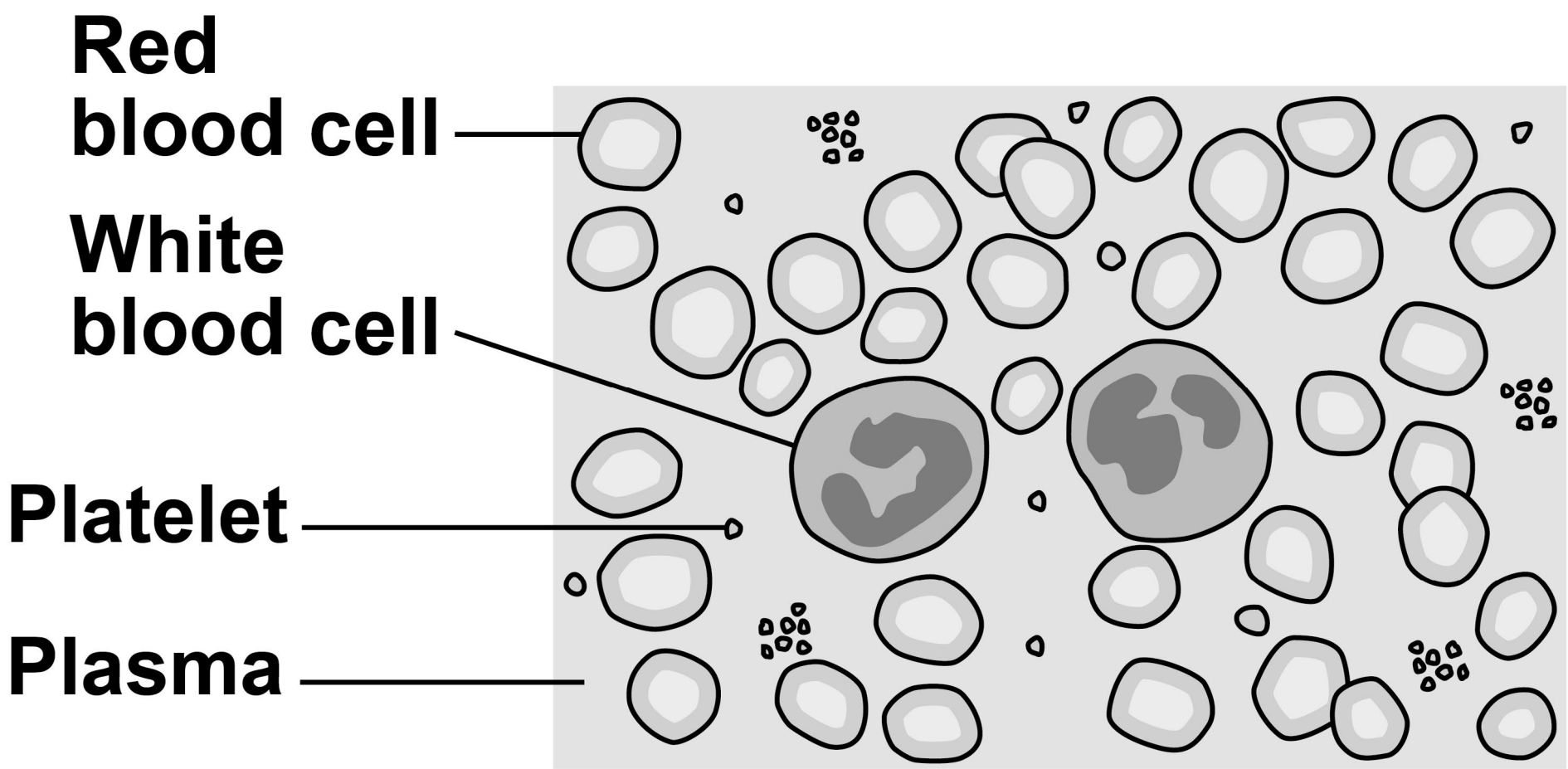

FIGURE 5

FIGURE 5 shows a diagram of blood.

0 4 . 1

Cells in the blood are specialised to have particular functions.

What process produces specialised cells? [1 mark]

Tick (✓) ONE box.

☐ **Classification**

☐ **Differentiation**

☐ **Fertilisation**

[Turn over]

0 4 . 2

Draw ONE line from each blood component to a function of the component. [3 marks]

BLOOD COMPONENT	FUNCTION
	Carries nitrogen
Platelet	Carries oxygen
Red blood cell	Defends against infection
White blood cell	Helps blood to clot

0 4 . 3

Some blood cells carry out phagocytosis.

What is phagocytosis? [1 mark]

Tick (✓) ONE box.

- [ ] **Engulfing pathogens**
- [ ] **Producing antibodies**
- [ ] **Releasing antitoxins**

[Turn over]

Cystic fibrosis is an inherited condition.

The allele for NOT having cystic fibrosis is dominant, R.

The recessive allele is r.

0 4 . 4

What term describes the genotype Rr? [1 mark]

Tick (✓) ONE box.

- [ ] **Genome**
- [ ] **Heterozygous**
- [ ] **Variation**

0 4 . 5

Having symptoms of cystic fibrosis is a person's phenotype.

What does the term 'phenotype' mean? [1 mark]

Tick (✓) ONE box.

- [ ] **All the genetic material of an organism**
- [ ] **The observable characteristics of an organism**
- [ ] **The effect of only the environment on an organism**

[Turn over]

0 4 . 6

Two people are planning to have a child.

Complete FIGURE 6 to show the possible genotypes of the child. [2 marks]

FIGURE 6

		MOTHER	
		R	r
FATHER	R		
	r	R r	r r

0 4 . 7

Draw a ring around ONE of the offspring in FIGURE 6 that would have cystic fibrosis. [1 mark]

0 4 . 8

What is the percentage chance of the child having cystic fibrosis? [1 mark]

Tick (✓) ONE box.

- [ ] **25%**
- [ ] **50%**
- [ ] **75%**
- [ ] **100%**

[Turn over]

0 4 . 9

New drugs are being developed to treat the symptoms of cystic fibrosis.

Trials of new drugs are needed to work out the correct dose of the drug to use.

Give ONE other reason why drugs are trialled before they are used by patients.

Do NOT refer to dosage in your answer.
[1 mark]

_____

_____

_____

12

BLANK PAGE

[Turn over]

0 5

TABLE 1 shows the concentration of some substances outside a cell and inside a cell.

TABLE 1

	Concentration in arbitrary units	
Substance	**Outside the cell**	**Inside the cell**
Chloride ions	**116**	**4**
Potassium ions	**4**	**120**
Sodium ions	**145**	**12**

0 5 . 1

Complete the sentences.

Choose answers from the list below.

Use information from TABLE 1. [2 marks]

- **active transport**
- **diffusion**
- **osmosis**

Chloride ions move into the cell by

_____ .

Potassium ions move into the cell by

_____ .

[Turn over]

REPEAT OF TABLE 1

	Concentration in arbitrary units	
Substance	**Outside the cell**	**Inside the cell**
Chloride ions	116	4
Potassium ions	4	120
Sodium ions	145	12

0 5 . 2

Why do sodium ions move INTO the cell?

Use information from TABLE 1. [1 mark]

0 5 . 3

Calculate how many times greater the potassium ion concentration is inside the cell compared with outside the cell.
[1 mark]

Number of times greater =

0 5 . 4

Name the process that releases energy in cells. [1 mark]

[Turn over]

0 5 . 5

Which process needs energy to move a substance into a cell? [1 mark]

Tick (✓) ONE box.

- [ ] **Active transport**
- [ ] **Diffusion**
- [ ] **Osmosis**

0 5 . 6

Give TWO factors that affect the rate of diffusion. [2 marks]

1 _____

2 _____

BLANK PAGE

[Turn over]

0 5 . 7

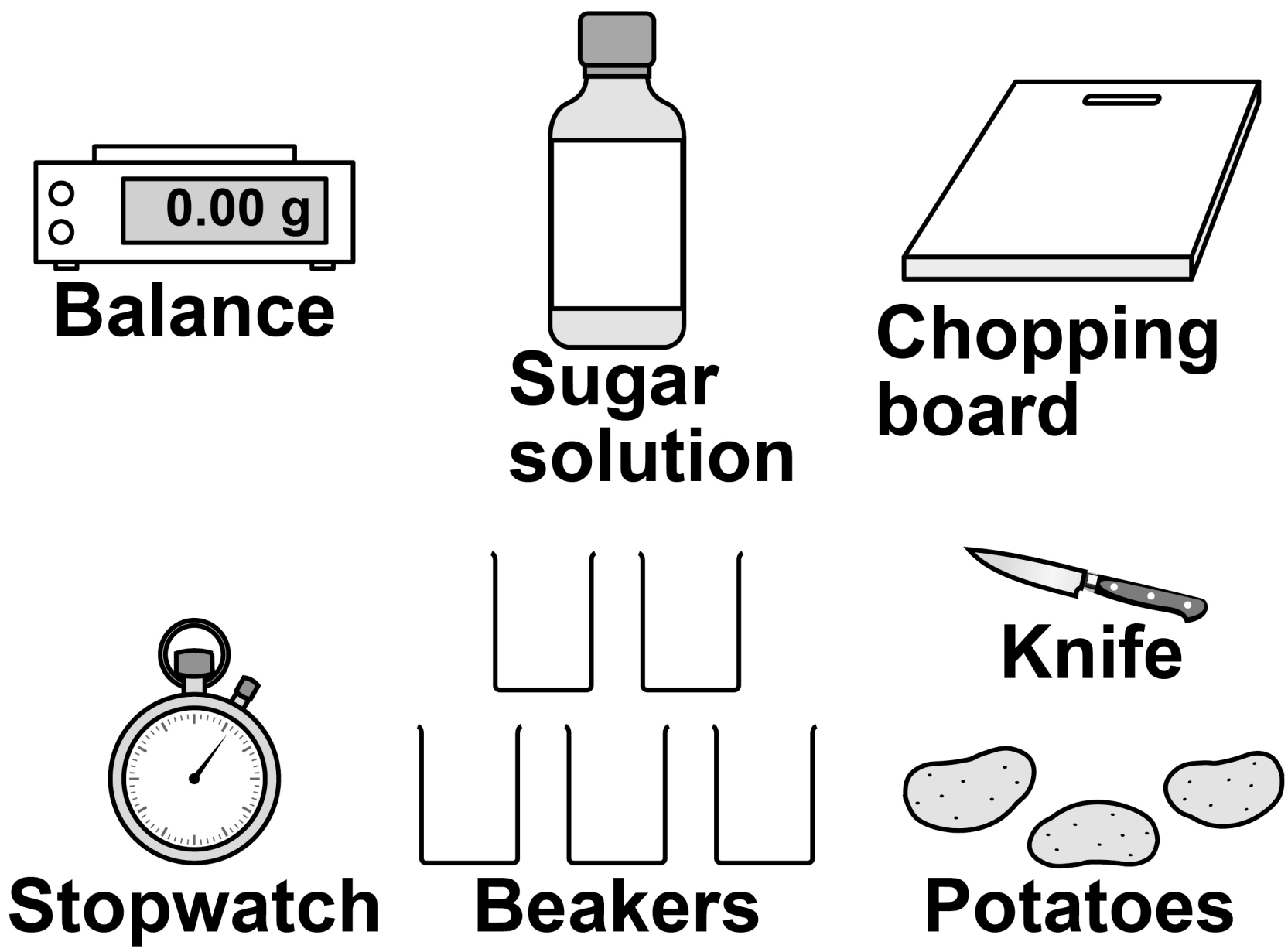

FIGURE 7

Students investigated the change in mass of potato pieces in different concentrations of sugar solution.

FIGURE 7 shows some of the equipment used.

Describe a method to investigate the effect of different concentrations of sugar solution on the change in mass of potato pieces. [6 marks]

14

BLANK PAGE

[Turn over]

0	6

The electromagnetic spectrum is made up of waves with different wavelengths and frequencies.

0 6 . 1

Draw ONE line from each type of electromagnetic wave to a use of that type of wave. [3 marks]

ELECTROMAGNETIC WAVE	USE
	Cooking food
Platelet	Detecting broken bones
Visible light	Fibre optic communications
X-rays	Transmitting TV programmes

A student investigated how the type of surface affects the amount of infrared the surface radiates.

The student used a hollow metal cube.

Four of the surfaces of the cube were different.

This is the method used.

1. **Fill the cube with hot water and seal it with a lid.**
2. **Measure the infrared radiation emitted from each surface using an infrared detector.**

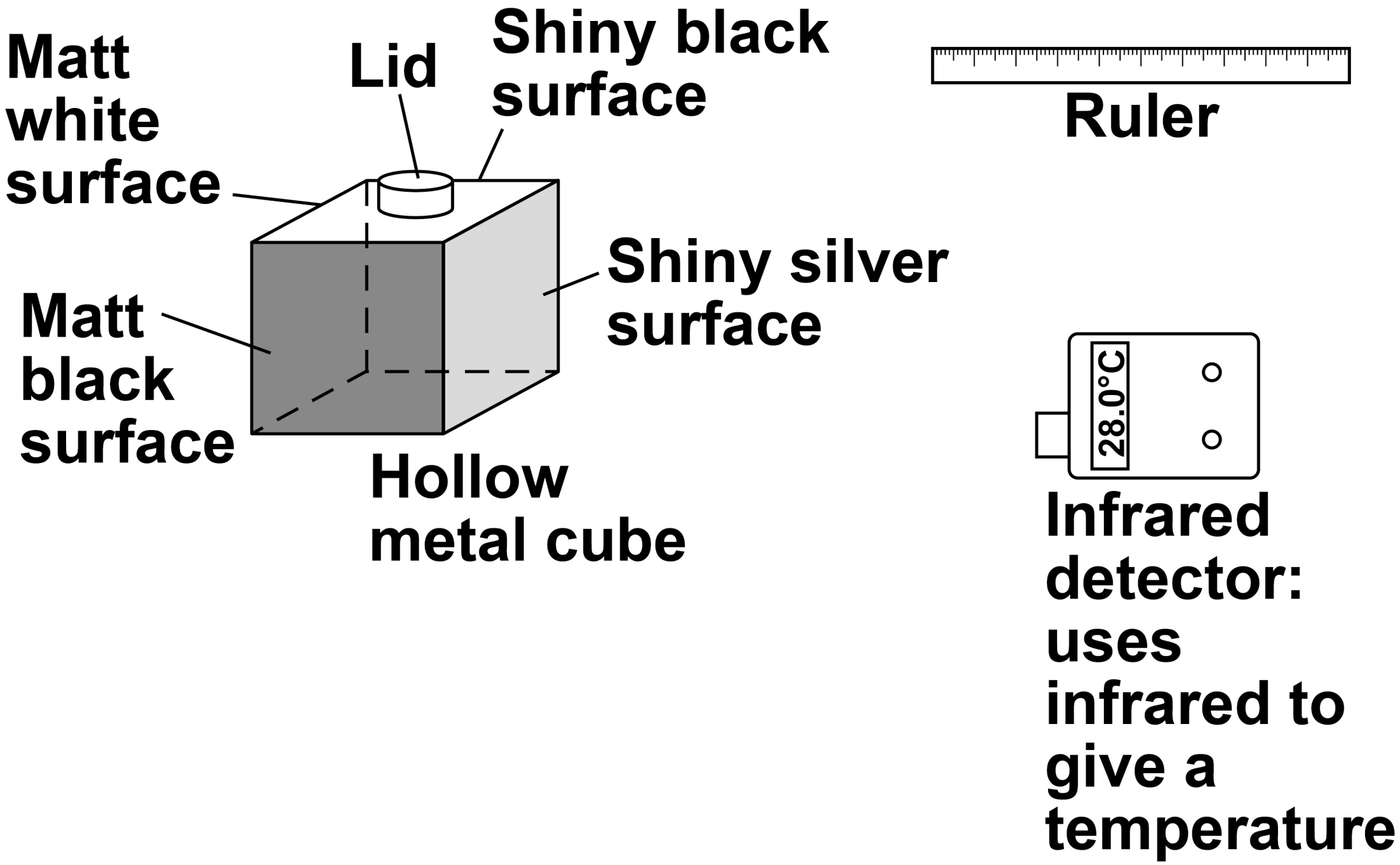

FIGURE 8

FIGURE 8, on the opposite page, shows the equipment used.

[Turn over]

0 6 . 2

TABLE 2, on the opposite page, shows some of the variables in this investigation.

Identify each variable as an independent, dependent or control variable.

Tick (✓) ONE box in each row on TABLE 2.

One row has been completed for you. [3 marks]

TABLE 2

Variable	Independent	Dependent	Control
Distance between infrared detector and surface of cube			✓
Starting temperature of water inside cube			
Temperature measured by infrared detector			
Type of surface			

[Turn over]

TABLE 3 shows the results.

TABLE 3

Type of surface	Temperature in °C
Shiny black	66.5
Matt white	61.0
Matt black	69.0
Shiny silver	26.0

0 6 . 3

What was the resolution of the infrared detector? [1 mark]

Tick (✓) ONE box.

☐ **0.5 °C**

☐ **1.0 °C**

☐ **26.0 °C**

☐ **66.5 °C**

0 6 . 4

What was the range of temperatures recorded? [1 mark]

Range = _____ °C

to _____ °C

[Turn over]

REPEAT OF TABLE 3

Type of surface	Temperature in °C
Shiny black	66.5
Matt white	61.0
Matt black	69.0
Shiny silver	26.0

0 6 . 5

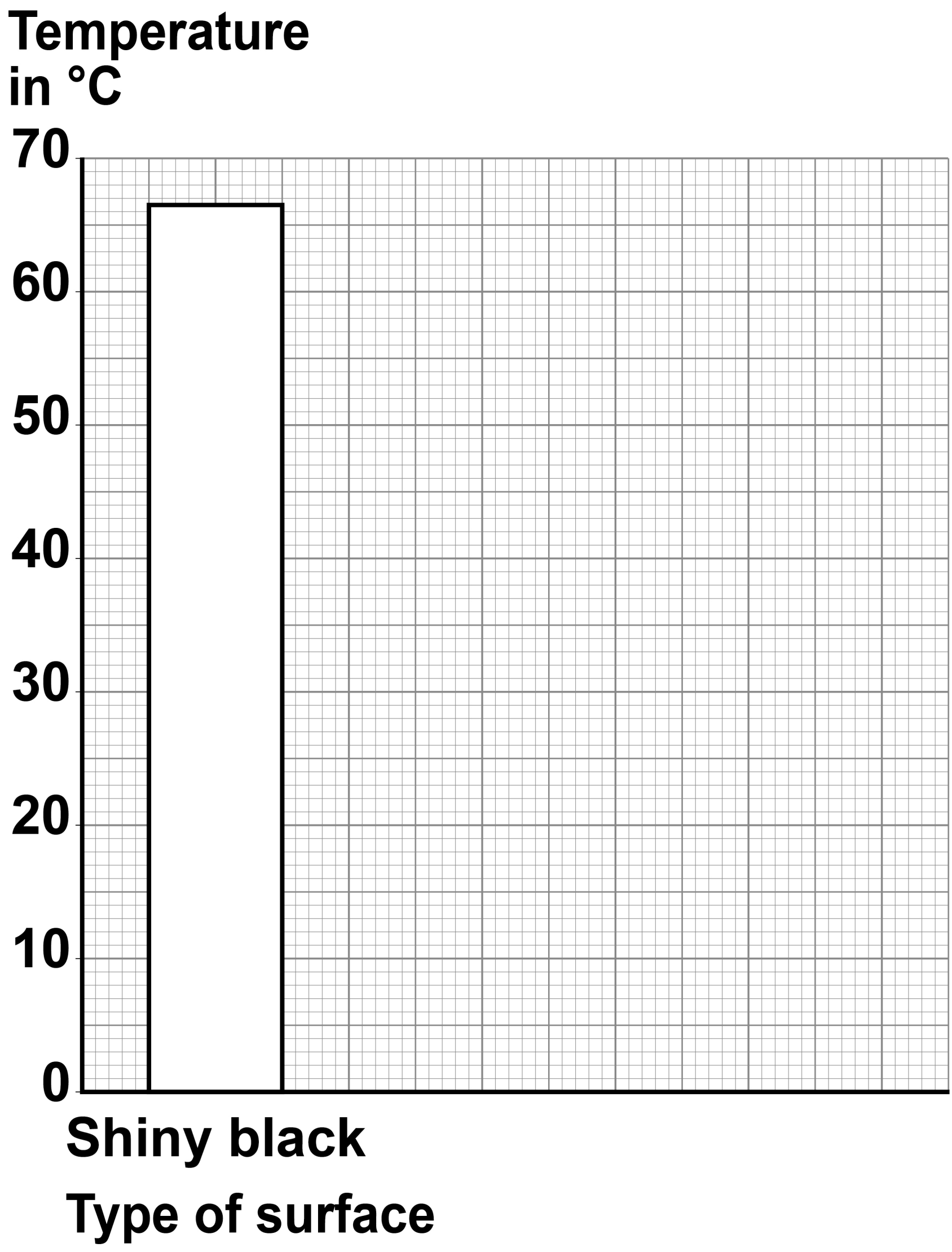

FIGURE 9

Complete FIGURE 9, on the opposite page.

You should:

- **plot the data from TABLE 3 as a bar chart**
- **label each bar.**

[3 marks]

[Turn over]

REPEAT OF TABLE 3

Type of surface	Temperature in °C
Shiny black	66.5
Matt white	61.0
Matt black	69.0
Shiny silver	26.0

0 6 . 6

Give ONE conclusion that can be made from the results in TABLE 3. [1 mark]

0 6 . 7

Which equation links frequency (f), wavelength (λ) and wave speed (v)? [1 mark]

Tick (✓) ONE box.

☐ $f = v \times \lambda$

☐ $v = f \times \lambda$

☐ $v = \dfrac{f}{\lambda}$

[Turn over]

0 6 . 8

A radio wave has:

- **a speed of 300 000 000 m/s**
- **a wavelength of 500 m**

Calculate the frequency of the radio wave.

Give the unit.

Choose the unit from the list below.
[4 marks]

- **hertz**
- **kilograms**
- **metres**
- **seconds**

Frequency = _____

Unit _____

[Turn over]

17

BLANK PAGE

0 7

‘Escherichia coli’ (‘E. coli’) is a species of bacteria that can cause food poisoning.

0 7 . 1

Which term describes ‘E. coli’ cells?
[1 mark]

Tick (✓) ONE box.

☐ **Algal cells**

☐ **Fungal cells**

☐ **Prokaryotic cells**

[Turn over]

Some strains of ‘E. coli’ are resistant to antibiotics.

TABLE 4 shows the number of infections caused by antibiotic resistant ‘E. coli’.

TABLE 4

Year	Number of infections
2014	9 000
2015	10 800
2016	11 400
2017	12 100
2018	13 500

0 7 . 2

Calculate the percentage increase in the number of infections caused by antibiotic resistant 'E. coli' between 2014 and 2018.

Use the equation:

$$\text{percentage increase} = \frac{\text{number of infections in 2018} - \text{number of infections in 2014}}{\text{number of infections in 2014}} \times 100$$

[2 marks]

Percentage increase = _____ %

Antibiotics are used to treat many different bacterial infections.

The government wants scientists to research and develop a new 'antibiotic test' that:

- **takes less than 30 minutes**
- **shows doctors if an antibiotic is needed for an infection**
- **shows doctors which antibiotic to use.**

0 7 . 3

Suggest TWO reasons why research into antibiotics is needed. [2 marks]

1 _____

_____

_____

2 _____

_____

_____

0 7 . 4

The new test should mean that fewer people take antibiotics.

What are TWO effects of fewer people taking antibiotics? [2 marks]

Tick (✓) TWO boxes.

- [ ] **Antibiotic resistant bacteria are less likely to evolve.**
- [ ] **Bacteria will be killed by all types of antibiotic.**
- [ ] **Fewer bacteria will be exposed to antibiotics.**
- [ ] **Fungi and viruses will NOT be killed by antibiotics.**
- [ ] **Natural selection in bacteria will be faster.**

0 7 . 5

A vaccine against 'E. coli' is being trialled.

Suggest what this vaccine contains to cause immunity to 'E. coli'. [1 mark]

_____

_____

8

0 8

This question is about solids and liquids.

0 8 . 1

Describe TWO ways the arrangement of particles in a solid is different from the arrangement of particles in a liquid.

You should answer in terms of the particle model. [2 marks]

1 _____

_____

_____

2 _____

_____

_____

[Turn over]

Liquid water can freeze to form solid ice.

Grit is spread on roads to reduce the formation of ice.

Grit contains a mixture of salt and sand.

0 8 . 2

Explain why less ice is formed when salt is spread on roads. [2 marks]

BLANK PAGE

[Turn over]

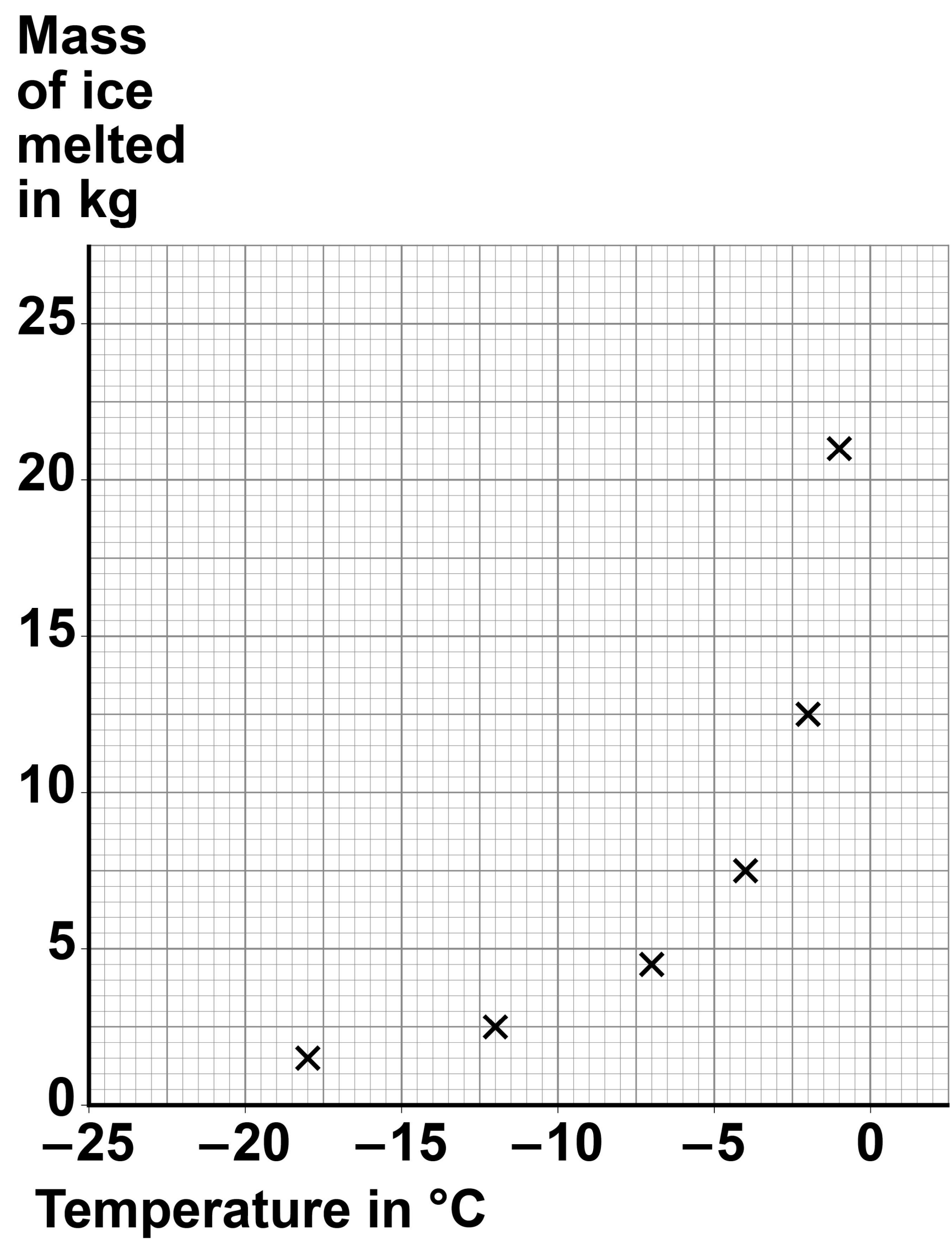

FIGURE 10

FIGURE 10, on the opposite page, shows the mass of ice melted by 1 kg of grit at different temperatures.

0 8 . 3

Draw a line of best fit on FIGURE 10.
[1 mark]

0 8 . 4

Predict the mass of ice that 1 kg of grit would melt at −20 °C

Use FIGURE 10. [1 mark]

Mass of ice = _____ kg

Mass of ice melted in kg
25
20
15
10
5
0
–25
–20
–15
–10
–5
0
Temperature in °C

BLANK PAGE

0 8 . 5

Describe the effect of changing temperature on the mass of ice that 1 kg of grit can melt.

Use FIGURE 10 on page 73. [2 marks]

[Turn over]

0 8 . 6

Grit is spread on roads when low temperatures are expected.

Some roads are built with temperature sensors in the surface.

The sensors indicate when to spread grit on the roads.

Suggest ONE advantage of having temperature sensors in roads rather than relying on weather forecasts. [1 mark]

_____

_____

_____

9

0 9

Sewers are often blocked by ‘fatbergs’.

Fatbergs are made of very large lumps of fat and other solids.

The fat and solids come from waste being washed down drains and flushed down toilets.

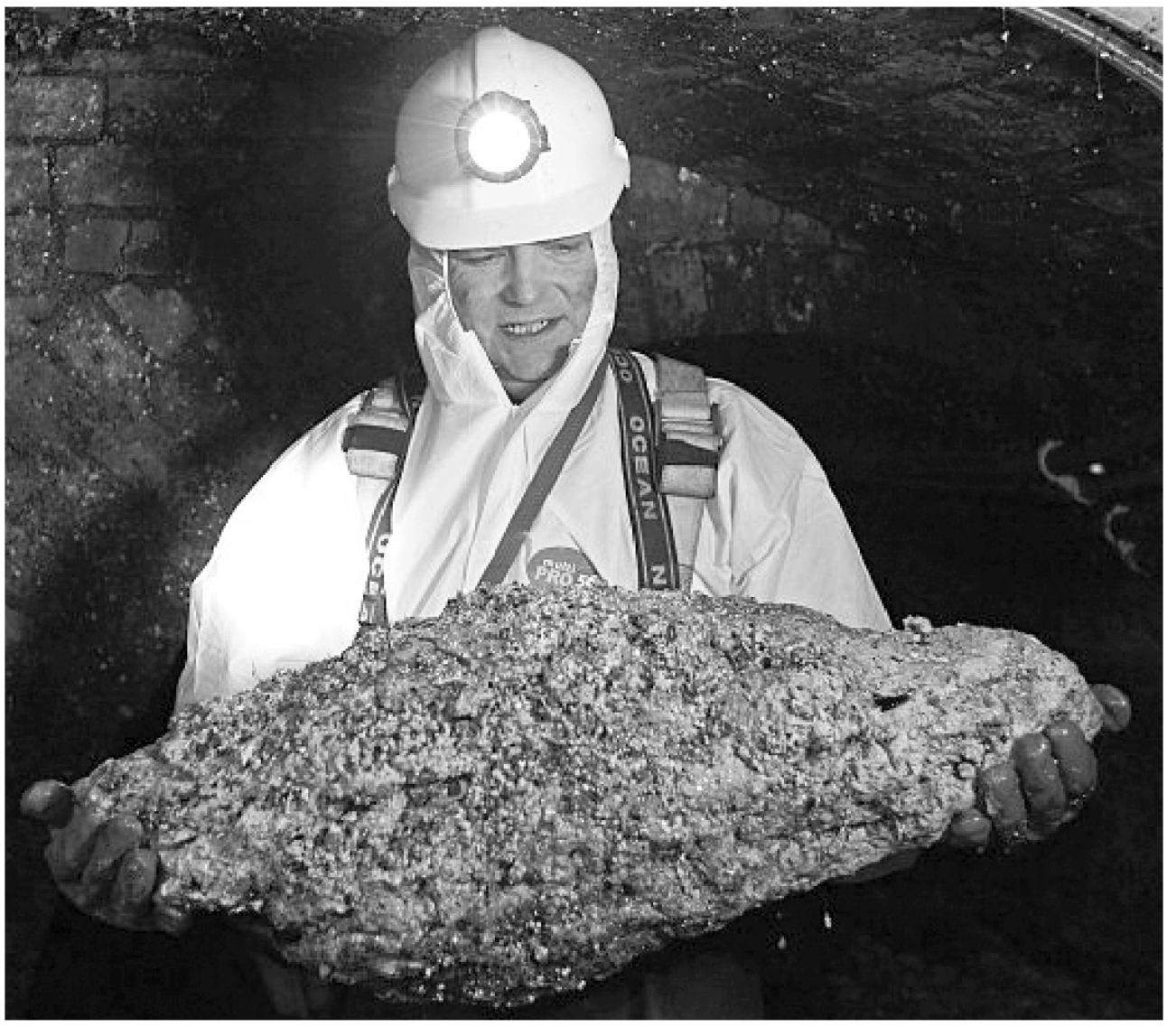

FIGURE 11

FIGURE 11 shows a person holding a small fatberg.

0 9 . 1

The chemical composition of fatbergs can be tested.

Describe how a sample from a fatberg could be tested for fat and for protein.

[4 marks]

Test for fat _____

_____

_____

Positive result for fat _____

_____

_____

Test for protein _____

_____

_____

Positive result for protein _____

_____

0 9 . 2

Some fats in fatbergs come from undigested food in faeces.

Most fat that humans eat is digested.

Give the TWO products of fat digestion.
[2 marks]

1 _____

_____

2 _____

_____

[Turn over]

It may be possible to use fatbergs as a fuel in power stations.

0 9 . 3

Burning 1.0 kg of fatbergs transfers 40 MJ of energy.

A power station could burn 1250 kg of fatbergs each hour.

Calculate the energy output from the power station in 1 year.

1 year = 8760 hours [3 marks]

Energy output in 1 year =

MJ

[Turn over]

0 9 . 4

Evaluate burning fatbergs in power stations compared with burning coal in power stations. [6 marks]

END OF QUESTIONS

15

Additional page, if required.

Write the question numbers in the left-hand margin.

Additional page, if required.

Write the question numbers in the left-hand margin.

BLANK PAGE

For Examiner's Use	
Question	Mark
1	
2	
3	
4	
5	
6	
7	
8	
9	
TOTAL	

Copyright information

For confidentiality purposes, all acknowledgements of third-party copyright material are published in a separate booklet. This booklet is published after each live examination series and is available for free download from www.aqa.org.uk.

Permission to reproduce all copyright material has been applied for. In some cases, efforts to contact copyright-holders may have been unsuccessful and AQA will be happy to rectify any omissions of acknowledgements. If you have any queries please contact the Copyright Team.

Copyright © 2020 AQA and its licensors. All rights reserved.