AQA

Please write clearly in block capitals.

Centre number | | | | | | Candidate number | | | | |

Surname _____

Forename(s) _____

Candidate signature _____

GCSE
COMBINED SCIENCE: SYNERGY

H

Higher Tier Paper 2 Life and environmental sciences

Wednesday 23 May 2018 Afternoon Time allowed: 1 hour 45 minutes

Materials

For this paper you must have:
- a ruler
- a scientific calculator
- the periodic table (enclosed)
- the Physics Equations Sheet (enclosed).

Instructions
- Use black ink or black ball-point pen.
- Fill in the boxes at the top of this page.
- Answer **all** questions in the spaces provided. Do not write outside the box around each page or on blank pages.
- Do all rough work in this book. Cross through any work you do not want to be marked.
- In all calculations, show clearly how you work out your answer.

Information
- The maximum mark for this paper is 100.
- The marks for questions are shown in brackets.
- You are expected to use a calculator where appropriate.
- You are reminded of the need for good English and clear presentation in your answers.

For Examiner's Use	
Question	Mark
1	
2	
3	
4	
5	
6	
7	
8	
9	
TOTAL	

Do not write outside the box

There are no questions printed on this page

DO NOT WRITE ON THIS PAGE
ANSWER IN THE SPACES PROVIDED

Do not write outside the box

0 1

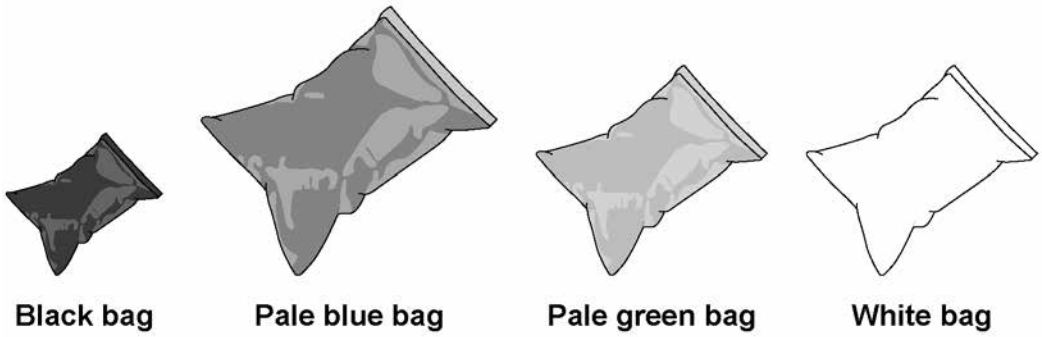

Figure 1

A solar water bag can be used to heat water for an outdoor swimming pool.

A student wanted to find out if the colour of the solar water bag affects the temperature increase of the water inside the bag.

Figure 1 shows some of the equipment used.

This is the method used.

1. Fill each bag with water.
2. Place the four bags on the ground outside.
3. After three hours, measure the temperature of the water inside each bag.
4. Repeat steps 1–3 on the next two days.

0 1 . 1 Suggest **three** changes the student should make to this method to get valid results.

[3 marks]

1 _____

_____

2 _____

_____

3 _____

_____

Question 1 continues on the next page

Do not write outside the box

The student repeated the investigation using an improved method.

The results obtained were valid.

Table 1 shows the results.

Table 1

Colour of bag	Temperature increase in °C			
	Day 1	**Day 2**	**Day 3**	**Mean**
Black	44.0	31.4	43.4	39.6
Pale blue	38.5	23.6	38.1	33.4
Pale green	37.9	23.7	37.7	33.1
White	25.3	23.4	24.2	**X**

0 1 . 2 The student used a thermometer to measure the temperature of the water inside each bag.

What was the resolution of the thermometer?

[1 mark]

Resolution = _____ °C

0 1 . 3 Suggest **one** reason why the temperatures increased less on Day 2 than on Day 1 and Day 3.

[1 mark]

_____

_____

Do not write outside the box

0 1 . 4 Calculate the mean temperature increase for the white bag.

[1 mark]

Mean temperature increase = _____ °C

0 1 . 5 Which colour of bag would be best to use to heat water?

Give a reason for your answer.

[2 marks]

Colour _____

Reason _____

_____

_____

_____

8

Turn over for the next question

Do not write outside the box

0 2 Dravet syndrome is caused by a genetic mutation.

Dravet syndrome causes epileptic seizures. An epileptic seizure is caused by unusual brain activity.

0 2 . 1 Mutations often happen when cells divide.

Give **one** other cause of genetic mutations.

[1 mark]

_____

_____

0 2 . 2 Scientists have transferred the mutated gene for Dravet syndrome into zebrafish using genetic engineering.

This means the scientists could test a new drug to treat Dravet syndrome on the zebrafish.

Which **two** of the following are used during the process of genetic engineering?

[2 marks]

Tick **two** boxes.

Enzymes ☐

Placebos ☐

Vaccines ☐

Vectors ☐

White blood cells ☐

Do not write outside the box

0 2 . 3 Scientists used the genetically engineered zebrafish to test the new drug.

Describe the processes that then need to happen to test the new drug before it can be used to treat all children with Dravet syndrome.

[6 marks]

9

Turn over for the next question

Do not write outside the box

0 3

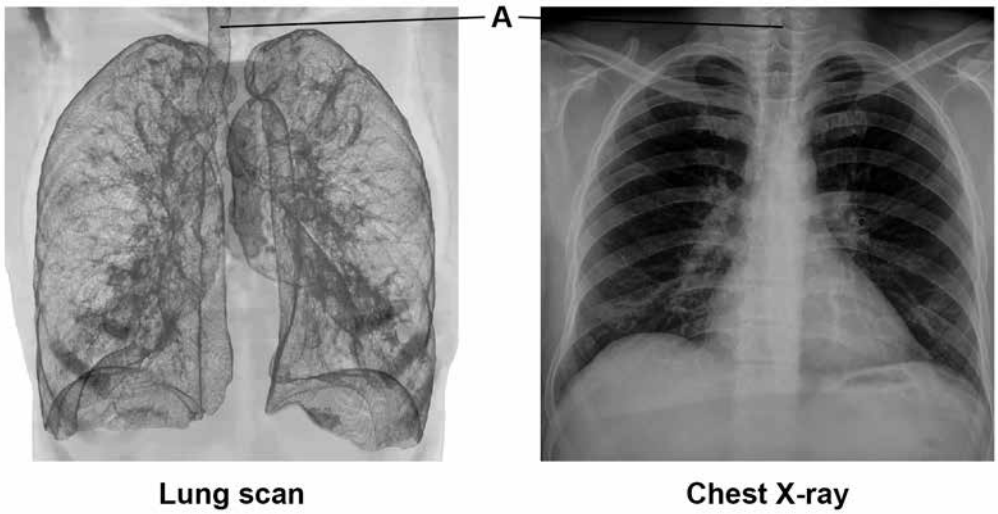

Figure 2

A man with breathing difficulties goes to hospital.

Figure 2 shows his lung scan and chest X-ray.

0 3 . 1 What is part **A**?

[1 mark]

Tick **one** box.

Bronchus ☐

Capillary ☐

Trachea ☐

Vein ☐

0 3 . 2 Give **one** advantage of using the **lung scan**, rather than the chest X-ray, to diagnose problems with the man's breathing system.

[1 mark]

_____

_____

Do not write outside the box

0 3 . 3 Give **one** advantage of using the **chest X-ray**, rather than the lung scan, to diagnose problems with the man's breathing system.

[1 mark]

_____

_____

0 3 . 4 Aerobic respiration and anaerobic respiration are the two types of cell respiration.

Give **three** differences between aerobic and anaerobic respiration.

[3 marks]

1 _____

_____

2 _____

_____

3 _____

_____

Question 3 continues on the next page

Do not write outside the box

0 3 . 5 A health website contains the following advice:

Stop smoking and you will be healthier and live longer.

Explain why stopping smoking will improve a person's health.

[6 marks]

12

Do not write outside the box

Turn over for the next question

DO NOT WRITE ON THIS PAGE
ANSWER IN THE SPACES PROVIDED

Do not write outside the box

0 4 Owls are predators of mice and voles.

0 4 . 1 Which of the following are biotic factors that would affect owl populations?

[2 marks]

Tick **two** boxes.

- Availability of food ☐
- Carbon dioxide levels ☐
- Moisture levels ☐
- New diseases ☐
- Oxygen levels ☐
- Soil pH ☐

Scientists collected population data for mice, voles and owls from one woodland over two years.

0 4 . 2 The scientists collected the data using sampling techniques.

Suggest why the population data collected may not be accurate.

[2 marks]

_____

_____

_____

_____

Do not write outside the box

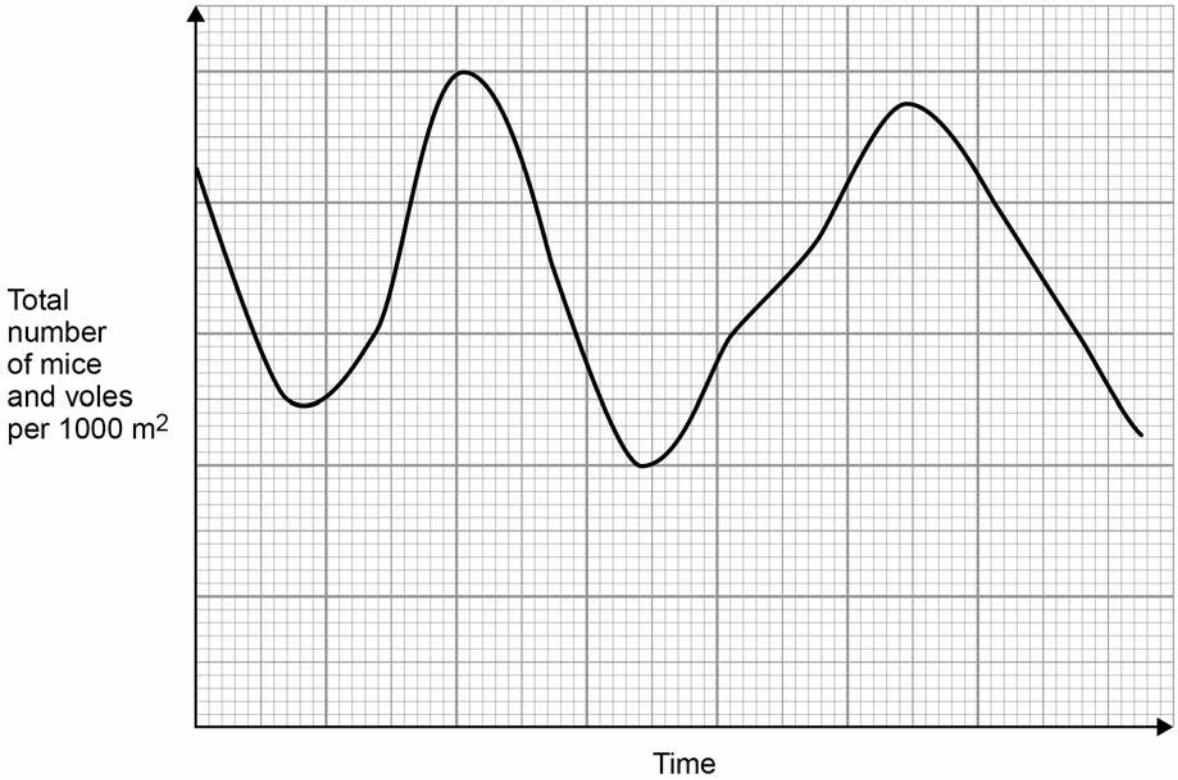

Figure 3

Figure 3 shows how the total number of mice and voles changed over two years.

0 4 . 3 The number of owls also changed over the same time period.

The changes in the numbers followed a typical predator–prey relationship.

Sketch a line on **Figure 3** to show how you would expect the number of owls to change.

[3 marks]

0 4 . 4 What would happen to the number of voles if the population of mice decreased?

Give reasons for your answer.

[2 marks]

_____

_____

_____

_____

9

Turn over ►

Do not write outside the box

There are no questions printed on this page

DO NOT WRITE ON THIS PAGE
ANSWER IN THE SPACES PROVIDED

Do not write outside the box

0 5 Millions of people get salmonella food poisoning each year.

0 5 . 1 A new vaccine has been developed to protect people against salmonella food poisoning.

Explain how the vaccine prevents people becoming ill with salmonella food poisoning.

[5 marks]

0 5 . 2 Salmonella food poisoning is caused by *Salmonella* bacteria.

Salmonella is treated with an antibiotic called nalidixic acid.

Nalidixic acid is no longer effective for some strains of *Salmonella* bacteria.

Explain how these bacteria have evolved by natural selection.

[3 marks]

8

Do not write outside the box

0 6 Students investigated the effect of lack of sleep on reaction time.

This is the method used.

1. Each student sleeps for a different amount of time.
2. Each student then completes a reaction time test on the computer five times.

The computer program asks the students to press a key on the keyboard when they hear a sound played at random.

Table 2 shows the results of the investigation.

Table 2

Student	Number of hours of sleep	Reaction time in milliseconds			
		Test 1	Test 2	Test 3	Mean
A	**8**	229.6	253.3	233.4	238.8
B	**6**	298.3	308.7	269.1	292.0
C	**4**	211.2	218.9	206.5	212.2
D	**2**	449.3	445.2	441.9	445.5
E	**1**	712.0	717.9	715.3	715.1

0 6 . 1 Calculate the percentage decrease in mean reaction time when the number of hours of sleep increases from 1 hour to 8 hours.

[2 marks]

Percentage decrease in reaction time = _____

Do not write outside the box

0 6 . 2 Apart from using a computer program, describe **one** other method of measuring reaction time.

[4 marks]

0 6 . 3 A computer program measures reaction time accurately.

Suggest **one** other reason why the students used a computer program to measure reaction time.

[1 mark]

0 6 . 4 A student concluded that lack of sleep increases reaction time.

Suggest **two** reasons why the data generated from the students' method may **not** allow a valid conclusion to be made.

[2 marks]

1

2

Question 6 continues on the next page

Do not write outside the box

Scientists investigated the effect of lack of sleep and the effect of alcohol consumption on the human nervous system.

This is the method used.

1. Each person completes an accuracy test using a computer.
2. Their average score is taken as 100%.
3. Half of the group are kept awake for 24 hours.
4. The other half of the group drink alcohol until their blood alcohol level reaches 0.12%.
5. Each person repeats the accuracy test at regular intervals using a computer.

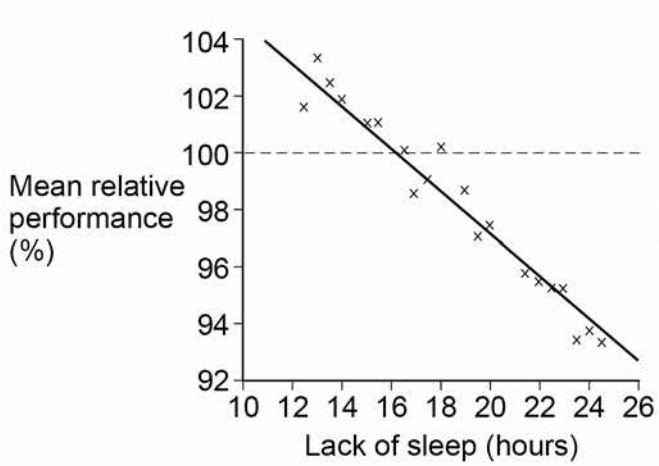

Figure 4

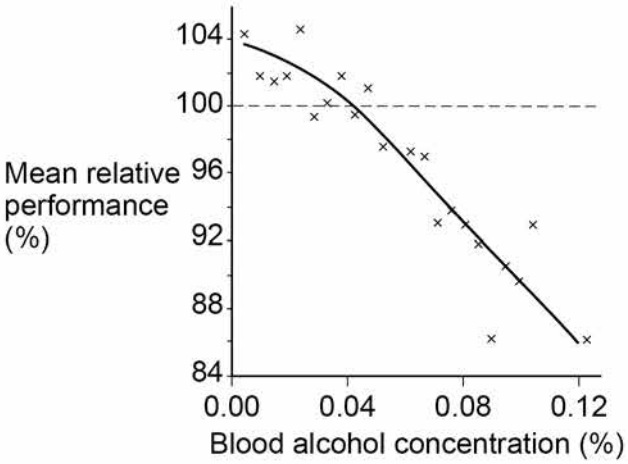

Figure 5

Figure 4 and **Figure 5** show the results of the investigation.

Do not write outside the box

0 6 . 5 Mean relative performance is a comparison with the person's original score.
For example, 50% means their accuracy on the test was half of their original score.

If your blood alcohol concentration is above 0.08% it is against the law to drive in the UK.

A newspaper states the following:

Driving whilst tired is as dangerous as driving after drinking alcohol.

Evaluate the newspaper's statement.

Use information from **Figure 4** and **Figure 5**.

[4 marks]

13

Turn over for the next question

Do not write outside the box

0 7

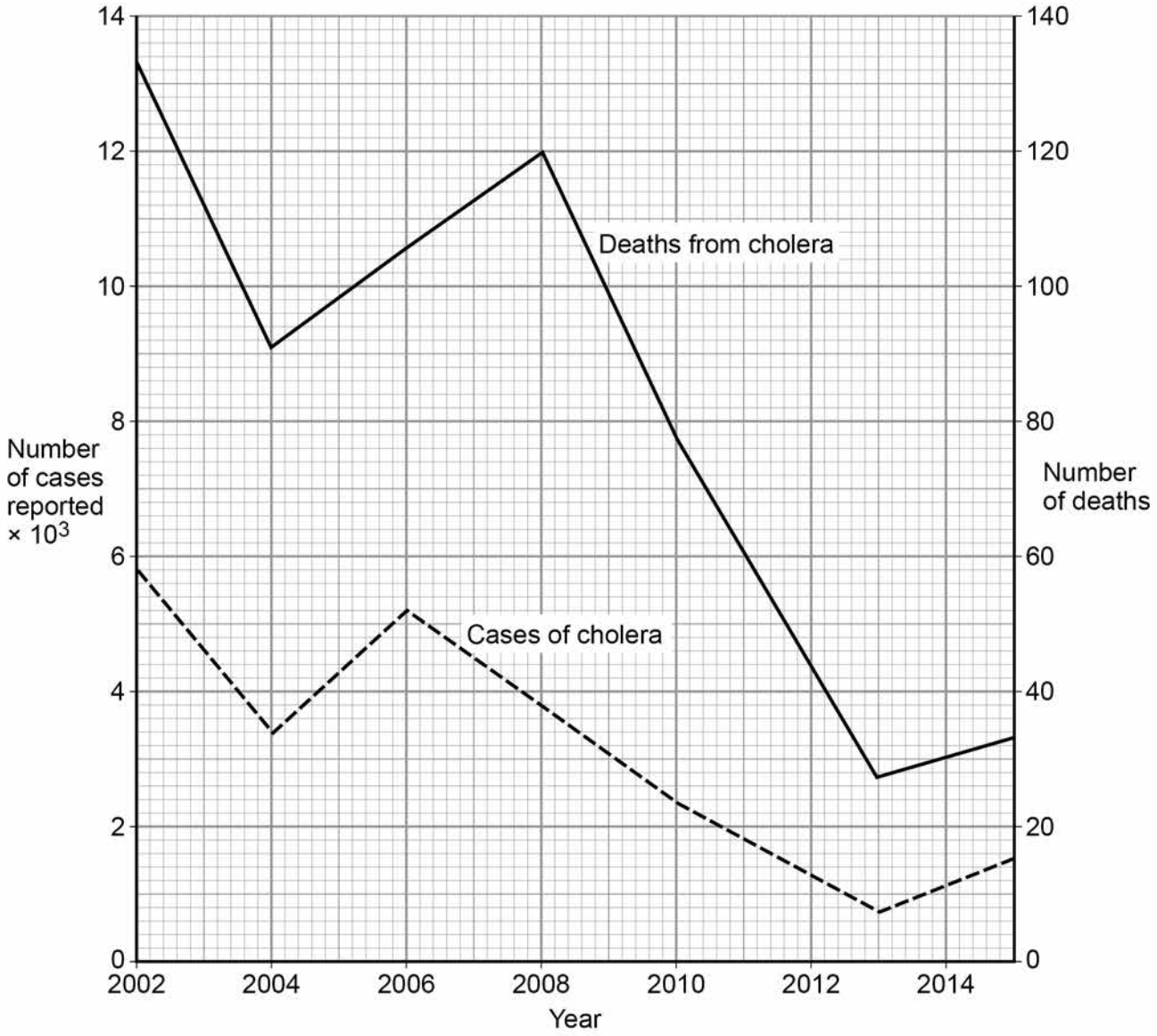

Figure 6

Getting safe drinking water is a problem for millions of people.

Cholera is a waterborne disease.

Figure 6 shows data about cholera from one area of Africa.

Do not write outside the box

0 7 . 1 What percentage of cases of cholera reported in 2004 resulted in deaths in 2004?

Give your answer to 2 significant figures.

[4 marks]

Percentage deaths = _____

0 7 . 2 A student concluded that a cholera epidemic occurred in 2008.

Give **one** reason for and **one** reason against the student's conclusion.

Use information from **Figure 6**.

[2 marks]

0 7 . 3 A different student concluded that a cholera epidemic had occurred in 2002.

Why can we **not** be sure of this from the data given in **Figure 6**?

[1 mark]

Question 7 continues on the next page

Do not write outside the box

0 7 . 4 Suggest **two** possible ways in which cholera might spread in one area of Africa.

[2 marks]

1 _____

_____

2 _____

_____

0 7 . 5

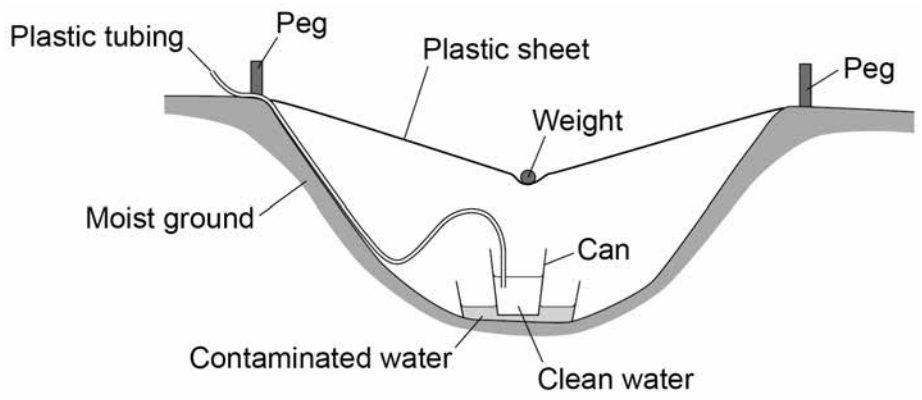

Figure 7

There are a number of ways to provide clean and safe water for people.

Figure 7 shows a simple method for collecting clean water. This method is called solar distillation.

Explain the processes that occur in the method shown in **Figure 7** to provide clean drinking water.

[5 marks]

_____

_____

_____

_____

_____

_____

_____

Do not write outside the box

0 7 . 6

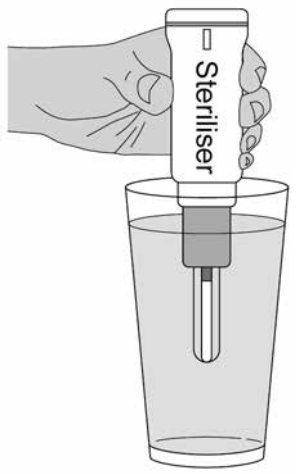

Figure 8

Another method of making water safe to drink is to use a portable steriliser.

Figure 8 shows a portable steriliser.

The steriliser emits light.

Explain how the steriliser kills the bacteria in the water.

[3 marks]

17

Do not write outside the box

There are no questions printed on this page

DO NOT WRITE ON THIS PAGE
ANSWER IN THE SPACES PROVIDED

Do not write outside the box

0 8

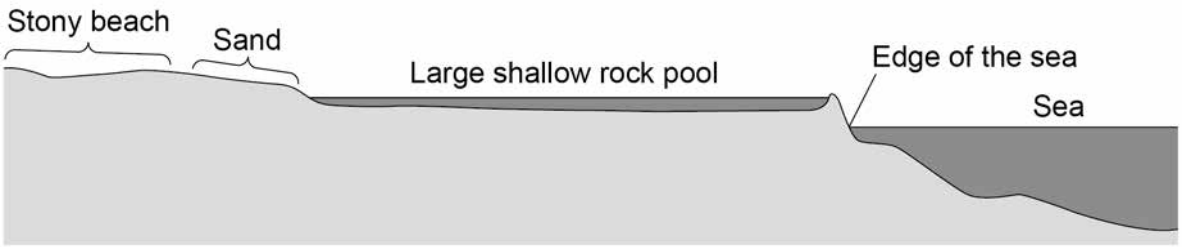

Figure 9

Figure 9 shows a rocky shore.

Students were asked to investigate how the abundance and distribution of different organisms change as you move from the edge of the sea to the stony beach.

0 8 . 1 Describe a method the students could use.

[6 marks]

Do not write outside the box

0 8 . 2

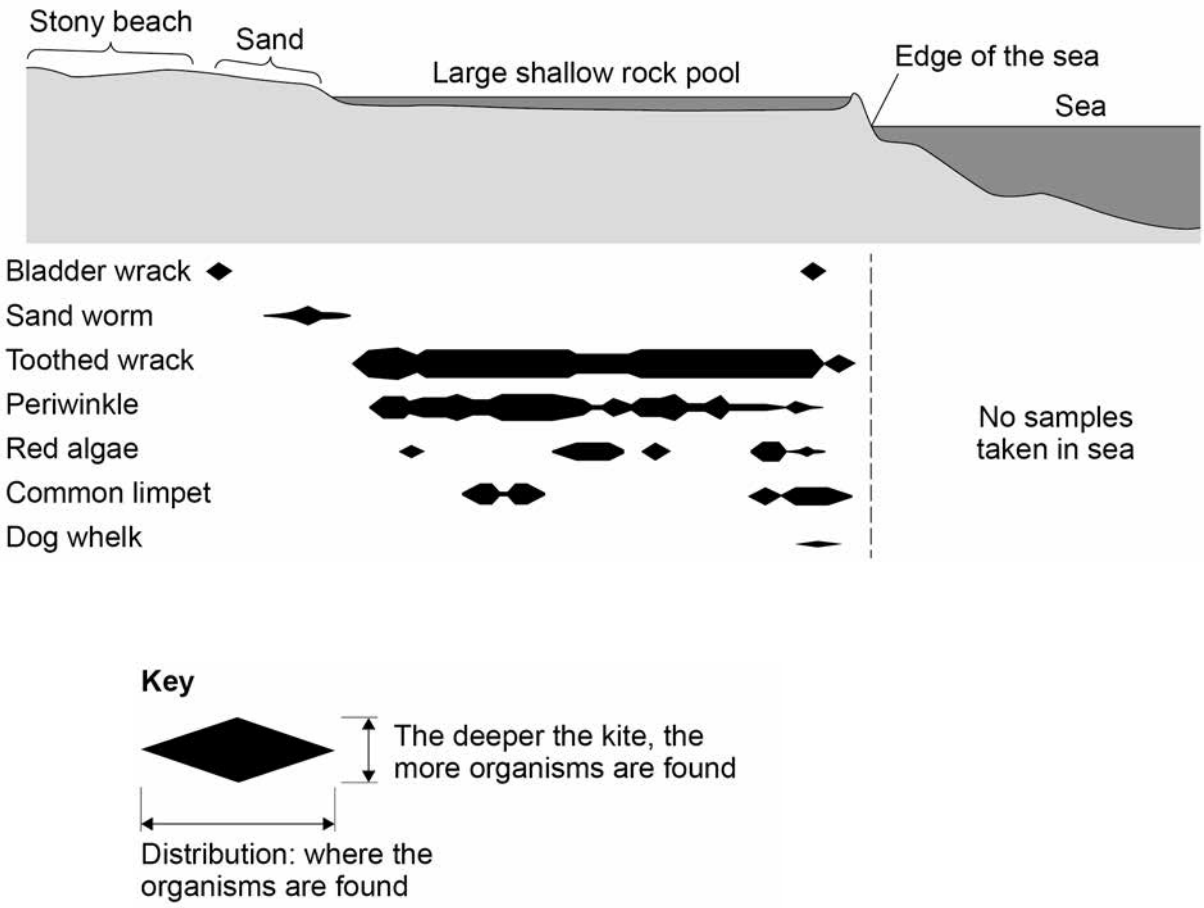

Figure 10

A kite diagram shows the distribution and number of organisms.

Figure 10 shows a kite diagram of the results from a similar investigation on the same rocky shore.

Which organism was most abundant?

Give a reason for your answer.

[2 marks]

Do not write outside the box

0 8 . 3 The shallow rock pool in **Figure 10** has a **higher biodiversity** than the sand or the stony beach.

Suggest **three** reasons why.

[3 marks]

_____

_____

_____

_____

_____

_____

11

Turn over for the next question

Do not write outside the box

There are no questions printed on this page

DO NOT WRITE ON THIS PAGE
ANSWER IN THE SPACES PROVIDED

Do not write outside the box

0 9

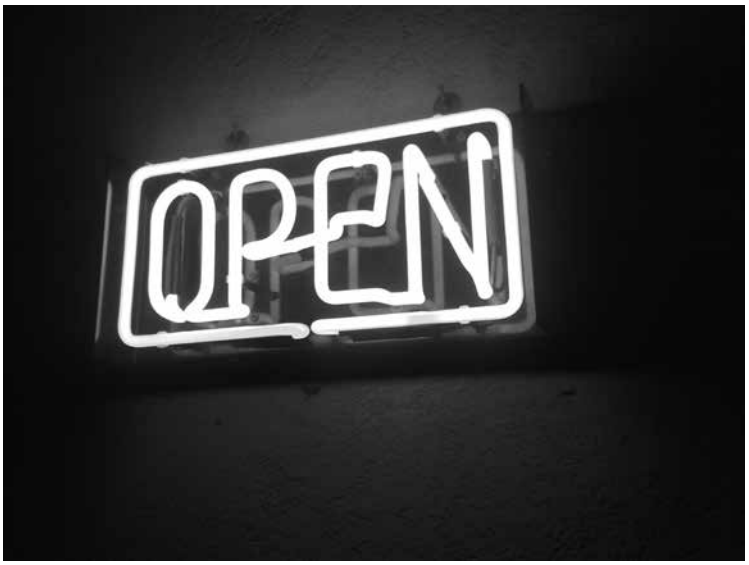

Figure 11

Neon is an element. Neon is used in advertising signs.

Figure 11 shows a neon sign.

0 9 . 1 Explain why the atoms of neon give out electromagnetic radiation when the tube is connected to an electricity supply.

[4 marks]

Question 9 continues on the next page

Do not write outside the box

Some elements can have different isotopes.

0 9 . 2

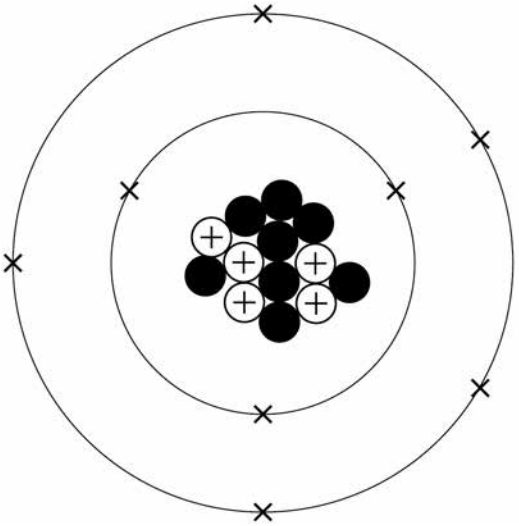

Figure 12

An isotope of carbon can be shown as $^{13}_{6}C$

Figure 12 shows an **incorrect** diagram of the structure of an atom of $^{13}_{6}C$

Explain why the diagram of the atomic structure shown in **Figure 12** is incorrect.

[4 marks]

Do not write outside the box

Carbon-14 ($^{14}_{6}C$) is a radioactive isotope of carbon. Carbon-14 undergoes **beta** decay.

Figure 13 shows an incomplete nuclear equation for the radioactive decay of carbon-14.

Figure 13

$$^{14}_{6}C \longrightarrow ^{14}_{7}N + \_\_\_\_$$

0 9 . 3 Which of the following correctly completes the nuclear equation in **Figure 13**?

[1 mark]

Tick **one** box.

$^{0}_{-1}e$ ☐

$^{-1}_{0}e$ ☐

$^{1}_{0}e$ ☐

$^{0}_{1}e$ ☐

0 9 . 4 Explain the change in atomic number in the nuclear equation shown in **Figure 13**.

[2 marks]

_____

_____

_____

_____

Question 9 continues on the next page

Do not write outside the box

0 9 . 5 The half-life of carbon-14 is 5730 years.

Carbon-14 is used for carbon dating. Carbon dating can tell us how old some objects are.

A skeleton was carbon dated. The results showed that there was only 12.5% of the original amount of carbon-14 left in the skeleton.

Calculate the age of the skeleton.

[2 marks]

Age of skeleton = _____ years old

13

END OF QUESTIONS

Copyright information

For confidentiality purposes, from the November 2015 examination series, acknowledgements of third party copyright material will be published in a separate booklet rather than including them on the examination paper or support materials. This booklet is published after each examination series and is available for free download from www.aqa.org.uk after the live examination series.

Permission to reproduce all copyright material has been applied for. In some cases, efforts to contact copyright-holders may have been unsuccessful and AQA will be happy to rectify any omissions of acknowledgements. If you have any queries please contact the Copyright Team, AQA, Stag Hill House, Guildford, GU2 7XJ.

Copyright © 2018 AQA and its licensors. All rights reserved.