A

AQA

Surname _____

Other Names _____

Centre Number _____

Candidate Number _____

Candidate Signature _____

GCSE

COMBINED SCIENCE: TRILOGY

Foundation Tier

Biology Paper 1F

8464/B/1F

Tuesday 15 May 2018 Afternoon

Time allowed: 1 hour 15 minutes

F

For this paper you must have:
- **a ruler**
- **a scientific calculator.**

At the top of the page, write your surname and other names, your centre number, your candidate number and add your signature.

[Turn over]

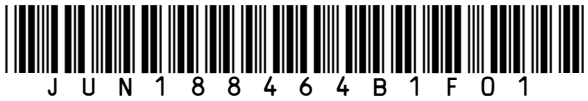

BLANK PAGE

INSTRUCTIONS

- **Use black ink or black ball-point pen.**
- **Answer ALL questions in the spaces provided.**
- **Do all rough work in this book. Cross through any work you do not want to be marked.**
- **In all calculations, show clearly how you work out your answer.**

INFORMATION

- **The maximum mark for this paper is 70.**
- **The marks for questions are shown in brackets.**
- **You are expected to use a calculator where appropriate.**
- **You are reminded of the need for good English and clear presentation in your answers.**

DO NOT TURN OVER UNTIL TOLD TO DO SO

0 1

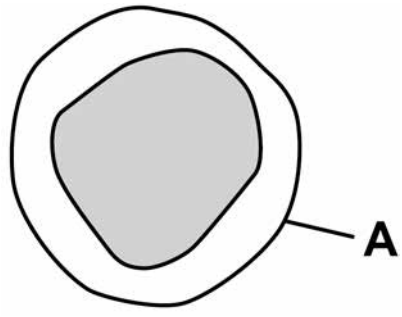

FIGURE 1

FIGURE 1 shows one type of white blood cell.

0 1 . 1 **What is structure A? [1 mark]**

Tick ONE box.

- [ ] **Cell membrane**
- [ ] **Cell wall**
- [ ] **Cytoplasm**
- [ ] **Nucleus**

0 1 . 2 **White blood cells help to defend the body against pathogens.**

How do the white blood cells do this?
[3 marks]

Tick THREE boxes.

- [ ] **Clone pathogens**
- [ ] **Engulf pathogens**
- [ ] **Produce antibiotics**
- [ ] **Produce antibodies**
- [ ] **Produce antitoxins**
- [ ] **Produce toxins**

[Turn over]

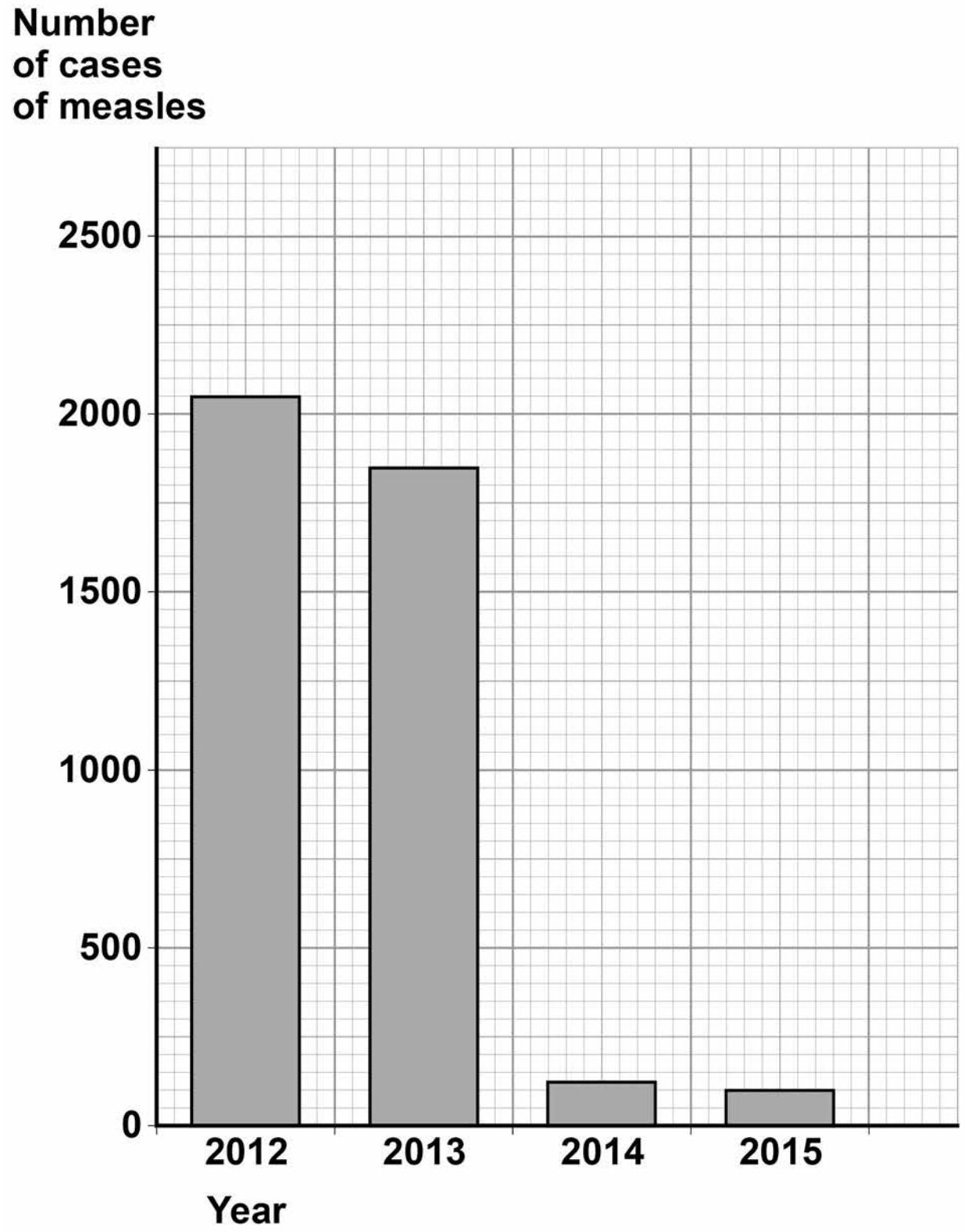

FIGURE 2

Measles is a serious disease. A person can die from measles.

FIGURE 2, on the opposite page, shows the number of cases of measles in England and Wales between 2012 and 2015

0 1 . 3 **Use FIGURE 2, on page 7, to calculate the decrease in the number of cases of measles between 2012 and 2015 [2 marks]**

_____

_____

_____

Answer = _____ cases

0 1 . 4 **Suggest ONE reason for the decrease in the number of cases of measles between 2012 and 2015 [1 mark]**

_____

_____

_____

[Turn over]

BLANK PAGE

0 1 . 5 **Antibiotics CANNOT be used to treat measles.**

Suggest why. [1 mark]

_____

_____

_____

0 1 . 6 **Gonorrhoea is a disease caused by a bacterium.**

Gonorrhoea CAN be treated with antibiotics.

Give ONE other way to control the spread of gonorrhoea. [1 mark]

_____

_____

_____

[Turn over]

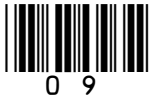

A scientist investigated how effective different antibiotics were at killing gonorrhoea bacteria.

This is the method used.

1. **Grow gonorrhoea bacteria on agar in a Petri dish.**
2. **Place one paper disc soaked in water onto the agar.**
3. **Place four other paper discs, each soaked in a different antibiotic, A, B, C, and D, onto the agar.**
4. **Use the same sized paper discs and the same concentration of each antibiotic.**
5. **Incubate the Petri dish for 3 days.**

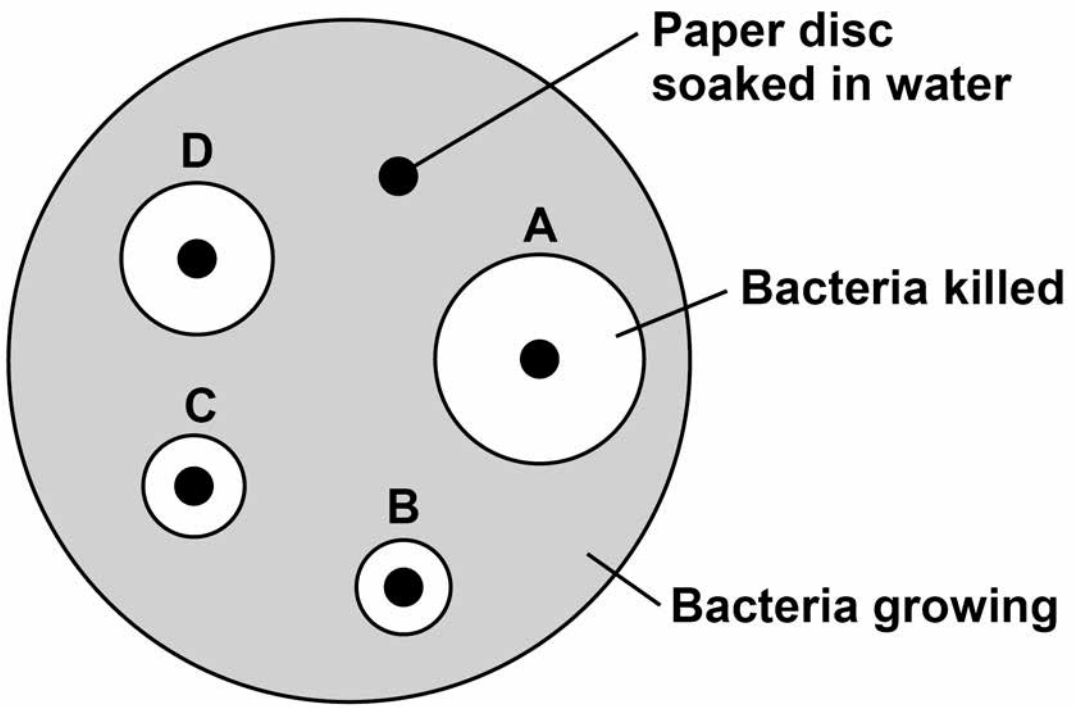

FIGURE 3

FIGURE 3, on page 11, shows the scientist's results.

A clear area around the disc means the antibiotic has killed the bacteria.

0 1 . 7 **Give ONE control variable the scientist used.**
[1 mark]

_____

_____

_____

[Turn over]

BLANK PAGE

0 1 . 8 **Suggest why ONE disc was soaked in water.**
[1 mark]

_____

_____

_____

0 1 . 9 **Which antibiotic in FIGURE 3, on page 11, would be the best to treat gonorrhoea?**

Give a reason for your answer. [2 marks]

Antibiotic _____

_____

Reason _____

_____

_____

_____

13

[Turn over]

0 2 **This question is about photosynthesis.**

0 2 . 1 **What are the TWO products of photosynthesis? [2 marks]**

Tick TWO boxes.

- [ ] **Carbon dioxide**
- [ ] **Chlorophyll**
- [ ] **Glucose**
- [ ] **Oxygen**
- [ ] **Water**

A student investigated the effect of light intensity on the rate of photosynthesis.

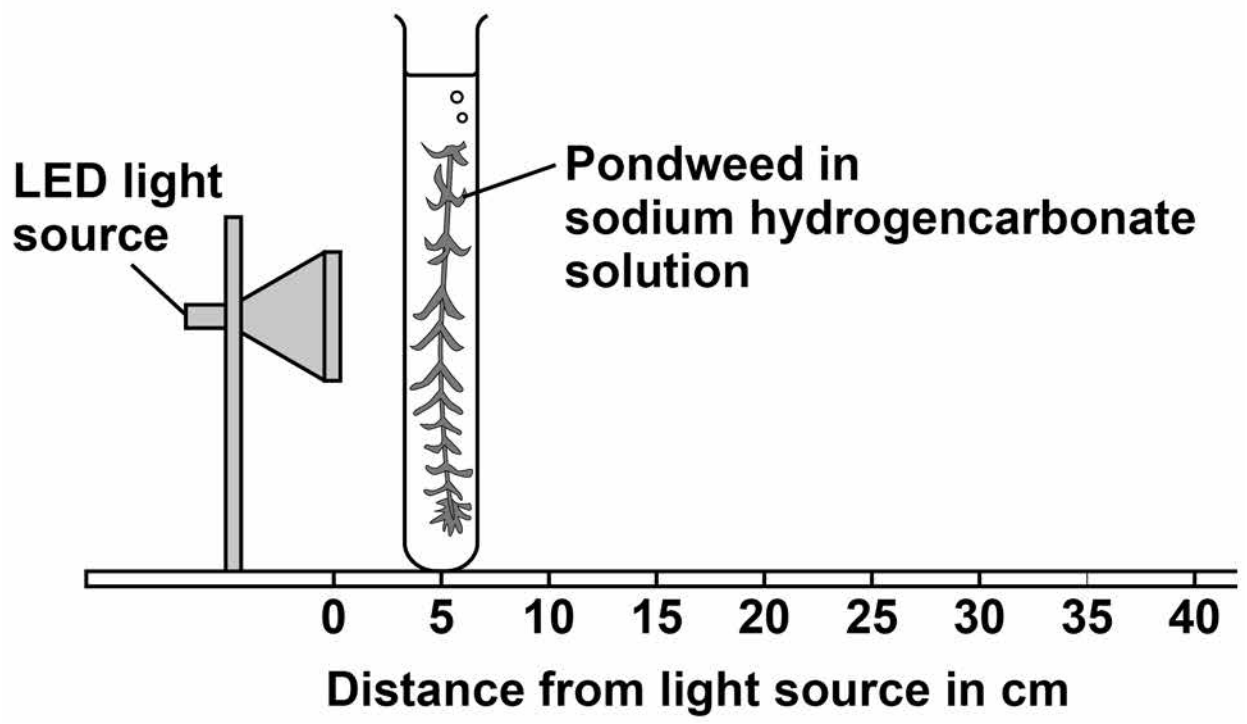

FIGURE 4

FIGURE 4 shows the apparatus.

This is the method used.

1. **Place the pondweed at 5 cm from the light source.**
2. **Measure the rate of photosynthesis by counting the number of bubbles produced in 30 seconds.**
3. **Repeat the investigation with the pondweed at different distances from the light source.**

[Turn over]

0 2 . 2 **How could the student measure the rate of photosynthesis more accurately? [2 marks]**

Tick TWO boxes.

- [ ] **Count the number of bubbles produced in 1 minute**
- [ ] **Measure the change in mass of the pondweed in 30 seconds**
- [ ] **Measure the volume of gas produced in 30 seconds**
- [ ] **Place the pondweed further from the light source**
- [ ] **Use water instead of sodium hydrogencarbonate solution**

0 2 . 3 **The LED light source does NOT get hot.**

Why is this important? [1 mark]

_____

_____

_____

_____

_____

[Turn over]

TABLE 1 shows the student's results.

TABLE 1

Distance of light source from pondweed in cm	Number of bubbles produced in 30 seconds
5	40
10	13
15	5
20	2
25	1
30	0

0 2 . 4 **Calculate the number of bubbles produced in 2 minutes when the light source was 10 cm from the pondweed. [1 mark]**

_____

_____

_____

Number of bubbles produced in 2 minutes = _____

[Turn over]

0 2 . 5

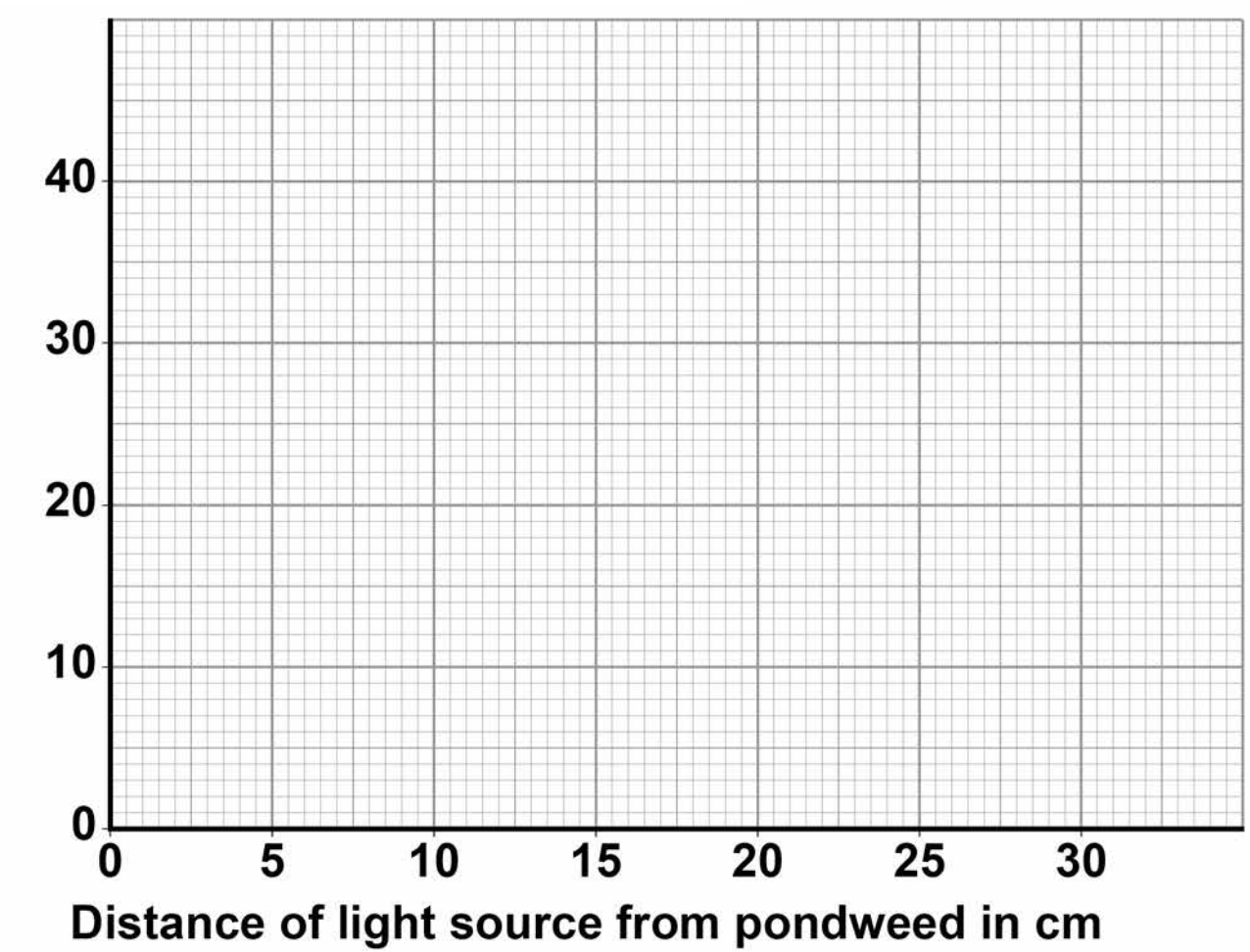

FIGURE 5

Plot the data from TABLE 1 on FIGURE 5.

Draw a line of best fit. [3 marks]

[Turn over]

BLANK PAGE

0 2 . 6 **Give ONE conclusion that can be made from these results.**
[1 mark]

_____

_____

_____

10

[Turn over]

0 3 **A student investigated the effect of different concentrations of sugar solution on pieces of potato.**

This is the method used.

1. **Cut three pieces of potato to the same length.**
2. **Dry each piece on a paper towel.**
3. **Weigh each piece.**
4. **Place each piece in a different concentration of sugar solution.**
5. **Leave all three pieces for 2 hours.**
6. **Remove the three pieces of potato from the solutions.**
7. **Dry each piece on a paper towel.**
8. **Measure the length and mass of each piece of potato.**

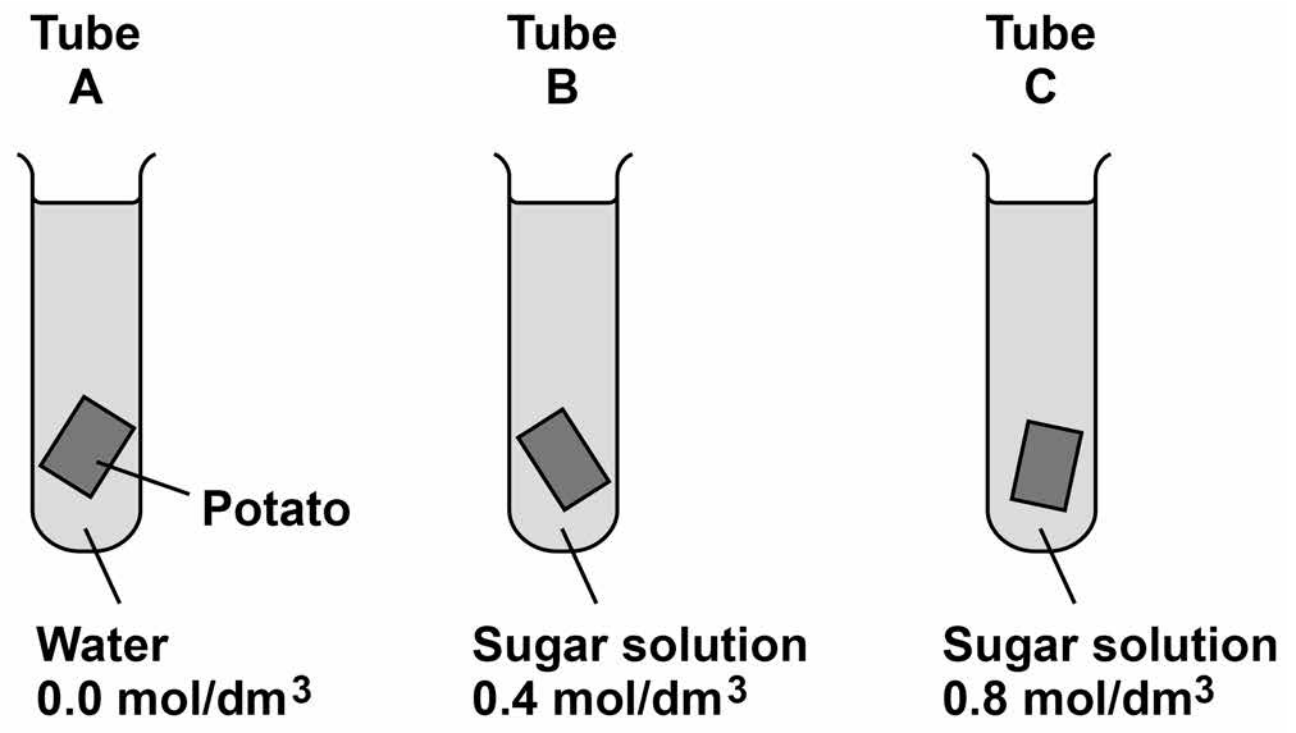

FIGURE 6

FIGURE 6 shows how the investigation was set up.

0 3 . 1 Why did the student dry each piece of potato before weighing it? [1 mark]

_____

_____

_____

[Turn over]

0 3 . 2 **What TWO changes would you expect in the potato in TUBE A after 2 hours? [2 marks]**

Tick TWO boxes.

- [ ] **Breaks into pieces**
- [ ] **Decrease in hardness**
- [ ] **Decrease in size**
- [ ] **Increase in mass**
- [ ] **Increase in length**

0 3 . 3 **Complete the sentences. [3 marks]**

Water moves into and out of cells by a process called _____ .

Water would move _____ the potato cells in TUBE A.

The solution outside the potato in TUBE A is at a _____ concentration than the solution inside the potato cells.

0 3 . 4 **The potato in TUBE B did NOT change.**

Give ONE conclusion that can be made from this observation. [1 mark]

_____

_____

_____

[Turn over]

0 3 . 5

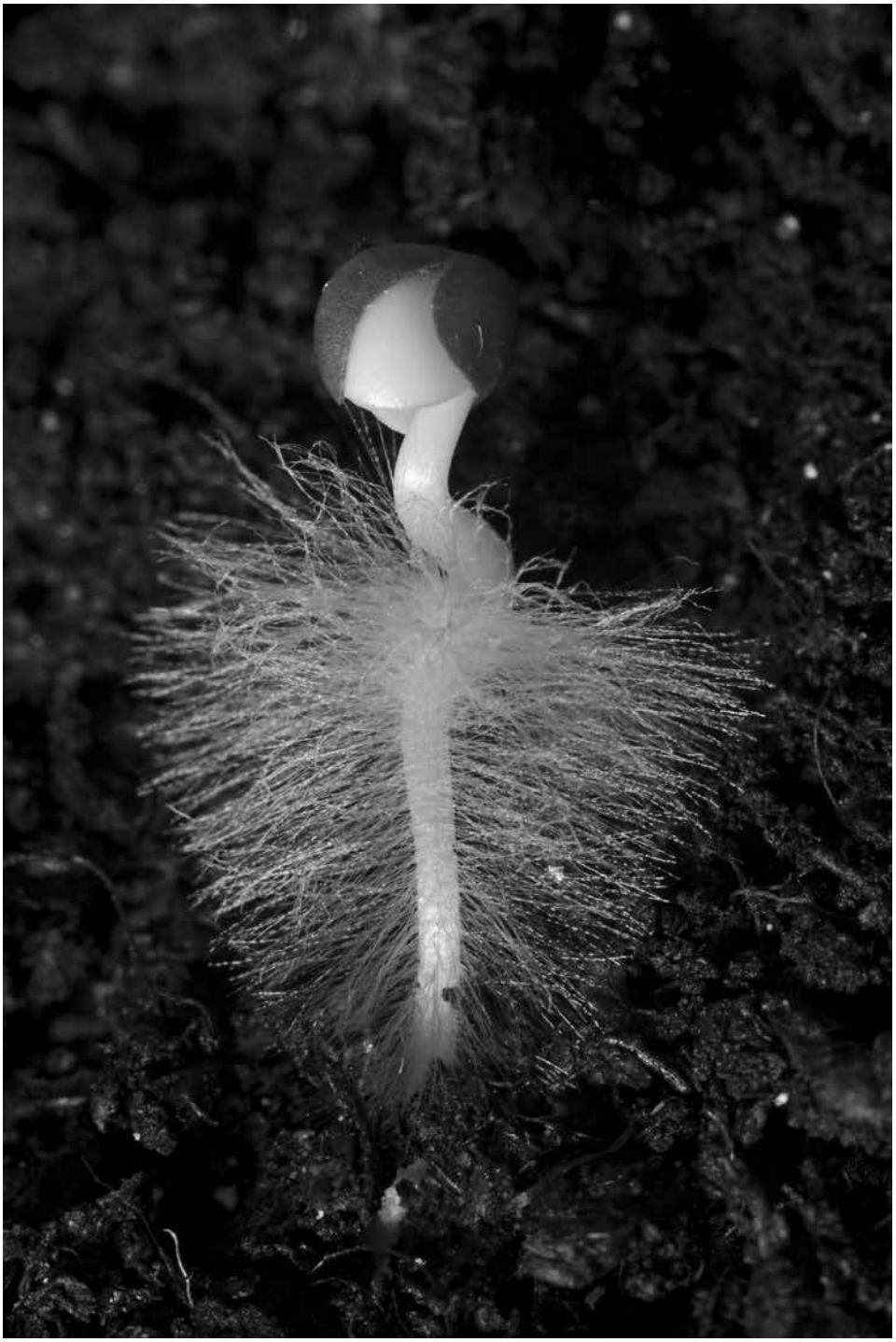

FIGURE 7

FIGURE 7 shows the root of a germinating seed.

Describe TWO ways the root is adapted to absorb water efficiently. [2 marks]

1 _____

_____

_____

2 _____

_____

_____

9

[Turn over]

0 4 **Exercise can improve health.**

A student measured her breathing rate at rest, when walking and when jogging.

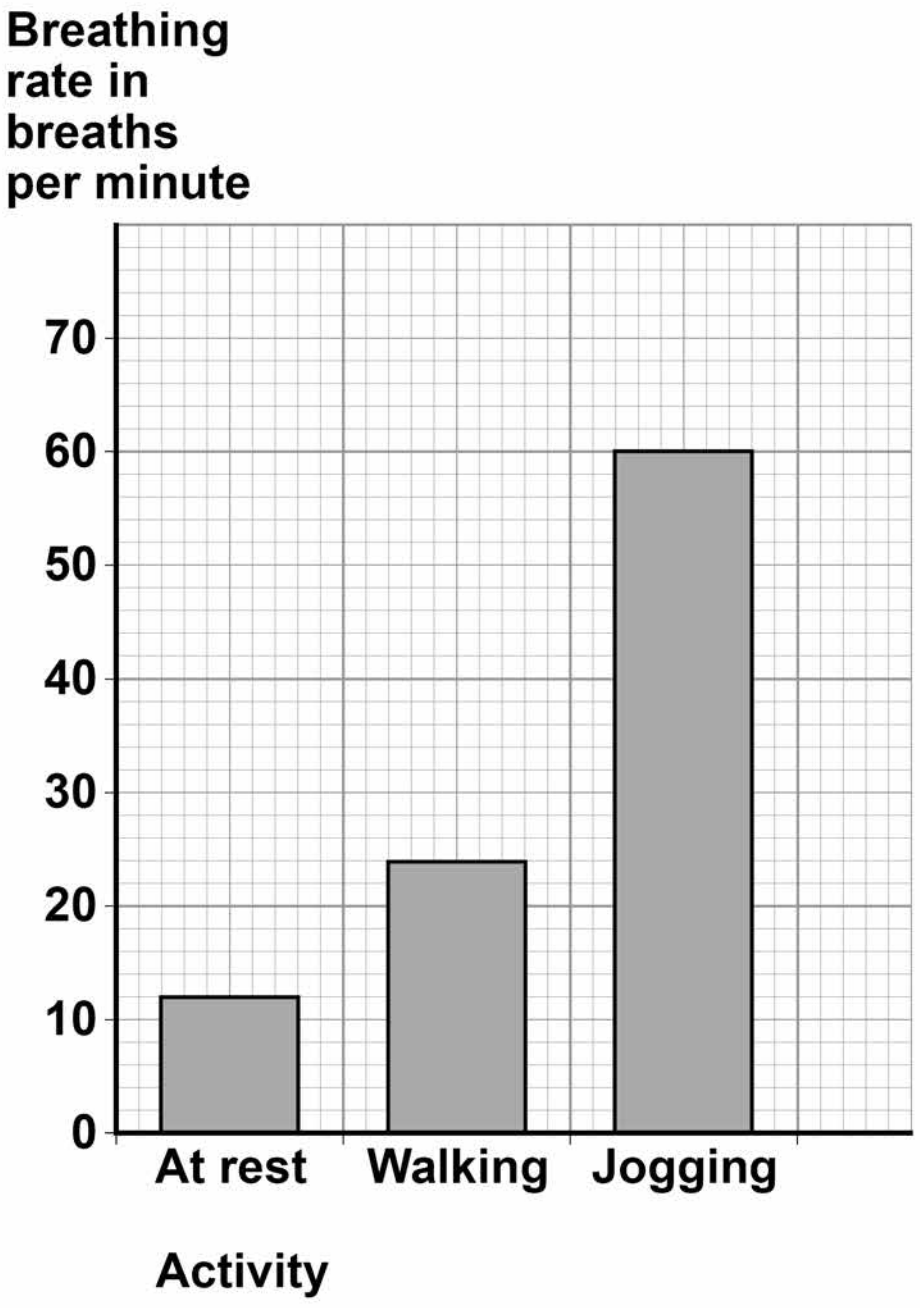

FIGURE 8

FIGURE 8 shows her results.

0 4 . 1 **Compare the breathing rates when doing the THREE different activities.**

Use values from FIGURE 8 in your answer.
[3 marks]

_____

_____

_____

_____

_____

_____

_____

_____

_____

_____

[Turn over]

BLANK PAGE

0 4 . 2 **Explain why the breathing rate changes when doing different activities. [3 marks]**

[Turn over]

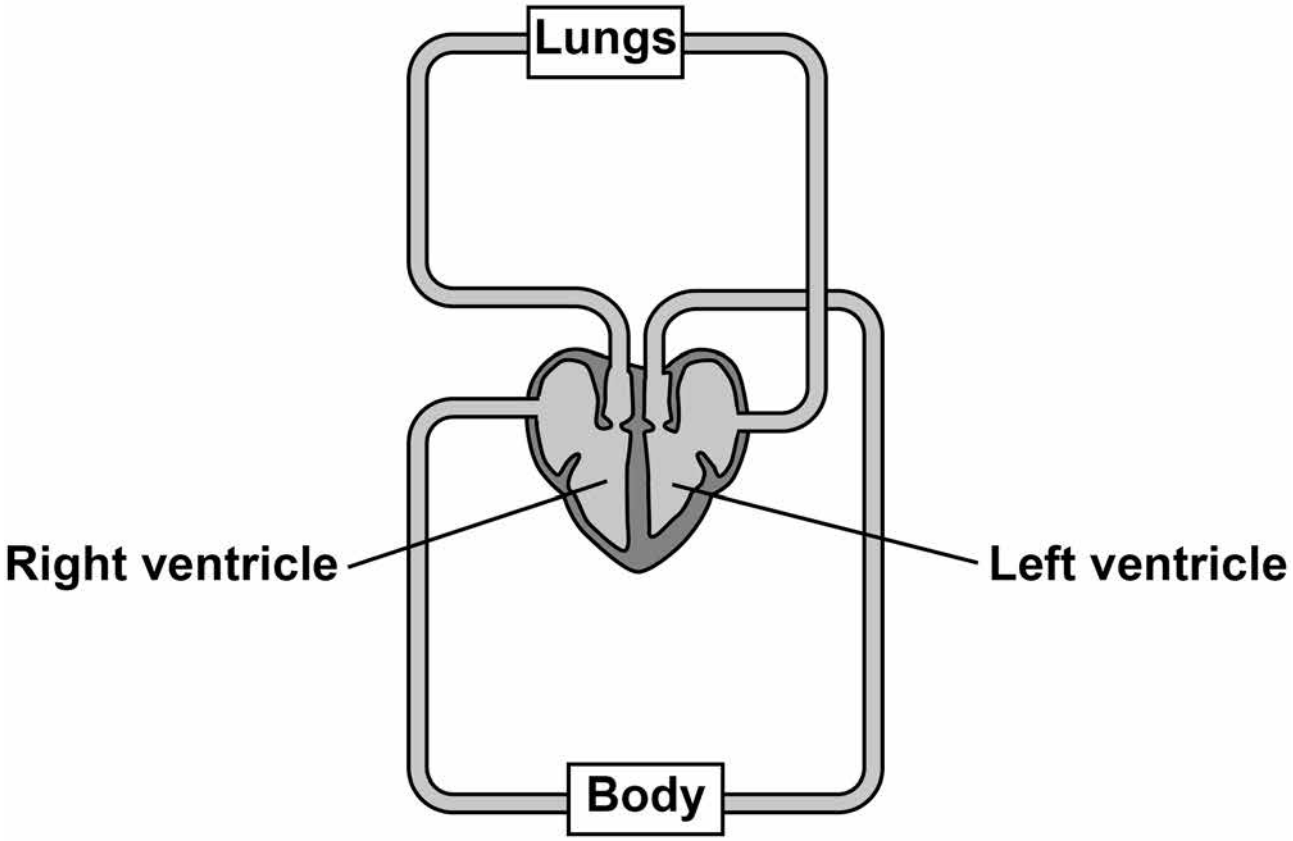

FIGURE 9

FIGURE 9 shows the heart in the circulatory system.

0 4 . 3 The heart is a double pump.

Describe what this means.

Use FIGURE 9 to help you. [2 marks]

_____

_____

_____

0 4 . 4 **The wall of the left ventricle is much thicker than the wall of the right ventricle.**

Suggest ONE reason for this. [1 mark]

0 4 . 5 **People are encouraged to exercise after recovering from a heart attack.**

Suggest ONE reason why. [1 mark]

10

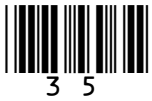

0 5

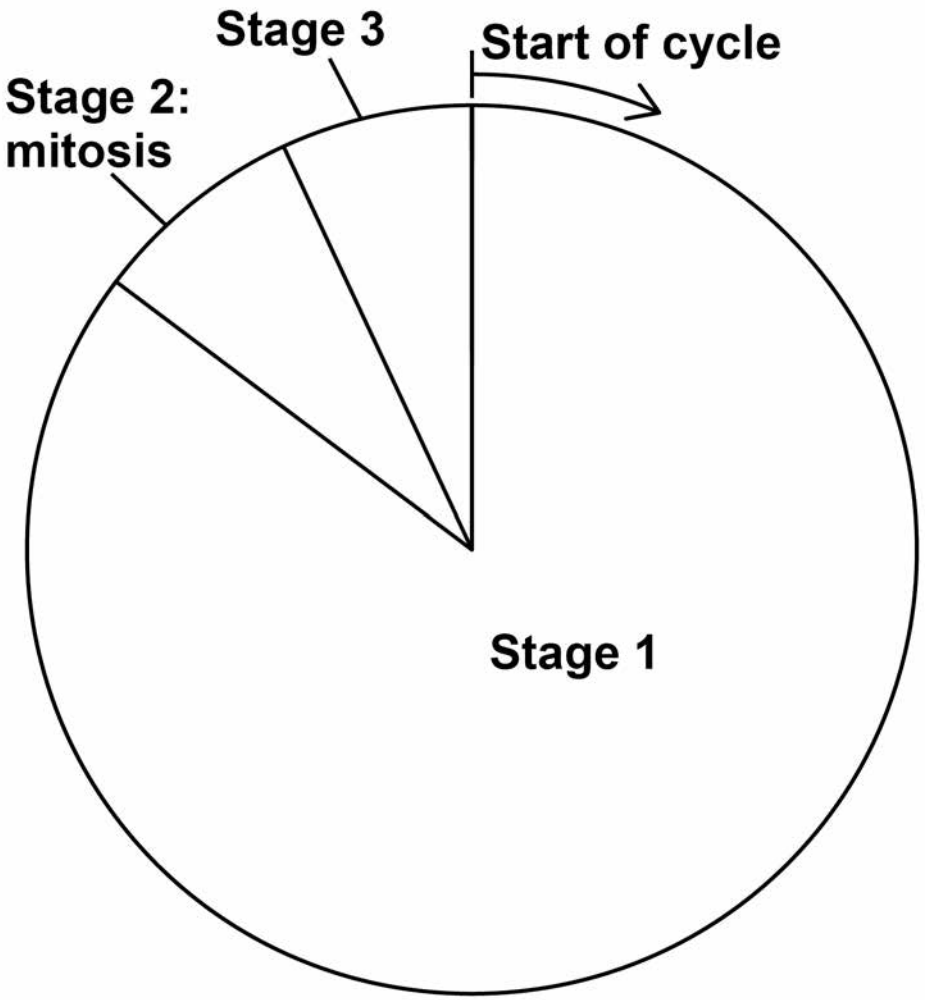

FIGURE 10

Cells divide in a series of stages called the cell cycle.

Stage 2 of the cycle is mitosis.

FIGURE 10 shows a simplified cell cycle for a human body cell.

0 5 . 1 **Draw ONE line from each stage in the cell cycle to what happens during that stage. [2 marks]**

Stage in the cell cycle	What happens during that stage
Stage 1	Nucleus divides
Stage 2	Cell divides into two
Stage 3	Copies of the DNA are made

[Turn over]

0 5 . 2 **The mass of DNA in a human body cell at the start of the cell cycle is 6 picograms.**

What mass of DNA will be in each of the new cells produced by this cell division? [1 mark]

Tick ONE box.

- [ ] **3 picograms**
- [ ] **6 picograms**
- [ ] **9 picograms**
- [ ] **12 picograms**

0 5 . 3 **Stem cells are undifferentiated cells.**

Which statement about stem cells is correct?
[1 mark]

Tick ONE box.

- [ ] **Animal stem cells are found in meristems**
- [ ] **Animal stem cells divide by meiosis**
- [ ] **Meristem cells in plants can differentiate throughout the life of the plant**
- [ ] **Meristem cells in plants can only differentiate into one type of cell**

[Turn over]

Stem cells from human embryos can differentiate into most types of human cell.

Research is being done into the use of embryonic stem cells in medical treatments.

The long-term effects of using embryonic stem cells in patients are not well understood.

In therapeutic cloning, human embryos are produced using a donated human egg cell and a cell from the patient.

- **The embryo produced contains the same genetic information as the patient.**
- **Stem cells are taken from the embryo and stimulated to divide to form cells the patient needs.**
- **The embryo is then destroyed.**

0 5 . 4 **Suggest TWO advantages of therapeutic cloning. [2 marks]**

1 _____

_____

_____

2 _____

_____

_____

0 5 . 5 **Suggest TWO disadvantages of therapeutic cloning. [2 marks]**

1 _____

_____

_____

2 _____

_____

_____

8

[Turn over]

0 6 This question is about cell structures.

0 6 . 1 Draw ONE line from each cell structure to the type of cell where the structure is found.
[2 marks]

Cell Structure	Type of cell where the structure is found
Nucleus	Prokaryotic cells
Permanent vacuole	Plant cells only
Plasmid	Eukaryotic cells

0 6 . 2

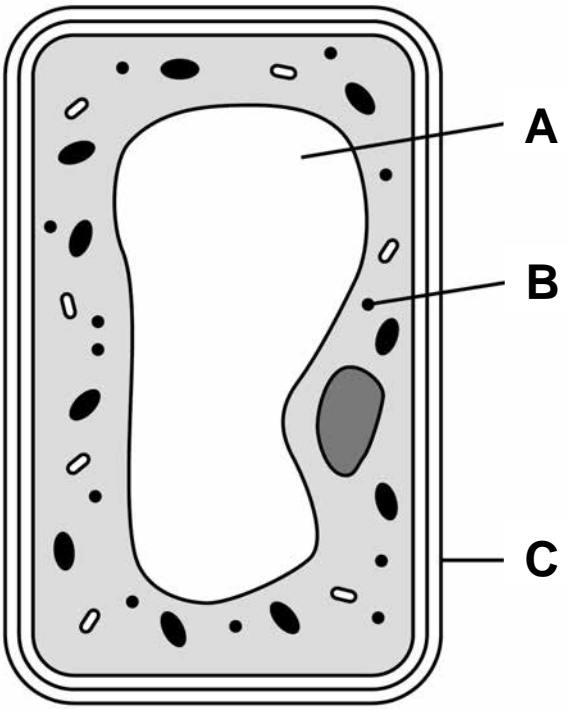

FIGURE 11

FIGURE 11 shows a plant cell.

What are the names of structures A, B and C?
[1 mark]

Tick ONE box.

	Structure A	Structure B	Structure C
☐	Chloroplast	Vacuole	Cell wall
☐	Nucleus	Chloroplast	Cell membrane
☐	Vacuole	Mitochondrion	Cell membrane
☐	Vacuole	Ribosome	Cell wall

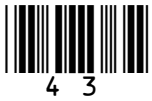

A student observed slides of onion cells using a microscope.

FIGURE 12 shows two of the slides the student observed.

FIGURE 12

SLIDE A

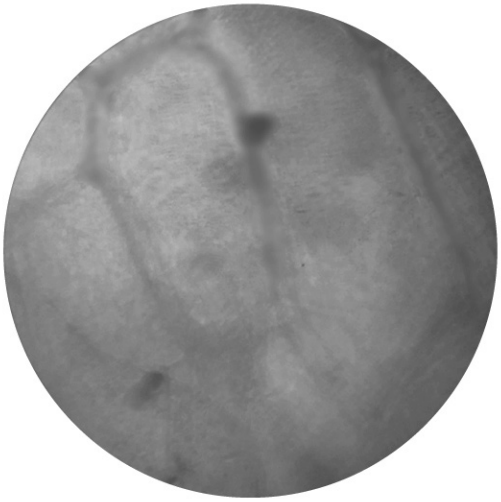

SLIDE B

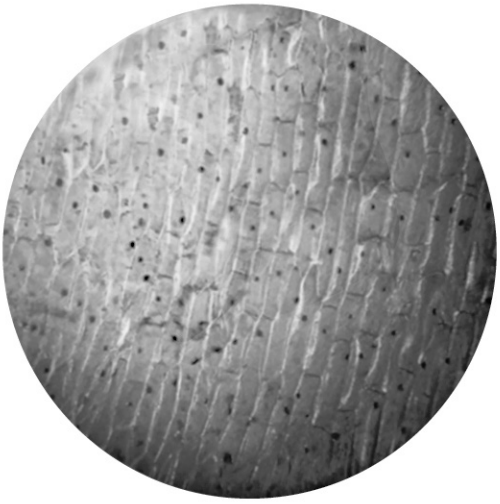

The cells on the slides are NOT clear to see.

0 6 . 3 **Describe how the student should adjust the microscope to see the cells on SLIDE A more clearly. [1 mark]**

0 6 . 4 **Describe how the student should adjust the microscope to see the cells on SLIDE B more clearly. [2 marks]**

[Turn over]

0 6 . 5

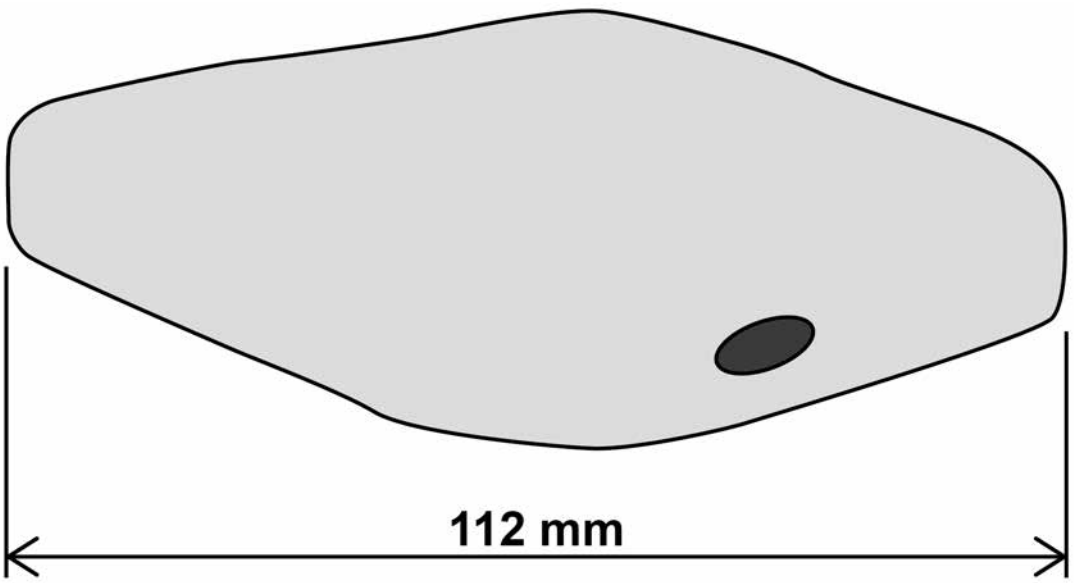

FIGURE 13

The student made the necessary adjustments to get a clear image.

FIGURE 13 shows the student's drawing of one of the cells.

The real length of the cell was 280 micrometres (μm).

Calculate the magnification of the drawing.
[3 marks]

_____

_____

_____

_____

_____

_____

_____

Magnification = × _____

9

[Turn over]

0 7 **Coronary heart disease (CHD) is a non-communicable disease.**

CHD is caused when fatty material builds up in the coronary arteries.

0 7 . 1 **Explain what a non-communicable disease is. [2 marks]**

_____

_____

_____

_____

_____

_____

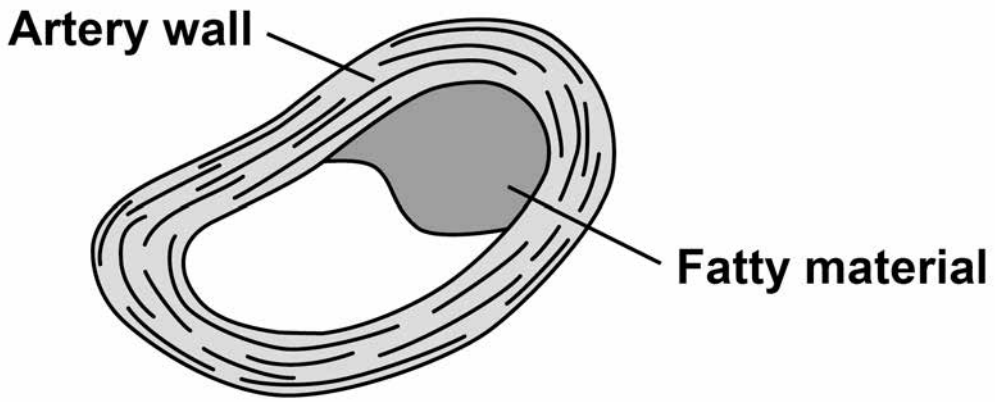

FIGURE 14

FIGURE 14 shows a coronary artery of someone with CHD.

0 7 . 2 Explain how CHD can cause a heart attack.
[3 marks]

[Turn over]

0 7 . 3 **Explain how lifestyle and medical risk factors increase the chance of developing CHD.**
[6 marks]

11

END OF QUESTIONS

There are no questions printed on this page

For Examiner's Use	
Question	Mark
1	
2	
3	
4	
5	
6	
7	
TOTAL	

Copyright information

For confidentiality purposes, from the November 2015 examination series, acknowledgements of third party copyright material will be published in a separate booklet rather than including them on the examination paper or support materials. This booklet is published after each examination series and is available for free download from www.aqa.org.uk after the live examination series.

Permission to reproduce all copyright material has been applied for. In some cases, efforts to contact copyright-holders may have been unsuccessful and AQA will be happy to rectify any omissions of acknowledgements. If you have any queries please contact the Copyright Team, AQA, Stag Hill House, Guildford, GU2 7XJ.

Copyright © 2018 AQA and its licensors. All rights reserved.

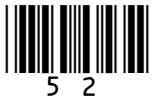