A

AQA

Surname _____

Other Names _____

Centre Number _____

Candidate Number _____

Candidate Signature _____

GCSE MATHEMATICS

H

Higher Tier **Paper 1 Non-Calculator**

8300/1H

Thursday 2 November 2017 **Morning**

Time allowed: 1 hour 30 minutes

For this paper you must have:
- **mathematical instruments.**

You must NOT use a calculator.

At the top of the page, write your surname and other names, your centre number, your candidate number and add your signature.

[Turn over]

N 0 V 1 7 8 3 0 0 1 H 0 1

BLANK PAGE

INSTRUCTIONS

- Use black ink or black ball-point pen. Draw diagrams in pencil.
- Answer ALL questions.
- You must answer the questions in the spaces provided. Do not write on blank pages.
- Do all rough work in this book. Cross through any work you do not want to be marked.

INFORMATION

- The marks for questions are shown in brackets.
- The maximum mark for this paper is 80.
- You may ask for more answer paper, graph paper and tracing paper. These must be tagged securely to this answer book.

ADVICE

- In all calculations, show clearly how you work out your answer.

DO NOT TURN OVER UNTIL TOLD TO DO SO

Answer ALL questions in the spaces provided.

1 Work out $\sqrt{2^6 + 6^2}$

Circle your answer. [1 mark]

10 14 50 100

2 What is 800 million in standard form?
Circle your answer. [1 mark]

800×10^6 8×10^8 8×10^9 0.8×10^{10}

3 Circle the expression that is equivalent to $(4a^5)^2$
[1 mark]

$16a^{10}$ $16a^7$ $8a^{10}$ $8a^7$

4 $y = \frac{10}{x}$

If the value of x doubles, what happens to the value of y?

Circle your answer. [1 mark]

÷ 2 **× 2** **÷ 5** **× 5**

5 (a) Factorise $x^2 - 100$ [1 mark]

_____

_____

Answer _____

[Turn over]

5 (b) **Solve $7x + 6 > 1 + 2x$ [2 marks]**

Answer _____

7

6 **Work out the value of $\left(\sqrt{3}\right)^2 \times \left(\sqrt{2}\right)^2$ [2 marks]**

Answer _____

[Turn over]

7

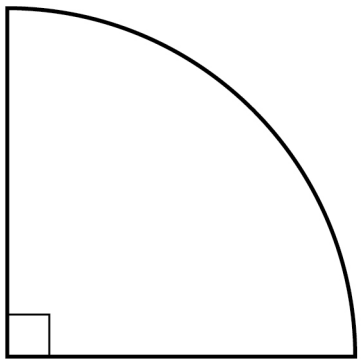

Here is a quarter circle of radius 6 cm

It is not drawn accurately.

6 cm

Work out the area of the quarter circle.

Give your answer in terms of π. [2 marks]

Answer _____ **cm^2**

8 **Three WHOLE numbers are each rounded to the nearest 10**

The sum of the rounded numbers is 70

Work out the MAXIMUM possible sum for the original three numbers. [2 marks]

Answer _____

[Turn over]

9 **Circle the expression for the range of n consecutive integers. [1 mark]**

$\frac{n+1}{2}$ $\quad$ $n - 1$ $\quad$ n $\quad$ $n + 1$

7

10

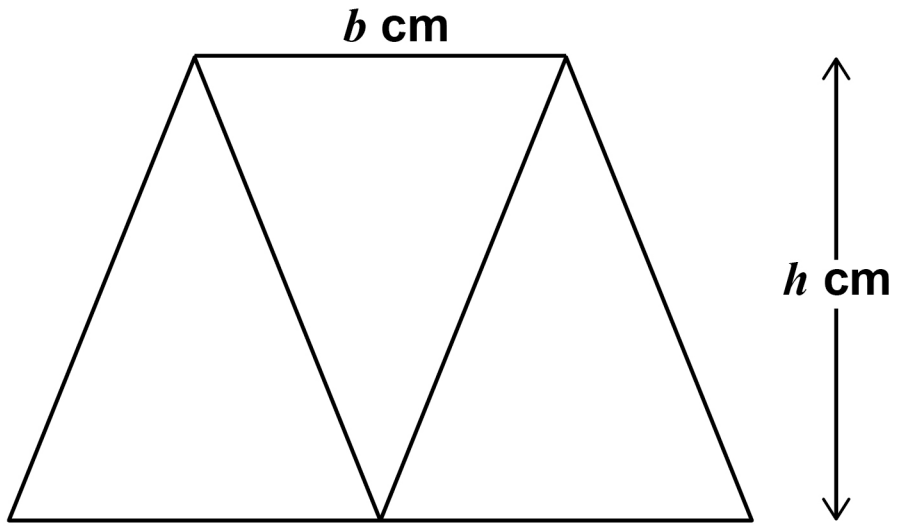

Three identical isosceles triangles are joined to make this trapezium.

They are not drawn accurately.

Each triangle has base b cm and perpendicular height h cm

10 (a) **Work out an expression, in terms of b and h, for the area of the trapezium.**

Give your answer in its simplest form. [2 marks]

_____

_____

_____

_____

_____

_____

Answer _____ **cm^2**

[Turn over]

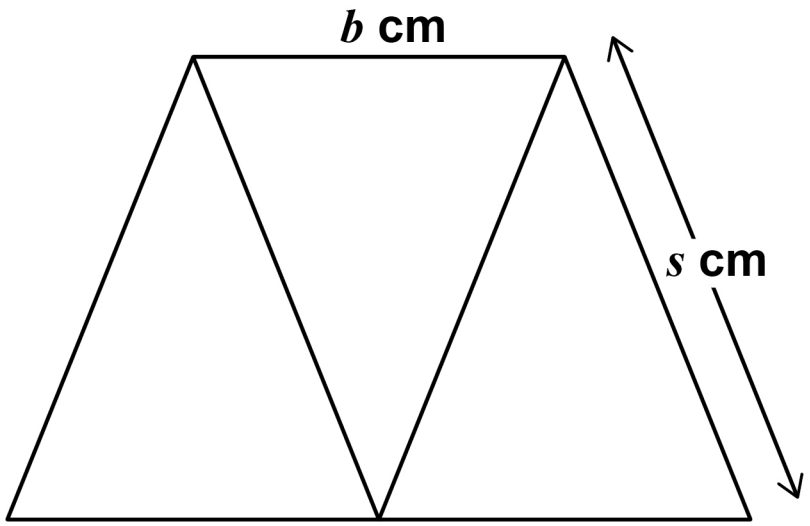

10 (b) **This diagram shows the same trapezium.**

It is not drawn accurately.

$b : s = 2 : 3$

Work out an expression, in terms of b, for the perimeter of the trapezium. [2 marks]

Answer _____ **cm**

4

[Turn over]

11

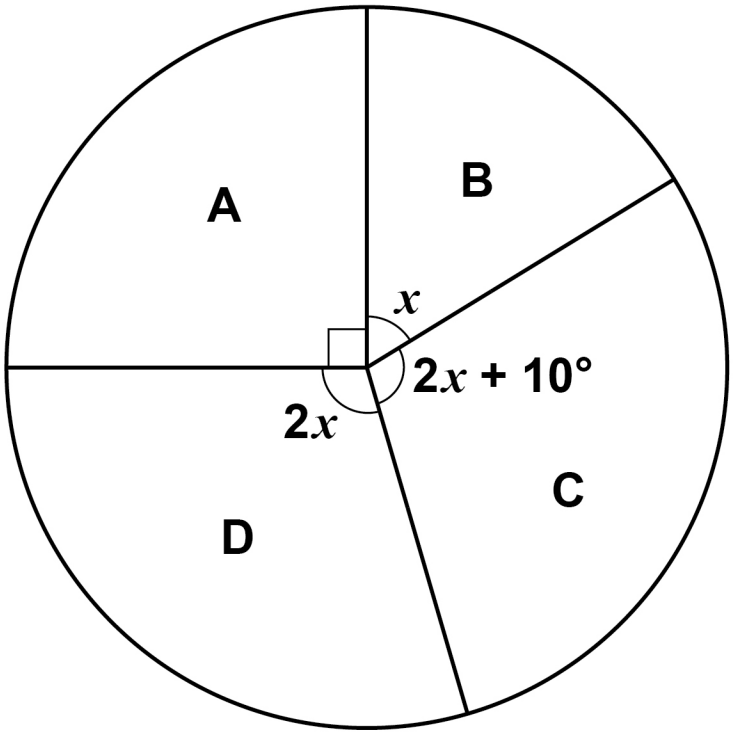

The four candidates in an election were A, B, C and D.

The pie chart shows the proportion of votes for each candidate.

It is not drawn accurately.

Proportion of votes

Work out the probability that a person who voted, chosen at random, voted for C. [4 marks]

Answer _____

12 **Use approximations to 1 significant figure to estimate the value of**

$$\frac{0.526 \times 39.6^2}{\sqrt{97.65}}$$

You MUST show your working. [3 marks]

Answer _____

7

13 $x : y = 7 : 4$

$x + y = 88$

Work out the value of $x - y$ [3 marks]

Answer _____

[Turn over]

14

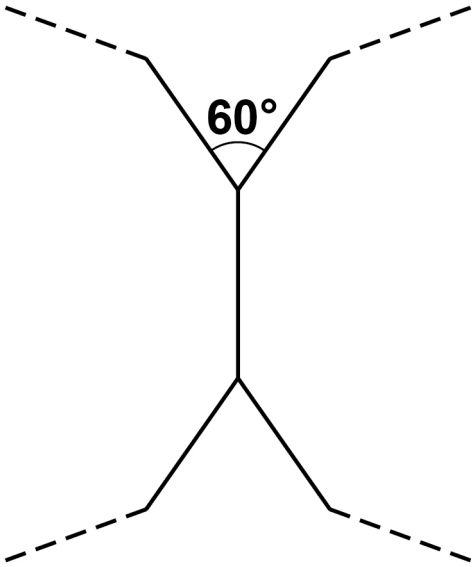

Two congruent regular polygons are joined together.

They are not drawn accurately.

Work out the number of sides on each polygon.
[3 marks]

Answer _____

6

[Turn over]

15 Meal Deal

Choose one sandwich, one drink and one snack

There are

7 different sandwiches

5 different drinks

and

3 different snacks.

15 (a) How many different Meal Deal combinations are there? [2 marks]

_____

_____

_____

Answer _____

15 (b) **Two of the sandwiches have cheese in them.**

Three of the drinks are fizzy.

Eva picks a Meal Deal at random.

Work out the probability that the sandwich has cheese in it AND the drink is fizzy.

Give your answer as a fraction. [2 marks]

Answer _____

[Turn over]

16

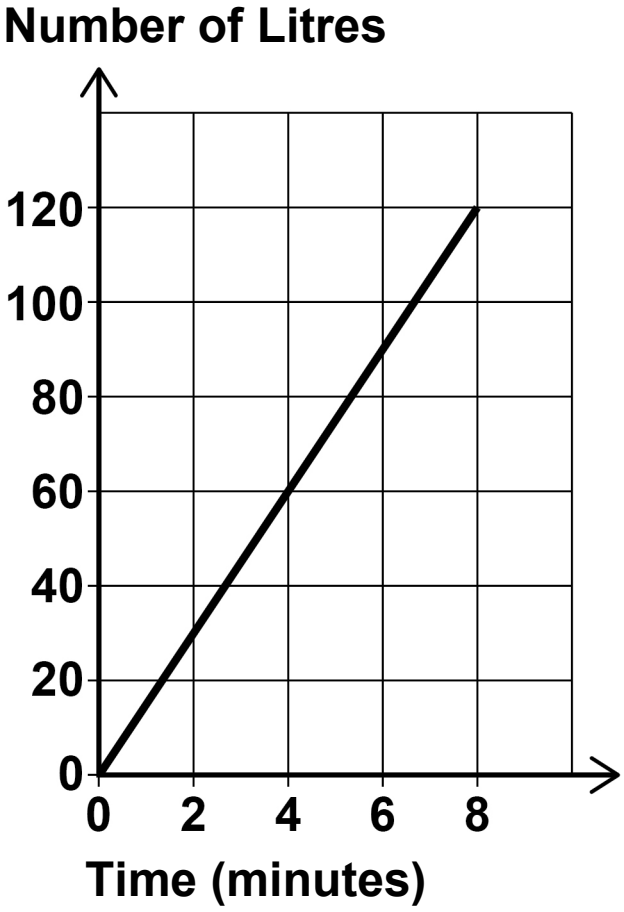

Water is poured into a tank.

The graph shows the number of litres of water in the tank.

How much water is poured into the tank each minute?

Circle your answer. [1 mark]

1.5 litres **15 litres** **30 litres** **120 litres**

5

17 **A and B are SIMILAR solids.**

Solid	length (cm)
A	l
B	$2l$

Alex says,

"The volume of B is double the volume of A because the length of B is double the length of A."

Is he correct?

Tick a box.

Yes ☐

No ☐

Give a reason for your answer. [1 mark]

_____

_____

_____

[Turn over]

18 **Circle the TWO roots of $(2x + 3)(5x - 2) = 0$**
[1 mark]

$-\frac{3}{2}$ $\quad$ $-\frac{2}{5}$ $\quad$ $\frac{2}{5}$ $\quad$ $\frac{3}{2}$

19

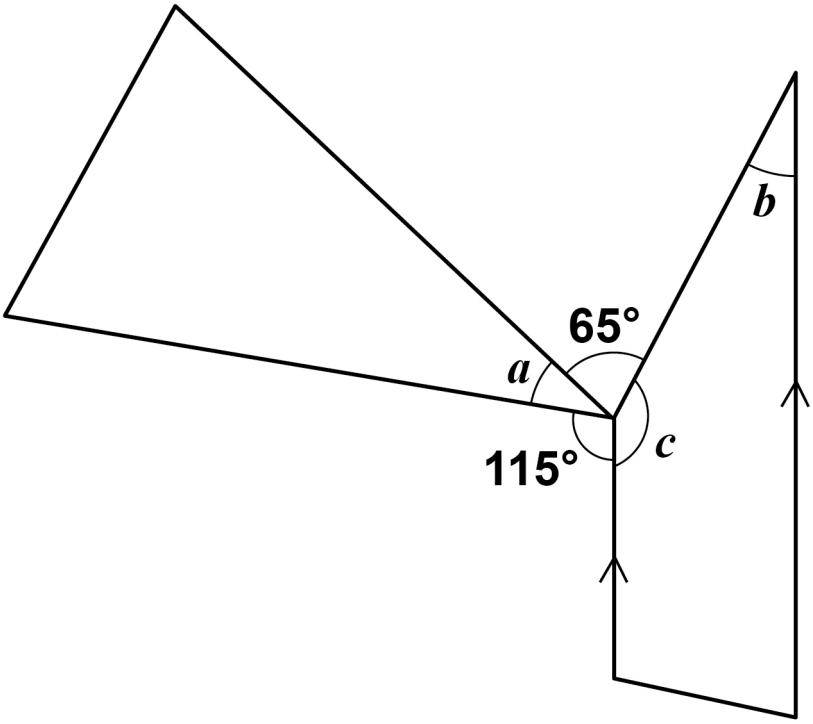

The diagram shows a triangle and a trapezium.

It is not drawn accurately.

Prove that $a = b$ [3 marks]

5

[Turn over]

20 **In one month, the number of hours of exercise taken by 10 people are**

4 7 2 8 6 5 1 82 3 9

Which is the appropriate average to use in this situation?

Tick a box.

☐ **Mean**

☐ **Median**

☐ **Mode**

Give one reason for each of the other two averages as to why they are NOT appropriate. [2 marks]

Reason 1 _____

_____

_____

Reason 2 _____

_____

_____

[Turn over]

21

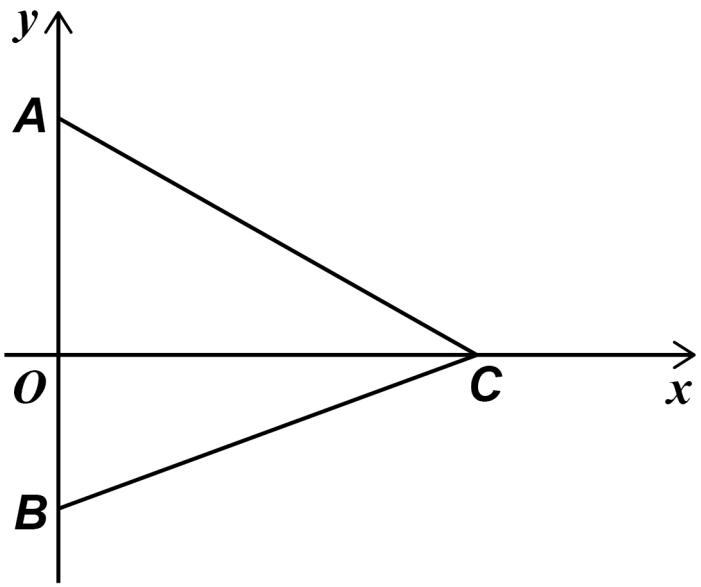

***A*, *B* and *C* are points on the axes as shown.**

The diagram is not drawn accurately.

The area of triangle *ABC* is 28 square units.

Work out possible coordinates for *A*, *B* and *C*.
[2 marks]

_____

_____

_____

_____

_____

_____

A **(_____ , _____)**

B **(_____ , _____)**

C **(_____ , _____)**

4

22 **Here is some information about the miles per gallon of 60 cars.**

Miles per gallon, x	Frequency
$40 < x \leqslant 50$	6
$50 < x \leqslant 60$	16
$60 < x \leqslant 70$	28
$70 < x \leqslant 80$	10

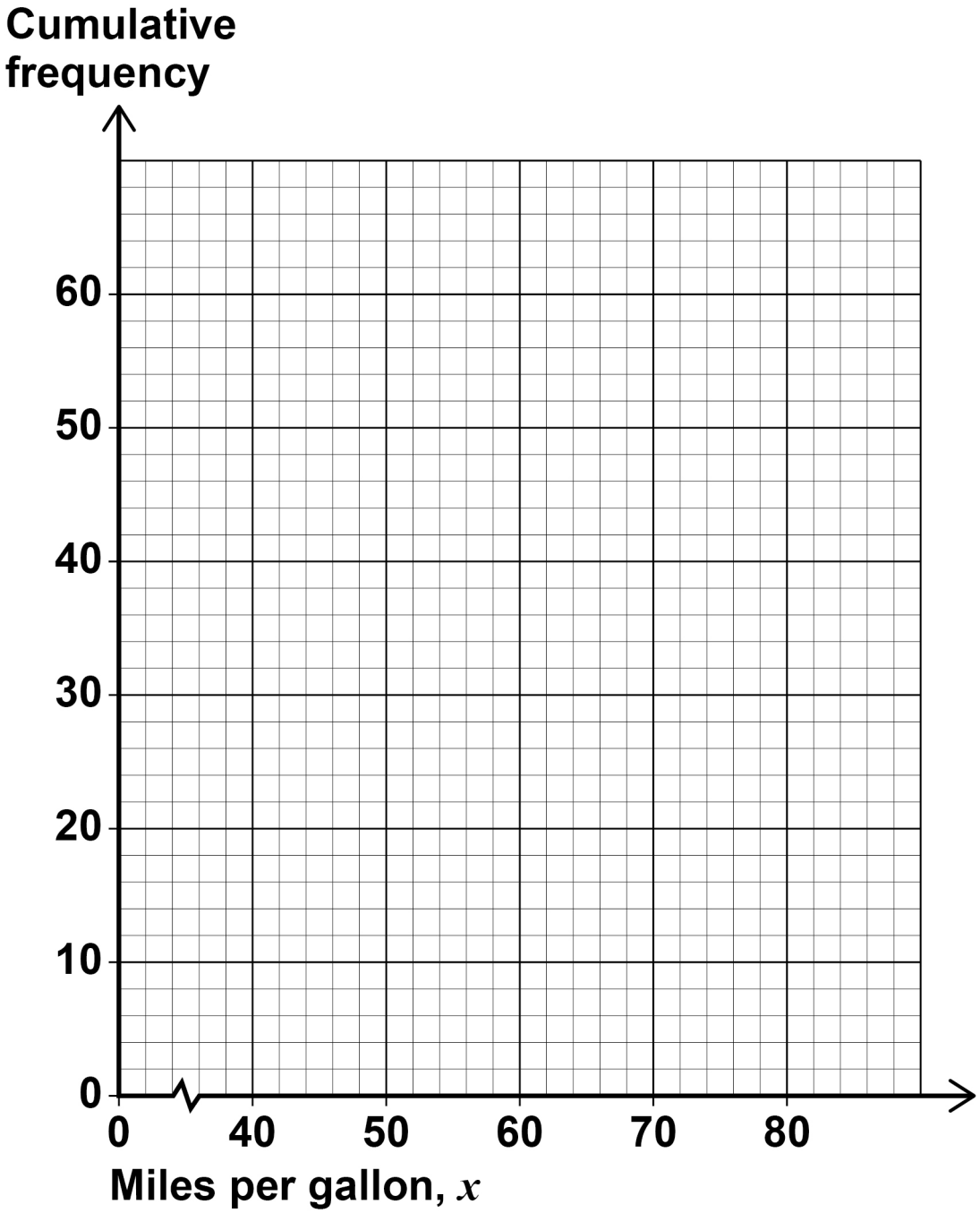

22 (a) Draw a cumulative frequency graph. [3 marks]

[Turn over]

BLANK PAGE

22 (b) **Use the graph, on page 31, to work out the interquartile range. [2 marks]**

_____

_____

_____

_____

_____

Answer _____ **miles per gallon**

23 **The equation of a curve is** $y = (x + 3)^2 + 5$

Circle the coordinates of the turning point.
[1 mark]

(5, 3) **(5, –3)** **(3, 5)** **(–3, 5)**

6

[Turn over]

24

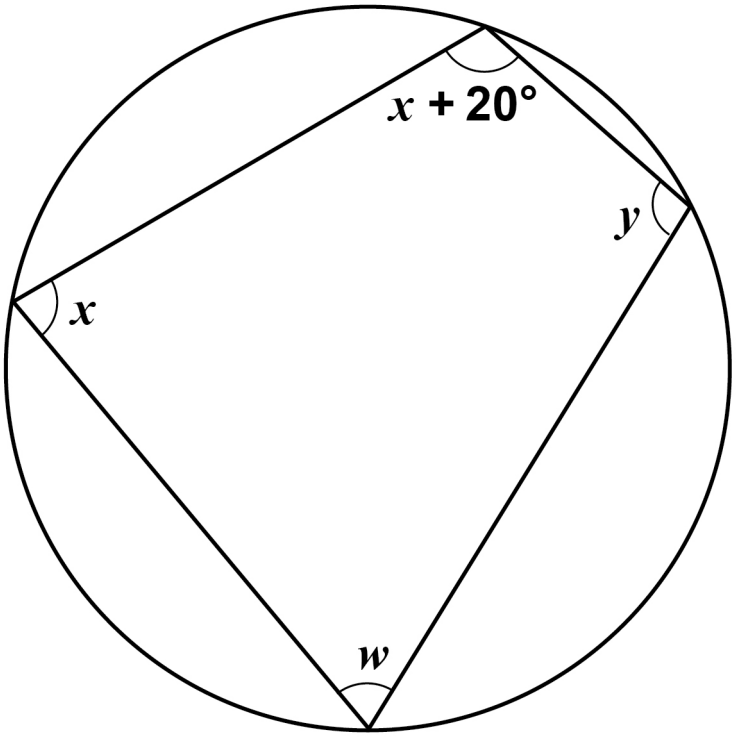

Here is a cyclic quadrilateral.

It is not drawn accurately.

$x : y = 5 : 7$

Work out the size of angle w. [4 marks]

Answer _____ **degrees**

[Turn over]

BLANK PAGE

25 **15 machines work at the same rate.**

Together, the 15 machines can complete an order in 8 hours.

3 of the machines break down after working for 6 hours.

The other machines carry on working until the order is complete.

In total, how many hours does EACH of the other machines work? [3 marks]

Answer _____ **hours**

7

26 (a) $0.\dot{7} = \frac{7}{9}$

Use this fact to show that $0.0\dot{7} = \frac{7}{90}$ **[1 mark]**

26 (b) **Using part (a) or otherwise, convert $0.2\dot{7}$ to a fraction.**

Give your answer in its simplest form. [3 marks]

Answer _____

[Turn over]

27 **There are 11 pens in a box.**

8 are black and 3 are red.

Two pens are taken out at random WITHOUT replacement.

Work out the probability that the two pens are the SAME colour. [4 marks]

Answer _____

8

[Turn over]

28

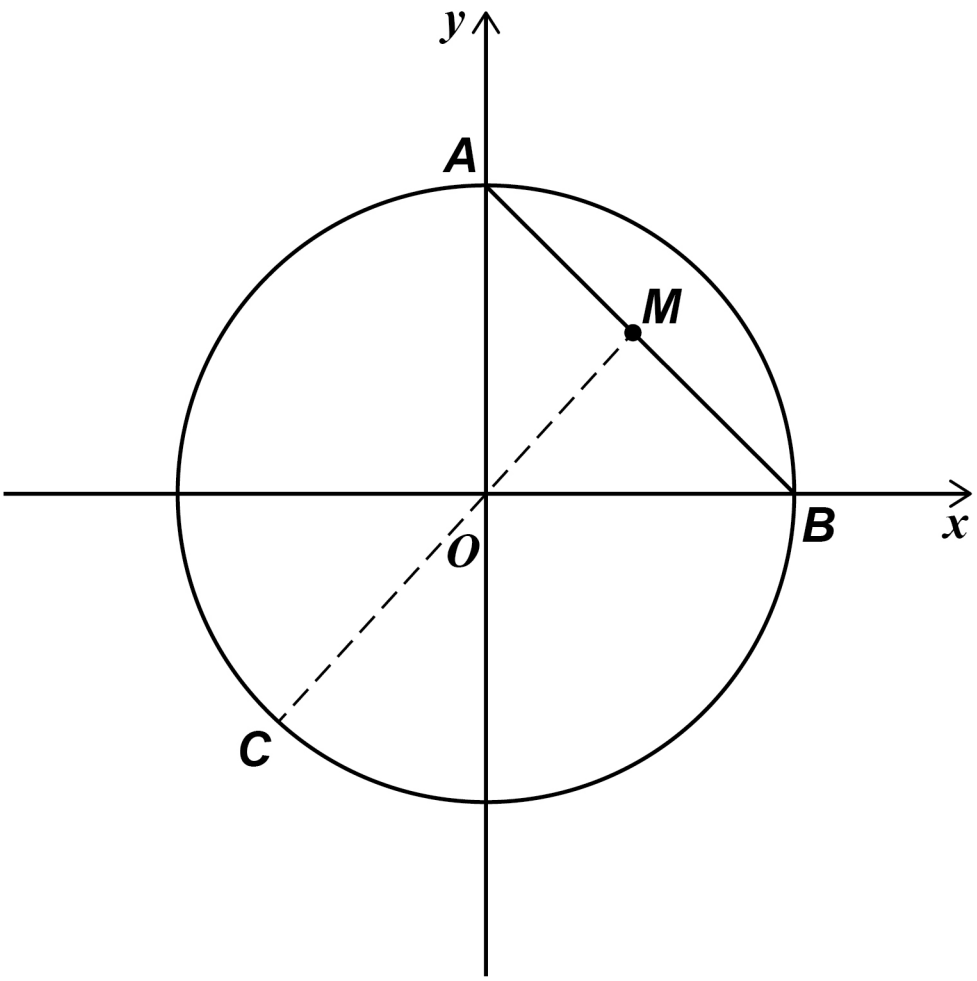

***A*, *B* and *C* are points on the circle $x^2 + y^2 = 36$ as shown.**

***A* is on the y-axis.**

***B* is on the x-axis.**

***M* is the midpoint of *AB*.**

***COM* is a straight line.**

28 (a) Show that the coordinates of *A* are (0, 6)
[1 mark]

_____

_____

_____

28 (b) Work out the coordinates of *B*. [1 mark]

_____

_____

_____

Answer (_____ , _____)

[Turn over]

BLANK PAGE

28 (c) **Show that the equation of the straight line passing through *C*, *O* and *M* is $y = x$ [2 marks]**

28 (d) **Work out the coordinates of *C*.**
Give your answers in surd form. [3 marks]

Answer (_____ , _____)

7

[Turn over]

29

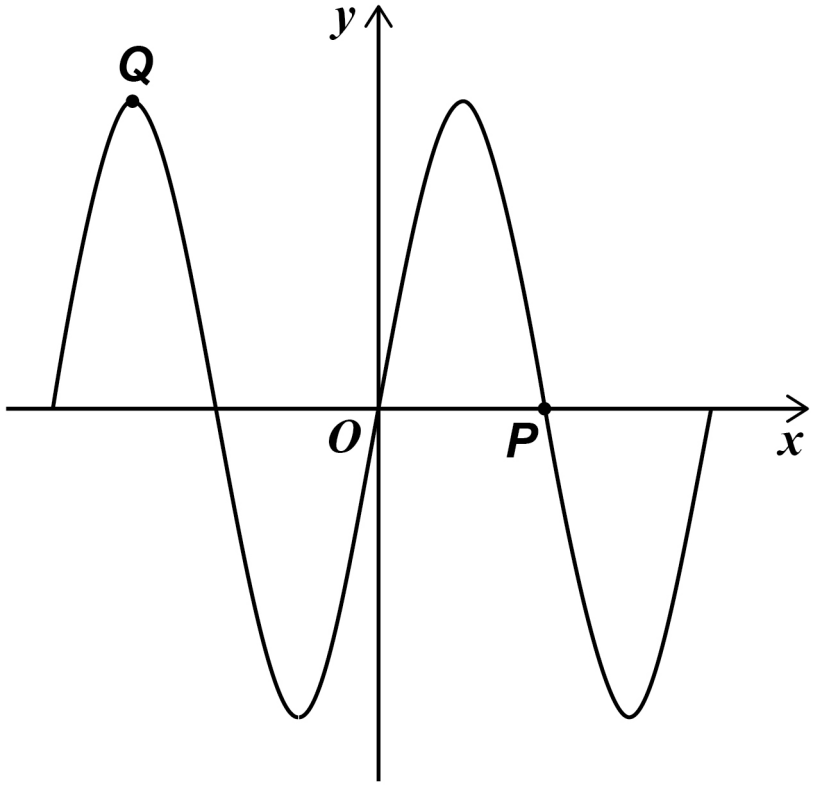

Here is a sketch of $y = \sin x°$ for $-360 \leqslant x \leqslant 360$

29 (a) Write down the coordinates of *P*. [1 mark]

Answer (_____ , _____)

29 (b) Write down the coordinates of *Q*. [1 mark]

Answer (_____ , _____)

[Turn over]

30 (a) **Work out the value of $81^{-\frac{1}{4}}$** **[2 marks]**

Answer _____

30 (b) **Write 16×8^{2x} as a power of 2 in terms of x.**
[3 marks]

Answer _____

7

END OF QUESTIONS

There are no questions printed on this page

For Examiner's Use	
Pages	Mark
4-6	
7-10	
10-13	
14-16	
17-19	
20-22	
23-25	
26-29	
30-33	
34-37	
38-41	
42-45	
46-49	
TOTAL	

Copyright information

For confidentiality purposes, from the November 2015 examination series, acknowledgements of third party copyright material will be published in a separate booklet rather than including them on the examination paper or support materials. This booklet is published after each examination series and is available for free download from www.aqa.org.uk after the live examination series.

Permission to reproduce all copyright material has been applied for. In some cases, efforts to contact copyright-holders may have been unsuccessful and AQA will be happy to rectify any omissions of acknowledgements. If you have any queries please contact the Copyright Team, AQA, Stag Hill House, Guildford, GU2 7XJ.

Copyright © 2017 AQA and its licensors. All rights reserved.