A

AQA

Surname _____

Other Names _____

Centre Number _____

Candidate Number _____

Candidate Signature _____

GCSE
MATHEMATICS

F

Foundation Tier Paper 2 Calculator

8300/2F

Thursday 7 June 2018 Morning

Time allowed: 1 hour 30 minutes

At the top of the page, write your surname and other names, your centre number, your candidate number and add your signature.

[Turn over]

JUN1883002F01

For this paper you must have:
- **a calculator**
- **mathematical instruments.**

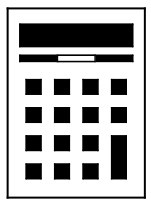

INSTRUCTIONS

- **Use black ink or black ball-point pen. Draw diagrams in pencil.**
- **Answer ALL questions.**
- **You must answer the questions in the spaces provided. Do not write on blank pages.**
- **Do all rough work in this book. Cross through any work you do not want to be marked.**

INFORMATION

- The marks for questions are shown in brackets.
- The maximum mark for this paper is 80.
- You may ask for more answer paper, graph paper and tracing paper. These must be tagged securely to this answer book.

ADVICE

- In all calculations, show clearly how you work out your answer.

DO NOT TURN OVER UNTIL TOLD TO DO SO

Answer ALL questions in the spaces provided

1 Circle the expression that can be written as $2y$ [1 mark]

$y + y$ $\qquad$ y^2

$2 + y$ $\qquad$ $y \times y$

2 Circle the decimal that is greater than $\frac{3}{10}$ and less than $\frac{2}{5}$

[1 mark]

0.32 $\qquad$ 0.035

0.4 $\qquad$ 0.24

3 What is 625 as a power of 5 ?
Circle your answer. [1 mark]

5^{3} 5^{4}

5^{5} 5^{125}

4

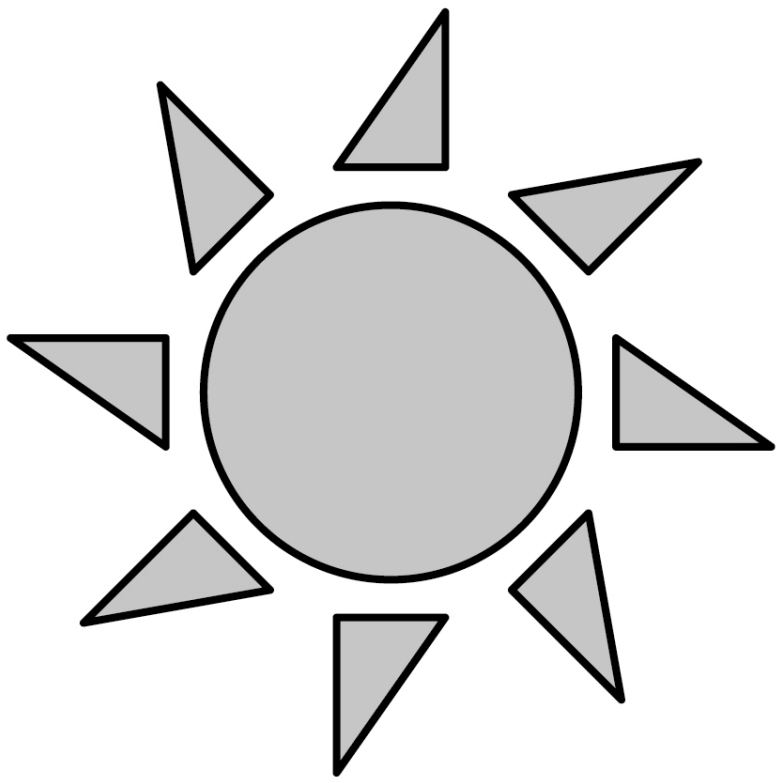

Circle the order of rotational symmetry of this drawing.
[1 mark]

0 2 4 8

[Turn over]

5 **Work out the value of**

$3^6 - \sqrt{841}$ **[2 marks]**

Answer

6

BLANK PAGE

[Turn over]

6 **Gemma has four groups of friends on a social media site.**

The table shows the number of friends in each group.

Group	Number of friends
Family	8
Netball	8
School	26
Guides	11

6 (a) **Which group is the mode?**
[1 mark]

Answer _____

6 (b) **Gemma wants a pictogram to show the information.**

She has drawn the first two rows.

Complete the pictogram.
Remember to complete the key.
[3 marks]

Key: ○ represents _____ friends

Family	○ ○
Netball	○ ○
School	
Guides	

[Turn over]

7 e **is 3 MORE than** d**.**
f **is 5 LESS than** d**.**

7 (a) Write an expression for e **in terms of** d**. [1 mark]**

Answer _____

7 (b) Write an expression for f **in terms of** d**. [1 mark]**

Answer _____

7 (c) Work out $e - f$
Simplify your answer. [2 marks]

_____

_____

_____

_____

Answer _____

8

8 **The numbers 1 to 12 are put in a grid.**

2, 4, 5, 7, 10 and 12 are shown.

		5	10
12			
4			
7		2	

Each of the four sides of the grid must add up to 26

Complete the grid using the numbers

1, 3, 6, 8, 9 and 11

[3 marks]

[Turn over]

9 **In this question, use**
1 foot = 12 inches
1 inch = 2.5 centimetres
Change 5 feet 8 inches
to centimetres. [3 marks]

Answer _____ **cm**

10 **Which of these numbers has EXACTLY FOUR factors?**

Circle your answer. [1 mark]

4 **8** **12** **16**

7

[Turn over]

11 **Nick has a 6-digit code.**

He remembers it as three 2-digit numbers.

The first number is between 10 and 20

The second number is 3 times the first number.

The third number is 5 times the first number.

All six digits are DIFFERENT.

Work out the code. [3 marks]

Answer _____ _____ _____ _____ _____ _____

12 How many minutes are there in

$5\frac{1}{4}$ hours?

Circle your answer. [1 mark]

315 325 515 525

[Turn over]

13 Here is a formula for the amount of water needed to cook rice.

$w = 1.5r + 0.5$

w is the number of cups of water needed

r is the number of cups of rice to be cooked

13 (a) How many cups of water are needed to cook 7 cups of rice?
[2 marks]

Answer _____

13 (b) **How many cups of rice can be cooked with 20 cups of water? [3 marks]**

Answer _____

9

[Turn over]

14 (a) **Use your calculator to work out**
$9.95^2 \times 29.8$
Give your answer as a decimal.
Write down your full calculator display. [1 mark]

Answer _____

14 (b) **Is your answer to part (a) sensible?**
Use approximations to decide.
You MUST show your working.
[3 marks]

Tick a box.

☐ **Sensible** ☐ **Not sensible**

15

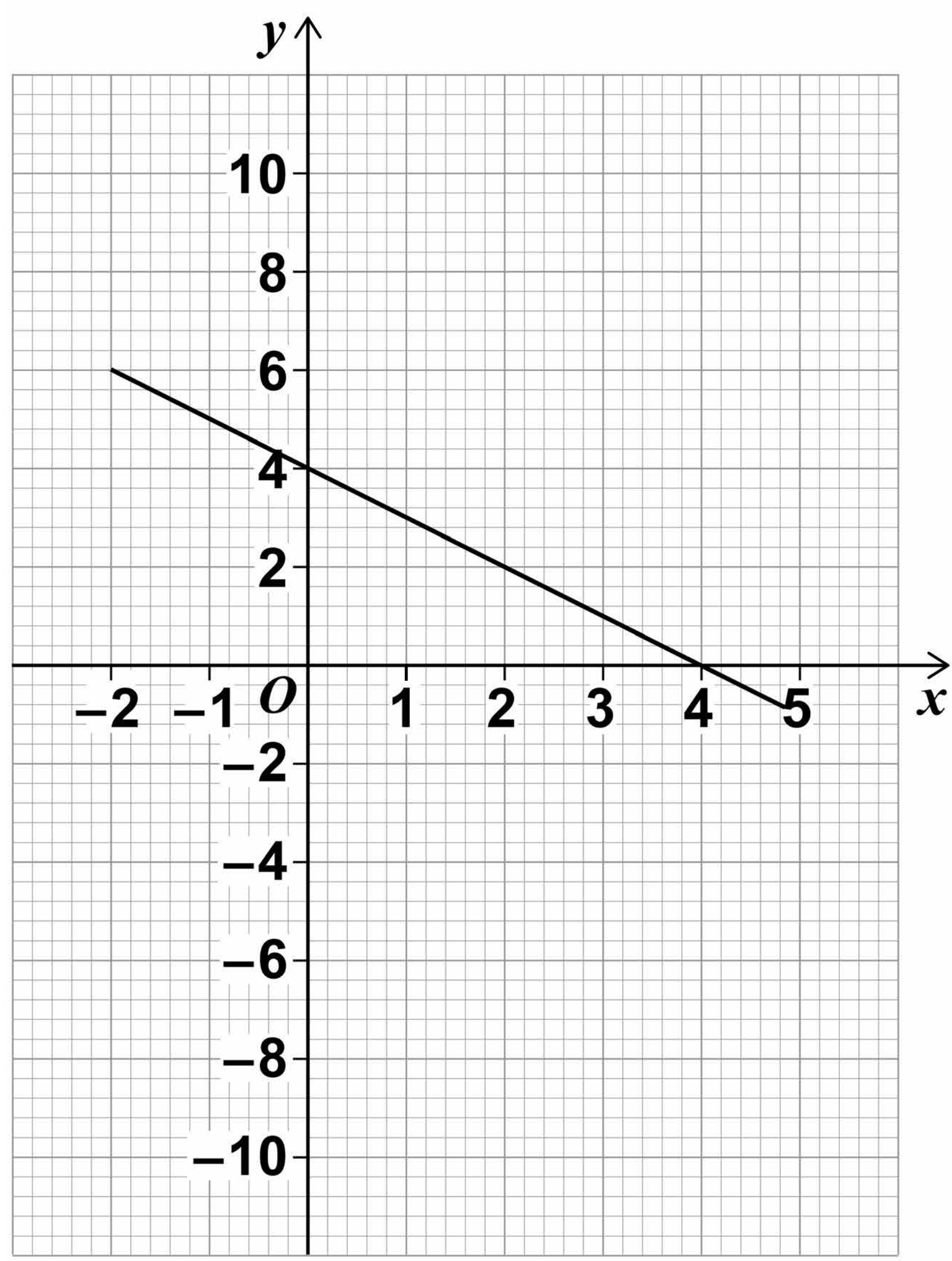

The graph of $y = 4 - x$ for values of x from -2 to 5 is shown on the grid opposite.

15 (a) On the grid, draw the graph of $y = 2x - 5$ for values of x from -2 to 5 [3 marks]

15 (b) Use your graph to solve $2x - 5 = 4 - x$ [1 mark]

$x =$ _____

8

[Turn over]

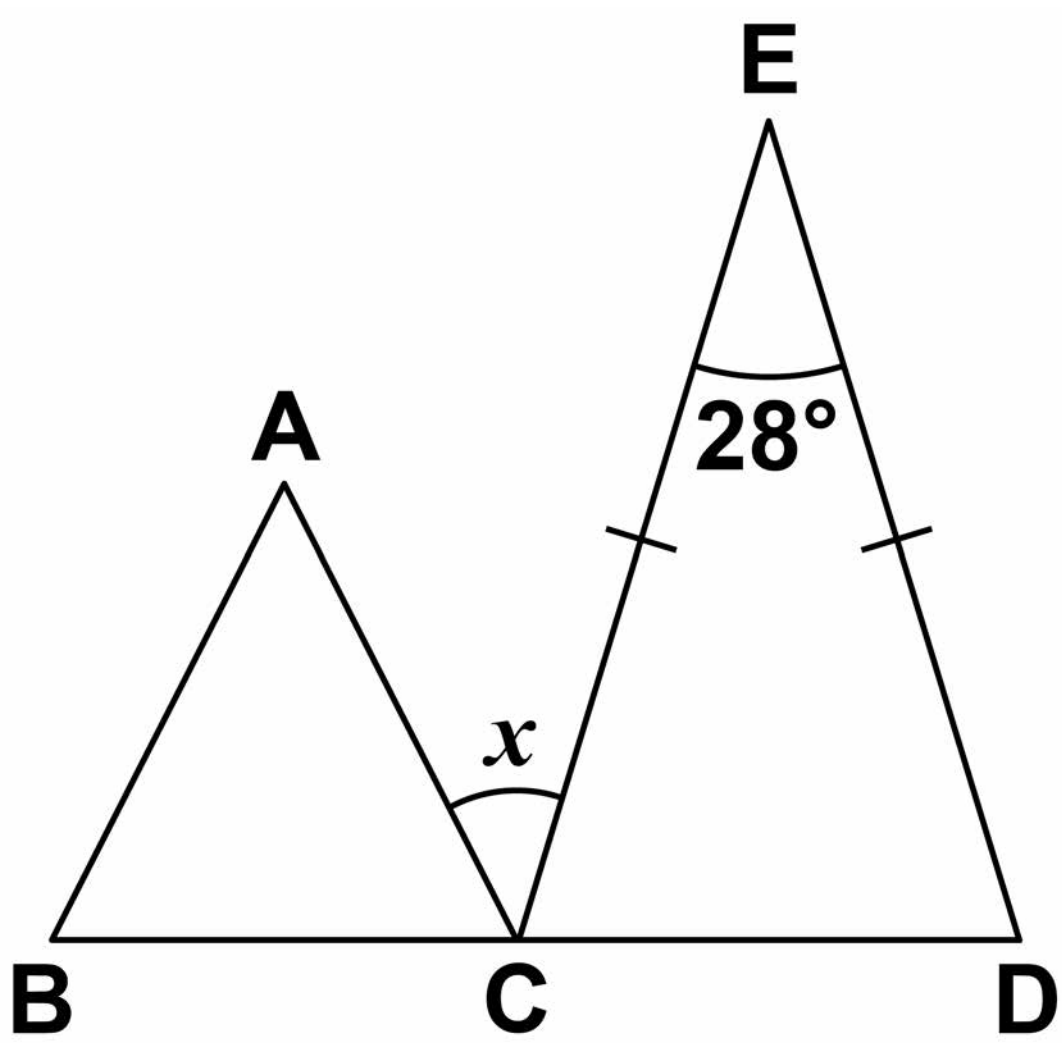

16 (a) ***BCD*** **is a straight line.**
Triangle ***ABC*** **is equilateral.**
CE **=** ***DE***
The diagram is not drawn accurately.

Work out the size of angle x.
[4 marks]

Answer _____ degrees

[Turn over]

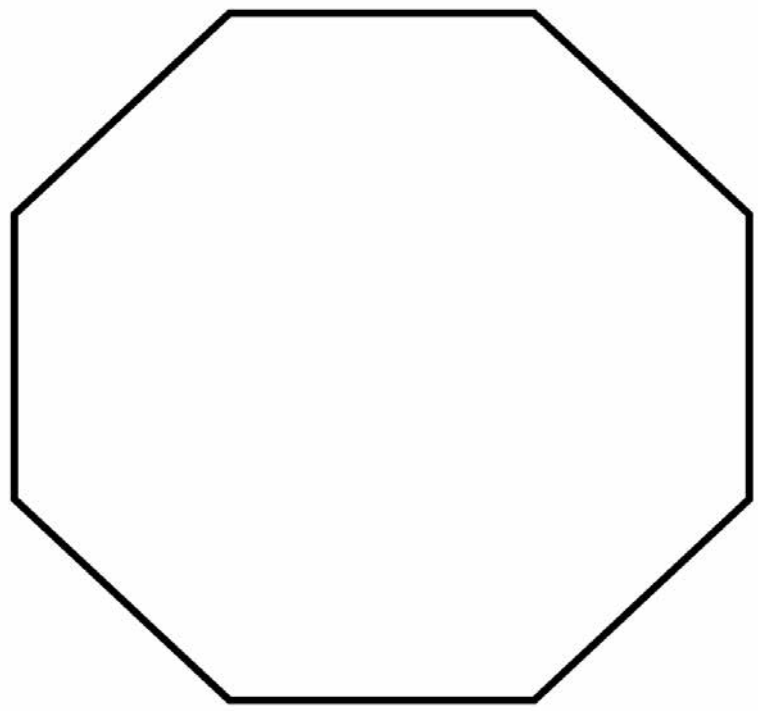

16 (b) **Amba is working out the size of an INTERIOR angle of a regular octagon.**

The diagram is not drawn accurately.

Her method is
Interior angle = 360 ÷ 8
Is her method correct?
Tick a box.

☐ **Yes** ☐ **No**

Give a reason for your answer.
[1 mark]

_____

_____

_____

_____

5

17

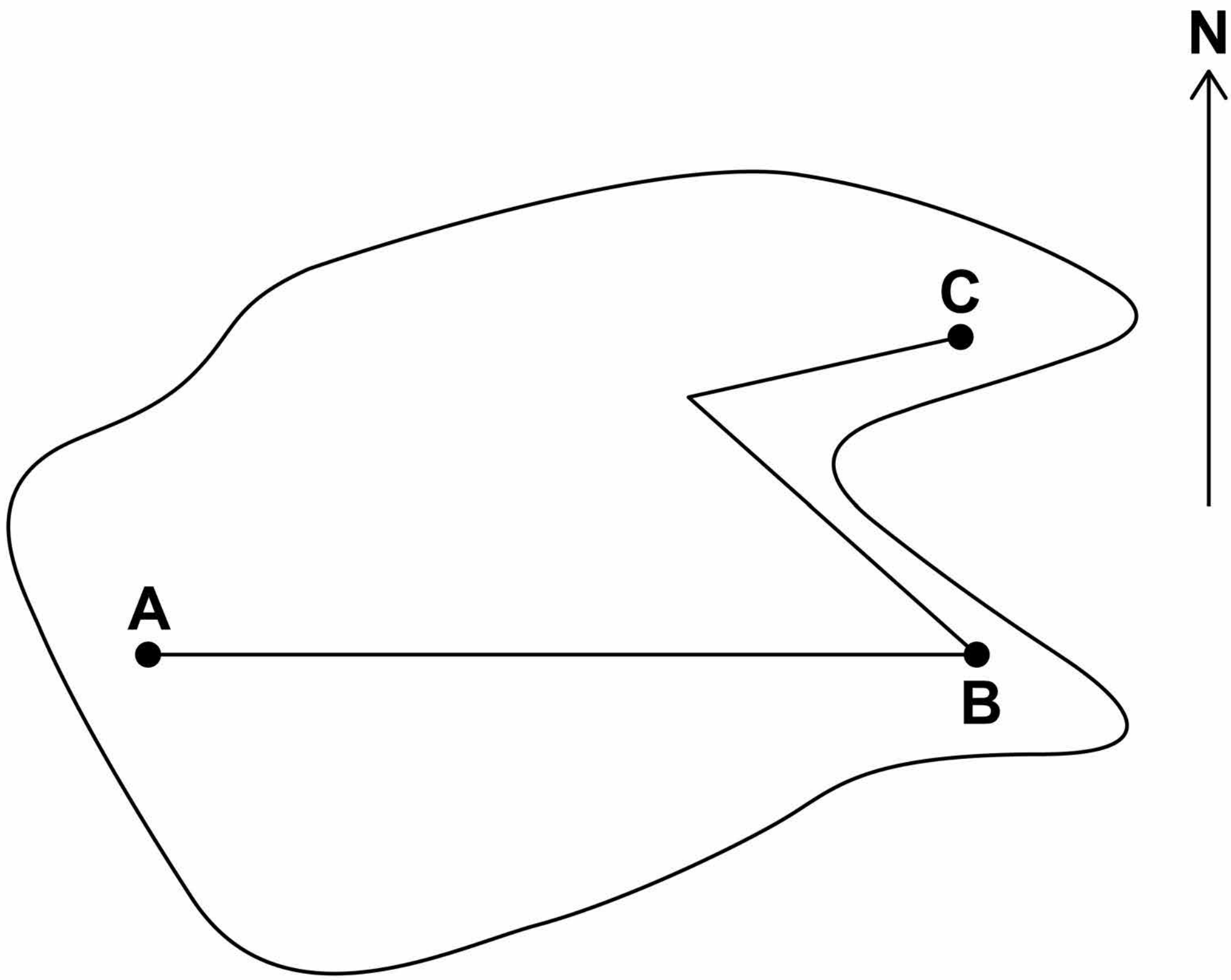

Here is a map of an island with cities A, B and C.

The straight lines represent roads.

SCALE: 1 cm represents 200 km

Take the length of this line to be 1 cm —

17 (a) **A is due West of B.**
Write down the bearing of
A from B. [1 mark]

Answer _____ degrees

[Turn over]

BLANK PAGE

17 (b) **Umar drives from A to B on the route shown.**
Kaz drives from B to C on the route shown.
Use the map to work out how much further Umar drives than Kaz.
You MUST show your working.
[5 marks]

Answer _____ **km**

6

18

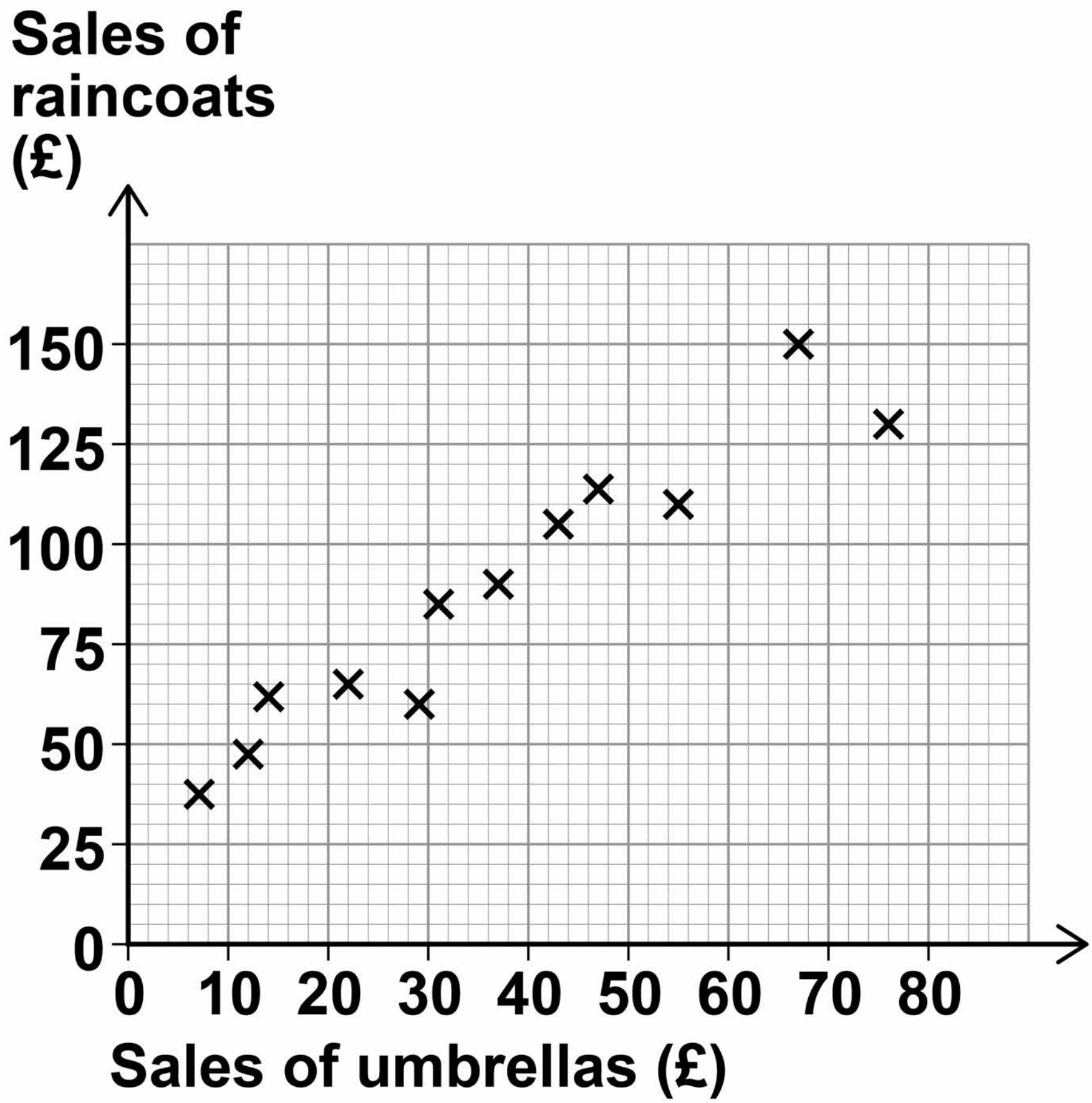

A shop sells raincoats and umbrellas.
The scatter graph shows the monthly sales for 12 months.

Sales of raincoats and umbrellas

18 (a) **Write down the type of correlation shown by the graph. [1 mark]**

Answer _____

18 (b) **The manager expects the sales of umbrellas next month to be £60**

Draw a line of best fit to estimate the sales of raincoats next month. [3 marks]

Answer £ _____

[Turn over]

19 **Multiply out $x(x - 4)$**
Circle your answer. [1 mark]

$x^2 - 4$ $\quad$ $2x - 4$

$x^2 - 4x$ $\quad$ $-3x^2$

20 $a : b = 5 : 2$
How many times larger is a than b?
Circle your answer. [1 mark]

0.4 $\quad$ **1.5** $\quad$ **2.5** $\quad$ **3**

6

BLANK PAGE

[Turn over]

21 (a) A circle has radius 4.2 cm

Work out the length of the circumference.
Give your answer to 1 decimal place. [3 marks]

Answer _____ cm

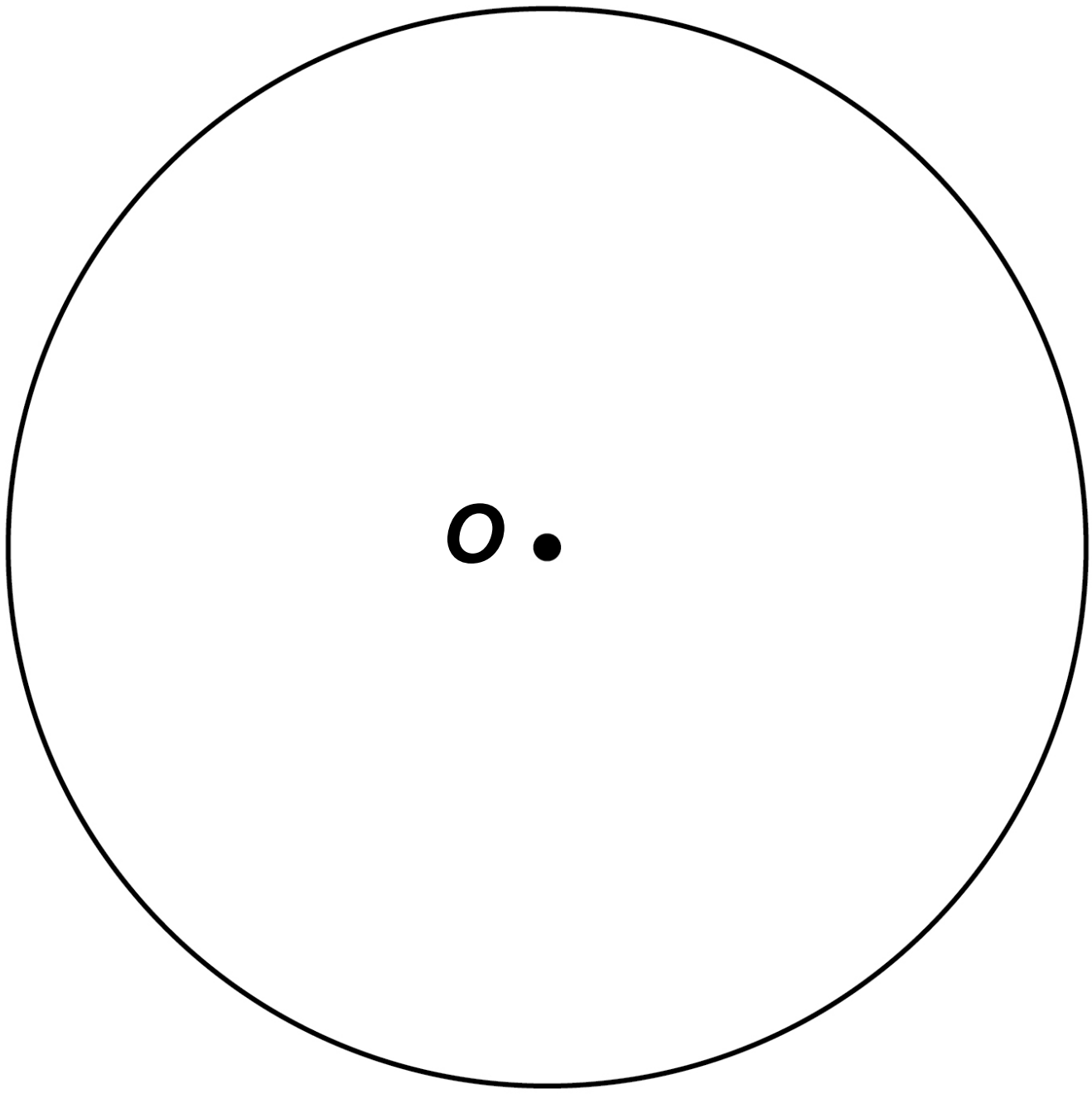

21 (b) The circle below has centre *O*.

Draw a sector on the circle.
[1 mark]

[Turn over]

22 Two ordinary fair dice are rolled.

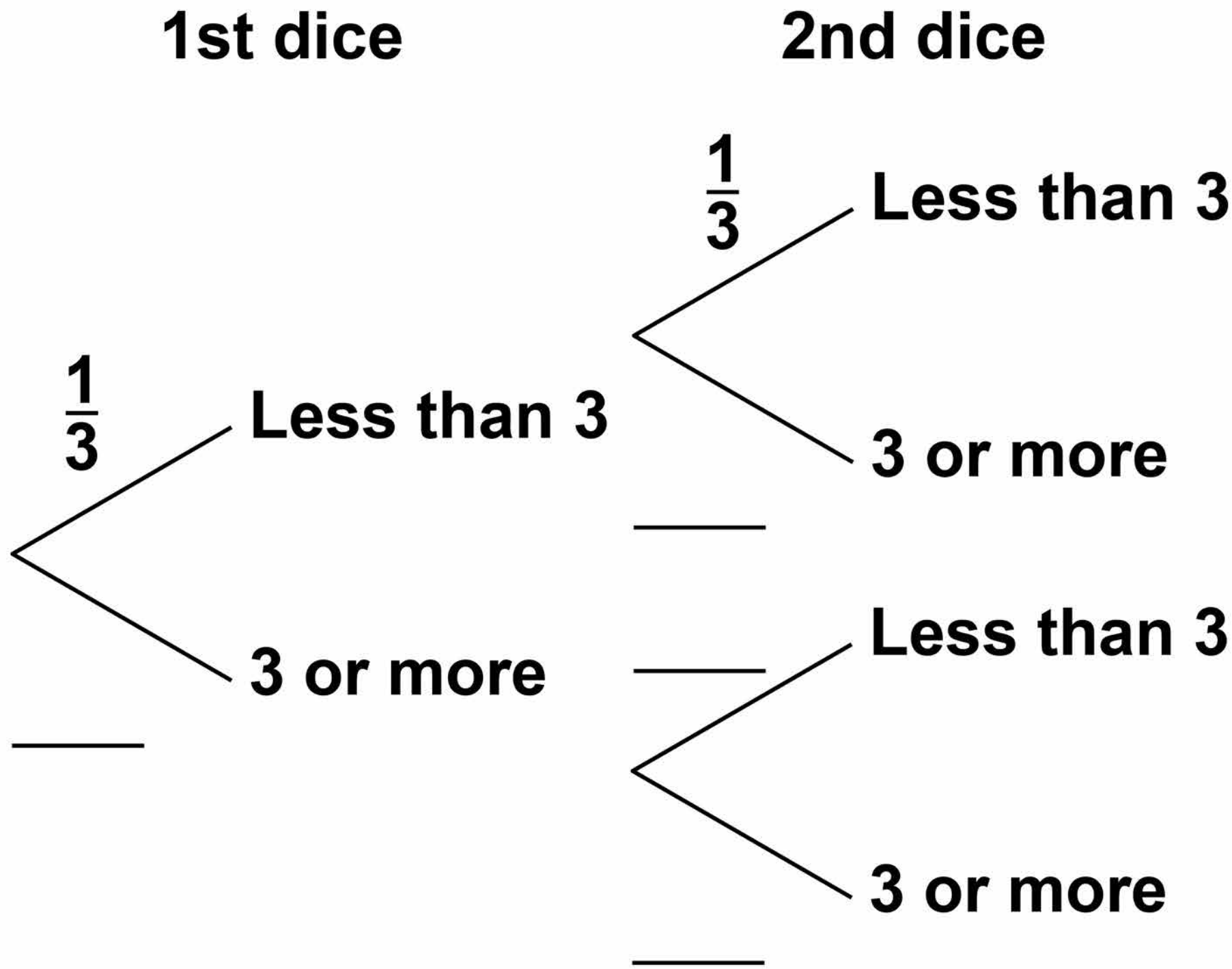

22 (a) Complete the tree diagram.
[1 mark]

22 (b) **Work out the probability that BOTH dice land on a number less than 3 [1 mark]**

Answer _____

6

[Turn over]

23 **Match each sequence to its description.**

One has been done for you.
[4 marks]

1 1 2 3 5 8	Arithmetic progression
1 2 4 8 16 32	Geometric progression
1 2 3 4 5 6	Fibonacci sequence
1 3 6 10 15 21	Triangular numbers
1 4 9 16 25 36	Cube numbers
1 8 27 64 125 216	Square numbers

BLANK PAGE

[Turn over]

24 **The table shows information about the population of a city.**

Population in 2001	Population in 2011
420 000	480 000

Liam claims,
“From 2011 to 2021 the population of the city will increase by the same percentage as from 2001 to 2011”

He works out,
population increase from 2001 to 2011
= 480 000 – 420 000
= 60 000

population in 2021
= 480 000 + 60 000
= 540 000

Does the population of 540 000 match his claim?

You MUST show your working.
[3 marks]

Answer

7

25 On three days, Ali throws darts at a target.

Here are his results.

	Number of throws	Number of hits	Number of misses
Monday	20	15	5
Tuesday	30	22	8
Wednesday	40	17	23
Total	90	54	36

25 (a) **Work out TWO different estimates for the probability of Ali hitting the target. [2 marks]**

Answer _____ and _____

25 (b) **Which of your two answers is the better estimate for the probability of Ali hitting the target?**

Give a reason for your answer. [1 mark]

Answer

Reason

26 **Theo starts with savings of £18**
James starts with no savings.

Each week from now,
Theo will save £4.50 and
James will save £4

In how many weeks will Theo and James have savings in the ratio 15 : 8 ? [3 marks]

Answer

6

[Turn over]

27

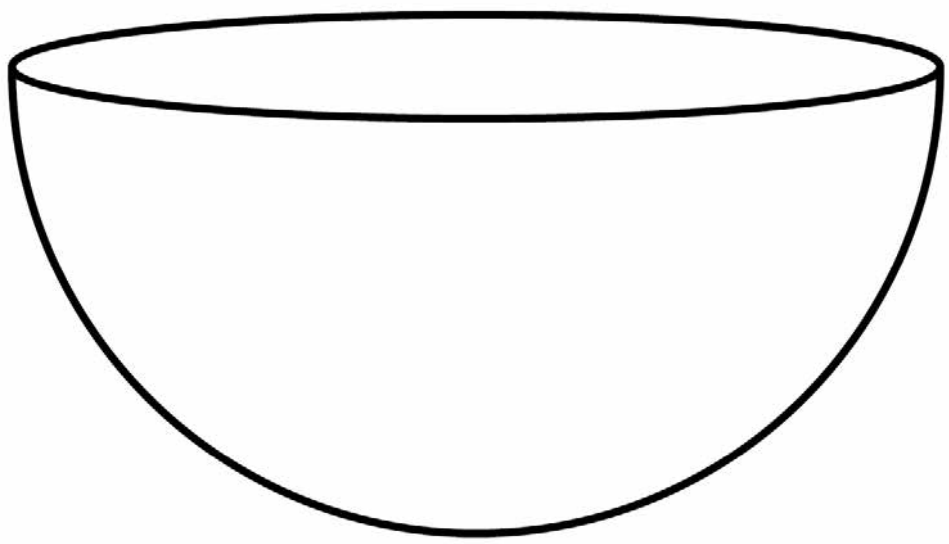

Volume of a sphere = $\frac{4}{3}\pi r^3$

where r **is the radius**

A container is a hemisphere of radius 30 cm

Sand fills the container at a rate of 4000 cm ^{3} per minute.

Does it take LESS THAN a quarter of an hour to fill the container?

You MUST show your working.

[3 marks]

Answer

[Turn over]

28 The length of each side of a regular pentagon is 8.4 cm to 1 decimal place.

28 (a) Complete the error interval for the length of one side. [2 marks]

_____ cm ⩽ length < _____ cm

28 (b) Complete the error interval for the perimeter. [1 mark]

_____ cm ⩽ perimeter < _____ cm

6

END OF QUESTIONS

There are no questions printed on this page

There are no questions printed on this page

For Examiner's Use	
Pages	Mark
4–6	
8–10	
11–13	
14–17	
18–21	
22–25	
26–29	
30–32	
34–37	
38–41	
42-45	
46-48	
TOTAL	

Copyright information

For confidentiality purposes, from the November 2015 examination series, acknowledgements of third party copyright material will be published in a separate booklet rather than including them on the examination paper or support materials. This booklet is published after each examination series and is available for free download from www.aqa.org.uk after the live examination series.

Permission to reproduce all copyright material has been applied for. In some cases, efforts to contact copyright-holders may have been unsuccessful and AQA will be happy to rectify any omissions of acknowledgements. If you have any queries please contact the Copyright Team, AQA, Stag Hill House, Guildford, GU2 7XJ.

Copyright © 2018 AQA and its licensors. All rights reserved.