A

AQA

Surname _____

Other Names _____

Centre Number _____

Candidate Number _____

Candidate Signature _____

GCSE
MATHEMATICS

H

Higher Tier **Paper 3 Calculator**

8300/3H

Monday 12 November 2018 **Morning**

Time allowed: 1 hour 30 minutes

For this paper you must have:
- **a calculator**
- **mathematical instruments.**

At the top of the page, write your surname and other names, your centre number, your candidate number and add your signature.

[Turn over]

N 0 V 1 8 8 3 0 0 3 H 0 1

BLANK PAGE

INSTRUCTIONS

- **Use black ink or black ball-point pen. Draw diagrams in pencil.**
- **Answer ALL questions.**
- **You must answer the questions in the spaces provided. Do not write on blank pages.**
- **Do all rough work in this book. Cross through any work you do not want to be marked.**

INFORMATION

- **The marks for questions are shown in brackets.**
- **The maximum mark for this paper is 80.**
- **You may ask for more answer paper, graph paper and tracing paper. These must be tagged securely to this answer book.**

ADVICE

In all calculations, show clearly how you work out your answer.

DO NOT TURN OVER UNTIL TOLD TO DO SO

Answer ALL questions in the spaces provided

1 A shape is translated by the vector $\begin{pmatrix} 0 \\ 4 \end{pmatrix}$

In which direction does the shape move?

Circle your answer. [1 mark]

up down left right

2 What is 1.75 kilometres as a fraction of 700 metres?

Circle your answer. [1 mark]

$\frac{5}{2}$ $\frac{1}{4}$ $\frac{4}{1}$ $\frac{2}{5}$

3 The first 4 terms of a linear sequence are

3 11 19 27

Circle the expression for the nth term. [1 mark]

$8 - 5n$ $n + 8$ $8n + 3$ $8n - 5$

4 **Work out the lowest common multiple (LCM) of 20, 30 and 40**

Circle your answer. [1 mark]

10 **120** **240** **24 000**

5 **The length of a table is 110 cm to the nearest cm**

Complete the error interval. [2 marks]

_____ cm $\leqslant$ length < _____ cm

[Turn over]

6

6

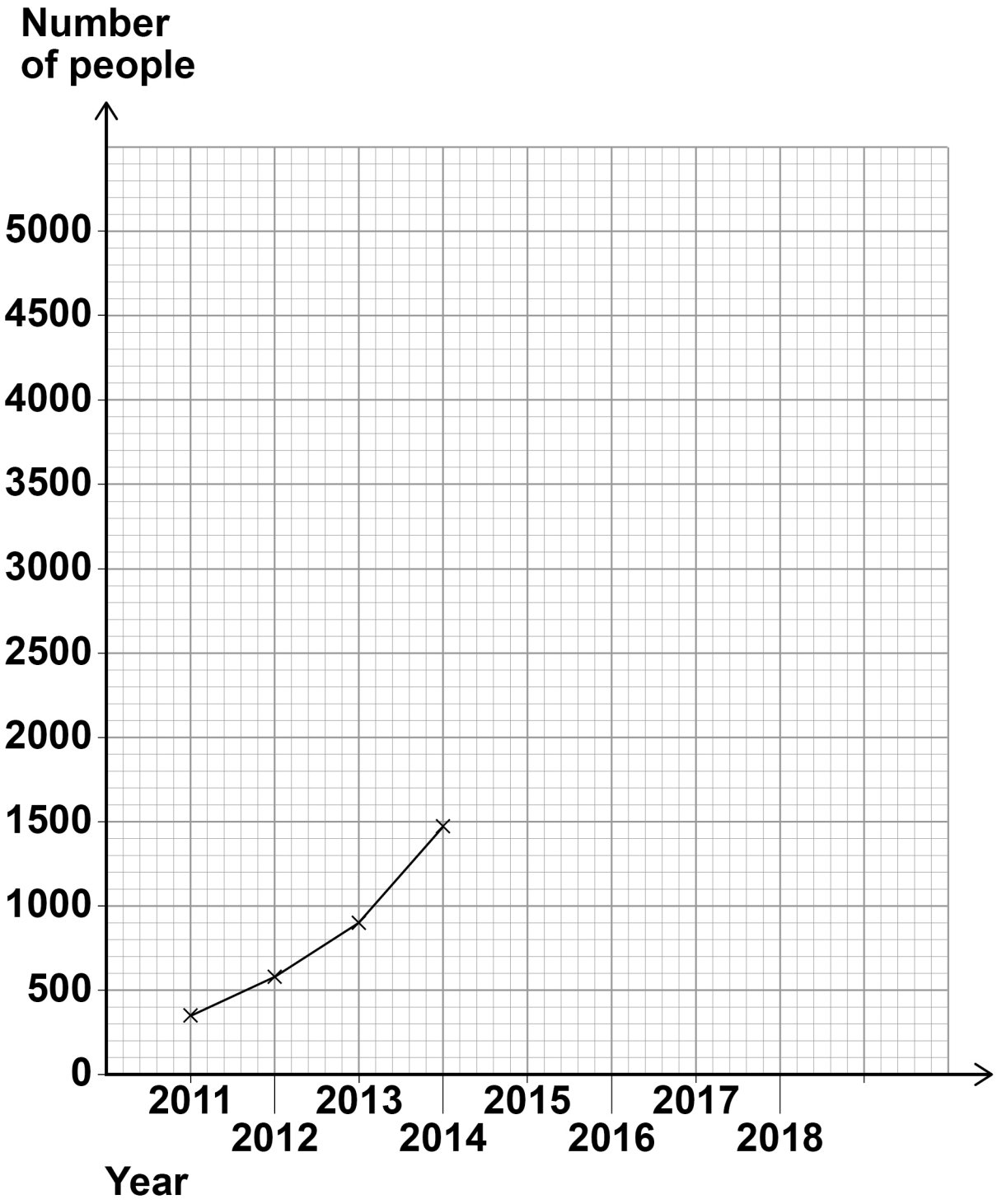

A music festival has taken place each year from 2011

The table shows the number of people who attended each year.

Year	2011	2012	2013	2014
Number of people	350	583	906	1471

Year	2015	2016	2017	2018
Number of people	2023	2612	3251	3780

The festival organisers draw a time series graph to represent the data.

The first four years have been plotted.

6 (a) **Complete the graph on page 7. [2 marks]**

6 (b) **Use the graph to estimate the number of people who will attend the festival in 2019 [2 marks]**

_____

_____

_____

Answer _____

Number of people
5000
4500
4000
3500
3000
2500
2000
1500
1000
500
0
2011
2012
2013
2014
2015
2016
2017
2018
Year

4

7 $k = n^2 + 9n + 1$

Mo says,

"k will be a prime number for all integer values of n from 1 to 9"

Show that Mo is wrong.

You MUST show that your value of k is NOT prime.
[3 marks]

[Turn over]

8 **Doug owes an amount of £600**

He wants to pay off this amount in five months.

He says,

“Each month, I will pay back 20% of the amount I still owe.”

Show working to check if his method is correct.
[3 marks]

[Turn over]

6

9

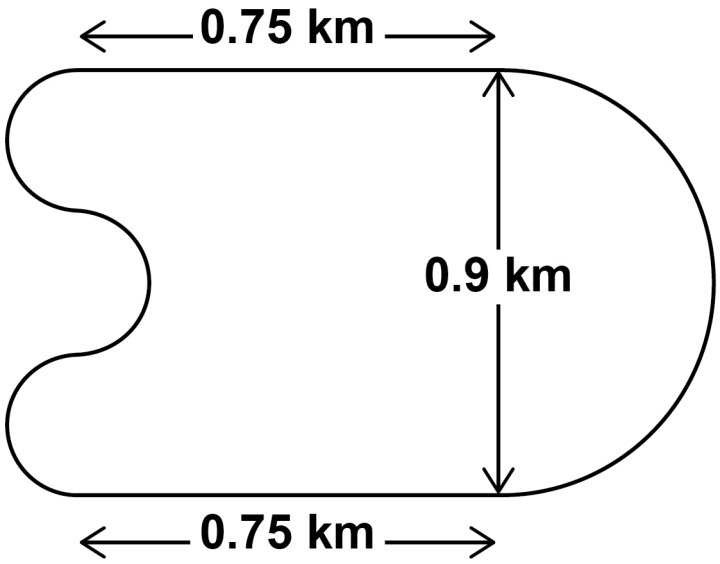

A motor racing circuit consists of

two parallel straight sections, each of length 0.75 km

a semicircle of diameter 0.9 km

three equal, smaller semicircles.

The diagram is not drawn accurately.

The length of a motor race must be greater than 305 km

What is the lowest number of FULL laps needed at this circuit?

You MUST show your working. [5 marks]

Answer _____

[Turn over]

10 **Solve** $8 > 3 - \frac{1}{2}x$ **[2 marks]**

Answer _____

11

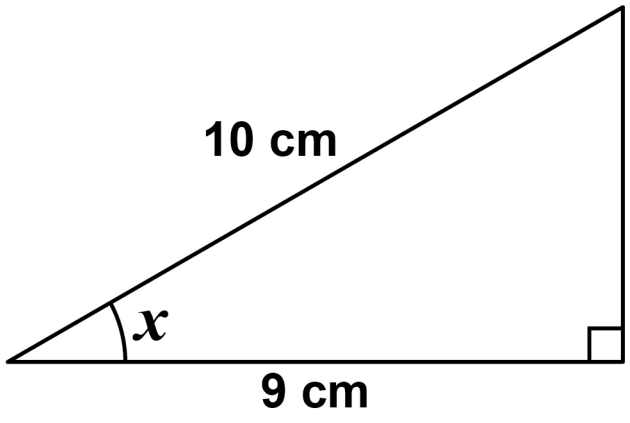

Use trigonometry to work out the size of angle x.
[2 marks]

The diagram is not drawn accurately.

Answer _____ **degrees**

9

[Turn over]

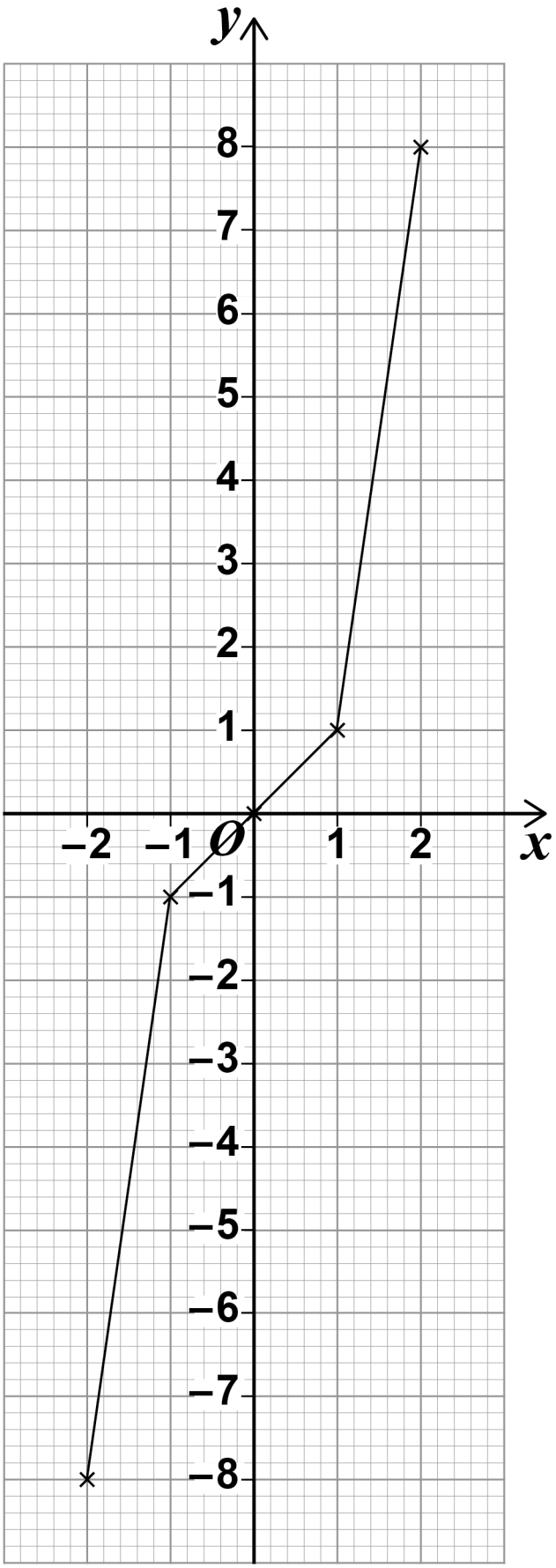
y
8
7
6
5
4
3
2
1
−2
−1
O
1
2
x
−1
−2
−3
−4
−5
−6
−7
−8

12 **Lewis wants to draw the graph $y = x^3$ for values of x from –2 to 2**

The graph is on page 16.

Make ONE criticism of his graph. [1 mark]

_____

_____

_____

_____

[Turn over]

13 **The probability of Heads when a biased coin is thrown is 0.6**

The coin is thrown 500 times.

Circle the expected number of Tails. [1 mark]

20 **200** **250** **300**

14 **The mean mass of a squad of 19 hockey players is 82 kg**

A player of mass 93 kg joins the squad.

Work out the mean mass of the squad now.
[3 marks]

Answer _____ **kg**

5

[Turn over]

15 **A company makes two types of lampshade using fabric on wire frames.**

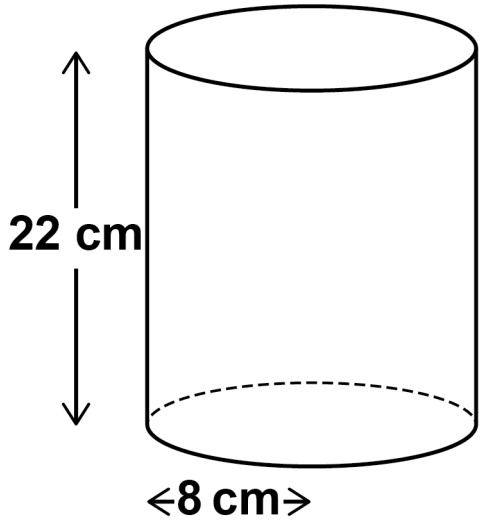

LAMPSHADE A

Fabric is used to make the curved surface of a cylinder.

The cylinder has radius 8 cm and height 22 cm

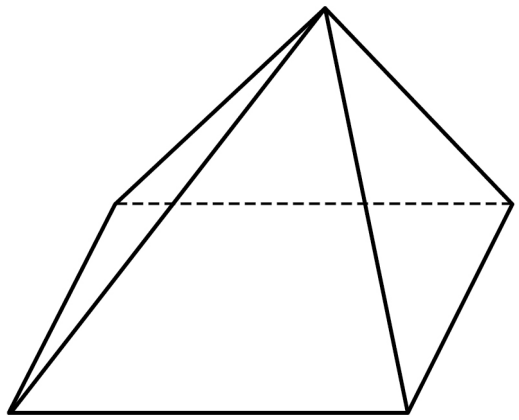

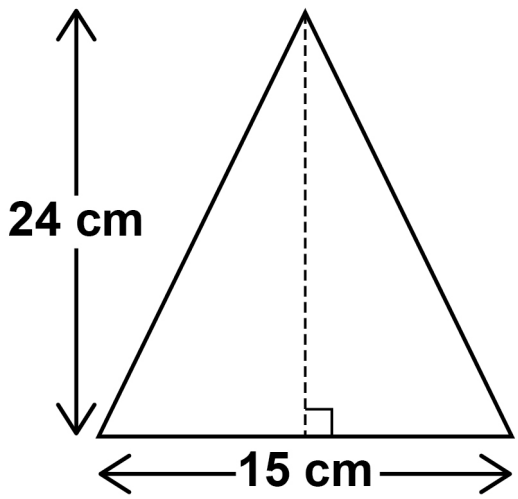

LAMPSHADE B

Fabric is used to make the four triangular faces of a pyramid.

BLANK PAGE

[Turn over]

Each triangular face has base 15 cm and perpendicular height 24 cm

The diagram is not drawn accurately.

Cost of fabric	**£400 per square metre**
Other costs for A	**£3.50 per lampshade**
Other costs for B	**£7.50 per lampshade**

Work out the ratio

cost of one lampshade A : cost of one lampshade B

Give your answer in the form $n : 1$ **[5 marks]**

Answer _____ : _____

[Turn over]

5

16 **In a running club there are 50 females and 80 males.**

If a female is chosen at random, the probability she has blue eyes is 0.38

If a male is chosen at random, the probability he has blue eyes is 0.6

One person is chosen at random.

Show that the probability the person has blue eyes is MORE THAN 0.5 [4 marks]

17 $w = \dfrac{3}{5\sqrt{x}}$

Circle the expression for w^2 [1 mark]

$\dfrac{6}{10x^2}$ $\dfrac{9}{25x^2}$ $\dfrac{6}{10x}$ $\dfrac{9}{25x}$

[Turn over]

18

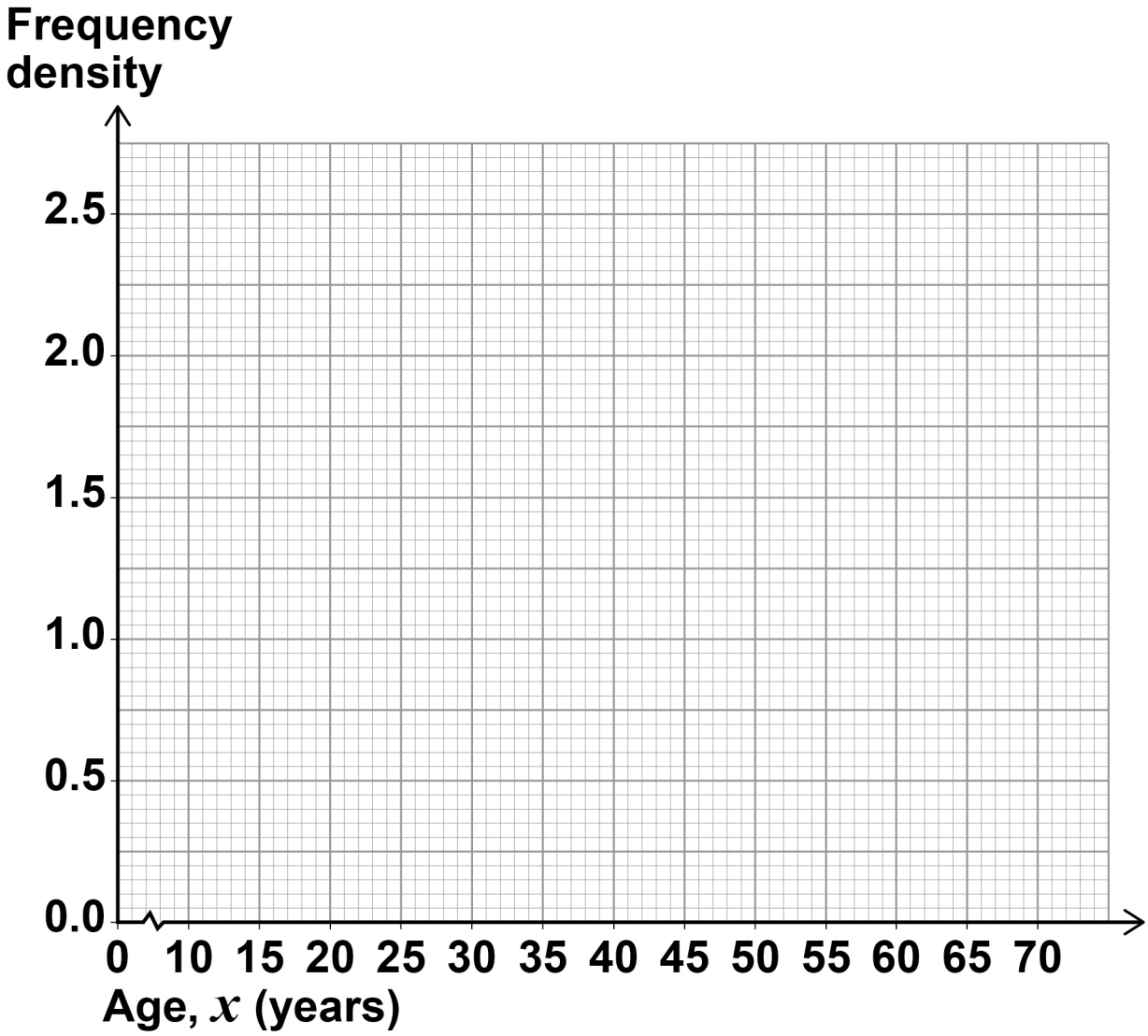

Here is some information about the ages of people at a concert.

Age, x (years)	Frequency
$10 \leqslant x < 15$	8
$15 \leqslant x < 25$	24
$25 \leqslant x < 40$	30
$40 \leqslant x < 70$	39

Draw a histogram, on page 27, to represent the information. [3 marks]

Ages of people at a concert

8

[Turn over]

19 **The length of a roll of ribbon is 30 metres, correct to the nearest half-metre.**

A piece of length 5.8 metres, correct to the nearest 10 centimetres, is cut from the roll.

Work out the maximum possible length of ribbon left on the roll. [3 marks]

Answer _____ **metres**

20 **Curve P has equation** $y = 2(x - 1)^2 - 5$

Curve Q is a reflection in the y**-axis of curve P.**

Work out the equation of curve Q.

Give your answer in the form $y = ax^2 + bx + c$
where a, b **and** c **are integers. [3 marks]**

Answer _____

6

21 **Priya and Joe travel the same 16.8 km route.**

Priya starts at 9.00 am and walks at a constant speed of 6 km/h

Joe starts at 9.30 am and runs at a constant speed.

Joe overtakes Priya at 10.20 am

At what time does Joe finish the route? [5 marks]

Answer _____

[Turn over]

22 An approximate solution to an equation is found using the iterative formula

$$x_{n+1} = \frac{(x_n)^3 - 2}{10} \quad \text{with } x_1 = -1$$

22 (a) Work out the values of x_2 and x_3 [2 marks]

$x_2 =$ _____

$x_3 =$ _____

22 (b) Work out the solution to 5 decimal places.
[1 mark]

$x =$ _____

8

[Turn over]

23

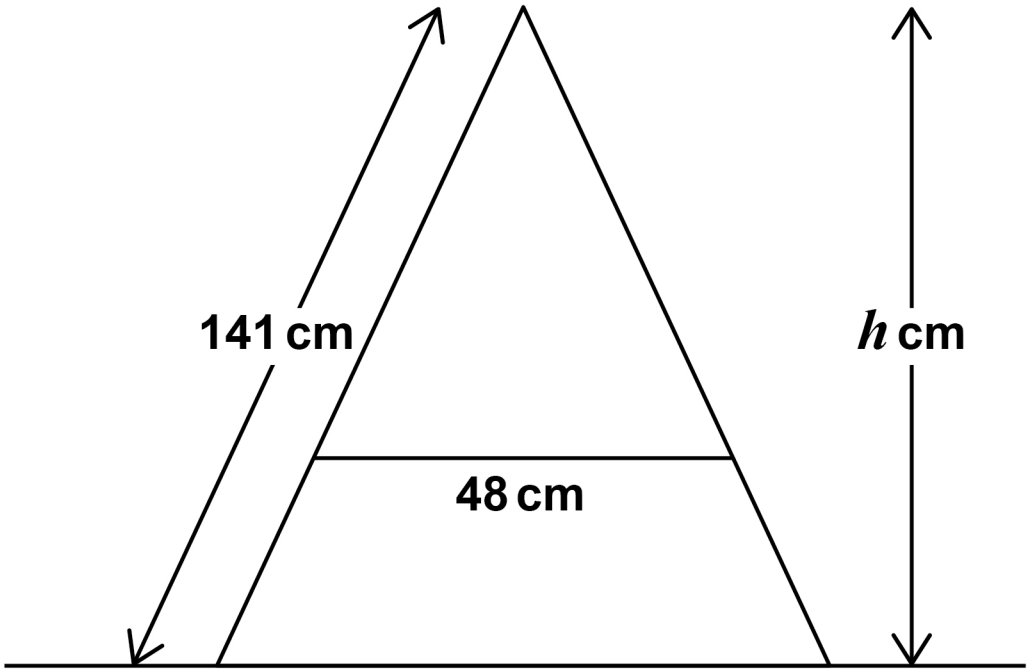

The diagram shows the side view of a step ladder with a horizontal strut of length 48 cm

The strut is one third of the way up the ladder.

The symmetrical cross section of the ladder shows two similar triangles.

The diagram is not drawn accurately.

Work out the vertical height, h cm, of the ladder.
[5 marks]

Answer _____ **cm**

[Turn over]

24

Volume of a sphere = $\frac{4}{3}\pi r^3$ where r is the radius Volume of a cone = $\frac{1}{3}\pi r^2 h$ where r is the radius and h is the perpendicular height

A sphere has radius $2x$ cm

A cone has

radius $3x$ cm

perpendicular height h cm

The sphere and the cone have the same volume.

Work out radius of cone : perpendicular height of cone

Give your answer in the form $a : b$ where a and b are integers. [4 marks]

Answer _____ : _____

[Turn over]

9

25

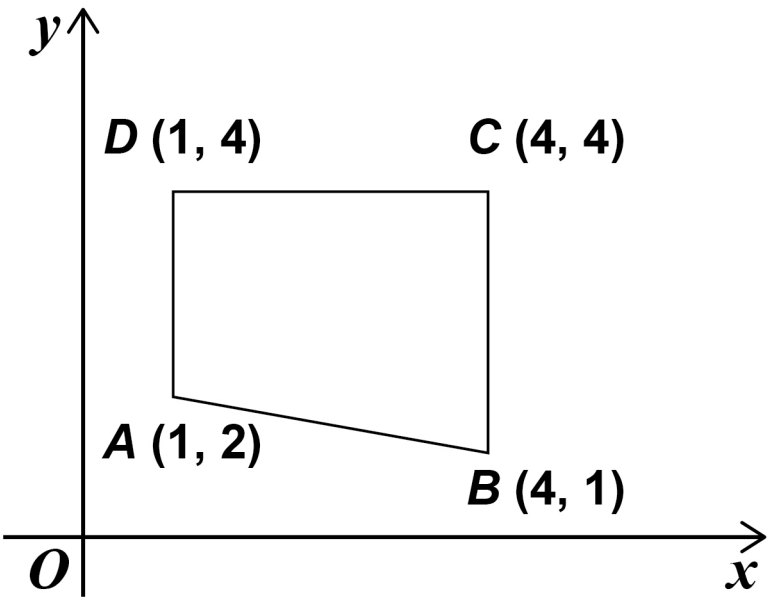

ABCD **is a quadrilateral.**

The diagram is not drawn accurately.

The quadrilateral is reflected in the line $x = 4$

Which vertices are invariant?

Circle your answer. [1 mark]

A **and** ***D*** ***C*** **and** ***D***

B **and** ***C*** ***B*** **and** ***D***

26 $f(x) = \dfrac{2x + 3}{x - 4}$

Work out $f^{-1}(x)$ **[4 marks]**

Answer _____

5

27 The line $y = 3x + p$ and the circle $x^2 + y^2 = 53$ intersect at points *A* and *B*.

p is a positive integer.

27 (a) Show that the x-coordinates of points *A* and *B* satisfy the equation

$10x^2 + 6px + p^2 - 53 = 0$ [3 marks]

27 (b) **The coordinates of *A* are (2, 7)**

Work out the coordinates of *B*.

You must show your working. [5 marks]

[Continue your answer on page 43]

BLANK PAGE

Answer (_____ , _____)

8

[Turn over]

28

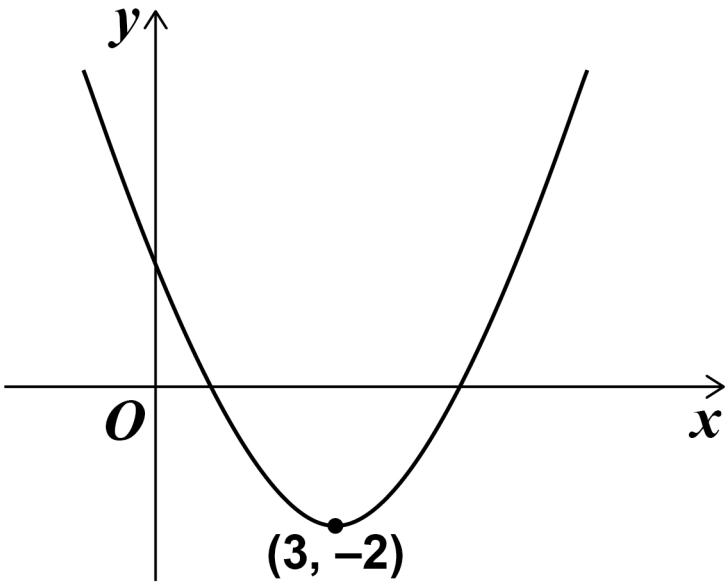

Here is a sketch of a quadratic curve.

The turning point is (3, –2)

The diagram is not drawn accurately.

Circle the correct statement about the gradient of the curve for $x < 3$ [1 mark]

gradient is positive

gradient is negative

gradient is zero

gradient could be any value

END OF QUESTIONS

1

There are no questions printed on this page

There are no questions printed on this page

For Examiner's Use	
Pages	Mark
4–5	
6–7	
8–11	
12–15	
16–19	
20–23	
24–27	
28–29	
30–33	
34–37	
38–39	
40–43	
44	
TOTAL	

Copyright information

For confidentiality purposes, from the November 2015 examination series, acknowledgements of third-party copyright material will be published in a separate booklet rather than including them on the examination paper or support materials. This booklet is published after each examination series and is available for free download from www.aqa.org.uk after the live examination series.

Permission to reproduce all copyright material has been applied for. In some cases, efforts to contact copyright-holders may have been unsuccessful and AQA will be happy to rectify any omissions of acknowledgements. If you have any queries please contact the Copyright Team, AQA, Stag Hill House, Guildford, GU2 7XJ.

Copyright © 2018 AQA and its licensors. All rights reserved.