A

AQA

Surname _____

Other Names _____

Centre Number _____

Candidate Number _____

Candidate Signature _____

GCSE
PHYSICAL EDUCATION

Paper 2:
Socio-cultural influences and well-being in physical activity and sport

8582/2

Friday 18 May 2018 Afternoon

Time allowed: 1 hour 15 minutes

At the top of the page, write your surname and other names, your centre number, your candidate number and add your signature.

[Turn over]

J U N 1 8 8 5 8 2 2 0 1

For this paper you may use:
- **a calculator.**

INSTRUCTIONS

- **Use black ink or black ball-point pen. Pencil should only be used for drawing.**
- **Answer ALL questions.**
- **You must answer questions in the space provided. Do not write on blank pages.**
- **Do all rough work in this book. Cross through any work you do not want to be marked.**

INFORMATION

- The marks for questions are shown in brackets.
- The maximum mark for the paper is 78.
- Questions should be answered in continuous prose. You will be assessed on your ability to:
  - use good English
  - organise information clearly
  - use specialist vocabulary where appropriate.

DO NOT TURN OVER UNTIL TOLD TO DO SO

Answer ALL questions.

Only ONE answer per question is allowed.

For each answer completely fill in the circle alongside the appropriate answer.

CORRECT METHOD

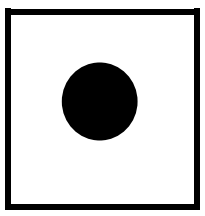

WRONG METHODS

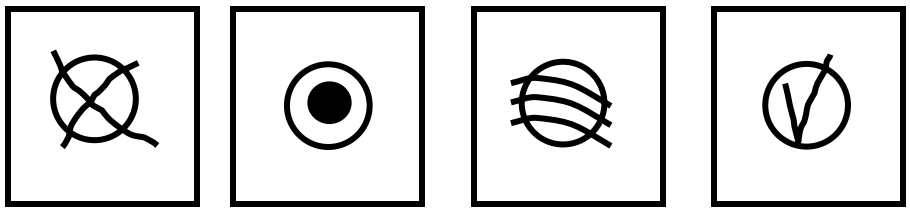

If you want to change your answer you must cross out your original answer as shown.

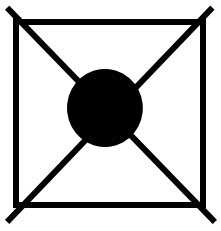

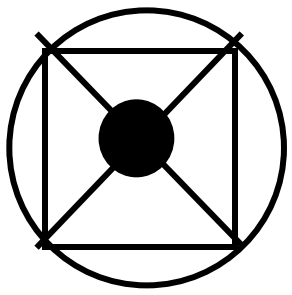

If you wish to return to an answer previously crossed out, ring the answer you now wish to select as shown.

0 1 **Which ONE of these is an example of extrinsic motivation? [1 mark]**

- ○ **A Personal achievement**
- ○ **B Praise**
- ○ **C Pride**
- ○ **D Self-satisfaction**

[Turn over]

0 2 **Which ONE of these performance enhancing drugs is taken to reduce heart rate? [1 mark]**

- ○ **A Beta blockers**
- ○ **B Diuretics**
- ○ **C Peptide hormones (EPO)**
- ○ **D Stimulants**

2

0 3 **How much fat should a balanced diet contain? [1 mark]**

- ○ **A** 15–20%
- ○ **B** 25–30%
- ○ **C** 35–40%
- ○ **D** 55–60%

[Turn over]

0 4 **Which ONE of these is an example of indirect aggression? [1 mark]**

- ○ **A** A boxer punching an opponent
- ○ **B** A judo performer throwing an opponent
- ○ **C** A rugby union player making a (high) tackle with force
- ○ **D** A tennis player hitting a shot with power

0 5 **Which ONE of these activities is most suited to an introvert?**
[1 mark]

- ○ **A Association football**
- ○ **B Basketball**
- ○ **C Canoeing**
- ○ **D Rugby League**

3

[Turn over]

0 6 **Taking part in physical activity, exercise and sport is essential for health and well-being.**

0 6 . 1 **Define mental health. [1 mark]**

_____

_____

0 6 . 2 **State TWO positive effects that being physically active can have on mental health.**
[2 marks]

1 _____

_____

2 _____

_____

0 6 . 3 **Define obesity. [1 mark]**

_____

_____

_____

_____

0 6 . 4 **State TWO negative effects that obesity could have on an individual's MENTAL health. [2 marks]**

1 _____

_____

_____

2 _____

_____

_____

0 6 . 5 State TWO negative effects that obesity could have on an individual's SOCIAL health.
[2 marks]

1 _____

_____

_____

2 _____

_____

_____

8

0 7 **Skills can be classified in different ways.**

0 7 . 1 **Define an open skill. [1 mark]**

_____

_____

_____

[Turn over]

0 7 . 2 **Outline the difference between self-paced AND externally paced skills.**

Use sporting examples in your answer. [4 marks]

0 7 . 3 **Give an example of a complex skill.**

Justify your choice. [4 marks]

Example _____

_____

_____

_

0 8 **Milo is having beginner lessons from a golf coach at a local club. He has been completing a putting test every week to assess the accuracy of his putting skills. The test is taken over 100 putts.**

On completion of the putting test in week 4, he was then asked to set his own target score for week 5. TABLE 1 shows the results of tests and the target score set for week 5.

TABLE 1

	Week 1	Week 2	Week 3	Week 4	Target score week 5
Successful putts	22	30	36	38	64

0 8 . 1

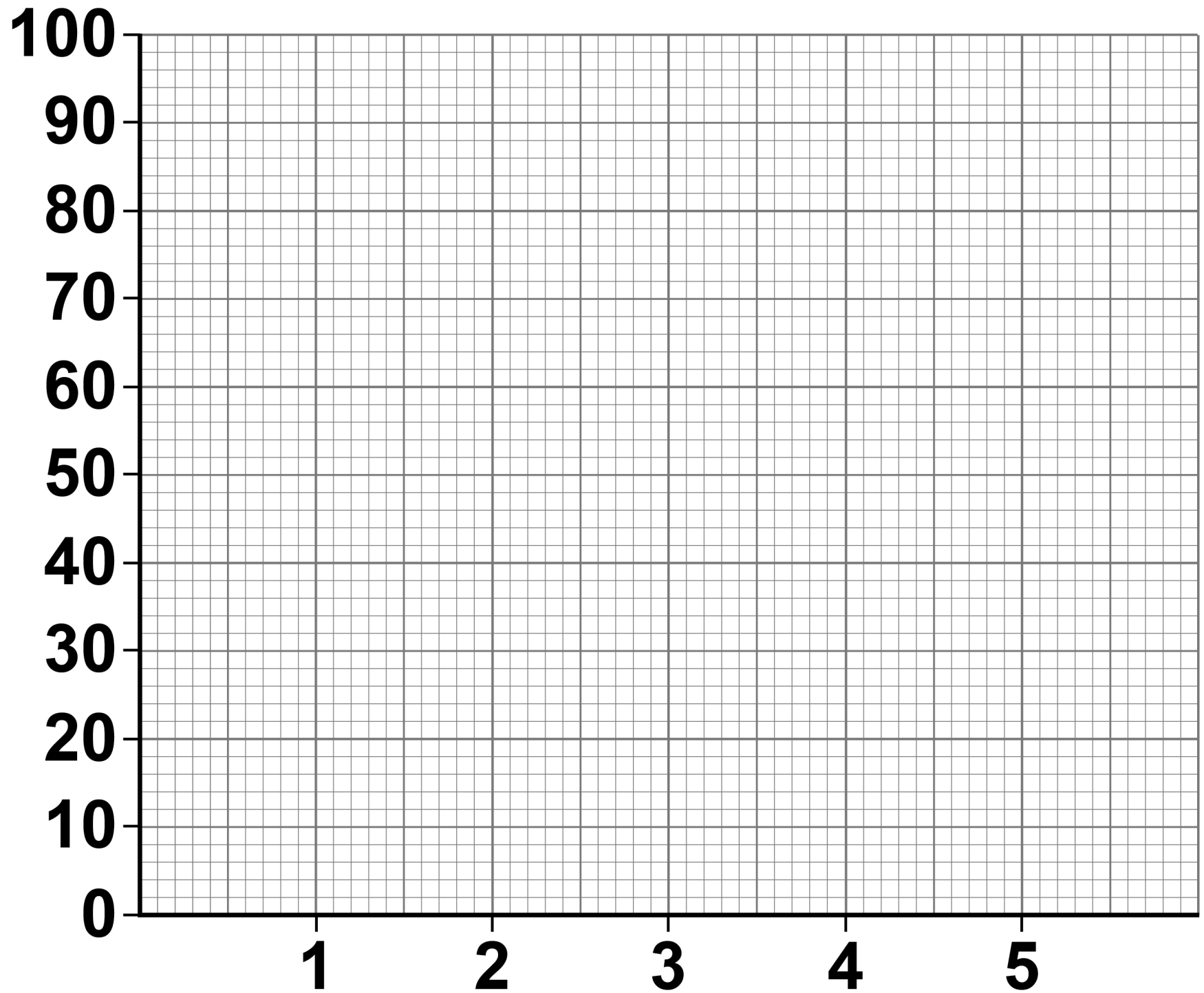

Plot the information shown in TABLE 1 on the graph paper, on page 19, to show the results from the putting tests and Milo's target score.

Label the axes and join up the points to make a line graph. [2 marks]

2

BLANK PAGE

[Turn over]

BLANK PAGE

0 8 . 2 **Analyse the information in TABLE 1, on page 17. Identify TWO ways Milo can make his target score for week 5 'SMART'. [2 marks]**

1

_____

_____

_____

2

_____

_____

_____

[Turn over]

0 8 . 3 **Explain why the golf coach may use performance goals to help motivate Milo to improve his score in week 5. [2 marks]**

0 8 . 4 **Explain why the golf coach would use the following types of guidance to improve Milo's performance:**

- **visual**
- **manual.**

[4 marks]

Visual

Manual

8

[Turn over]

0 9 **In 2016, 136 Russian track and field athletes were banned from competing at the Rio Olympics due to evidence of widespread use of performance enhancing drugs (PEDs) and blood doping.**

0 9 . 1 **Describe the process of blood doping. [3 marks]**

0 9 . 2 **Explain how blood doping could improve the performance of a marathon runner. [3 marks]**

6

0 9 . 3 **State THREE negative side effects that an athlete may suffer as a result of blood doping. [3 marks]**

1 _____

_____

_____

2 _____

_____

_____

3 _____

_____

_____

0 9 . 4 **Suggest the negative impacts that Russia's ban at the Olympics may have had on the sport of athletics. [4 marks]**

_____

_____

7

1 0 **A group of five friends recently counted their daily calorie intake over a period of 7 days. Their average daily intake over this period is shown in TABLE 2.**

TABLE 2

	Friend 1	Friend 2	Friend 3	Friend 4	Friend 5
Gender	Male	Male	Female	Male	Female
Average calories/ Day	2500	2300	1900	2200	2400

1 0 . 1 **Analyse the information shown in TABLE 2. Identify which ONE of the friends is eating above the recommended calorie intake per day for an average adult. [1 mark]**

_____

_____

[Turn over]

1 0 . 2 **Gender is a factor that affects the recommended calorie intake per day for an individual.**

Describe TWO other factors that affect calorie intake.
[4 marks]

1 _____

_____

_____

_____

_____

_____

2 _____

_____

_____

_____

_____

_____

_____

5

BLANK PAGE

[Turn over]

1 0 . 3 **Sports performers need to ensure they drink plenty of fluids to avoid becoming dehydrated.**

Define dehydration. [1 mark]

1 0 . 4 **Explain TWO negative effects dehydration may have on the performance of a sports performer. [4 marks]**

1 _____

_____

_____

_____

_____

_____

2 _____

_____

_____

_____

_____

_____

_____

5

11 **Somatotyping is a method of classifying body types.**

11.1 **Outline TWO physical characteristics for each of the following somatotypes:**

- **ectomorph**
- **mesomorph.**

[4 marks]

Ectomorph

1 _____

_____

2 _____

_____

Mesomorph

1 _____

_____

2 _____

_____

[Turn over]

BLANK PAGE

1 1 . 2 **Discuss the suitability of athletics as a sport for an individual with an endomorph somatotype. [4 marks]**

8

1 2 **Hooliganism is often associated with the game of football.**

Evaluate the effectiveness of strategies that are being used to combat hooliganism at football matches. [6 marks]

[Turn over]

6

[Turn over]

1 3 **Sport has become commercialised due to its relationship with sponsorship and the media.**

Evaluate the impact that the media and sponsorship have had on sports performers. [9 marks]

[Turn over]

9

END OF QUESTIONS

There are no questions printed on this page

For Examiner's Use	
Page	Mark
6	
7-9	
10-12	
13-15	
19-23	
24-25	
26-27	
28-30	
32-33	
34-37	
38-41	
42-45	
TOTAL	

Copyright information

For confidentiality purposes, from the November 2015 examination series, acknowledgements of third party copyright material will be published in a separate booklet rather than including them on the examination paper or support materials. This booklet is published after each examination series and is available for free download from www.aqa.org.uk after the live examination series.

Permission to reproduce all copyright material has been applied for. In some cases, efforts to contact copyright-holders may have been unsuccessful and AQA will be happy to rectify any omissions of acknowledgements. If you have any queries please contact the Copyright Team, AQA, Stag Hill House, Guildford, GU2 7XJ.

Copyright © 2018 AQA and its licensors. All rights reserved.