StudentBounty.com

Rewarding Learning

| Centre Number | |
|---|---|
| 71 | |

Candidate Number

General Certificate of Secondary Education
January 2013

# Construction and the Built Environment

## Assessment Unit 1: The Construction Industry for the 21st Century

**[GCB11]**

**WEDNESDAY 9 JANUARY, AFTERNOON**

GCB11

**TIME**

1 hour 30 minutes.

**INSTRUCTIONS TO CANDIDATES**

Write your Centre Number and Candidate Number in the spaces provided at the top of this page.
Write your answers in the spaces provided in this question paper.
Answer **all ten** questions.
Questions 1, 2, 3, 7 and 9 should be answered in relation to the enclosed house drawings and specifications previously issued as pre-release material.
You should not bring any of the material previously issued into this examination.
You will be provided with a clean copy of the pre-release material.

**INFORMATION FOR CANDIDATES**

The total mark for this paper is 120.
Figures in brackets printed down the right-hand side of pages indicate the marks awarded to each question or part question.
Quality of written communication will be assessed in Questions **8** and **10**.

**A scale rule is required.**

| For Examiner's use only | |
|---|---|
| Question Number | Marks |
| 1 | |
| 2 | |
| 3 | |
| 4 | |
| 5 | |
| 6 | |
| 7 | |
| 8 | |
| 9 | |
| 10 | |
| Total Marks | |

8148

www.StudentBounty.com

## Section A

Answer **all** questions

| Examiner Only | |
|---|---|
| Marks | Remark |

**Use the pre-release material to assist with answering questions 1, 2, 3, 7 and 9.**

**1** **(a)** What is the name given to the type of roof construction used in the dwelling shown in the pre-release material?

_____ [1]

**(b)** List below the type of material from which each of the following building elements is made.

1. Roof covering _____ [1]
2. Quoin stones _____ [1]
3. Roof flashing _____ [1]
4. Chimney pots _____ [1]

**(c)** The dwelling shown in the pre-release material has load bearing external walls.

1. What is the correct name for this type of wall construction?

_____ construction [1]

2. Give the names of **four suitable raw materials** from which these walls are constructed.

_____ [1]

_____ [1]

_____ [1]

_____ [1]



www.StudentBounty.com

**2** The type of roof construction used in the house shown in the pre-release material is a timber cut roof which can accommodate rooms in the roof space.

Clearly state what you understand by the following **six** items that could be used in the house construction shown in the pre-release material. State what their **function is** and **where they would be located** within the roof.

| Examiner Only | |
|---|---|
| Marks | Remark |

1. Roofing membrane or roofing felt

_____

_____

_____ [2]

2. Fascia board

_____

_____

_____ [2]

3. Hangers

_____

_____

_____ [2]

4. Eaves

_____

_____

_____ [2]

5. Valley

_____

_____

_____ [2]

6. Gutter

_____

_____

_____ [2]



www.StudentBounty.com

| Examiner Only | |
|---|---|
| Marks | Remark |

**3** Using the attached pre-release material, give the following internal room dimensions in **millimetres**. Some dimensions may need to be scaled.

**(a)** The length and width of the dining room.

Length _____ Width _____ [4]

**(b)** The overall width of the dwelling.

Width _____ [2]

**(c)** The length and width of the hall.

Length _____ Width _____ [4]

**(d)** The total number of 900 mm wide internal doors which are on the ground floor.

_____ [2]

**(e)** The roof pitch.

Pitch _____ Degrees [2]



www.StudentBounty.com

| Examiner Only | |
|---|---|
| Marks | Remark |

**4** **(a)** What does the abbreviation COSHH stand for?

C _____ of S _____

H _____ to H _____ [3]

**(b)**

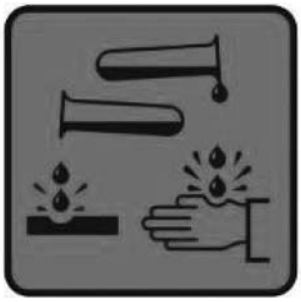

What do the following **three** symbols identify as being a hazard under the COSHH regulations?

*© Crown copyright*

_____ [1]

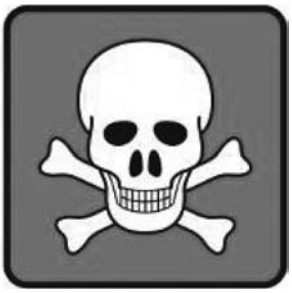

*© Crown copyright*

_____ [1]

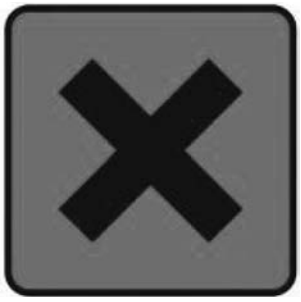

*© Crown copyright*

_____ [1]



www.StudentBounty.com

**5** **(a)** List **five** performance requirements of windows.

1. _____ [1]

2. _____ [1]

3. _____ [1]

4. _____ [1]

5. _____ [1]

**(b)** Sketch in the space below a casement window with:
- six fixed lights;
- two side opening casements;
- two top opening casements.

[5]

| Examiner Only | |
|---|---|
| Marks | Remark |



www.StudentBounty.com

**BLANK PAGE**

**(Questions continue overleaf)**



www.StudentBounty.com

**6** Place the correct title from the list below with its matching image:

| Examiner Only | |
|---|---|
| Marks | Remark |

Farm building
Landscaped area
Steel framed rectangular structure
Timber framed structure
Modern terraced housing
Concrete bridge over a motorway
Portal Framed Structure
Cellular Construction

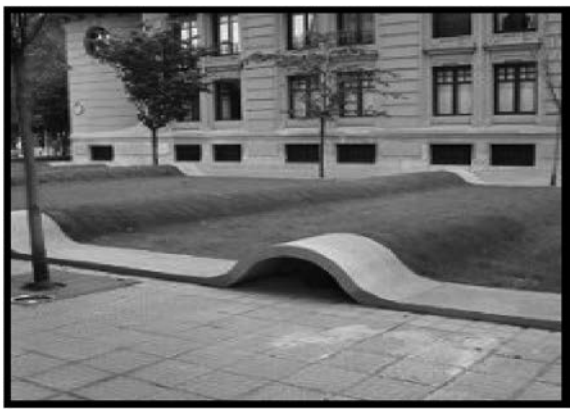

1. _____ [1]

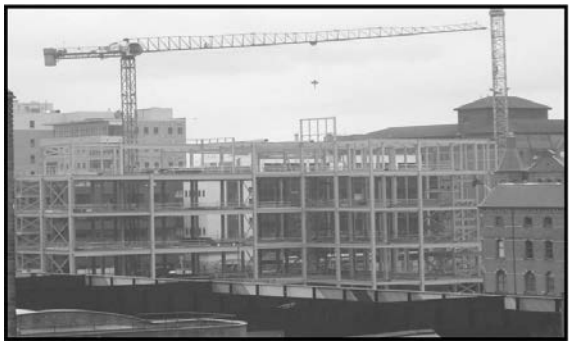

2. _____ [1]

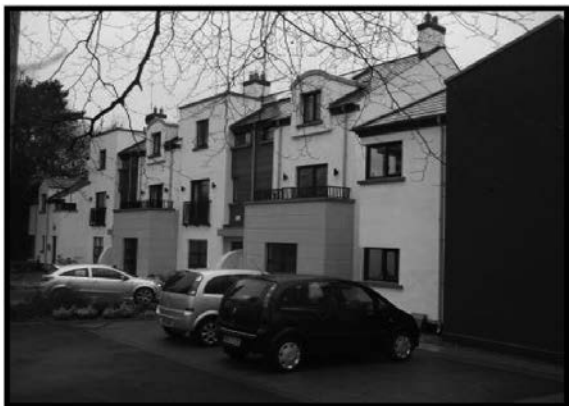

3. _____ [1]



www.StudentBounty.com

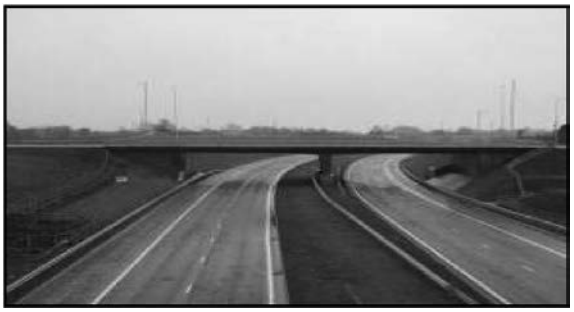

4. _____ [1]

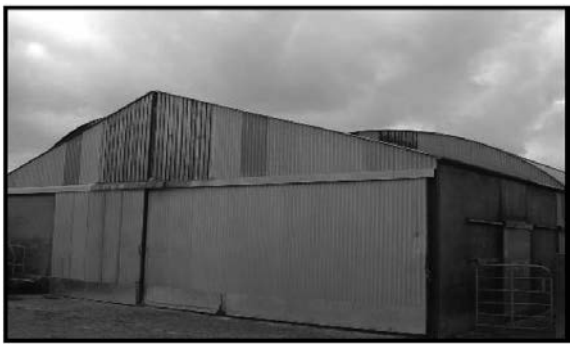

5. _____ [1]

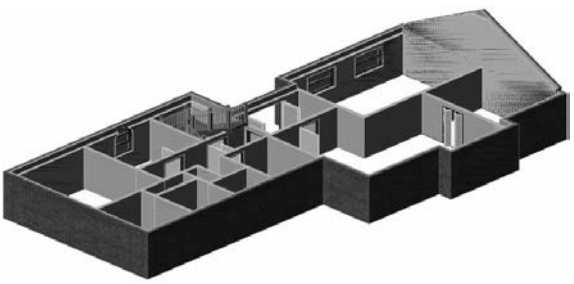

6. _____ [1]

| Examiner Only | |
|---|---|
| Marks | Remark |



www.StudentBounty.com

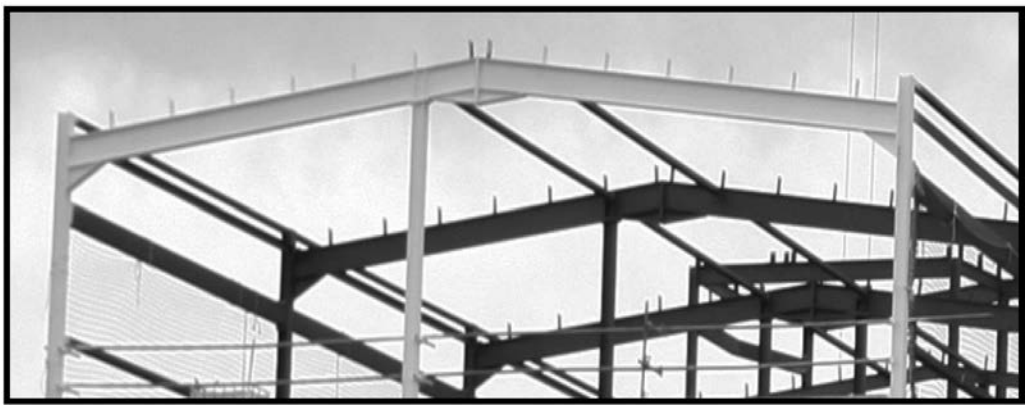

| Examiner Only | |
|---|---|
| Marks | Remark |

7. _____ [1]

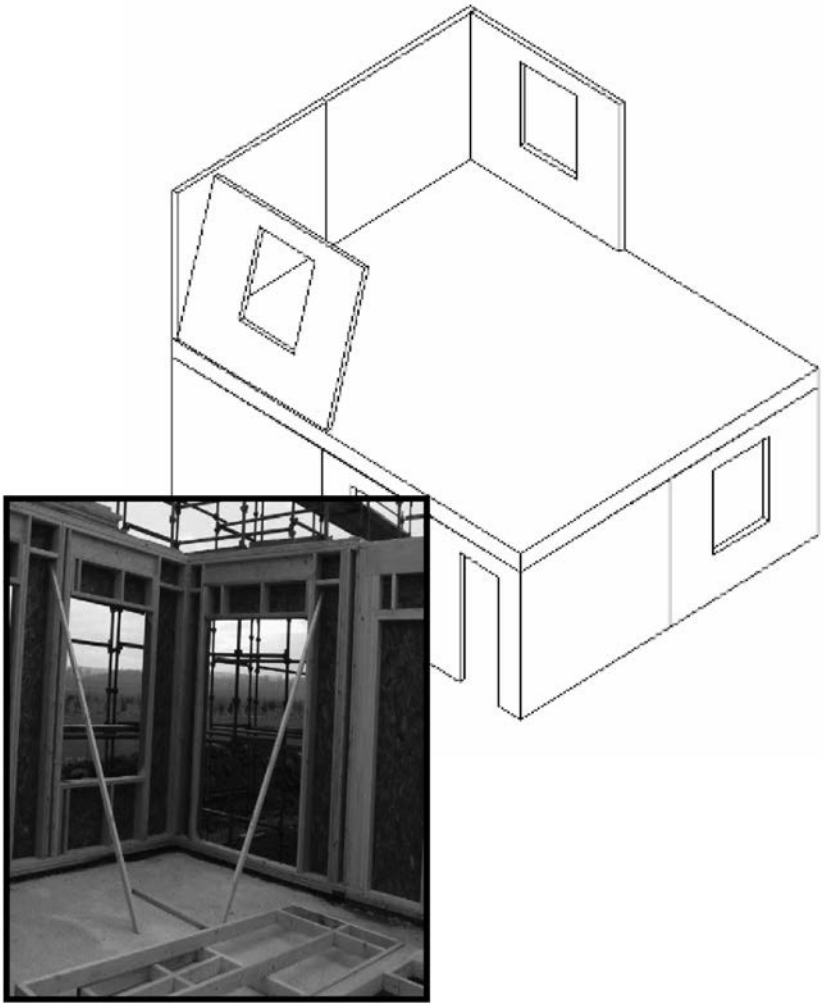

8. _____ [1]



www.StudentBounty.com

| Examiner Only | |
|---|---|
| Marks | Remark |

**7** **(a)** List **six** of the main functions of the external wall construction used in the house shown in the pre-release material.

1. _____

2. _____

3. _____

4. _____

5. _____

6. _____ [6]

**(b)**

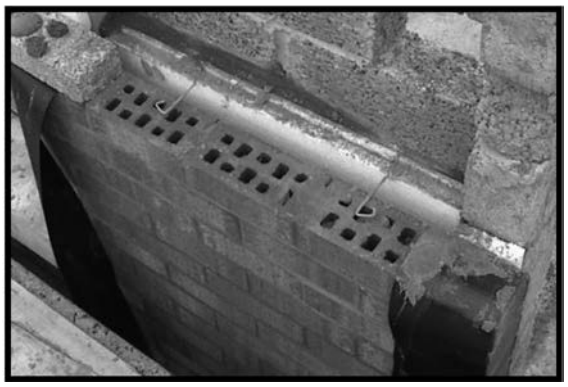

**Fig. 1**

**Fig. 1** shows a section through a cavity wall with wall ties joining the two skins together.

What is the correct spacing of these wall ties?

Horizontal spacing _____ mm [1]

Vertical spacing _____ mm [1]

Vertical spacing at door and window openings _____ mm [1]

**(c)** List **one** material from which wall ties could be made.

_____ [1]



www.StudentBounty.com

## Section B

Answer **all** questions

| Examiner Only | |
|---|---|
| Marks | Remark |

**8** Sustainability has been defined as:

**"Meeting the needs of the present without compromising the ability of future generations to meet theirs."**

Discuss how the present generation can heat their buildings without using fossil fuels. Your answer should clearly show an understanding of **four alternative methods of heating a building**.

[10]



www.StudentBounty.com

| Examiner Only | |
|---|---|
| Marks | Remark |

**9** **Fig. 2** below shows an incomplete sill detail which is to be used for the house shown in the pre-release material.

Complete the drawing and include labels from the list below:

| | |
|---|---|
| Concrete sill | Outer skin of block work |
| Inner skin of block work | Anti-capillary groove |
| Damp Proof course | Timber window frame |
| Insulation behind sill | Double glazing |
| Cavity Insulation | Sill board |

10 marks for labels and 10 for drawings.

[10]

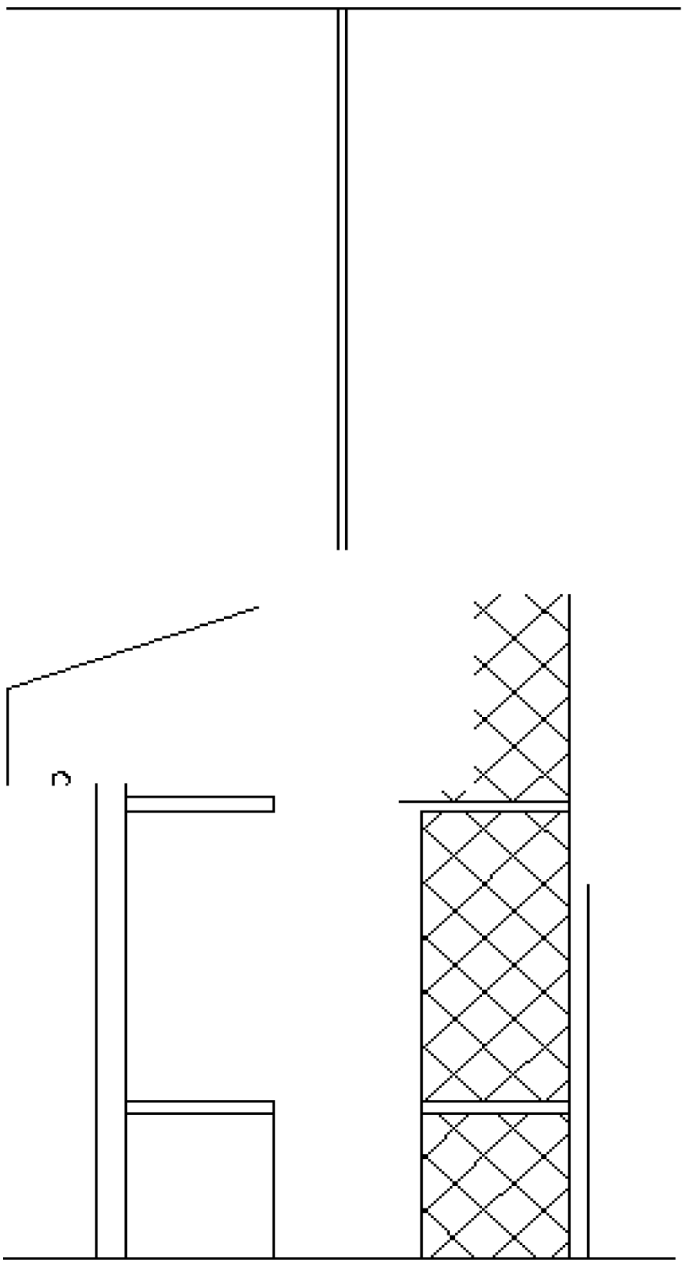

**Fig. 2**

[10]



www.StudentBounty.com

**10**

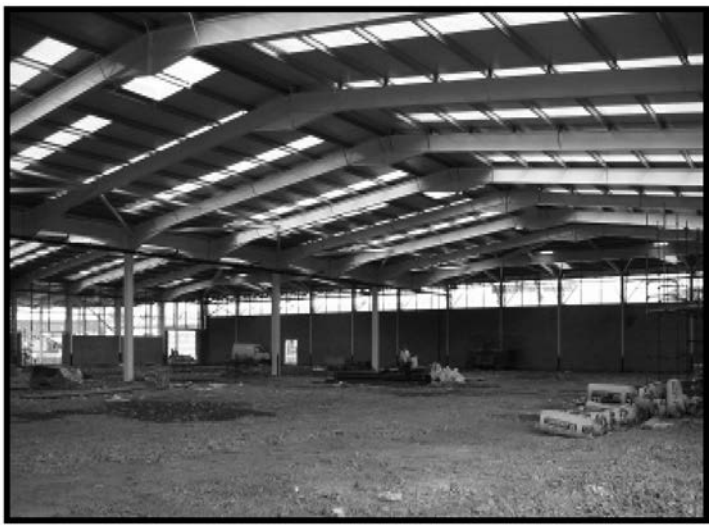

**Fig. 3**

**Fig. 3** shows a steel Portal Framed structure that has been used to construct a new retail warehouse which will accommodate a large DIY superstore.

| Examiner Only | |
|---|---|
| Marks | Remark |

**(a)** What are the advantages and disadvantages of using this type of structure to build a large retail warehouse?



www.StudentBounty.com

| Examiner Only | |
|---|---|
| Marks | Remark |

[10]



www.StudentBounty.com

**(b)** How does this structure transfer its load to the foundations?

[3]

**(c)** How would you advise the client to increase the structural stability of a portal framed structure using **three** different approaches?

[7]

| Examiner Only | |
|---|---|
| Marks | Remark |



www.StudentBounty.com

**THIS IS THE END OF THE QUESTION PAPER**

www.StudentBounty.com

www.StudentBounty.com

www.StudentBounty.com

Permission to reproduce all copyright material has been applied for.
In some cases, efforts to contact copyright holders may have been unsuccessful and CCEA will be happy to rectify any omissions of acknowledgement in future if notified.

113640

www.StudentBounty.com