StudentBounty.com

Rewarding Learning

Centre Number

Candidate Number

General Certificate of Secondary Education
2013

Information and Communication Technology (Short Course)

Unit 2: Understanding ICT Systems in Everyday Use and its Implications for Individuals, Organisations, Society and the Wider World

[GIT41]

GIT41

THURSDAY 6 JUNE, MORNING

TIME

1 hour.

INSTRUCTIONS TO CANDIDATES

Write your Centre Number and Candidate Number in the spaces provided at the top of this page.
You must answer the questions in the spaces provided. Do not write outside the box, around each page or on blank pages.
Complete in blue or black ink only. **Do not write in pencil or with a gel pen**.
Answer **all eleven** questions.

INFORMATION FOR CANDIDATES

The total mark for this paper is 90.
Figures in brackets printed down the right-hand side of pages indicate the marks awarded to each question or part question.
Quality of written communication will be assessed in questions **3(b)(ii)**, **5(c)** and **8(b)**.

8106

www.StudentBounty.com

For question 1 insert the appropriate letter in the space provided.

Examiner Only	
Marks	Remark

1 **(a)** A WAN is:

A A World Area Network

B A Wide Applications Network

C A Wide Area Network

D A World Applications Network

Answer _____ [1]

(b) URL is:

A Uniform Record Locator

B User Resource Locator

C User Record Locator

D Uniform Resource Locator

Answer _____ [1]

(c) Which statement is true about the use of virtual reality when training airline pilots?

A The systems are inexpensive to produce and can be used to give pilots experience in a range of environments.

B The systems look like real aeroplanes and actually leave the ground during training exercises.

C The systems can be used for the ongoing training of experienced pilots but cannot always take every factor into consideration.

D The systems can be expensive to produce but can be dangerous for inexperienced pilots to use.

Answer _____ [1]

www.StudentBounty.com

(d) ADSL is:

A Asymmetric Data Subscriber Line

B Asymmetric Digital Sensor Line

C Asymmetric Digital Subscriber Line

D Asymmetric Data Sensor Line

Answer _____ [1]

(e) Four main features of a GUI are:

A Windows, Icons, Applications, Menus

B Icons, Menus, Pointers, Windows

C Software, Icons, Applications, Menus

D Menus, Icons, Pointers, Software

Answer _____ [1]

(f) Which statement is true about ROM?

A ROM can be written to but not read from.

B ROM holds the programs currently being used by the computer system.

C ROM can be read from but not written to.

D Programs stored in ROM can be updated.

Answer _____ [1]

Examiner Only	
Marks	Remark
Total Question 1	

www.StudentBounty.com

Examiner Only	
Marks	Remark

(g) Which statement is true about RAM?

A RAM is non-volatile and the amount of RAM in a computer cannot affect its performance.

B RAM is non-volatile and the amount of RAM in a computer can affect its performance.

C RAM is volatile and the amount of RAM in a computer cannot affect its performance.

D RAM is volatile and the amount of RAM in a computer can affect its performance.

Answer _____ [1]

(h) A template is:

A a program which helps the user to complete a task

B a standard layout for a document which can be reused

C a program which protects the computer against viruses

D a document which has been merged with a database

Answer _____ [1]

(i) Select the statement which is true about a LAN.

A A LAN is a Logical Area Network, allows peripherals to be shared and has a file server for storing software.

B A LAN is a Local Area Network, allows data to be shared across the Internet and has a file server for storing software.

C A LAN is a Local Area Network, allows peripherals to be shared and allows users to share data.

D A LAN is a Logical Area Network, allows data to be shared and has a file server for storing software.

Answer _____ [1]

www.StudentBounty.com

(j) Select the statement which is true about EFTPOS.

A It provides itemised receipts but does not allow payments to be processed.

B It allows barcodes to be scanned but does not allow payments to be processed.

C It provides itemised receipts but does not allow barcodes to be scanned.

D It provides itemised receipts and allows payments to be processed.

Answer _____ [1]

Examiner Only	
Marks	Remark
Total Question 1	

www.StudentBounty.com

2 Joanne has created a spreadsheet to calculate the bonus due to each of her employees. Below is a section of the spreadsheet.

	A	B	C	D	E	F	G	H	I
1	Holiday Bonus Calculator - Joanne's Jewellery								
2	**Forename**	**Surname**	**Hours Worked**	**Rate of Pay Per Hour**	**Total before Bonus**	**Bonus**	**Bonus Amount**	**Total Earned**	**Taxable**
3	Anne	Dellby	20	£ 10.00	£ 200.00	10%	£ 20.00	£ 220.00	**Yes**
4	Jack	Beale	8	£ 6.00	£ 48.00	5%	£ 2.40	£ 50.40	No
5	Alex	Bowen	30	£ 10.00	£ 300.00	10%	£ 30.00	£ 330.00	Yes
6	Ewan	Rawdon	15	£ 8.00	£ 120.00	10%	£ 12.00	£ 132.00	Yes
7	John	Mahon	17	£ 9.00	£ 153.00	10%	£ 15.30	£ 168.30	Yes
8	Marc	Smyth	10	£ 7.00	£ 70.00	5%	£ 3.50	£ 73.50	No
9			100		£ 891.00		£ 83.20	**£ 974.20**	
10									
11									
12	Higher Bonus Rate	10%							
13	Lower Bonus Rate	5%							
14									
15	Tax Boundary	£100.00							

(a) Write down the formula you would expect to find in cell **H9**.

_____ [1]

(b) If an employee's Total Earned is more than £100.00, they must pay tax. Tick (✓) **one** formula which you would expect to find in cell **I3**.

Formula	Tick (✓)
=IF(H3>100,"Yes", "No")	
=IF(H3<100,"Yes", "No")	
=IF(H3=100, "No", "Yes")	

[1]

Examiner Only	
Marks	Remark

www.StudentBounty.com

Examiner Only	
Marks	Remark

(c) Absolute cell references have been used in the following formula:

=IF(C3>10,B12,B13)

What is the advantage of using an absolute cell reference in any formula?

_____

_____ [2]

(d)

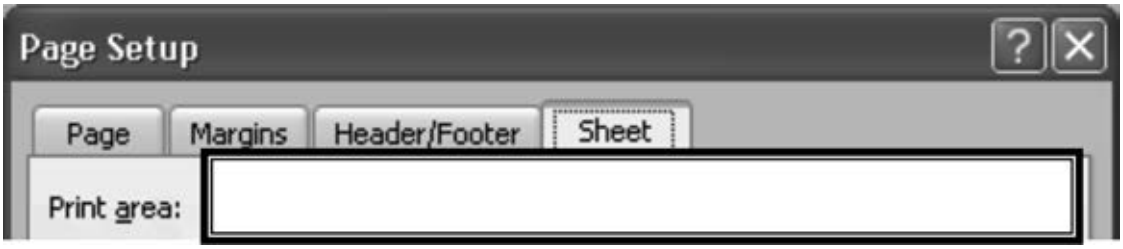

Below is a printout created by Joanne.

Higher Bonus Rate	10%
Lower Bonus Rate	5%

Tax Boundary	£ 100.00

Complete the **Print area:** entry below showing the cells selected to provide the printout.

[2]

www.StudentBounty.com

(e)

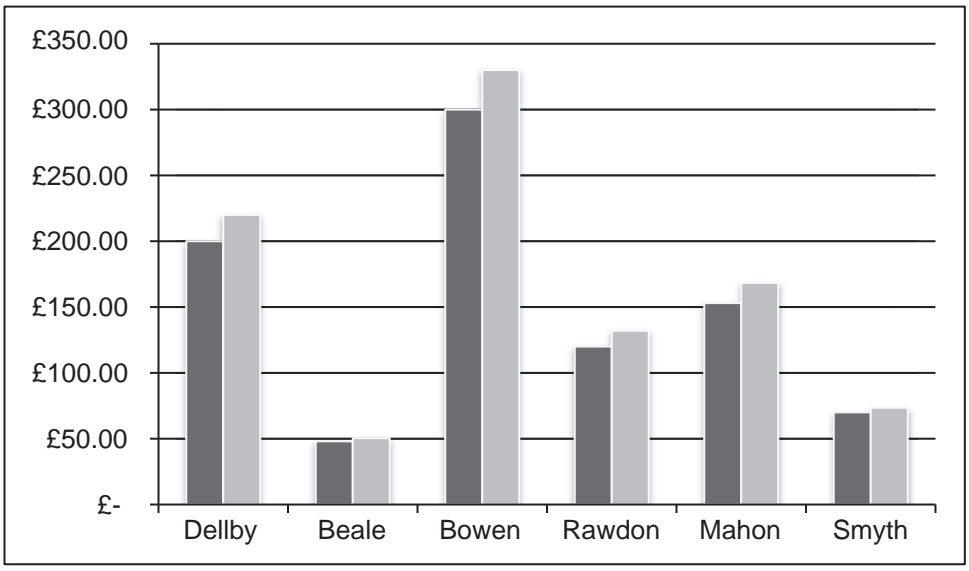

Below is a chart produced from the spreadsheet data shown.

Examiner Only	
Marks	Remark

Write down the **three** cell ranges used to produce this chart.

1. _____

2. _____

3. _____ [3]

www.StudentBounty.com

(f)

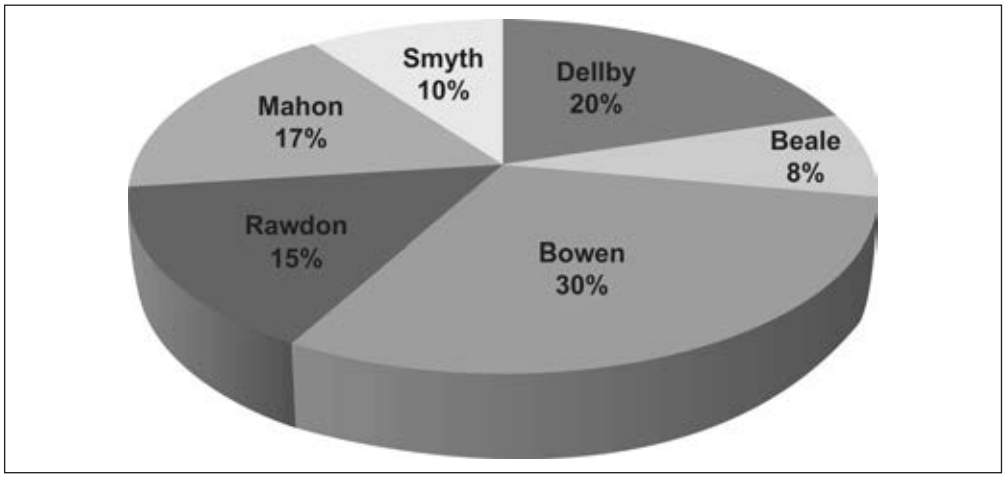

Joanne creates another chart, shown below. Describe the information presented on the chart.

_____

_____

_____ [2]

Examiner Only	
Marks	Remark
Total Question 2	

[Turn over

www.StudentBounty.com

Examiner Only	
Marks	Remark

3 JK Artform create digital and painted images of Northern Ireland landscapes. The company has its biggest client in the United States.

(a) Clients in the United States wish to meet the artists, so JK Artform have proposed using video conferencing for this purpose.

(i) What is video conferencing?

_____

_____

_____ [1]

(ii) What advice would you give to the company about the bandwidth required for video conferencing?

_____

_____

_____ [2]

(iii) Describe **one** way in which video conferencing is better for the environment.

_____

_____

_____ [2]

www.StudentBounty.com

(b) The director of JK Artform has decided to employ a number of teleworkers.

(i) The statements below are about teleworking. Write **TRUE** or **FALSE** beside each. The first one has been done for you.

Statement	TRUE/FALSE
Teleworking is the use of the telephone to make sales to customers.	**FALSE**
Teleworking allows employees to work flexible hours.	[1]
Teleworker activity is more difficult for managers to monitor.	[1]
Teleworking allows for a lot of face-to-face contact between workers.	[1]

(ii) Describe how the use of teleworkers will impact on the company in terms of:

- Recruiting employees
- Training employees
- Expenses and costs

Recruiting employees _____

_____

_____

_____

_____

Training employees _____

_____

_____

_____

_____

Examiner Only	
Marks	Remark

www.StudentBounty.com

Expenses and costs _____

_____

_____

_____

_____ [6]

Examiner Only	
Marks	Remark
Total Question 3	

www.StudentBounty.com

4 GoMusic is a small business which provides professional music tutoring. People register using an online form. The following rules apply:

- People must enter their surname onto the form.
- People must be aged 10–18.
- People can set up a member's account. If they do, they must select a password of at least eight characters.
- People may enter a budget for tutoring but it must be in pounds, e.g. £15.00.

Tick (✓) **one** validation check for each item of data and give a reason for each choice in the space provided.

Data	Validation Check	Reason for choice
(a) Surname	☐ Presence check ☐ Range check ☐ Length check ☐ Type check [1]	[1]
(b) Budget	☐ Presence check ☐ Range check ☐ Length check ☐ Type check [1]	[1]
(c) Age	☐ Presence check ☐ Range check ☐ Length check ☐ Type check [1]	[1]
(d) Password	☐ Presence check ☐ Range check ☐ Length check ☐ Type check [1]	[1]

Examiner Only	
Marks	Remark
Total Question 4	

[Turn over

www.StudentBounty.com

Examiner Only	
Marks	Remark

5 Increased usage of the Internet has changed the way people live. Most people do some shopping online.

(a) Circle **two** advantages that online shopping has brought to the customer.

No premises required	24/7 shopping	Fewer staff required	Larger range of shops	Goods are received immediately

[2]

In order to shop online customers can use their Credit or Debit Card.

(b) List **two** pieces of data they will have to enter from their card when purchasing goods online.

1. _____

2. _____ [2]

(c) Explain how the following help ensure that customer details are processed securely when shopping online.

- SET
- Encryption

SET _____

_____

_____

_____

_____

_____

www.StudentBounty.com

Encryption _____

_____

_____

_____

_____

_____ [6]

Examiner Only	
Marks	Remark
Total Question 5	

[Turn over

www.StudentBounty.com

6 Lucy is creating a database for her school project.

Examiner Only	
Marks	Remark

(a) Below is a section from the **Customer** table. Shade **one** record in the table.

Name	House number	Street	Town/City	Postcode
Mr Joe Watson	1	High Street	Belfast	BT4 6TD
Mr Jim Donald	31	Mary Street	Newry	BT24 6TL
Miss Amy White	52	West Street	Armagh	BT62 8TY
Ms Caitlin Rooney	2a	Church Walk	Lisburn	BT18 5FG

[1]

(b) Lucy needs to include a primary key in the **Video** table below.

Title	Genre	Rating	Number in stock
High School Musical	Musical	U	4
The Secret of the Unicorn	Comedy	PG	5
The Lion King	Musical	U	3
Footloose	Musical	12A	6

What is a primary key?

_____

_____ [1]

www.StudentBounty.com

The table below is a sample of data taken from the **Rental** table.

Rental No	Video ID	Member ID	Date Borrowed	Days Rented	Price per night
01	COM01	WAL01	20/05/2013	3	£3.50
02	CLA06	SMI01	20/05/2013	2	£3.00
02	MUS09	SMI01	20/05/2013	2	£4.00
03	THR11	BES02	24/05/2013	2	£3.50
04	DRA05	CLA05	26/05/2013	3	£3.00

(c) Suggest data types for the following fields in the **Rental** table.

Field Name	Data Type
Rental No	
Member ID	
Price per night	

[3]

Examiner Only	
Marks	Remark
Total Question 6	

www.StudentBounty.com

7 James is a GCSE student and needs some help in selecting appropriate storage media for his coursework. He has asked about the following storage devices.

Storage Device	Capacity
USB Memory Stick	2 Gigabyte
External Hard Drive	1 Terabyte
CD-R	650 Megabyte

(a) Complete the table below by inserting the name of the storage devices in order of their capacity, largest first.

Rank	Storage Device
1.	(largest capacity)
2.	
3.	(smallest capacity)

[3]

(b) James has decided to use either a DVD-RW or DVD-R. Tick (✓) **two** statements that are true about these storage devices.

Statement	Tick (✓)
Both DVD-R and DVD-RW are read only.	
DVD-R can be written to only once.	
DVD-RW can be written to many times.	
Both DVD-R and DVD-RW can be written to only once.	

[2]

Examiner Only	
Marks	Remark
Total Question 7	

www.StudentBounty.com

DO NOT WRITE ON THIS PAGE

(Questions continue overleaf)

www.StudentBounty.com

8

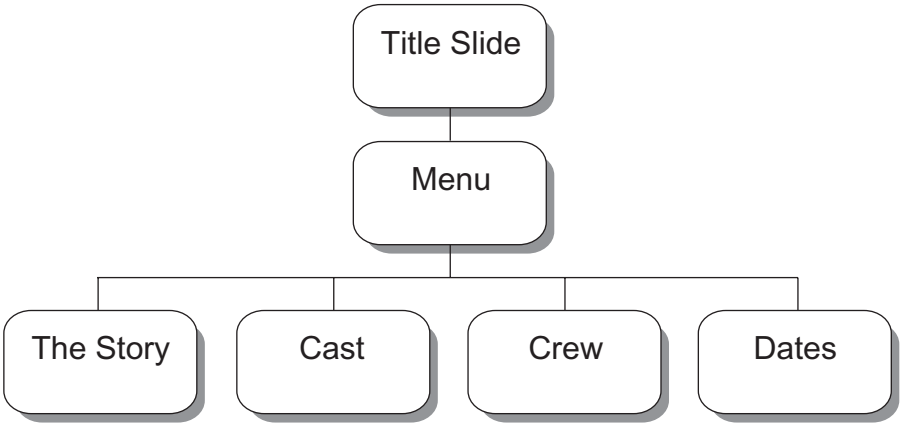

Liz wants her friend to make a multimedia presentation to advertise her high school musical "South Pacific" to parents at the Open Evening.

She wants parents to be able to select their own pathway through the presentation, so Liz creates this navigation plan to show how slides should be linked.

(a) In the table below, place a **tick** (✓) beside **two** presentation tools that would allow users to select different pathways through Liz's presentation.

Tool	**Tick (✓)**
Timings	
Buttons	
Hyperlinks	
Master slide	
Templates	

[2]

Examiner Only	
Marks	Remark

www.StudentBounty.com

Liz draws up the following storyboard for the first two slides of her presentation. She says she wants the presentation to contain animation and sound.

Examiner Only	
Marks	Remark

Title Slide

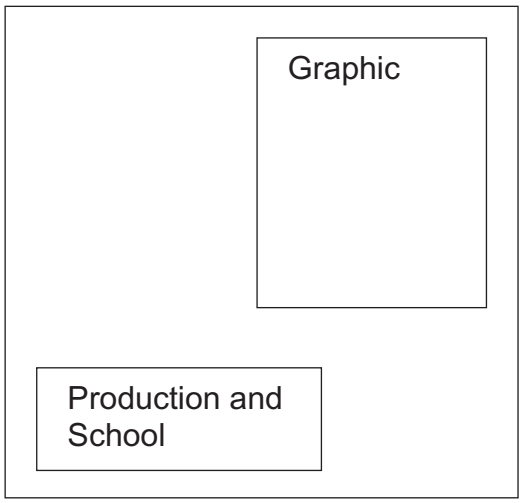

Menu Slide

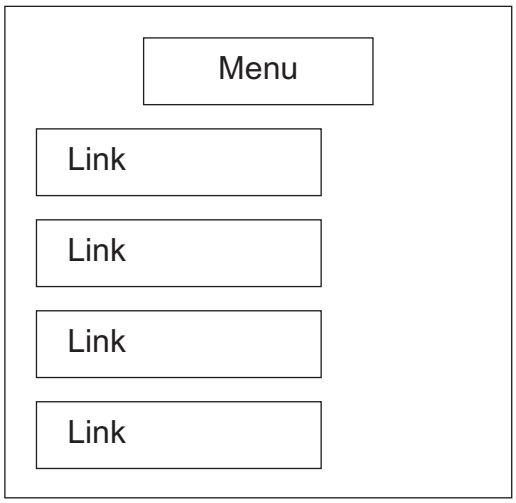

Her friend creates the following slides for the start of Liz's multimedia presentation.

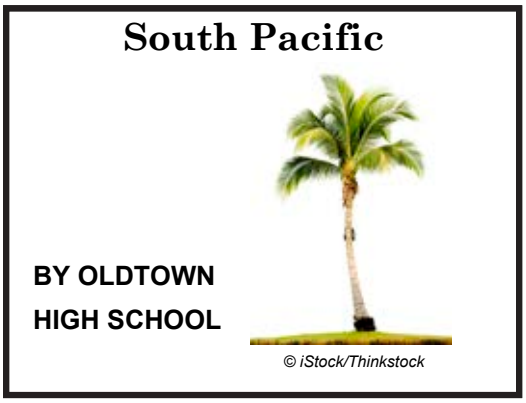

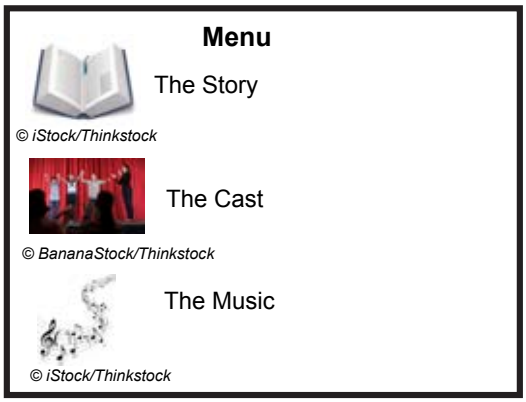

www.StudentBounty.com

Liz needs some advice on testing the completed presentation.

(b) Identify **three** elements of the completed presentation Liz should test and say how she would carry out each test.

Test 1 _____

_____

_____

_____

_____

Test 2 _____

_____

_____

_____

_____

Test 3 _____

_____

_____

_____

_____ [6]

Examiner Only	
Marks	Remark
Total Question 8	

www.StudentBounty.com

9 Jude is working on a project with a group of students from his English class. The students have to read a newspaper article and comment on the content.

(a) Give **one** reason why instant messaging would not be suitable for this task.

_____

_____ [1]

The students decide to use a bulletin board for the task.

(b) Use the words in the list below to complete the sentences which describe why a bulletin board is appropriate for this task (**not all words will be used**).

Offline **Replies** **Online** **Interactive**

Bulletin boards are not _____ . Not everyone in the group has to be _____ at the same time to take part in the discussion. Users can comment on the article and read the _____ from other group members at anytime. [3]

As part of the lesson the pupils will also link with another school using VoIP.

(c) Explain to Jude what is meant by VoIP.

_____

_____

_____

_____ [2]

Examiner Only	
Marks	Remark
Total Question 9	

[Turn over

www.StudentBounty.com

10 Jack's school uses a form to collect data from new students. The data is used to create information that can be used by the school.

Part of the form the school uses is shown below:

City High School

Pupil Number: _____

Address: _____

Telephone Number: _____

DOB: ____/____/____

How do you travel to school? _____

_____

LUNCHES? _____

SCHOOL CANTEEN? _____

PUPIL NAME: _____

www.StudentBounty.com

Explain how this data capture form can be improved upon by commenting on each of the following features of form design.

Font: _____

_____ [1]

Tick Boxes: _____

_____ [1]

Instructions: _____

_____ [1]

Examiner Only	
Marks	Remark
Total Question 10	

www.StudentBounty.com

11 Using the terms in the list below choose **one** term that best matches the definition in the left-hand column (**not all terms will be used**).

BACKUP **SEARCH ENGINE** **FIREWALL** **FIBRE OPTIC**

VIRTUAL LEARNING ENVIRONMENT **BLUETOOTH** **CSV**

OPTICAL MARK RECOGNITION **MIDI** **RTF**

TOUCH SCREEN **JPEG** **SEARCH CRITERIA**

Definition	**Term**
Software designed to protect a network from hacking via the Internet	
Technology which allows musical instruments to connect to a computer	
A software tool designed to deliver courses online	
A type of cable which sends data using light pulses	
A program used to find information on the Internet	
A wireless technology which can be used to connect a headset to a mobile phone	
A set of words used to find information on the Internet	
A compressed file format	
A method of data capture which detects the position of pencil marks on a form	
A copy of data currently held on a computer system	

[10]

Examiner Only	
Marks	Remark
Total Question 11	

THIS IS THE END OF THE QUESTION PAPER

www.StudentBounty.com

DO NOT WRITE ON THIS PAGE

www.StudentBounty.com

DO NOT WRITE ON THIS PAGE

For Examiner's use only	
Question Number	Marks
1	
2	
3	
4	
5	
6	
7	
8	
9	
10	
11	
Total Marks	

Examiner Number

Permission to reproduce all copyright material has been applied for.
In some cases, efforts to contact copyright holders may have been unsuccessful and CCEA will be happy to rectify any omissions of acknowledgement in future if notified.

www.StudentBounty.com