www.PapaCambridge.com

UNIVERSITY OF CAMBRIDGE INTERNATIONAL EXAMINATIONS
General Certificate of Education
Advanced Subsidiary Level and Advanced Level

CANDIDATE NAME	

CENTER NUMBER						CANDIDATE NUMBER				

BIOLOGY (US) **9184/31**

Advanced Practical Skills 1 **October/November 2013**

2 hours

Candidates answer on the Question Paper.

Additional Materials: As listed in the Confidential Instructions.

READ THESE INSTRUCTIONS FIRST

Write your Center number, candidate number and name on all the work you hand in.
Write in dark blue or black ink.
You may use a pencil for any diagrams, graphs or rough working.
Do **not** use red ink, staples, paper clips, highlighters, glue or correction fluid.
DO **NOT** WRITE IN ANY BARCODES.

Answer **all** questions.
Electronic calculators may be used.
You may lose marks if you do not show your working or if you do not use appropriate units.

At the end of the examination, fasten all your work securely together.
The number of marks is given in brackets [ ] at the end of each question or part question.

For Examiner's Use	
1	
2	
Total	

This document consists of **11** printed pages and **1** blank page.

DC (AC/CGW) 83451
© UCLES 2013

UNIVERSITY of CAMBRIDGE International Examinations

[Turn over

www.PapaCambridge.com

You are reminded that you have **only one hour** for each question in the practical examina

You should:

- read carefully through **the whole** of Question 1 and Question 2
- then plan your use of **the time** to make sure that you finish all the work that you would like to do.

You will **gain marks** for recording your results according to the instructions.

1 Agar pieces can be used to investigate diffusion.

You are required to investigate the effect of ascorbic acid (independent variable) diffusing into stained agar pieces.

As ascorbic acid, **A**, diffuses into the stained agar piece it causes the piece to decolorize (lose its blue color).

You are provided with:

labeled	contents	hazard	volume / cm^3
A	0.10% ascorbic acid	irritant	100
W	distilled water	none	100

labeled	contents	hazard	size
U	agar block containing a blue stain	none	at least 60 mm × 40 mm

Read steps 1–6 before proceeding.

Proceed as follows:

1. You are required to dilute the 0.10% ascorbic acid, **A**, to provide a range of known concentrations using **simple dilution**.

© UCLES 2013

www.PapaCambridge.com

(a) **(i)** Decide which concentrations of ascorbic acid to make, then complete Table

- The difference between each concentration should be 0.02%.
- You will need to make up 20 cm^3 of each concentration.

Table 1.1

volume of ascorbic acid / cm^3	volume of distilled water / cm^3	percentage concentration of ascorbic acid
20	0	0.10

[3]

2. Prepare all the concentrations of ascorbic acid as in Table 1.1 in the beakers or containers provided.

© UCLES 2013

www.PapaCambridge.com

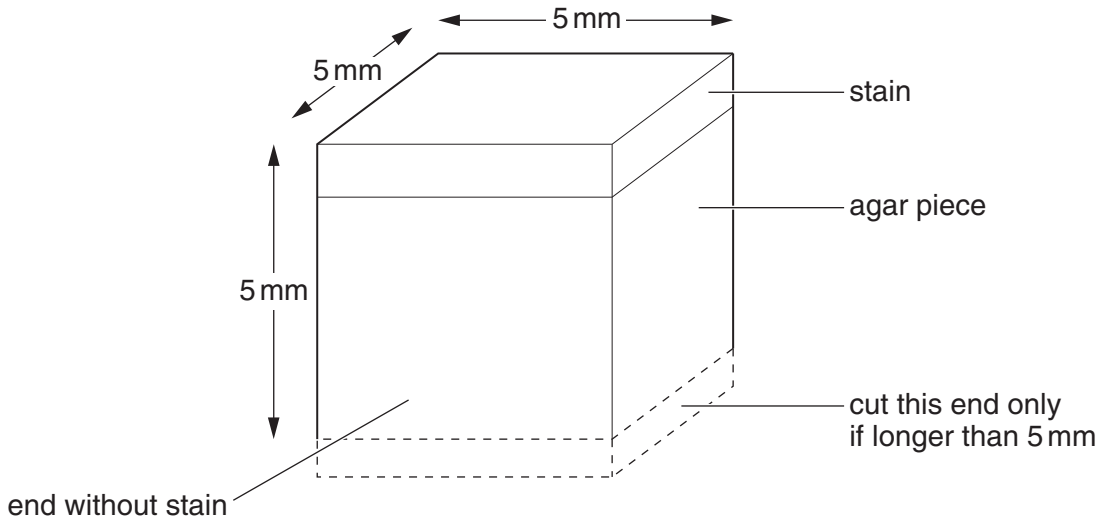

Fig. 1.1

You will need to cut the agar block, **U**, into smaller pieces as shown in Fig. 1.1.
To avoid staining your skin, try not to touch the agar.
You may use the blunt forceps and paper towels to handle the agar.

3. Place the agar block onto a damp paper towel and cut the block into identical pieces of 5 mm × 5 mm × 5 mm as shown in Fig. 1.1.
You will need to consider the number of pieces needed for each concentration of ascorbic acid you have stated in Table 1.1 on page 3.

   Fig. 1.1 shows the measurement of the agar pieces that you need.

4. Put the prepared agar pieces into each of the concentrations of ascorbic acid. Immediately start timing.

5. Gently stir the contents of each beaker or container at regular intervals.

6. Record the time taken for the pieces to decolorize.
After 15 minutes, if any agar piece has not decolorized, **stop timing**, and record 'more than 900'.

© UCLES 2013

www.PapaCambridge.com

(ii) Prepare the space below and record your results.

[5]

(iii) Identify **two** significant sources of error in this investigation.

.....

.....

.....

.....

.....[2]

(iv) Describe **three** modifications to this investigation which would improve the confidence in your results.

.....

.....

.....

.....

.....

.....

.....[3]

© UCLES 2013

www.PapaCambridge.com

A student investigated measuring the concentration of ascorbic acid in different so
by using a color change with an indicator.
The greater the volume of indicator added the greater the concentration of ascorbic ac
in the solution.

The student's results are shown in Table 1. 3.

Table 1.3

percentage concentration of ascorbic acid	volume of indicator / cm^3
0.10	0.25
0.30	0.75
0.60	1.45
0.70	1.75
1.00	2.50

(b)

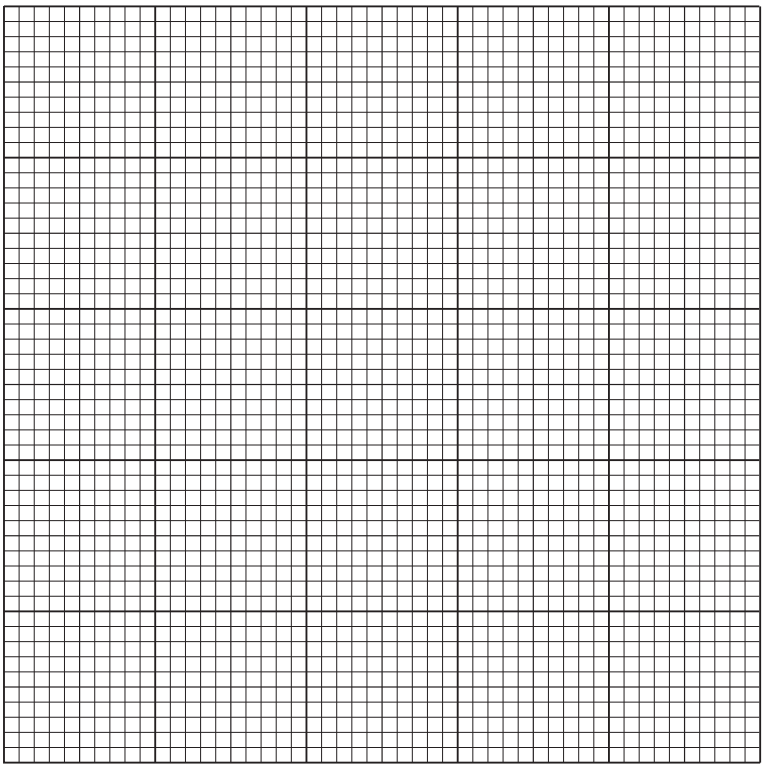

(i) Plot a graph of the data shown in Table 1.3.

[4]

(ii) Use your graph to estimate the concentration of ascorbic acid present in a solution that required 0.875 cm^3 of indicator.

Show clearly on your graph how you obtained the ascorbic acid concentration.

concentration of ascorbic acid .....[2]

[Total: 19]

© UCLES 2013

www.PapaCambridge.com

2 **J1** is a slide of a transverse section through a tubular organ which is involved in trans

(a)

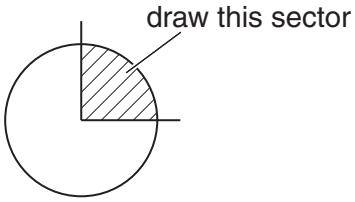

Fig. 2.1

(i) Draw a large plan diagram of the part of the tube on **J1** indicated by the shade sector in Fig. 2.1.

On your diagram, use a label line and label to show the muscle tissue.

[5]

(ii) State **one** observable feature of the tube on **J1** which supports the conclusion that the tube is involved in transport.
Explain how this feature supports the conclusion.

.....

.....

.....

.....

.....[2]

© UCLES 2013

www.PapaCambridge.com

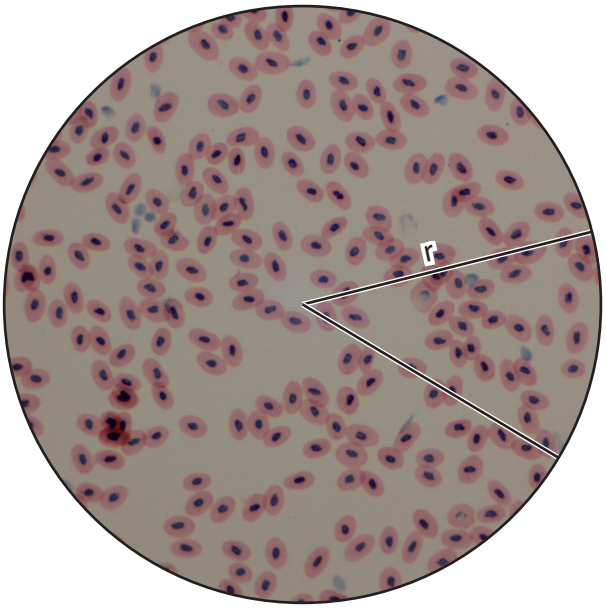

Fig. 2.2 is a photomicrograph of blood cells in a field of view.

magnification x 200

Fig. 2.2

Fig. 2.2 shows many blood cells. There are too many red blood cells to count, so the technique of sampling may be used to estimate the number of red blood cells in the field of view.

A sample should be counted in a known smaller area and then the result multiplied to obtain an estimate of the number of red blood cells in the whole field of view.

For example, if the number of red blood cells is counted in an eighth of the area of the field of view then this number would be multiplied by 8 to obtain the total number in the area of the field of view.

(b) (i) Count and record the **sample number** of red blood cells in the eighth of the area of the field of view.

- Mark clearly **on Fig. 2.2** each of the red blood cells counted.
- Estimate the number of red blood cells in the whole field of view.

You will lose marks if you do not show your working.

number of red blood cells in the field of view ..... [2]

© UCLES 2013

www.PapaCambridge.com

To find the area of the field of view you need to calculate the **actual length** of lin radius of the circle, in mm.

(ii) Use the magnification on Fig. 2.2 to calculate the **actual length** of line **r** in mm.

actual length ..... mm

Use the actual length of line **r** to calculate the area of the field of view using the formula for the area of a circle:

area of a circle πr^2
$\pi = 3.14$
r = radius of field of view

area of field of view ..... mm^2 [2]

(iii) Calculate the number of red blood cells per mm^2 using your answers in **(b)(i)** and **(b)(ii)**.

You will lose marks if you do not show your working.

number of red blood cells ..... mm^{-2} [2]

© UCLES 2013

www.PapaCambridge.com

A group of people climbed a mountain. They started at sea level (0.0 km) and rea height of 6 km above sea level in 60 days.

The average number of red blood cells per cm^3 of blood was calculated for the group of people at the start of the climb and at 20 day intervals.

The data is shown in Table 2.1.

Table 2.1

days	height above sea level / km	average number of red blood cells for the group / millions per cm^3
0	0.0	4.7
20	3.0	5.5
40	4.5	6.3
60	6.0	6.5

(iv) Describe the trend in the average number of red blood cells with height above sea level and explain the advantages of this trend.

.....

.....

.....

.....

.....

.....

.....[3]

© UCLES 2013

www.PapaCambridge.com

Fig. 2.3 is a photomicrograph of blood from a different organism.

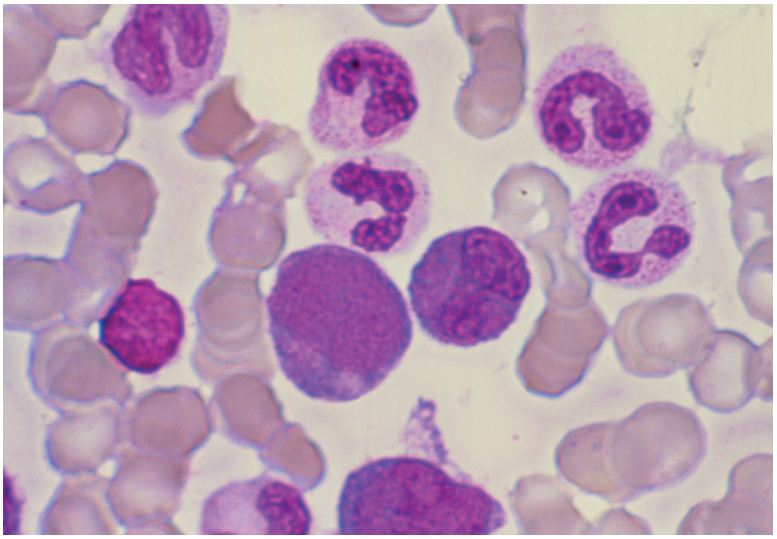

Fig. 2.3

(c) Make a drawing of white blood cells as observed in Fig. 2.3 made up of:

- **two** cells of one type of white blood cell
- **two** cells of a different type of white blood cell.

The drawings should show any differences in size (linear magnification) observed between each type of cell.

On your drawing, use a label line and label to show one nucleus.

[5]

[Total: 21]

© UCLES 2013

BLANK PAGE

www.PapaCambridge.com

Copyright Acknowledgements:

Question 2 Fig. 2.3 © BIOPHOTO ASSOCIATES/SCIENCE PHOTO LIBRARY.

Permission to reproduce items where third-party owned material protected by copyright is included has been sought and cleared where possible. Every reasonable effort has been made by the publisher (UCLES) to trace copyright holders, but if any items requiring clearance have unwittingly been included, the publisher will be pleased to make amends at the earliest possible opportunity.

University of Cambridge International Examinations is part of the Cambridge Assessment Group. Cambridge Assessment is the brand name of University of Cambridge Local Examinations Syndicate (UCLES), which is itself a department of the University of Cambridge.

© UCLES 2013