www.PapaCambridge.com

UNIVERSITY OF CAMBRIDGE INTERNATIONAL EXAMINATIONS
General Certificate of Education
Advanced Subsidiary Level and Advanced Level

CANDIDATE NAME	

CENTRE NUMBER						CANDIDATE NUMBER				

8271230862

COMPUTING **9691/23**

Paper 2 **October/November 2012**

2 hours

Candidates answer on the Question Paper.

No additional materials are required.

READ THESE INSTRUCTIONS FIRST

Write your Centre number, candidate number and name on all the work you hand in.
Write in dark blue or black pen.
You may use a soft pencil for any diagrams, graphs or rough working.
Do not use staples, paper clips, highlighters, glue or correction fluid.
DO **NOT** WRITE IN ANY BARCODES.

Answer **all** questions.

At the end of the examination, fasten all your work securely together.
The number of marks is given in brackets [ ] at the end of each question or part question.

This document consists of **13** printed pages and **3** blank pages.

© UCLES 2012

www.PapaCambridge.com

Soni works for a software house which has been asked to design software for Super B company that specialises in hiring out motorbikes.

For iner's

1 Soni decides on the main tasks:

- enter bike details
  - bike specification
  - service history
  - hire rates
- enter bike hire details

(a)

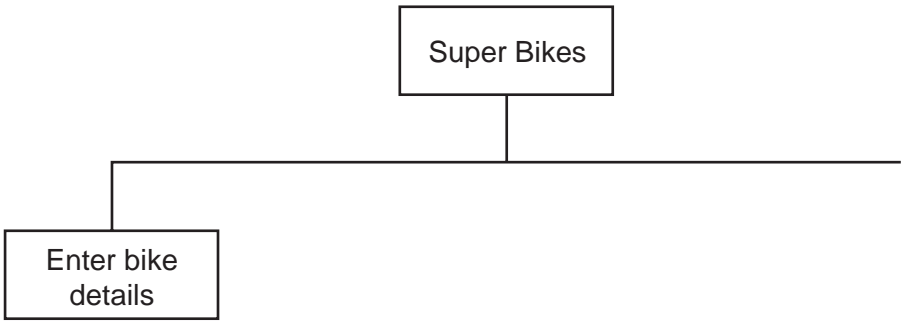

Complete the structure diagram showing these tasks.

[2]

(b) Entering hire rate details has two subtasks:

- input daily rates
- input weekly rates

Add these to the structure diagram in part **(a)**. [1]

www.PapaCambridge.com

For Examiner's

(c) The type of each bike is also recorded. The intention of this pseudocode is to only trial, scooter and road as valid bike types.

```
INPUT BikeType
IF ((BikeType = "trial") AND (BikeType = "scooter"))
                                          OR (BikeType = "road")
   THEN
      OUTPUT BikeType " is valid"
   ELSE
      OUTPUT "Invalid"
ENDIF
```

State the output when the BikeType input is:

(i) scrambler .....

(ii) trial .....

(iii) road ..... [3]

(d) Rewrite the line in the pseudocode in part **(c)** which needs changing in order to correctly validate bike types.

.....

..... [1]

www.PapaCambridge.com

For Examiner's

(e) (i) All bike registrations are five characters long, and have the format BKXXX, X is a digit.
For example, `BK572` is a valid registration.

In a high-level programming language write code that will validate the format of a registration input into the variable `BikeReg`. (Add extra line numbers if required.)

Programming language used .....

Code

1 .....

2 .....

3 .....

4 .....

5 .....

6 .....

7 .....

8 .....

.....

.....

.....

.....

.....

.....

.....

.....

.....

.....

.....

.....

.....

..... [10]

www.PapaCambridge.com

For Examiner's

(ii) Explain why `487BK` is an invalid bike registration.

.....

.....

State the line number of your code in part **(e)(i)** which detects that it is invalid.

Line Number ..... [2]

(f) The code in part **(e)(i)** will be subject to black box testing and white box testing.

Explain how this testing will be carried out.

(i) Black box testing

.....

.....

.....

.....

.....

..... [3]

(ii) White box testing

.....

.....

.....

.....

.....

..... [3]

www.PapaCambridge.com

For Examiner's

2

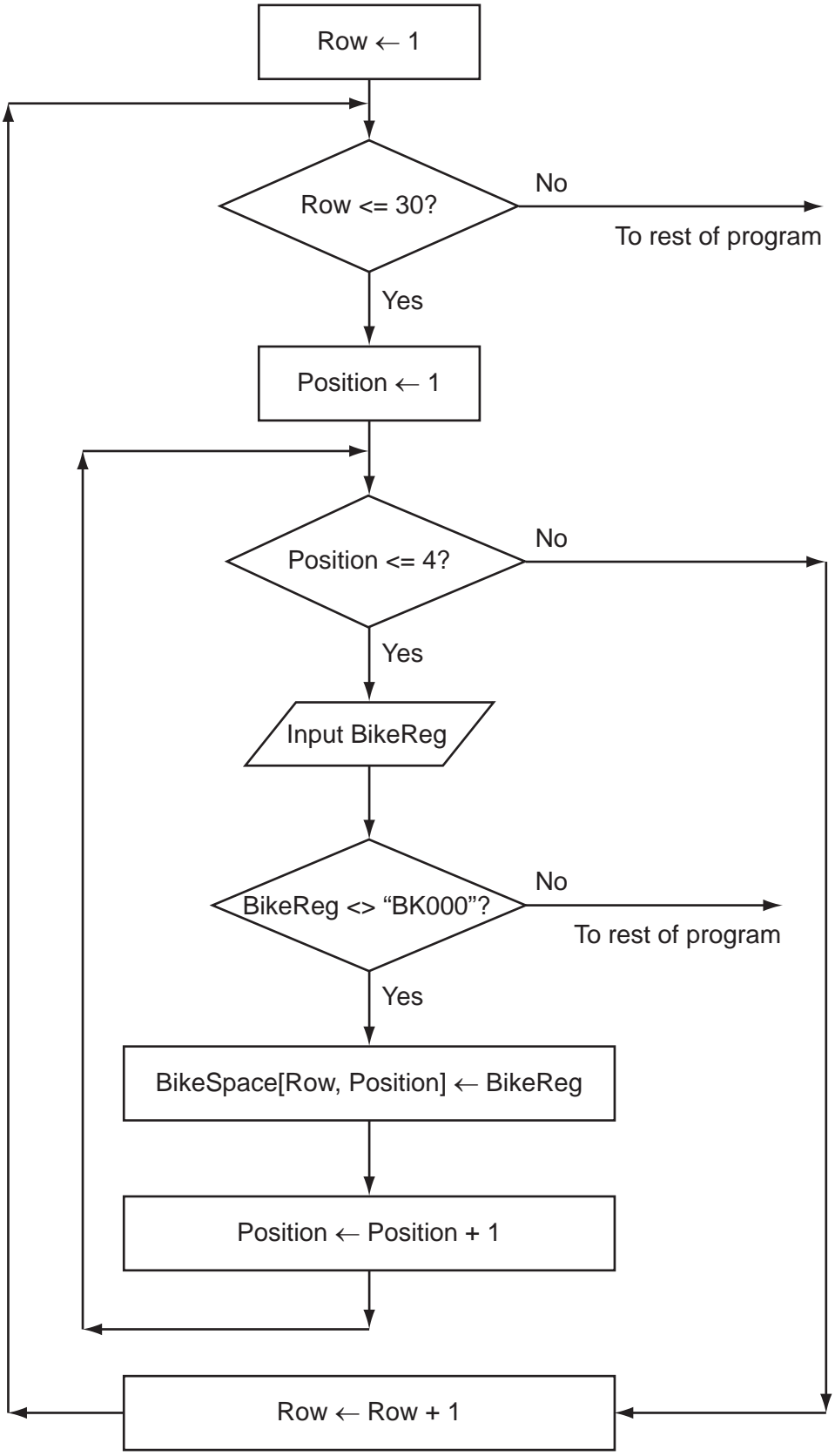

Super Bikes owns a rectangular parking area with 30 rows; each row has 4 bike spac
Each bike is always parked in the same space.
The array `BikeSpace[30,4]` stores the bike registrations.
Soni uses a flowchart to help him design a module to populate the array with the bike registrations.
Input is terminated using the rogue value "`BK000`".

www.PapaCambridge.com

For Examiner's

(a) Complete the trace table for the flowchart with the first five bike registration values to be entered are BK707, BK380, BK162, BK747 and BK913.
The row with the headings will also have to be completed.

Row	Position	Row<=30			BikeSpace				
					[1,1]				
1	1	TRUE			BK707				

[6]

www.PapaCambridge.com

For Examiner's

(b)

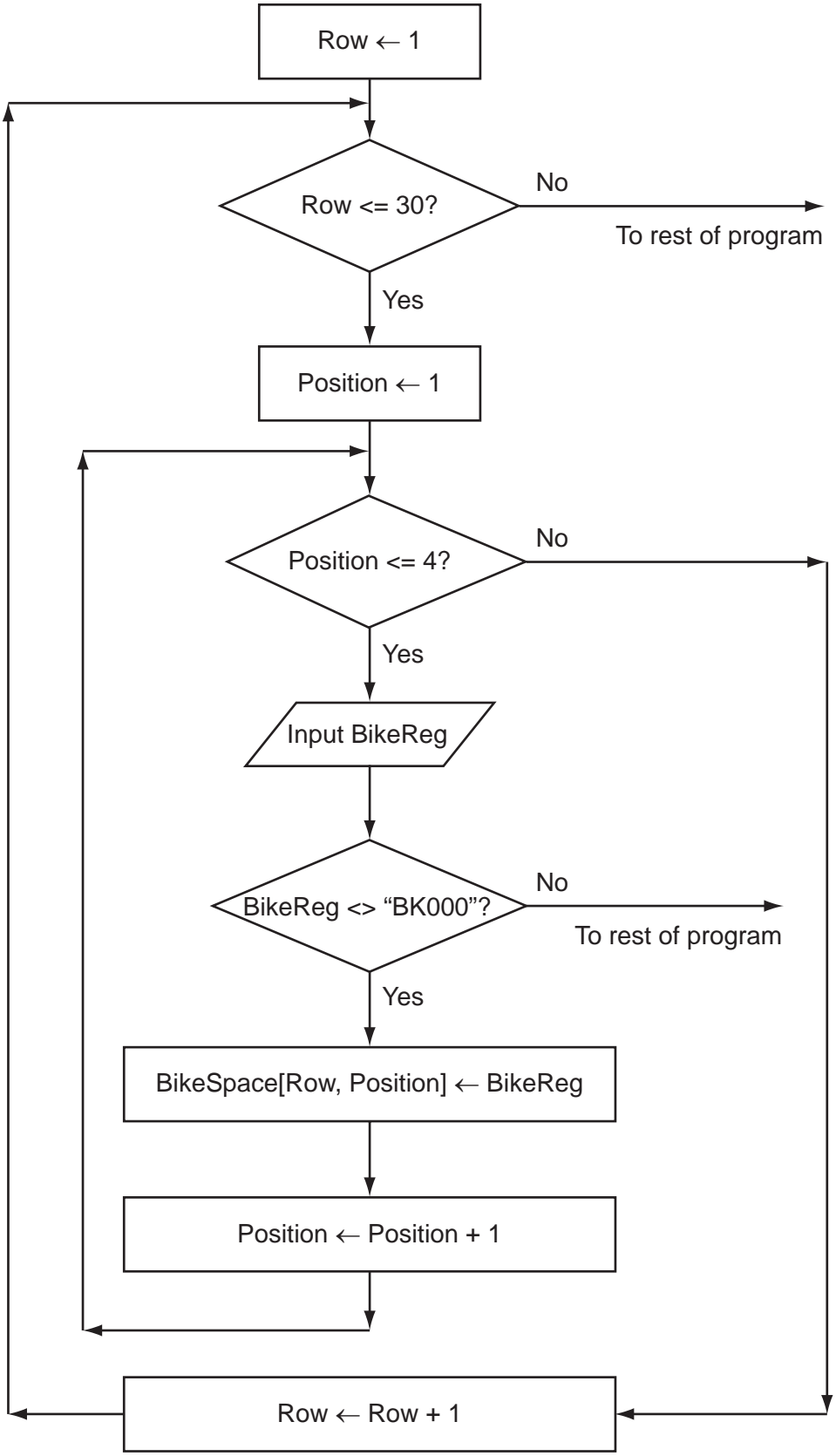

From the flowchart write the module code, using nested `REPEAT…UNTIL` loops. Ensure that your code demonstrates good programming practice.

www.PapaCambridge.com

For Examiner's

Programming language used .....

Code

.....

.....

.....

.....

.....

.....

.....

.....

.....

.....

.....

..... [7]

www.PapaCambridge.com

For Examiner's

(c) **(i)** One of the modules uses the expression:

```
Area /(SpaceWidth * SpaceLength - EmptySpaces)
```

State the value of the part of the expression inside the brackets when

```
SpaceWidth ← 7
SpaceLength ← 4
EmptySpaces ← 28
```

..... [1]

(ii) If this expression is used with the above values, there will be an error.

State the name of this type of error.

..... [1]

(iii) Explain how the programmer can stop this type of error occurring during execution.

.....

.....

.....

..... [2]

(d) There are a number of debugging tools associated with high-level languages.

Describe how breakpoints and a variable watch can be used when developing a program.

.....

.....

.....

.....

.....

.....

.....

..... [4]

www.PapaCambridge.com

For Examiner's

3 Super Bikes will need a printed report that shows all the hires made in a given grouped by insurance rating (A, B or C) and the income each hire generated. The re should include the total income figure for each insurance group.

Design the layout of the report.

[7]

4 Super Bikes will store the data in files.

(a) One file will store the following data:

- bike registration
- purchase cost of bike
- insurance rating (A, B or C only)
- whether or not service is due

Complete the following table. Use a single value only for Field Size.

Field Name	Data Type	Field Size (in bytes)
`BikeReg`		
`PurchaseCost`		
`InsuranceRating`		
`ServiceDue`		

[4]

www.PapaCambridge.com

For Examiner's

(b) Estimate the size, in kilobytes, of the file if it stores the details of 1000 bikes. Sho working.

.....

.....

.....

.....

.....

.....

.....

..... [4]

(c) **(i)** Using a high-level programming language, define a bike record with identifier `HireBike` and the fields listed in part **(a)**.

Programming language .....

Code

.....

.....

.....

.....

.....

.....

.....

..... [5]

www.PapaCambridge.com

For Examiner's

(ii) Bike records are stored in a file `SuperBikes`.

Write the code to read every bike record, count the number of bikes where servic is due and output the result. You should assume that the file is not already in use.

.....

.....

.....

.....

.....

.....

.....

.....

.....

.....

.....

.....

.....

.....

.....

.....

.....

..... [9]

BLANK PAGE

www.PapaCambridge.com

BLANK PAGE

www.PapaCambridge.com

BLANK PAGE

www.PapaCambridge.com

Permission to reproduce items where third-party owned material protected by copyright is included has been sought and cleared where possible. Every reasonable effort has been made by the publisher (UCLES) to trace copyright holders, but if any items requiring clearance have unwittingly been included, the publisher will be pleased to make amends at the earliest possible opportunity.

University of Cambridge International Examinations is part of the Cambridge Assessment Group. Cambridge Assessment is the brand name of University of