Cambridge Assessment International Education

# Cambridge International AS & A Level

**DESIGN & TECHNOLOGY** **9705/12**

Paper 1 **May/June 2022**

**3 hours**

You must answer on the answer booklet/paper.

You will need: Answer booklet/A4 paper
A3 drawing paper (2 sheets)
A range of design drawing equipment
Coloured pencils
Extra sheets of A3 drawing paper if needed

**INSTRUCTIONS**

- Answer **three** questions in total:
  - Section A: answer **one** question on the answer booklet/A4 paper provided.
  - Section B: answer **one** question on the answer booklet/A4 paper provided.
  - Section C: answer **one** question on A3 drawing paper. Use both sides of the paper.
- You may request additional sheets of A3 drawing paper, but only if you have used up both sides of each of the 2 sheets provided.
- If you have been given an answer booklet, follow the instructions on the front cover of the answer booklet.
- Use a black or dark blue pen.
- Write your name, centre number and candidate number on all the work you hand in.
- Do **not** use an erasable pen or correction fluid.
- You may use an HB pencil, or coloured pencils as appropriate, for any diagrams, graphs or rough working.
- At the end of the examination, fasten all your work together. Do **not** use staples, paper clips or glue.

**INFORMATION**

- The total mark for this paper is 120.
- The number of marks for each question or part question is shown in brackets [ ].
- All dimensions are in millimetres.

This document has **12** pages. Any blank pages are indicated.

DC (LK/FC) 303206/2
© UCLES 2022

## Section A

Answer **one** question from this section on the Answer Booklet/A4 paper provided.

**1**

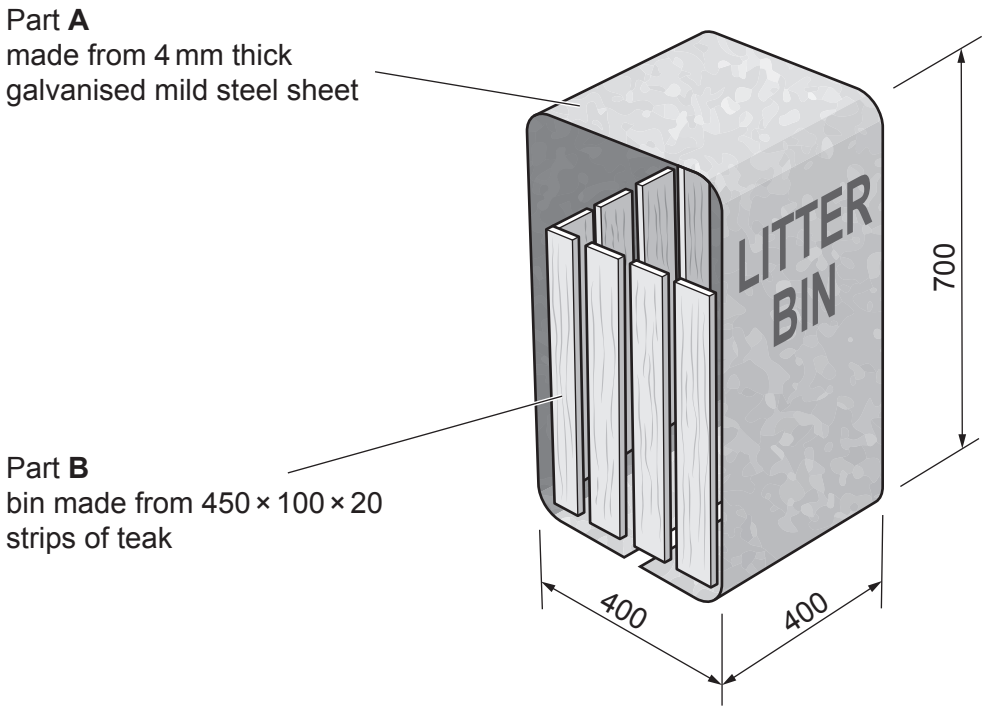

**Fig. 1.1**

Fig. 1.1 gives details of a litter bin which is to be made in a school workshop.

**(a)** Give **two** reasons why galvanised mild steel sheet is a suitable material for Part **A**. [2]

**(b)** Use notes and sketches to describe:

**(i)** how Part **A** could be cut and folded into shape [6]

**(ii)** a method of accurately applying the words LITTER BIN to Part **A** [6]

**(iii)** how Part **B** could be made. [6]

You must give details about the tools, equipment and processes involved and the safety precautions that have to be undertaken at each stage.

**2**

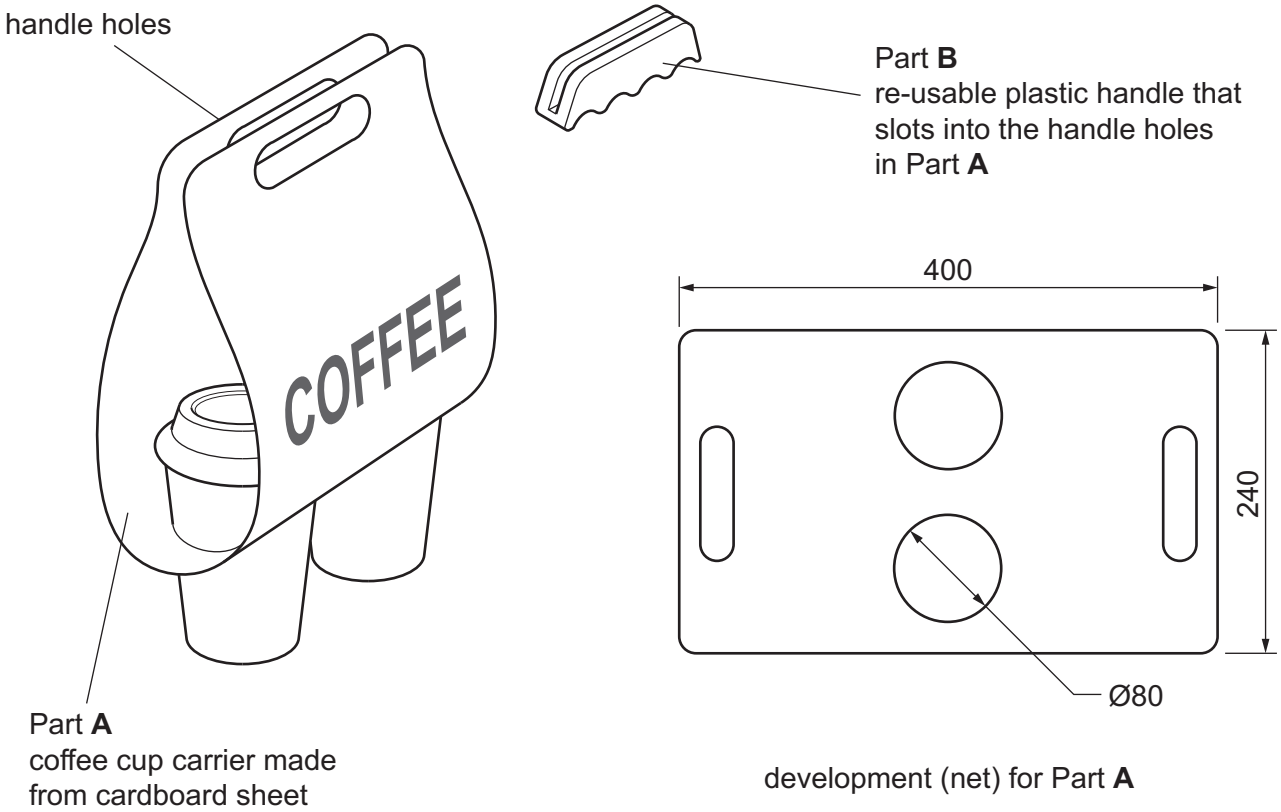

**Fig. 2.1**

Fig. 2.1 gives details of a design for a coffee cup carrier which is to be made in a school workshop.

**(a)** Give **two** reasons why cardboard is a suitable material for Part **A**. [2]

**(b)** Use notes and sketches to describe:

**(i)** a method of adding the word COFFEE to Part **A** [6]

**(ii)** how the development (net) for Part **A** could be marked out and cut to shape. [6]

You must give details about the tools, equipment and processes involved and the safety precautions that have to be undertaken at each stage.

**(c)** Use notes and sketches to describe a method of making a batch of 500 of Part **B**. [6]

**3**

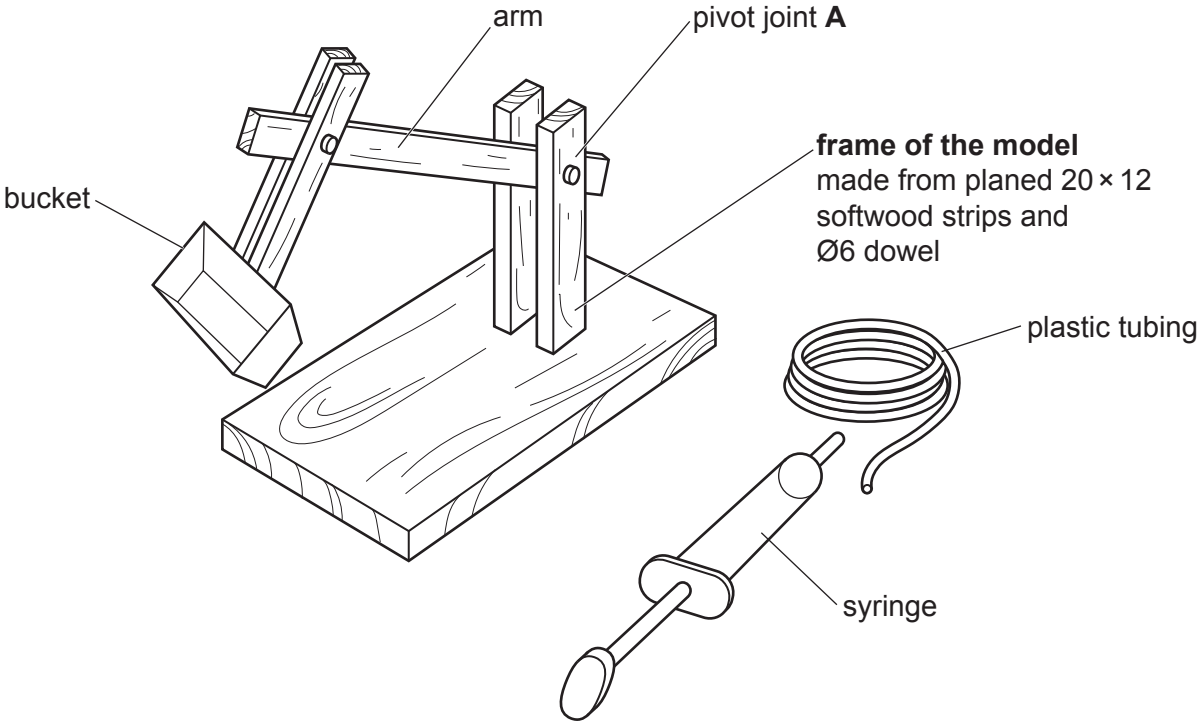

**Fig. 3.1**

Fig. 3.1 gives details of the parts of a model of an earth digger arm which is to be made in a school workshop.

**(a)** Give **two** reasons why fluids are used in hydraulic systems. [2]

**(b)** Use notes and sketches to describe how to:

**(i)** prepare planed softwood strips from a rough sawn plank [6]

**(ii)** accurately construct pivot joint **A**. [6]

You must give details about the tools, equipment and processes involved and the safety precautions that have to be undertaken at each stage.

**(c)** Use sketches and notes to show how the earth digger arm could be made to move up and down using syringes and plastic tubing. [6]

## Section B

Answer **one** question from this section on the Answer Booklet/A4 paper provided.

**4**

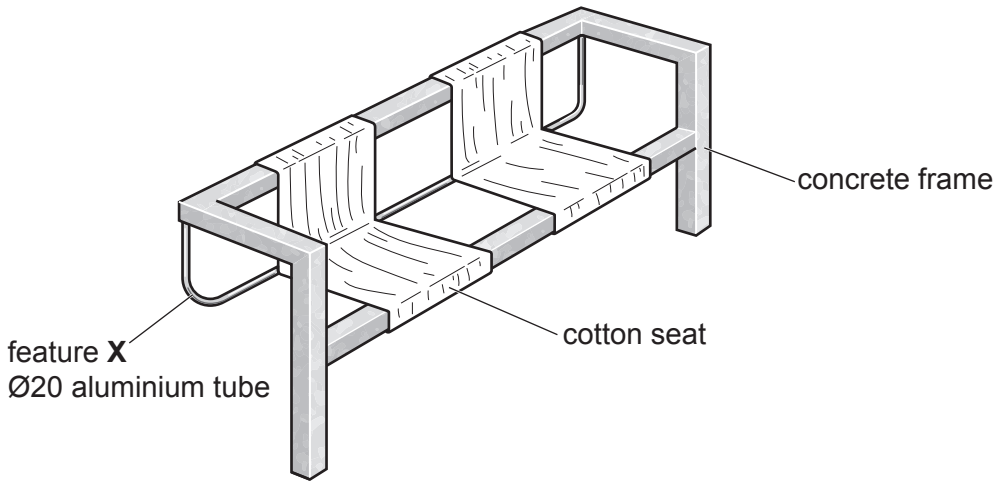

**Fig. 4.1**

Fig. 4.1 gives details of an incomplete outdoor bench. The frame of the bench is made from concrete and the seats from cotton.

**(a)** Explain the function of the design feature shown at **X**. [2]

**(b)** Identify and describe **two** problems with the design of the outdoor bench. [4]

**(c)** Use notes and sketches to explain how the outdoor bench would need to be changed to overcome the **two** problems you have identified in **part (b)**. [6]

**(d)** Discuss why designers of products, such as the outdoor bench, consider the effects of different surface finishes on visual and tactile senses. Your answer should:

**(i)** analyse the given situation and identify **three** relevant issues raised by the question [3]

**(ii)** explain why you consider these issues to be relevant [3]

**(iii)** contain specific examples/evidence to support your conclusions. [2]

**5**

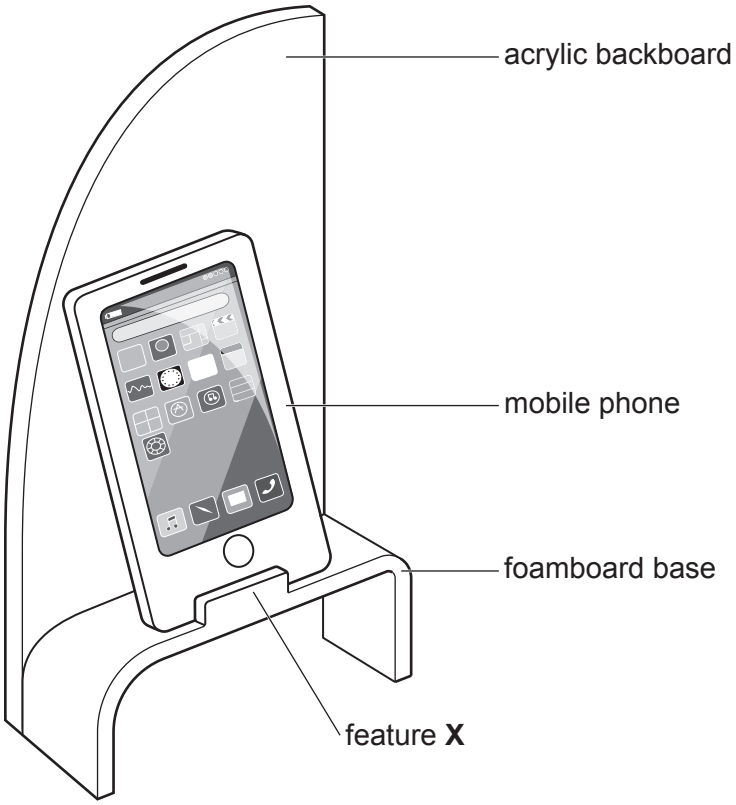

**Fig. 5.1**

Fig. 5.1 gives details of a point of sale (POS) display for a new mobile phone called the 'Radius'.

**(a)** Explain the function of the design feature shown at **X**. [2]

**(b)** Identify and describe **two** problems with the design of the point of sale (POS) display. [4]

**(c)** Use notes and sketches to explain how the point of sale (POS) display would need to be changed to overcome the **two** problems you have identified in **part (b)**. [6]

**(d)** Discuss why designers and manufacturers of products, such as the point of sale (POS) display for a mobile phone, work to a detailed specification of requirements. Your answer should:

**(i)** analyse the given situation and identify **three** relevant issues raised by the question [3]

**(ii)** explain why you consider these issues to be relevant [3]

**(iii)** contain specific examples/evidence to support your conclusions. [2]

**6**

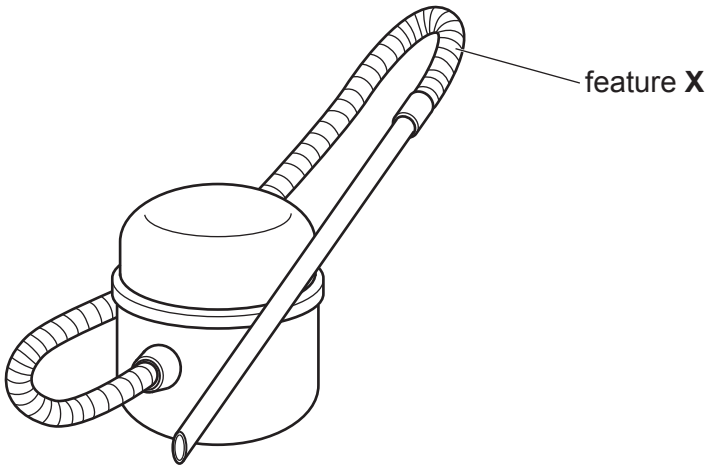

**Fig. 6.1**

Fig. 6.1 gives details of an incomplete electric vacuum cleaner.

**(a)** Explain the function of the design feature shown at **X**. [2]

**(b)** Identify and describe **two** problems with the design of the electric vacuum cleaner. [4]

**(c)** Use notes and sketches to explain how the electric vacuum cleaner would need to be changed to overcome the **two** problems you have identified in **part (b)**. [6]

**(d)** Discuss why designers of products, such as the electric vacuum cleaner, use the basic control principles of input, output, feed-back and amplification to demonstrate how their ideas will function. Your answer should:

**(i)** analyse the given situation and identify **three** relevant issues raised by the question [3]

**(ii)** explain why you consider these issues to be relevant [3]

**(iii)** contain specific examples/evidence to support your conclusions. [2]

## Section C

Answer **one** question from this section on the plain A3 paper provided.

You are provided with two sheets of plain A3 paper. You should use **both** sides of the paper. **Each** of the four parts **(a)–(d)** of the question you choose to answer should take up one side of paper.

When you are asked to **develop** a design you must show, using notes and sketches, the development and evaluation of a **range** of ideas into a single design solution. The design proposal should be annotated to give details about materials, joining methods and important sizes.

**7**

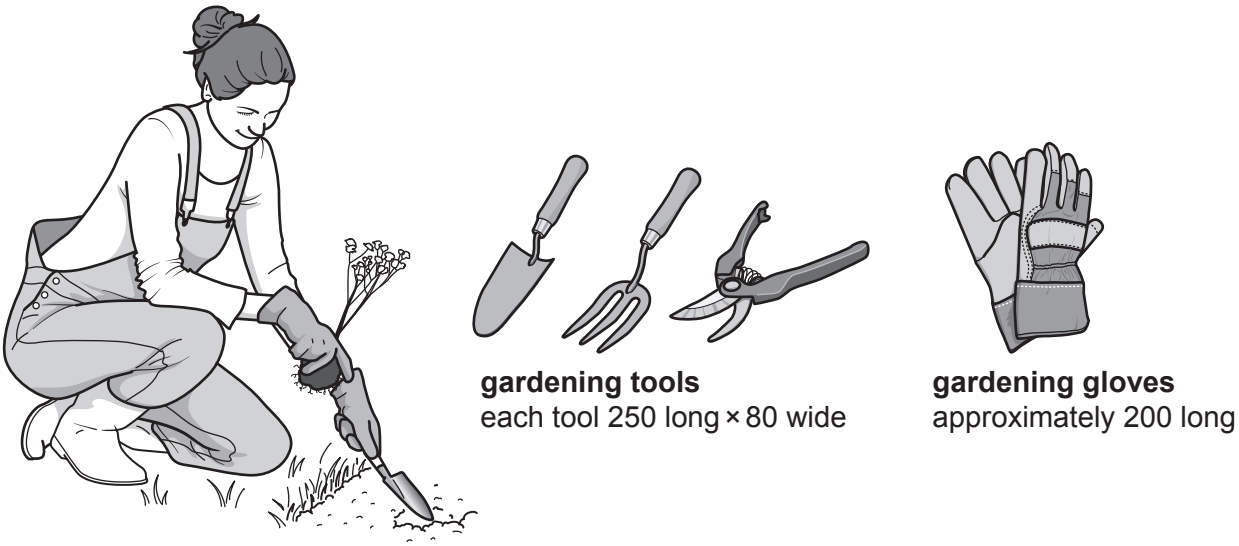

**Fig. 7.1**

Fig. 7.1 shows a person gardening and a range of gardening equipment.

**(a)** Use notes and sketches to **develop** a design for a gardening aid. The gardening aid must:
- provide a flat surface that can be knelt on
- have a handle to steady the user
- be easily moved around the garden. [20]

**(b)** Use notes and sketches to **develop** a design for a holder for the gardening tools that attaches to the gardening aid designed in **part (a)**. The tools must be easily removed from the holder. [20]

**(c)** Use notes and sketches to **develop** a design for a container for garden rubbish that attaches to the gardening aid designed in **part (a)**. The container must include a place for the gardening gloves. [20]

**(d)** Produce a pictorial (3D) rendered drawing of the complete gardening aid which shows all of the features that you have designed in **parts (a)–(c)**. [20]

**8**

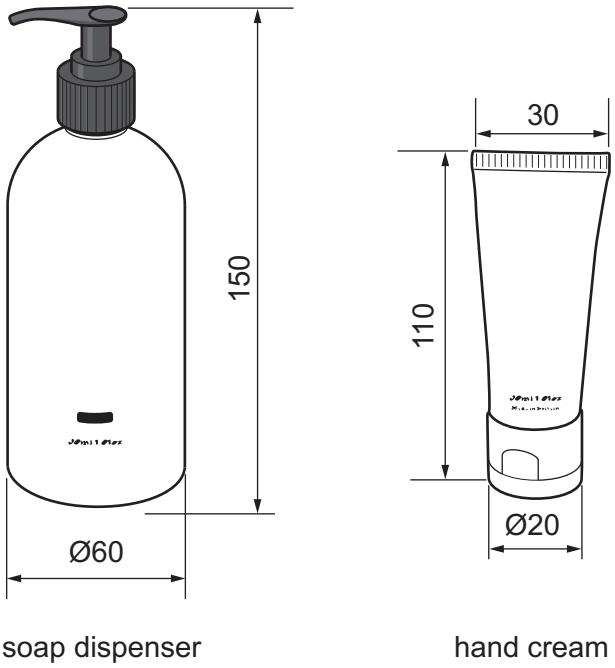

**Fig. 8.1**

Fig. 8.1 shows two products that are to be packaged in a hand care gift set.

**(a)** Use notes and sketches to **develop** a design for a brand for the hand care gift set based upon the name 'SoSoft'. [20]

**(b)** Use notes and sketches to **develop** a design for a plastic tray to hold the two products that are to be packaged in the hand care gift set. [20]

**(c)** Use notes and sketches to **develop** a design for a one-piece development (net) for a package that holds the plastic tray, including the two products, designed in **part (b)**. [20]

**(d)** Produce a pictorial (3D) rendered drawing of the complete package for the hand care gift set which shows all of the features that you have designed in **parts (a)–(c)**. [20]

**9**

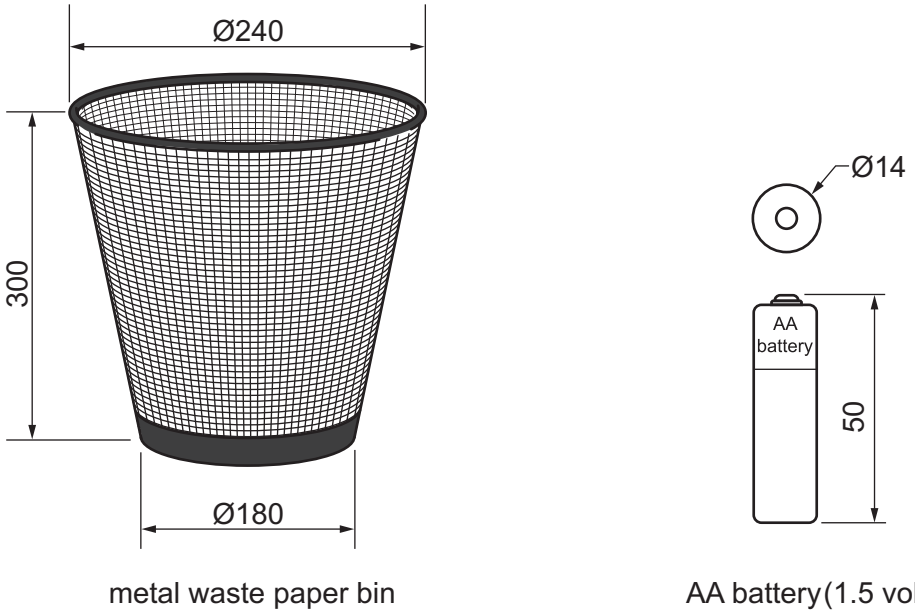

**Fig. 9.1**

Fig. 9.1 shows a metal waste paper bin and the sizes of an AA battery. A paper shredder is to be attached to the top of the waste paper bin.

**(a)** Use notes and sketches to **develop** a design for a mechanism that will shred paper. The mechanism must be powered by four AA size batteries. [20]

**(b)** Use notes and sketches to **develop** a design for a case for the paper shredder that will house the mechanism designed in **part (a)**. The case must allow the four AA size batteries to be easily replaced. [20]

**(c)** Use notes and sketches to **develop** a design for a clamping device to hold the paper shredder designed in **part (b)** onto the metal waste paper bin. The paper shredder must easily be removed to empty the waste paper bin. [20]

**(d)** Produce a pictorial (3D) rendered drawing of the paper shredder which shows all of the features that you have designed in **parts (a)–(c)**. [20]

**BLANK PAGE**

**BLANK PAGE**

Permission to reproduce items where third-party owned material protected by copyright is included has been sought and cleared where possible. Every reasonable effort has been made by the publisher (UCLES) to trace copyright holders, but if any items requiring clearance have unwittingly been included, the publisher will be pleased to make amends at the earliest possible opportunity.

To avoid the issue of disclosure of answer-related information to candidates, all copyright acknowledgements are reproduced online in the Cambridge Assessment International Education Copyright Acknowledgements Booklet. This is produced for each series of examinations and is freely available to download at www.cambridgeinternational.org after the live examination series.

Cambridge Assessment International Education is part of Cambridge Assessment. Cambridge Assessment is the brand name of the University of Cambridge Local Examinations Syndicate (UCLES), which is a department of the University of Cambridge.

© UCLES 2022 