Cambridge Assessment International Education

Cambridge International AS & A Level

DESIGN & TECHNOLOGY **9705/12**

Paper 1 **May/June 2023**

3 hours

You must answer on the answer booklet/paper.

You will need: Answer booklet/A4 paper
A3 drawing paper (2 sheets)
A range of design drawing equipment
Coloured pencils
Extra sheets of A3 drawing paper if needed

INSTRUCTIONS

- Answer **three** questions in total:
  - Section A: answer **one** question on the answer booklet/A4 paper provided.
  - Section B: answer **one** question on the answer booklet/A4 paper provided.
  - Section C: answer **one** question on A3 drawing paper. Use both sides of the paper.
- You may request additional sheets of A3 drawing paper, but only if you have used up both sides of each of the 2 sheets provided.
- If you have been given an answer booklet, follow the instructions on the front cover of the answer booklet.
- Use a black or dark blue pen.
- Write your name, centre number and candidate number on all the work you hand in.
- Do **not** use an erasable pen or correction fluid.
- You may use an HB pencil, or coloured pencils as appropriate, for any diagrams, graphs or rough working.
- At the end of the examination, fasten all your work together. Do **not** use staples, paper clips or glue.

INFORMATION

- The total mark for this paper is 120.
- The number of marks for each question or part question is shown in brackets [ ].
- All dimensions are in millimetres.

This document has **12** pages. Any blank pages are indicated.

DC (CJ/FC) 312590/4
© UCLES 2023

Section A

Answer **one** question from this section on the Answer Booklet/A4 paper provided.

1

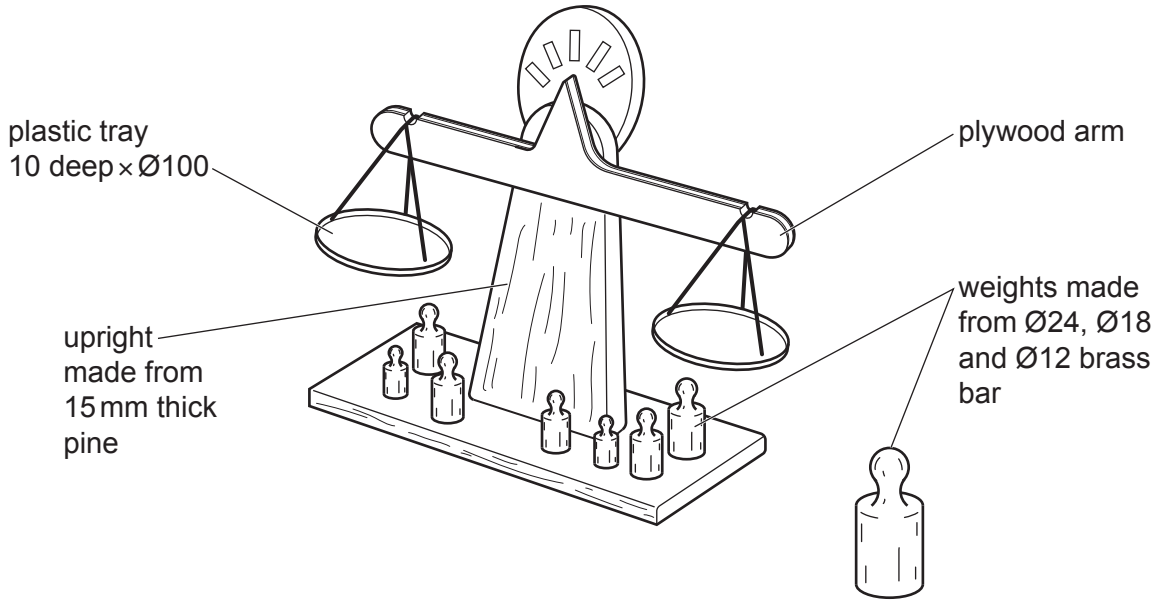

Fig. 1.1

Fig. 1.1 gives details of a set of weighing scales to be made in a school workshop.

(a) Give **two** reasons why plywood has been chosen for the arm. [2]

(b) Use notes and sketches to describe:

(i) how the arm could be made to pivot on the upright [6]

(ii) how the brass weights could be made. [6]

You must give details about the tools, equipment and processes involved and the safety precautions that have to be undertaken at each stage.

(c) Use notes and sketches to describe a method of making 12 plastic trays. [6]

2

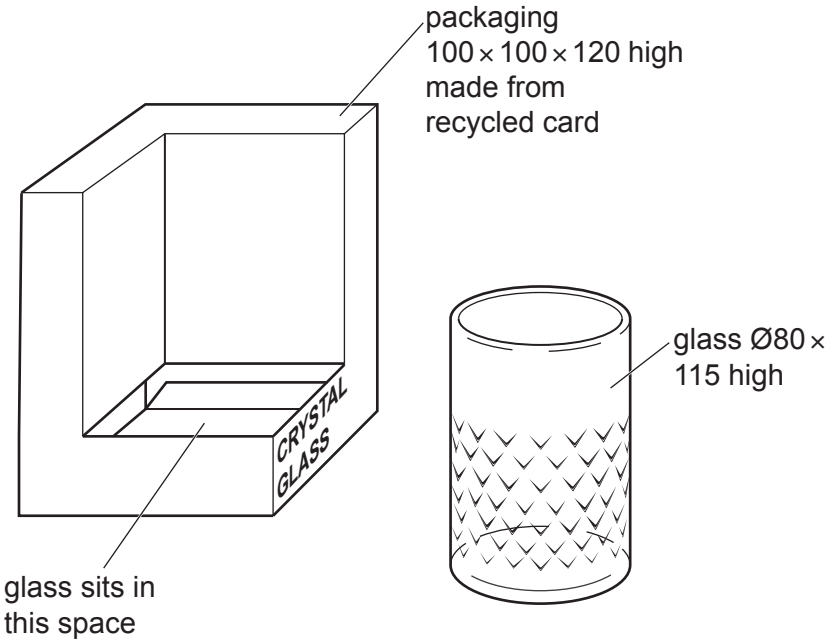

Fig. 2.1

Fig. 2.1 gives details of packaging for a drinking glass, to be made in a school workshop.

(a) Give **two** reasons why recycled card has been chosen for the packaging. [2]

(b) Use notes and sketches to show the shape of the one-piece development (net) required to make the packaging. [6]

(c) Use notes and sketches to describe:

(i) how the development (net) could be marked out and cut out from a sheet of recycled card [6]

(ii) a method of adding a clear plastic cover to the packaging to protect and display the drinking glass. [6]

You must give details about the tools, equipment and processes involved and the safety precautions that have to be undertaken at each stage.

3

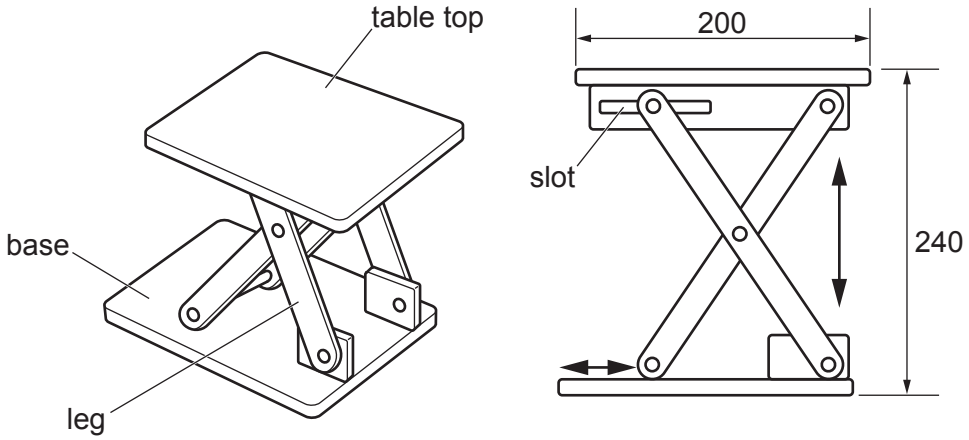

Fig. 3.1

Fig. 3.1 gives details of a model of a height adjustable table which is to be made in a school workshop.

(a) Give **two** reasons why 6 mm thick MDF has been chosen for the model of the height adjustable table. [2]

(b) Use notes and sketches to describe:

(i) how four identical legs could be made [6]

(ii) how to accurately cut the slot. [6]

You must give details about the tools, equipment and processes involved and the safety precautions that have to be undertaken at each stage.

(c) Use notes and sketches to describe a method of locking the table at different heights. [6]

Section B

Answer **one** question from this section on the Answer Booklet/A4 paper provided.

4

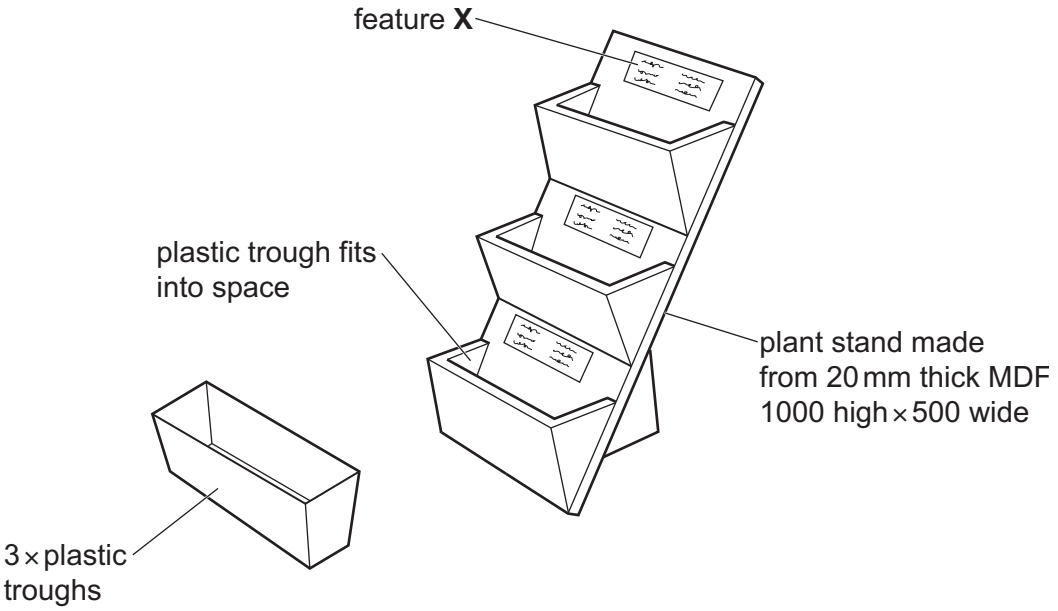

Fig. 4.1

Fig. 4.1 shows an incomplete design for a plant stand that is to be used outdoors at a garden centre.

(a) Explain the function of the design feature shown at **X**. [2]

(b) Identify and describe **two** problems with the plant stand. [4]

(c) Use notes and sketches to explain how the design of the plant stand would need to be changed to overcome the **two** problems you have identified in **part (b)**. [6]

(d) Discuss why manufacturers of batch produced products, such as the plant stand, purchase all the resources they need before production begins.
Your answer should:

(i) analyse the given situation and identify **three** relevant issues raised by the question [3]

(ii) explain why you consider these issues to be relevant [3]

(iii) contain specific examples/evidence to support your conclusions. [2]

5

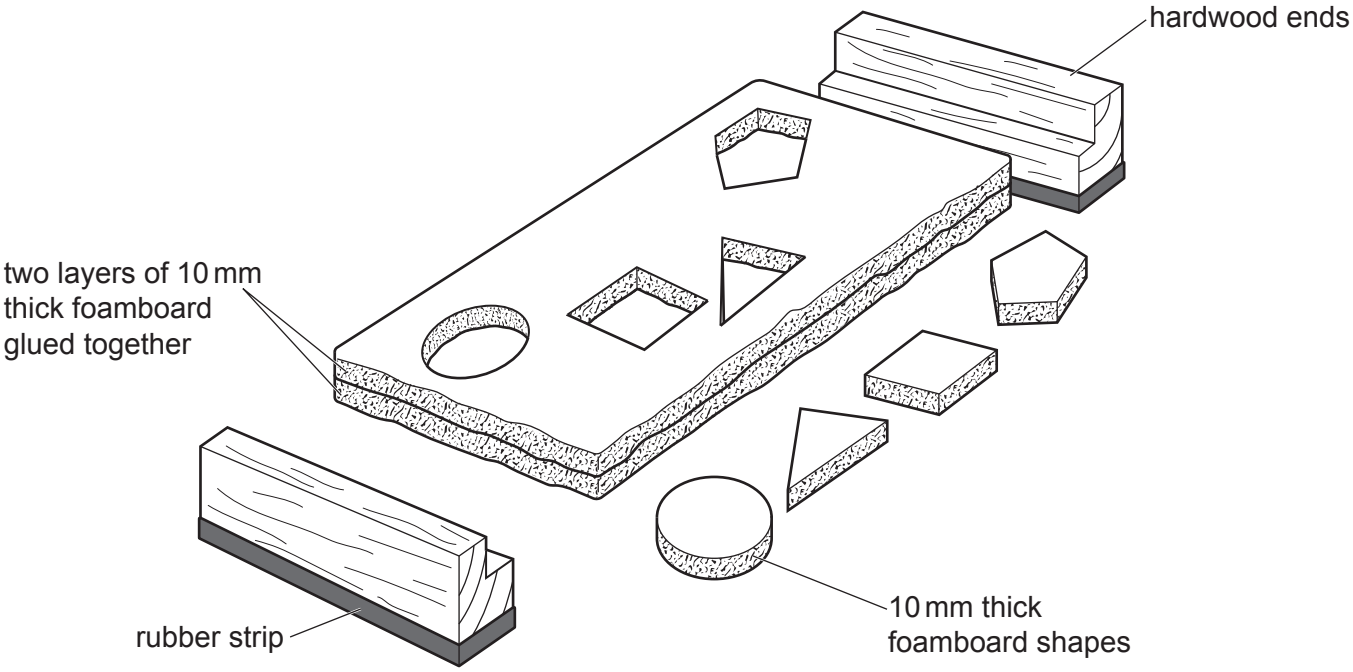

Fig. 5.1

Fig. 5.1 shows an incomplete design for a shape sorter that is to be used by pre-school children.

(a) Explain the function of the rubber strip. [2]

(b) Identify and describe **two** problems with the shape sorter. [4]

(c) Use notes and sketches to explain how the design of the shape sorter would need to be changed to overcome the **two** problems you have identified in **part (b)**. [6]

(d) Discuss why manufacturers who mass produce products, such as the shape sorter, make a prototype model before production begins. Your answer should:

(i) analyse the given situation and identify **three** relevant issues raised by the question [3]

(ii) explain why you consider these issues to be relevant [3]

(iii) contain specific examples/evidence to support your conclusions. [2]

6

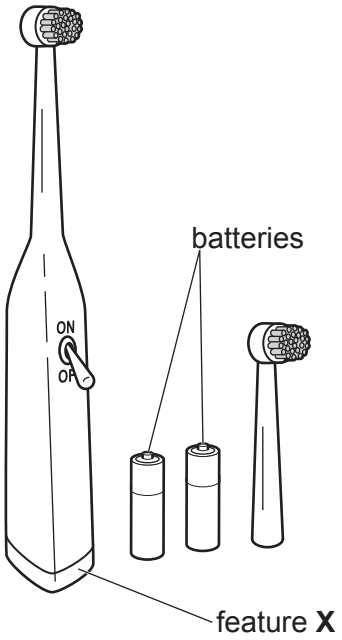

Fig. 6.1

Fig. 6.1 shows an incomplete design for an electric toothbrush.

(a) Explain the function of the design feature shown at **X**. [2]

(b) Identify and describe **two** problems with the electric toothbrush. [4]

(c) Use notes and sketches to explain how the design of the electric toothbrush would need to be changed to overcome the **two** problems you have identified in **part (b)**. [6]

(d) Discuss why designers of products, such as the electric toothbrush, seek to make them energy efficient. Your answer should:

(i) analyse the given situation and identify **three** relevant issues raised by the question [3]

(ii) explain why you consider these issues to be relevant [3]

(iii) contain specific examples/evidence to support your conclusions. [2]

Section C

Answer **one** question from this section on the plain A3 paper provided.

You are provided with two sheets of plain A3 paper. You should use **both** sides of the paper. **Each** of the four parts **(a)–(d)** of the question you choose to answer should take up one side of paper.

When you are asked to **develop** a design you must show, using notes and sketches, the development and evaluation of a **range** of ideas into a single design solution. The design proposal should be annotated to give details about materials, joining methods and important sizes.

7

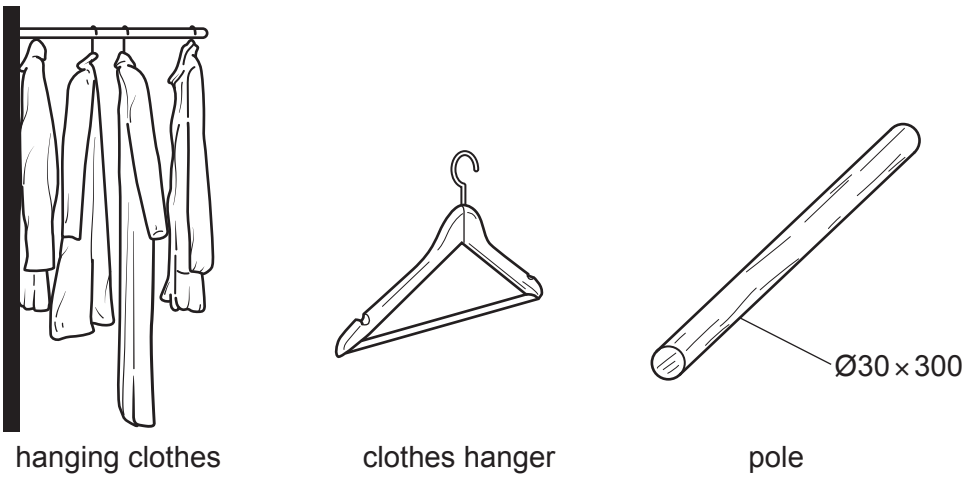

Fig. 7.1

Fig. 7.1 shows an incomplete design for a device for hanging clothes.

(a) Use notes and sketches to **develop** a design for attaching the pole to a vertical surface. The design must have a vertical adjustment of 300 mm to prevent longer clothes touching the floor. [20]

(b) Use notes and sketches to **develop** a design for a means of extending the pole from 300 mm to 600 mm. The pole must lock at different lengths. [20]

(c) Use notes and sketches to **develop** a design for an adjustable system to attach to the pole to space out the hangers and prevent them from falling off the end. [20]

(d) Produce a pictorial (3D) rendered drawing of the complete device for hanging clothes which shows all of the features that you have designed in **parts (a)–(c)**. [20]

8

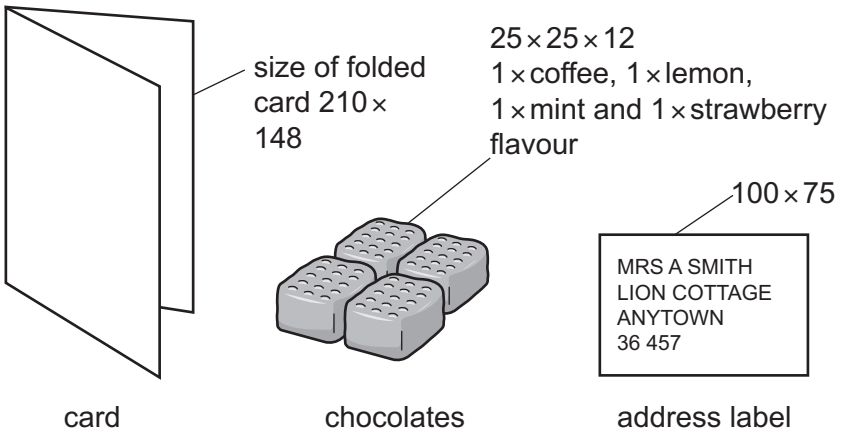

Fig. 8.1

Fig. 8.1 shows an incomplete design for a gift set that is to be sent through the post.

(a) Use notes and sketches to **develop** a design for a pop-up mechanism for the card. The pop-up card must be based on the theme of congratulations. [20]

(b) Use notes and sketches to **develop** a design for a tray for the four chocolates. The tray must include a method of identifying the four different flavours. [20]

(c) Use notes and sketches to **develop** a design for packaging for the pop-up card designed in **part (a)** and the tray designed in **part (b)**. Only the address label must be used to seal the packaging. [20]

(d) Produce a pictorial (3D) rendered drawing of the complete gift set which shows all of the features that you have designed in **parts (a) – (c)**. [20]

9

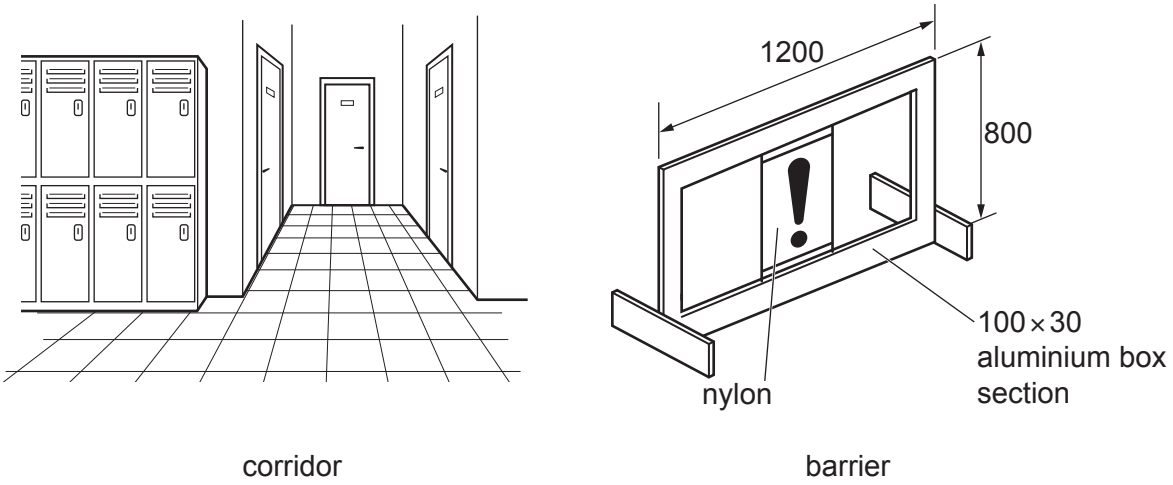

Fig. 9.1

Fig. 9.1 shows an incomplete design for a barrier to be used in a corridor when maintenance is taking place.

(a) Use notes and sketches to **develop** a design for making the barrier width adjustable. The barrier must be able to be set at any width between 1200 mm and 2000 mm. [20]

(b) Use notes and sketches to **develop** a design for a method of easily moving the barrier and then temporarily securing it in a new position in the corridor. [20]

(c) Use notes and sketches to **develop** a design for a device that will attach to the barrier and provide a visual and audible alarm when someone approaches. [20]

(d) Produce a pictorial (3D) rendered drawing of the complete barrier which shows all of the features that you have designed in **parts (a)–(c)**. [20]

BLANK PAGE

BLANK PAGE

Permission to reproduce items where third-party owned material protected by copyright is included has been sought and cleared where possible. Every reasonable effort has been made by the publisher (UCLES) to trace copyright holders, but if any items requiring clearance have unwittingly been included, the publisher will be pleased to make amends at the earliest possible opportunity.

To avoid the issue of disclosure of answer-related information to candidates, all copyright acknowledgements are reproduced online in the Cambridge Assessment International Education Copyright Acknowledgements Booklet. This is produced for each series of examinations and is freely available to download at www.cambridgeinternational.org after the live examination series.

Cambridge Assessment International Education is part of Cambridge Assessment. Cambridge Assessment is the brand name of the University of Cambridge Local Examinations Syndicate (UCLES), which is a department of the University of Cambridge.

© UCLES 2023