www.PapaCambridge.com

UNIVERSITY OF CAMBRIDGE INTERNATIONAL EXAMINATIONS

GCE Advanced/Advanced Subsidiary Level

MARK SCHEME for the May/June 2006 question paper

9696 GEOGRAPHY

9696/01 Paper 1

Maximum raw mark 100

This mark scheme is published as an aid to teachers and students, to indicate the requirements of the examination. It shows the basis on which Examiners were initially instructed to award marks. It does not indicate the details of the discussions that took place at an Examiners' meeting before marking began. Any substantial changes to the mark scheme that arose from these discussions will be recorded in the published *Report on the Examination*.

All Examiners are instructed that alternative correct answers and unexpected approaches in candidates' scripts must be given marks that fairly reflect the relevant knowledge and skills demonstrated.

Mark schemes must be read in conjunction with the question papers and the *Report on the Examination*.

The minimum marks in these components needed for various grades were previously published with these mark schemes, but are now instead included in the Report on the Examination for this session.

- CIE will not enter into discussion or correspondence in connection with these mark schemes.

CIE is publishing the mark schemes for the May/June 2006 question papers for most IGCSE and GCE Advanced Level and Advanced Subsidiary Level syllabuses and some Ordinary Level syllabuses.

www.PapaCambridge.com

Section A

Hydrology and fluvial geomorphology

1 Fig 1 shows some features associated with the valley of a river channel.

(a) (i) Name and briefly describe the feature marked as A. [2]

(ii) Name and briefly describe the feature marked as B. [2]

A is an oxbow lake or cut-off. It is a curved area of stagnant water detached from the main channel.

B is a slip off slope or point bar – an area of sand and gravel located within the inside of a meander bend.

(b) Explain the development of this river channel and one of the landforms shown on Fig.1. [6]

The channel is a meandering channel and can be explained in terms of helicoidal flow and pool and riffle sequences. Most ,I suspect, will chose to explain oxbow lakes in terms of the erosion of the neck of the meander by faster currents on the outside of the bends until cut through and attendant channel straightening with a detached horse shoe lake that is gradually silted up. Some may chose point bars – deposition of sediment on the inside of bends where the current slows. Few will deal with the steep slopes and old gravels that represent past meander migration of the channel.

Rocks and Weathering

2 Fig 2 shows a classification of mass movements according to water content and velocity.

(a) Give the water content and range of velocities that are associated with

(i) debris flow

(ii) rock falls [2]

(i) Between 1 cm per second and 10 m per sec, high water content.

(ii) Between 1 m per sec 100 m per sec, low water content.

(b) Describe the nature of solifluction and explain under what conditions it occurs. [4]

Solifluction is the slow down slope movement (1 mm per year to under 1 cm per day) of materials that have high water content usually derived from seasonal thawing. Associated with cold climates.

(c) Describe soil creep and explain why it occurs at such low velocities. [4]

Soil creep is the very gradual down slope movement of soil under gravity. Some will ascribe it to the process of heave whereby particles are lifted by frost action at an angle to the slope and fall back upon melting. Others may cite general slow viscous movement or slippage that is insufficient to bring about shear or slope failure. It is slow because of low angles and cohesion of materials.

www.PapaCambridge.com

Population change

3 Fig. 3 shows age/sex pyramids for China, a LEDC in Asia, in 1990 and predicted [illegible] 2040.

(a) Identify two **main features of the age/sex pyramid in Fig. 3A. [2]**

Credit **1** each of two features,

wide base, narrow top, balanced M/F, exceptionally large 20-24 cohort, transitional shape, even stepped appearance above 40, other (mark on merit).

Please do not accept: progressive or regressive; youthful or aged; or anything about vital rates (BR/DR).

(b) Draw a simple labelled diagram to show the possible shape of China's age/sex pyramid in 2015. [3]

Mark on impression, looking for a narrowing base, the filling out of the upper part of the pyramid and possibly the 20-24 cohort now aged 45-50.

A full answer has good shape, labels both axes and may annotate.

Accept either an age/sex diagram as in figure or an outline structure.

(c) Explain the predicted increase by the year 2040 in the percentage of China's population aged over 40 years. [5]

By a combination of reduction in fertility/drop in birth rate and of the increase in life expectancy/reduction in mortality.

Suggest credit fertility/BR **2-3** and LE/mortality **3-2**. Whilst most candidates will see a single explanation not both, the more aware will recognise an ageing population. China-specific material is acceptable but may be a snare to some given the dates here, a general demographic explanation is fully acceptable as the syllabus does not require the study of China.

[Total: 10]

www.PapaCambridge.com

Population change/Settlement dynamics

4 Fig. 4 shows a model of how migration within a country may occur in stages.

A behavioural model derived from E G Ravenstein (1885).

(a) Identify one **similarity and** one **difference between movements A and C on Fig. 4.** **[2]**

similarity: rural source/origin or capital city destination **1**
difference: **A** in three steps but **C** direct or **A** further **1**

(b) Outline two **reasons why migrants may move in stages.** **[3]**

Credit **1** or **2** in combination such **reasons** as,

- cost
- means of transport or networks
- familiarity (nearer to home)/unfamiliarity (the unknown)
- intervening opportunities
- review outcome and make further decisions
- lack of information about ultimate destination
- other barriers or obstacles
- following friend/family
- other

(c) Using examples, explain why many migrants who move to a capital city later settle elsewhere (as seen in movements D, E **and** F **on Fig. 4).** **[5]**

In **D** the migrant leaves the capital city for a regional centre.
In **E** the migrant leaves the capital city for a small town.
In **F** the migrant returns to the rural area (source).

This may be for reasons which are positive (e.g. work transfer, marriage) or negative (e.g. failure to establish home or find work, disputes). They operate in dimensions which are social, economic, environmental or political. Candidates may use other contexts such as the life cycle or perception/reality to help with the explanation.

Better answers may be indicated by reference to Fig. 4, by the examples being offered in support of the explanation and by the appreciation of a number of different outcomes and explanations for different migrants.

[Total: 10]

www.PapaCambridge.com

Settlement dynamics

5 Figs 5A and 5B show low, middle and high income areas of the cities of São Pau[illegible] Brazil (a LEDC) and Chicago, USA (a MEDC).

(a) Outline the differences in the distribution of low **income areas in the two cities. [4]**

distribution involves both location and extent.

Credit differences **1** or allow **2** for a well developed point supported from Figs 5A and 5B.

e.g. in SP low income areas dominate the city but in Chicago they make up a smaller proportion of the urban area
peripheral in SP but central in Chicago with three outliers
clear zones to N, E and S in SP, less of a clear pattern in C
but one large area to E on lakeside
mainly around CBD in C but separated from CBD in SP by other income groups
sectors or wedges in SP but a ring around the CBD in Chicago

Please do not credit counting how many low income areas there are in each city.

(b) Suggest reasons for the location of high **income areas in cities such as São Paulo and Chicago. [6]**

A combination of factors, key ideas include bid-rent, transport and accessibility and amenity. Note that it is 'such as', as no knowledge of either city is required.

In São Paulo (LEDC) the most desirable land is central because of historical factors, poor transport provision, central servicing and the way the city has grown e.g. high income groups distancing themselves from low income areas. Only the high income groups can bid for the most desirable land and the property market etc work to exclude others.

By contrast in Chicago (MEDC), which has a better transport network and high levels of car ownership, high income areas are spread throughout the city. They may be older-established e.g. within low income area near CBD (gentrification? historic buildings?), or peripheral newer (greenfield sites or former villages now within city limits?) Association of high income areas with positive environmental externalities and features e.g. high ground for views, parks, lake front to north of CBD. Central locations have lost attractiveness for high income groups and employment and services have moved to suburbs, so many choose to live close to them.

Suggest mark **3/3**. There is no need to integrate the two suggested explanations. For one city only, if done well, **max. 4**.

[Total: 10]

www.PapaCambridge.com

Section B

Hydrology and fluvial geomorphology

6 (a) (i) Define the terms *interception* and *stemflow*. [4]

(i) Interception is the trapping of precipitation by vegetation (leaves, branches etc.) (2)

Stemflow is the flow of water from precipitation down trunks, stems of plants etc. to reach earths surface.(2)

(ii) What is meant by the term *water balance* in a drainage basin. [3]

Water balance is an expression of the inputs/outputs of the hydrological system in a drainage basin. It is expressed in terms of precipitation, run off, evapotranspiration and storage. It can be most easily expressed as the equation

P = Q +E +/- S. (3)

(b) Using simple sketch hydrographs, explain how a change in land use in a drainage basin from woodland to urbanisation may affect river discharge. [8]

Diagrams or a diagram of storm hydrographs could be employed to show the change from a relatively gentle discharge curve for wooded land use to the steeper curve of urbanisation. Lag time is thus diminished as interception is lost and the more permeable surfaces are increasingly replaced with impermeable concrete. This gives rise to more surface (or canalised) flow which will reach the channel quicker giving rise to a steeper rising and falling limbs on the discharge curve. Much can be achieved by well annotated diagrams.

(c) How can the abstraction (removal) and the storage of water by humans affect flows and stores within a drainage basin. [10]

Abstraction occurs not only directly from channel flow (irrigation, water supplies etc.) but also from groundwater sources through wells, boreholes etc. The former will affect discharge levels whilst the latter will affect water tables, baseflow and ultimately channel flow. Storage will be seen largely in terms of reservoirs. These increase surface storage, regulate channel flow, ironing out flood peaks etc. It also deprives water from the lower parts of the catchment (e.g. Nile, Colorado etc.). Evapotranspiration rates may also increase as may groundwater supplies in part of the catchment and decrease elsewhere.

Good answers will consider these elements in terms of changes to stores and flows. **(8 - 10)**

More moderate answers will deal more with human interference but will be aware of some system change. **(4 - 7)**

Weaker answers will concentrate almost exclusively on descriptions of the activities of abstraction and storage rather than the effects. **(0 - 3)**

www.PapaCambridge.com

Atmosphere and weather

7 (a) (i) Define the terms *condensation* and *sublimation.*

Condensation is the change of water from a vapour to liquid form induced by cooling (e.g. saturated air reaching dew point temperature. (2)

Sublimation is the direct change of water vapour to a solid (ice) state. Produced either by condensation onto a frozen surface or at altitude the production of ice crystals (e.g. cirrus clouds). (2)

(ii) Describe the differences between snow and hail. [3]

Snow is solid precipitation and is composed of single ice crystals. It generally falls to earth more gently and can produce a depth of deposit. Hail is in the form of ice pellets and falls fast from cumulo-nimbus clouds. Hail is usually spherical and larger stones are comprised of concentric shells of ice. Any three points for the marks.

(b) Using diagrams, explain the formation of cumulo-nimbus (thunderstorm) clouds. [8]

Good diagrams will show DALR and SALR with ALR. Cloud base will be shown at dew point with continued ascent at SALR to produce a considerable depth of cloud (with or without anvil top). Explanation will be in terms of uplift caused by a trigger (e.g. convection) and unstable or conditionaly unstable conditions producing continued uplift and hence condensation through cooling after dew point temperature has been reached. Weaker accounts will merely deal with convection, cooling and condensation with little or no reference to lapse rates.

(c) Explain the causes of present global warming and describe its possible climatic effects. [10]

Global warming has been produced by increases in greenhouse gases (notably carbon dioxide and methane) which has intensified the greenhouse effect. Thus less lwr escapes from the atmosphere leading to warming. The higher temperatures experienced could lead to a shift in climatic belts with warmer climates extending further north. It could also increase drought in certain areas as well as more dynamic systems due to greater heat and hence more energy. Thus increased incidence of hurricanes (e.g. 2004). Ice cap melt also has climatic implications as more water changes water balance and hence evaporation and precipitation.

Good accounts will show understanding of the greenhouse effect and make some sensible suggestions regarding climate change. **(8 - 10)**

More moderate accounts will give some account of warming and effects **(4 - 7)**

but poor ones will merely provide apocalyptic scenarios of sea level rise etc. **(0 - 3)**

www.PapaCambridge.com

Rocks and weathering

8 (a) (i) Define the terms *biological weathering* and *solution weathering.*

Biological weathering is the mechanical breakdown of rocks by burrowing animals and tree roots. If the action of organic acids is included give credit. (2)

Solution weathering is the dissolving of minerals by water. Can be seen as the final part of limestone weathering but should not be confused with carbonation. (2)

(ii) Describe pressure release (dilatation) and the effects it has upon rocks. [3]

Pressure release is the removal of an over lying burden allowing an upward expansion of the underling rocks. This leads to cracks at right angle to the surface (sheet jointing.) This can lead to large scale exfoliation.

(b) With the use of diagrams, show how fold mountain building occurs at tectonic plate margins. [8]

Diagrams should show convergent plate boundaries with sediment being upfolded above the subduction zone. These sediments could be derived from the ocean floor in case of the collision of an oceanic plate and continental plate or can be folded between two continental plates. There should be some account of compression leading to folding and uplift for full marks.

(c) Explain how human activities can affect the weathering of rocks and the form and development of slopes. [10]

Human activities that can affect rocks are mining and quarrying exposing rocks to sub-areal weathering or producing subsidence. The surface can be affected by dumping of waste, land fills and spoil tips. Pollution can produce acid rain and hence increase weathering processes. Slopes can be affected by some of these activities (e.g. spoil tips) which can lead to disastrous slope failure (e.g. Aberfan). Similarly the construction of reservoirs can overload slopes bringing about dam collapses. Slopes can be undermined by roads etc.

The better answers will link human activities to process and hence effects. **(8 - 10)**

More moderate will often catalogue action with effect with limited accounts of processes. **(4 - 7)**

Weak accounts will catalogue human actions with little reference to weathering or slope development. **(0 - 3)**

www.PapaCambridge.com

Section C: The Human Core

Population change

9 Study Fig. 6 which shows the demographic transition model.

(a) Describe and explain the population trends in Stage 1 of the model. [7]

both BR and DR are high, say 34-40+ per thousand (not on graph)
both rates fluctuate
fluctuations in BR/DR almost self-cancel such that NIR is very low
barely or rarely exist today e.g. remote tribes (some texts still have Bangladesh)
but the historical situation in all countries (may name and date)
BR is high as there is high IMR and low LE, no birth control etc.
DR is high as food supply is variable, diseases uncontrolled, no medical help etc.

Suggest credit description and explanation integrally, if no explanation **max.4**.

(b) Some versions of the model include an additional stage of transition, Stage 5.

(i) Outline the characteristics of this possible Stage 5.

Follows the low fluctuating Stage 4, as BR drops below DR permanently and country has negative NIR of modest proportions, say <1%, and therefore a contracting population.

Associated with high stage of economic development, ageing populations and results in reduction of total population over time. Great concern to governments, may result in populationist policies.

Suggest credit 5/3 taking strength and development of **(ii)** into account.

(ii) What evidence is there today of the existence of a Stage 5?

A little or not much. Comes from a few MEDCS e.g. Italy, Sweden, UK.

Reward well candidates who can give place/NIR data and those who point out that although evidence is limited trends/transition continue and the model assumes that all countries will follow.

Credit **3/5** with **(i)** **[max. 8]**

www.PapaCambridge.com

(c) What factors may affect the timing of the demographic transition experie different countries? Use examples to support your answer.

The key timing issues are the fall in the death rate (heralds start of Stage 2) and the fall i the birth rate (Stage 3) but candidates may refer to any other aspects.

For MEDCs it was innovation and economic development which affected both e.g. developments in food production, clean water supply, immunisation for DR, aspiration, falling IMR, birth control for BR. For many LEDCs the timing of the transition has been influenced by transfer of technology, aid programmes and disrupted by corruption, war, unrest, fundamentalist beliefs etc.

Candidates will probably:

L3 Develop a good answer clarifying factors in at least two dimensions (social, economic, political, environmental) affecting the timing of both BR and DR, with reference to located and reasonably detailed examples. **[8 - 10]**

L2 Show partial but limited awareness of aspects of the issue of timing, either considering only BR or DR, factors in one dimension (probably social), or producing an answer where knowledge and conceptual understanding are firm but examples are limited. **[5 - 7]**

L1 Have little grasp of timing and the relationship between factors and the DTM's stages. Make a few points in relation to BR and/or DR but lack the knowledge, skills – or time – to offer more. **[0 - 4]**

[Total: 25]

10 (a) (i) Give the meaning of the term *international migration*.

the movement of population/people **[1]**

across national borders or from country to country **[1]**

for more than one year (likely to be the discriminator) **[1]**

(ii) Describe briefly the character of one example of international migration you have studied. [4]

Example must fall within above definition e.g. not tourism or visits.

Mark on impression, looking for conceptual background e.g. forced/voluntary, and detail (where: source, destination; who: scale, people; why: push/pull factors; when: date, duration, residence/return; how: means, mode).

(b) What are the main political barriers to international migration? [max. 5]

They may be to emigration (exit) e.g. China, North Korea or to immigration (entry) e.g. the USA and the famous – to candidates – green card.

They may be formal (visas, permits, EU citizenship) or general e.g. the nature of the regime, incidence of civil war, persecution of minorities, enmity between governments, the security situation etc.

A full answer considers more than one type of barrier and offers exemplar support. For a one barrier response (probably visas).

www.PapaCambridge.com

(c) To what extent do you agree that economic migration is usually beneficial [illegible] sending and receiving countries?

economic migration relates to employment, the international labour market and the prospect of betterment. Good assessment should get at 'usually'.

sending countries may benefit (reduction in unemployment, remittances, taxes, enhanced skills on return) or be disadvantaged (brain drain, brawn drain, loss of entrepreneurs and leaders, investment in education "lost" etc.)

receiving countries may benefit (filling job vacancies unattractive to nationals e.g. Caribbean migration to UK postwar, German *gastarbeiter;* gaining skills and perspectives e.g. IT consultants, doctors) or suffer (flooding job market, EU labour circulation and benefit applications, perception of putting locals out of a job etc.).

Candidates will probably:

L3 Provide a good assessment, which is quite balanced sending/receiving and benefit/disadvantage. Have a strong conceptual understanding of economic migration and a variety of examples to support their work. **[8 - 10]**

L2 Demonstrate suitable understanding of some aspect or aspects of the issue, show knowledge of some example(s), make a partial assessment. Responses which cover only sending or receiving countries or only benefit (or cost) remain in this level. **[5 - 7]**

L1 Make an answer which is essentially descriptive rather than evaluative. Show limited or wrong understanding of economic migration and little knowledge of examples. Fragmentary and note-form responses remain in L1. **[0 - 4]**

[Total: 25]

11 (a) Describe two problems that high rates of urbanisation have caused for cities in LEDCs. [7]

Two **problems** of the candidates' choice: very likely to see growth of shanty towns/squatter settlement as one, would accept slums as a second. (Better?) candidates may however take a generic approach e.g. demand for housing outstrips supply or lack of permanent housing.

Also expect to see unemployment, growth in crime and public disorder, unplanned growth (loss of agricultural land, unsafe building), congestion, infrastructure not coping (transport, water, power etc.), other.

Articulation of the nature of the problem and locational detail may be indicators of quality.

Credit each **3** or **4** to max. 7, but **max. 5** if only one problem is covered, or, if in your judgment the second is in effect the same problem.

www.PapaCambridge.com

(b) What may be done in rural areas of LEDCs to reduce the rate of urbanisatio[illegible]

Investment to reduce the push factors and make the urban pull factors less attracti[illegible]

- job creation
- agricultural development
- resource exploitation
- education
- healthcare
- other services
- tourism
- other.

Promulgating information about the realities of city life e.g. costs of living to alter perceptions.

Credit candidates who point out that some ways are more effective and reward well examples of such schemes in LEDCs, if offered.

(c) To what extent is finance the key to solving one **of the problems you identified in (a)? Use examples to support your answer.**

Again very likely to see a shanty towns answer here, but any **problem** is possible (although it must have been introduced in **(a)**).

Whilst **finance** is likely to be very important in most cases, better responses should recognise the operation of other factors e.g. community involvement, government priorities, political situation.

In considering **finance** candidates may touch on issues such as debt and debt repayment, aid, NGOs assistance, corporate sponsorship etc. as well as corruption, inflation, funds drying up etc.

Candidates will probably:

L3 Provide an effective assessment of the role of finance in solving the chosen problem and evaluate the contribution of at least one other factor. Offer good exemplar support and structure the response well. **[8 - 10]**

L2 Make a reasonable attempt but lack the knowledge of examples, understanding of the problem or skills to provide a fuller response. The assessment may be valid but be 'tacked on' to a descriptive piece. **[5 - 7]**

L1 Offer only a few ideas here, struggle to deal with finance as an issue or provide a general response without examples. Make little or no assessment. Fragments and notes remain in L1. **[0 - 4]**

[Total: 25]