www.PapaCambridge.com

UNIVERSITY OF CAMBRIDGE INTERNATIONAL EXAMINATIONS
General Certificate of Education Advanced Subsidiary Level and Advanced Level

GEOGRAPHY **9696/31**

Paper 3 Advanced Human Options **October/November 2009**

INSERT

1 hour 30 minutes

READ THESE INSTRUCTIONS FIRST

This Insert contains the Table and all the Figures referred to in the questions.

This document consists of **4** printed pages.

© UCLES 2009

www.PapaCambridge.com

Table 1 for Question 1

Agricultural data for low, medium and high income farming households in Burkina Faso, 2000

agricultural data (average values)	low income	medium income	high income
number of sacks of organic fertiliser (manure) applied per hectare per year	0.2	3.9	7.1
number of sacks of inorganic (artificial) fertiliser applied per hectare per year	1.3	2.2	1.7
percentage field area worked by draught animals	48	79	91
number of draught animals owned	0*	2	4.2
number of trees per hectare	15.2	15.4	9.7
percentage area under sorghum (staple food crop)	46.1	27.9	28.8
percentage area under maize (food and cash crop)	18.4	29.1	33.2
total area cultivated (hectares)	2.0	2.6	6.8

*some households borrow or rent draught animals to work the fields

www.PapaCambridge.com

Fig. 1 for Question 3

Primary energy supply for two countries, 2004

Country A, an MEDC
Total = 116 Mtoe (Million tonnes of oil equivalent)

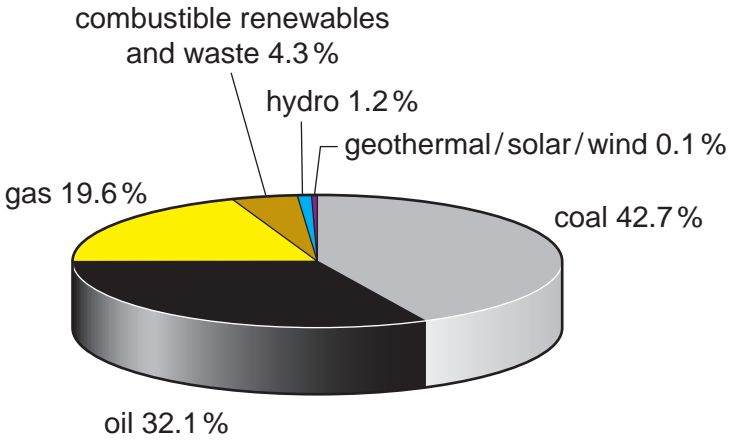

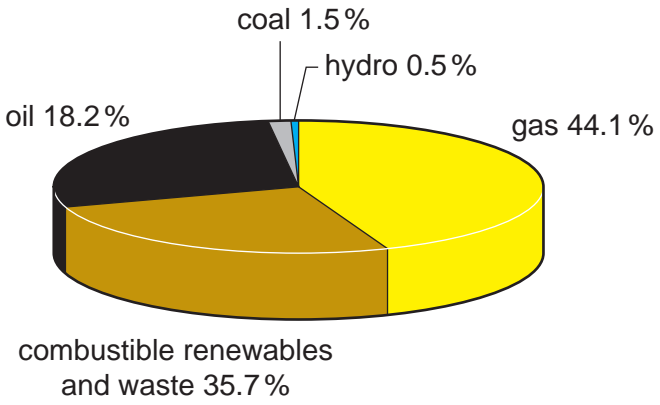

Country B, an LEDC
Total = 22.8 Mtoe (Million tonnes of oil equivalent)

www.PapaCambridge.com

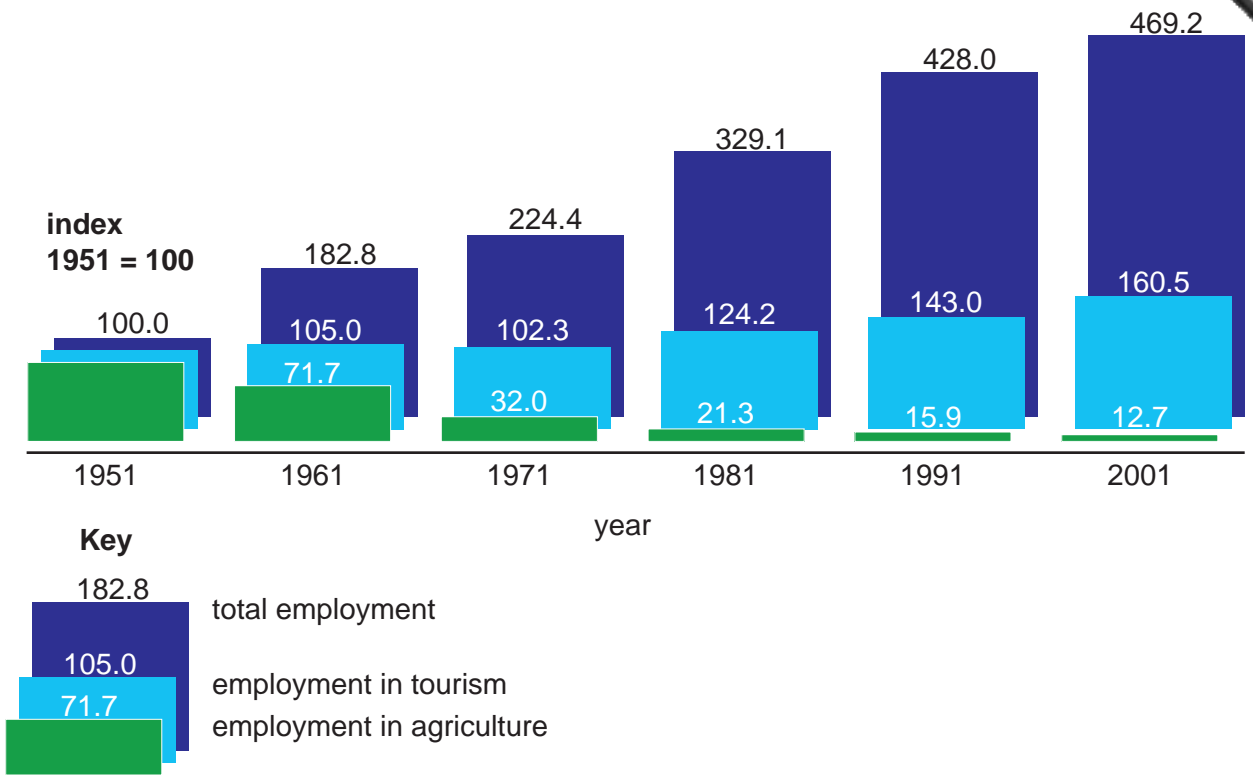

Fig. 2 for Question 6

Employment in agriculture and tourism in Tyrol, Austria, 1951–2001

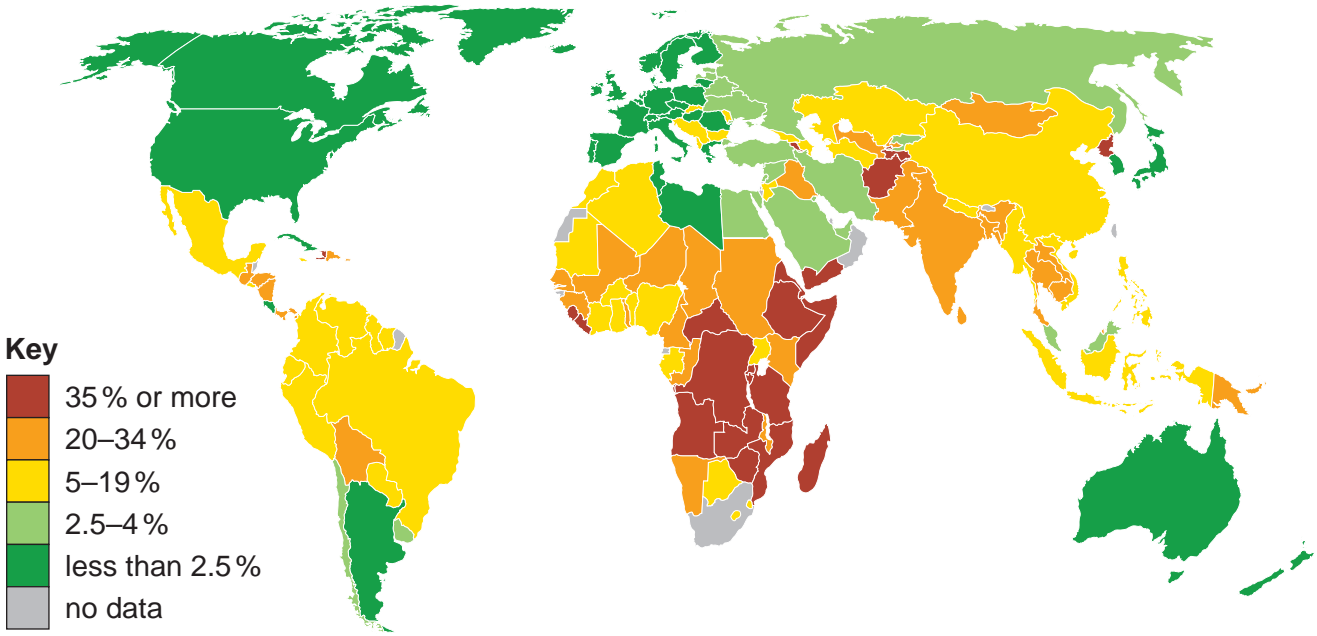

Fig. 3 for Question 7

Percentage of undernourished population, 2003

Permission to reproduce items where third-party owned material protected by copyright is included has been sought and cleared where possible. Every reasonable effort has been made by the publisher (UCLES) to trace copyright holders, but if any items requiring clearance have unwittingly been included, the publisher will be pleased to make amends at the earliest possible opportunity.

University of Cambridge International Examinations is part of the Cambridge Assessment Group. Cambridge Assessment is the brand name of University of