www.PapaCambridge.com

UNIVERSITY OF CAMBRIDGE INTERNATIONAL EXAMINATIONS
General Certificate of Education Advanced Subsidiary Level and Advanced Level

GEOGRAPHY **9696/23**

Paper 2 Advanced Physical Options **May/June 2012**

INSERT

1 hour 30 minutes

READ THESE INSTRUCTIONS FIRST

This Insert contains all the Figures and the Photographs referred to in the questions.

This document consists of **3** printed pages and **1** blank page.

© UCLES 2012

www.PapaCambridge.com

Fig. 1 for Question 2

A cross section diagram of a granite inselberg in a tropical region

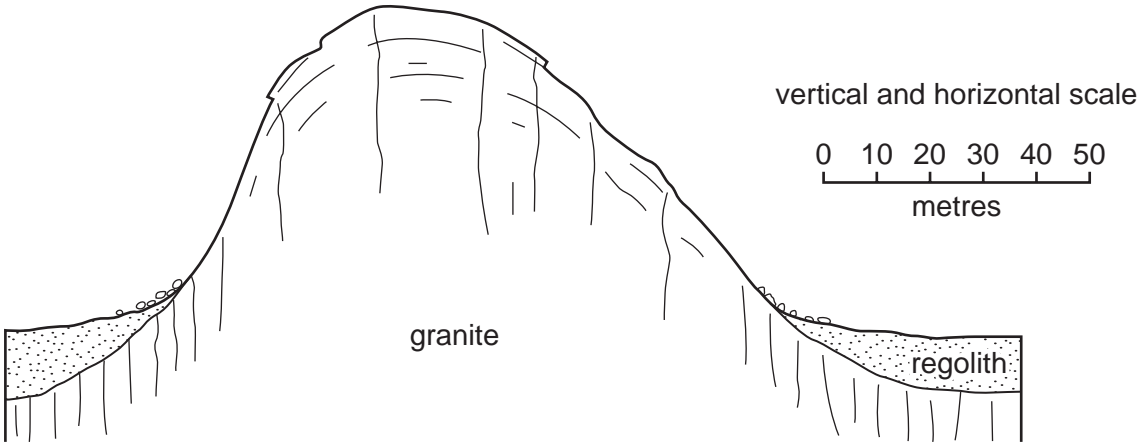

Photographs A and B for Question 4

Two types of coral reef

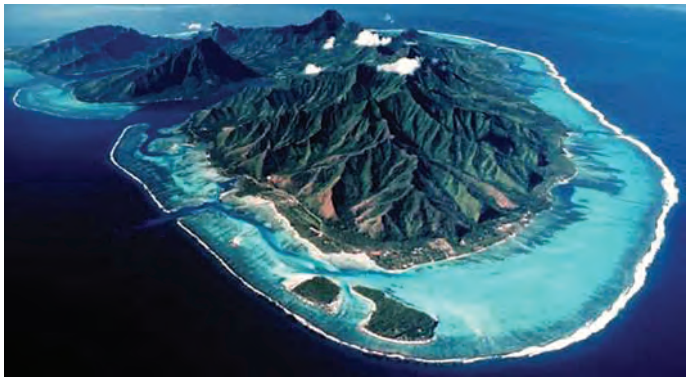

A

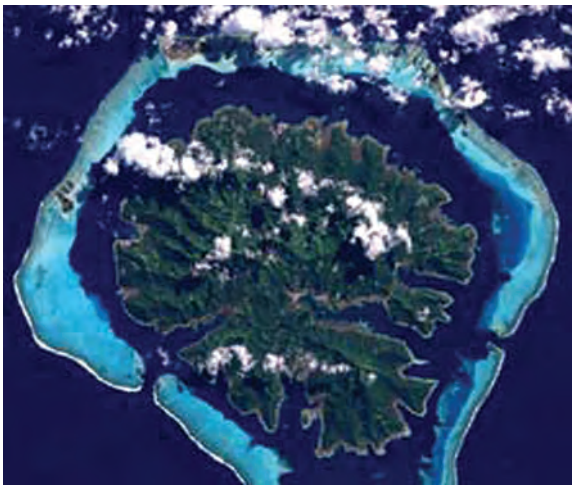

B

www.PapaCambridge.com

Fig. 2 for Question 6

Potential hazards from an eruption of a volcano

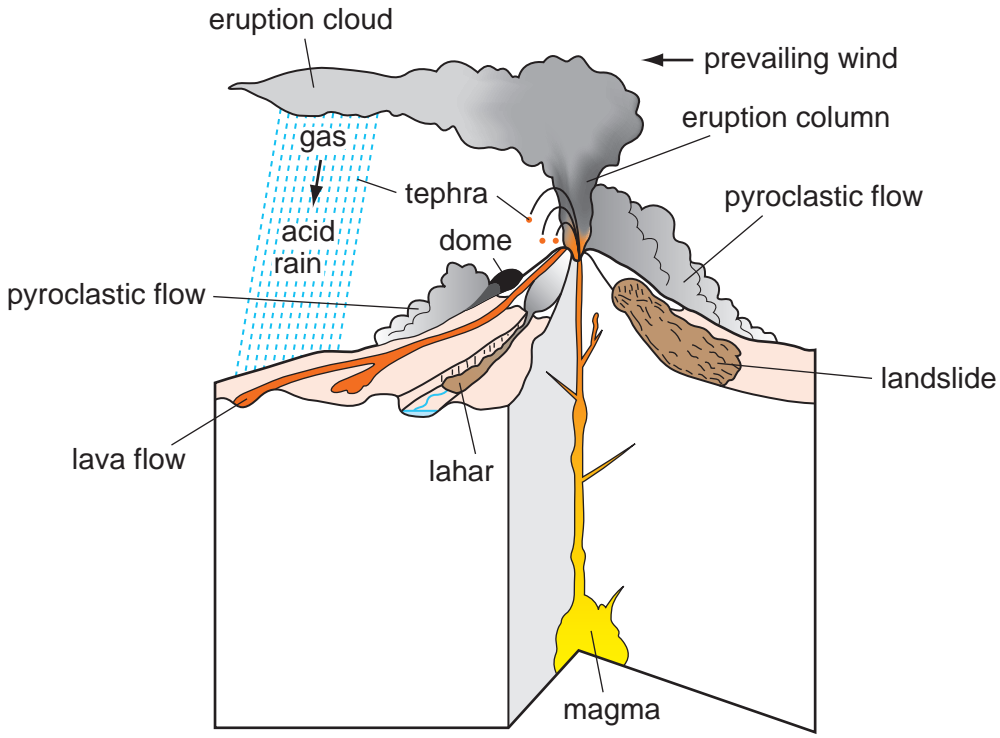

Fig. 3 for Question 8

Landforms of a mountainous hot desert landscape

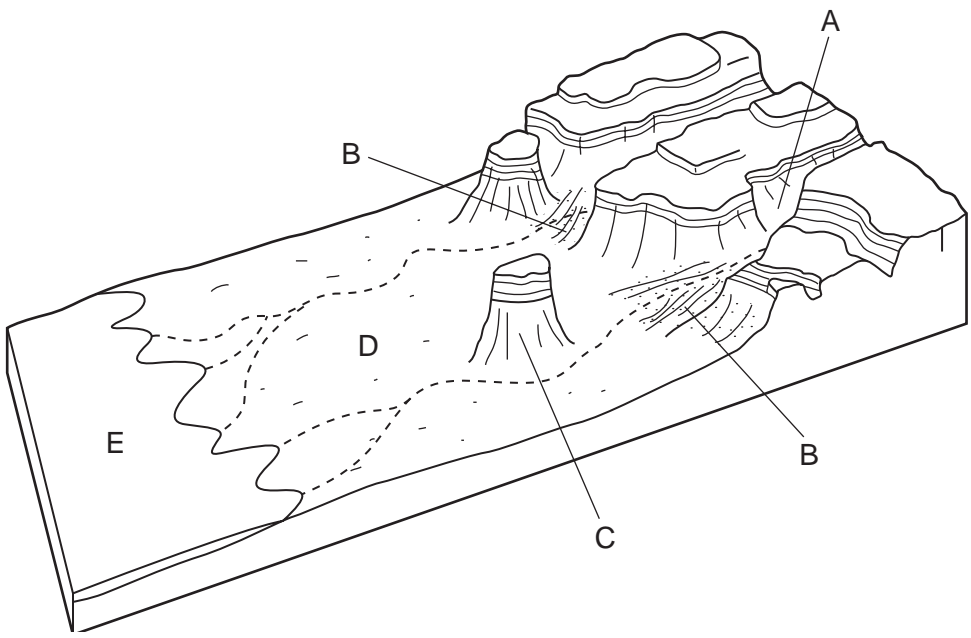

BLANK PAGE

www.PapaCambridge.com

Permission to reproduce items where third-party owned material protected by copyright is included has been sought and cleared where possible. Every reasonable effort has been made by the publisher (UCLES) to trace copyright holders, but if any items requiring clearance have unwittingly been included, the publisher will be pleased to make amends at the earliest possible opportunity.

University of Cambridge International Examinations is part of the Cambridge Assessment Group. Cambridge Assessment is the brand name of University of