Cambridge International AS & A Level

Cambridge International Examinations
Cambridge International Advanced Subsidiary and Advanced Level

GEOGRAPHY **9696/33**

Paper 3 Advanced Human Options **May/June 2014**

INSERT

1 hour 30 minutes

READ THESE INSTRUCTIONS FIRST

This Insert contains all the Figures and Photographs referred to in the questions.

This document consists of **5** printed pages and **3** blank pages.

DC (SJF/CGW) 91593
© UCLES 2014

CAMBRIDGE International Examinations

[Turn over

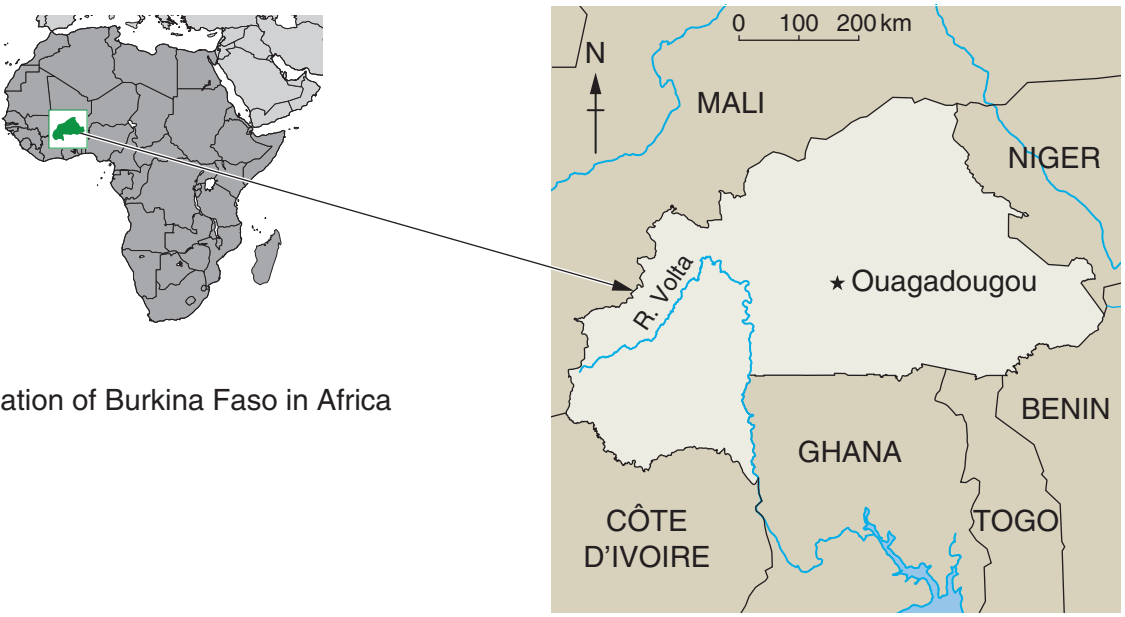

Fig. 1 for Question 1

Extract from a report on Burkina Faso in 2012

'Drought and Food Shortages threaten the People of Northern Burkina Faso.'

Humanitarian organisations express great concern for the people of Burkina Faso, a country in the Sahel region of West Africa. Most farmers in this country are subsistence farmers and the majority of households in the north are pastoralists. These people regularly face food shortages; usually at the end of the dry season in May or June. This year, shortages are so severe that families are competing with their animals for food from the wild, such as from thorny bushes.

Location of Burkina Faso in Africa

Burkina Faso and its neighbours

★ capital city of Burkina Faso

Rivers and lakes

Photographs A and B for Question 4

Photograph A An area on the edge of a town in South America

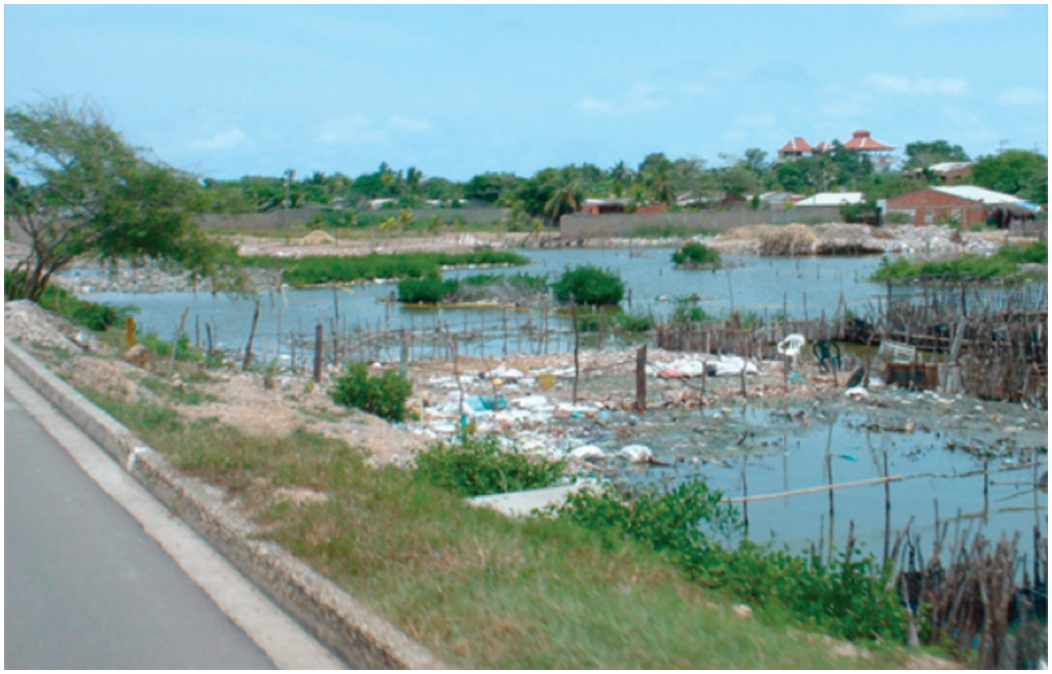

Photograph B A rural area in northern Australia

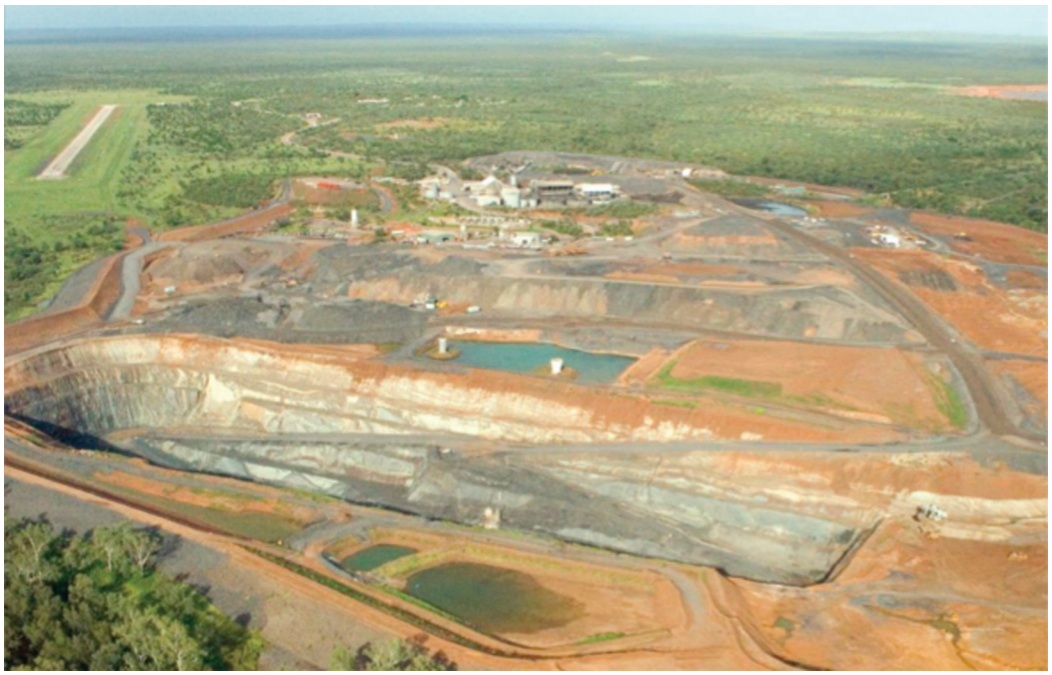

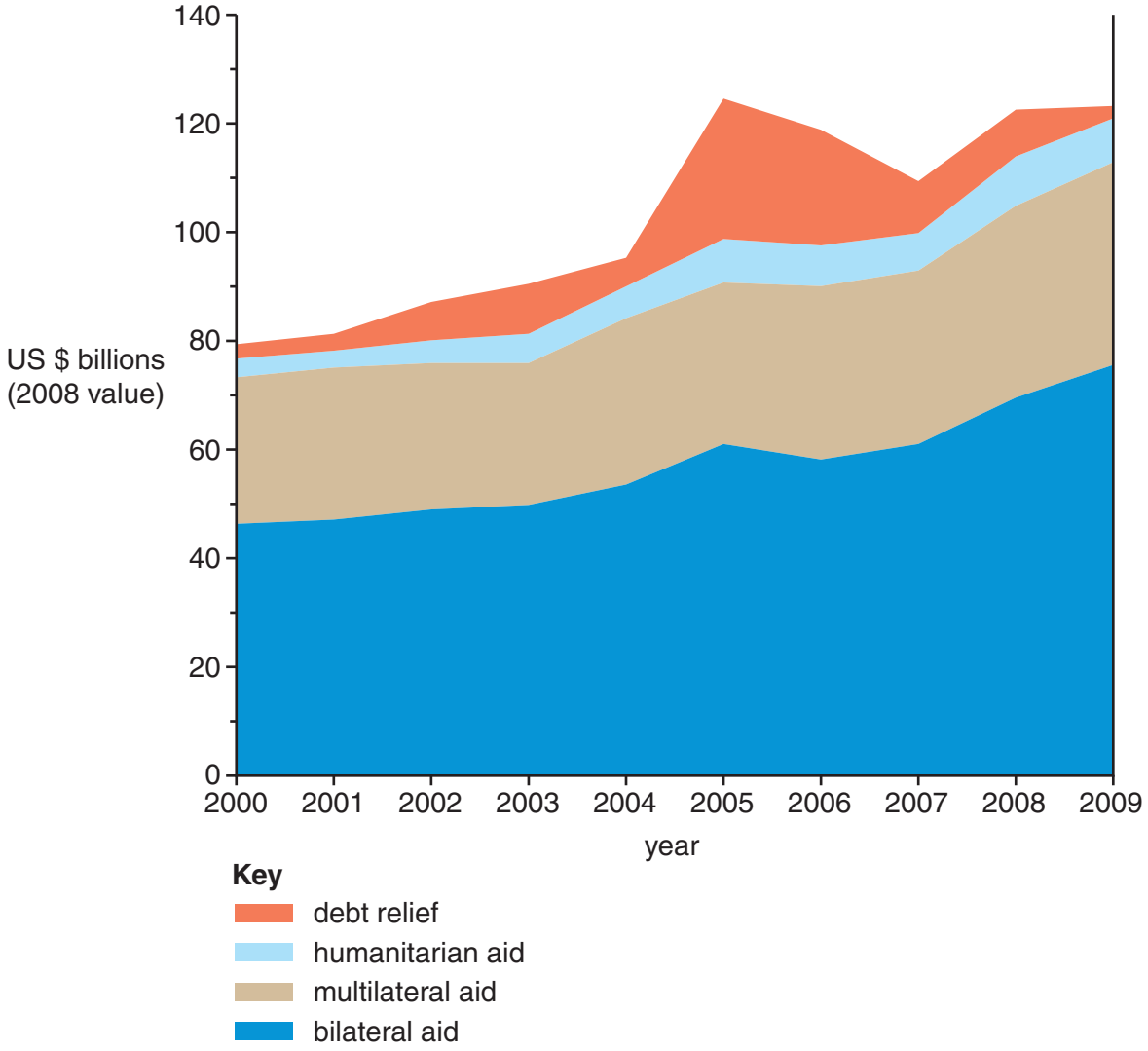

Fig. 2 for Question 5

Government aid from MEDCs, 2000–2009

© UCLES 2014

Figs 3A and 3B for Question 8

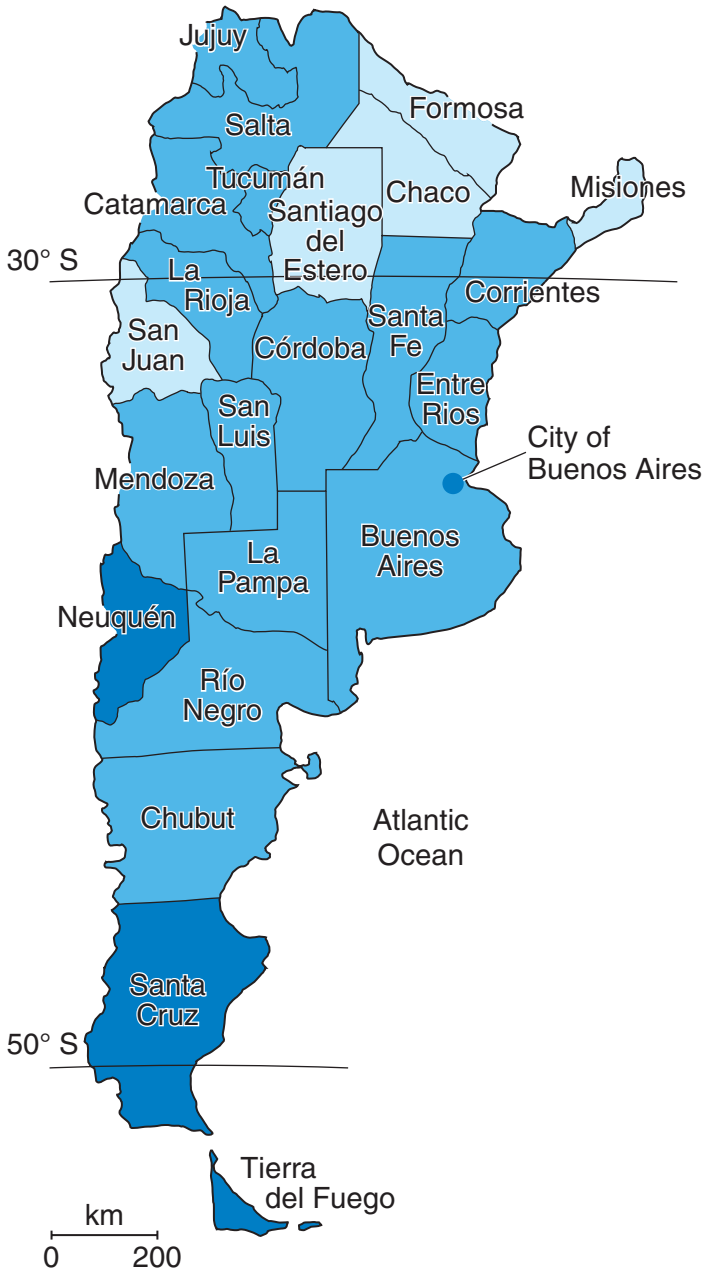

Fig. 3A

Human development index in Argentina in 1990

Key
personal wellbeing

very high HDI	0.900 or over
high HDI	0.800 – 0.899
medium HDI	0.700 – 0.799

Santa Cruz — province name

30° — line of latitude

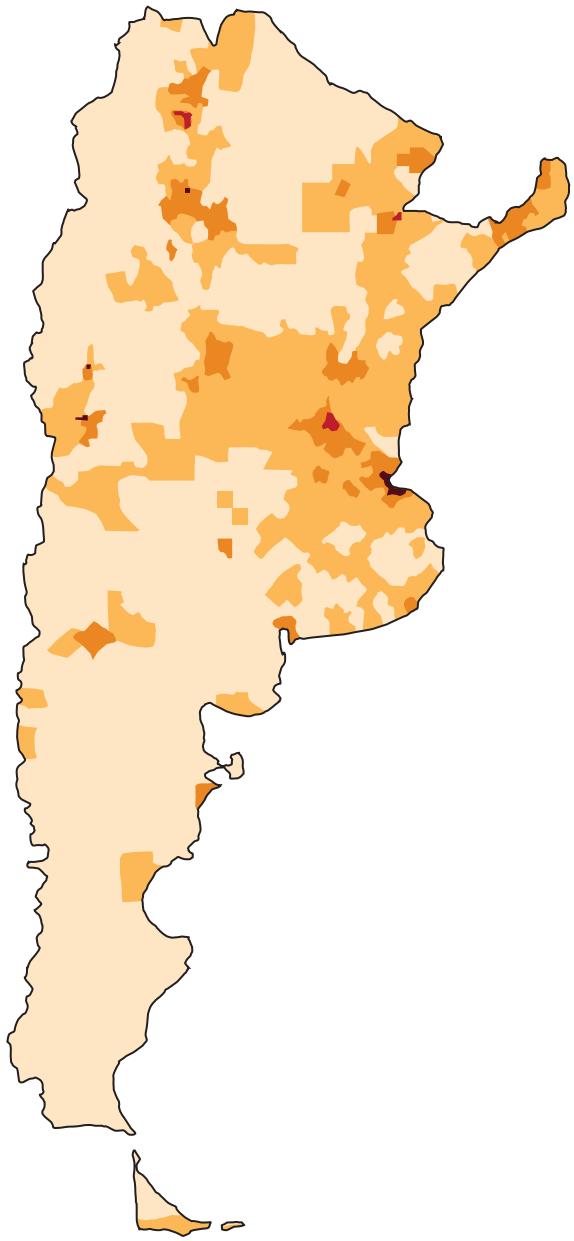

Fig. 3B

Population density in Argentina 1990

Key
persons per square km

> 1000
250 – 1000
25 – 249
5 – 24
< 4

© UCLES 2014

BLANK PAGE

BLANK PAGE

BLANK PAGE

Copyright Acknowledgements:

Question 1 Fig. 1	© *The World Factbook*; Central Intelligence Agency; https://www.cia.gov/library/publications/the-world-factbook/geos/uv.html; August 2012.
Question 4 Photograph A	© www.ecocitylab.org/laboquilla.html
Question 4 Photograph B	© Bulk Solids Handling; www.bulk-solids-handling.com/management/projects_contract/articles/347007.
Question 5 Fig. 2	© United Nations; http://www.un.org/millenniumgoals/pdf/MDG_Report2010_En_r15_-low_res_20100615_-.pdf; August 2011.
Question 8 Figs 3A & 3B	© Socioeconomic Data & Applications Center; http://sedac.ciesin.columbia.edu/gpw/country.jsp?iso=ARG.

Permission to reproduce items where third-party owned material protected by copyright is included has been sought and cleared where possible. Every reasonable effort has been made by the publisher (UCLES) to trace copyright holders, but if any items requiring clearance have unwittingly been included, the publisher will be pleased to make amends at the earliest possible opportunity.

Cambridge International Examinations is part of the Cambridge Assessment Group. Cambridge Assessment is the brand name of University of Cambridge Local Examinations Syndicate (UCLES), which is itself a department of the University of Cambridge.

© UCLES 2014