Cambridge International AS & A Level

Cambridge Assessment International Education
Cambridge International Advanced Subsidiary and Advanced Level

GEOGRAPHY **9696/12**

Paper 1 Core Physical Geography **October/November 2019**

INSERT

1 hour 30 minutes

8364034859-I

READ THESE INSTRUCTIONS FIRST

This Insert contains all the resources referred to in the questions.

This document consists of **4** printed pages.

DC (NH/TP) 166630/3
© UCLES 2019

Cambridge Assessment International Education

[Turn over

Table 1.1 for Question 1

Total rainfall and average discharge by month for the Kita River, Japan, 2013

month	J	F	M	A	M	J	J	A	S	O	N	D
total rainfall (mm)	205	100	70	100	50	100	150	120	654	220	200	250
average river discharge (m^3/s)	12	12	11	6	3	3	4	4	46	15	16	19

© UCLES 2019

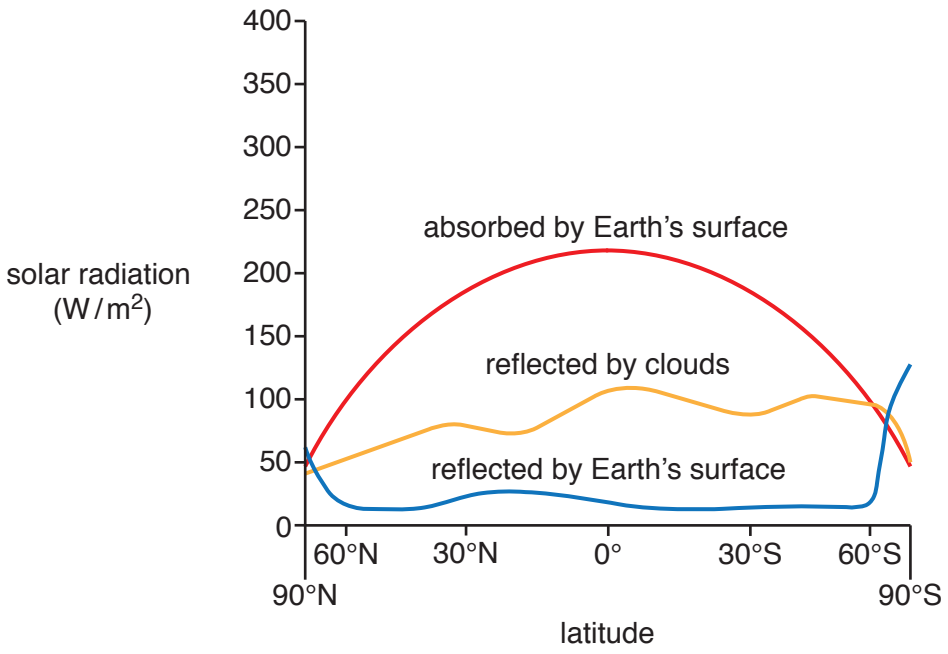

Fig. 2.1 for Question 2

Solar radiation absorbed and reflected by the Earth's surface and reflected by clouds

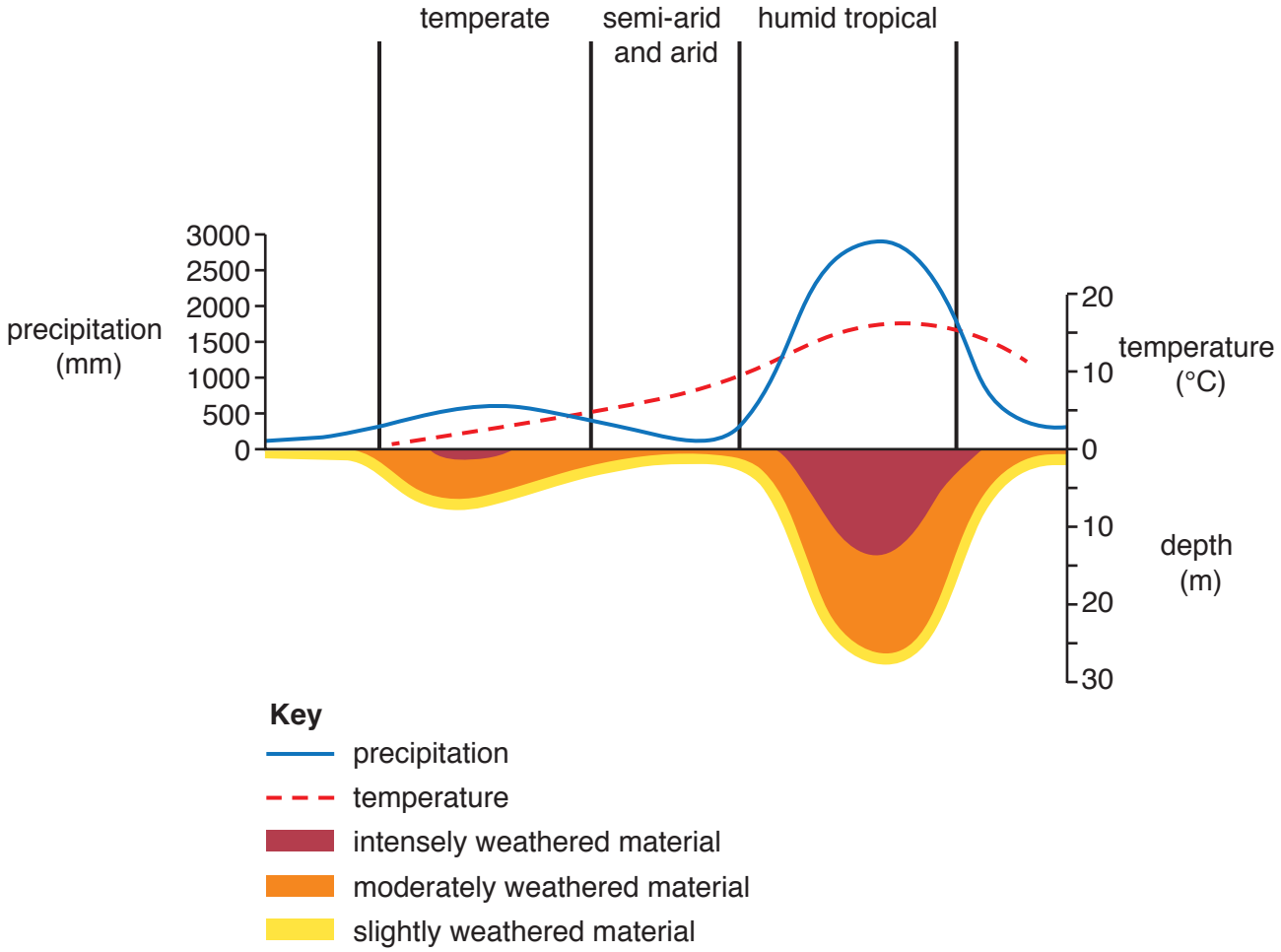

Fig. 3.1 for Question 3

Relationships between precipitation, temperature and weathering

Permission to reproduce items where third-party owned material protected by copyright is included has been sought and cleared where possible. Every reasonable effort has been made by the publisher (UCLES) to trace copyright holders, but if any items requiring clearance have unwittingly been included, the publisher will be pleased to make amends at the earliest possible opportunity.

To avoid the issue of disclosure of answer-related information to candidates, all copyright acknowledgements are reproduced online in the Cambridge Assessment International Education Copyright Acknowledgements Booklet. This is produced for each series of examinations and is freely available to download at www.cambridgeinternational.org after the live examination series.

Cambridge Assessment International Education is part of the Cambridge Assessment Group. Cambridge Assessment is the brand name of the University of Cambridge Local Examinations Syndicate (UCLES), which itself is a department of the University of Cambridge.

© UCLES 2019