Cambridge International AS & A Level

**Cambridge Assessment International Education**
Cambridge International Advanced Subsidiary and Advanced Level

**GEOGRAPHY** **9696/33**

Paper 3 Advanced Physical Geography Options **October/November 2019**

INSERT

**1 hour 30 minutes**

**READ THESE INSTRUCTIONS FIRST**

This Insert contains all the resources referred to in the questions.

This document consists of **6** printed pages and **2** blank pages.

DC (ST/CT) 166680/3
© UCLES 2019

Cambridge Assessment International Education

**[Turn over**

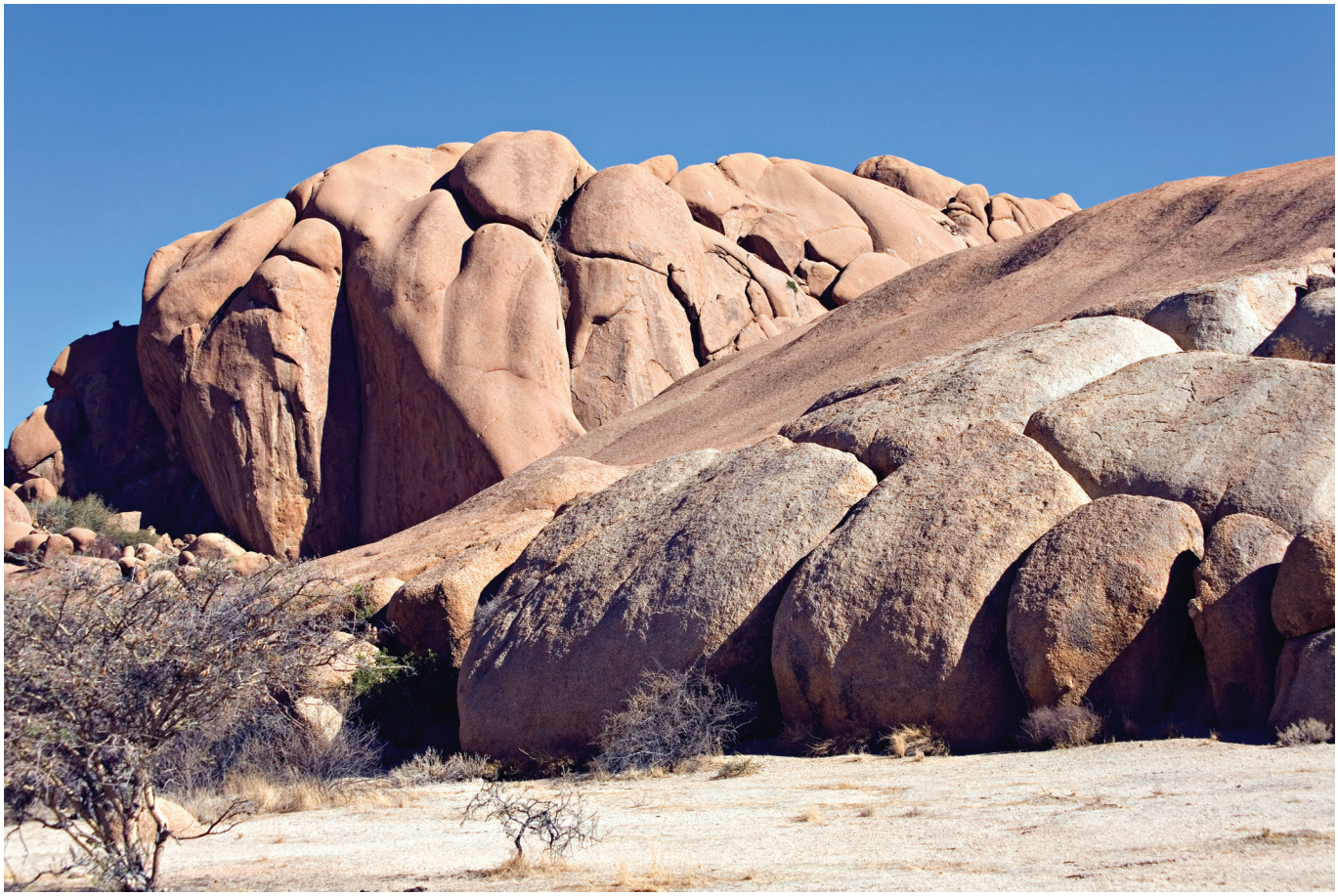

**Fig. 1.1 for Question 1**

**A landform in a tropical environment**

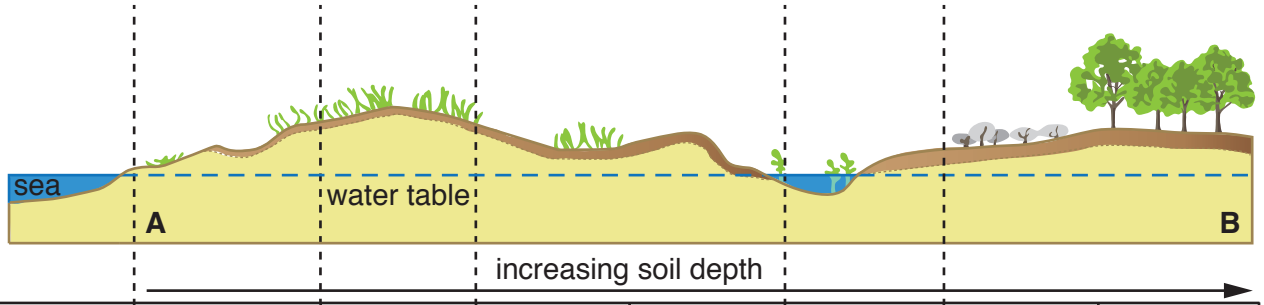

**Fig. 4.1 for Question 4**

**A model of a coastal dune system**

| **location/type of dune** | strand line | embryo dunes | fore dunes | fixed dunes | dune slack | dune scrub | woodland |
|---|---|---|---|---|---|---|---|
| **approximate distance from sea (m)** | 0–20 | 20–80 | 80–150 | 150–300 | 300–500 | variable | variable |
| **pH at surface of soil** | 8.5 | 8.0 | 7.5 | 7.0 | 6.5 | 6.0 | 6.0 |
| **soil colour** | yellow | | | yellow and grey | | grey | brown |
| **% organic content** | <1 | 2.5 | 5 | | 20 | >40 | |
| **% calcium carbonate** | 10 | 8 | | 5 | 1 | <0.1 | |

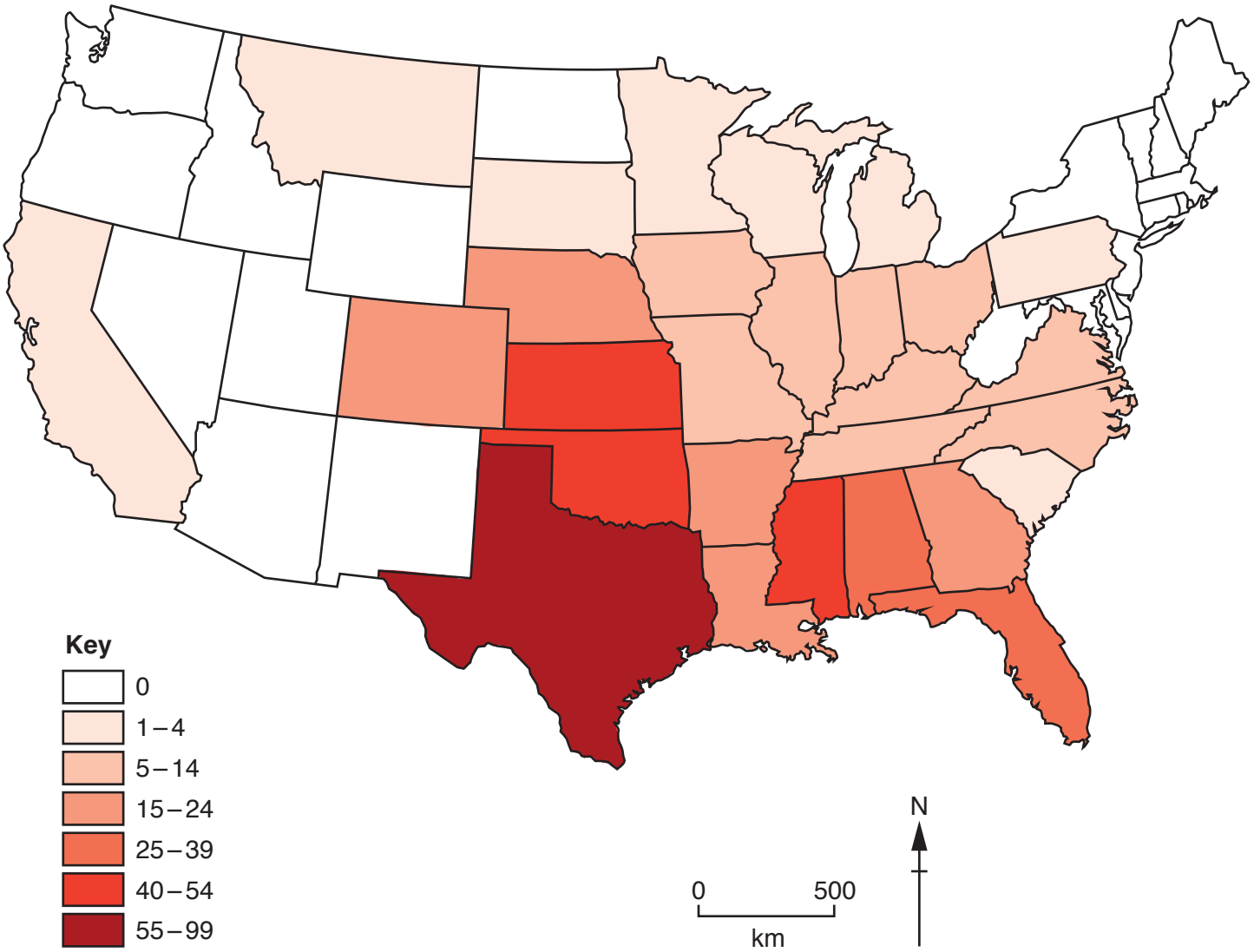

**Fig. 7.1 for Question 7**

**The distribution of tornadoes in the USA, by state, in 2016**

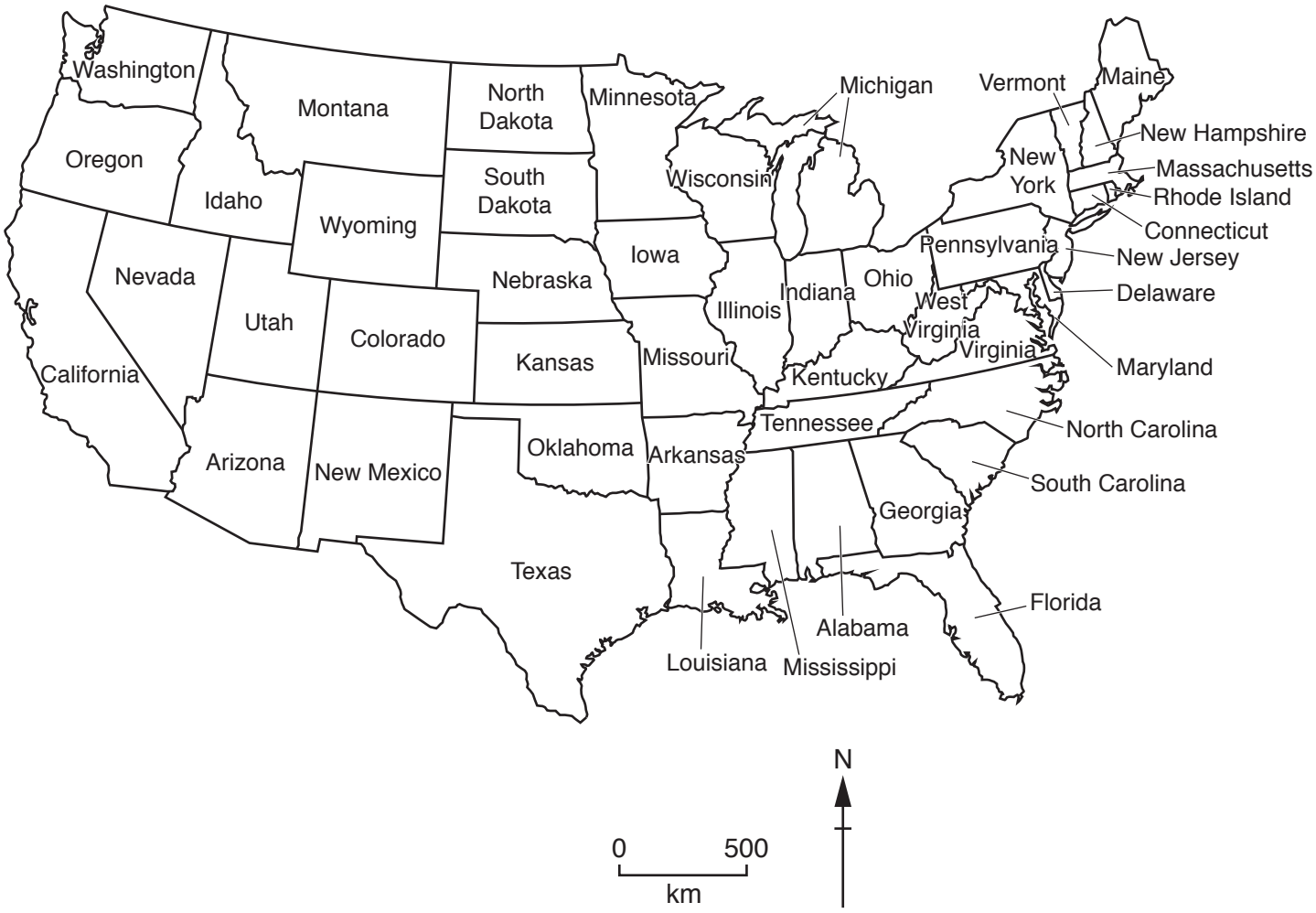

**Fig. 7.2 for Question 7**

**The names of the states**

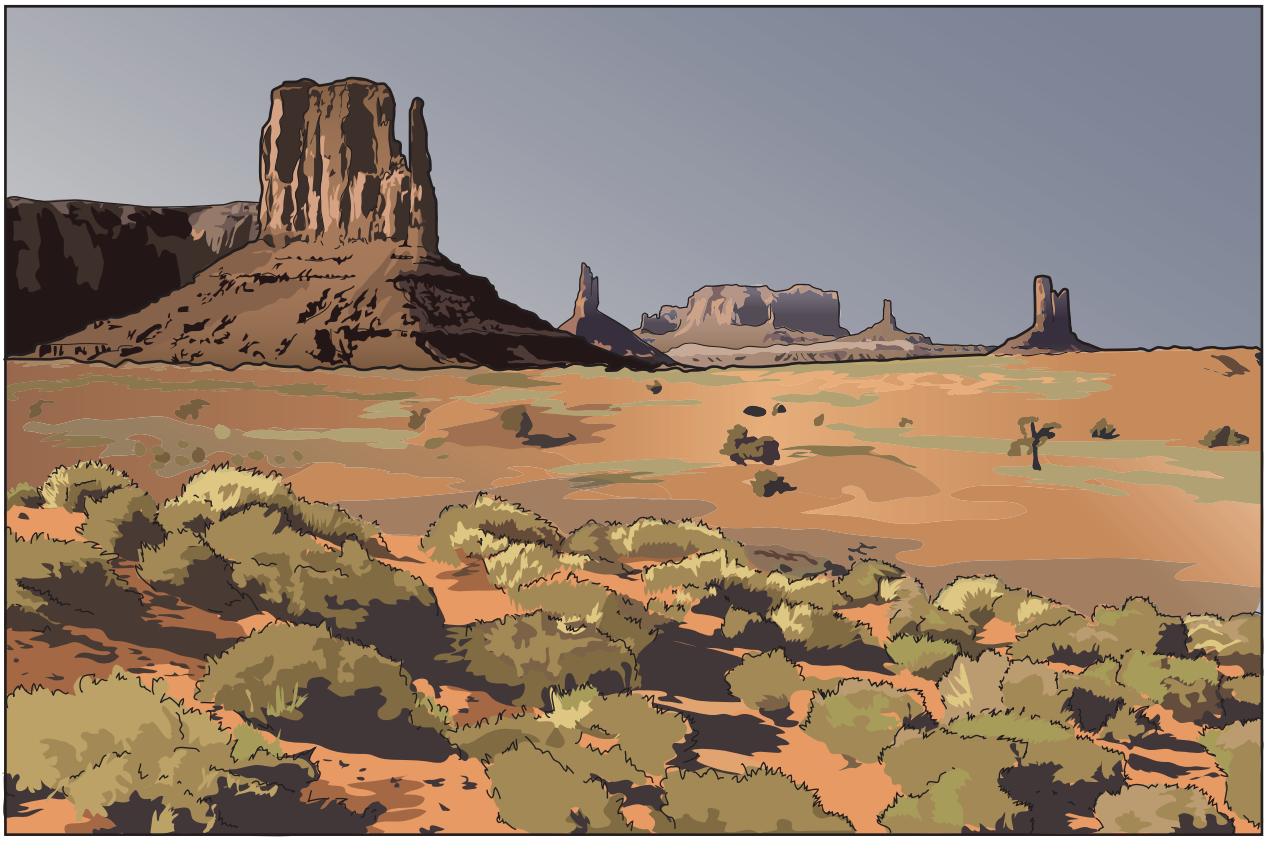

**Fig. 10.1 for Question 10**

**Some landforms in a hot arid environment**

© UCLES 2019

**BLANK PAGE**

**BLANK PAGE**

Permission to reproduce items where third-party owned material protected by copyright is included has been sought and cleared where possible. Every reasonable effort has been made by the publisher (UCLES) to trace copyright holders, but if any items requiring clearance have unwittingly been included, the publisher will be pleased to make amends at the earliest possible opportunity.

To avoid the issue of disclosure of answer-related information to candidates, all copyright acknowledgements are reproduced online in the Cambridge Assessment International Education Copyright Acknowledgements Booklet. This is produced for each series of examinations and is freely available to download at www.cambridgeinternational.org after the live examination series.

Cambridge Assessment International Education is part of the Cambridge Assessment Group. Cambridge Assessment is the brand name of the University of Cambridge Local Examinations Syndicate (UCLES), which itself is a department of the University of Cambridge.

© UCLES 2019