www.PapaCambridge.com

UNIVERSITY OF CAMBRIDGE INTERNATIONAL EXAMINATIONS
General Certificate of Education Advanced Level

CANDIDATE NAME

CENTRE NUMBER

CANDIDATE NUMBER

* 3 2 4 1 2 8 7 9 8 7 *

TRAVEL AND TOURISM **9395/01**

Paper 1 Core **November 2008**

2 hours and 30 minutes

Candidates answer on the Question Paper

READ THESE INSTRUCTIONS FIRST

Write your Centre number, candidate number and name on all the work you hand in.
Write in dark blue or black pen.
Do not use staples, paper clips, highlighters, glue or correction fluid.
You may use a pencil for any diagrams, graphs or rough working.
DO **NOT** WRITE IN ANY BARCODES.

Answer **all** questions.

The number of marks is given in brackets [ ] at the end of each question or part question.

For Examiner's Use	
1	
2	
3	
4	
Total	

This document consists of **16** printed pages and **4** blank pages.

© UCLES 2008

UNIVERSITY of CAMBRIDGE International Examinations

www.PapaCambridge.com

Question 1

KEYS TO SUCCESS

SERVING THE MEAL

10 POINTS TO REMEMBER WHEN SERVING THE MEAL

1 Is your UNIFORM clean, smart and tidy and do you look your best?

2 Do you know what is on the MENU and if there are any ALTERNATIVES available if you are asked?

3 Do you know where the customer TOILETS are?

4 Do you know the TIMINGS of the day?

5 Have you got a SERVICE CLOTH, a tray and an order pad and pen, if required?

6 When your guests arrive, INTRODUCE yourself, tell them you will be looking after them for the day.

7 Serve all food from the LEFT and all drinks from the RIGHT - dirty plates should be cleared from the RIGHT. Always use a salver to clear glasses.

8 When pouring drinks in the right hand, always put your LEFT hand behind your BACK - only fill glasses 2/3 full, never to the top.

9 If some guests order a cold main course and some a hot meal, always serve the COLD DISHES FIRST.

10 Avoid a long wait between the service of the meat and the vegetables by working with A PARTNER on the service of the main course.

SMILE! FIRST IMPRESSIONS COUNT!

Property of Compass Group UK

Fig. 1

www.PapaCambridge.com

For Examiner's

Refer to Fig.1, a 10 point guide for staff working in a hospitality environment.

(a) Identify which **one** of the 10 points refers directly to:

(i) product knowledge

..... [1]

(ii) teamwork.

..... [1]

(b) With reference to Fig. 1 describe how waiting staff are expected to create good first impressions.

.....

.....

.....

.....

.....

..... [4]

(c) Analyse **two** ways to monitor the effectiveness of the customer service provided by the waiting staff.

1 .....

.....

.....

2 .....

.....

..... [6]

www.PapaCambridge.com

For Examiner's Use

(d) Explain **two** types of service encounter that the waiting staff in Fig. 1 will have with internal customers.

1 .....

.....

.....

2 .....

.....

..... [4]

www.PapaCambridge.com

For Examiner's Use

(e) With reference to travel and tourism examples with which you are familiar, assess how customer service delivery has been improved.

[9]

[Total: 25]

www.PapaCambridge.com

Question 2

Collect miles when you book with AIRMILES

Book your holiday through our Travel Centre and you'll have a good reason to smile. We guarantee to match the price on the same holiday with another travel company, plus you could collect enough miles to pay for your next trip. And don't forget, our team of travel experts are on hand to help you make the most of wherever you decide to go. Ring our call centre to book your holiday today.

As with any travel agent, you can book any package holiday through us, here is just a selection:

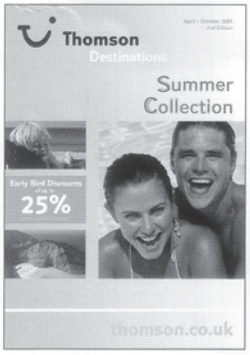

Thomson

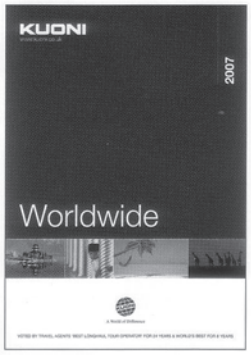

KUONI
The future of travel. Since 1906

3 REASONS TO BOOK THROUGH AIRMILES

- Price Match Guarantee.
- No credit card charges or booking fee.
- The only place to collect miles on your holiday.

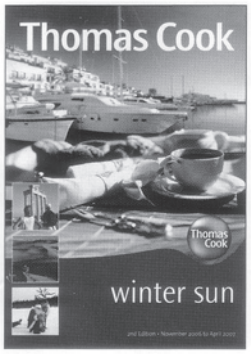

Thomas Cook

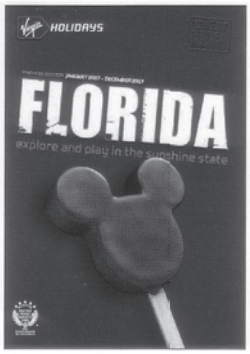

Virgin HOLIDAYS

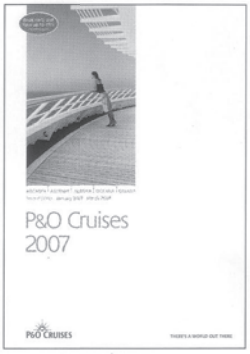

P&O CRUISES

Don't miss out. Book by 7 February 2007.

Fig. 2

www.PapaCambridge.com

For Examiner's

Refer to Fig. 2, part of an Airmiles promotional leaflet.

(a) Describe the main differences between a travel agent and a tour operator.

.....

.....

.....

.....

.....

..... [4]

(b) Identify the **two** brochures that are season-specific.

1 .....

2 ..... [2]

(c) Suggest advantages to Airmiles in operating through a call centre instead of retail outlets.

.....

.....

.....

.....

.....

..... [4]

www.PapaCambridge.com

For Examiner's Use

(d) Explain **three** advantages for destinations that are ports of call for cruise ships.

1 .....

.....

.....

2 .....

.....

.....

3 .....

.....

..... [6]

www.PapaCambridge.com

For Examiner's

(e) Assess the extent to which the hosting of major international sporting events con to tourism development. You should refer to specific examples with which you familiar.

.....

.....

.....

.....

.....

.....

.....

.....

.....

.....

.....

.....

.....

.....

.....

.....

.....

.....

.....

.....

..... [9]

[Total: 25]

www.PapaCambridge.com

Question 3

For Examiner's

LOS ANGELES OPENS TOURIST OFFICE IN BEIJING

The Los Angeles Convention and Visitors Bureau (LA INC.) has recognised the importance of the emerging Chinese visitor market and worked over the last year to establish its overseas bureau.

China is currently the fastest growing market for Los Angeles, with a population of 1.3 billion people, of which 176 million (to grow by 50 million in the next three years) have enough resources to travel internationally. "Opening the office in China will help expand the global reach of LA INC." said Mark Liberman, President of LA INC. He projects 12% growth between 2007 and 2010, based on average growth achieved in 2005 when 86 000 Chinese visited Los Angeles.

The World Travel and Tourism Council reported that China's outbound tourism market is projected to grow to 100 million international travellers by 2020. As China's GDP grows by 9.9% annually, with an economy increasing to US$ 3 trillion, the country expects to quadruple its GDP in 20 years, averaging 7.3% annual growth. Numbers reflect positive trends of a population of 250 million with an increasing disposable income.

Analysts predict inbound travel from China to the U.S. will expand by 46% between 2005 and 2008. As home to the second largest Chinese-American community in the United States, Los Angeles can expect to receive a significant number of visiting friends and relatives. Los Angeles is the only city in America servicing all three Chinese national carriers - Air China, China Southern Airlines and China Eastern Airlines. Los Angeles International Airport is also the only U.S. airport providing 19 weekly non-stop flights from Beijing, Shanghai and Guangzhou to Los Angeles. Air alliances give Los Angeles a firm footing at the hubs in Beijing and Shanghai, where 15 million and 18 million people live respectively – a market size that can boost Los Angeles' economy.

Fig. 3

Refer to Fig. 3, a recent travel industry news item.

(a) Identify the **three** Chinese cities with direct flights to Los Angeles.

1 .....

2 .....

3 ..... [3]

(b) State **three** services likely to be provided at the Los Angeles Convention and Visitors Bureau in Beijing.

1 .....

2 .....

3 ..... [3]

www.PapaCambridge.com

For Examiner's

(c) With reference to Fig. 3, explain **two** reasons why China is likely to offer Los Ang large tourist market.

1 .....

.....

.....

2 .....

.....

..... [4]

(d) The China National Tourism Administration (CNTA) is a public sector organisation. Discuss the main objectives of public sector tourism organisations.

.....

.....

.....

.....

.....

.....

.....

..... [6]

www.PapaCambridge.com

For Examiner's Use

(e) Evaluate the significance of business tourism to the successful developm destinations. You should refer to specific examples with which you are familiar.

[9]

[Total: 25]

BLANK PAGE

www.PapaCambridge.com

www.PapaCambridge.com

Question 4

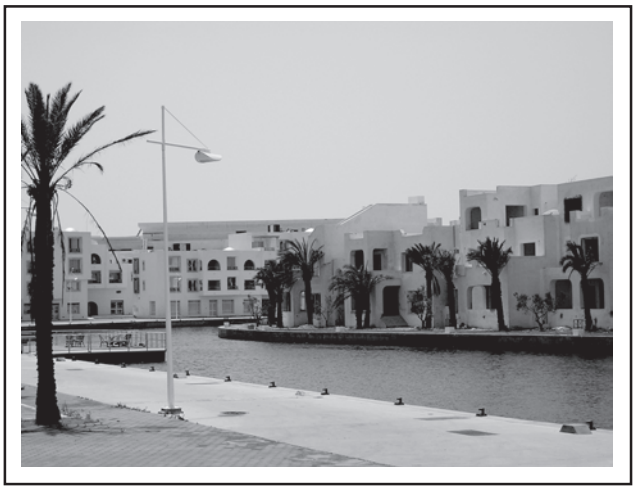

Fig. 4(a)

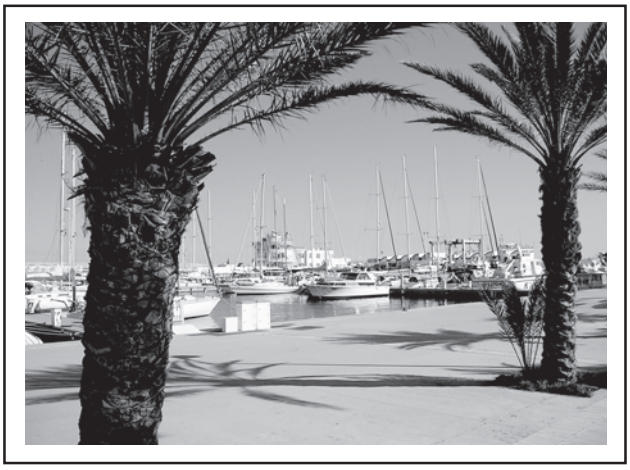

Fig. 4(b)

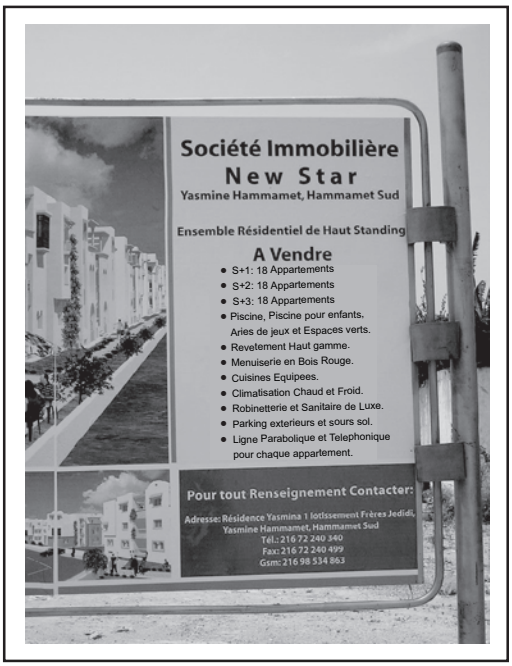

Fig. 4(c)

www.PapaCambridge.com

For Examiner's

Refer to Figs. 4(a), 4(b) and 4(c) which show some of the new developments taking place around the Hammamet Yasmine Marina in Tunisia, a Less Economically Developed Country (LEDC) in North Africa.

(a) Fig. 4(c) shows that building development is taking place around Hammamet. State **four** negative environmental impacts that may result from this development work.

1 .....

2 .....

3 .....

4 ..... [4]

(b) Explain **two** reasons for the appeal of the holiday properties shown in Fig. 4(a) to foreign owners.

1 .....

.....

.....

2 .....

.....

..... [4]

www.PapaCambridge.com

For Examiner's

(c) Explain **four** socio-economic impacts on the local community which may be caus the Hammamet Yasmine Marina development.

1 .....

.....

.....

2 .....

.....

.....

3 .....

.....

.....

4 .....

.....

..... [8]

www.PapaCambridge.com

For Examiner's

(d) Discuss the reasons why many mass market tourist destinations that were pop the 1980s and 1990s are now facing decline.

[9]

[Total: 25]

BLANK PAGE

www.PapaCambridge.com

BLANK PAGE

www.PapaCambridge.com

BLANK PAGE

www.PapaCambridge.com

Copyright Acknowledgements:

Question 1 Fig. 1 © Compass Group UK.
Question 4 Figs. 4a, 4b & 4c; John Smith © UCLES.

Permission to reproduce items where third-party owned material protected by copyright is included has been sought and cleared where possible. Every reasonable effort has been made by the publisher (UCLES) to trace copyright holders, but if any items requiring clearance have unwittingly been included, the publisher will be pleased to make amends at the earliest possible opportunity.

University of Cambridge International Examinations is part of the Cambridge Assessment Group. Cambridge Assessment is the brand name of University of