Cambridge Assessment International Education

Cambridge IGCSE™

CHEMISTRY **0620/23**

Paper 2 Multiple Choice (Extended) **May/June 2020**

45 minutes

You must answer on the multiple choice answer sheet.

You will need: Multiple choice answer sheet
Soft clean eraser
Soft pencil (type B or HB is recommended)

INSTRUCTIONS

- There are **forty** questions on this paper. Answer **all** questions.
- For each question there are four possible answers **A**, **B**, **C** and **D**. Choose the **one** you consider correct and record your choice in soft pencil on the multiple choice answer sheet.
- Follow the instructions on the multiple choice answer sheet.
- Write in soft pencil.
- Write your name, centre number and candidate number on the multiple choice answer sheet in the spaces provided unless this has been done for you.
- Do **not** use correction fluid.
- Do **not** write on any bar codes.
- You may use a calculator.

INFORMATION

- The total mark for this paper is 40.
- Each correct answer will score one mark. A mark will not be deducted for a wrong answer.
- Any rough working should be done on this question paper.
- The Periodic Table is printed in the question paper.

This document has **16** pages. Blank pages are indicated.

IB20 06_0620_23/3RP
© UCLES 2020

1 A mixture of ice and water is left to stand and the ice melts.

Which row describes what happens as the ice is melting?

	temperature of mixture	energy changes
A	increases	average kinetic energy of particles increases
B	increases	energy is used to overcome attractive forces
C	stays the same	average kinetic energy of particles increases
D	stays the same	energy is used to overcome attractive forces

2 Which piece of apparatus is used to measure 13.7 cm^3 of dilute hydrochloric acid?

A balance

B burette

C conical flask

D pipette

3

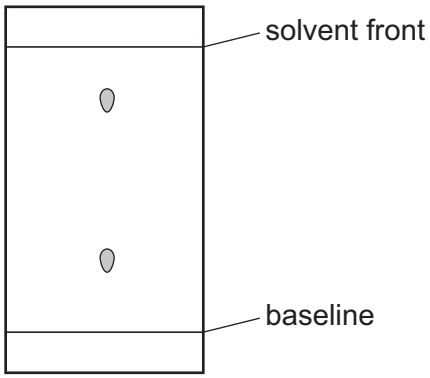

Chromatography is carried out on a mixture of three substances. The chromatogram is sprayed with a locating agent. The result is shown.

What are possible reasons why the chromatogram shows only two spots?

1 One of the substances in the mixture is insoluble in the solvent.

2 The locating agent did not react with one of the substances in the mixture.

3 Two of the substances in the mixture have the same R_f values.

4 The R_f value of one of the substances is too small.

A 1 and 2 **B** 1 and 4 **C** 2 and 3 **D** 3 and 4

4

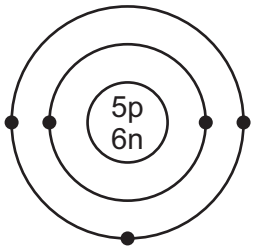

The structure of an atom of element X is shown.

key
● = electron
n = neutron
p = proton

What is element X?

A boron

B carbon

C sodium

D sulfur

5

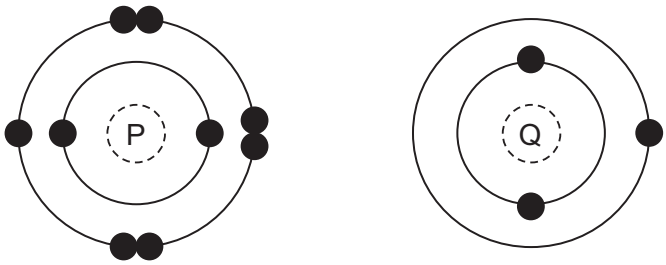

The electronic structures of two atoms, P and Q, are shown.

P and Q combine together to form a compound.

What is the type of bonding in the compound and what is the formula of the compound?

	type of bonding	formula
A	ionic	PQ
B	ionic	PQ_2
C	covalent	PQ_2
D	covalent	PQ

6 Caesium is a metal in Group I of the Periodic Table.

Which description of the bonding in caesium is correct?

A electrostatic attraction between oppositely charged ions

B electrostatic attraction between positive metal ions and mobile electrons

C neighbouring metal atoms sharing pairs of electrons

D strong attractive forces between atoms

7 Why does magnesium oxide, MgO, have a very high melting point?

A There is a very strong double bond between magnesium and oxygen.

B There is a very strong attractive force between the magnesium oxide molecules.

C The oxide ions are strongly attracted to positive ions.

D The magnesium ions are strongly attracted to a sea of electrons.

8 Aluminium metal reacts with iron(III) oxide to form aluminium oxide and iron.

Which chemical equation for the reaction between aluminium and iron(III) oxide is correct?

A $FeO + Al \rightarrow AlO + Fe$

B $Fe_2O + 2Al \rightarrow Al_2O + 2Fe$

C $Fe_2O_3 + Al \rightarrow Al_2O_3 + Fe$

D $Fe_2O_3 + 2Al \rightarrow Al_2O_3 + 2Fe$

9 The Haber process is a reversible reaction.

$$N_2(g) + 3H_2(g) \rightleftharpoons 2NH_3(g)$$

The reaction has a 30% yield of ammonia.

Which volume of ammonia gas, NH_3, measured at room temperature and pressure, is obtained by reacting 0.75 moles of hydrogen with excess nitrogen?

A $3600\,cm^3$ **B** $5400\,cm^3$ **C** $12\,000\,cm^3$ **D** $18\,000\,cm^3$

10 Which row describes the reactions during the electrolysis of dilute aqueous sodium chloride?

	anode (+) reaction	cathode (–) reaction
A	$H_2 \rightarrow 2H^+ + 2e^-$	$2H_2O + O_2 + 4e^- \rightarrow 4OH^-$
B	$2H^+ + 2e^- \rightarrow H_2$	$4OH^- \rightarrow 2H_2O + O_2 + 4e^-$
C	$2H_2O + O_2 + 4e^- \rightarrow 4OH^-$	$H_2 \rightarrow 2H^+ + 2e^-$
D	$4OH^- \rightarrow 2H_2O + O_2 + 4e^-$	$2H^+ + 2e^- \rightarrow H_2$

© UCLES 2020

11

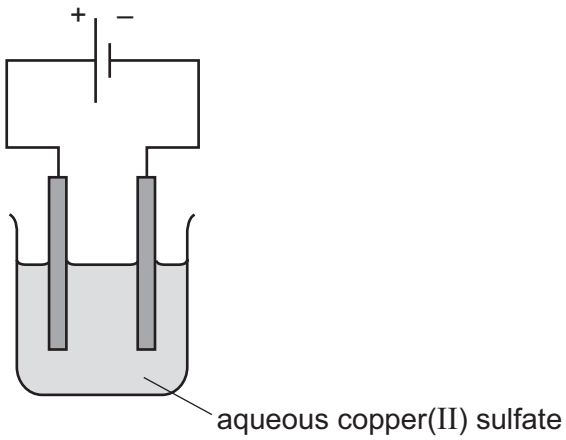

The electrolysis of aqueous copper(II) sulfate, using inert electrodes, is shown.

Which statement about a reaction at an electrode is correct?

A Copper ions gain electrons at the negative electrode.

B Copper ions gain electrons at the positive electrode.

C Hydrogen ions gain electrons at the negative electrode.

D Hydrogen ions gain electrons at the positive electrode.

12 Ethene gas, C_2H_4, is completely burned in excess oxygen to form carbon dioxide and water.

The equation for this exothermic reaction is shown.

$$C_2H_4 + 3O_2 \rightarrow 2CO_2 + 2H_2O$$

The table shows the bond energies involved in the reaction.

bond	bond energy (kJ / mol)
C=C	614
C–H	413
O=O	495
C=O	799
O–H	467

What is the total energy change in this reaction?

A –954 kJ / mol

B –1010 kJ / mol

C –1313 kJ / mol

D –1369 kJ / mol

13 Which statements about hydrogen fuel cells are correct?

1 Water is formed as the only waste product.

2 Both water and carbon dioxide are formed as waste products.

3 The overall reaction is $2H_2 + O_2 \rightarrow 2H_2O$.

4 The overall reaction is endothermic.

A 1 and 3 **B** 1 and 4 **C** 2 and 3 **D** 2 and 4

14

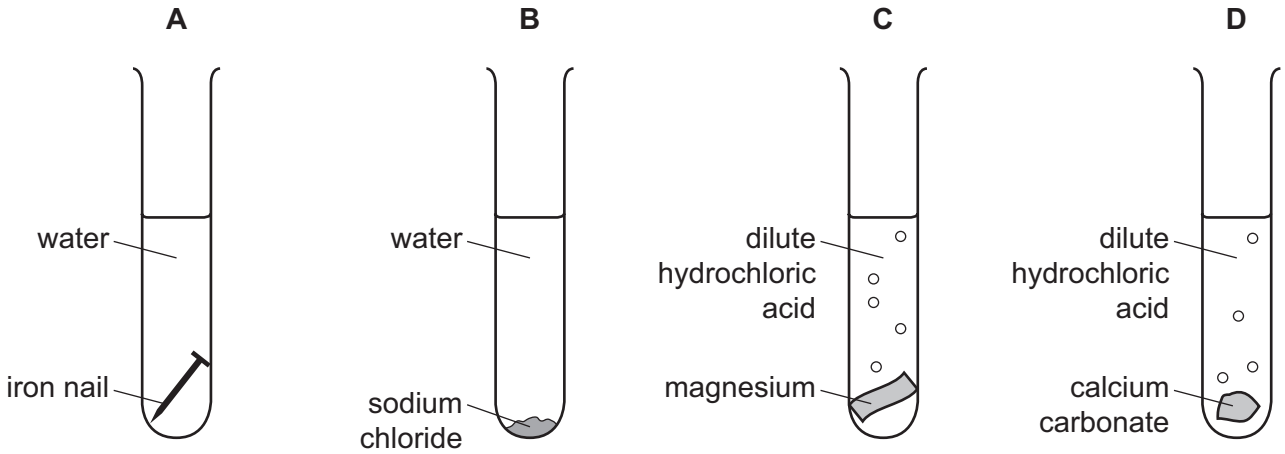

In which tube is a physical change taking place?

15 A chemical reaction occurs when the reacting particles collide.

Which reaction conditions would produce the greatest rate of particle collisions?

	concentration of acid	reaction temperature
A	decrease	decrease
B	no change	increase
C	increase	increase
D	increase	no change

16 At room temperature, the conversion of nitrogen dioxide, NO_2, into dinitrogen tetroxide, N_2O_4, is reversible.

$$2NO_2(g) \rightleftharpoons N_2O_4(g)$$

brown gas — colourless gas

The forward reaction is exothermic.

Which changes cause the equilibrium to shift to the left?

	pressure	temperature
A	decrease	decrease
B	decrease	increase
C	increase	decrease
D	increase	increase

17 The equation for the reaction between zinc and aqueous copper(II) sulfate is shown.

$$Zn + CuSO_4 \rightarrow ZnSO_4 + Cu$$

Which statement is correct?

A The oxidation state of the oxidising agent has changed from 0 to +2.

B The oxidation state of the reducing agent has changed from 0 to +2.

C The oxidation state of the reducing agent has changed from +2 to 0.

D This is not a redox reaction. The solution changes from colourless to blue.

18

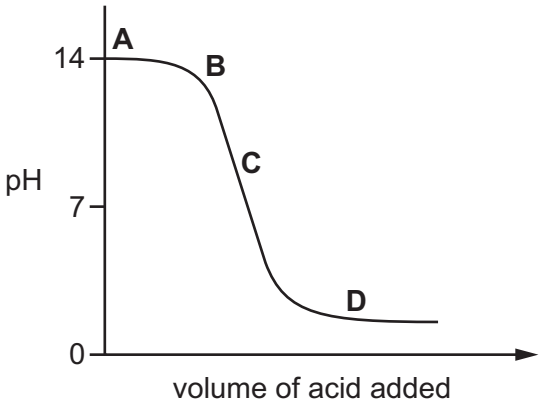

The graph shows how the pH of a solution changes as an acid is added to an alkali.

acid + alkali → salt + water

Which letter represents the area of the graph where both acid and salt are present?

19 Which statement describes a weak acid?

A It is a proton acceptor and is fully ionised in aqueous solution.

B It is a proton acceptor and is partially ionised in aqueous solution.

C It is a proton donor and is fully ionised in aqueous solution.

D It is a proton donor and is partially ionised in aqueous solution.

20

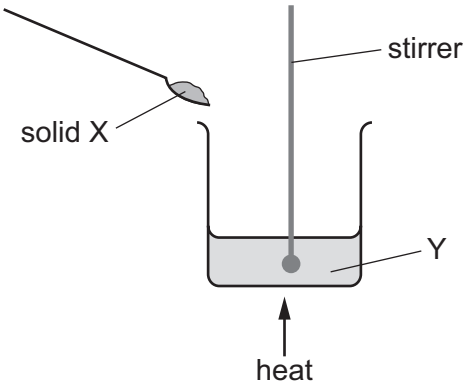

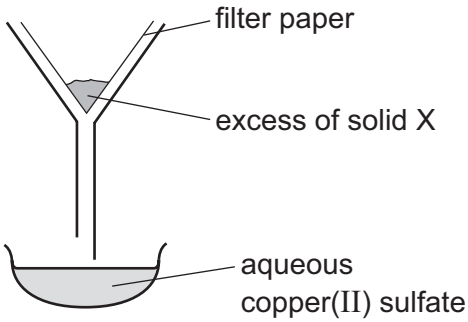

The apparatus shown is used to prepare aqueous copper(II) sulfate.

What are X and Y?

	X	Y
A	copper	aqueous iron(II) sulfate
B	copper(II) chloride	dilute sulfuric acid
C	copper(II) oxide	dilute sulfuric acid
D	sulfur	aqueous copper(II) chloride

21 Which two compounds would react together to form the insoluble salt lead(II) chloride?

	compound	solubility in water
1	lead(II) nitrate	yes
2	lead(II) sulfate	no
3	silver chloride	no
4	sodium chloride	yes

A 1 and 3 **B** 1 and 4 **C** 2 and 3 **D** 2 and 4

22 The elements in Group I include lithium, sodium and potassium.

Which statements about these elements are correct?

1 Sodium is denser than lithium.

2 Lithium has a lower melting point than potassium.

3 Potassium is a relatively soft metal.

4 Sodium is less reactive than lithium but more reactive than potassium.

A 1 and 2 **B** 1 and 3 **C** 2 and 4 **D** 3 and 4

23 The properties of the element titanium, Ti, can be predicted from its position in the Periodic Table.

Which row identifies the properties of titanium?

	can be used as a catalyst	conducts electricity when solid	has low density	forms coloured compounds
A	✓	✓	✓	✗
B	✓	✓	✗	✓
C	✓	✗	✓	✓
D	✗	✓	✓	✓

24 Which statement about the noble gases is correct?

A Argon is used in light bulbs and balloons.

B Helium reacts with oxygen in the air.

C They all have full outer electron shells.

D They are all diatomic molecules.

25 Which property is shown by **all** metals?

A They are extracted from their ores by heating with carbon.

B They conduct electricity.

C They form acidic oxides.

D They react with hydrochloric acid to form hydrogen.

26 A salt is heated strongly. The only products are a white solid and a colourless gas.

What is the salt?

A copper(II) carbonate

B potassium carbonate

C calcium nitrate

D sodium nitrate

27 Molten iron from the blast furnace contains impurities.

The process of turning the impure iron into steel involves blowing oxygen into the molten iron and adding calcium oxide.

What are the reasons for blowing in oxygen and adding calcium oxide?

	blowing in oxygen	adding calcium oxide
A	carbon is removed by reacting with oxygen	reacts with acidic impurities making slag
B	carbon is removed by reacting with oxygen	reacts with slag and so removes it
C	iron reacts with the oxygen	reacts with acidic impurities making slag
D	iron reacts with the oxygen	reacts with slag and so removes it

28 P, Q, R and S are four metals.

P displaces Q from a solution of its sulfate.

Q reacts with hydrochloric acid and can be extracted from its ore using carbon.

R does not react with hydrochloric acid.

The carbonate of S does not decompose when heated strongly.

What is the order of reactivity of the metals, starting with the most reactive?

	most reactive →			least reactive
A	R	P	Q	S
B	R	Q	P	S
C	S	P	Q	R
D	S	Q	P	R

29 Which substances can be used to detect the presence of water?

1 cobalt(II) chloride

2 copper(II) sulfate

3 litmus

4 methyl orange

A 1 and 2 **B** 1 and 3 **C** 2 and 4 **D** 3 and 4

30 Which processes increase the amount of carbon dioxide in the atmosphere?

1 burning ethanol

2 farming cattle

3 growing trees

A 1, 2 and 3 **B** 1 and 2 only **C** 1 and 3 only **D** 2 and 3 only

31 Hydrogen and nitrogen react to form ammonia in the Haber process.

$$N_2 + 3H_2 \rightleftharpoons 2NH_3$$

The forward reaction is exothermic.

Which statements about the process are correct?

1 Nitrogen is obtained from the air.

2 Increasing the temperature of the reaction increases the yield of ammonia.

3 Increasing the reaction pressure increases the yield of ammonia.

4 Vanadium(V) oxide is used as a catalyst.

A 1 and 2 **B** 1 and 3 **C** 2 and 3 **D** 3 and 4

32

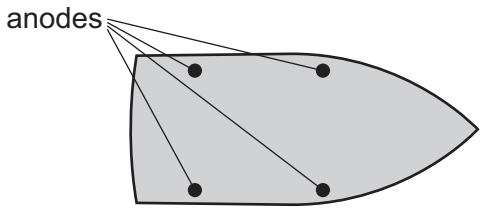

The diagram shows the positions of sacrificial anodes on the steel hull of a yacht.

Which metal is used to make the anodes?

A calcium

B copper

C sodium

D zinc

33 A student suggests three uses of calcium carbonate (limestone).

1 manufacture of cement

2 manufacture of iron

3 treating alkaline soils

Which suggestions are correct?

A 1 and 2 only **B** 1 and 3 only **C** 2 and 3 only **D** 1, 2 and 3

34 Which reaction in the Contact process is catalysed by vanadium(V) oxide?

A $S(s) + O_2(g) \rightarrow SO_2(g)$

B $2SO_2(g) + O_2(g) \rightarrow 2SO_3(g)$

C $SO_3(g) + H_2SO_4(l) \rightarrow H_2S_2O_7(l)$

D $H_2S_2O_7(l) + H_2O(l) \rightarrow 2H_2SO_4(l)$

35 Ethanol is produced by:

1 the catalytic addition of steam to ethene

2 fermentation.

Which statement is correct?

A Both processes require similar amounts of energy.

B Both processes use a catalyst.

C Process 1 uses a renewable resource.

D Process 2 produces the purest ethanol.

36 Which statement about a homologous series is correct?

A All members have the same general formula.

B All members have the same molecular formula.

C All members have similar physical properties.

D Members show a trend in their chemical properties.

37 Increasing the number of atoms in one molecule of a hydrocarbon increases the amount of energy released when it burns.

What is the correct order?

	less energy released	→	more energy released
A	ethene	ethane	methane
B	ethene	methane	ethane
C	methane	ethane	ethene
D	methane	ethene	ethane

38 A small quantity of a solid chemical is added to a large excess of aqueous ethanoic acid.

No bubbles of gas are seen and the solid dissolves to give a colourless solution.

What was the solid chemical?

A calcium hydroxide

B copper(II) oxide

C magnesium

D sodium carbonate

39 Alkanes undergo substitution reactions with chlorine in the presence of ultraviolet light.

Which equation shows a reaction of this type?

A $C_3H_6 + Cl_2 \rightarrow C_3H_6Cl_2$

B $C_3H_8 + Cl_2 \rightarrow C_3H_6Cl_2 + H_2$

C $C_3H_8 + 2Cl_2 \rightarrow C_3H_6Cl_2 + 2HCl$

D $C_3H_6 + Cl_2 \rightarrow C_3H_5Cl + HCl$

40 Which statement about carbohydrates and proteins is correct?

A Carbohydrates and proteins are constituents of food.

B Carbohydrates and proteins are natural polymers used to make larger molecules called monomers.

C Carbohydrates and proteins are synthetic polymers.

D Carbohydrates and proteins cause pollution as they are non-biodegradable.

© UCLES 2020

BLANK PAGE

Permission to reproduce items where third-party owned material protected by copyright is included has been sought and cleared where possible. Every reasonable effort has been made by the publisher (UCLES) to trace copyright holders, but if any items requiring clearance have unwittingly been included, the publisher will be pleased to make amends at the earliest possible opportunity.

To avoid the issue of disclosure of answer-related information to candidates, all copyright acknowledgements are reproduced online in the Cambridge Assessment International Education Copyright Acknowledgements Booklet. This is produced for each series of examinations and is freely available to download at www.cambridgeinternational.org after the live examination series.

Cambridge Assessment International Education is part of the Cambridge Assessment Group. Cambridge Assessment is the brand name of the University of Cambridge Local Examinations Syndicate (UCLES), which itself is a department of the University of Cambridge.

© UCLES 2020

The Periodic Table of Elements

Key

atomic number
atomic symbol
name
relative atomic mass

Group	I	II											III	IV	V	VI	VII	VIII
								1 H hydrogen 1										2 He helium 4
	3 Li lithium 7	4 Be beryllium 9											5 B boron 11	6 C carbon 12	7 N nitrogen 14	8 O oxygen 16	9 F fluorine 19	10 Ne neon 20
	11 Na sodium 23	12 Mg magnesium 24											13 Al aluminium 27	14 Si silicon 28	15 P phosphorus 31	16 S sulfur 32	17 Cl chlorine 35.5	18 Ar argon 40
	19 K potassium 39	20 Ca calcium 40	21 Sc scandium 45	22 Ti titanium 48	23 V vanadium 51	24 Cr chromium 52	25 Mn manganese 55	26 Fe iron 56	27 Co cobalt 59	28 Ni nickel 59	29 Cu copper 64	30 Zn zinc 65	31 Ga gallium 70	32 Ge germanium 73	33 As arsenic 75	34 Se selenium 79	35 Br bromine 80	36 Kr krypton 84
	37 Rb rubidium 85	38 Sr strontium 88	39 Y yttrium 89	40 Zr zirconium 91	41 Nb niobium 93	42 Mo molybdenum 96	43 Tc technetium –	44 Ru ruthenium 101	45 Rh rhodium 103	46 Pd palladium 106	47 Ag silver 108	48 Cd cadmium 112	49 In indium 115	50 Sn tin 119	51 Sb antimony 122	52 Te tellurium 128	53 I iodine 127	54 Xe xenon 131
	55 Cs caesium 133	56 Ba barium 137	57–71 lanthanoids	72 Hf hafnium 178	73 Ta tantalum 181	74 W tungsten 184	75 Re rhenium 186	76 Os osmium 190	77 Ir iridium 192	78 Pt platinum 195	79 Au gold 197	80 Hg mercury 201	81 Tl thallium 204	82 Pb lead 207	83 Bi bismuth 209	84 Po polonium –	85 At astatine –	86 Rn radon –
	87 Fr francium –	88 Ra radium –	89–103 actinoids	104 Rf rutherfordium –	105 Db dubnium –	106 Sg seaborgium –	107 Bh bohrium –	108 Hs hassium –	109 Mt meitnerium –	110 Ds darmstadtium –	111 Rg roentgenium –	112 Cn copernicium –		114 Fl flerovium –		116 Lv livermorium –		

lanthanoids	57 La lanthanum 139	58 Ce cerium 140	59 Pr praseodymium 141	60 Nd neodymium 144	61 Pm promethium –	62 Sm samarium 150	63 Eu europium 152	64 Gd gadolinium 157	65 Tb terbium 159	66 Dy dysprosium 163	67 Ho holmium 165	68 Er erbium 167	69 Tm thulium 169	70 Yb ytterbium 173	71 Lu lutetium 175
actinoids	89 Ac actinium –	90 Th thorium 232	91 Pa protactinium 231	92 U uranium 238	93 Np neptunium –	94 Pu plutonium –	95 Am americium –	96 Cm curium –	97 Bk berkelium –	98 Cf californium –	99 Es einsteinium –	100 Fm fermium –	101 Md mendelevium –	102 No nobelium –	103 Lr lawrencium –

The volume of one mole of any gas is 24 dm^3 at room temperature and pressure (r.t.p.).

© UCLES 2020