Cambridge Assessment International Education

# Cambridge IGCSE™

**CHEMISTRY** **0620/12**

Paper 1 Multiple Choice (Core) **February/March 2022**

**45 minutes**

You must answer on the multiple choice answer sheet.

You will need: Multiple choice answer sheet
Soft clean eraser
Soft pencil (type B or HB is recommended)

**INSTRUCTIONS**

- There are **forty** questions on this paper. Answer **all** questions.
- For each question there are four possible answers **A**, **B**, **C** and **D**. Choose the **one** you consider correct and record your choice in soft pencil on the multiple choice answer sheet.
- Follow the instructions on the multiple choice answer sheet.
- Write in soft pencil.
- Write your name, centre number and candidate number on the multiple choice answer sheet in the spaces provided unless this has been done for you.
- Do **not** use correction fluid.
- Do **not** write on any bar codes.
- You may use a calculator.

**INFORMATION**

- The total mark for this paper is 40.
- Each correct answer will score one mark.
- Any rough working should be done on this question paper.
- The Periodic Table is printed in the question paper.

This document has **16** pages. Any blank pages are indicated.

IB22 03_0620_12/RP
© UCLES 2022

**1** Which change of state is an exothermic process?

**A** condensation

**B** evaporation

**C** melting

**D** sublimation

**2** In which state does 1 $dm^3$ of methane contain the most particles?

**A** gas at 100 °C

**B** gas at room temperature

**C** liquid

**D** solid

**3**

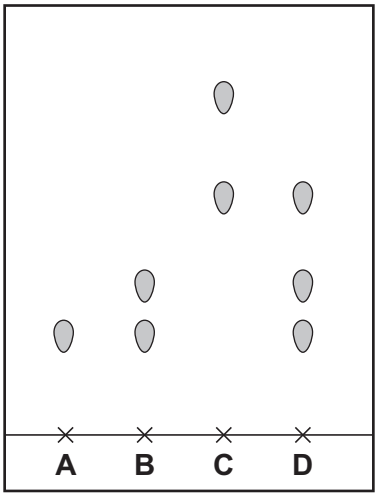

Which dye on the chromatogram is a pure substance?

**4** Which piece of apparatus is used to measure exactly 5.00 $cm^3$ of a liquid?

**A** 5 $cm^3$ beaker

**B** 10 $cm^3$ measuring cylinder

**C** 25 $cm^3$ pipette

**D** 50 $cm^3$ burette

© UCLES 2022

**5** Fermentation of sugar produces a mixture of ethanol solution and solid yeast.

How is the solid yeast removed from the mixture?

**A** crystallisation

**B** distillation

**C** filtration

**D** fractional distillation

**6** Matter exists as elements, compounds and mixtures.

Which row identifies an element, a compound and a mixture?

| | element | compound | mixture |
|---|---|---|---|
| **A** | calcium | potassium carbonate | sodium chloride |
| **B** | brass | sodium chloride | air |
| **C** | calcium | sodium chloride | brass |
| **D** | sodium chloride | water | potassium carbonate |

**7** Which pair of statements about diamond and graphite is correct?

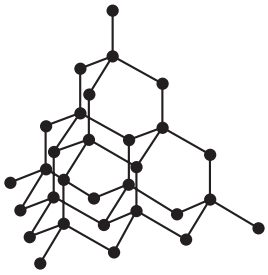

diamond

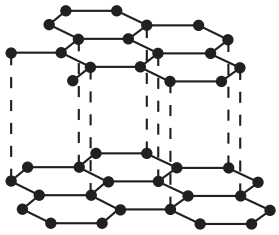

graphite

**A** Diamond and graphite are both pure carbon. They are both macromolecules.

**B** Diamond and graphite can both be used as electrodes. Graphite is also used as a lubricant.

**C** Diamond has covalent bonds. Graphite has ionic bonds.

**D** Diamond is hard with a high melting point. Graphite is soft with a low melting point.

**8** An isotope of chromium is represented by $^{52}_{24}Cr$.

Which statement about an atom of this isotope of chromium is correct?

**A** It contains 24 electrons.

**B** It contains 24 neutrons.

**C** It contains 28 protons.

**D** It contains 52 neutrons.

**9** Sodium is in Group I of the Periodic Table and chlorine is in Group VII.

Which row describes what happens when sodium bonds ionically with chlorine?

| | sodium atoms | ion formed | chlorine atoms | ion formed |
|---|---|---|---|---|
| **A** | gain an electron | $Na^-$ | lose an electron | $Cl^+$ |
| **B** | gain an electron | $Na^+$ | lose an electron | $Cl^-$ |
| **C** | lose an electron | $Na^-$ | gain an electron | $Cl^+$ |
| **D** | lose an electron | $Na^+$ | gain an electron | $Cl^-$ |

**10** Caesium fluoride is an ionic compound.

Which statements about caesium fluoride are correct?

1 It conducts electricity when solid.

2 It has a high melting point.

3 It is soluble in water.

4 It is highly volatile.

**A** 1 and 2 **B** 1 and 4 **C** 2 and 3 **D** 3 and 4

**11**

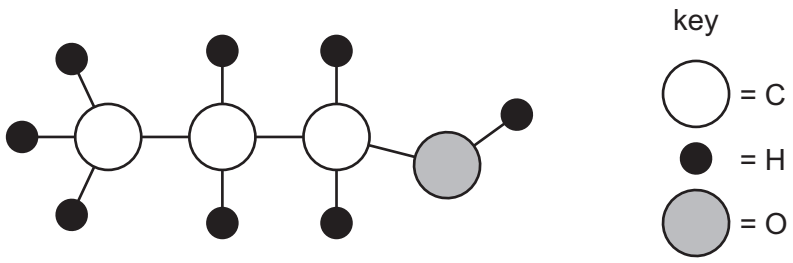

The structure of a molecule of a compound is shown.

What is the formula of this compound?

**A** $C_3H_7O$ **B** $C_3H_8O$ **C** $C_8H_3O$ **D** $C_8HO_3$

**12** Calcium carbonate, $CaCO_3$, reacts with dilute hydrochloric acid to produce carbon dioxide.

The equation for the reaction is shown. The relative formula mass of calcium carbonate is 100.

$$CaCO_3 + 2HCl \rightarrow CaCl_2 + H_2O + CO_2$$

10 g of calcium carbonate is reacted with an excess of dilute hydrochloric acid.

Which mass of carbon dioxide is produced?

**A** 2.2 g **B** 2.8 g **C** 4.4 g **D** 44 g

**13** Molten sodium chloride and concentrated aqueous sodium chloride are electrolysed using platinum electrodes.

What are the products at the negative electrode (cathode) in each electrolysis?

| | molten sodium chloride | concentrated aqueous sodium chloride |
|---|---|---|
| **A** | hydrogen | hydrogen |
| **B** | hydrogen | sodium |
| **C** | sodium | hydrogen |
| **D** | sodium | sodium |

**14** An object is electroplated with silver using an aqueous silver salt as the electrolyte.

Which row is correct?

| | the object to be electroplated is the | the other electrode is made from |
|---|---|---|
| **A** | anode | carbon |
| **B** | anode | silver |
| **C** | cathode | carbon |
| **D** | cathode | silver |

**15** Which row describes the changes that occur in an endothermic reaction?

| | energy change | temperature |
|---|---|---|
| **A** | energy given out to the surroundings | decreases |
| **B** | energy given out to the surroundings | increases |
| **C** | energy taken in from the surroundings | decreases |
| **D** | energy taken in from the surroundings | increases |

**16** Which statement about fuels is correct?

**A** Heat energy is only produced by burning fuels.

**B** Hydrogen is used as a fuel although it is difficult to store.

**C** Methane is a good fuel because it produces only water when burned.

**D** Uranium is burned in air to produce energy.

**17** A sequence of changes involving sulfur is shown.

$$\underset{\text{solid}}{S} \xrightarrow{\text{change 1}} \underset{\text{liquid}}{S} \xrightarrow{\text{change 2}} \underset{\text{gas}}{SO_2}$$

Which row describes the changes?

| | change 1 | change 2 |
|---|---|---|
| **A** | chemical | chemical |
| **B** | chemical | physical |
| **C** | physical | chemical |
| **D** | physical | physical |

**18** Magnesium is added to dilute hydrochloric acid.

$25\,cm^3$ of gas is given off in the first 30 s of the reaction.

The experiment is repeated at a lower temperature. All other reaction conditions are the same.

Which volume of gas is produced in the first 30 s of this reaction?

**A** $15\,cm^3$ **B** $25\,cm^3$ **C** $30\,cm^3$ **D** $50\,cm^3$

**19** The equation for the reaction between magnesium and copper(II) oxide is shown.

$$Mg + CuO \rightarrow MgO + Cu$$

Which substance is oxidised?

**A** Cu **B** CuO **C** Mg **D** MgO

**20** Methyl orange is added to dilute hydrochloric acid and to aqueous sodium hydroxide.

What is the colour of the methyl orange in each solution?

| | colour in dilute hydrochloric acid | colour in aqueous sodium hydroxide |
|---|---|---|
| **A** | orange | red |
| **B** | red | yellow |
| **C** | red | orange |
| **D** | yellow | red |

**21** Compound X is dissolved in water and two separate samples of the solution are tested.

The results of the tests are shown.

| test | observation |
|---|---|
| add aqueous sodium hydroxide | a white precipitate forms which is insoluble in excess |
| acidify with dilute nitric acid and add aqueous silver nitrate | a yellow precipitate forms |

What is compound X?

**A** calcium chloride

**B** calcium iodide

**C** zinc chloride

**D** zinc iodide

**22** Which statement about the Periodic Table is correct?

**A** Elements with the highest atomic number in each period are metallic.

**B** Elements with the lowest group numbers are non-metals.

**C** Elements with similar chemical properties are placed in groups.

**D** Elements with similar physical properties are placed in periods.

**23**

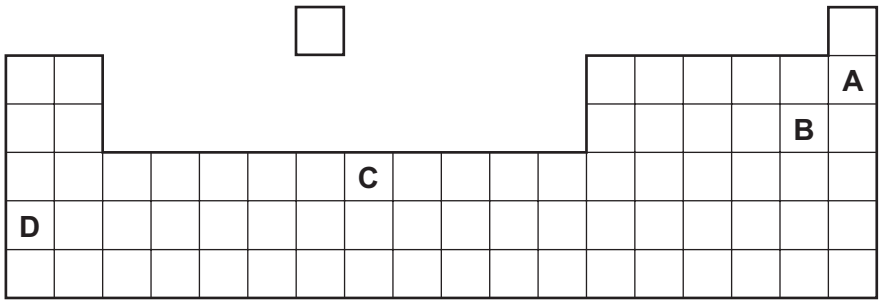

Part of the Periodic Table is shown.

Which element is a soft solid that reacts violently with cold water?

**24** Three properties of element X are listed.

- It contains atoms with a full outer shell of electrons.
- It is monoatomic.
- It is unreactive.

In which part of the Periodic Table is the element placed?

**A** Group I

**B** Group VII

**C** Group VIII

**D** transition elements

**25** Some properties of the elements in Group VII of the Periodic Table are shown.

| element | melting point / °C | boiling point / °C | colour |
|---|---|---|---|
| F | –220 | –188 | pale yellow |
| C*l* | –101 | –35 | green |
| Br | –7 | 59 | brown |
| I | 114 | 184 | |
| At | 302 | 380 | |

Which statement is correct?

**A** Bromine is a brown solid at room temperature.

**B** Fluorine is a pale yellow gas at room temperature.

**C** Iodine is a brown liquid at room temperature.

**D** Astatine is a black liquid at room temperature.

**26** Which process is used to obtain the metal calcium from its ore?

**A** electrolysis

**B** oxidation with carbon

**C** reduction with carbon

**D** thermal decomposition

**27** Which row links the property of a metal to its use?

| | property | use |
|---|---|---|
| **A** | high density | aircraft bodies |
| **B** | high reactivity | food containers |
| **C** | good electrical conductor | cooking pans |
| **D** | ductile | electrical wiring |

**28** The table gives some properties of an element.

| | |
|---|---|
| melting point in °C | 3422 |
| appearance of the element | grey |
| appearance of the chloride of the element | dark blue |
| density in $g/cm^3$ | 19.2 |
| electrical conductivity when solid | good |

Which other property does this element have?

**A** acts as a catalyst

**B** brittle

**C** forms an acidic oxide

**D** highly reactive with water

**29** A metal reacts vigorously with cold water.

Which statement about the metal is correct?

**A** It is above hydrogen in the reactivity series.

**B** It is below magnesium in the reactivity series.

**C** Its oxide can be reduced with carbon.

**D** It does not react with dilute acids.

**30** Which row describes the colour changes when water is added to anhydrous cobalt(II) chloride and anhydrous copper(II) sulfate?

| | anhydrous cobalt(II) chloride | anhydrous copper(II) sulfate |
|---|---|---|
| **A** | blue to pink | white to blue |
| **B** | blue to white | blue to pink |
| **C** | pink to blue | blue to white |
| **D** | white to blue | pink to blue |

**31**

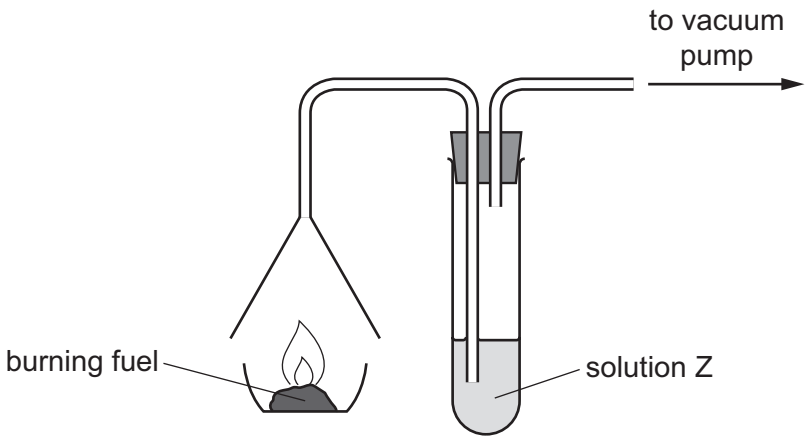

The gases produced by a burning fuel are passed through solution Z using the apparatus shown.

The fuel contains compounds of sulfur.

Which row identifies solution Z and the result obtained when the fuel contains compounds of sulfur?

| | solution Z | result |
|---|---|---|
| **A** | acidified potassium manganate(VII) | turns colourless |
| **B** | acidified potassium manganate(VII) | turns purple |
| **C** | litmus | bleached |
| **D** | litmus | turns blue |

**32** Which information about carbon dioxide and methane is correct?

| | | carbon dioxide | methane |
|---|---|---|---|
| **A** | formed when vegetation decomposes | ✓ | ✗ |
| **B** | greenhouse gas | ✓ | ✓ |
| **C** | present in unpolluted air | ✗ | ✗ |
| **D** | produced during respiration | ✗ | ✓ |

key
✓ = correct
✗ = not correct

**33** Which row identifies uses of sulfur?

| | use 1 | use 2 | use 3 |
|---|---|---|---|
| **A** | making ammonia | bleaching wood pulp | food preservative |
| **B** | making sulfuric acid | bleaching wood pulp | food preservative |
| **C** | making sulfuric acid | food preservative | as an NPK fertiliser |
| **D** | making ammonia | food preservative | as an NPK fertiliser |

**34** Which statements about lime are correct?

1 Lime is made by heating calcium carbonate (limestone).

2 Lime is used to desulfurise flue gases.

3 Lime is used to treat alkaline soil.

4 The chemical name for lime is calcium oxide.

**A** 1 and 3 **B** 1, 2 and 4 **C** 1 and 4 only **D** 2, 3 and 4

**35** Which structure is correctly named?

**A**

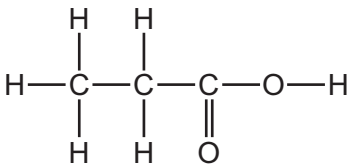

ethanoic acid

**B**

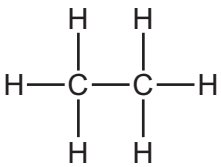

ethene

**C**

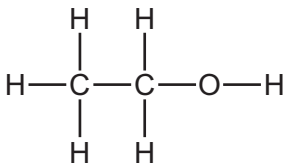

ethanol

**D**

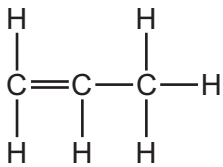

propane

**36** The fractional distillation of petroleum produces a series of fractions with different uses.

Which row identifies a use for a fraction?

| | fraction | use |
|---|---|---|
| **A** | bitumen | jet fuel |
| **B** | gas oil | cooking |
| **C** | kerosene | making roads |
| **D** | naphtha | making chemicals |

**37** Ethene and propene are both members of the same homologous series.

Which statements explain why ethene and propene have similar chemical properties?

1 They are both hydrocarbons.

2 They are both made by cracking.

3 They have the same functional group.

**A** 1 and 2 **B** 1 and 3 **C** 2 only **D** 3 only

**38** Which statement about ethane is correct?

**A** It decolourises bromine water.

**B** It burns in excess oxygen to form water and carbon dioxide.

**C** Its molecular formula is $C_2H_4$.

**D** Its atoms are joined together by ionic bonding.

**39** Which statements about ethanol are correct?

1 Ethanol is used as a solvent.

2 Ethanol can be made directly from ethane.

3 Ethanol is a covalent compound.

**A** 1 only **B** 1 and 2 **C** 1 and 3 **D** 2 and 3

© UCLES 2022

**40** Polymers are long-chain molecules made from small molecules linked together.

Four polymers or types of polymer are listed.

1 carbohydrates

2 nylon

3 proteins

4 *Terylene*

Which polymers or types of polymer are synthetic?

**A** 1 and 3 **B** 1 and 4 **C** 2 and 3 **D** 2 and 4

**BLANK PAGE**

**BLANK PAGE**

Permission to reproduce items where third-party owned material protected by copyright is included has been sought and cleared where possible. Every reasonable effort has been made by the publisher (UCLES) to trace copyright holders, but if any items requiring clearance have unwittingly been included, the publisher will be pleased to make amends at the earliest possible opportunity.

To avoid the issue of disclosure of answer-related information to candidates, all copyright acknowledgements are reproduced online in the Cambridge Assessment International Education Copyright Acknowledgements Booklet. This is produced for each series of examinations and is freely available to download at www.cambridgeinternational.org after the live examination series.

Cambridge Assessment International Education is part of Cambridge Assessment. Cambridge Assessment is the brand name of the University of Cambridge Local Examinations Syndicate (UCLES), which is a department of the University of Cambridge.

© UCLES 2022 

## The Periodic Table of Elements

**Key**

| atomic number |
|---|
| **atomic symbol** |
| name |
| relative atomic mass |

| Group | I | II | | | | | | | | | | | III | IV | V | VI | VII | VIII |
|---|---|---|---|---|---|---|---|---|---|---|---|---|---|---|---|---|---|---|
| | | | | | | | | 1<br>H<br>hydrogen<br>1 | | | | | | | | | | 2<br>He<br>helium<br>4 |
| | 3<br>Li<br>lithium<br>7 | 4<br>Be<br>beryllium<br>9 | | | | | | | | | | | 5<br>B<br>boron<br>11 | 6<br>C<br>carbon<br>12 | 7<br>N<br>nitrogen<br>14 | 8<br>O<br>oxygen<br>16 | 9<br>F<br>fluorine<br>19 | 10<br>Ne<br>neon<br>20 |
| | 11<br>Na<br>sodium<br>23 | 12<br>Mg<br>magnesium<br>24 | | | | | | | | | | | 13<br>Al<br>aluminium<br>27 | 14<br>Si<br>silicon<br>28 | 15<br>P<br>phosphorus<br>31 | 16<br>S<br>sulfur<br>32 | 17<br>Cl<br>chlorine<br>35.5 | 18<br>Ar<br>argon<br>40 |
| | 19<br>K<br>potassium<br>39 | 20<br>Ca<br>calcium<br>40 | 21<br>Sc<br>scandium<br>45 | 22<br>Ti<br>titanium<br>48 | 23<br>V<br>vanadium<br>51 | 24<br>Cr<br>chromium<br>52 | 25<br>Mn<br>manganese<br>55 | 26<br>Fe<br>iron<br>56 | 27<br>Co<br>cobalt<br>59 | 28<br>Ni<br>nickel<br>59 | 29<br>Cu<br>copper<br>64 | 30<br>Zn<br>zinc<br>65 | 31<br>Ga<br>gallium<br>70 | 32<br>Ge<br>germanium<br>73 | 33<br>As<br>arsenic<br>75 | 34<br>Se<br>selenium<br>79 | 35<br>Br<br>bromine<br>80 | 36<br>Kr<br>krypton<br>84 |
| | 37<br>Rb<br>rubidium<br>85 | 38<br>Sr<br>strontium<br>88 | 39<br>Y<br>yttrium<br>89 | 40<br>Zr<br>zirconium<br>91 | 41<br>Nb<br>niobium<br>93 | 42<br>Mo<br>molybdenum<br>96 | 43<br>Tc<br>technetium<br>– | 44<br>Ru<br>ruthenium<br>101 | 45<br>Rh<br>rhodium<br>103 | 46<br>Pd<br>palladium<br>106 | 47<br>Ag<br>silver<br>108 | 48<br>Cd<br>cadmium<br>112 | 49<br>In<br>indium<br>115 | 50<br>Sn<br>tin<br>119 | 51<br>Sb<br>antimony<br>122 | 52<br>Te<br>tellurium<br>128 | 53<br>I<br>iodine<br>127 | 54<br>Xe<br>xenon<br>131 |
| | 55<br>Cs<br>caesium<br>133 | 56<br>Ba<br>barium<br>137 | 57–71<br>lanthanoids | 72<br>Hf<br>hafnium<br>178 | 73<br>Ta<br>tantalum<br>181 | 74<br>W<br>tungsten<br>184 | 75<br>Re<br>rhenium<br>186 | 76<br>Os<br>osmium<br>190 | 77<br>Ir<br>iridium<br>192 | 78<br>Pt<br>platinum<br>195 | 79<br>Au<br>gold<br>197 | 80<br>Hg<br>mercury<br>201 | 81<br>Tl<br>thallium<br>204 | 82<br>Pb<br>lead<br>207 | 83<br>Bi<br>bismuth<br>209 | 84<br>Po<br>polonium<br>– | 85<br>At<br>astatine<br>– | 86<br>Rn<br>radon<br>– |
| | 87<br>Fr<br>francium<br>– | 88<br>Ra<br>radium<br>– | 89–103<br>actinoids | 104<br>Rf<br>rutherfordium<br>– | 105<br>Db<br>dubnium<br>– | 106<br>Sg<br>seaborgium<br>– | 107<br>Bh<br>bohrium<br>– | 108<br>Hs<br>hassium<br>– | 109<br>Mt<br>meitnerium<br>– | 110<br>Ds<br>darmstadtium<br>– | 111<br>Rg<br>roentgenium<br>– | 112<br>Cn<br>copernicium<br>– | | 114<br>Fl<br>flerovium<br>– | | 116<br>Lv<br>livermorium<br>– | | |

| | | | | | | | | | | | | | | | |
|---|---|---|---|---|---|---|---|---|---|---|---|---|---|---|---|
| lanthanoids | 57<br>La<br>lanthanum<br>139 | 58<br>Ce<br>cerium<br>140 | 59<br>Pr<br>praseodymium<br>141 | 60<br>Nd<br>neodymium<br>144 | 61<br>Pm<br>promethium<br>– | 62<br>Sm<br>samarium<br>150 | 63<br>Eu<br>europium<br>152 | 64<br>Gd<br>gadolinium<br>157 | 65<br>Tb<br>terbium<br>159 | 66<br>Dy<br>dysprosium<br>163 | 67<br>Ho<br>holmium<br>165 | 68<br>Er<br>erbium<br>167 | 69<br>Tm<br>thulium<br>169 | 70<br>Yb<br>ytterbium<br>173 | 71<br>Lu<br>lutetium<br>175 |
| actinoids | 89<br>Ac<br>actinium<br>– | 90<br>Th<br>thorium<br>232 | 91<br>Pa<br>protactinium<br>231 | 92<br>U<br>uranium<br>238 | 93<br>Np<br>neptunium<br>– | 94<br>Pu<br>plutonium<br>– | 95<br>Am<br>americium<br>– | 96<br>Cm<br>curium<br>– | 97<br>Bk<br>berkelium<br>– | 98<br>Cf<br>californium<br>– | 99<br>Es<br>einsteinium<br>– | 100<br>Fm<br>fermium<br>– | 101<br>Md<br>mendelevium<br>– | 102<br>No<br>nobelium<br>– | 103<br>Lr<br>lawrencium<br>– |

The volume of one mole of any gas is 24 $dm^3$ at room temperature and pressure (r.t.p.).

© UCLES 2022