Energy Transfer

Question Paper 1

Level	IGCSE
Subject	Chemistry (0620/0971)
Exam Board	Cambridge International Examinations (CIE)
Topic	Chemical energetics
Sub-Topic	-
Booklet	Question Paper 1

Time Allowed: **29 minutes**

Score: **/24**

Percentage: **/100**

Grade Boundaries:

9	8	7	6	5	4	3	2	1
>85%	75%	68%	60%	53%	48%	40%	33%	<25%

1 Substance X requires oxygen in order to produce energy.

It does **not** form carbon dioxide as a result of this energy production.

What is substance X?

A hydrogen

B natural gas

C petrol

D ^{235}U

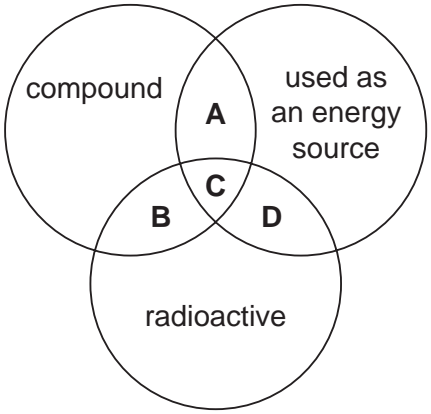

2 The diagram shows some properties that substances may have.

To which labelled part of the diagram does ^{235}U belong?

3 Three processes are listed.

burning methane in air

radioactive decay of ^{235}U

reacting hydrogen with oxygen.

Which statements about these processes are correct?

1 Hydrogen and methane are being used as fuels.

2 All the processes involve oxidation.

3 All the processes are used to produce energy.

A 1 and 2 only **B** 1 and 3 only **C** 2 and 3 only **D** 1, 2 and 3

4 Butane, ethanol and hydrogen are fuels.

Which substances produce **both** carbon dioxide and water when used as a fuel?

	butane	ethanol	hydrogen
A	✓	✓	✓
B	✓	✓	✗
C	✓	✗	✓
D	✗	✓	✗

5 Which substance does **not** produce carbon dioxide when it burns in oxygen?

A butane

B ethanol

C ethene

D hydrogen

6 Which fuel does **not** produce carbon dioxide when it burns?

A coal

B hydrogen

C methane

D petrol

7 Which substance could **not** be used as a fuel to heat water in a boiler?

A ethanol

B hydrogen

C methane

D oxygen

8 Which substance is not a fossil fuel?

A coal **B** kerosene **C** gasoline **D** wood

9 Which substance does **not** require oxygen in order to produce energy?

A coal

B hydrogen

C natural gas

D ^{235}U

10 Statement 1 Hydrogen is used as a fuel.

Statement 2 When hydrogen burns in the air to form water, heat energy is produced.

Which is correct?

A Both statements are correct and statement 2 explains statement 1.

B Both statements are correct but statement 2 does not explain statement 1.

C Statement 1 is correct but statement 2 is incorrect.

D Statement 2 is correct but statement 1 is incorrect.

11 A power station was designed to burn gaseous fuels only.

Which two substances could be used?

A carbon dioxide and hydrogen

B carbon dioxide and ^{235}U

C hydrogen and methane

D methane and ^{235}U

12 Which fuel does **not** produce air pollution when it burns?

A coal

B diesel oil

C hydrogen

D gasoline (petrol)

13 Power stations produce electrical energy from different fuels.

Which fuel causes least pollution to the atmosphere?

A coal

B fuel oil

C natural gas

D radioactive isotopes

14 Hydrogen can be used as a fuel.

Which properties of hydrogen would be advantages and which would be disadvantages?

1 Hydrogen is expensive to produce.

2 Hydrogen reacts exothermically with oxygen.

3 When hydrogen burns, a greenhouse gas is not formed.

	advantages	disadvantages
A	1	2 and 3
B	1 and 2	3
C	1 and 3	2
D	2 and 3	1

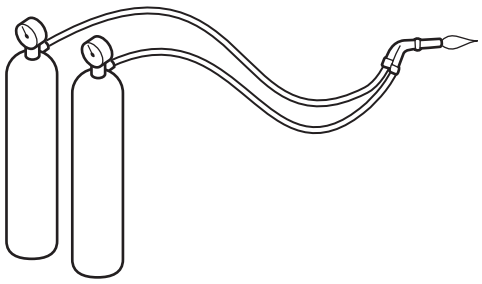

15 Metals are welded by using the heat produced by burning a gas in oxygen.

Which gas could **not** be used for this purpose?

A ethene

B hydrogen

C helium

D methane

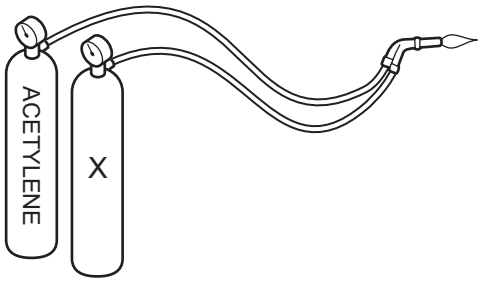

16 The diagram shows the flame produced from burning a hydrocarbon, acetylene, in a welding torch.

Which gas is X?

A hydrogen

B methane

C nitrogen

D oxygen

17 The elements hydrogen and uranium are used as fuels.

The compound ethanol is also used as a fuel.

Which fuels require oxygen in order to produce heat energy?

	hydrogen	uranium	ethanol
A	✓	✓	✓
B	✓	✓	✗
C	✓	✗	✓
D	✗	✓	✓

18 Which substance does **not** use oxygen to produce energy?

A coal

B hydrogen

C natural gas

D uranium

19 Which substance could **not** be used as a fuel to heat water in a boiler?

A ethanol

B hydrogen

C methane

D oxygen

20 Some properties of four fuels are shown in the table.

Which fuel is a gas at room temperature and makes two products when it burns in a plentiful supply of air?

	fuel	formula	melting point / °C	boiling point / °C
A	hydrogen	H_2	–259	–253
B	methane	CH_4	–182	–164
C	octane	C_8H_{18}	–57	126
D	wax	$C_{31}H_{64}$	60	400

21 Which statement about fuels is correct?

A Heat energy can only be produced by burning fuels.

B Hydrogen is used as a fuel although it is difficult to store.

C Methane is a good fuel because it produces only water when burned.

D Uranium is burned in air to produce energy.

22 Heat energy is produced when hydrocarbons burn in air.

Which equations represent this statement?

1 $C_2H_5OH + 3O_2 \rightarrow 2CO_2 + 3H_2O$

2 $C_2H_4 + 3O_2 \rightarrow 2CO_2 + 2H_2O$

3 $CH_4 + 2O_2 \rightarrow CO_2 + 2H_2O$

A 1, 2 and 3 **B** 1 and 2 only **C** 1 and 3 only **D** 2 and 3 only

23 Which fuel needs oxygen in order to produce heat energy and which type of reaction produces the energy?

	fuel	type of reaction
A	a radioactive isotope	endothermic
B	a radioactive isotope	exothermic
C	hydrogen	endothermic
D	hydrogen	exothermic

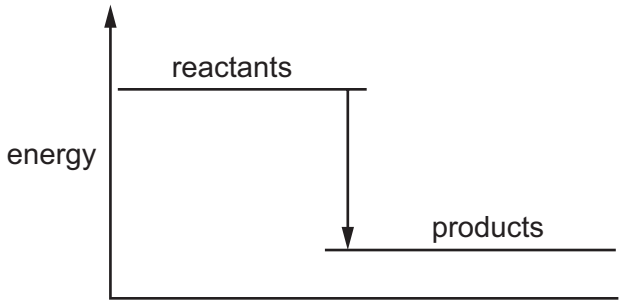

24 A diagram for the energy change during an exothermic reaction is shown.

For which reactions would this be an appropriate diagram?

1 $CH_4 + 2O_2 \rightarrow CO_2 + 2H_2O$

2 $2H_2 + O_2 \rightarrow 2H_2O$

3 $C + O_2 \rightarrow CO_2$

A none of them

B 1 and 2 only

C 2 and 3 only

D all of them