Transition elements

Question Paper 1

Level	IGCSE
Subject	Chemistry (0620/0971)
Exam Board	Cambridge International Examinations (CIE)
Topic	The Periodic Table
Sub-Topic	Transition elements
Booklet	Question Paper 1

Time Allowed: **30 minutes**

Score: **/25**

Percentage: **/100**

Grade Boundaries:

9	8	7	6	5	4	3	2	1
>85%	75%	68%	60%	53%	48%	40%	33%	<25%

1. The table gives information about four elements.

   Which element is a transition metal?

	colour of element	electrical conductivity of element	colour of oxide
A	black	high	colourless
B	colourless	low	white
C	grey	high	red
D	yellow	low	colourless

2. The sulfate of element F is green.

   Which other properties is element F likely to have?

	density	melting point
A	high	high
B	high	low
C	low	high
D	low	low

3. Which compound is likely to be coloured?

   A $KMnO_4$ **B** KNO_3 **C** K_2CO_3 **D** K_2SO_4

4.

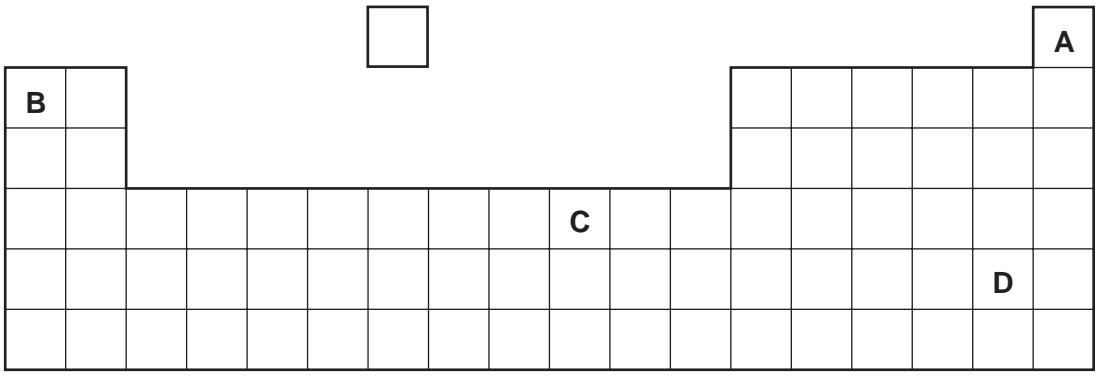

An element melts at 1455 °C, has a density of 8.90 g / cm^3 and forms a green chloride.

Where in the Periodic Table is this element found?

5. An element has the following properties.

- It forms coloured compounds.
- It acts as a catalyst.
- It melts at 1539 °C.

In which part of the Periodic Table is the element found?

A Group I

B Group IV

C Group VII

D transition elements

6. The table gives information about four elements.

Which element is a transition metal?

	colour of element	electrical conductivity of element	colour of oxide
A	black	high	colourless
B	colourless	low	white
C	grey	high	red
D	yellow	low	colourless

7. Which properties of the element titanium, Ti, can be predicted from its position in the Periodic Table?

	can be used as a catalyst	conducts electricity when solid	has low density	forms coloured compounds
A	✓	✓	✗	✓
B	✓	✓	✓	✗
C	✓	✗	✓	✓
D	✗	✓	✓	✓

8.

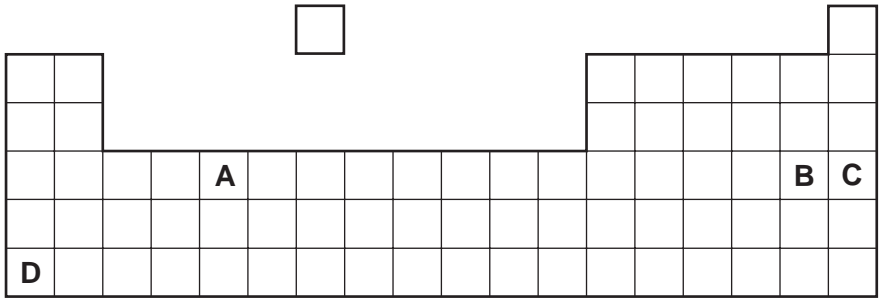

An element has a melting point of 1084 °C and a density of 8.93 g / cm^3. It's oxide can be used as a catalyst.

In which position in the Periodic Table is the element found?

9.

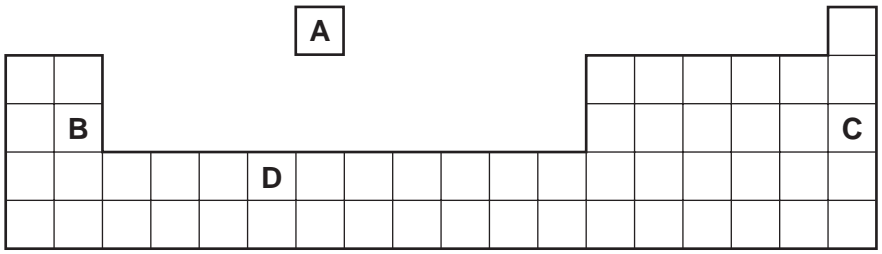

The positions of four elements are shown on the outline of the Periodic Table.

Which element forms a coloured oxide?

10. Which element is a transition metal?

	colour of chloride	melting point of element / °C
A	white	113
B	white	1495
C	yellow	113
D	yellow	1495

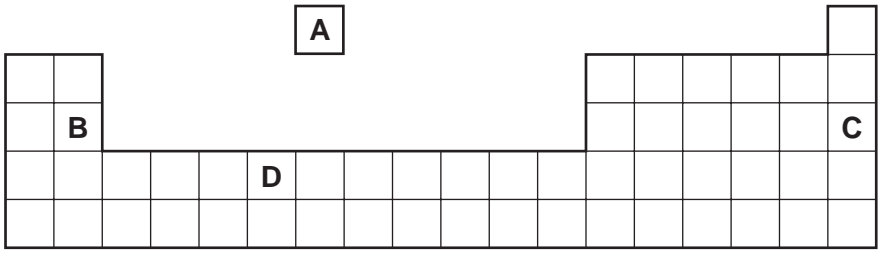

11 The positions of four elements are shown on the outline of the Periodic Table.

Which element forms a coloured oxide?

12. An element X has the two properties listed.

    1 It acts as a catalyst.

    2 It forms colourless ions.

    Which of these properties suggest that X is a transition element?

	property 1	property 2
A	✓	✓
B	✓	✗
C	✗	✓
D	✗	✗

13. Which properties of the element titanium, Ti, can be predicted from its position in the Periodic Table?

	can be used as a catalyst	conducts electricity when solid	has low density	forms coloured compounds
A	✓	✓	✓	✗
B	✓	✓	✗	✓
C	✓	✗	✓	✓
D	✗	✓	✓	✓

14. Which is **not** a characteristic property of transition metals?

    A act as catalysts

    B form coloured compounds

    C high melting point

    D low density

15. Which of the following could be a transition element?

	melting point in °C	density in g / cm^3	colour	electrical conductor
A	114	4.9	purple	no
B	659	2.7	grey	yes
C	1677	4.5	grey	yes
D	3727	2.3	black	yes

16. The table gives information about four elements, P, Q, R and S.

	melting point in °C	electrical conductivity of element when solid	density in g / cm^3	colour of iodide of element
P	98	good	0.97	white
Q	–39	good	13.53	red
R	1410	poor	2.33	colourless
S	1535	good	7.87	green

Which elements could be transition elements?

A P, Q and S **B** Q and S only **C** R and S only **D** S only

17.. Osmium is a transition element.

Which row gives the expected properties of osmium?

	melting point	density	compounds formed
A	high	high	coloured
B	high	high	white
C	high	low	white
D	low	high	coloured

18 Which row describes the properties of a typical transition element?

	melting point	forms coloured compounds	can act as a catalyst
A	high	no	no
B	high	yes	yes
C	low	no	yes
D	low	yes	no

19 Which properties do the elements chromium, iron and vanadium have in common?

1 They all conduct electricity.

2 They, or their compounds, can act as catalysts.

3 They all form coloured compounds.

A 1, 2 ,and 3 **B** 1 and 2 only **C** 1 and 3 only **D** 2 and 3 only

20 Some properties of element X are shown.

melting point in °C	98
boiling point in °C	883
reaction with cold water	gives off H_2 gas
reaction when heated with oxygen	burns to give a white solid

In which part of the Periodic Table is X found?

A Group I

B Group VII

C Group VIII

D transition elements

21 Which properties do the elements chromium, iron and vanadium have in common?

1 They all conduct electricity.

2 They, or their compounds, can act as catalysts.

3 They all form coloured compounds.

A 1, 2 and 3 **B** 1 and 2 only **C** 1 and 3 only **D** 2 and 3 only

22 Metal X is added to a colourless aqueous solution of the sulfate of metal Y.

A coloured solution is formed and metal Y is deposited at the bottom of the beaker.

Which row describes elements X and Y and their relative reactivity?

	type of element	relative reactivity
A	X is a transition element	X is more reactive than Y
B	X is a transition element	Y is more reactive than X
C	Y is a transition element	X is more reactive than Y
D	Y is a transition element	Y is more reactive than X

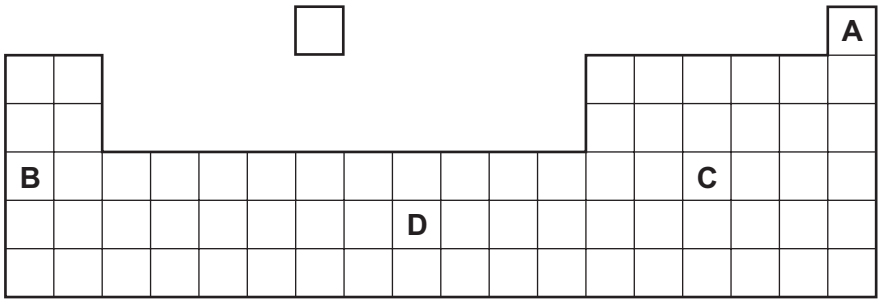

23 Part of the Periodic Table is shown.

Which element is used as a catalyst?

24 The table shows the symbols of three metals with names that begin with the letter C.

Which row correctly shows the melting point of the metals?

	Co	Cr	Cs
A	high	high	high
B	high	high	low
C	low	low	high
D	low	low	low

25 The table compares the properties of Group I elements with those of transition elements.

Which entry in the table is correct?

	property	Group I elements	transition elements
A	catalytic activity	low	high
B	density	high	low
C	electrical conductivity	low	low
D	melting point	high	low