www.PapaCambridge.com

1

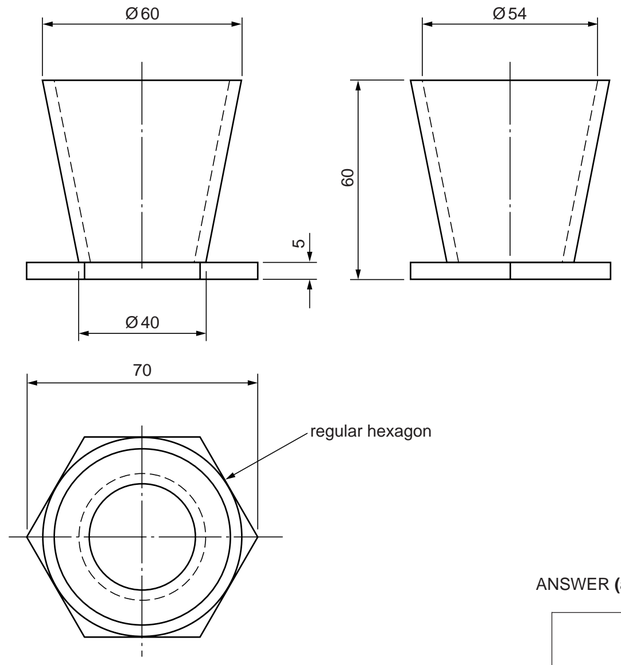

Orthographic views of a mug are given to the right. The mug is made from transparent material.

(a) In the box provided, draw the symbol for the angle of projection used for the orthographic drawing. [3]

(b) Draw a full size **isometric** view of the mug. [21]

(c) Use pencil shading to show that the mug is made from transparent material. [6]

ANSWER **(a)** HERE

ANSWER **(b)** AND **(c)** HERE

2

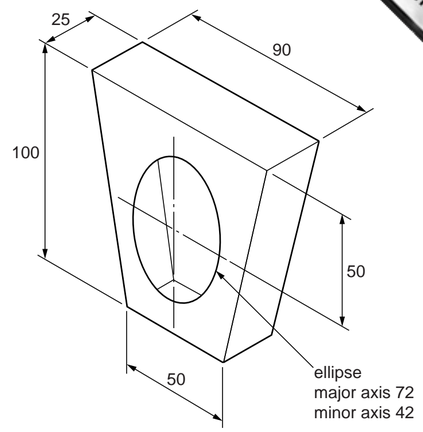

A thin card package for handkerchiefs is shown in the pictorial view. There is an elliptical hole in the front of the package.
The package opens at the top.

Draw a full size, one-piece development of the package. Your drawing **must** include all gluing and other flaps and an accurate construction of the elliptical hole. [30]

International General Certificate of Secondary Education
CAMBRIDGE INTERNATIONAL EXAMINATIONS

DESIGN AND TECHNOLOGY **0445/02**
DESIGN AND COMMUNICATION **0446/02**
PAPER 2 Communication

OCTOBER/NOVEMBER SESSION 2003
1 hour

© CIE 2003
SPA (AT/TC) S38142/2

TIME 1 hour

Print your surname, other names, Centre number and candidate number in the spaces provided.

Answer any **two** questions.

Draw your answers in the spaces provided on the question paper.

All dimensions are in millimetres.

Candidate's Surname.....

Other Names.....

Centre Number.....

Candidate's Number.....

For Examiner's use

[Turn over

www.PapaCambridge.com

3

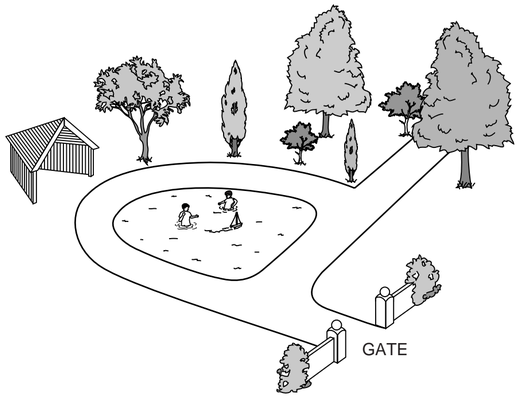

Fig. 3(a)

A children's paddling pond with a triangular shelter is to be built in the corner of a public park as shown in Fig. 3(a).

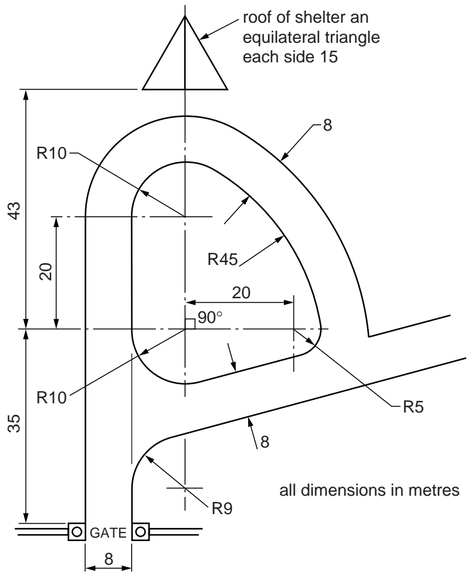

Fig. 3(b)

A plan view of the area is given in Fig. 3(b).

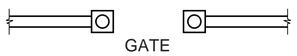

In the space below, use instruments to construct the plan view to a scale of 1:500.
The gate has been drawn for you. [30]

4

A notice board is needed for a sports park, directing people to areas for swimming, tennis and sailing.

As the notice board is to be read by people who speak a number of different languages, a symbol is needed to represent **each** activity.

The symbols must be:
- simple;
- easy to see from a distance;
- painted in black on a white background.

In the spaces indicated:

(a) sketch freehand **two** ideas for each symbol;

(b)

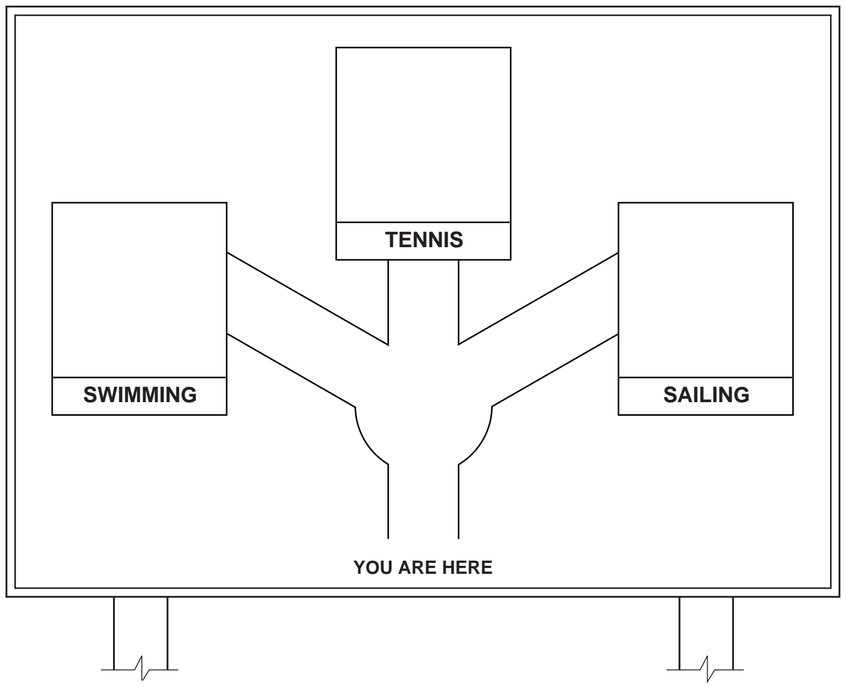

select your best ideas and then draw your chosen symbols in the appropriate squares on the view of the notice board below. [15]

ANSWER **(a)** HERE

ANSWER **(b)** HERE