www.PapaCambridge.com

Specimen for 2007

International General Certificate of Secondary Education

MARK SCHEME
MAXIMUM MARK: 75
SYLLABUS/COMPONENT: 0445/02 DESIGN AND TECHNOLOGY Communication

www.PapaCambridge.com

A1.		Hexagonal hole 30 side		
		Diamond hole 50 x 60		
		Equilateral triangle hole 50 side		
		Semi-circular hole Ø60	2	
		Rectangular hole 50 x 40	1	
A2.		Accuracy and proportion of:		
		K	1	
		I	1	
		N	1	
		G	1	
		Height	1	
		Spacing	1	**6**
A3	**(i)**	Width	1	
		Overall Height	1	
		Height to top of shoulder	1	
		30 x 5 recess	1	
		R15 curve	1	
		Thickness on curve	1	**6**
	(ii)	Thick line applied:		
		All outside edges (Pr 1-2)	2	
		Top edge of 30 x 5 recess	1	
		Back shoulder	1	**4**
				25
B4	**(a)**	Wheel:		
		width	1	
		height	1	
		angle	1	
		ends	1	
		position	1	**5**
	(b)	semi-octagon:		
		length of side 48 / 50 +/- 2mm	1	
		construction 1 + 1	2	
		accuracy of semi-octagon	2	**5**
	(c)	semi-ellipse :		
		correct orientation	1	
		suitable construction 1 + 1	2	
		accuracy of construction	1	
		outline (constructed)	1	**5**
	(d)	Two inner arcs:		
		joins to semi-circle	1	
		construction 1 + 1	2	
		R55	1	
		accurate line (even if not constructed)	1	**5**

www.PapaCambridge.com

	(e)	construction evident		
		overall height of rectangle		
		triangle added		
		circle touching sides	1	
				25
B5	(a)	**EV**		
		1st angle projection	1	
		in line from plan	1	
		overall height	1	
		angle of top	1	
		position of slot	1	
		size of slot	1	**6**
		PLAN		
		pentagon correct size	1	
		orientation	1	
		accuracy (Pr 1-2)	2	**4**
	(b)	**Development Top:**		
		T/L of top taken from EV	1	
		projection	1	
		width	1	
		accuracy (Pr 1-2)	2	**5**
		Development sides:		
		two long sides (2 x 1)	2	
		two short sides (2 x 1)	2	
		slot position	1	
		slot size	1	**6**
	(c)	**sketch of support**		
		looks like a pentagon	1	
		satisfies brief	1	
		has fold down flaps	1	
		quality of sketch (0 - 1)	1	**4**
				25

BLANK PAGE

www.PapaCambridge.com

The following worked answers represent a typical candidate answer giving the style of response expected to gain full marks and not necessarily a 100% perfect answer.

www.PapaCambridge.com

Section A

Answer **all** questions in this section.

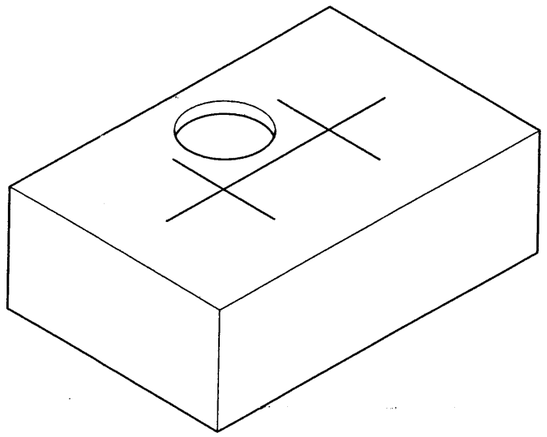

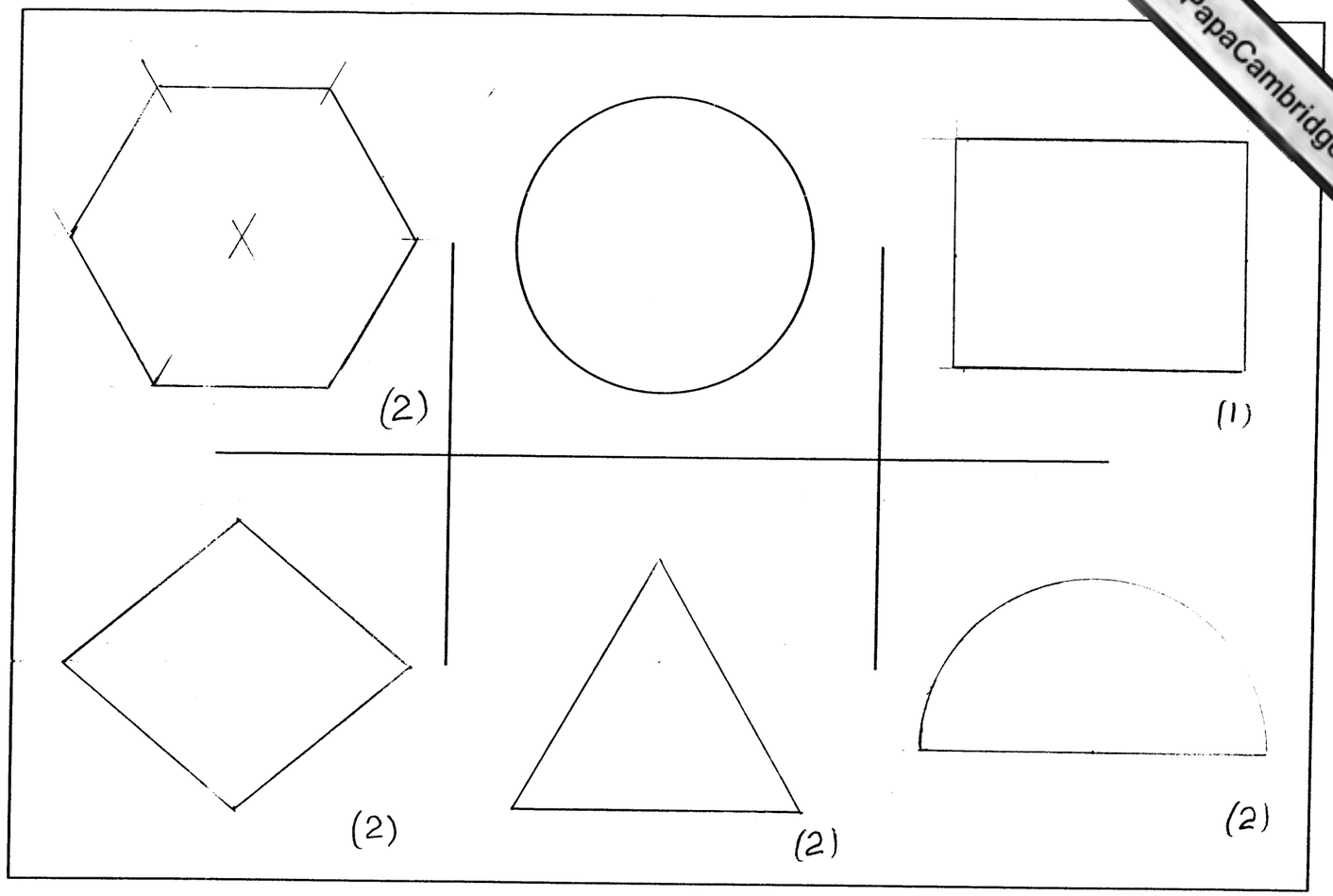

A1 A child's shape sorter box is shown below with **one** of the six shape holes drawn in position.

The full-size plan view of the shape sorter box, with one shape completed, is drawn to the right.

Complete the full-size plan view of the shape sorter box by drawing in the spaces provided:

- a regular **hexagon** side 30;
- a **diamond** 50 x 60 diagonals;
- a **rectangle** hole 50 x 40;
- a **semi-circle** Ø60;
- an equilateral **triangle** side 50. [9]

Plan View of shape sorter box

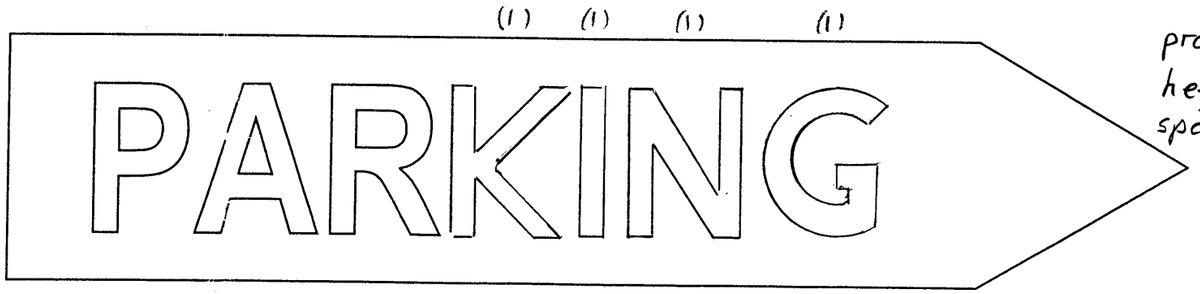

A2 An incomplete road sign for PARKING is drawn to the right.

Complete the road sign by adding the **four** remaining letters. All the letters must be the same height and style as those given. [6]

proportion of:
height (1)
spacing (1)

For Examiner's use

© UCLES 2005

Centre Number .....

.....

www.PapaCambridge.com

support post

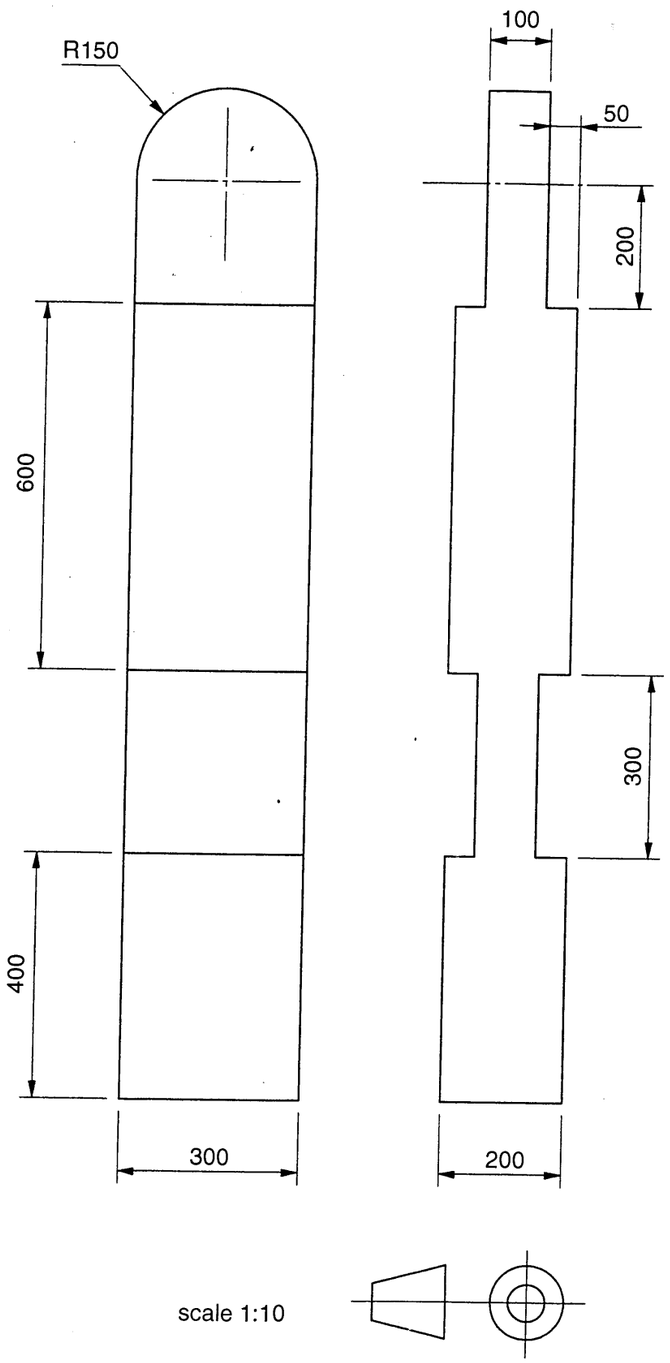

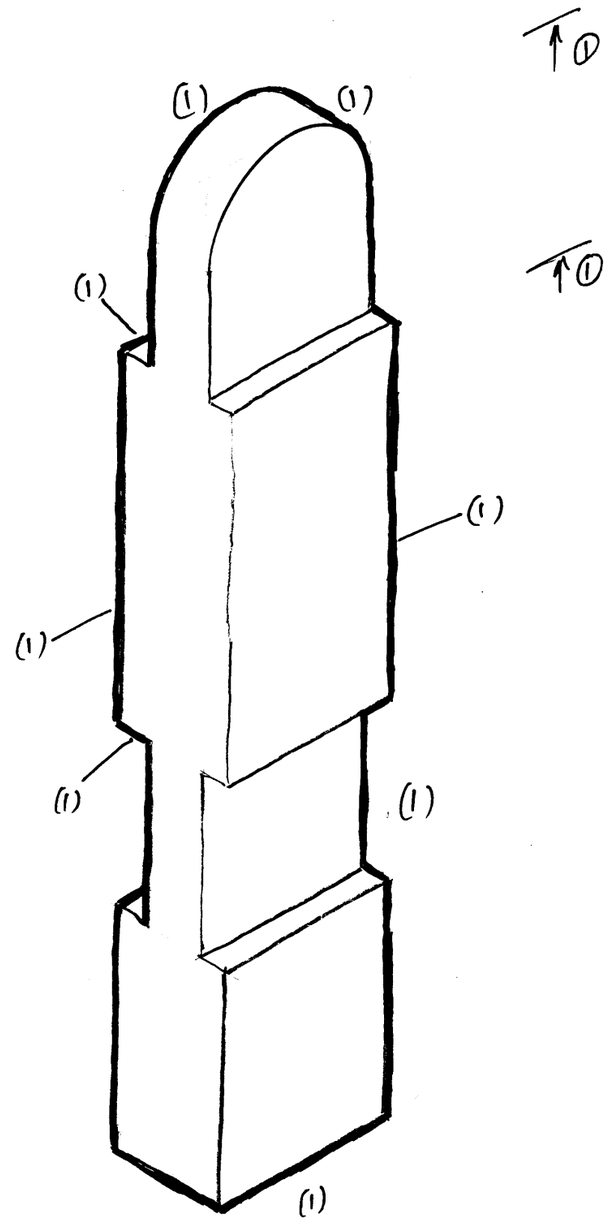

A3 A support post for a temporary barrier is drawn to a scale of 1:10 in the orthographic views given to the left.

In the space given to the right:

(a) Sketch freehand, an isometric view of the support post. The sketch should be to the same scale and all sizes should be taken from the given orthographic views. [6]

(b) Apply the thick and thin line technique to enhance your isometric sketch. [4]

Isometric sketch

www.PapaCambridge.com

Section B

Answer **either** question **B4 or** question **B5**.

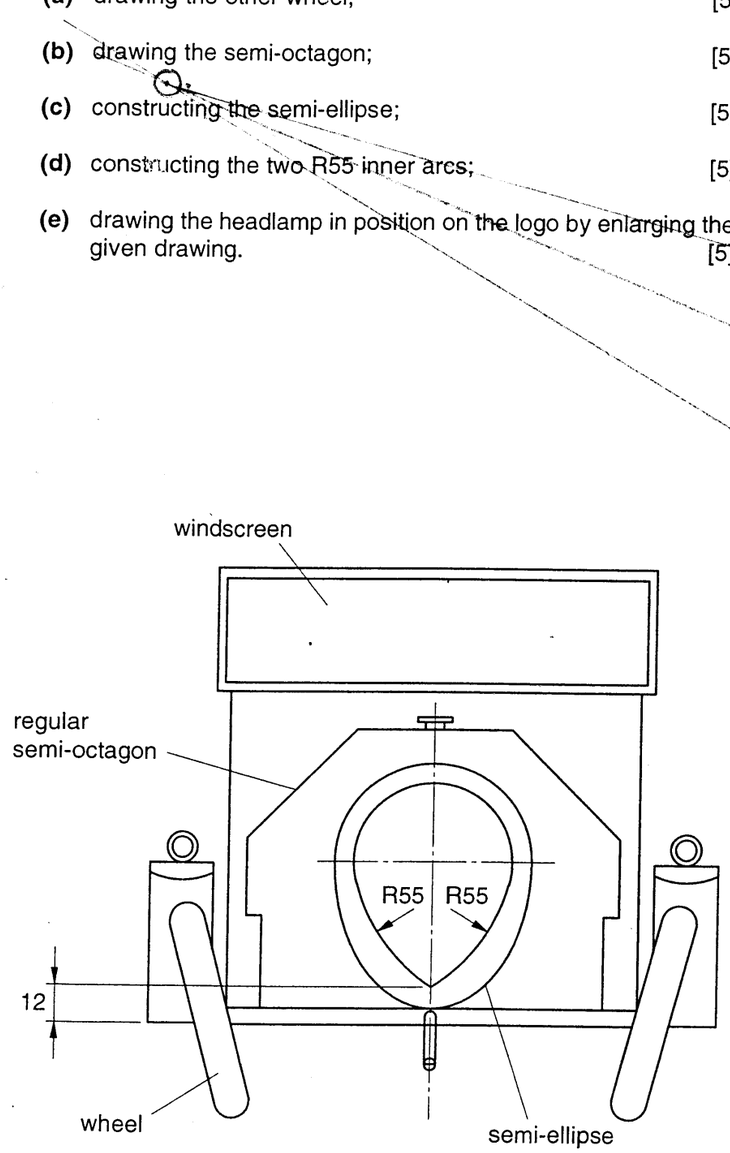

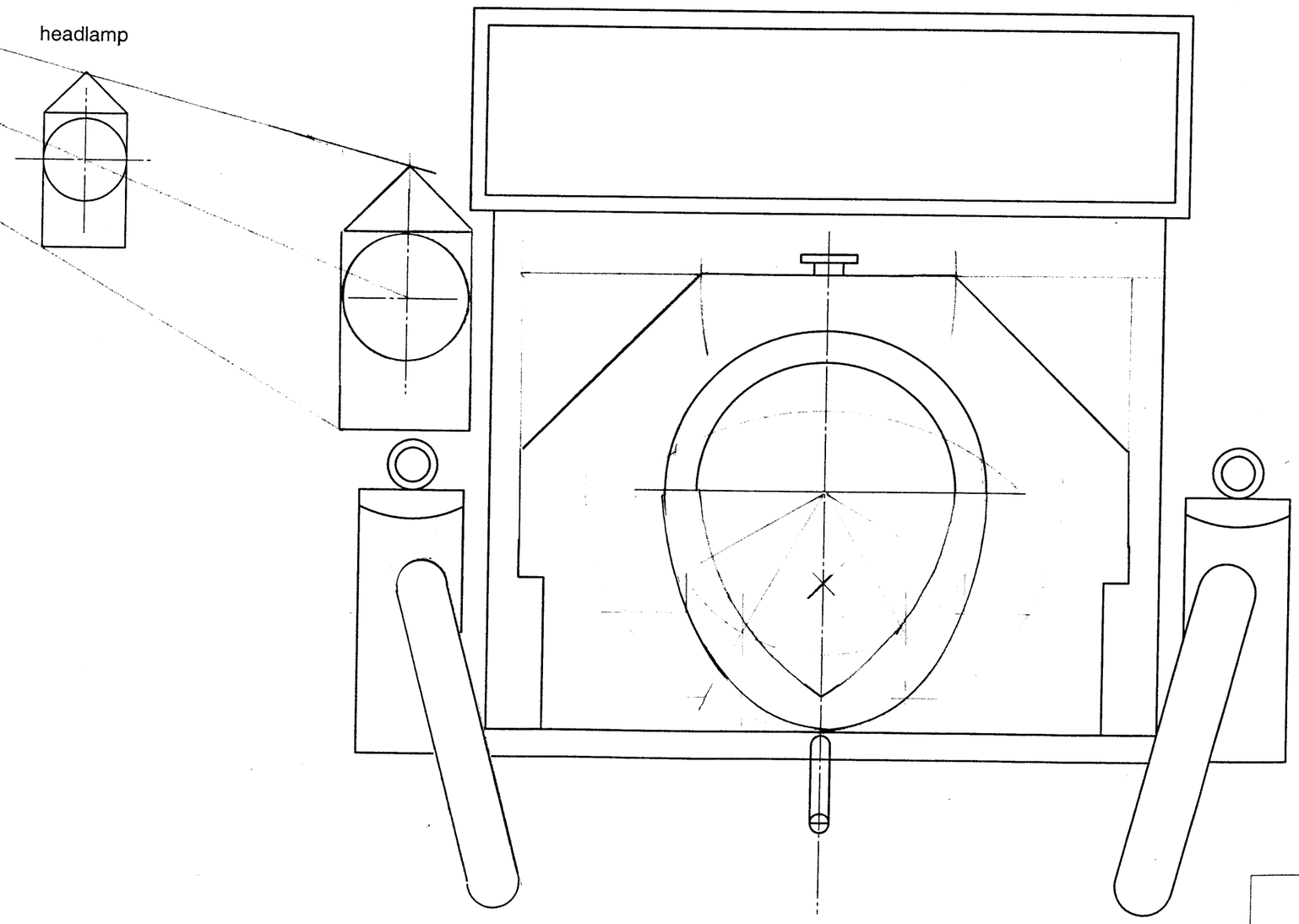

B4 A National car museum uses an illustration of an old car as its logo, as shown in the sketch below.

Complete the full-size drawing of the logo by:

(a) drawing the other wheel; [5]

(b) drawing the semi-octagon; [5]

(c) constructing the semi-ellipse; [5]

(d) constructing the two R55 inner arcs; [5]

(e) drawing the headlamp in position on the logo by enlarging the given drawing. [5]

© UCLES 2005

www.PapaCambridge.com

Answer **either** question **B4 or** question **B5**.

B5 The sketch below shows a thin card packaging for a cosmetic product. The packaging has a window so that customers can see the product.

In the spaces indicated:

(a) draw to a scale of 1:2 in first angle orthographic projection, the view **EV** and the **PLAN** of the dispenser. [10]

(b) construct, to the same scale, a one-piece development of the packaging. Do not draw the base or any gluing or other flaps.
Ignore the thickness of the card. [11]

(c) sketch a simple support, also made from thin card, which will be inserted in the packaging so that the base of the cosmetic product will be level with the edge **T**. [4]

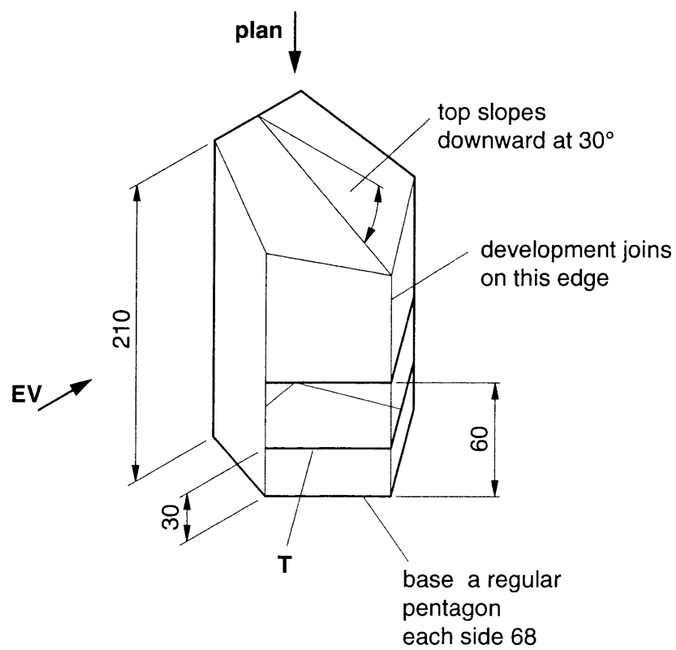

Answer part (a) here

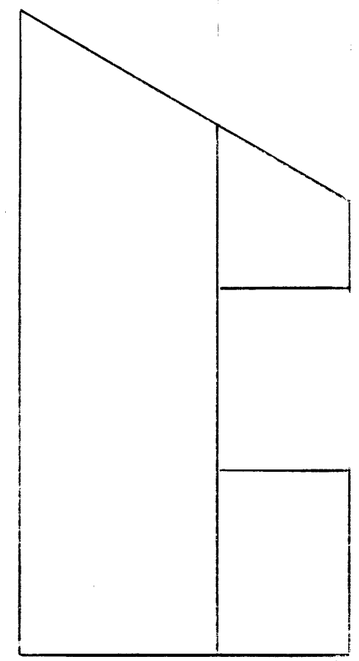

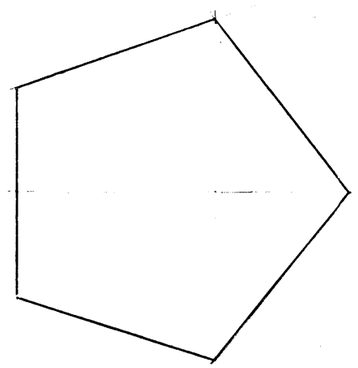

Answer part (b) here

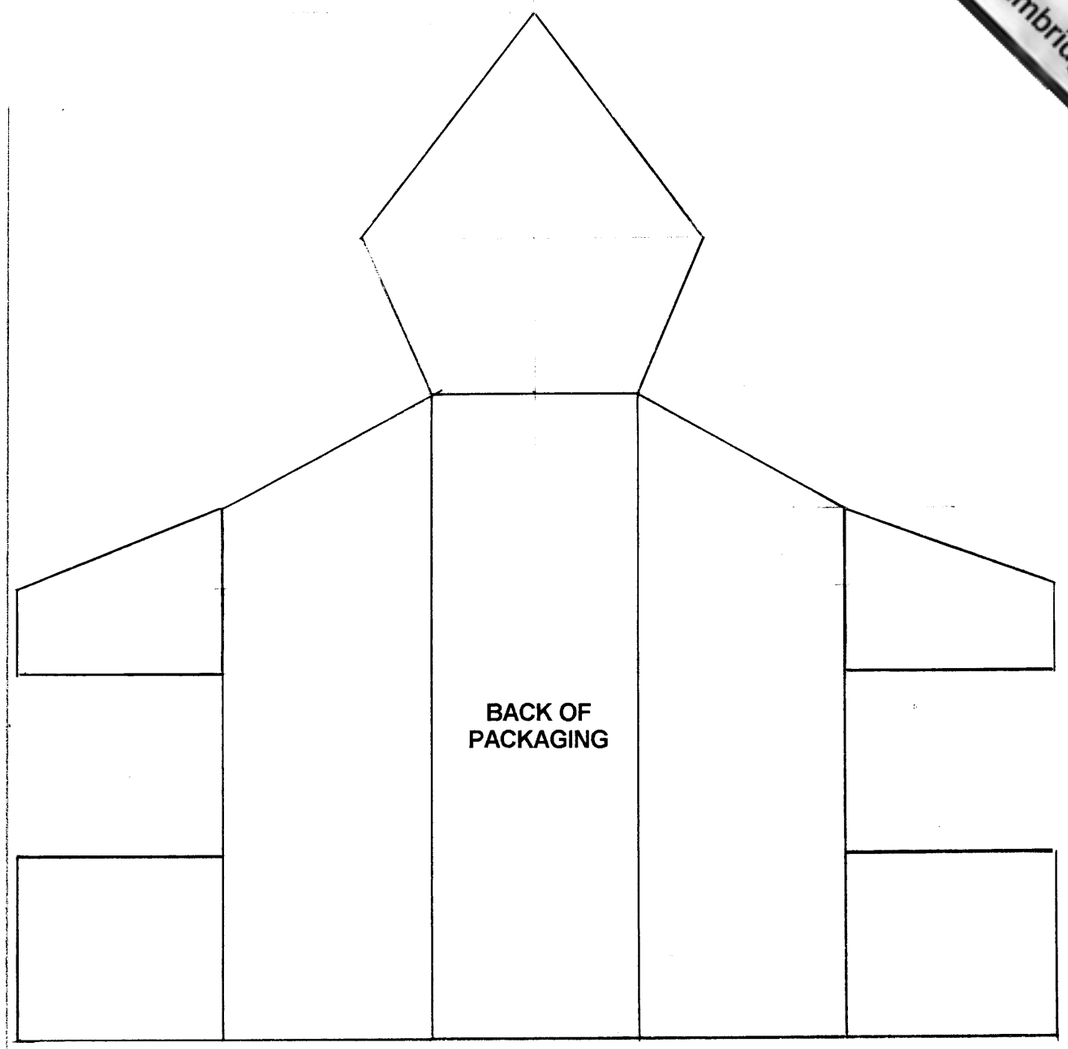

Answer part (c) here

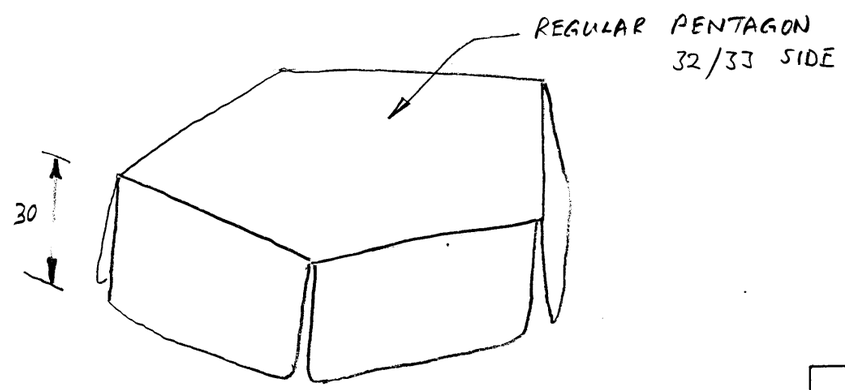