www.PapaCambridge.com

UNIVERSITY OF CAMBRIDGE INTERNATIONAL EXAMINATIONS
International General Certificate of Secondary Education

ECONOMICS **0455/01**

Paper 1 Multiple Choice (Core)

May/June 2006

1 hour

Additional Materials: Multiple Choice Answer Sheet
Soft clean eraser
Soft pencil (type B or HB is recommended)

READ THESE INSTRUCTIONS FIRST

Write in soft pencil.
Do not use staples, paper clips, highlighters, glue or correction fluid.
Write your name, Centre number and candidate number on the Answer Sheet in the spaces provided unless this has been done for you.

There are **forty** questions on this paper. Answer **all** questions. For each question there are four possible answers **A**, **B**, **C** and **D**.
Choose the **one** you consider correct and record your choice in **soft pencil** on the separate Answer Sheet.

Read the instructions on the Answer Sheet very carefully.

Each correct answer will score one mark. A mark will not be deducted for a wrong answer.
Any rough working should be done in this booklet.

This document consists of **11** printed pages and **1** blank page.

IB06 06_0455_01/5RP
© UCLES 2006

www.PapaCambridge.com

1 Construction companies are building new houses on land previously used for farming.

What is the opportunity cost to society of this activity?

A improved living conditions

B less congestion in city centres

C more homes for new homeowners

D some farm output

2 What is most likely to cause queues of consumers to appear regularly outside shops in a planned economy?

A the failure of money to act as a unit of account

B the inefficient operation of the market system

C the misallocation of resources by the government

D the rising opportunity cost of shopping

3 What is regarded as a factor of production?

A capital

B interest

C profit

D rent

4 Although people may satisfy their basic needs there is always something more they want.

To what economic issue does this statement refer?

A exchange

B market forces

C scarcity

D income distribution

5 Which source of finance **cannot** be used by a private company?

A a bank loan

B a bank overdraft

C an issue of shares on the Stock Exchange

D retained profits

www.PapaCambridge.com

6 What best describes a multi-national company?

A a company that is owned by the government

B a company that has many shareholders

C a company that trades internationally

D a company that produces in more than one country

7 Kimberly-Clark Corporation manufactures many products, including Kleenex paper handkerchiefs. It has operations in 43 countries.

What is **not** a reason why a company might decide to have operations in more than one country?

A availability of raw materials

B local markets can be served

C transport is a high proportion of costs

D trade union pressure

8 Which factor would cause a shift in the supply curve for a good?

A a fall in the price of the good

B a fall in the price of its raw materials

C an increase in the quantity consumed

D an increase in consumers' incomes

9 The price of a good is temporarily above the market equilibrium price.

What must happen for the market to be brought back to equilibrium?

	quantity demanded	quantity supplied
A	rises	rises
B	rises	falls
C	falls	rises
D	falls	falls

10 What is **not** held constant in calculating a demand schedule?

A the incomes of consumers

B the prices of complementary goods

C the price of the good itself

D the tastes of consumers

www.PapaCambridge.com

11

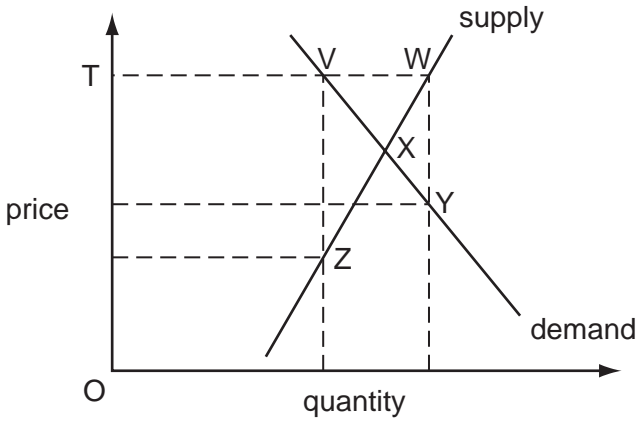

The diagram shows the supply and demand curves for a good. The market is in equilibrium at point X.

What would be the excess supply at price T?

A TV **B** VW **C** VZ **D** WY

12

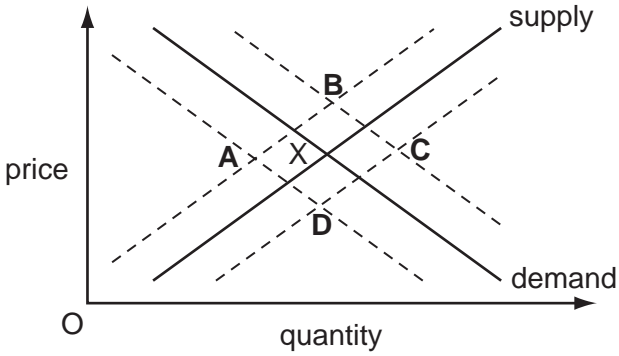

The diagram shows the demand and supply curves for digital cameras. The original equilibrium point is X.

What will be the new equilibrium point if these cameras become more fashionable and the rate of sales tax rises?

13 In 2002 in Paris there was a decrease in demand for theatre tickets.

What might have caused this?

A a decrease in fares on public transport in Paris

B a decrease in the number of tourists in Paris

C an increase in the number of jobs available in Paris

D an increase in the subsidy given to theatres in Paris

www.PapaCambridge.com

14 Why is a surgeon likely to have a higher wage rate than a hospital porter?

A The surgeon has been in the job a longer time.

B The surgeon has a longer training period.

C The surgeon is older.

D The surgeon is in a trade union.

15 What is an advantage for a worker in part-time rather than full-time employment?

A a higher wage

B greater employment protection

C more opportunity for other activities

D greater chance of promotion

16 Which factor is likely to cause an increase in people's savings?

A an increase in tax rates

B an increase in the interest rate

C a reduction in economic uncertainty

D a reduction in real wages

17 On completing your studies, you decide you want to work in an organisation that is big enough to give you a chance of promotion but where weekend or shift work will not normally be required.

Which would be the best one to choose?

A a dental surgery

B a hairdressing salon

C an income tax office

D a newspaper publisher

18 A firm's average revenue is $10. It sells 2000 units.

What is the firm's total revenue and the price of the product?

	Total revenue ($)	Price ($)
A	10	10
B	2 000	200
C	20 000	10
D	20 000	200

www.PapaCambridge.com

19 The table shows the demand schedule for maize.

price per kilo ($)	quantity demanded (kilos per day)
3	300
4	240
5	200
6	150
7	140
8	100

What will happen if price rises from $5 to $6 per kilo?

A Total revenue will rise.

B Demand will rise.

C Total revenue will fall.

D Total costs will rise.

20 What is a variable cost for a firm?

A the cost of raw materials

B the interest payments on loans

C the rent of the factory

D the insurance on the factory buildings

21 What advantage does a company risk losing when it expands?

A access to finance

B national reputation

C personal contact

D skilled labour

www.PapaCambridge.com

22 A firm adds up the costs of rent, insurance and initial investment in machinery. It then [illegible] total by the number of units produced.

What has been calculated?

A average fixed cost

B average revenue

C average total cost

D average variable cost

23 What might a government decrease if it wished to slow down the rate of growth in an economy?

A expenditure on defence

B goods and services (value added) tax

C interest rates

D the rate of income tax

24 What is most likely to cause the government to have a budget surplus?

A a decrease in government spending

B a decrease in private sector investment

C an increase in unemployment

D an increase in the wages of public sector employees

25 Which aim of government policy is most likely to be achieved by an increase in interest rates?

A economic growth

B greater equality of income

C full employment

D price stability

26 What may a government change when it uses monetary policy?

A budget deficit

B minimum lending rate

C regional assistance

D rate of income tax

www.PapaCambridge.com

27 When is a tax progressive?

A when some goods have a higher tax than others

B when the tax is on incomes rather than on goods or services

C when the rate of tax increases as income increases

D when the tax is linked to the rate of inflation

28 The table gives the price of a paperback book as printed on its back cover.

United Kingdom	£6.99	
Canada	$11.99	(Canadian dollars)
Australia	$14.99	(Australian dollars)
New Zealand	$20.95	(New Zealand dollars)

What is needed to make a clear comparison of the price in the four countries?

A consumer price indices

B exchange rates

C indirect tax rates

D inflation rates

29 The table shows some data about an economy.

	Year 1	Year 2
rate of inflation	2 %	3.5 %
personal incomes	+2 %	+2.5 %

What happened between Year 1 and Year 2?

A Both prices and real incomes fell.

B Both prices and real incomes rose.

C Prices rose but real incomes fell.

D Prices fell but real incomes rose.

30 What would contribute to a fall in the value of the UK pound (£)?

A a fall in interest rates in other countries

B a rise in the number of foreign tourists visiting the UK

C the removal of import tariffs by the USA

D the value of UK imports increasing more than the value of UK exports

www.PapaCambridge.com

31 What is meant by the depreciation of a currency?

A a fall in its external value

B a fall in its internal value

C a rise in its external value

D a rise in its internal value

32 In 2003 Japan experienced a decline in economic output.

What might cause a decline in economic output?

A a decrease in income tax

B a decrease in sales tax

C an increase in unemployment

D an increase in company investment

33 What is the most likely cause of population migration to cities in developing countries?

A an ageing population

B higher unemployment rates in cities

C higher wages in cities

D higher land values in cities

34 The table gives information on standards of living in four countries.

	life expectancy at birth (years)	adult literacy rate %	% labour force in agriculture
Brazil	66.5	82.4	23
India	60.7	50.6	64
Rwanda	47.2	58.0	92
Uganda	44.7	59.7	85

On the basis of this information which country has the highest standard of living?

A Brazil

B India

C Rwanda

D Uganda

www.PapaCambridge.com

35 What is likely to be higher in a developing country, such as Kenya, than in a develo such as Switzerland?

A birth rate

B GDP per head

C life expectancy

D net investment per head

36 What is likely to happen as a developing country becomes more developed?

A A higher percentage of children will attend school.

B Infant mortality will rise.

C Life expectancy will fall.

D The agricultural sector will increase in importance.

37 Nigeria decides to introduce a policy that limits imports of Japanese cars to 15 % of the total market.

What is this policy called?

A an embargo

B a quota

C a subsidy

D a tariff

38 The central area of a country produces tea for which it has an ideal climate. The coastal area produces coconuts because its climate is different.

Assuming there is no change in market conditions, what will happen if this country subsequently produces only tea in both areas?

A It will increase its costs of production.

B It will increase the productivity of its land.

C It will increase its total income.

D It will make the best use of its resources.

39 What might encourage international specialisation between countries?

A free trade

B inefficiencies in production

C labour immobility

D tariffs

www.PapaCambridge.com

40 The following is a headline from a newspaper.

USA to impose tariffs of 40 % on imported steel

What is the most likely result of these tariffs?

A a fall in the cost of producing cars in the USA

B a fall in the exports of steel from the USA

C a rise in employment in the USA's steel industry

D a trade deficit for the USA

BLANK PAGE

www.PapaCambridge.com

Permission to reproduce items where third-party owned material protected by copyright is included has been sought and cleared where possible. Every reasonable effort has been made by the publisher (UCLES) to trace copyright holders, but if any items requiring clearance have unwittingly been included, the publisher will be pleased to make amends at the earliest possible opportunity.

University of Cambridge International Examinations is part of the University of Cambridge Local Examinations Syndicate (UCLES), which is itself a department