www.PapaCambridge.com

Candidate Name _____ Centre Number | Candidate Number

CAMBRIDGE INTERNATIONAL EXAMINATIONS

International General Certificate of Secondary Education

GEOGRAPHY **0460/5**

PAPER 5 Alternative to Coursework

INSERT

OCTOBER/NOVEMBER SESSION 2002

1 hour 45 minutes

INSTRUCTIONS TO CANDIDATES

This insert contains the diagrams referred to in the question paper.

Write your name, Centre number and candidate number in the spaces at the top of this page.

At the end of the examination attach this insert to your answer papers/answer booklet.

This insert consists of 3 printed pages and 1 blank page.

www.PapaCambridge.com

Table 1 for Question 1

WEATHER MEASUREMENTS 1ST – 14TH JUNE							
DATE June	RAIN (mm)	CLOUD COVER (oktas)	HUMIDITY (%)	WIND SPEED (km/hr)	WIND DIRECTION (n/s/e/w)	MIN. TEMP. (°C)	MAX. TEMP. (°C)
1st	0	0	60	20-35	NE	9	21
2nd	1	5	55	10-25	SW	11	16
3rd	2	8	50	20-35	NE	11	14
4th	0	4	55	12-25	N	7	12
5th	0	1	60	8-15	–	4	14
6th	4	8	80	15-30	SSW	9	15
7th	6	5	60	12-25	WNW	7	17
8th	0	3	75	15-30	NW	7	17
9th	1	5	80	10-20	–	7	15
10th	3	8	60	12-25	–	10	19
11th	2	8	65	15-30	SW	10	17
12th	0	1	50	12-25	NW	5	14
13th	0	0	50	15-30	NE	7	17
14th	0	3	75	15-30	–	9	19

8 oktas = total cloud cover

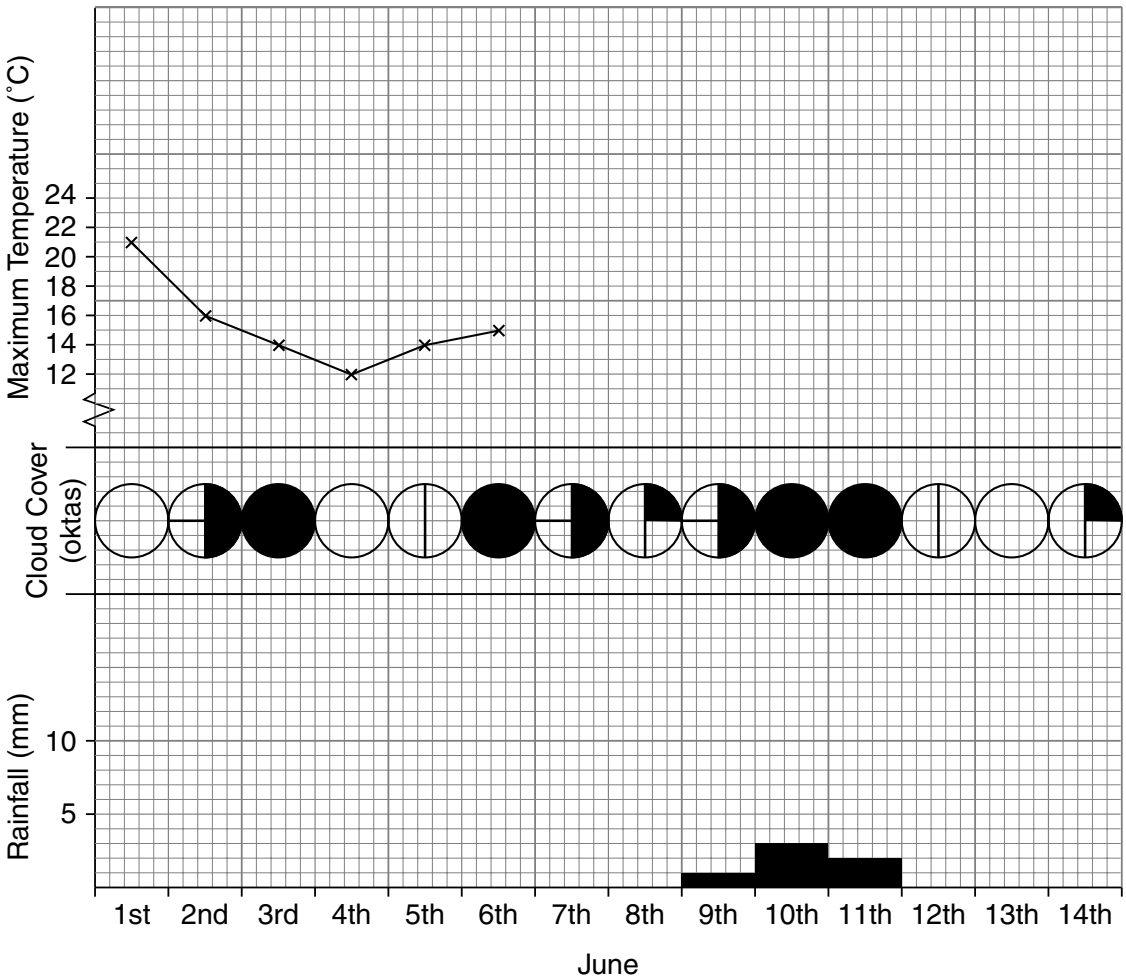

Fig. 1 for Question 1

www.PapaCambridge.com

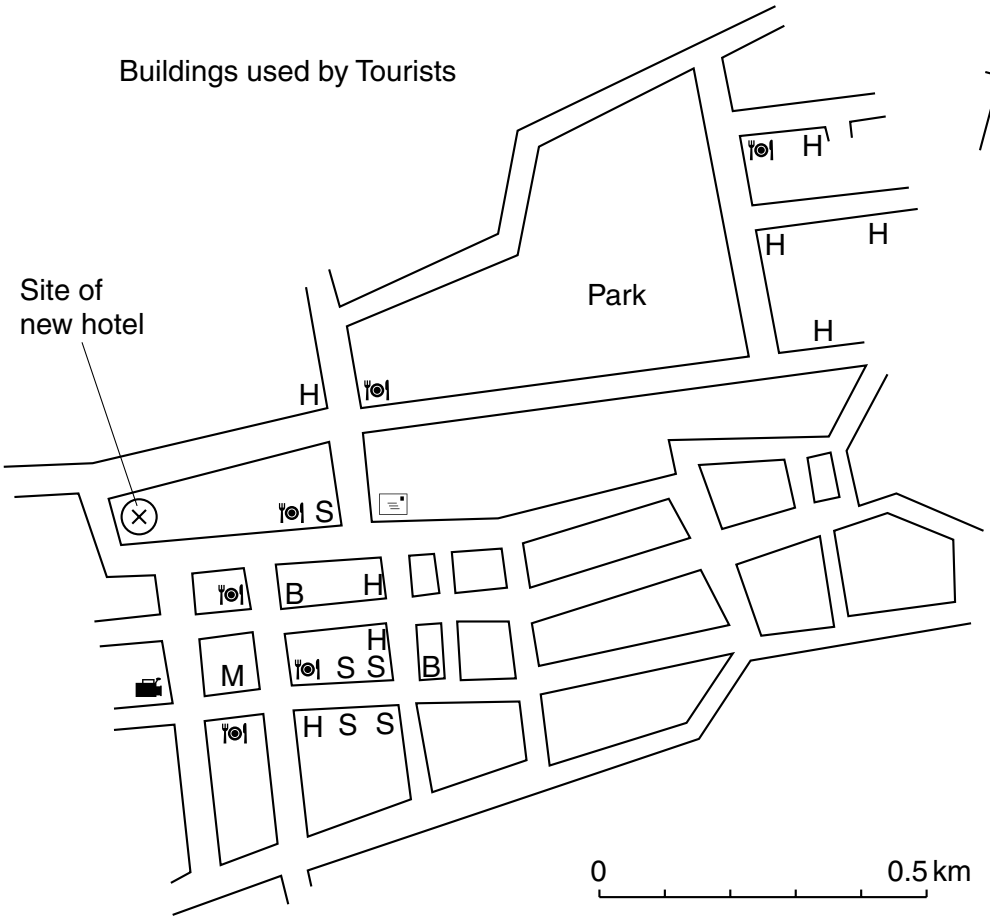

Fig. 2 for Question 2

Table 2 for Question 2

KEY	BUILDING	No.	Degrees
M	Market	1	15
H	Hotel	8	120
🍽	Cafe/Restaurant	6	90
B	Bank	2	30
📷	Photographic Shop	1	15
📮	Post Office	1	15
S	Souvenir/Craft Shop	5	75
	Total	24	360

Total non residential buildings surveyed in the town = 120

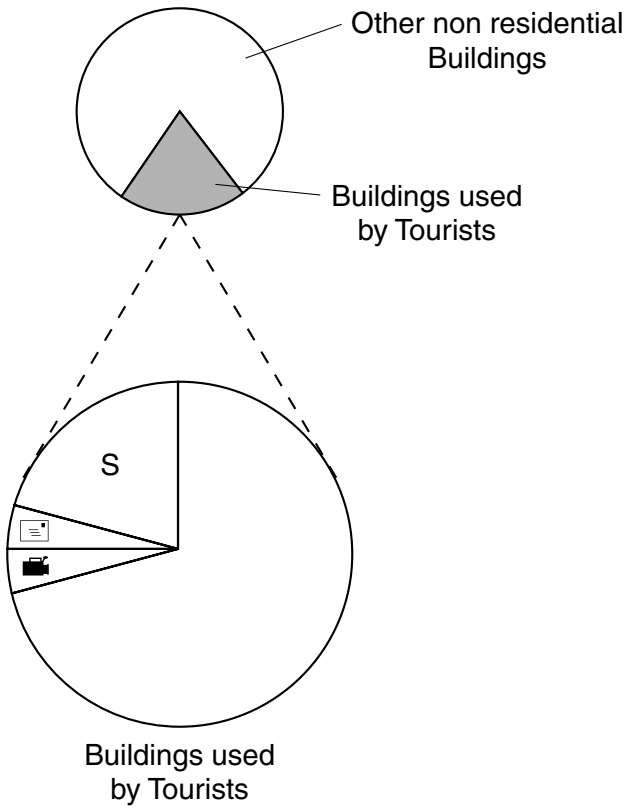

BLANK PAGE

www.PapaCambridge.com