Centre Number	Candidate Number	Name

www.PapaCambridge.com

CAMBRIDGE INTERNATIONAL EXAMINATIONS
International General Certificate of Secondary Education

GEOGRAPHY **0460/03**

Paper 3

October/November 2003

1 hour 30 minutes

INSERT

READ THESE INSTRUCTIONS FIRST

This insert contains the diagrams referred to in the question paper.
At the end of the examination attach this insert to your answer booklet/papers.

This document consists of **4** printed pages.

UNIVERSITY of CAMBRIDGE

www.PapaCambridge.com

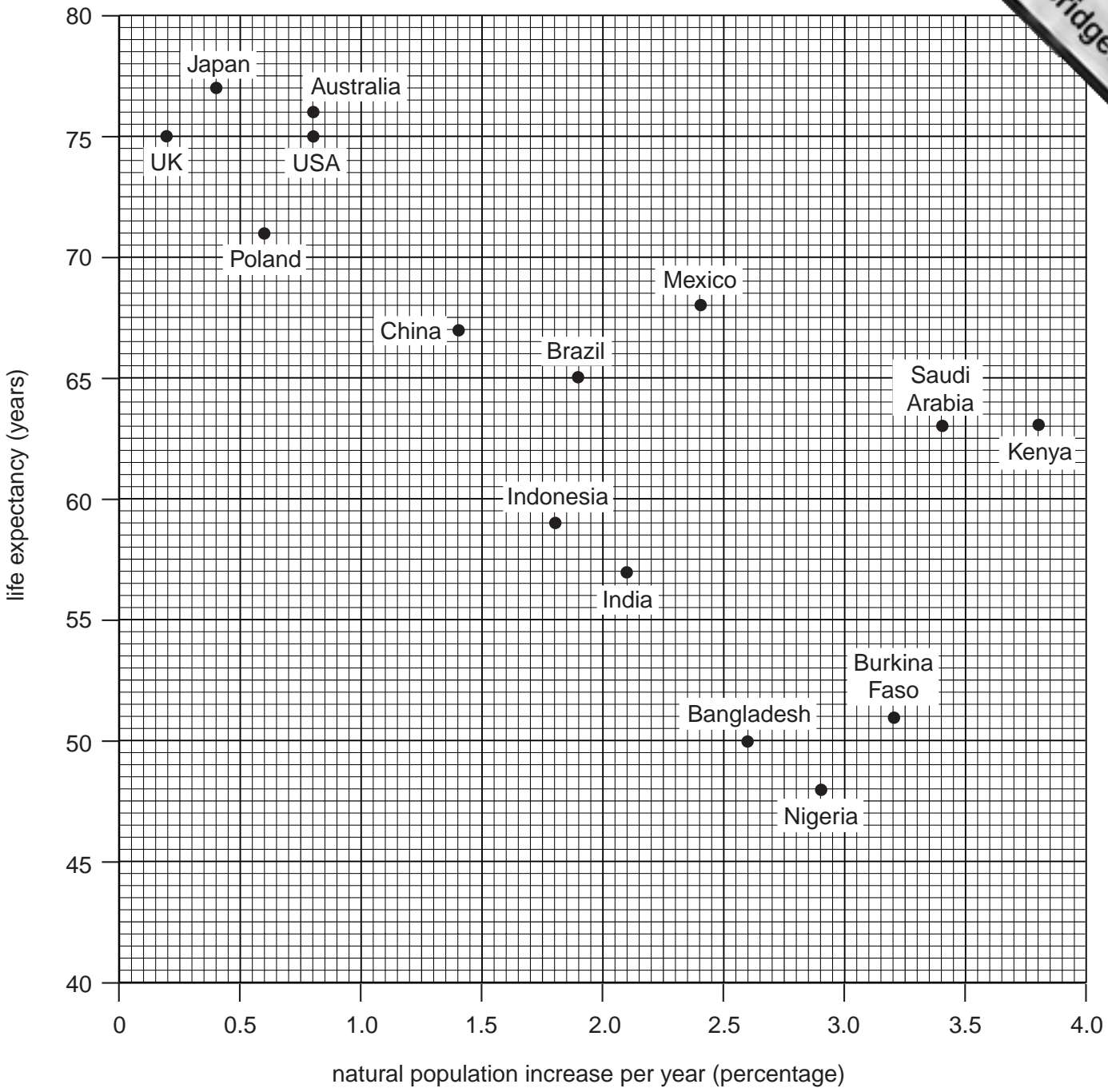

Fig. 2 for Question 3

A scattergraph of life expectancy and natural population increase per yea

www.PapaCambridge.com

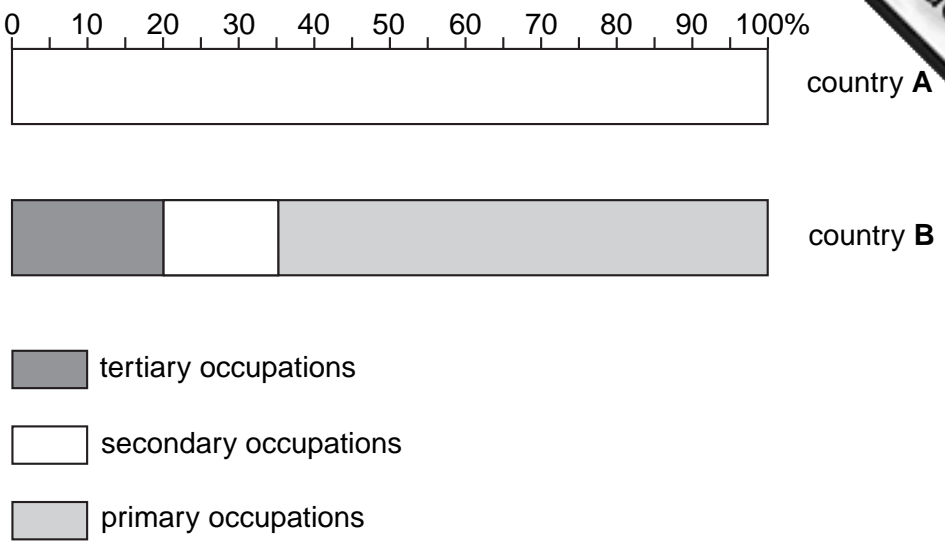

Fig. 3 for Question 4

www.PapaCambridge.com

area A	area B
age pattern	**age pattern**
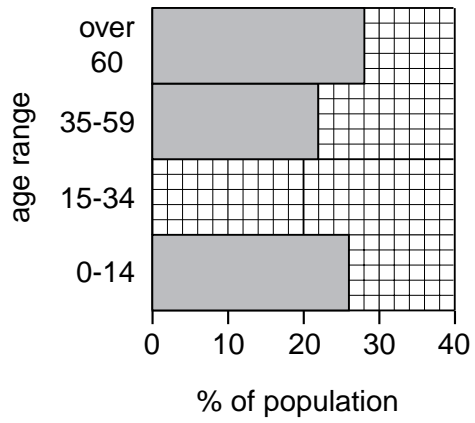	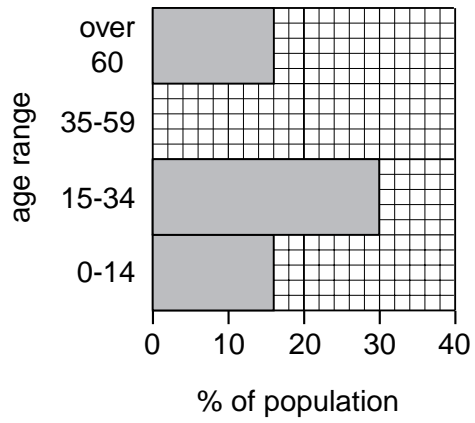
housing types (%)	**housing types (%)**
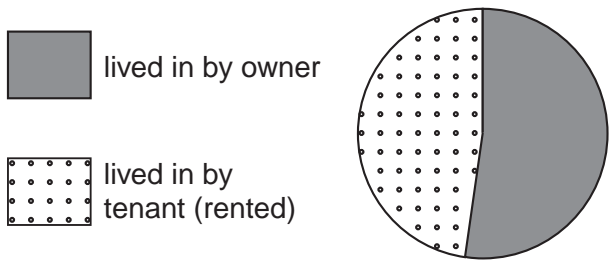	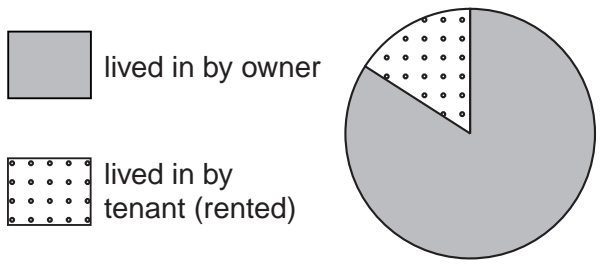
% of households with more than one person per room 4%	% of households with more than one person per room 2%
% of households without bath and/or inside wc 12%	% of households without bath and/or inside wc 1%
% of households without a car 50%	% of households without a car 20%

Fig. 4 for Question 5