Centre Number	Candidate Number	Name

www.PapaCambridge.com

UNIVERSITY OF CAMBRIDGE INTERNATIONAL EXAMINATIONS
International General Certificate of Secondary Education

GEOGRAPHY **0460/04**

Paper 4 Alternative to Coursework

October/November 2005

1 hour 45 minutes

INSERT

READ THESE INSTRUCTIONS FIRST

This insert contains the Figures, Tables and Photograph referred to in the Questions.

Write your Centre number, candidate number and name in the spaces provided and attach it to your answer paper/answer booklet.

This document consists of **5** printed pages and **3** blank pages.

www.PapaCambridge.com

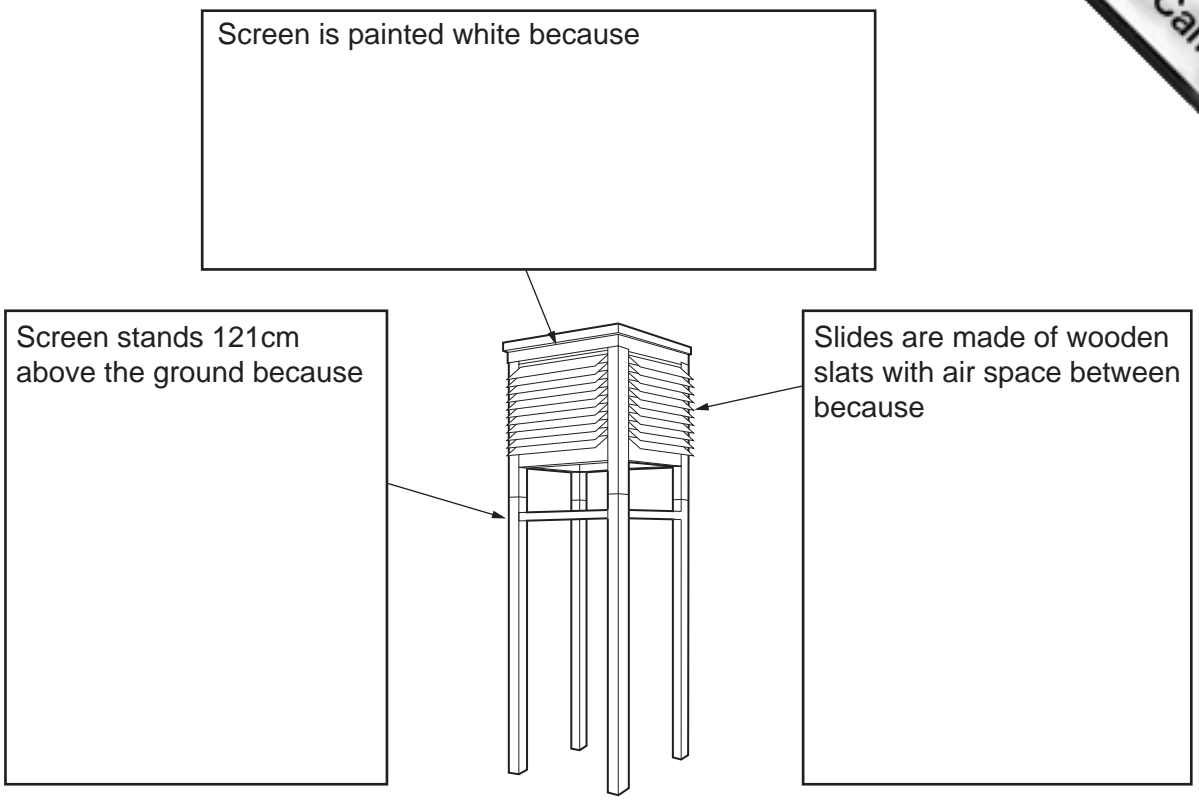

Fig. 1 for Question 1

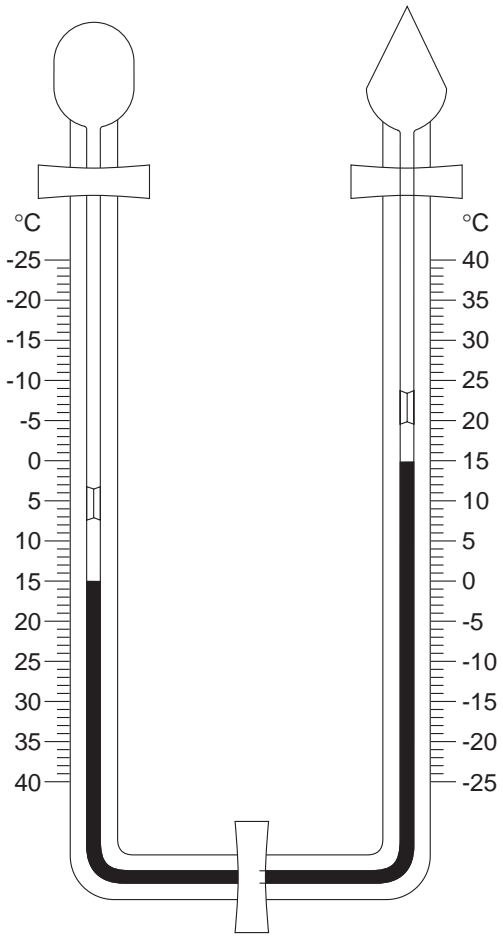

www.PapaCambridge.com

Table 1

	Monday	Tuesday	Wednesday	Thursday	Friday	Saturday	Sunday
Max. temperature (°C)	24	26	31	34	25	26	24
Min. temperature (°C)	14	15	18	18	18	15	12
Average daily December temperature (°C)	19	20.5		26	21.5	20.5	18
Average daily July temperature (°C)	13	11	13	11	12.5	13	12.5

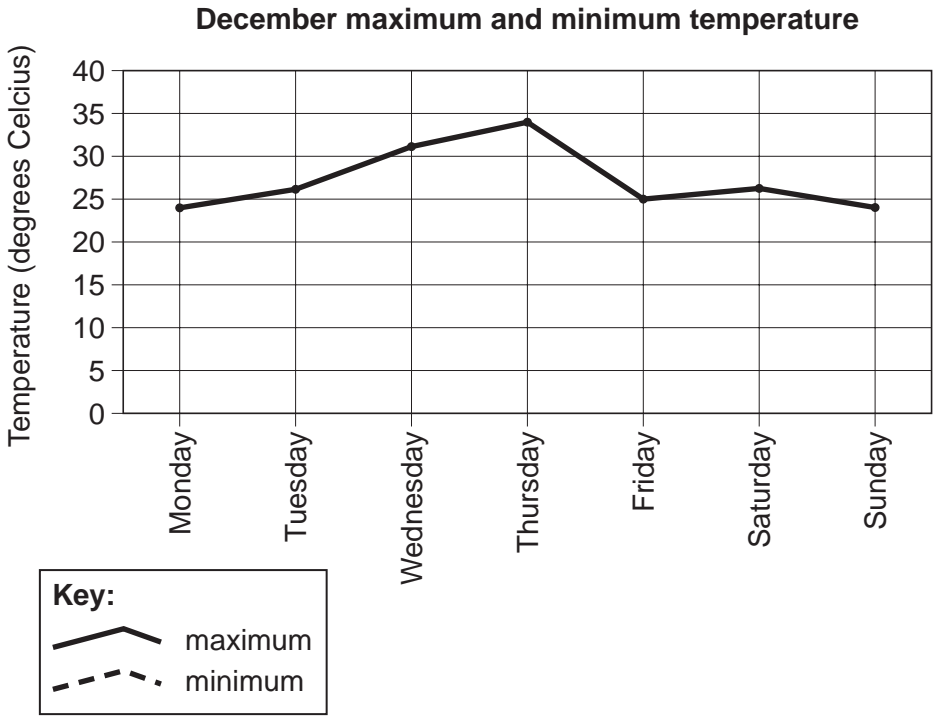

Fig. 3 for Question 1

Table 2

Bi-polar scoring system

Negative variables	–2	–1	0	+1	+2	Negative variables
Dirty from litter						Clear from litter
Noisy						Quiet
Unmaintained roads and pavements						Well maintained roads and pavements
Crowded						Few people
Unattractive						Attractive

www.PapaCambridge.com

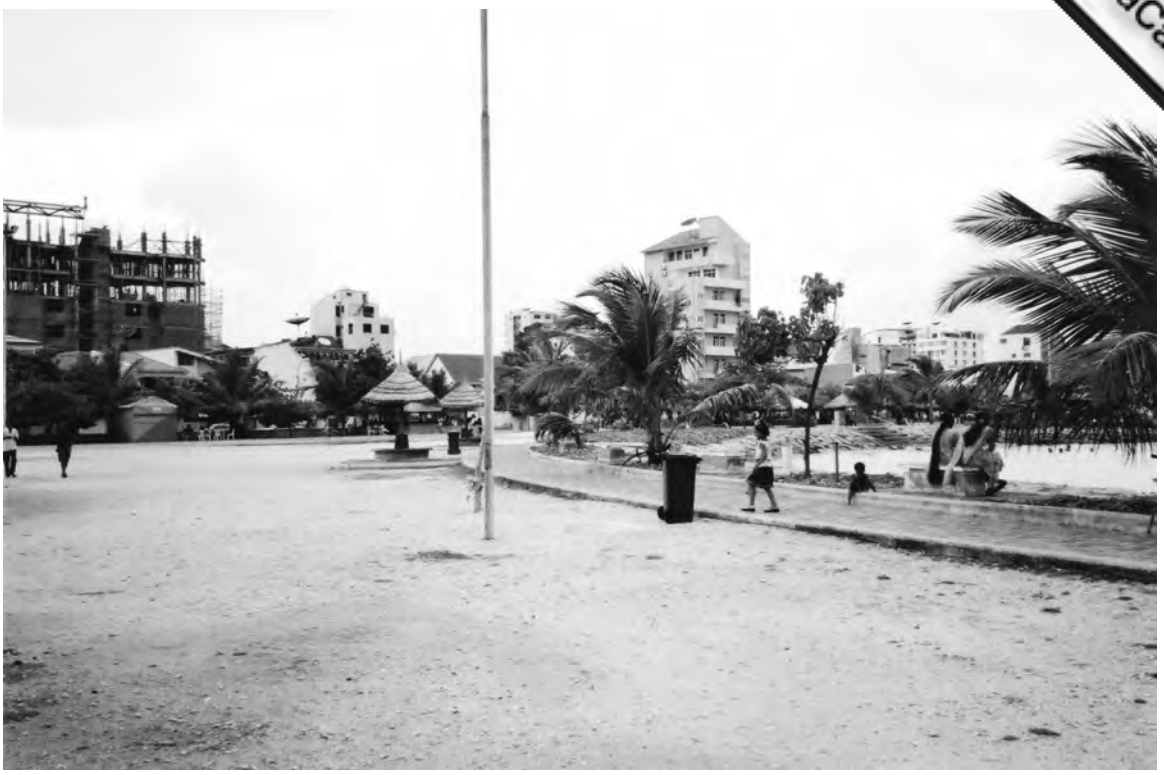

Fig. 4 for Question 2

			Area A	Area B
Variables of the survey	1	Litter	–2	+2
	2	Noise	–2	+1
	3	Maintenance	0	0
	4	People	–1	0
	5	Attraction	–1	+2
		Total	–6	+5

Table 3

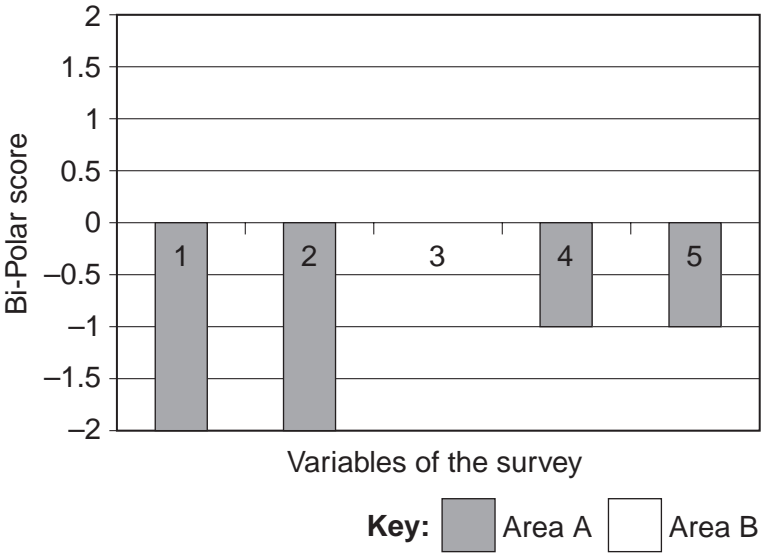

Fig. 5 for Question 2

www.PapaCambridge.com

Table 4

Use of building	Hotels or Hostels	Selling food	Clothes shops	Craft or souvenir shops	Offices or Banks	Public Buildings	Other
Number of buildings	6	13	18	8	5	7	11

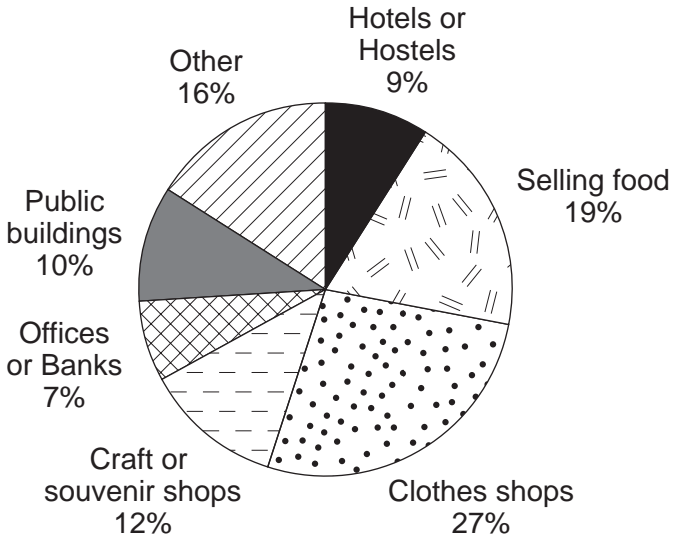

Fig. 6 for Question 2

BLANK PAGE

www.PapaCambridge.com

BLANK PAGE

www.PapaCambridge.com

BLANK PAGE

www.PapaCambridge.com

University of Cambridge International Examinations is part of the University of Cambridge Local Examinations Syndicate (UCLES) which is itself a department of the University of Cambridge.