www.PapaCambridge.com

UNIVERSITY OF CAMBRIDGE INTERNATIONAL EXAMINATIONS
International General Certificate of Secondary Education

GEOGRAPHY **0460/01**

Paper 1 **May/June 2007**

INSERT

1 hour 45 minutes

READ THESE INSTRUCTIONS FIRST

This Insert contains Fig. 3 for Question 2, Photographs A, B and C for Question 3 and Photograph D for Question 4.

This document consists of **5** printed pages and **3** blank pages.

SP (SLM/CGW) T24718/6
© UCLES 2007

UNIVERSITY *of* CAMBRIDGE
International Examinations

Fig. 3 for Question 2

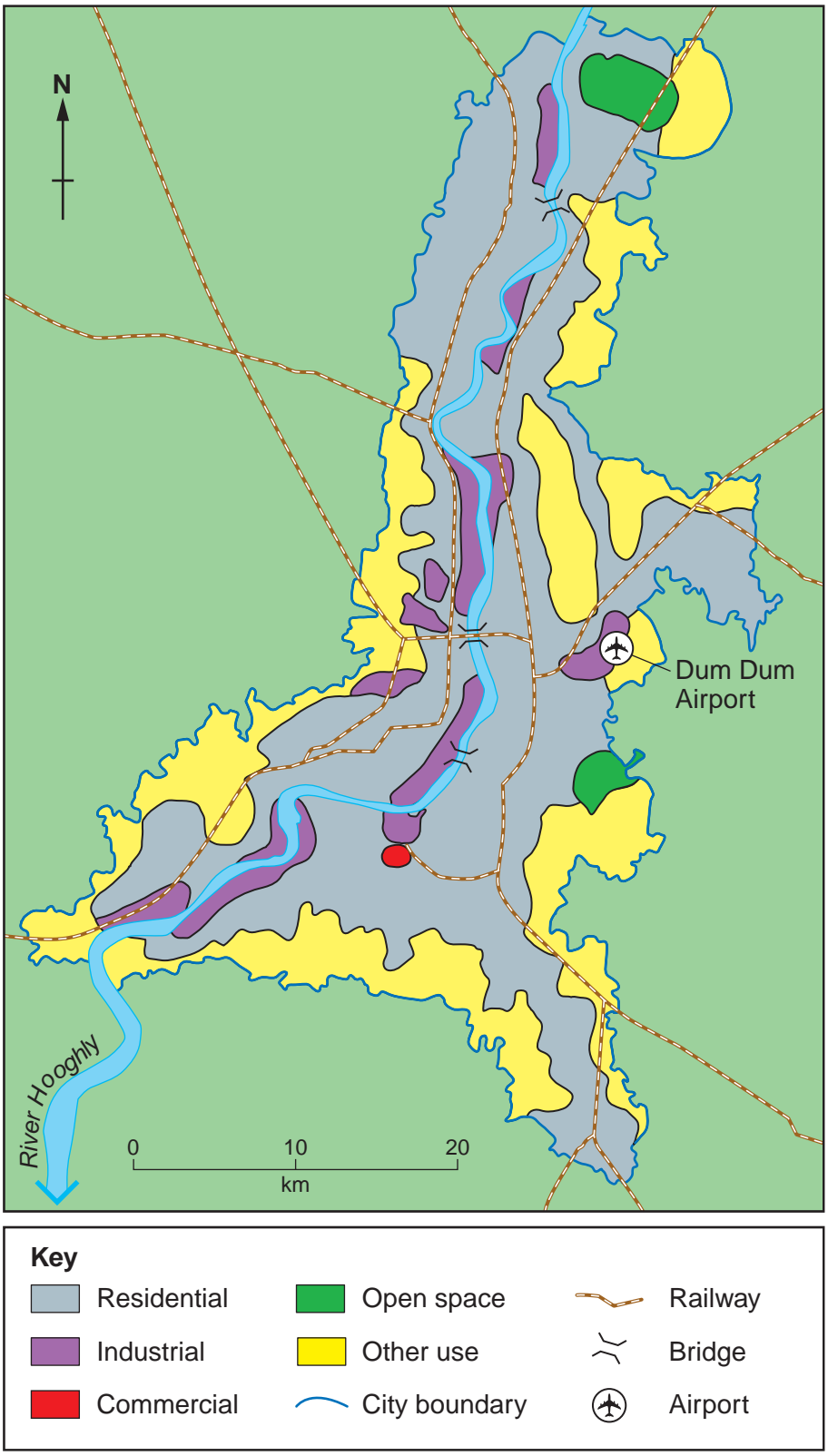

www.PapaCambridge.com

www.PapaCambridge.com

Photograph A for Question 3

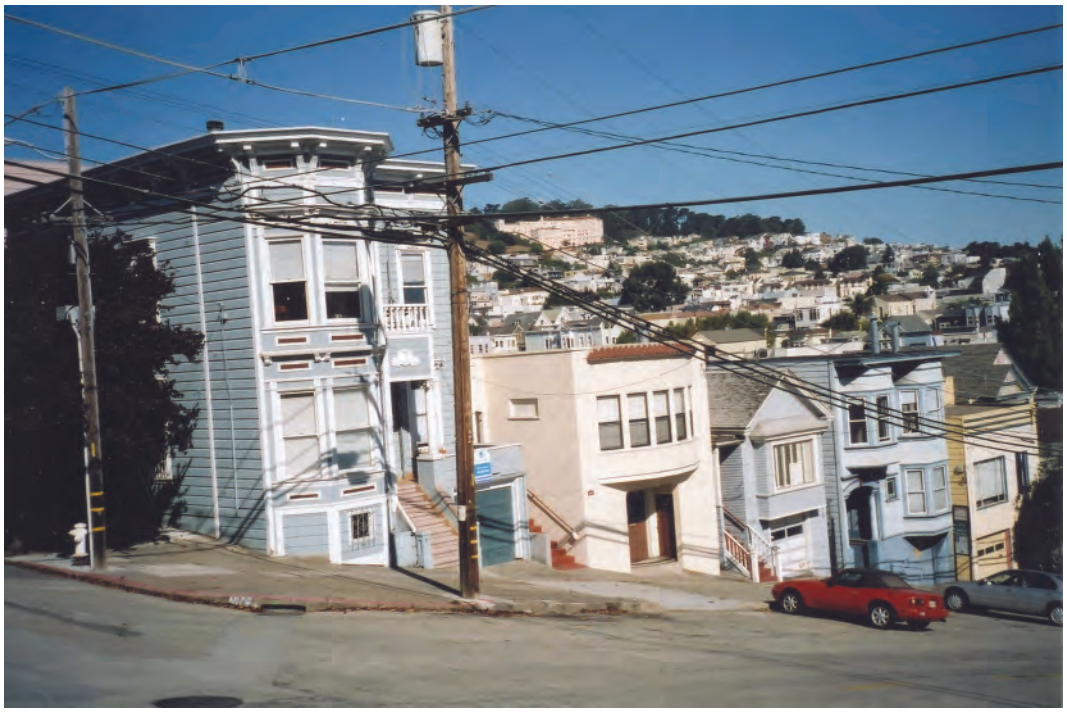

Photograph B for Question 3

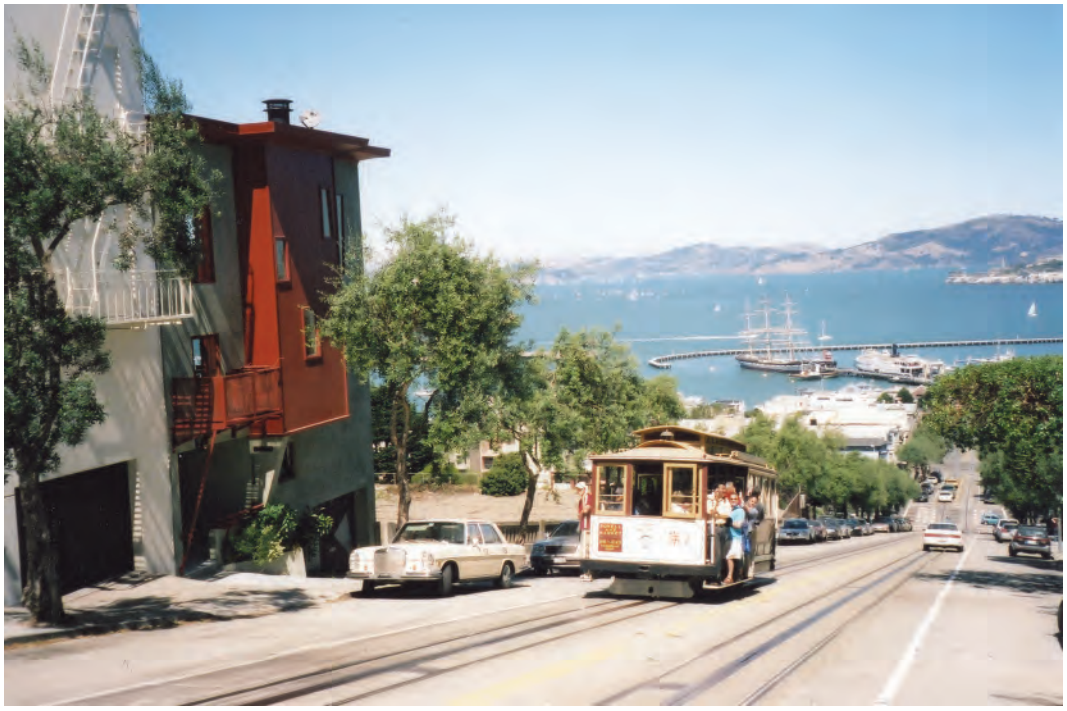

Photograph C for Question 3 is on page 4

www.PapaCambridge.com

Photograph C for Question 3

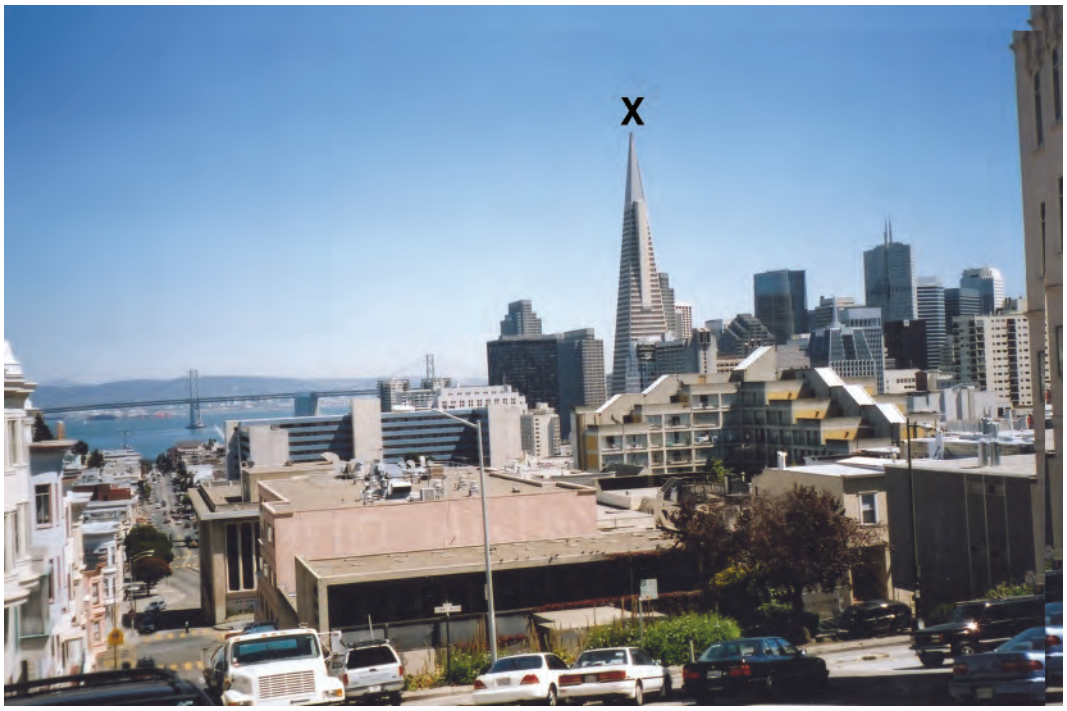

Photograph D for Question 4

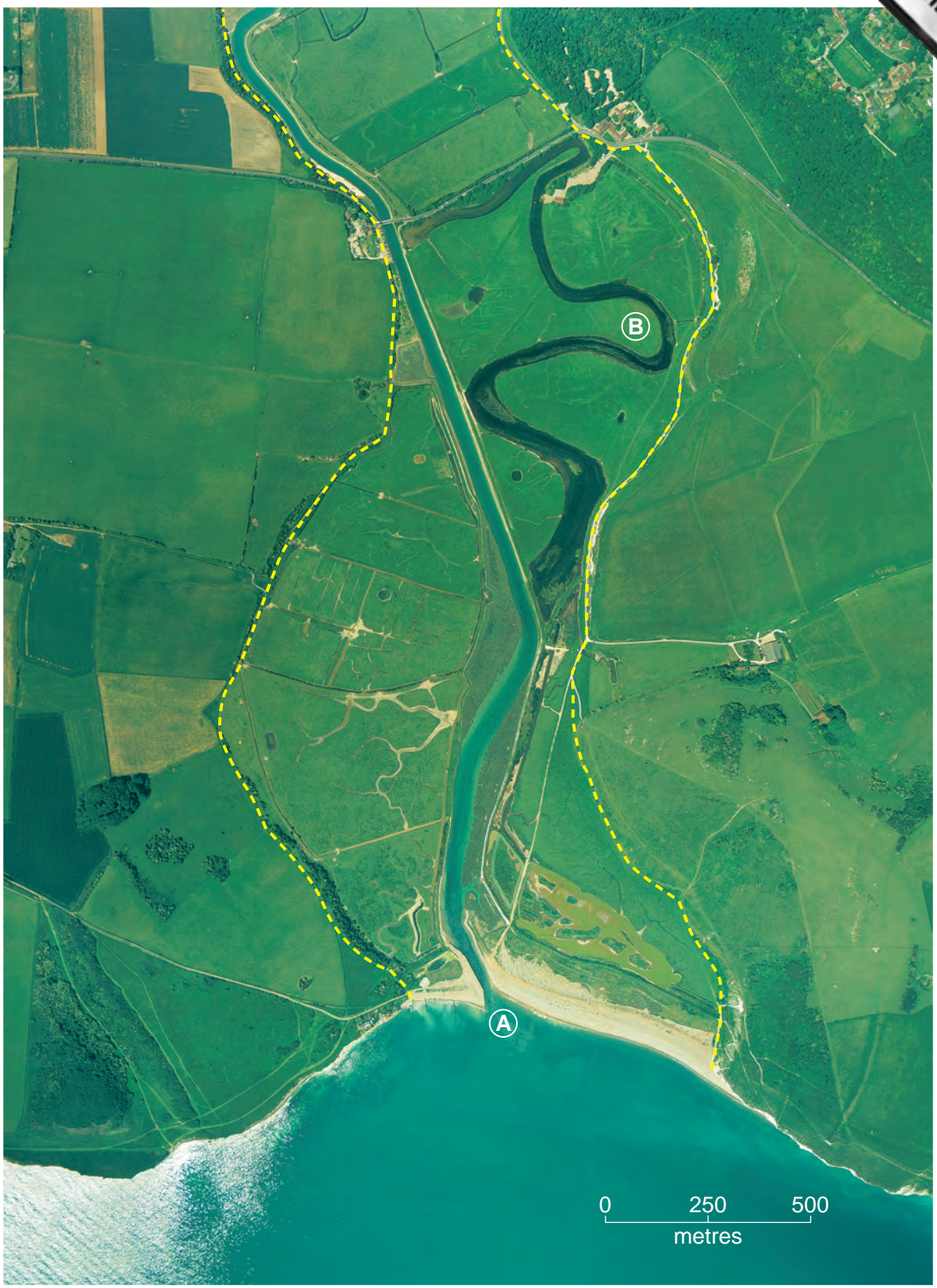

Key edge of floodplain

www.PapaCambridge.com

BLANK PAGE

www.PapaCambridge.com

BLANK PAGE

www.PapaCambridge.com

BLANK PAGE

www.PapaCambridge.com

University of Cambridge International Examinations is part of the Cambridge Assessment Group. Cambridge Assessment is the brand name of University of