www.PapaCambridge.com

UNIVERSITY OF CAMBRIDGE INTERNATIONAL EXAMINATIONS
International General Certificate of Secondary Education

CANDIDATE NAME

CENTRE NUMBER

CANDIDATE NUMBER

*2307185002*

**MATHEMATICS** **0580/12**

Paper 1 (Core) **October/November 2010**

**1 hour**

Candidates answer on the Question Paper.

Additional Materials: Electronic calculator
Mathematical tables (optional)
Geometrical instruments
Tracing paper (optional)

**READ THESE INSTRUCTIONS FIRST**

Write your Centre number, candidate number and name on all the work you hand in.
Write in dark blue or black pen.
You may use a pencil for any diagrams or graphs.
Do not use staples, paper clips, highlighters, glue or correction fluid.
DO **NOT** WRITE IN ANY BARCODES.

Answer **all** questions.
If working is needed for any question it must be shown below that question.
Electronic calculators should be used.
If the degree of accuracy is not specified in the question, and if the answer is not exact, give the answer to three significant figures. Give answers in degrees to one decimal place.
For $\pi$, use either your calculator value or 3.142.

At the end of the examination, fasten all your work securely together.
The number of marks is given in brackets [ ] at the end of each question or part question.
The total of the marks for this paper is 56.

This document consists of **12** printed pages.


© UCLES 2010

www.PapaCambridge.com

For
iner's

**1**

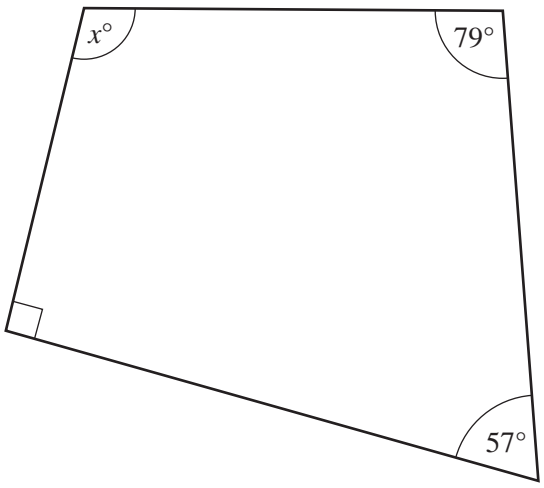


NOT TO
SCALE

The diagram shows a quadrilateral.
Work out the value of $x$.

*Answer* $x$ = ..... [1]

---

**2** Caroline changed £200 into New Zealand dollars (NZ$).
The exchange rate was £1 = NZ$2.56 .

How many New Zealand dollars did she receive?

*Answer* NZ$ ..... [1]

---

www.PapaCambridge.com

For
iner's

**3** Francis recorded a temperature of −4°C on Sunday.
By Monday it had gone down by 3°C.

**(a)** Find the temperature on Monday.

*Answer(a)* ..... °C [1]

**(b)** On Tuesday the temperature was −1°C.

Find the change in temperature between Monday and Tuesday.

*Answer(b)* ..... °C [1]

---

**4** The distance from the Sun to the planet Saturn is 1 429 400 000 kilometres.

Write this distance in standard form, correct to 3 significant figures.

*Answer* ..... km [2]

---

**5** A factory makes doors that are each 900 millimetres wide, correct to the nearest millimetre.

Complete the statement about the width, $w$ millimetres, of each door.

*Answer* ..... $\leqslant w <$ ..... [2]

---

www.PapaCambridge.com

For
iner's

**6**

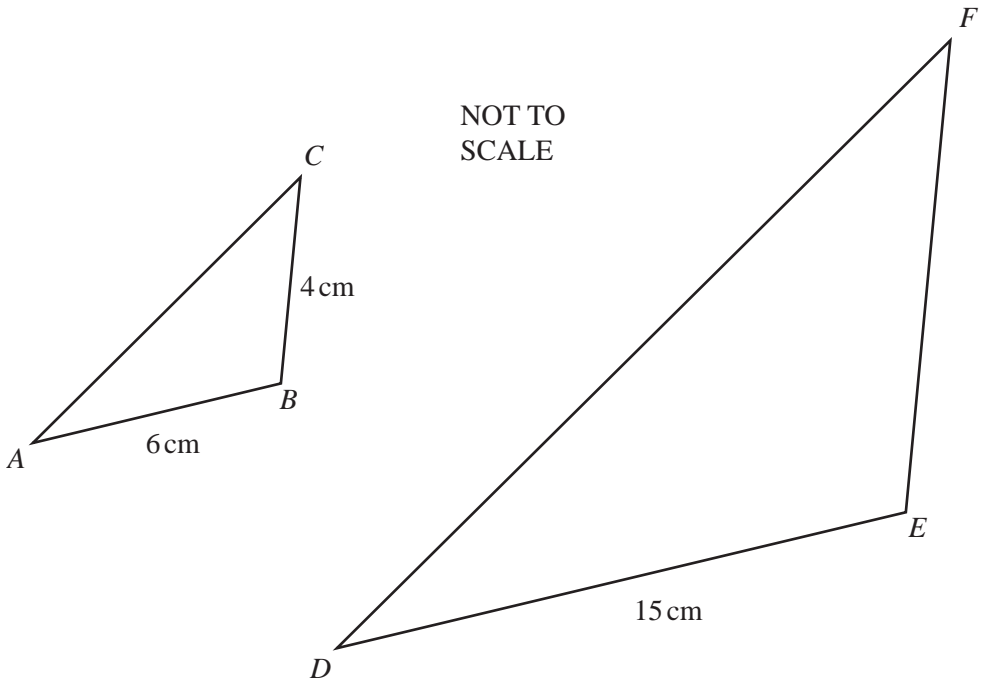


The triangles *ABC* and *DEF* are similar.
*AB* = 6 cm, *BC* = 4 cm and *DE* = 15 cm.

Calculate *EF*.

*Answer EF* = ..... cm [2]

---

**7** Maria puts $600 into a bank account for 3 years at a rate of 3.4% per year **compound** interest.

Calculate how much will be in the account at the end of the 3 years.

*Answer* $ ..... [3]

---

www.PapaCambridge.com

For Examiner's

**8** **(a)** Factorise completely.

$$8pq + 12pr$$

*Answer(a)* ..... [2]

**(b)** Use your answer to **part (a)** to make $p$ the subject of the formula below.

$$s = 8pq + 12pr$$

*Answer(b)* $p =$ [1]

---

**9**

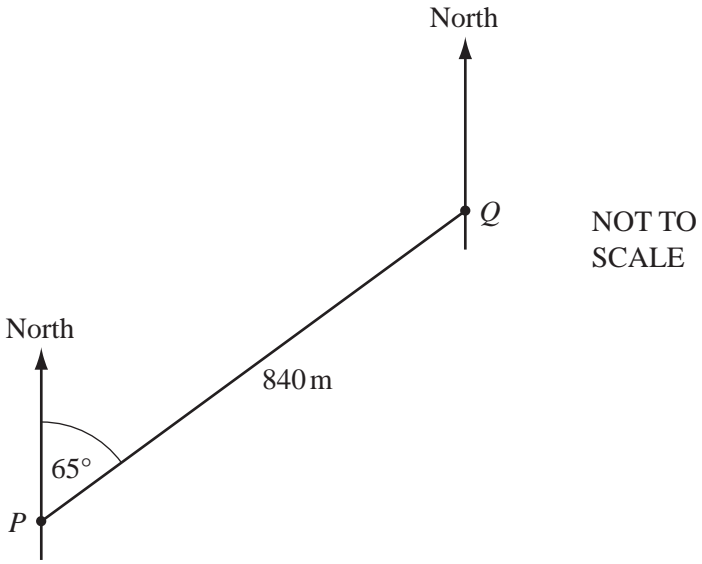


The diagram shows a straight road $PQ$.
$PQ$ = 840m and the bearing of $Q$ from $P$ is 065°.

**(a)** Work out the bearing of $P$ from $Q$.

*Answer(a)* ..... [1]

**(b)** Calvin walks $\frac{4}{7}$ of the distance from $P$ to $Q$.
How far is he **from *Q***?

*Answer(b)* ..... m [2]

---

www.PapaCambridge.com

For Examiner's

**10**

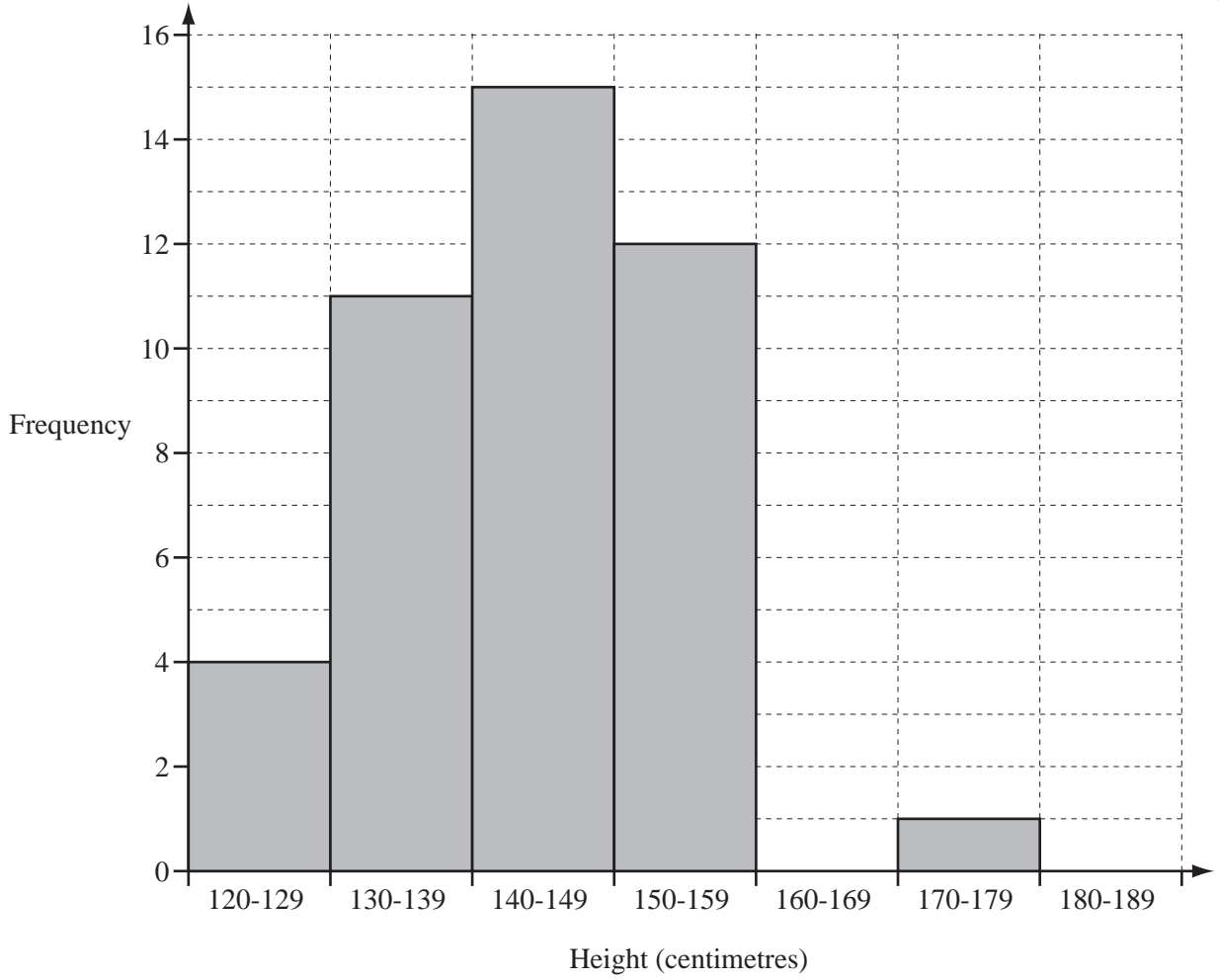

The heights of 43 children are measured to the nearest centimetre.
Braima draws a bar chart from this information.

A child is chosen at random.
Write down, as a fraction, the probability that the child will be

**(a)** in the group 140 – 149 cm,

*Answer(a)* ..... [1]

**(b)** less than 160 cm,

*Answer(b)* ..... [1]

**(c)** in the group 160 – 169 cm.

*Answer(c)* ..... [1]

www.PapaCambridge.com

For Examiner's

**11**

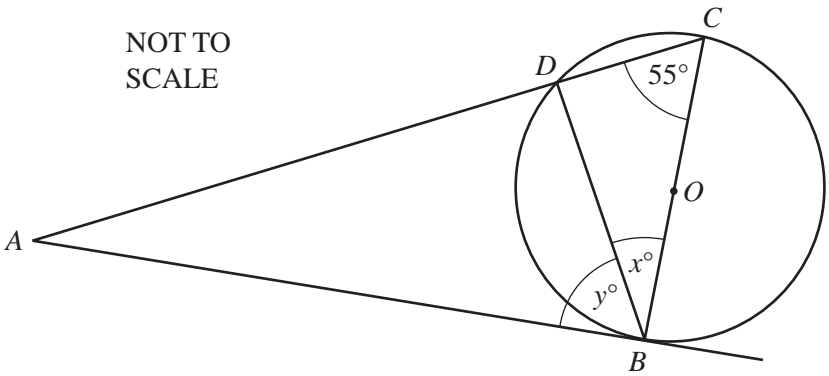


The diagram shows a circle, centre $O$, with diameter $BC$.
$AB$ is a tangent to the circle at $B$ and angle $BCD = 55°$.
A straight line from $A$ meets the circle at $D$ and $C$.

Calculate the value of

**(a)** $x$,

*Answer(a)* $x =$ ..... [2]

**(b)** $y$.

*Answer(b)* $y =$ ..... [1]

---

**12** **(a)** Write down the value of $x$ when

**(i)** $5^x \div 5^2 = 5^4$,

*Answer(a)*(i) $x =$ ..... [1]

**(ii)** $\frac{1}{49} = 7^x$.

*Answer(a)*(ii) $x =$ ..... [1]

**(b)** Write down the value of $3p^0$.

*Answer(b)* ..... [1]

---

www.PapaCambridge.com



**13** Dominic, Esther, Flora and Galena shared a pizza.

**(a)** Dominic ate $\frac{1}{5}$ of the pizza and Esther ate $\frac{2}{7}$ of the pizza.

Show that $\frac{18}{35}$ of the pizza remained.

Do not use your calculator and show all your working.

*Answer (a)*

[2]

**(b)** Flora ate $\frac{2}{3}$ of the **pizza that remained.**

Find the fraction of the pizza that was left for Galena.

*Answer(b)* ..... [2]

---

**14**

$$\frac{9.6 \times 7.8 - 0.53 \times 86}{4.95}$$

**(a)** **(i)** Rewrite this calculation with each number written correct to 1 significant figure.

*Answer(a)*(i)

[1]

**(ii)** Work out the answer to your calculation in **part(a)(i)**.
Do not use a calculator and show all your working.

*Answer(a)*(ii) ..... [2]

**(b)** Use your calculator to work out the correct answer to the original calculation.

*Answer(b)* ..... [1]

---

www.PapaCambridge.com

For Examiner's

**15**

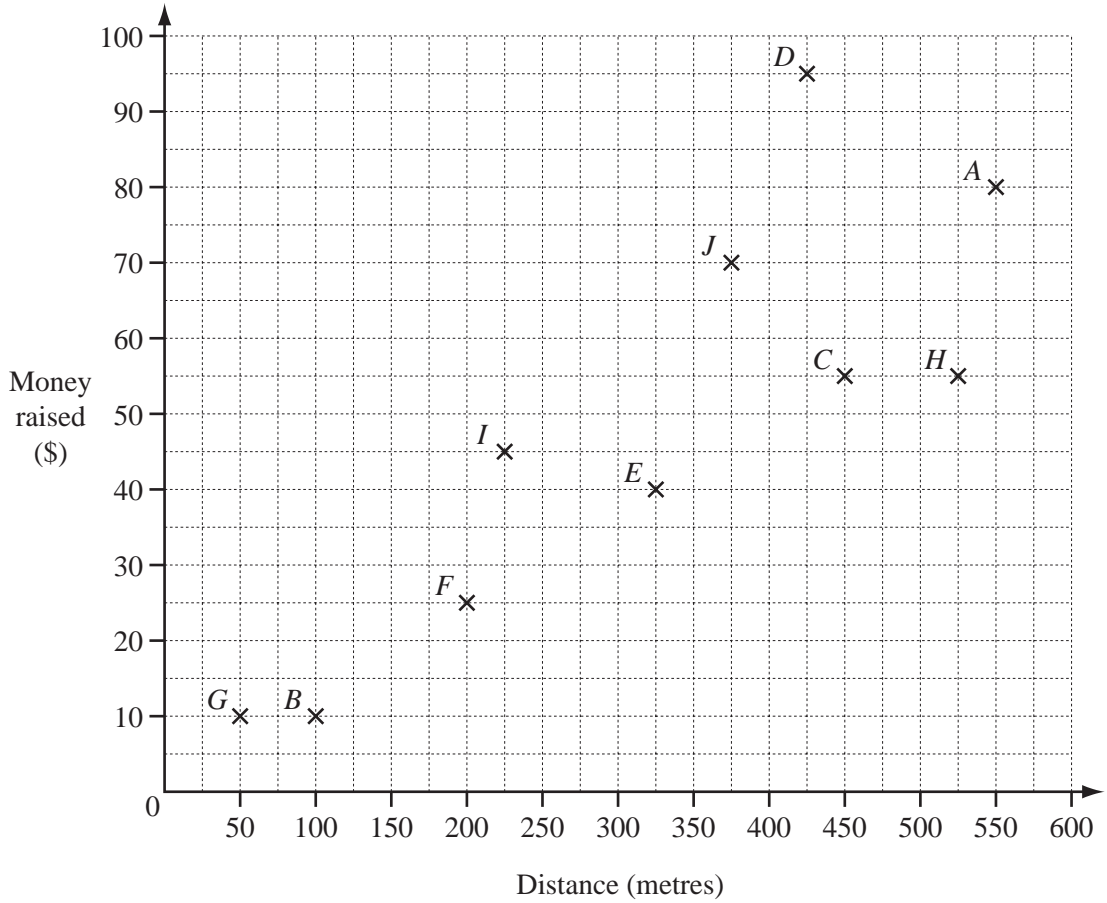

Some children took part in a sponsored swim to raise money for charity.
The scatter diagram shows the results for 10 of the children.

**(a)** **(i)** How much further did *A* swim than *J*?

*Answer(a)*(i) ..... m [1]

**(ii)** How much more money did *D* raise than *F*?

*Answer(a)*(ii) $ ..... [1]

**(b)** The results for 2 more children are given in the table below.

| Child | Distance (m) | Money raised ($) |
|---|---|---|
| *K* | 125 | 35 |
| *L* | 475 | 80 |

Plot the results for *K* and *L* on the scatter diagram. [1]

**(c)** What type of correlation does the scatter diagram show?

*Answer(c)* ..... [1]

www.PapaCambridge.com

For
iner's

**16**

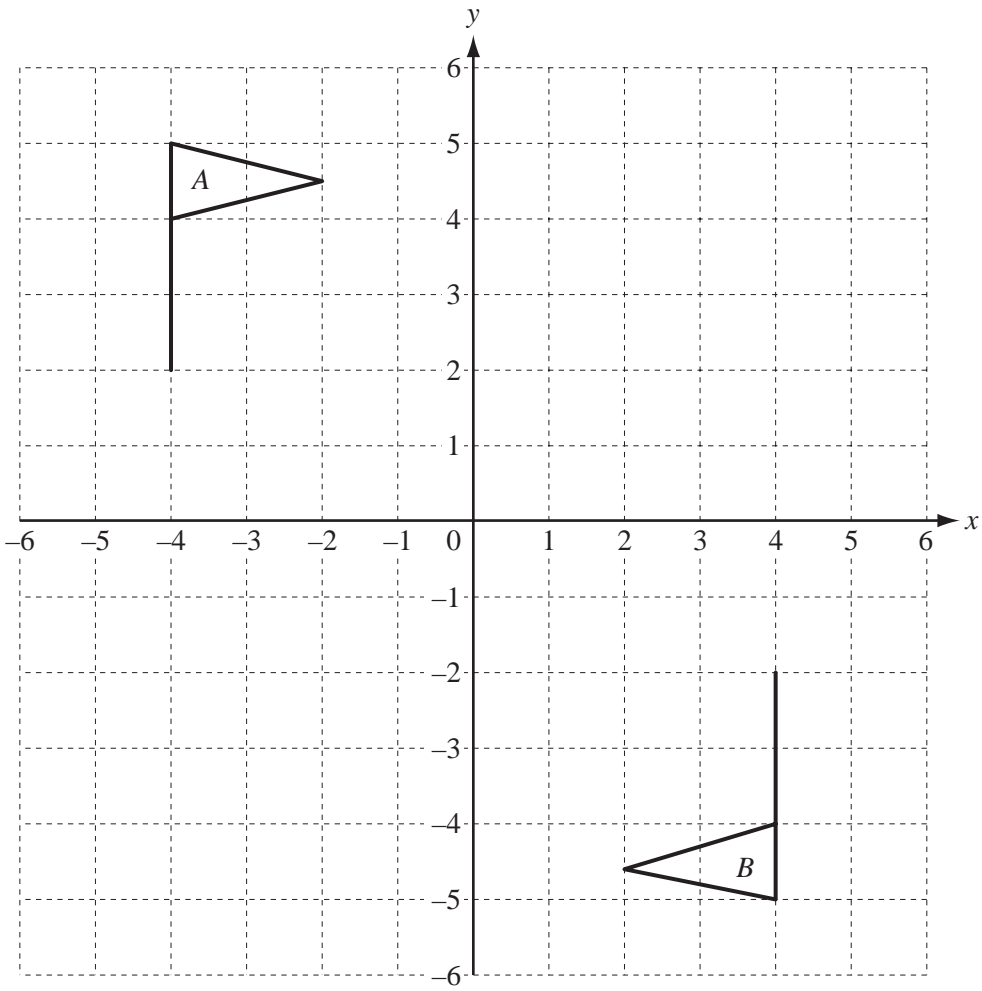

Flags $A$ and $B$ are shown on the grid.

**(a)** Describe fully the **single** transformation which maps flag $A$ onto flag $B$.

*Answer(a)* .....

..... [3]

**(b)** On the grid, draw the translation of flag $A$ by the vector $\begin{pmatrix} 5 \\ -3 \end{pmatrix}$. [2]

www.PapaCambridge.com

For Examiner's

**17**

$$\overrightarrow{AB} = \begin{pmatrix} 3 \\ -3 \end{pmatrix} \qquad \overrightarrow{AC} = \begin{pmatrix} -5 \\ 0 \end{pmatrix}$$

**(a)** Calculate $\overrightarrow{AB} + 3\overrightarrow{AC}$.

*Answer(a)* $\begin{pmatrix} \quad \\ \quad \end{pmatrix}$ [2]

**(b)** Write down $\overrightarrow{BA}$.

*Answer(b)* $\overrightarrow{BA} = \begin{pmatrix} \quad \\ \quad \end{pmatrix}$ [1]

**(c)**

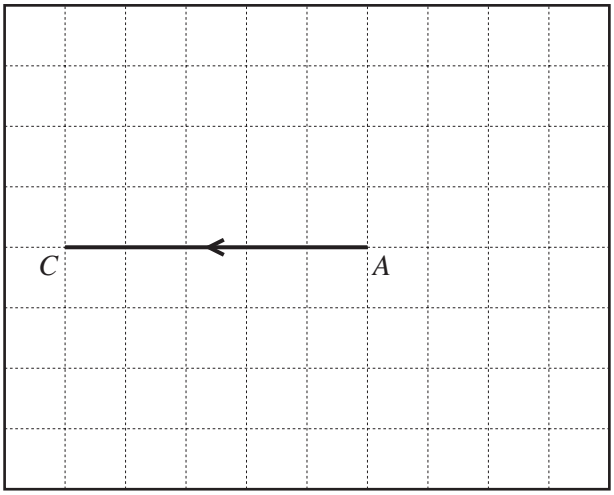

$\overrightarrow{AC}$ is drawn on the grid below.

**(i)** On the grid, draw $\overrightarrow{AB}$. [1]

**(ii)** Write down the obtuse angle between $\overrightarrow{AB}$ and $\overrightarrow{AC}$.

*Answer(c)*(ii) ..... [1]

**Question 18 is printed on the next page.**

www.PapaCambridge.com

For Examiner's Use

**18**

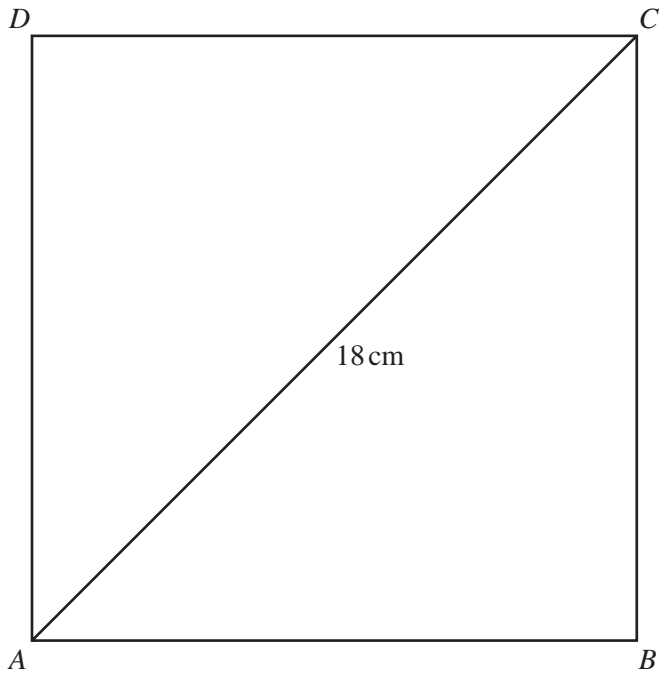


NOT TO SCALE

The diagram shows a square *ABCD*.
The length of the diagonal *AC* is 18 cm.

**(a)** Calculate

**(i)** the length of the side of the square,

*Answer(a)*(i) ..... cm [2]

**(ii)** the area of the square.

*Answer(a)*(ii) ..... $cm^2$ [2]

**(b)** *A*, *B*, *C* and *D* lie on a circle with diameter *AC*.

Calculate the area of this circle.

*Answer(b)* ..... $cm^2$ [2]

Permission to reproduce items where third-party owned material protected by copyright is included has been sought and cleared where possible. Every reasonable effort has been made by the publisher (UCLES) to trace copyright holders, but if any items requiring clearance have unwittingly been included, the publisher will be pleased to make amends at the earliest possible opportunity.

University of Cambridge International Examinations is part of the Cambridge Assessment Group. Cambridge Assessment is the brand name of University of