* 0000800000001 *

Cambridge Assessment International Education

Cambridge IGCSE™

CANDIDATE NAME	

CENTRE NUMBER						CANDIDATE NUMBER				

* 8 5 4 2 5 2 2 1 0 9 *

MATHEMATICS **0580/12**

Paper 1 (Core) **October/November 2024**

1 hour

You must answer on the question paper.

You will need: Geometrical instruments

INSTRUCTIONS

- Answer **all** questions.
- Use a black or dark blue pen. You may use an HB pencil for any diagrams or graphs.
- Write your name, centre number and candidate number in the boxes at the top of the page.
- Write your answer to each question in the space provided.
- Do **not** use an erasable pen or correction fluid.
- Do **not** write on any bar codes.
- You should use a calculator where appropriate.
- You may use tracing paper.
- You must show all necessary working clearly.
- Give non-exact numerical answers correct to 3 significant figures, or 1 decimal place for angles in degrees, unless a different level of accuracy is specified in the question.
- For π, use either your calculator value or 3.142.

INFORMATION

- The total mark for this paper is 56.
- The number of marks for each question or part question is shown in brackets [ ].

This document has **12** pages.

DC (PQ/CB) 336501/2
© UCLES 2024

1 Write the number half a million in figures.

..... [1]

2

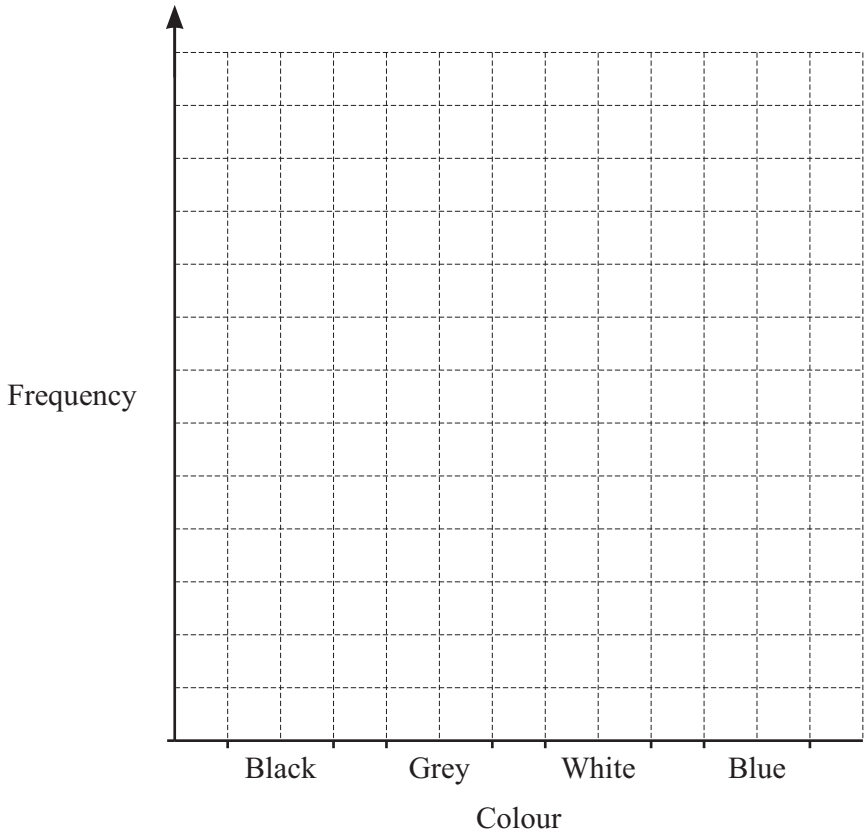

Anton records the colour of each car in a car park.
His results are shown in the table.

Colour	Black	Grey	White	Blue
Frequency	12	9	11	4

On the grid, draw a bar chart to show this information.
Complete the scale on the frequency axis.

[3]

DO NOT WRITE IN THIS MARGIN

3 Solve.

(a) $5x = 14$

$x =$ ..... [1]

(b) $x + 6 = 25$

$x =$ ..... [1]

4

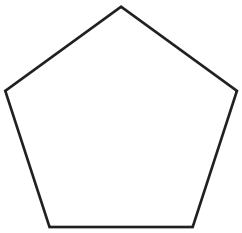

The diagram shows a regular polygon.

(a) Write down the mathematical name for this polygon.

..... [1]

(b) On the diagram, draw all the lines of symmetry. [2]

(c) Write down the order of rotational symmetry.

..... [1]

5 Write 53 683.588 correct to

(a) the nearest hundred

..... [1]

(b) 1 decimal place.

..... [1]

DO NOT WRITE IN THIS MARGIN

6

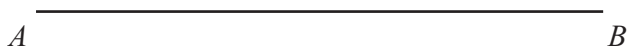

Triangle ABC has sides $AC = 4.2\,\text{cm}$ and $BC = 5.6\,\text{cm}$.

Using a ruler and compasses only, construct triangle ABC.
Leave in your construction arcs.
The side AB has been drawn for you.

[2]

7 Put **one** pair of brackets in each calculation to make it correct.

(a) $15 + 12 - 3 \times 4 = 51$ [1]

(b) $15 + 12 - 3 \times 4 = 96$ [1]

8 Simplify.

$8c - d - 3c + 3d$

..... [2]

DO NOT WRITE IN THIS MARGIN

9

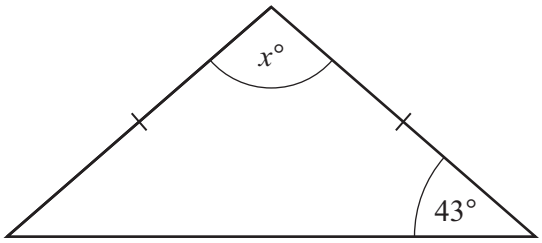

The diagram shows an isosceles triangle.

NOT TO SCALE

Find the value of x.

$x =$ ..... [2]

10

0.25	3.142	$\sqrt{3}$	-3	24	-0.4	1.2	$-\frac{1}{4}$

Complete each statement with a number from the list.

..... is a natural number.

..... is an irrational number.

..... is the reciprocal of 4.

[3]

11 The temperature in town A is $-8\,°C$ and the temperature in town B is $16\,°C$.

(a) Find the difference in these two temperatures.

..... °C [1]

(b) The temperature in town A rises by $12\,°C$.

Find the temperature in town A now.

..... °C [1]

DO NOT WRITE IN THIS MARGIN

12

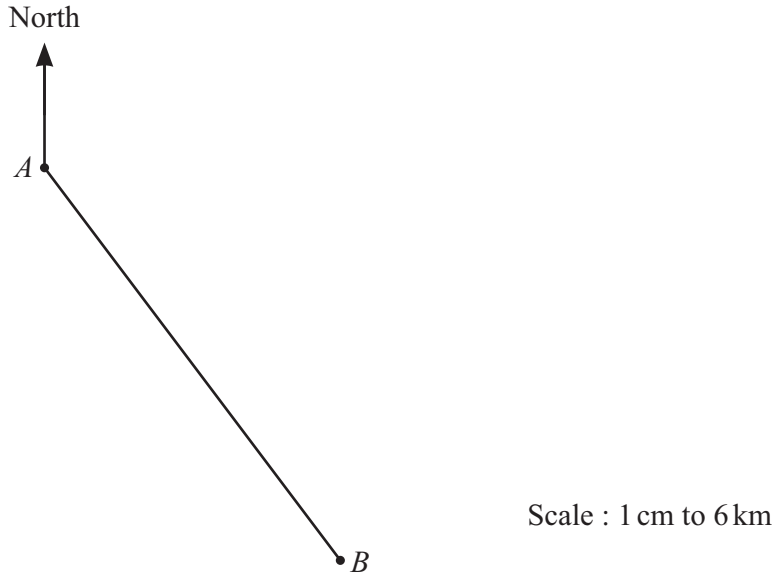

The scale drawing shows the positions of two ships, A and B.
The scale is 1 cm represents 6 km.

(a) Measure the bearing of ship B from ship A.

..... [1]

(b) Find the actual distance between the two ships.

..... km [2]

DO NOT WRITE IN THIS MARGIN

13

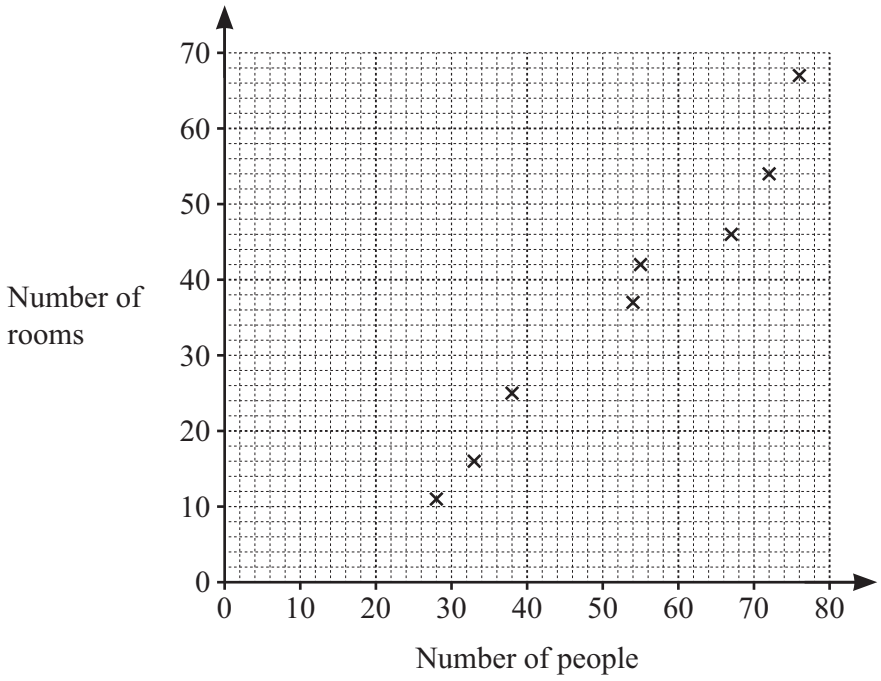

The scatter diagram shows the number of rooms and the number of people in each of eight buildings.

(a) One of the buildings has 67 rooms.

Write down the number of people in this building.

..... [1]

(b) In another building there are 42 people and 33 rooms.

On the scatter diagram, plot this point. [1]

(c) **(i)** On the scatter diagram, draw a line of best fit. [1]

(ii) There are 45 people in a different building.

Find an estimate for the number of rooms in this building.

..... [1]

(d) What type of correlation is shown in the scatter diagram?

..... [1]

DO NOT WRITE IN THIS MARGIN

14

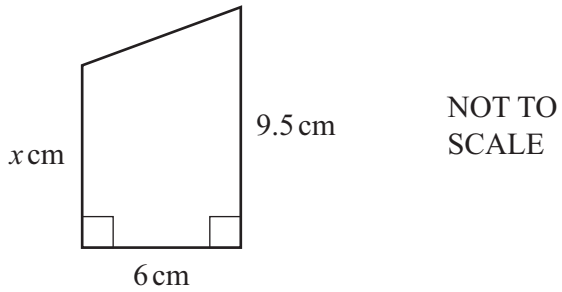

The diagram shows a trapezium.

The area of the trapezium is $42\,\text{cm}^2$.

Calculate the value of x.

$x =$ ..... [2]

15 In a league, teams gain 4 points for each win, 2 points for each draw and bonus points.
A team has x wins, y draws and b bonus points.

Write down an expression, in terms of x, y and b, for the total number of points the team has.

..... [2]

DO NOT WRITE IN THIS MARGIN

16 Dana invests \$3600 at a rate of 3.8% per year compound interest.

Calculate the value of her investment at the end of 5 years.

\$ ..... [2]

17

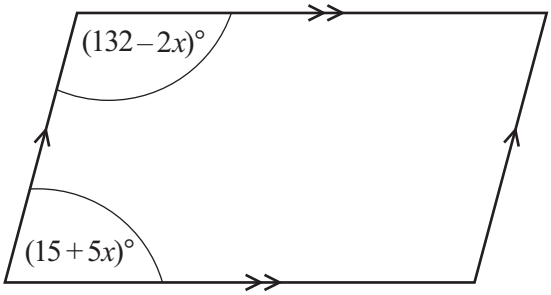

The diagram shows a parallelogram.

NOT TO SCALE

Work out the size of the smallest interior angle of the parallelogram.

..... [4]

DO NOT WRITE IN THIS MARGIN

18 Simplify.

$$\frac{18x^6}{3x^2}$$

..... [2]

19

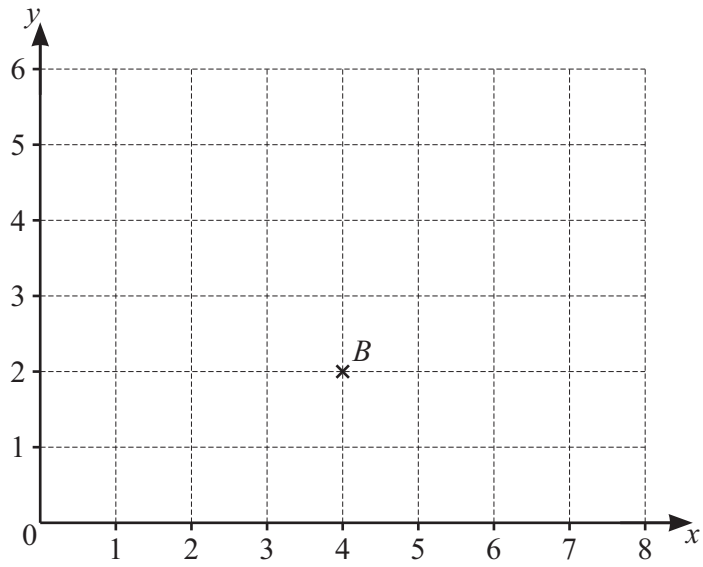

$\overrightarrow{AB} = \begin{pmatrix} 3 \\ -2 \end{pmatrix}$

Mark point A on the grid. [1]

DO NOT WRITE IN THIS MARGIN

20

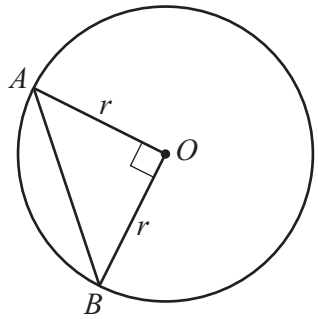

Points A and B lie on a circle, centre O and radius r.

The area of the circle is $120\,\text{cm}^2$.

Find the area of the right-angled triangle AOB.

..... cm^2 [3]

21 **Without using a calculator**, work out $2\frac{3}{4} \times 1\frac{1}{2}$.
You must show all your working and give your answer as a mixed number in its simplest form.

..... [3]

Question 22 is printed on the next page.

DO NOT WRITE IN THIS MARGIN

22 Solve the simultaneous equations.
You must show all your working.

$$2x + 7y = 34$$
$$3x + 5y = 18$$

$x =$ .....

$y =$ ..... [4]

Permission to reproduce items where third-party owned material protected by copyright is included has been sought and cleared where possible. Every reasonable effort has been made by the publisher (UCLES) to trace copyright holders, but if any items requiring clearance have unwittingly been included, the publisher will be pleased to make amends at the earliest possible opportunity.

To avoid the issue of disclosure of answer-related information to candidates, all copyright acknowledgements are reproduced online in the Cambridge Assessment International Education Copyright Acknowledgements Booklet. This is produced for each series of examinations and is freely available to download at www.cambridgeinternational.org after the live examination series.

Cambridge Assessment International Education is part of Cambridge Assessment. Cambridge Assessment is the brand name of the University of Cambridge Local Examinations Syndicate (UCLES), which is a department of the University of Cambridge.

DO NOT WRITE IN THIS MARGIN