**Cambridge Assessment International Education**
Cambridge International General Certificate of Secondary Education (9–1)

| CANDIDATE NAME | |
|---|---|

| CENTRE NUMBER | | | | | | CANDIDATE NUMBER | | | | |
|---|---|---|---|---|---|---|---|---|---|---|

**MATHEMATICS** **0626/03**

Paper 3 (Core) **October/November 2019**

**1 hour 30 minutes**

Candidates answer on the Question Paper.

Additional Materials: Geometrical instruments
Tracing paper (optional)

**READ THESE INSTRUCTIONS FIRST**

Write your centre number, candidate number and name on all the work you hand in.
Write in dark blue or black pen.
You may use an HB pencil for any diagrams or graphs.
Do not use staples, paper clips, glue or correction fluid.
DO **NOT** WRITE IN ANY BARCODES.

Answer **all** questions.
**CALCULATORS MAY NOT BE USED IN THIS PAPER.**
If working is required for any question it must be shown below that question.
If the degree of accuracy is not specified in the question, and if the answer is not exact, give the answer to three significant figures. Give answers in degrees to one decimal place.

At the end of the examination, fasten all your work securely together.
The number of marks is given in brackets [ ] at the end of each question or part question.
The total of the marks for this paper is 84.

This syllabus is regulated for use in England as a Cambridge International Level 1/Level 2 (9–1) Certificate.

This document consists of **19** printed pages and **1** blank page.

DC (SC/SW) 170854/1
© UCLES 2019

Cambridge Assessment International Education

**1** Work out.

**(a)** $148 \div 10$

..... [1]

**(b)** $\sqrt[3]{1000}$

..... [1]

**2** In a sale, all prices are reduced by $\frac{1}{3}$.
Tom buys a jacket in the sale.
The original price of the jacket was £69.

Work out how much Tom pays for the jacket.

£ ..... [2]

**3** **(a)** $T = \frac{3a-4}{2}$

Find the value of $T$ when $a = 6$.

$T =$ ..... [2]

**(b)** $C = 5p - 3q$

Find the value of $C$ when $p = 2$ and $q = -4$.

$C =$ ..... [2]

**4** On the probability scale, mark with a cross (×) the probability of taking, at random,

**(a)**

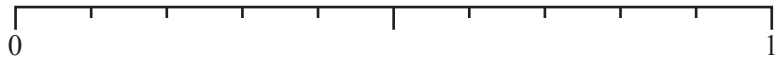

a red apple from a bag containing only green apples,

[1]

**(b)**

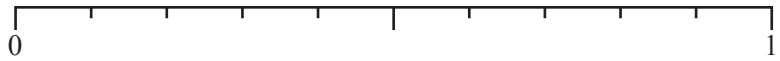

a toffee from a box of 10 sweets containing 3 toffees.

[1]

**5** **(a)**

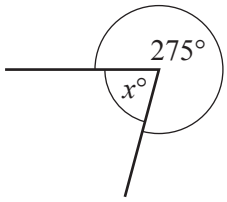


NOT TO SCALE

Find the value of $x$.

$x$ = ..... [1]

**(b)**

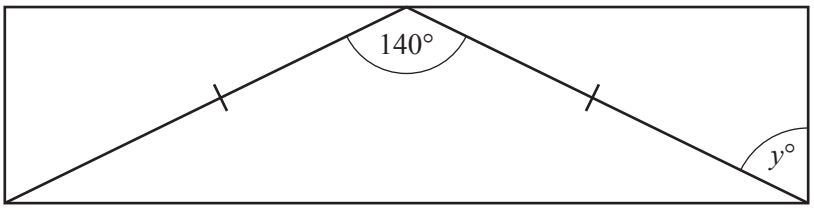


NOT TO SCALE

The diagram shows an isosceles triangle inside a rectangle.

Find the value of $y$.

$y$ = ..... [2]

**6** **(a)** There were 20 825 people at a football match.

Write this number correct to the nearest thousand.

..... [1]

**(b)** The ticket sales for this match were £426 912.
Keira wants to round this value correct to 2 significant figures.

She writes

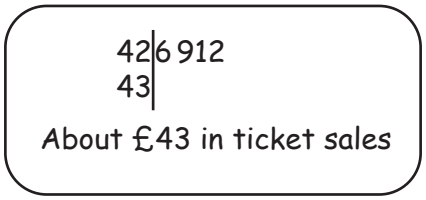


**(i)** Explain the error Keira has made.

.....

..... [1]

**(ii)** Round £426 912 correct to 2 significant figures.

£ ..... [1]

**7**

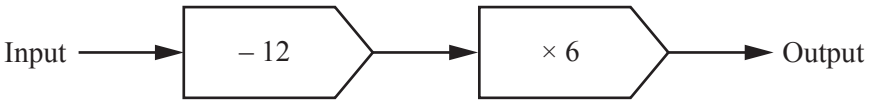

Here is a function machine.

**(a)** Work out the output when the input is $-9$.

..... [2]

**(b)** Work out the input when the output is 30.

..... [2]

**8** The timetable shows part of the Saturday service for the T1 and T2 bus routes.

| Saturday Service | T1 | T2 | T1 | T2 | T1 | T2 |
|---|---|---|---|---|---|---|
| Wood Road | 10 57 | – | 11 27 | – | 11 57 | – |
| Church Street | 11 17 | 11 35 | 11 47 | 12 05 | 12 17 | 12 35 |
| The Grange | – | 11 43 | – | 12 13 | – | 12 43 |
| Charles Street | 11 55 | 12 03 | 12 25 | 12 33 | 12 55 | 13 03 |
| Bus Station | 12 00 | 12 08 | 12 30 | 12 38 | 13 00 | 13 08 |

**(a)** Lee takes the 11 43 bus from The Grange to the bus station.

How long does his journey take?

.....minutes [1]

**(b)** Kim has a meeting in Charles Street at 1.15 pm and needs to take the latest bus possible.
Kim's nearest bus stop is Wood Road.
It takes Kim

- 12 minutes to walk from home to Wood Road bus stop
- 5 minutes to walk from Charles Street bus stop to the meeting place.

What is the latest time Kim can leave home?

..... [2]

**9**

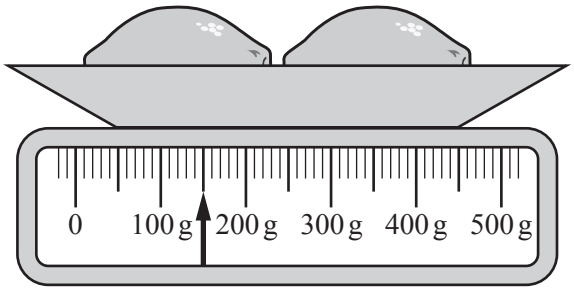


The weighing scale shows the mass of 2 lemons.
The mass of 3 lemons and 1 orange is 365 grams.

Work out the mass of the orange.
State any assumption that you make.

Mass of orange .....g

Assumption ..... [4]

**10** $\mathbf{p} = \begin{pmatrix} 5 \\ 1 \end{pmatrix}$ $\mathbf{q} = \begin{pmatrix} 7 \\ 9 \end{pmatrix}$

**(a)** Find $\mathbf{p} + \mathbf{q}$.

$\begin{pmatrix} \quad \\ \quad \end{pmatrix}$ [1]

**(b)** Find $2\mathbf{p} - \mathbf{q}$.

$\begin{pmatrix} \quad \\ \quad \end{pmatrix}$ [2]

**11** Anya and her son have lunch at a café.
Here is Anya's bill.

| Food and drinks | Cost (£) |
|---|---|
| Fish and chips | 8.50 |
| Chicken penne | 6.50 |
| Coffee | 2.25 |
| Cola | 1.75 |
| Total | |
| Service tip | |
| Amount to pay | |

Anya gives a service tip of 15%.

Complete Anya's bill.

[3]

**12**

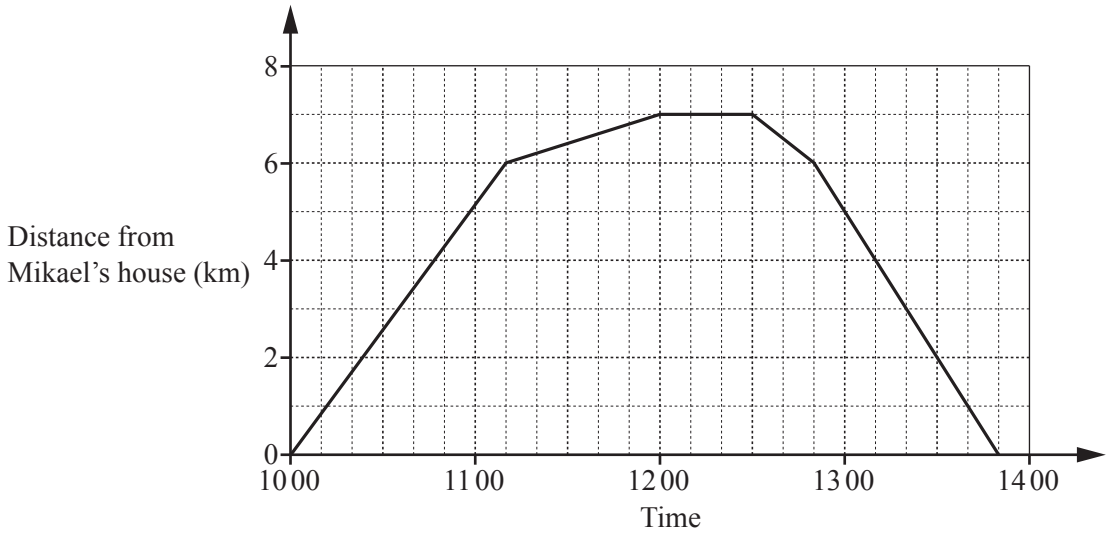

Mikael went for a walk.
He walked along a country path, stopped at a café and then walked home.
The travel graph shows his journey.

**(a)** How far is the café from Mikael's house?

..... km [1]

**(b)** How many minutes did it take Mikael to walk the last kilometre home?

.....minutes [1]

**(c)** For part of his journey, Mikael walked up a steep hill.

Is he more likely to have done this just before or just after he stopped at the café?

Before ☐ After ☐

Explain how you can tell this from the graph.

.....

..... [1]

**13**

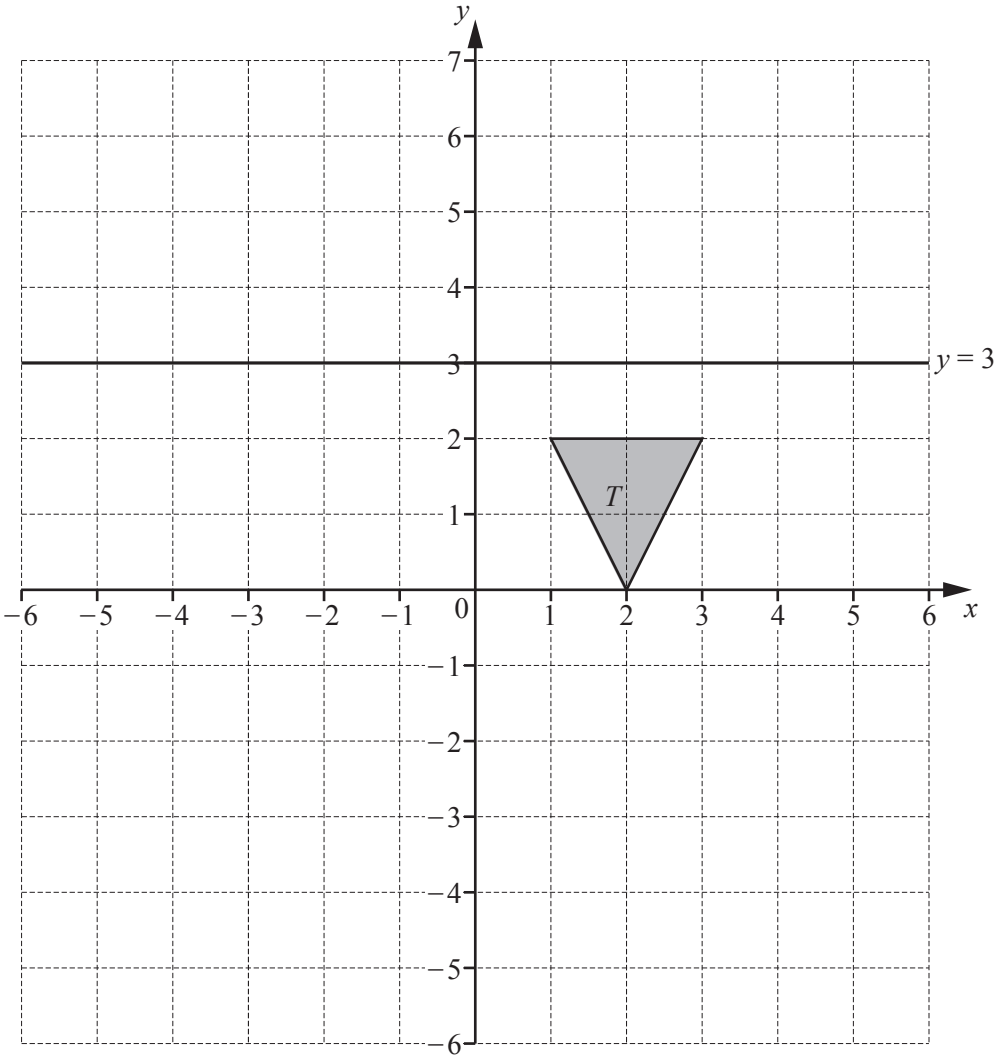


**(a)** On the grid, draw the reflection of triangle $T$ in the line $y = 3$. [1]

**(b)** On the grid, draw the translation of triangle $T$ by the vector $\begin{pmatrix} -6 \\ -4 \end{pmatrix}$. [2]

**14** A company makes drinking glasses.
The company makes 158 boxes of glasses each week.
Each box contains 12 glasses.

Work out the total number of glasses the company makes in 4 weeks.

..... [3]

**15** A traffic camera records the speed, in miles per hour, of 77 vehicles.
The results are shown in the table.

| Speed ($x$ mph) | $30 < x \leqslant 35$ | $35 < x \leqslant 40$ | $40 < x \leqslant 45$ | $45 < x \leqslant 50$ |
|---|---|---|---|---|
| Frequency | 15 | 52 | 8 | 2 |

**(a)**

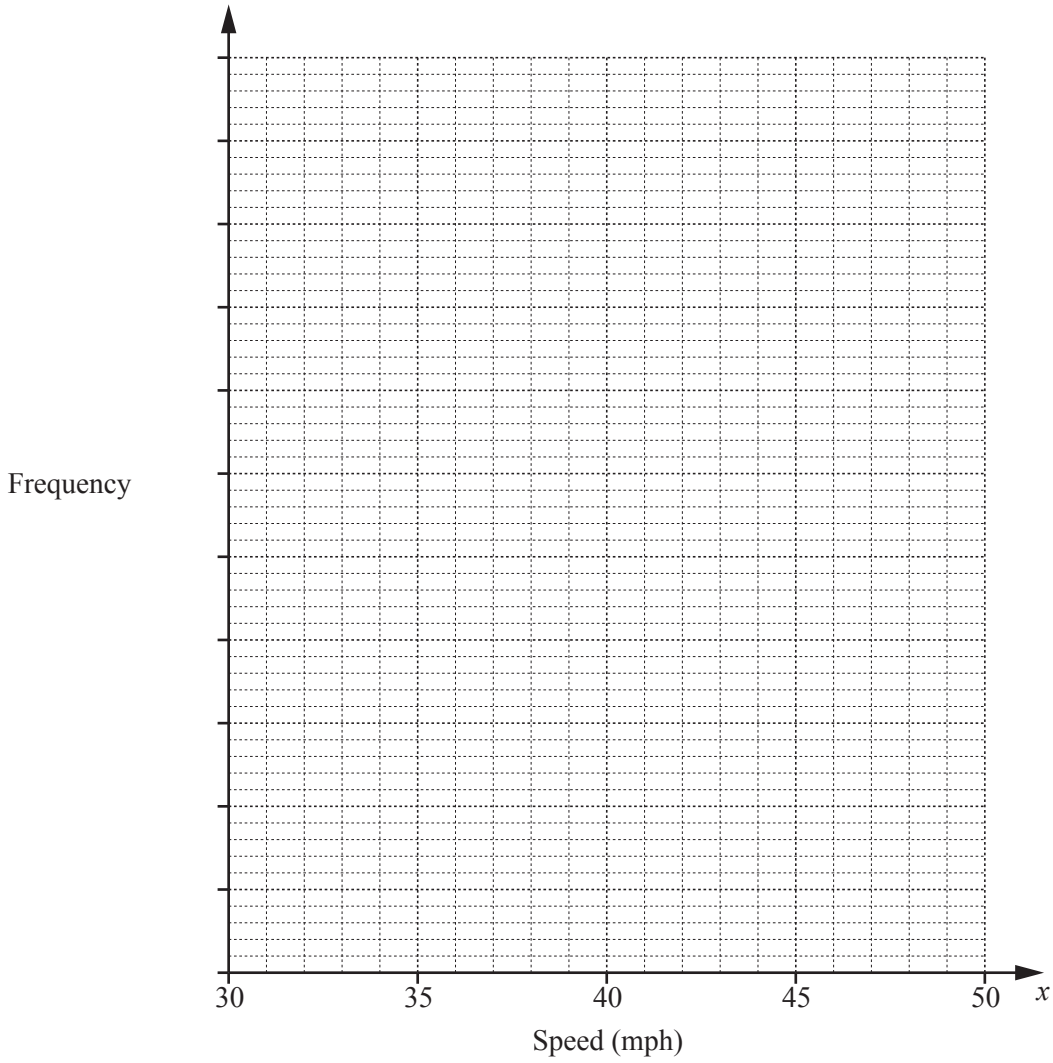

Draw a frequency diagram to show this information.

[3]

**(b)** The probability that a vehicle was travelling faster than the speed limit was $\frac{10}{77}$.

What was the speed limit?

..... mph [1]

**16**

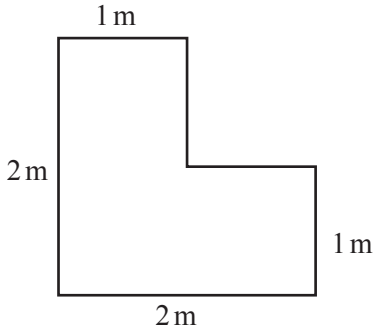


NOT TO SCALE

The diagram shows Joni's garden pond.
The pond is an L shape made from a rectangle and a square.

Joni wants to make a path all around the edge of her pond using square paving slabs.
These slabs measure 50 cm by 50 cm.
She does not want to have any gaps between the slabs.

She sees this information at her local garden centre.

**Paving Slabs**

50 cm by 50 cm

£2.60 each

**Delivery charges**

| You spend | Delivery charge |
|---|---|
| more than £100 | Free |
| £50 to £100 | £5 |
| less than £50 | £15 |

She buys her slabs from this garden centre and has them delivered.

Work out the total amount Joni pays.
You must show your working.

£ ..... [5]

**17** Fran, Sue and Bruce share £9000.
Sue receives 3 times as much as Fran.
Bruce receives 2 times as much as Sue.

How much do they each receive?

Fran £ .....

Sue £ .....

Bruce £ ..... [3]

**18** **(a)** Solve this inequality.

$$3x \leqslant 18$$

..... [1]

**(b)**

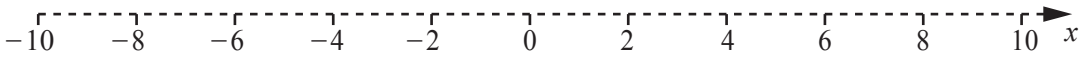

Represent your answer to **part (a)** on the number line.

[1]

**19** Find the reciprocal of $2\frac{3}{4}$ .

..... [2]

© UCLES 2019

**20** **(a)** Write 0.0567 in standard form.

..... [1]

**(b)** Work out $7.3 \times 10^{14} + 2.4 \times 10^{12}$.
Give your answer in standard form.

..... [2]

**21**

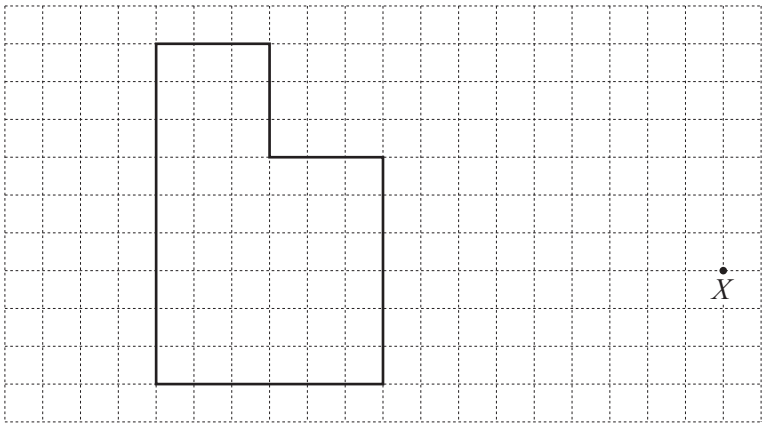


Enlarge this shape by scale factor $\frac{1}{3}$ from the centre of enlargement $X$. [2]

**22** Marcia goes to the supermarket.
She buys

- 1.6 kg of apples at $2k$ pence per kilogram
- 0.8 kg of bananas at $(k+5)$ pence per kilogram.

**(a)** Write down an expression, in terms of $k$, for the cost in pence of Marcia's shopping.
Give your answer in its simplest form.

..... pence [2]

**(b)** The total cost of Marcia's shopping is £2.44.

Find the value of $k$.

$k =$ ..... [2]

**23** Work out.

$$5\frac{7}{9} - \frac{11}{12} \times \frac{2}{3}$$

Give your answer as a mixed number.

..... [3]

**24** Here is a description of triangle *DEF*.

- Side $DE = 8\,\text{cm}$
- Angle $EDF = 42°$
- Side $EF = 6\,\text{cm}$

Two different triangles can be constructed using this description.

Construct accurately these two triangles.

[4]

**25** Find five positive integers which satisfy all four of the following conditions.

- mode = 5
- median = 5
- mean = 6
- range = 7

..... , ..... , ..... , ..... , ..... [3]

**26** Change $\frac{3}{8}$ into a decimal.

..... [2]

© UCLES 2019

**27** Simplify.

**(a)** $x(x-3)-x(x+3)$

..... [2]

**(b)** $\left(x^5\right)^2$

..... [1]

**28** Cylinder $P$ has radius 5 cm and height 4 cm.

Calculate the volume of cylinder $P$.
Give your answer as a multiple of $\pi$.

.....$cm^3$ [2]

© UCLES 2019

**BLANK PAGE**

Permission to reproduce items where third-party owned material protected by copyright is included has been sought and cleared where possible. Every reasonable effort has been made by the publisher (UCLES) to trace copyright holders, but if any items requiring clearance have unwittingly been included, the publisher will be pleased to make amends at the earliest possible opportunity.

To avoid the issue of disclosure of answer-related information to candidates, all copyright acknowledgements are reproduced online in the Cambridge Assessment International Education Copyright Acknowledgements Booklet. This is produced for each series of examinations and is freely available to download at www.cambridgeinternational.org after the live examination series.

Cambridge Assessment International Education is part of the Cambridge Assessment Group. Cambridge Assessment is the brand name of the University of Cambridge Local Examinations Syndicate (UCLES), which itself is a department of the University of Cambridge.

© UCLES 2019