www.PapaCambridge.com

Cambridge IGCSE

**Cambridge International Examinations**
Cambridge International General Certificate of Secondary Education

| | |
|---|---|
| CANDIDATE NAME | |

| | | | | | | | | | | |
|---|---|---|---|---|---|---|---|---|---|---|
| CENTRE NUMBER | | | | | | CANDIDATE NUMBER | | | | |

* 6 2 3 4 3 6 5 2 1 9 *

**MATHEMATICS** **0581/13**

Paper 1 (Core) **October/November 2014**

**1 hour**

Candidates answer on the Question Paper.

Additional Materials: Electronic calculator
Tracing paper (optional)
Geometrical instruments

**READ THESE INSTRUCTIONS FIRST**

Write your Centre number, candidate number and name on all the work you hand in.
Write in dark blue or black pen.
You may use an HB pencil for any diagrams or graphs.
Do not use staples, paper clips, glue or correction fluid.
DO **NOT** WRITE IN ANY BARCODES.

Answer **all** questions.
If working is needed for any question it must be shown below that question.
Electronic calculators should be used.
If the degree of accuracy is not specified in the question, and if the answer is not exact, give the answer to three significant figures. Give answers in degrees to one decimal place.
For $\pi$, use either your calculator value or 3.142.

At the end of the examination, fasten all your work securely together.
The number of marks is given in brackets [ ] at the end of each question or part question.
The total of the marks for this paper is 56.

This document consists of **10** printed pages and **2** blank pages.


© UCLES 2014

www.PapaCambridge.com

**1** Write 0.13 as a fraction.

*Answer* .....

**2** **(a)** Write in figures the number three hundred and four thousand six hundred and twenty.

*Answer(a)* ..... [1]

**(b)** Write your answer to **part (a)** correct to 3 significant figures.

*Answer(b)* ..... [1]

**3**

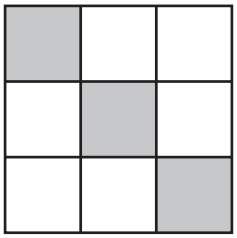

**(a)** Write down the order of rotational symmetry of the diagram.

*Answer(a)* ..... [1]

**(b)** Draw the lines of symmetry on the diagram. [1]

**4** Calculate $\dfrac{9.25 + 26.4}{3.71}$ .

Give your answer correct to 2 decimal places.

*Answer* ..... [2]

© UCLES 2014

www.PapaCambridge.com

**5**

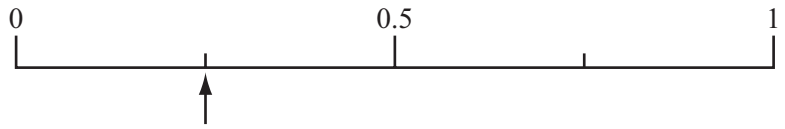

A bag contains 20 counters.
One counter is taken from the bag at random.
The arrow on the probability scale shows the probability that this counter is blue.

**(a)** Work out the number of blue counters in the bag.

*Answer(a)* ..... [1]

**(b)** Find the probability that the counter is **not** blue.

*Answer(b)* ..... [1]

---

**6** The temperature in a freezer is –20.5 °C.

**(a)** The temperature in a fridge is 2.8 °C.

Find the difference between the temperature in the fridge and the temperature in the freezer.

*Answer(a)* ..... °C [1]

**(b)** The temperature in the freezer rises by 5 °C.

Find the temperature in the freezer now.

*Answer(b)* ..... °C [1]

---

**7** Find the value of

**(a)** $\sqrt[3]{2744}$,

*Answer(a)* ..... [1]

**(b)** $6^4$.

*Answer(b)* ..... [1]

---

© UCLES 2014

www.PapaCambridge.com

**8** $\mathbf{m} = \begin{pmatrix} 5 \\ -2 \end{pmatrix}$ $\mathbf{n} = \begin{pmatrix} -3 \\ 6 \end{pmatrix}$

Work out

**(a)** $\mathbf{m} + \mathbf{n}$,

*Answer(a)* $\begin{pmatrix} \quad \\ \quad \end{pmatrix}$ [1]

**(b)** $3\mathbf{n}$.

*Answer(b)* $\begin{pmatrix} \quad \\ \quad \end{pmatrix}$ [1]

---

**9** **Without using a calculator**, work out $\frac{4}{5} - \frac{2}{3}$.
Give your answer as a fraction and show each step of your working.

*Answer* ..... [2]

---

**10** Make $x$ the subject of the formula $y = 6x - 1$.

*Answer* $x =$ ..... [2]

---

© UCLES 2014

www.PapaCambridge.com

**11** Write the following in order of size, smallest first.

$$0.34 \qquad \sqrt{0.6} \qquad 0.6^2 \qquad 0.7^3$$

*Answer* ..... < ..... < ..... < ..... [2]
*smallest*

---

**12** Work out $4 \times 10^{-5} \times 6 \times 10^{12}$.
Give your answer in standard form.

*Answer* ..... [2]

---

**13** The four sector angles in a pie chart are $2x°$, $3x°$, $4x°$ and $90°$.

Find the value of $x$.

*Answer* $x$ = ..... [2]

---

**14** A train takes 65 minutes to travel 52 km.

Calculate the average speed of the train in kilometres per hour.

*Answer* ..... km/h [2]

---

© UCLES 2014

www.PapaCambridge.com

**15** **(a)** A parcel is in the shape of a cuboid of length 18 cm, width 10 cm and height 8 cm.

Calculate the volume of the parcel.

*Answer(a)* ..... $cm^3$ [2]

**(b)** The mass of the parcel is 1.7 kilograms.

Change 1.7 kilograms to grams.

*Answer(b)* ..... g [1]

---

**16** **(a)** Simplify.

$5j + 2k + j - 3k$

*Answer(a)* ..... [2]

**(b)** Factorise.

$5p + 10$

*Answer(b)* ..... [1]

---

**17** **(a)** Paolo thinks of a number.
It has two digits.
It is a common factor of 36 and 48.

Write down Paolo's number.

*Answer(a)* ..... [1]

**(b)** Maria thinks of a number.
It has two digits.
It is a common multiple of 15 and 20.

Write down Maria's number.

*Answer(b)* ..... [1]

**(c)** Kemar thinks of a number.
It is between 1 and 2.
It is an irrational number.

Write down a number he could be thinking of.

*Answer(c)* ..... [1]

---

© UCLES 2014

www.PapaCambridge.com

**18** Solve the equation.

$$\frac{2x + 5}{3} = 8$$

*Answer* $x$ = ..... [3]

---

**19**

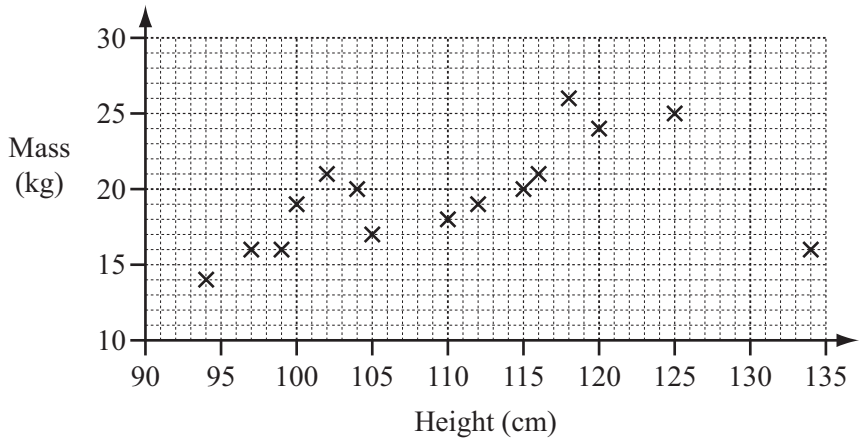

The scatter diagram shows the heights and masses of some five-year-old boys.

**(a)** The height of one of the boys is likely to have been recorded incorrectly.

Write down the mass of this boy.

*Answer(a)* ..... kg [1]

**(b)** What type of correlation does the scatter diagram show?

*Answer(b)* ..... [1]

**(c)** **(i)** Draw a line of best fit on the scatter diagram. [1]

**(ii)** Another boy had a height of 108 cm.
His mass was not recorded.

Use your line of best fit to estimate the boy's mass.

*Answer(c)*(ii) ..... kg [1]

---

© UCLES 2014

www.PapaCambridge.com

**20**

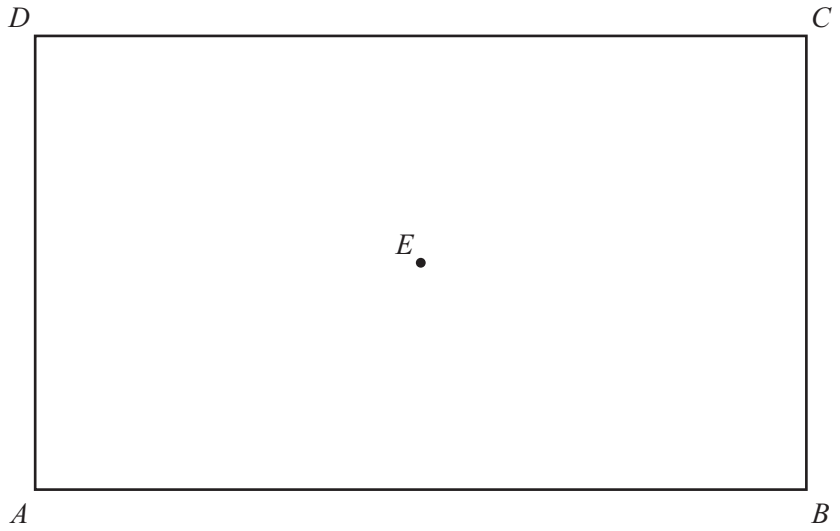


**(a)** Draw the locus of the points which are 3 cm from *E*. [1]

**(b)** **Using a straight edge and compasses only**, construct the bisector of angle *DCB*. [2]

**(c)** Shade the region which is

- less than 3 cm from *E*

and

- nearer to *CB* than to *CD*. [1]

© UCLES 2014

www.PapaCambridge.com

**21**

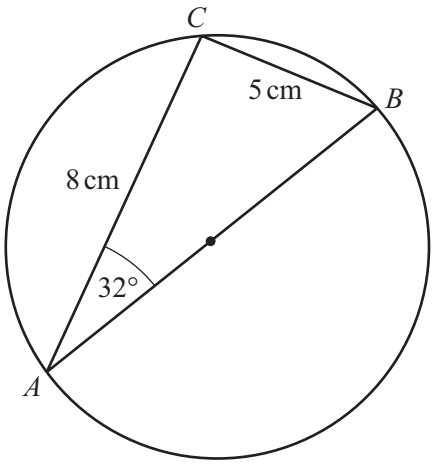


NOT TO SCALE

*A*, *B* and *C* lie on a circle with diameter *AB*.
Angle *CAB* = 32°, *AC* = 8 cm and *BC* = 5 cm.

**(a)** Work out the size of angle *CBA*.

*Answer(a)* Angle *CBA* = ..... [2]

**(b)** Work out the length of *AB*.

*Answer(b)* *AB* = ..... cm [2]

© UCLES 2014

www.PapaCambridge.com

**22**

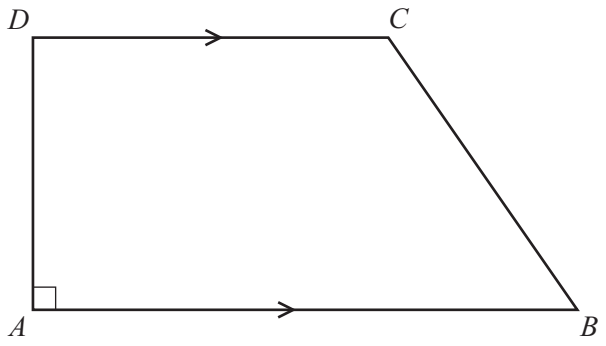

This is an accurate drawing of quadrilateral *ABCD*.

**(a)** Write down the mathematical name for quadrilateral *ABCD*.

*Answer(a)* ..... [1]

**(b)** Measure the size of the acute angle.

*Answer(b)* ..... [1]

**(c)** By taking suitable measurements from the diagram, work out the area of *ABCD*.

*Answer(c)* ..... $cm^2$ [3]

© UCLES 2014

BLANK PAGE

www.PapaCambridge.com

© UCLES 2014

**BLANK PAGE**

www.PapaCambridge.com

Permission to reproduce items where third-party owned material protected by copyright is included has been sought and cleared where possible. Every reasonable effort has been made by the publisher (UCLES) to trace copyright holders, but if any items requiring clearance have unwittingly been included the publisher will be pleased to make amends at the earliest possible opportunity.

Cambridge International Examinations is part of the Cambridge Assessment Group. Cambridge Assessment is the brand name of University of Cambridge Local Examinations Syndicate (UCLES), which is itself a department of the University of Cambridge.

© UCLES 2014