Centre Number	Candidate Number	Name

www.PapaCambridge.com

CAMBRIDGE INTERNATIONAL EXAMINATIONS
International General Certificate of Secondary Education

PHYSICAL SCIENCE **0652/01**

Paper 1 Multiple Choice

May/June 2003

45 minutes

Additional Materials: Multiple Choice Answer Sheet
Soft clean eraser
Soft pencil (type B or HB is recommended)

READ THESE INSTRUCTIONS FIRST

Write in soft pencil.
Do not use staples, paper clips, highlighters, glue or correction fluid.
Write your name, Centre number and candidate number on the answer sheet in the spaces provided unless this has been done for you.

There are **forty** questions on this paper. Answer **all** questions. For each question there are four possible answers **A**, **B**, **C**, and **D**.
Choose the **one** you consider correct and record your choice in **soft pencil** on the separate answer sheet.

Read the instructions on the Answer Sheet very carefully.

Each correct answer will score one mark. A mark will not be deducted for a wrong answer.
Any rough working should be done in this booklet.
A copy of the Periodic Table is printed on page 20.

This document consists of **18** printed pages and **2** blank pages.

UNIVERSITY of CAMBRIDGE

www.PapaCambridge.com

1

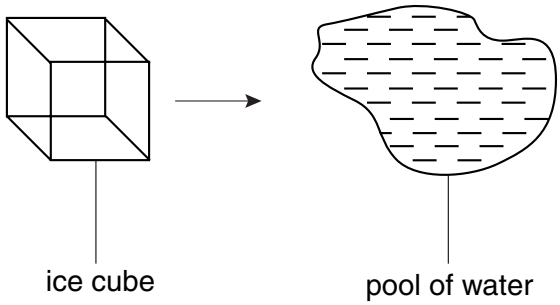

An ice cube is left on a warm table.

What happens to the molecules of water in the ice cube?

A The molecules condense.

B The molecules dissolve.

C The molecules gain energy.

D The molecules lose energy.

2

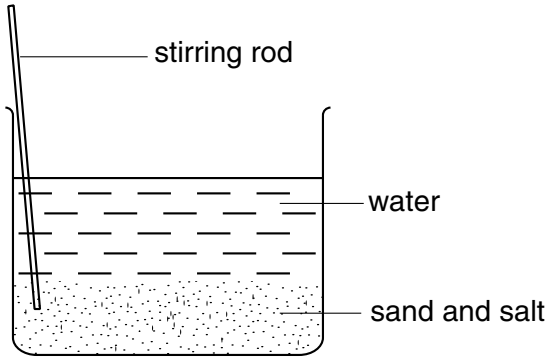

The diagram shows the first step in separating sand from salt.

What is the next step?

A evaporate the water

B filter the mixture

C freeze the mixture

D make a chromatogram

www.PapaCambridge.com

3 The table shows what some students wrote about the electrical charges on the p n atom.

Which student was correct?

student	proton	electron	neutron
A	+1	0	–1
B	+1	–1	0
C	0	+1	–1
D	–1	+1	0

4 The table shows the nucleon numbers and proton numbers of the atoms of some elements.

nucleon number	35	37	40	39	40
proton number	17	17	18	19	19

How many are atoms of non-metallic elements?

A 1 **B** 2 **C** 3 **D** 4

5 An ionic compound is likely to

A be a gas.

B be coloured.

C conduct electricity when molten.

D react vigorously with water.

www.PapaCambridge.com

6

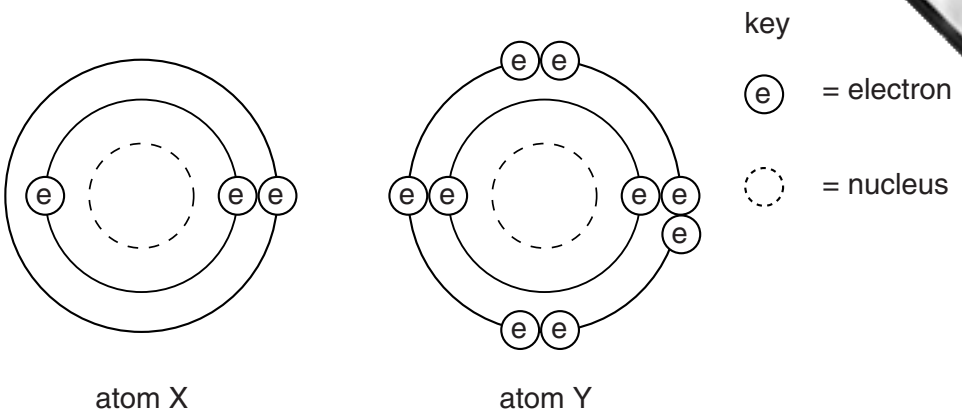

The electronic structures of atoms X and Y are shown.

X and Y react to form an ionic compound.

What is the formula of the compound?

A XY

B XY_3

C XY_7

D X_7Y

7

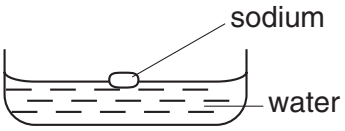

When sodium reacts with water, a solution and a gas are produced.

The solution is tested with litmus paper and the gas is tested with a splint.

What happens to the litmus paper and to the splint?

	litmus paper	splint
A	blue to red	glowing splint relights
B	blue to red	lighted splint ‘pops’
C	red to blue	glowing splint relights
D	red to blue	lighted splint ‘pops’

www.PapaCambridge.com

8 Which of hydrogen and uranium form oxides when used as a source of energy?

	hydrogen	uranium
A	✓	✓
B	✓	✗
C	✗	✓
D	✗	✗

9 A piece of zinc is placed in dilute sulphuric acid.

Which change slows down the speed of reaction?

A adding a catalyst

B adding water

C heating the acid

D powdering the zinc

10 A spark can cause a mixture of hydrogen and air to explode.

$$2H_2 + O_2 \longrightarrow 2H_2O$$

Which two terms apply to this explosion of hydrogen?

	the reaction is	the hydrogen is
A	endothermic	oxidised
B	endothermic	reduced
C	exothermic	oxidised
D	exothermic	reduced

www.PapaCambridge.com

11

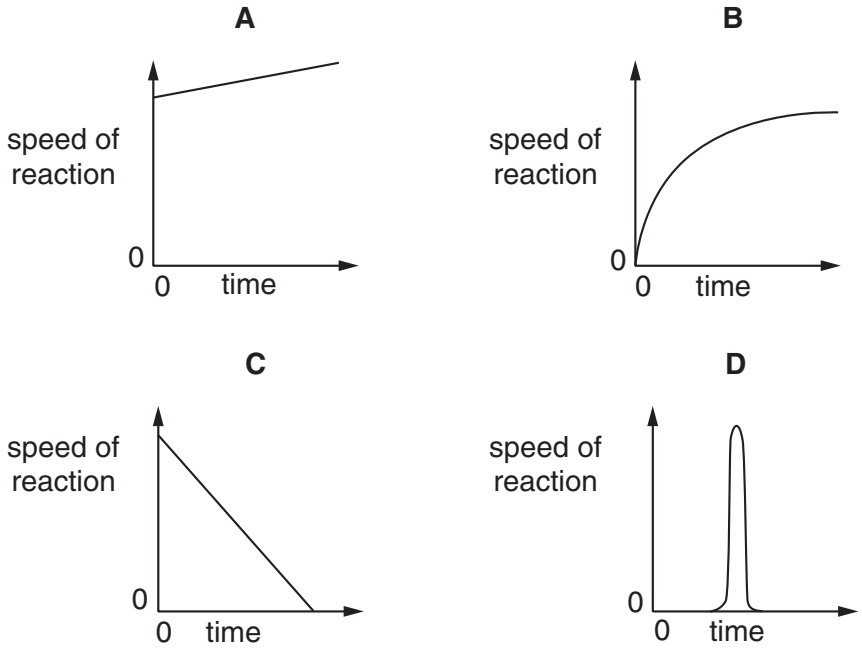

Which graph could represent the explosive combustion of methane?

12 Which of the following are properties of the oxides of most non-metals?

	property 1	property 2
A	acidic	covalent
B	acidic	ionic
C	basic	covalent
D	basic	ionic

13 Aqueous ammonia is added to solutions containing the ions of four metals.

aluminium copper(II) iron(III) zinc

Which of these ions give a coloured precipitate?

	aluminium	copper(II)	iron(III)	zinc
A	✓	✗	✗	✓
B	✓	✗	✓	✗
C	✗	✓	✗	✓
D	✗	✓	✓	✗

www.PapaCambridge.com

14 Which of the following is the pH value of an alkaline solution?

A 3 **B** 5 **C** 7 **D** 9

15 An element **X** has the two properties listed.

1 It acts as a catalyst.

2 It forms colourless ions.

Which of these properties suggest that **X** is a transition element?

	property 1	property 2
A	✓	✓
B	✓	✗
C	✗	✓
D	✗	✗

16

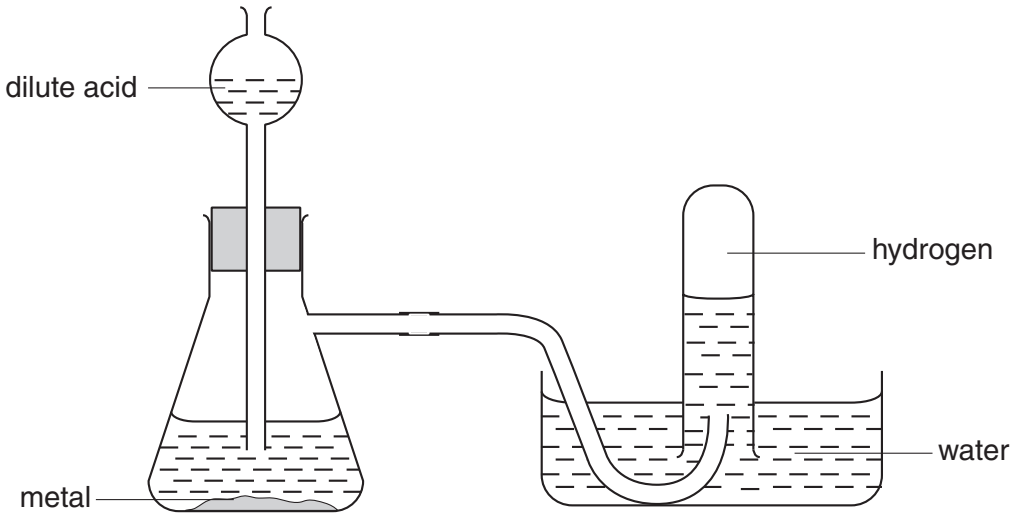

The diagram shows a method of making hydrogen.

Which acid and metal would be suitable and safe for this method?

	metal	acid
A	copper	hydrochloric acid
B	copper	sulphuric acid
C	sodium	hydrochloric acid
D	zinc	sulphuric acid

www.PapaCambridge.com

17 Rust can be removed from pieces of iron by using hydrochloric acid.

This is possible because rust is

A an alloy.

B a metal oxide.

C a red-brown solid.

D soluble in water.

18 In an experiment, incomplete combustion of ethanol occurs.

Which gases may be present in the products?

A carbon dioxide, carbon monoxide and hydrogen

B carbon dioxide, carbon monoxide and water

C carbon dioxide, hydrogen and water

D carbon monoxide, hydrogen and water

19 Methanol and ethanol are <u>both liquids</u>.

They <u>both burn</u> with a blue flame to <u>produce carbon dioxide and water</u>.

<u>Both contain the functional group —O—H</u>.

Which of the <u>underlined</u> words shows that methanol and ethanol are members of the same homologous series?

A both burn

B both liquids

C both contain the functional group —O—H

D produce carbon dioxide and water

www.PapaCambridge.com

20

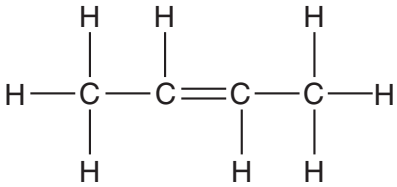

Compound **X** has the structure shown.

Which reactions does **X** show?

	addition of hydrogen	addition polymerisation
A	✓	✓
B	✓	✗
C	✗	✓
D	✗	✗

21

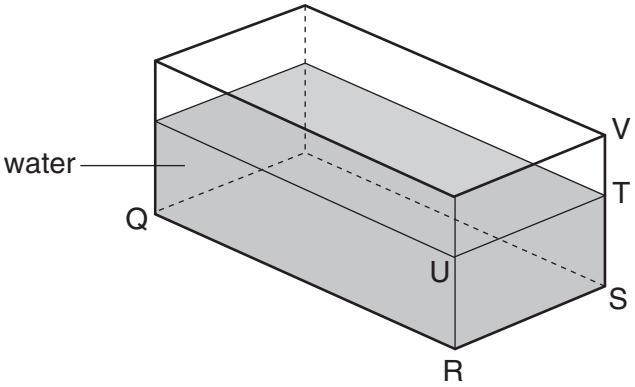

A glass tank contains some water.

The length QR and the width RS of the tank are known.

What other distance needs to be measured in order to be able to calculate the volume of the water?

A ST **B** SV **C** TU **D** TV

www.PapaCambridge.com

22 A tunnel has a length of 50 km. A car takes 20 min to travel between the two ends of t

What is the average speed of the car?

A 2.5 km / h

B 16.6 km / h

C 150 km / h

D 1000 km / h

23 Which statement is correct?

A Mass is a force, measured in kilograms.

B Mass is a force, measured in newtons.

C Weight is a force, measured in kilograms.

D Weight is a force, measured in newtons.

24

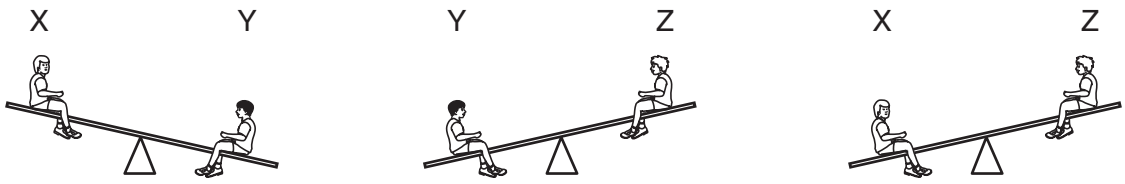

Three children, X, Y and Z, are using a see-saw to compare their weights.

Which line in the table shows the correct order of the children's weights?

	heaviest ⟷		lightest
A	X	Y	Z
B	X	Z	Y
C	Y	X	Z
D	Y	Z	X

www.PapaCambridge.com

25

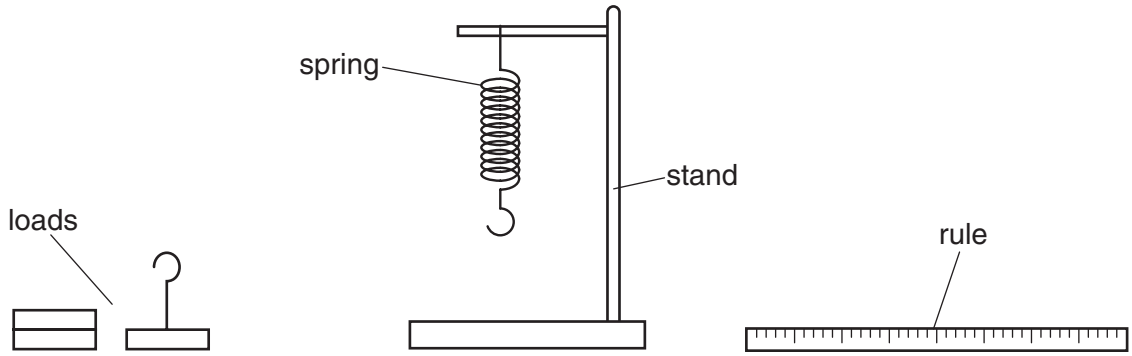

A spring is suspended from a stand. Loads are added and the extensions are measu

Which graph shows the result of plotting extension against load?

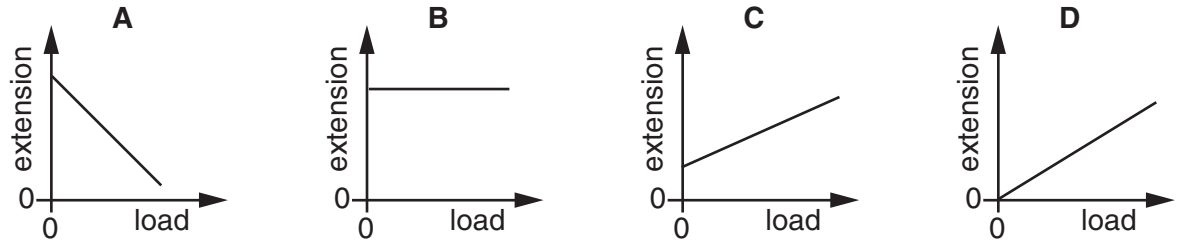

26 What is the source of the energy converted by a hydro-electric power station?

A hot rocks

B falling water

C oil

D waves

27 A labourer on a building site lifts heavy concrete blocks onto a lorry. Lighter blocks are now lifted the same distance in the same time.

What happens to the work done in lifting each block and the power exerted by the labourer?

	work done in lifting each block	power exerted by labourer
A	decreases	decreases
B	decreases	remains the same
C	increases	increases
D	remains the same	increases

www.PapaCambridge.com

28 A person holds a glass beaker in one hand and fills it quickly with hot water. It ta[illegible]l seconds before his hand starts to feel the heat.

Why is there this delay?

A Glass is a poor conductor of heat.

B Glass is a good conductor of heat.

C Water is a poor conductor of heat.

D Water is a good conductor of heat.

29 What causes refraction when light travels from air into glass?

A The amplitude of the light waves changes.

B The colour of the light changes.

C The frequency of the light waves changes.

D The speed of the light changes.

30 A woman tunes her radio to a station broadcasting on 200 m.

What does the 200 m tell her about the radio wave?

A its amplitude

B its frequency

C its speed

D its wavelength

www.PapaCambridge.com

31 Which diagram correctly shows rays passing through a camera lens?

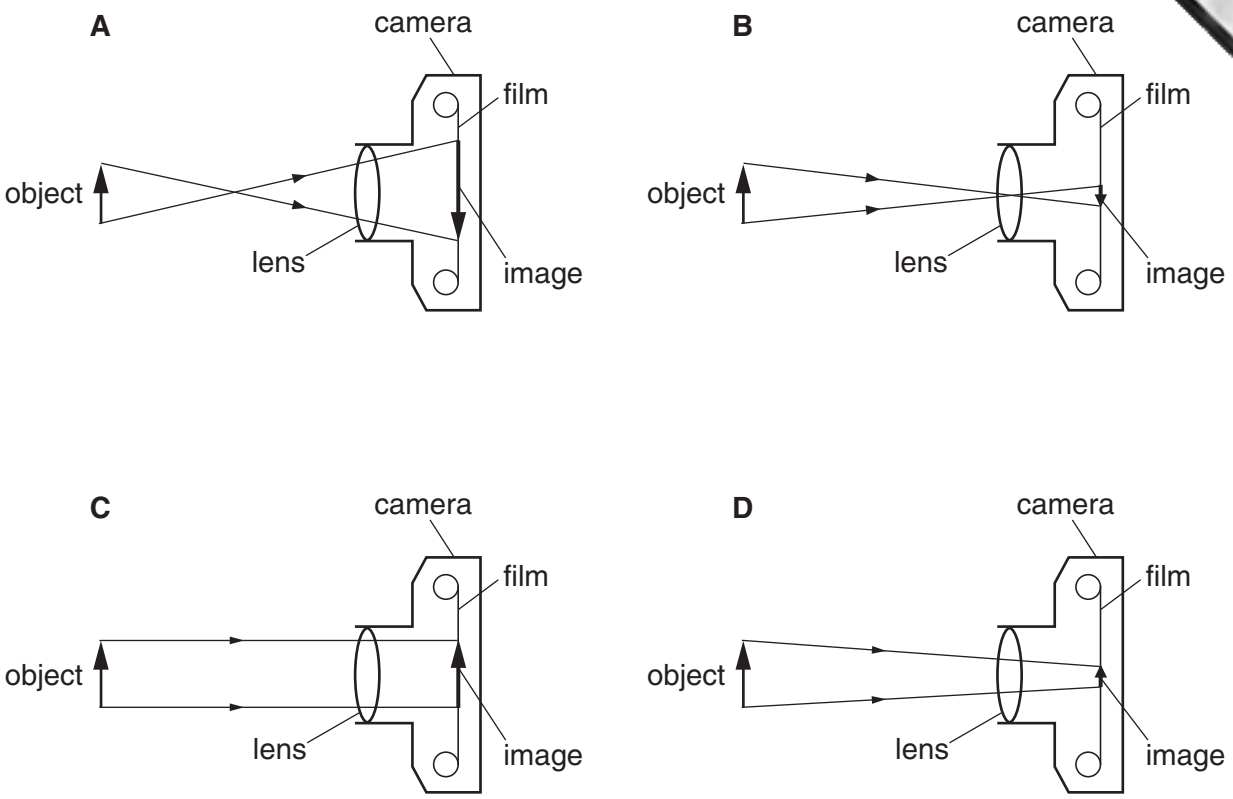

32

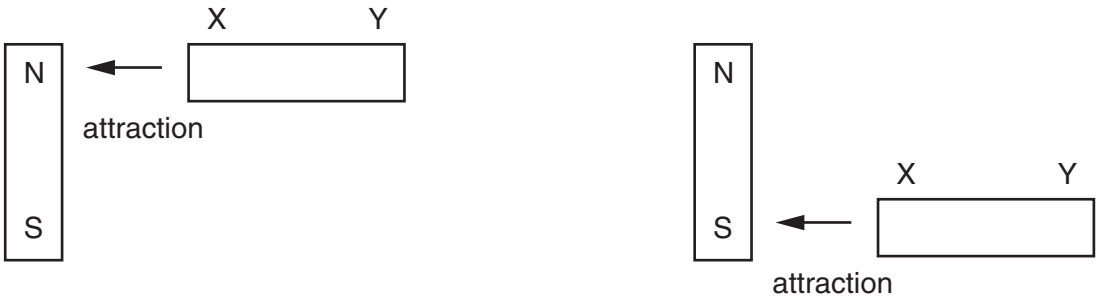

A metal rod XY is placed near a magnet. End X is attracted when it is placed near to the north pole of the magnet, and also when it is placed near to the south pole.

How does end Y behave when it is placed, in turn, near to the two poles of the magnet?

	Y near north pole	Y near south pole
A	attraction	attraction
B	attraction	repulsion
C	repulsion	attraction
D	repulsion	repulsion

www.PapaCambridge.com

33

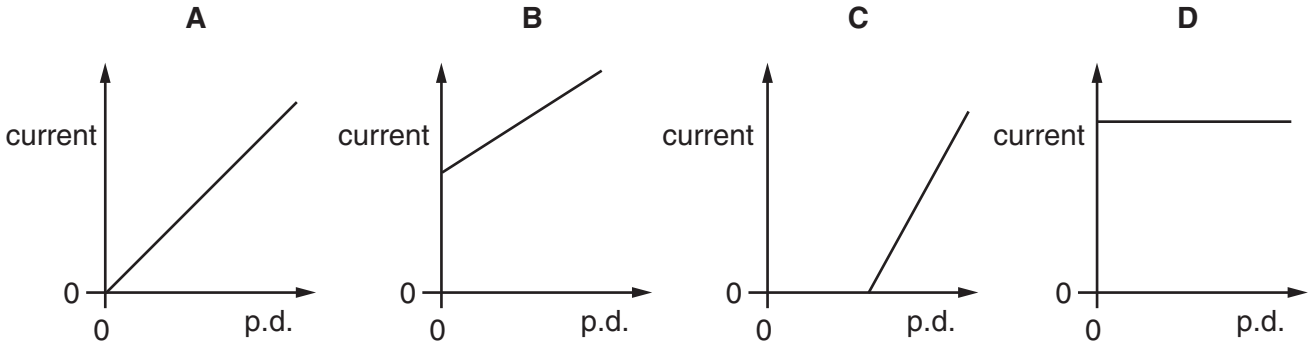

When the potential difference (p.d.) across a piece of resistance wire is changed, the current through the wire also changes.

The temperature of the wire is kept the same.

Which graph shows how the p.d. and current are related?

34

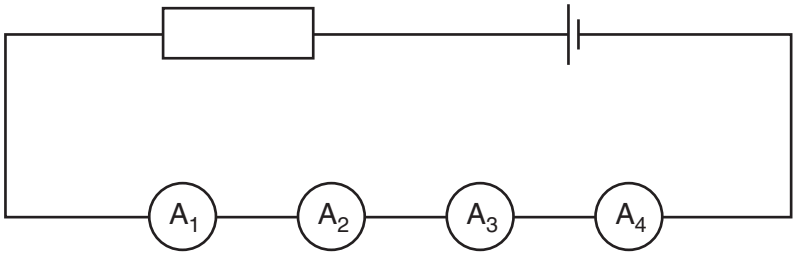

Two faulty ammeters and two perfect ammeters are connected in series in the circuit shown.

The readings on the ammeters are

A_1 2.9 A

A_2 3.1 A

A_3 3.1 A

A_4 3.3 A

Which two ammeters are faulty?

A A_1 and A_2 **B** A_1 and A_4 **C** A_2 and A_3 **D** A_3 and A_4

35

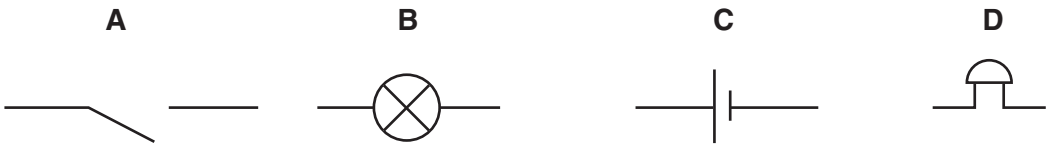

Which electrical component would not normally be found in a battery-operated torch (flashlight)?

www.PapaCambridge.com

36 A student makes four circuits.

In which circuit are both lamps protected by the fuse?

A

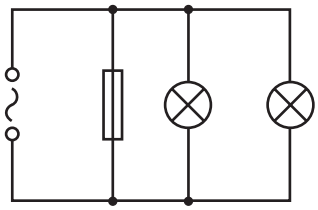

B

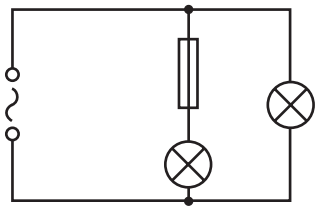

C

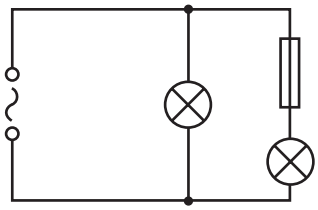

D

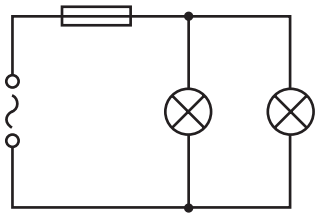

37 Four lamps are labelled ‘60 W 240 V’.

In which circuit are the lamps connected so that they all work at normal brightness?

A

240 V

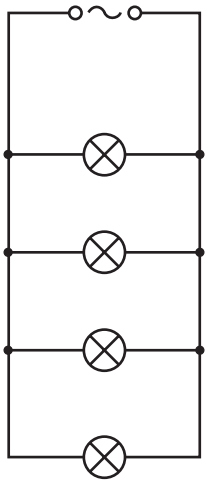

B

240 V

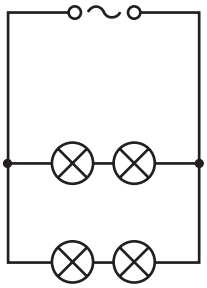

C

240 V

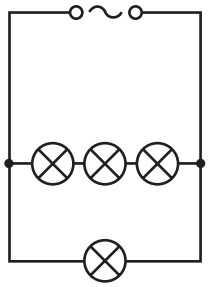

D

240 V

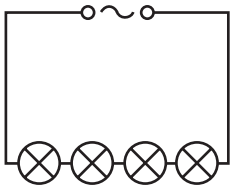

www.PapaCambridge.com

38

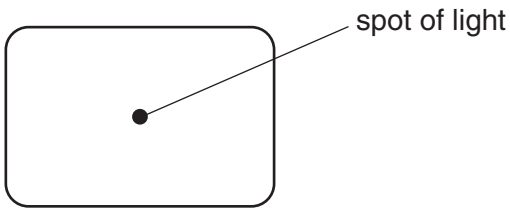

The diagram below shows the screen of a cathode-ray oscilloscope tube.

The tube is placed between a pair of charged plates.

Which diagram shows the new position of the spot?

A

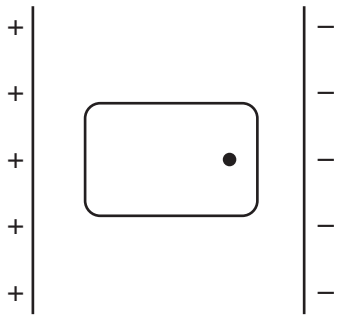

B

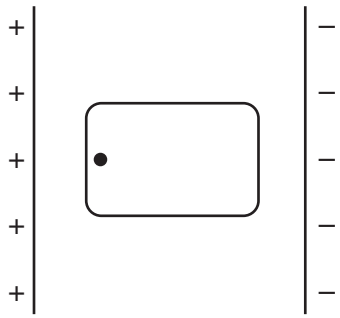

C

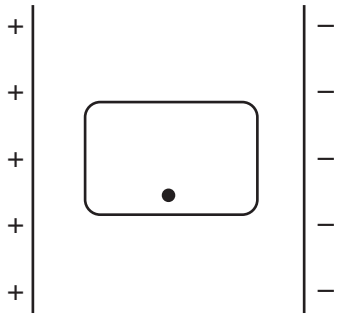

D

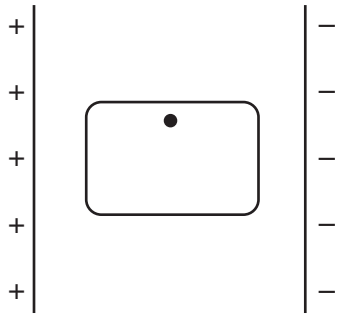

39 Which type of radiation can be stopped by a sheet of paper?

A α-particles

B β-particles

C γ-rays

D X-rays

www.PapaCambridge.com

40 The half-life of a radioactive substance is 5 hours. A sample is tested and found to c[illegible]g of the substance.

How much of the substance was present in the sample 20 hours before the sample was teste[illegible]

A 0.03 g

B 0.12 g

C 1.92 g

D 7.68 g

BLANK PAGE

www.PapaCambridge.com

BLANK PAGE

www.PapaCambridge.com

DATA SHEET
The Periodic Table of the Elements

Group

I	II											III	IV	V	VI	VII	0
							1 **H** Hydrogen 1										4 **He** Helium 2
7 **Li** Lithium	9 **Be** Beryllium 4											11 **B** Boron 5	12 **C** Carbon 6	14 **N** Nitrogen 7	16 **O** Oxygen 8	19 **F** Fluorine 9	20 **Ne** Neon 10
23 **Na** Sodium	24 **Mg** Magnesium 12											27 **Al** Aluminium 13	28 **Si** Silicon 14	31 **P** Phosphorus 15	32 **S** Sulphur 16	35.5 **Cl** Chlorine 17	40 **Ar** Argon 18
39 **K** otassium	40 **Ca** Calcium 20	45 **Sc** Scandium 21	48 **Ti** Titanium 22	51 **V** Vanadium 23	52 **Cr** Chromium 24	55 **Mn** Manganese 25	56 **Fe** Iron 26	59 **Co** Cobalt 27	59 **Ni** Nickel 28	64 **Cu** Copper 29	65 **Zn** Zinc 30	70 **Ga** Gallium 31	73 **Ge** Germanium 32	75 **As** Arsenic 33	79 **Se** Selenium 34	80 **Br** Bromine 35	84 **Kr** Krypton 36
85 **Rb** Rubidium	88 **Sr** Strontium 38	89 **Y** Yttrium 39	91 **Zr** Zirconium 40	93 **Nb** Niobium 41	96 **Mo** Molybdenum 42	**Tc** Technetium 43	101 **Ru** Ruthenium 44	103 **Rh** Rhodium 45	106 **Pd** Palladium 46	108 **Ag** Silver 47	112 **Cd** Cadmium 48	115 **In** Indium 49	119 **Sn** Tin 50	122 **Sb** Antimony 51	128 **Te** Tellurium 52	127 **I** Iodine 53	131 **Xe** Xenon 54
133 **Cs** Caesium	137 **Ba** Barium 56	139 **La** Lanthanum 57 *	178 **Hf** Hafnium 72	181 **Ta** Tantalum 73	184 **W** Tungsten 74	186 **Re** Rhenium 75	190 **Os** Osmium 76	192 **Ir** Iridium 77	195 **Pt** Platinum 78	197 **Au** Gold 79	201 **Hg** Mercury 80	204 **Tl** Thallium 81	207 **Pb** Lead 82	209 **Bi** Bismuth 83	**Po** Polonium 84	**At** Astatine 85	**Rn** Radon 86
Fr Francium	226 **Ra** Radium 88	227 **Ac** Actinium 89 †															

140 **Ce** Cerium 58	141 **Pr** Praseodymium 59	144 **Nd** Neodymium 60	**Pm** Promethium 61	150 **Sm** Samarium 62	152 **Eu** Europium 63	157 **Gd** Gadolinium 64	159 **Tb** Terbium 65	162 **Dy** Dysprosium 66	165 **Ho** Holmium 67	167 **Er** Erbium 68	169 **Tm** Thulium 69	173 **Yb** Ytterbium 70	175 **Lu** Lutetium 71
232 **Th** Thorium 90	**Pa** Protactinium 91	238 **U** Uranium 92	**Np** Neptunium 93	**Pu** Plutonium 94	**Am** Americium 95	**Cm** Curium 96	**Bk** Berkelium 97	**Cf** Californium 98	**Es** Einsteinium 99	**Fm** Fermium 100	**Md** Mendelevium 101	**No** Nobelium 102	**Lr** Lawr 10

3-71 Lanthanoid series
0-103 Actinoid series

a **X** b	a = relative atomic mass X = atomic symbol b = proton (atomic) number

The volume of one mole of any gas is 24 dm^3 at room temperature and pressure (r.t.p.).

www.PapaCambridge.com