www.PapaCambridge.com

UNIVERSITY OF CAMBRIDGE INTERNATIONAL EXAMINATIONS
International General Certificate of Secondary Education

PHYSICAL SCIENCE **0652/01**

Paper 1 Multiple Choice

October/November 2005

45 minutes

Additional Materials: Multiple Choice Answer Sheet
Soft clean eraser
Soft pencil (type B or HB is recommended)

READ THESE INSTRUCTIONS FIRST

Write in soft pencil.
Do not use staples, paper clips, highlighters, glue or correction fluid.
Write your name, Centre number and candidate number on the answer sheet in the spaces provided unless this has been done for you.

There are **forty** questions on this paper. Answer **all** questions.
For each question there are four possible answers **A**, **B**, **C** and **D**. Choose the **one** you consider correct and record your choice in **soft pencil** on the separate answer sheet.

Read the instructions on the answer sheet very carefully.

Each correct answer will score one mark. A mark will not be deducted for a wrong answer.
Any rough working should be done in this booklet.
A copy of the Periodic Table is printed on page 20.

This document consists of **17** printed pages and **3** blank pages.

© UCLES 2005

www.PapaCambridge.com

1 Which method would be most suitable for obtaining a sample of pure water from aqu[illegible] chloride?

A chromatography

B distillation

C electrolysis

D precipitation

2 A gaseous mixture contains hydrogen and helium.

Which diagram best represents this mixture?

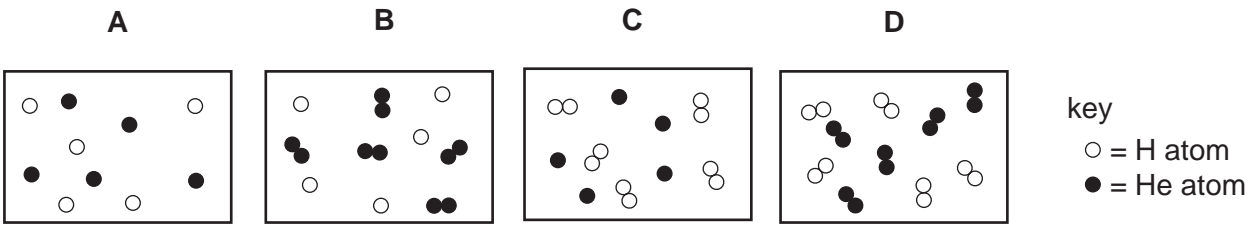

3 Which element is a metal?

A barium, Ba

B helium, He

C selenium, Se

D tellurium, Te

4 What are the nucleon numbers for carbon and magnesium?

	carbon	magnesium
A	6	12
B	6	24
C	12	12
D	12	24

www.PapaCambridge.com

5

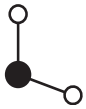

A model of a molecule is shown.

Which molecule could this be?

A ammonia

B hydrogen chloride

C methane

D water

6

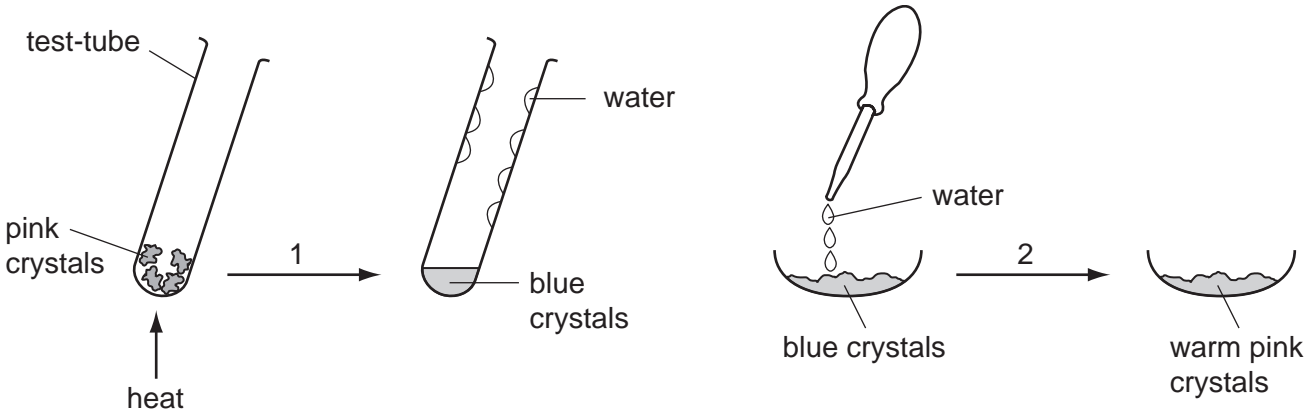

The diagrams show the changes that occur in an experiment on some pink crystals.

Which changes are exothermic?

A 1 only

B 2 only

C both 1 and 2

D neither 1 nor 2

www.PapaCambridge.com

7

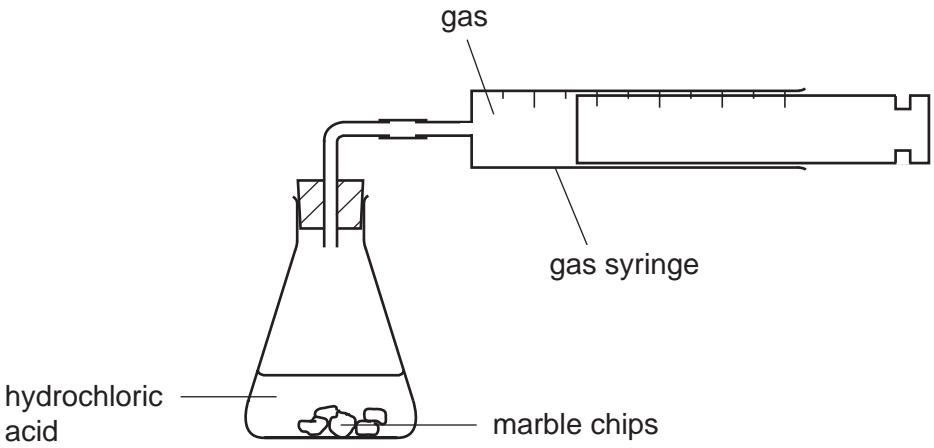

A 1 g sample of marble chips reacts with an excess of 1 mol / dm^3 hydrochloric acid, a

A measured volume of gas is collected in 60 seconds.

The experiment is repeated using 2 g of marble chips and an excess of 2 mol / dm^3 hydrochloric acid.

How long does it take for the **same** volume of gas to be collected?

A 30 s **B** 60 s **C** 120 s **D** 240 s

8 Which reaction is an example of neutralisation?

A $KMnO_4(s) + H_2O(l) \rightarrow KMnO_4(aq)$

B $2Na(s) + Cl_2(g) \rightarrow 2NaCl(s)$

C $PbBr_2(l) \rightarrow Pb(s) + Br_2(g)$

D $H_2SO_4(aq) + CuO(s) \rightarrow CuSO_4(aq) + H_2O(l)$

9 An incomplete equation is given.

dilute sulphuric acid + metal ⟶ salt + **X**

What is **X**?

A hydrogen

B oxygen

C sulphur dioxide

D water

www.PapaCambridge.com

10 The table shows the results of two experiments on an aqueous solution containing tw

	experiment 1	experiment 2
reagent	add an excess of NaOH (aq)	add an excess of NH_3 (aq)
result	pale blue precipitate in a colourless solution	white precipitate in a dark blue solution

What are the cations?

A Al^{3+} and Cu^{2+}

B Al^{3+} and Fe^{2+}

C Ca^{2+} and Cu^{2+}

D Ca^{2+} and Fe^{2+}

11

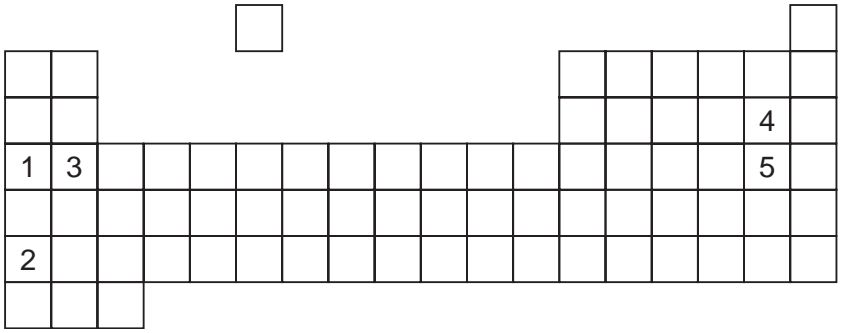

Which pair of numbered elements combine together to form an ionic compound?

A 1 and 2

B 2 and 3

C 3 and 4

D 4 and 5

12 Which type of element is found on the left-hand side of the Periodic Table?

A halogen

B metal

C noble gas

D non-metal

www.PapaCambridge.com

13 A yellow-green element **X** reacts with an aqueous solution of a potassium salt. A n element **Y** is formed.

What are **X** and **Y**?

	X	**Y**
A	bromine	chlorine
B	bromine	iodine
C	chlorine	bromine
D	chlorine	iodine

14 Which property do all metals have?

A They are hard.

B They are less dense than water.

C They are very reactive.

D They conduct electricity.

15 Bauxite and haematite are important ores.

Which metals do they contain?

	bauxite	haematite
A	A*l*	Cu
B	A*l*	Fe
C	Fe	Cu
D	Cu	A*l*

16 Which process is used in water treatment to kill bacteria?

A adding lime

B chlorination

C crystallisation

D filtration

www.PapaCambridge.com

17 Which structure represents a carboxylic acid?

A
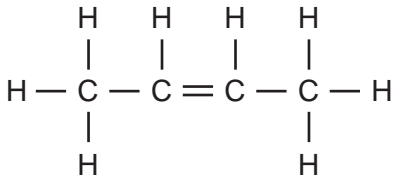

B
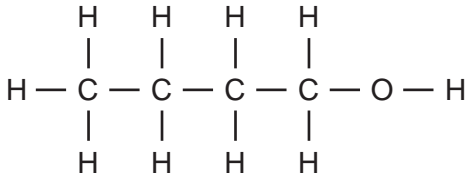

C
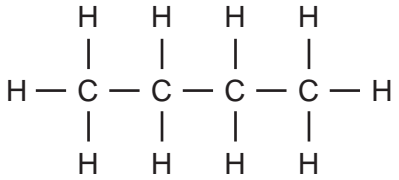

D
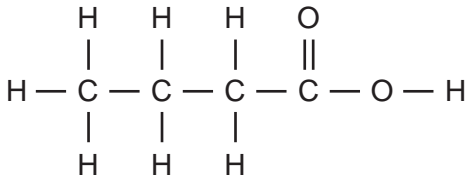

18

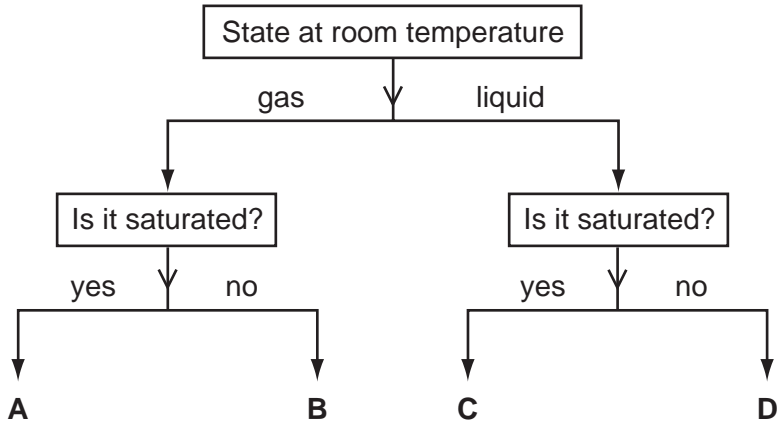

In the diagram, which substance **A**, **B**, **C** or **D** could be methane?

www.PapaCambridge.com

19

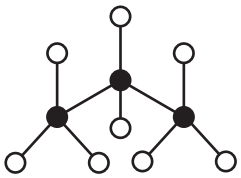

The diagram shows a model of propane, a member of the alkane series of hydrocarb

Which of the following is also a member of the alkane homologous series?

A C_3H_6 **B** C_4H_8 **C** C_4H_{10} **D** C_6H_{10}

20

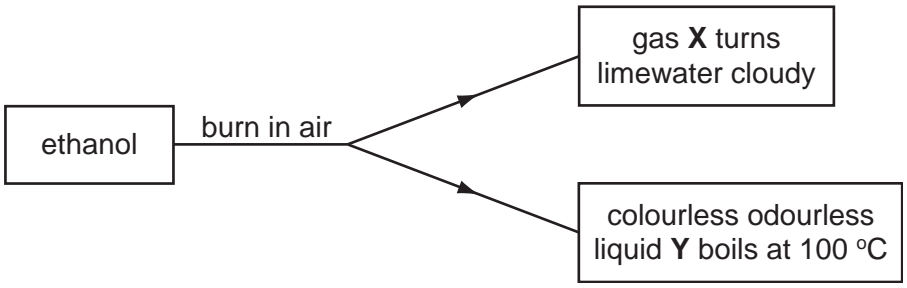

The diagram gives information about the burning of ethanol.

What are **X** and **Y**?

	X	Y
A	carbon dioxide	ethanoic acid
B	carbon dioxide	water
C	carbon monoxide	ethanoic acid
D	carbon monoxide	water

21

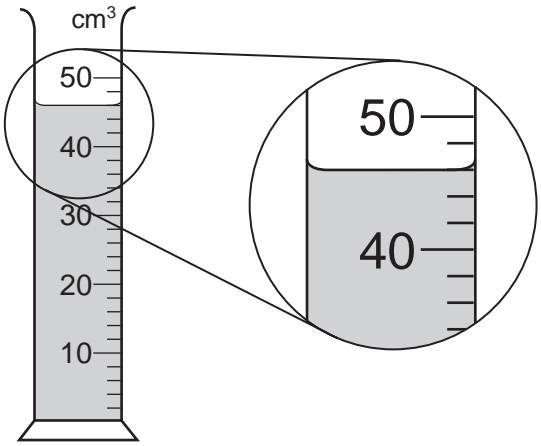

A measuring cylinder is used to measure the volume of a liquid.

What is the volume of the liquid?

A 43 cm^3 **B** 46 cm^3 **C** 48 cm^3 **D** 54 cm^3

www.PapaCambridge.com

22

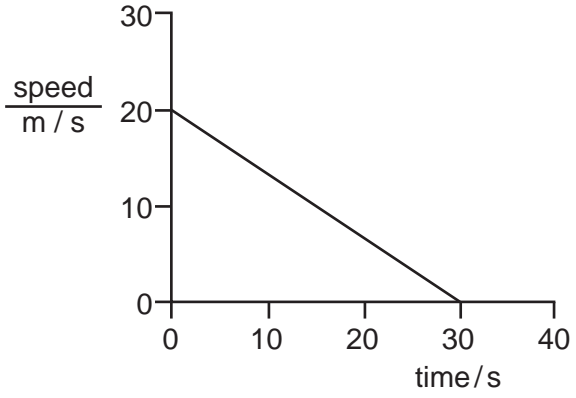

The graph represents part of the journey of a car.

What distance does the car travel during this part of the journey?

A 150 m **B** 300 m **C** 600 m **D** 1200 m

23

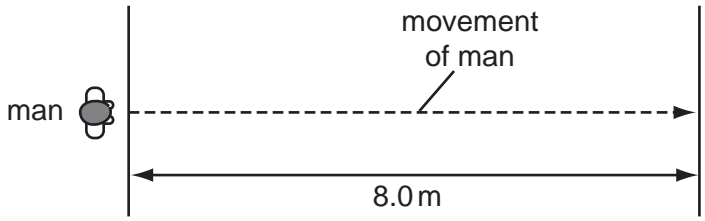

A man crosses a road 8.0 m wide at a speed of 2.0 m / s.

How long does the man take to cross the road?

A 4.0 s **B** 6.0 s **C** 10 s **D** 16 s

24

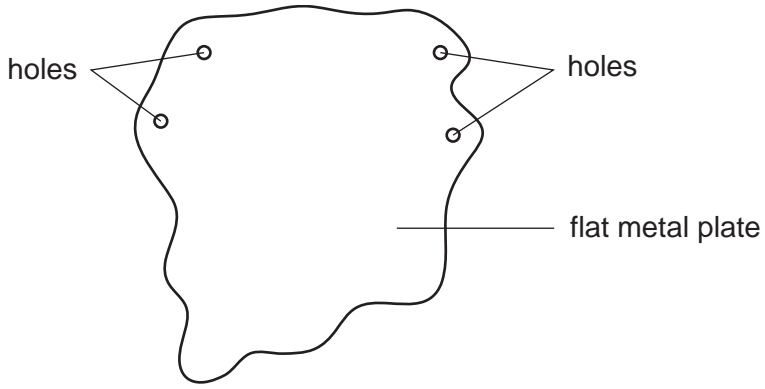

The diagram shows a flat metal plate that may be hung from a nail so that it can rotate about any of four holes.

What is the smallest number of holes from which the flat metal plate should be hung in order to find its centre of gravity?

A 1 **B** 2 **C** 3 **D** 4

www.PapaCambridge.com

25 Which type of power station does **not** use steam from boiling water to generate electr

A geothermal

B hydroelectric

C nuclear

D oil-fired

26

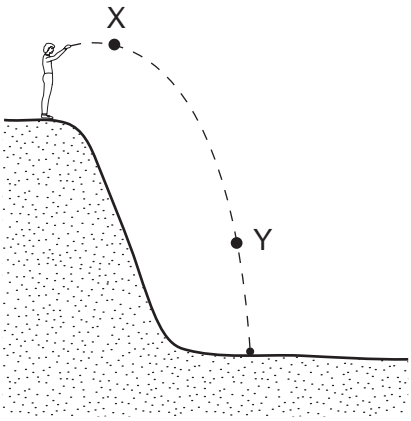

A man standing at the top of a cliff throws a stone.

Which forms of energy does the stone have at X and at Y?

	energy at X	energy at Y
A	gravitational only	energy of motion only
B	energy of motion only	gravitational only
C	gravitational only	gravitational and energy of motion
D	gravitational and energy of motion	gravitational and energy of motion

27 Which substance is a liquid at a room temperature of 25 °C?

substance	melting point / °C	boiling point / °C
A	–218	–183
B	–39	357
C	44	280
D	119	444

www.PapaCambridge.com

28

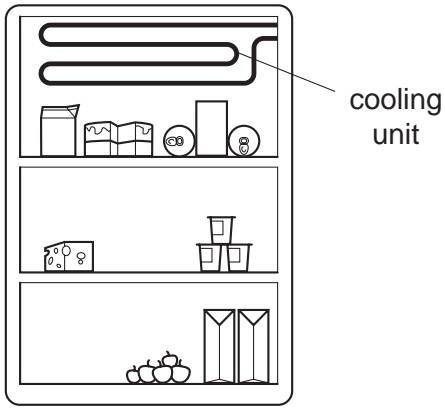

The diagram shows a cooling unit in a refrigerator.

Why is the cooling unit placed at the top?

A Cold air falls and warm air is displaced upwards.

B Cold air is a bad conductor so heat is not conducted into the refrigerator.

C Cold air is a good conductor so heat is conducted out of the refrigerator.

D Cold air stops at the top and so prevents convection.

29

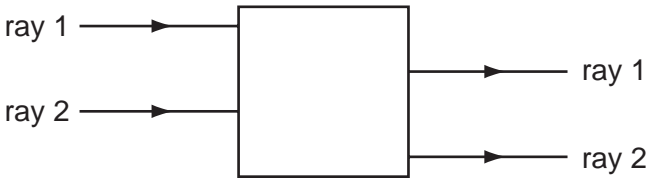

Rays of light enter and leave a box.

What could be inside the box to make the rays behave as shown?

A a converging lens

B a parallel-sided glass block

C a plane mirror

D a triangular prism

www.PapaCambridge.com

30

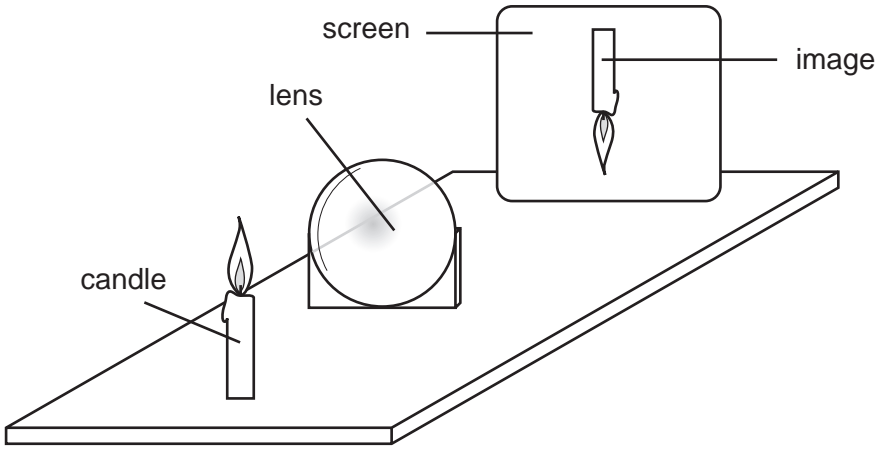

A thin converging lens is used to produce on a screen a focused image of a candle.

The screen and the lens are moved back and forth and various focused images are produced on the screen.

Which statement is **always** true?

A The image is at the principal focus (focal point) of the lens.

B The image is bigger than the object.

C The image is closer to the lens than the object is.

D The image is inverted.

31

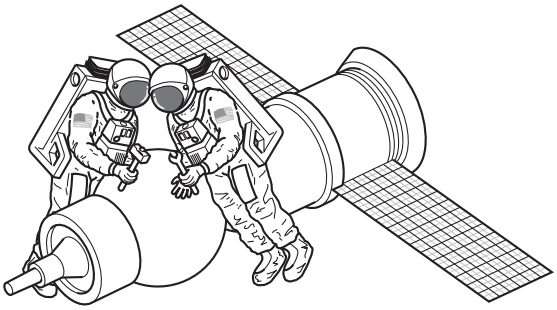

Two astronauts without radios can only communicate in space if their helmets are touching. There is no air in space.

What does this show about sound?

	through a solid	through a vacuum
A	can travel	can travel
B	can travel	cannot travel
C	cannot travel	can travel
D	cannot travel	cannot travel

www.PapaCambridge.com

32

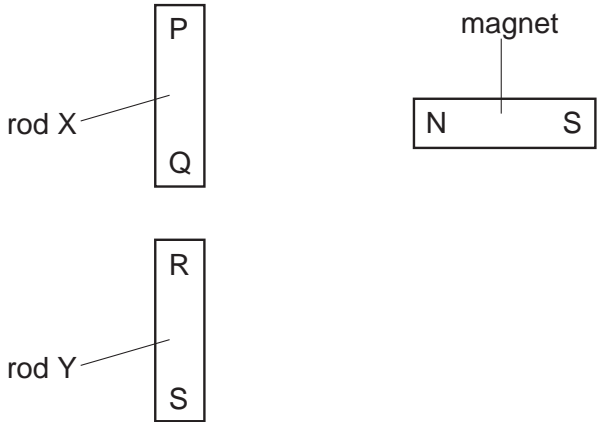

Two rods X and Y look the same.

The N pole of a magnet is brought close, in turn, to each end of both rods. The results of these four actions are shown in the table.

end tested	result
P	attraction
Q	attraction
R	attraction
S	repulsion

Which of the rods is a magnet?

A neither of the rods

B both of the rods

C rod X only

D rod Y only

www.PapaCambridge.com

33

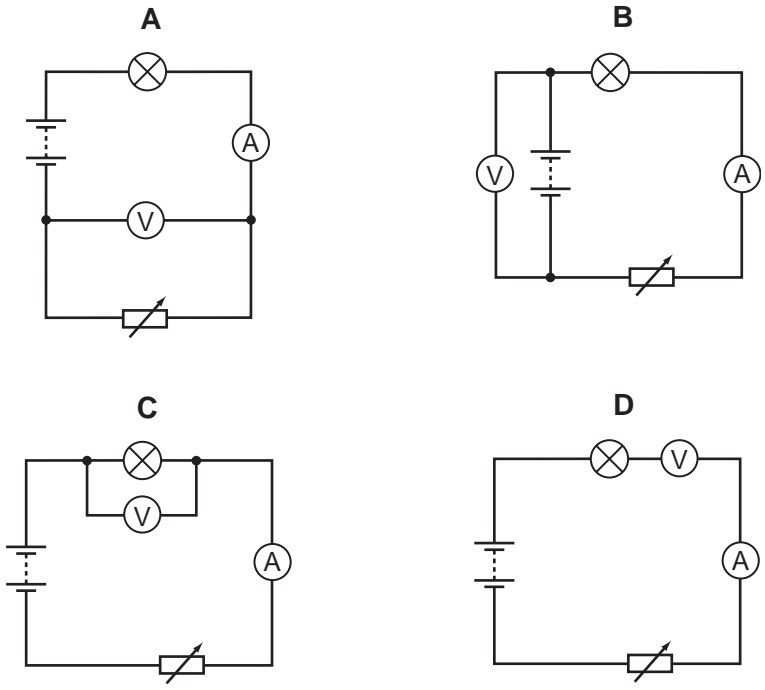

Which circuit should be used to find the resistance of a lamp?

34 The table shows the voltage and current ratings for four electric heaters.

Which heater has the least resistance?

	voltage / V	current / A
A	110	5.0
B	110	10
C	230	5.0
D	230	10

www.PapaCambridge.com

35

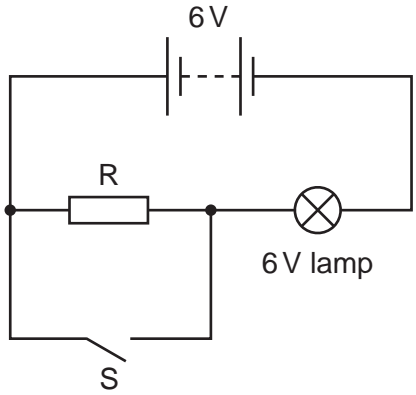

When the circuit shown is connected with switch S open, the 6 V lamp glows.

What happens to the brightness of the lamp when switch S is closed?

A It becomes brighter.

B It remains the same.

C It becomes dimmer.

D It goes off.

36 Why are the electric lamps in a house lighting circuit normally connected in parallel?

A The current in every circuit must be the same.

B The lamps are always switched on and off at the same time.

C The voltage across each lamp must be the mains voltage.

D When one of the lamps blows, all the others go out.

37 Charged particles are emitted from the cathode of an oscilloscope.

What is the name and the charge of these particles?

	name of particles	charge of particles
A	electrons	negative
B	electrons	positive
C	protons	negative
D	protons	positive

www.PapaCambridge.com

38

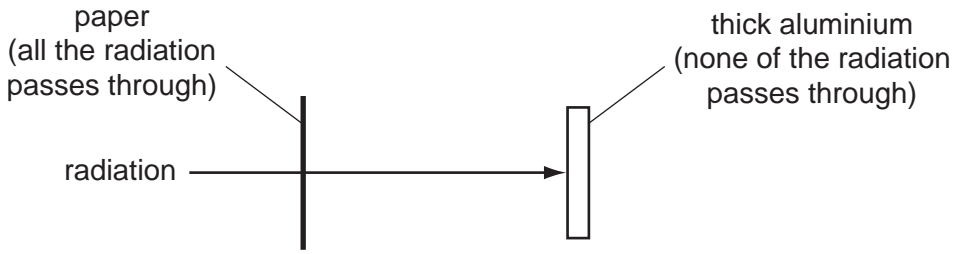

A radioactive source emits radiation which can pass through a sheet of paper but [illegible] thick aluminium.

What does this show about the radiation?

A It is alpha-particles.

B It is beta-particles.

C It is gamma-rays.

D It is a mixture of alpha-particles and gamma-rays.

39 An unstable nucleus has 145 neutrons and 92 protons. It emits a beta-particle.

How many neutrons and protons does it have after this?

	neutrons	protons
A	144	92
B	144	93
C	145	91
D	145	93

40 Which particles are found in the nucleus of an atom?

A neutrons and protons only

B neutrons only

C protons and electrons only

D protons, electrons and neutrons

BLANK PAGE

www.PapaCambridge.com

BLANK PAGE

www.PapaCambridge.com

BLANK PAGE

www.PapaCambridge.com

Every reasonable effort has been made to trace all copyright holders where the publishers (i.e. UCLES) are aware that third-party material has been

DATA SHEET
The Periodic Table of the Elements

Group I	Group II											Group III	Group IV	Group V	Group VI	Group VII	Group 0
							1 H Hydrogen 1										4 He Helium 2
7 Li Lithium 3	9 Be Beryllium 4											11 B Boron 5	12 C Carbon 6	14 N Nitrogen 7	16 O Oxygen 8	19 F Fluorine 9	20 Ne Neon 10
23 Na Sodium 11	24 Mg Magnesium 12											27 Al Aluminium 13	28 Si Silicon 14	31 P Phosphorus 15	32 S Sulphur 16	35.5 Cl Chlorine 17	40 Ar Argon 18
39 K Potassium 19	40 Ca Calcium 20	45 Sc Scandium 21	48 Ti Titanium 22	51 V Vanadium 23	52 Cr Chromium 24	55 Mn Manganese 25	56 Fe Iron 26	59 Co Cobalt 27	59 Ni Nickel 28	64 Cu Copper 29	65 Zn Zinc 30	70 Ga Gallium 31	73 Ge Germanium 32	75 As Arsenic 33	79 Se Selenium 34	80 Br Bromine 35	84 Kr Krypton 36
85 Rb Rubidium 37	88 Sr Strontium 38	89 Y Yttrium 39	91 Zr Zirconium 40	93 Nb Niobium 41	96 Mo Molybdenum 42	Tc Technetium 43	101 Ru Ruthenium 44	103 Rh Rhodium 45	106 Pd Palladium 46	108 Ag Silver 47	112 Cd Cadmium 48	115 In Indium 49	119 Sn Tin 50	122 Sb Antimony 51	128 Te Tellurium 52	127 I Iodine 53	131 Xe Xenon 54
133 Cs Caesium 55	137 Ba Barium 56	139 La Lanthanum 57 *	178 Hf Hafnium 72	181 Ta Tantalum 73	184 W Tungsten 74	186 Re Rhenium 75	190 Os Osmium 76	192 Ir Iridium 77	195 Pt Platinum 78	197 Au Gold 79	201 Hg Mercury 80	204 Tl Thallium 81	207 Pb Lead 82	209 Bi Bismuth 83	Po Polonium 84	At Astatine 85	Rn Radon 86
Fr Francium 87	226 Ra Radium 88	227 Ac Actinium 89															

140 Ce Cerium 58	141 Pr Praseodymium 59	144 Nd Neodymium 60	Pm Promethium 61	150 Sm Samarium 62	152 Eu Europium 63	157 Gd Gadolinium 64	159 Tb Terbium 65	162 Dy Dysprosium 66	165 Ho Holmium 67	167 Er Erbium 68	169 Tm Thulium 69	173 Yb Ytterbium 70	175 Lu Lutetium 71
232 Th Thorium 90	Pa Protactinium 91	238 U Uranium 92	Np Neptunium 93	Pu Plutonium 94	Am Americium 95	Cm Curium 96	Bk Berkelium 97	Cf Californium 98	Es Einsteinium 99	Fm Fermium 100	Md Mendelevium 101	No Nobelium 102	Lr Lawrencium 103

*58-71 Lanthanoid series
90-103 Actinoid series

Key

a	a = relative atomic mass
X	X = atomic symbol
b	b = proton (atomic) number

The volume of one mole of any gas is 24 dm^3 at room temperature and pressure (r.t.p.).

www.PapaCambridge.com