www.PapaCambridge.com

UNIVERSITY OF CAMBRIDGE INTERNATIONAL EXAMINATIONS
International General Certificate of Secondary Education

PHYSICAL SCIENCE **0652/13**

Paper 1 Multiple Choice **October/November 2012**

45 minutes

Additional Materials: Multiple Choice Answer Sheet
Soft clean eraser
Soft pencil (type B or HB is recommended)

5306019237

READ THESE INSTRUCTIONS FIRST

Write in soft pencil.
Do not use staples, paper clips, highlighters, glue or correction fluid.
Write your name, Centre number and candidate number on the Answer Sheet in the spaces provided unless this has been done for you.

There are **forty** questions on this paper. Answer **all** questions. For each question there are four possible answers **A**, **B**, **C** and **D**.
Choose the **one** you consider correct and record your choice in **soft pencil** on the separate Answer Sheet.

Read the instructions on the Answer Sheet very carefully.

Each correct answer will score one mark. A mark will not be deducted for a wrong answer.
Any rough working should be done in this booklet.
A copy of the Periodic Table is printed on page 20.

This document consists of **17** printed pages and **3** blank pages.

© UCLES 2012

www.PapaCambridge.com

1

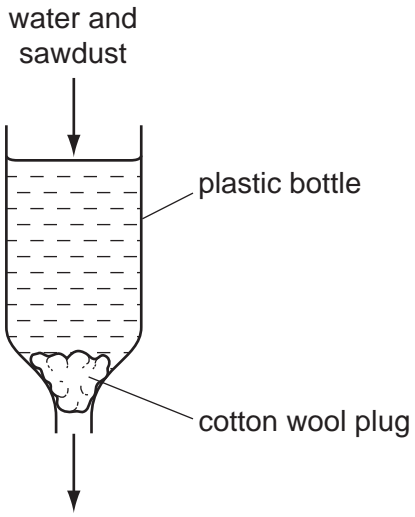

Some water, contaminated with sawdust, is purified as shown.

Which purification method is this?

A chlorination

B dissolving

C distillation

D filtration

2 Statement 1: During an exothermic reaction, energy in the form of heat is taken in.

Statement 2: When fuel burns, energy in the form of heat is given out.

Which of the following is correct?

A Both statements are true and statement 2 explains statement 1.

B Both statements are true, but statement 2 does not explain statement 1.

C Statement 1 is true but statement 2 is untrue.

D Statement 2 is true but statement 1 is untrue.

3 Statements 1, 2 and 3 are about diamond and graphite.

1 They are different solid forms of the same element.

2 They each conduct electricity.

3 They have atoms that form four equally strong bonds.

Which statements are correct?

A 1 only **B** 3 only **C** 1 and 3 **D** 2 and 3

www.PapaCambridge.com

4 What is different for isotopes of the same element?

A number of electrons

B number of full shells

C number of nucleons

D number of protons

5 Which compound has the largest relative molecular mass, M_r?

A CO_2 **B** NO_2 **C** SiO_2 **D** SO_2

6 Which could be the element helium at room temperature?

A reactive gas

B reactive liquid

C unreactive gas

D unreactive liquid

7 Magnesium reacts with acids to produce hydrogen gas.

Under which set of conditions is hydrogen produced most slowly?

	magnesium	acid	temperature / °C
A	ribbon	concentrated	40
B	ribbon	dilute	20
C	powder	concentrated	40
D	powder	dilute	20

8 The chart shows the colour of Universal Indicator at different pH values.

colour	red			orange			green			blue			violet	
pH	1	2	3	4	5	6	7	8	9	10	11	12	13	14

Lemon juice contains citric acid which is only slightly acidic.

What colour does lemon juice give with Universal Indicator?

A blue

B green

C orange

D red

www.PapaCambridge.com

9 Aqueous ammonia is added to a solution of a metal sulfate.

A green precipitate forms that is insoluble in excess of the aqueous ammonia.

Which metal ion is present?

A Cu^{2+} **B** Fe^{2+} **C** Fe^{3+} **D** Zn^{2+}

10 In which states of matter do particles vibrate about a fixed position?

A gas state only

B liquid state only

C solid state only

D gas, liquid and solid states

11 Metal X has to be extracted from its ores using electrolysis.

In which position in the reactivity series is X most likely to be found?

sodium
A
zinc
B
iron
C
copper
D

12 Copper, iron and zinc are all used to make things.

Which of these three metals are also used in the form of alloys?

	copper	iron	zinc
A	✓	✓	✓
B	✓	✓	✗
C	✗	✓	✓
D	✗	✗	✓

www.PapaCambridge.com

13

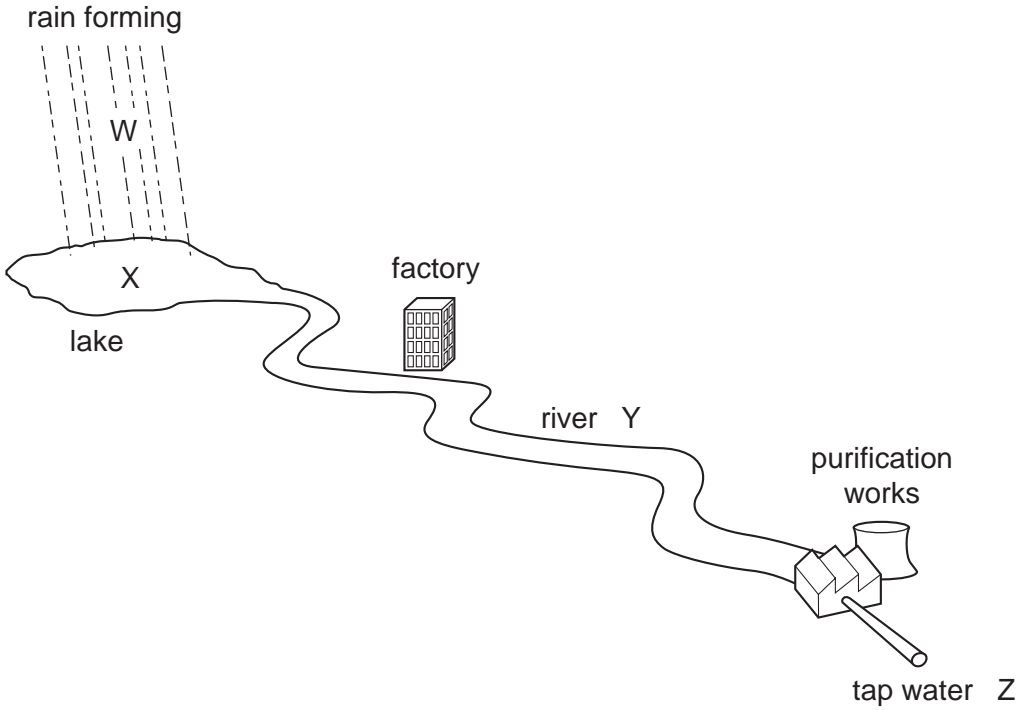

The diagram shows part of a water supply.

Which statement is **not** correct?

A Bacteria have been removed from water at Z.

B Dissolved carbon dioxide is present in water at W.

C Dissolved solids are absent from water at X.

D Water at W is purer than water at Y.

14 The word equation represents the complete combustion of methane.

methane + oxygen → gas X + water

What is gas X?

A carbon dioxide

B hydrogen

C nitrogen

D sulfur dioxide

15 Lime is used to treat acidic soil because it is a base.

What is the pH of the solution formed when lime is added to water?

A 1 **B** 4 **C** 7 **D** 10

www.PapaCambridge.com

16

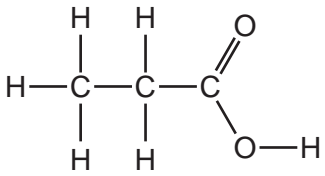

The diagram shows the structure of a molecule.

What is the name of this compound?

A propane

B propanoic acid

C propanol

D propene

17

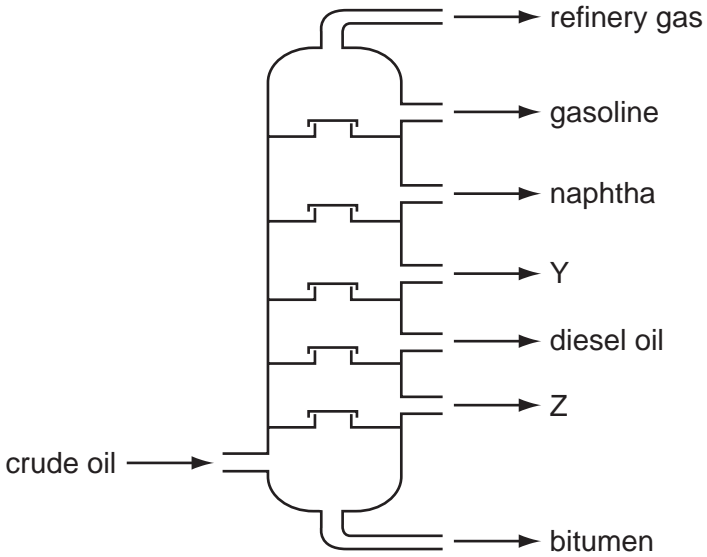

The diagram shows the fractional distillation of petroleum.

Which row shows the correct uses of the fractions Y and Z?

	Y	Z
A	fuel for cars	waxes and polishes
B	fuel for cars	mending roads
C	fuel for jets	waxes and polishes
D	fuel for jets	mending roads

www.PapaCambridge.com

18 Which compound belongs to the same homologous series as ethane?

A

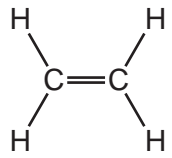

B

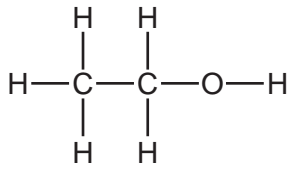

C

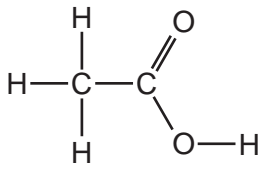

D

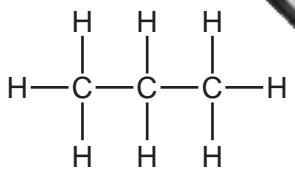

19 A hydrocarbon X burns but does **not** catalytically react with steam.

Which description of X is correct?

	name	number of single bonds in molecule	number of double bonds in molecule
A	ethane	6	1
B	ethane	7	0
C	ethene	6	1
D	ethene	7	0

20 Which molecular structure shows an alcohol?

A

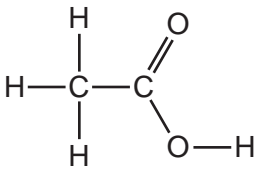

B

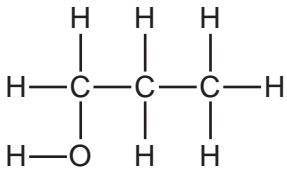

C

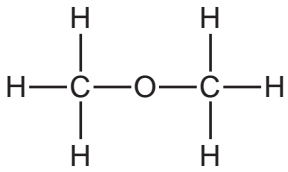

D

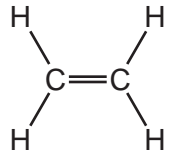

www.PapaCambridge.com

21

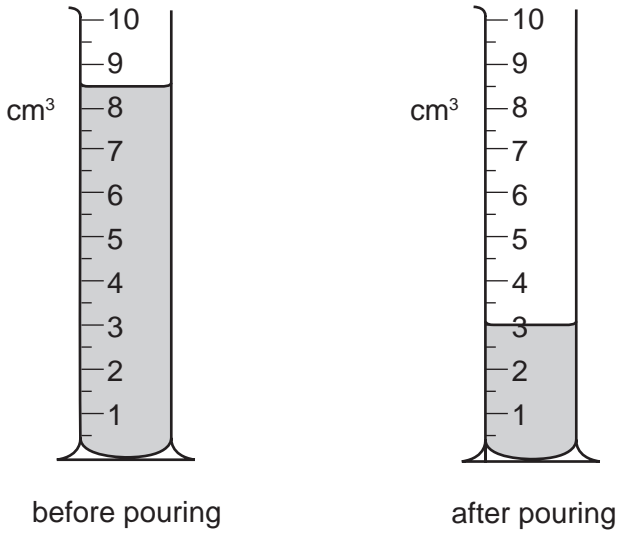

Some water is poured from a measuring cylinder.

The diagrams show the measuring cylinder before and after the water was poured from it.

What is the volume of the water which was poured out?

A 3.0 cm^3 **B** 5.5 cm^3 **C** 6.5 cm^3 **D** 8.5 cm^3

22

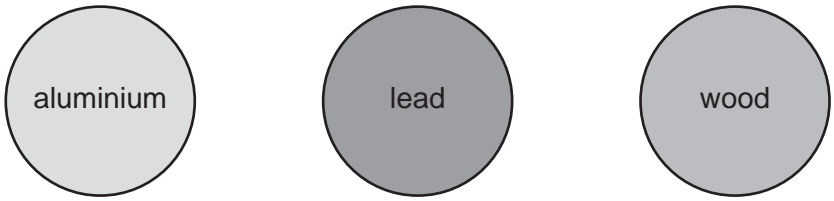

Three balls made of different materials are dropped from a bench.

Which balls fall with the same acceleration?

A aluminium and lead only

B aluminium and wood only

C lead and wood only

D aluminium, lead and wood

www.PapaCambridge.com

23

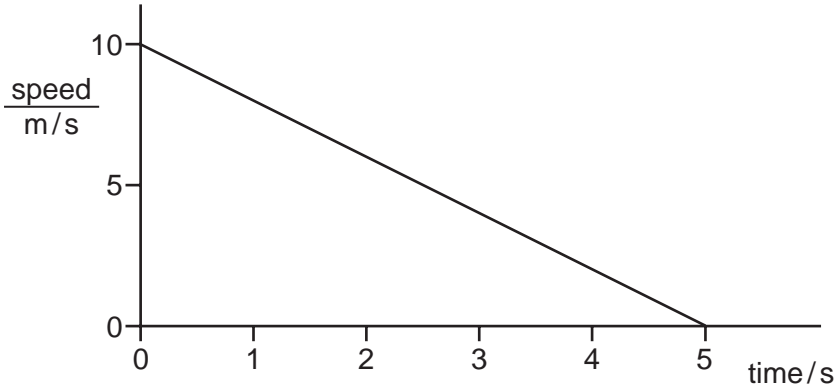

The graph shows the speed of a car changing while the driver uses the brakes to stop.

How far did the car travel in five seconds?

A 5 m **B** 10 m **C** 25 m **D** 50 m

24 What is the unit of weight?

A joule

B kilogram

C newton

D watt

25

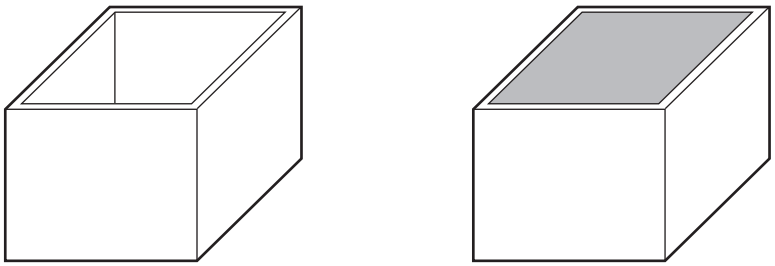

The diagrams show a rectangular box empty and filled with liquid.

empty box
mass = 120 g

box filled with liquid
total mass = 600 g

The box has a mass of 120 g when empty. When filled with a liquid, the total mass of the box and the liquid is 600 g. The density of the liquid is 1.2 g / cm^3.

What is the volume of the liquid in the box?

A 600 cm^3

B 500 cm^3

C 400 cm^3

D 100 cm^3

www.PapaCambridge.com

26 Which property of an object **cannot** be changed by a force?

A its mass

B its motion

C its shape

D its size

27

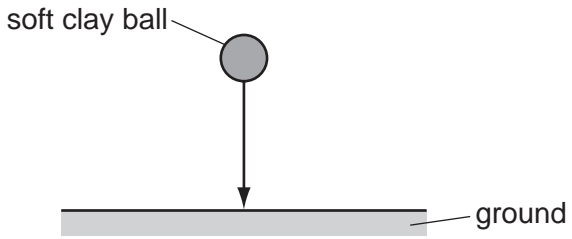

A ball made of soft clay is dropped and hits the ground. It does not bounce.

What are the energy changes that take place as the ball drops and hits the ground?

A energy of motion → gravitational → thermal

B energy of motion → thermal → gravitational

C gravitational → energy of motion → thermal

D gravitational → thermal → energy of motion

28 A radio uses a battery as its source of energy.

Which energy changes take place when the radio is being used?

A chemical to electrical to sound

B electrical to chemical to sound

C electrical to sound to chemical

D sound to chemical to electrical

29 Which row shows what happens to the temperature of a solid as it melts, and to the temperature of a liquid as it boils?

	temperature of a solid as it melts	temperature of a liquid as it boils
A	increases	increases
B	no change	increases
C	increases	no change
D	no change	no change

www.PapaCambridge.com

30 The table lists four physical properties P, Q, R and S of some substances and state how each property varies as the temperature rises.

	physical property of substance	variation as temperature rises
P	pressure of helium	increases
Q	volume of mercury	increases
R	radioactivity of uranium-238	does not change
S	resistance of silicon	decreases

Which properties could be used as the basis for the measurement of temperature?

A P, Q and R

B P, Q and S

C P, R and S

D Q, R and S

31

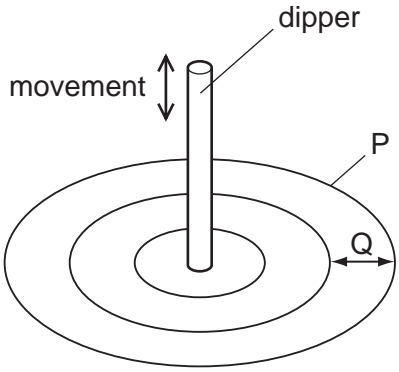

Circular waves can be made on the surface of water by moving a dipper up and down.

What does the line P represent and what is the distance Q called?

	line P	distance Q
A	amplitude	wavefront
B	wavefront	amplitude
C	wavefront	wavelength
D	wavelength	amplitude

www.PapaCambridge.com

32 Which row shows how the speed of infra-red waves and the speed of X-rays comp e speed of light *in vacuo* (in a vacuum)?

	speed of infra-red waves	speed of X-rays
A	greater than light	less than light
B	the same as light	greater than light
C	less than light	greater than light
D	the same as light	the same as light

33

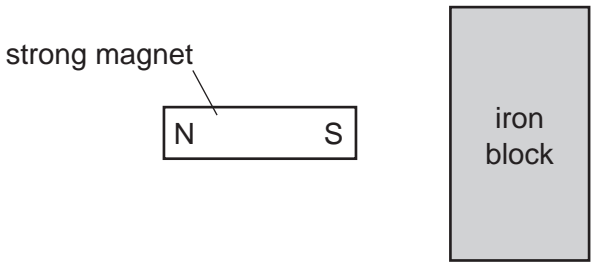

A strong permanent magnet is placed close to a large block of iron, as shown in the diagram.

The iron block becomes an induced magnet.

What is the arrangement of its poles?

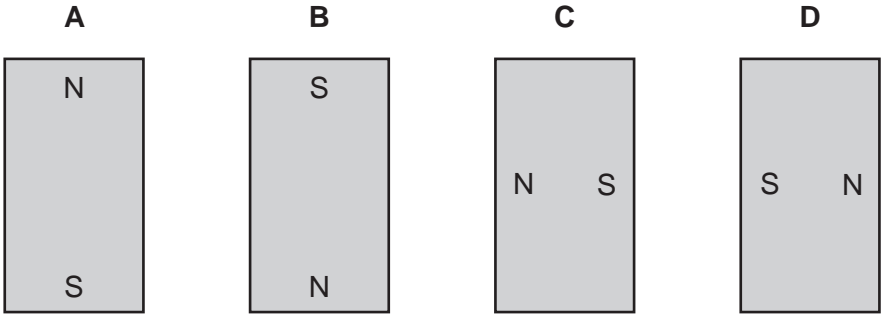

www.PapaCambridge.com

34 Which diagram is the voltage / current graph for a metallic conductor at constant temp

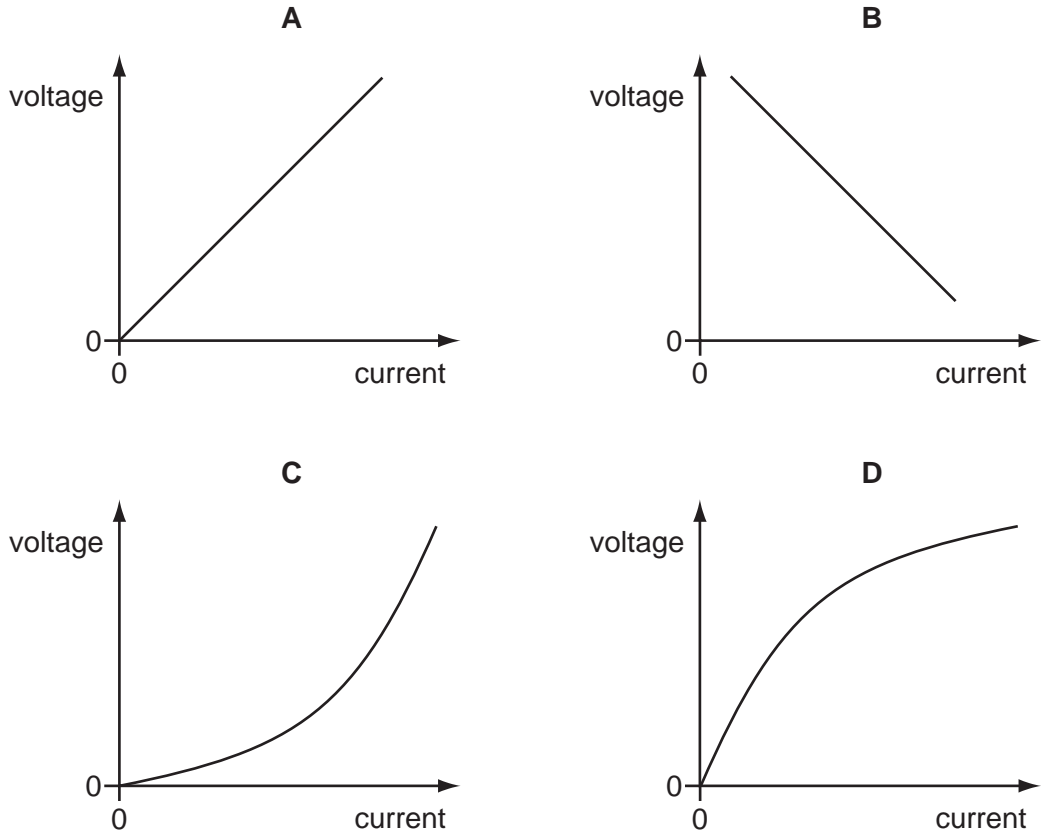

35

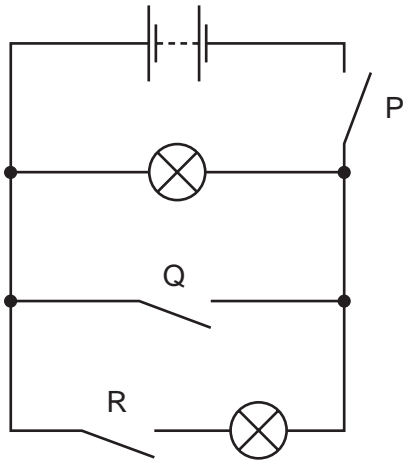

The diagram shows a circuit with three switches P, Q and R.

Which switches must be closed so that both lamps will light?

A P and Q only

B P and R only

C Q and R only

D P, Q and R

www.PapaCambridge.com

36

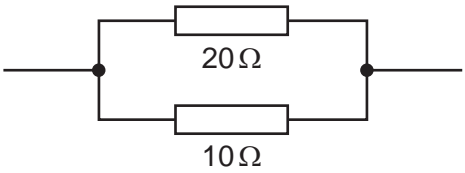

A 20Ω resistor and a 10Ω resistor are connected in parallel.

What is their combined resistance?

A less than 10Ω

B 10Ω

C 20Ω

D more than 20Ω

37 Four lamps are connected to a mains supply in a house. If one lamp fails, the other three lamps will continue to operate.

Which diagram shows how the lamps should be connected?

A

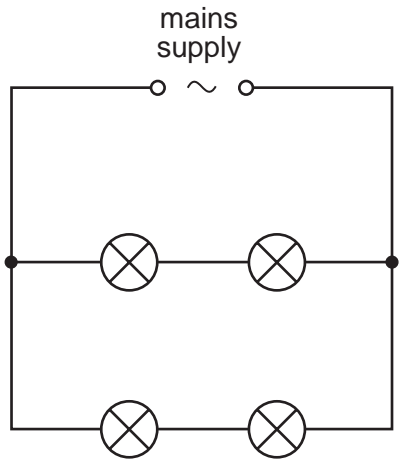

B

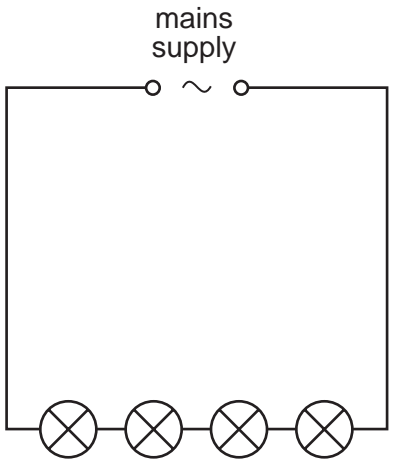

C

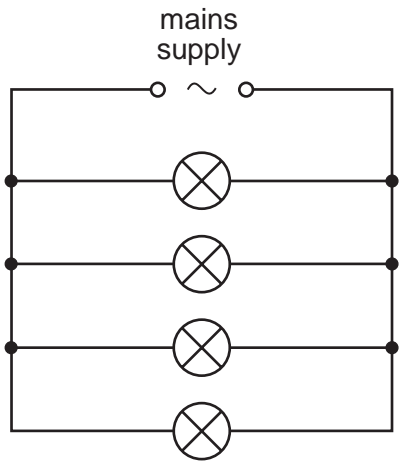

D

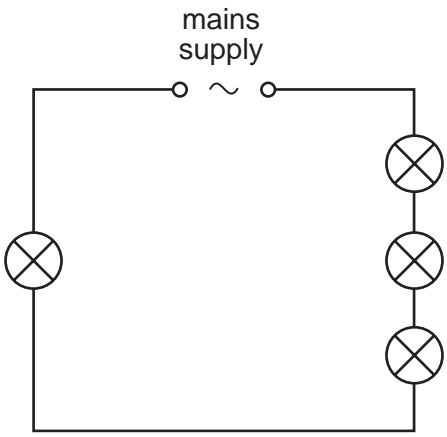

www.PapaCambridge.com

38 When a tungsten filament is heated in a vacuum, thermionic emission occurs.

Which particles are given off during thermionic emission?

A alpha-particles

B electrons

C ions

D protons

39

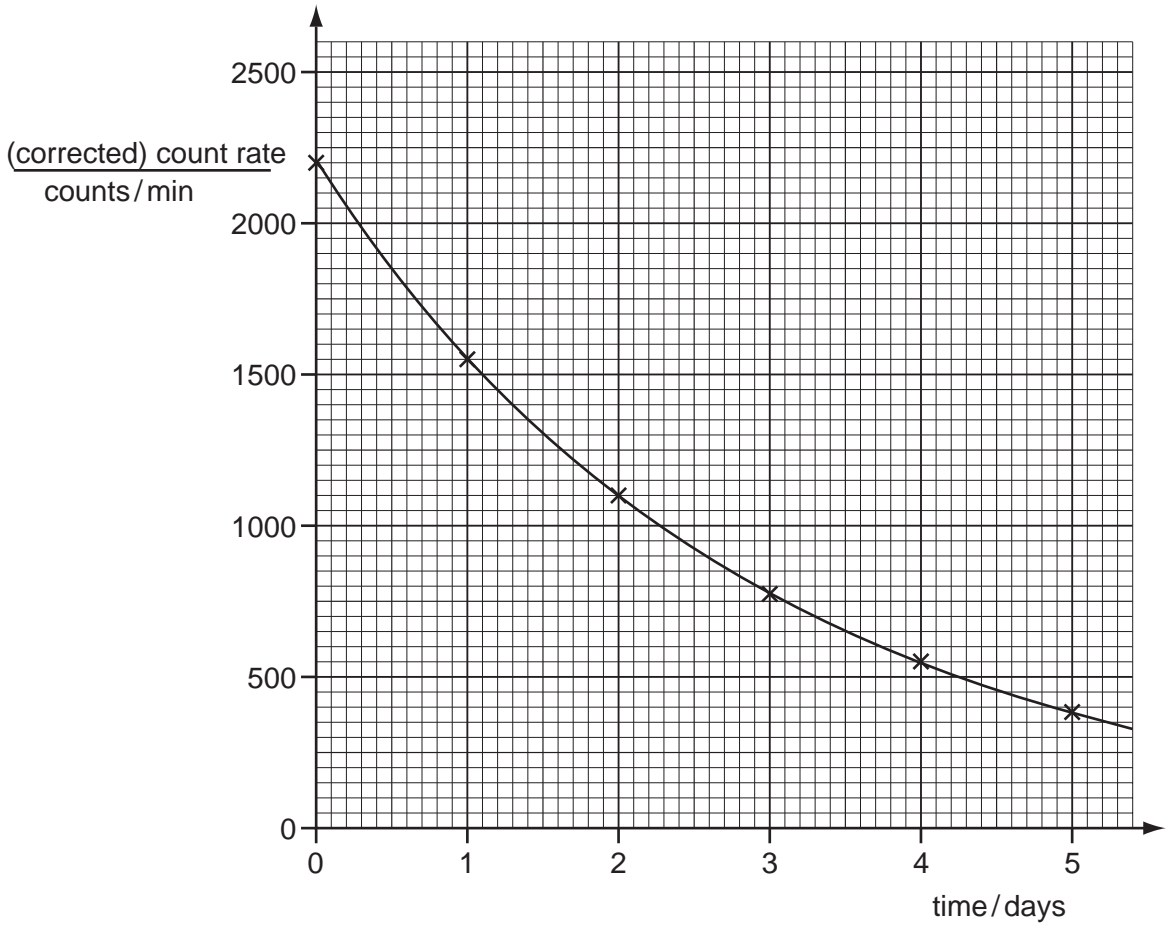

The graph shows the decay curve for one particular radioactive isotope.

What is the half-life of this nuclide?

A 1.0 day **B** 1.5 days **C** 2.0 days **D** 2.5 days

www.PapaCambridge.com

40 The table gives information about an atom.

number of protons	10
number of neutrons	12
number of electrons	10

What is its nucleon number?

A 10 **B** 12 **C** 22 **D** 32

BLANK PAGE

www.PapaCambridge.com

BLANK PAGE

www.PapaCambridge.com

BLANK PAGE

www.PapaCambridge.com

DATA SHEET
The Periodic Table of the Elements

Group I	Group II											Group III	Group IV	Group V	Group VI	Group VII	Group 0
							1 **H** Hydrogen 1										4 **He** Helium 2
7 **Li** Lithium 3	9 **Be** Beryllium 4											11 **B** Boron 5	12 **C** Carbon 6	14 **N** Nitrogen 7	16 **O** Oxygen 8	19 **F** Fluorine 9	20 **Ne** Neon 10
23 **Na** Sodium 11	24 **Mg** Magnesium 12											27 **Al** Aluminium 13	28 **Si** Silicon 14	31 **P** Phosphorus 15	32 **S** Sulfur 16	35.5 **Cl** Chlorine 17	40 **Ar** Argon 18
39 **K** Potassium 19	40 **Ca** Calcium 20	45 **Sc** Scandium 21	48 **Ti** Titanium 22	51 **V** Vanadium 23	52 **Cr** Chromium 24	55 **Mn** Manganese 25	56 **Fe** Iron 26	59 **Co** Cobalt 27	59 **Ni** Nickel 28	64 **Cu** Copper 29	65 **Zn** Zinc 30	70 **Ga** Gallium 31	73 **Ge** Germanium 32	75 **As** Arsenic 33	79 **Se** Selenium 34	80 **Br** Bromine 35	84 **Kr** Krypton 36
85 **Rb** Rubidium 37	88 **Sr** Strontium 38	89 **Y** Yttrium 39	91 **Zr** Zirconium 40	93 **Nb** Niobium 41	96 **Mo** Molybdenum 42	**Tc** Technetium 43	101 **Ru** Ruthenium 44	103 **Rh** Rhodium 45	106 **Pd** Palladium 46	108 **Ag** Silver 47	112 **Cd** Cadmium 48	115 **In** Indium 49	119 **Sn** Tin 50	122 **Sb** Antimony 51	128 **Te** Tellurium 52	127 **I** Iodine 53	131 **Xe** Xenon 54
133 **Cs** Caesium 55	137 **Ba** Barium 56	139 **La** Lanthanum 57 *	178 **Hf** Hafnium 72	181 **Ta** Tantalum 73	184 **W** Tungsten 74	186 **Re** Rhenium 75	190 **Os** Osmium 76	192 **Ir** Iridium 77	195 **Pt** Platinum 78	197 **Au** Gold 79	201 **Hg** Mercury 80	204 **Tl** Thallium 81	207 **Pb** Lead 82	209 **Bi** Bismuth 83	**Po** Polonium 84	**At** Astatine 85	**Rn** Radon 86
Fr Francium 87	226 **Ra** Radium 88	227 **Ac** Actinium 89 †															

140 **Ce** Cerium 58	141 **Pr** Praseodymium 59	144 **Nd** Neodymium 60	**Pm** Promethium 61	150 **Sm** Samarium 62	152 **Eu** Europium 63	157 **Gd** Gadolinium 64	159 **Tb** Terbium 65	162 **Dy** Dysprosium 66	165 **Ho** Holmium 67	167 **Er** Erbium 68	169 **Tm** Thulium 69	173 **Yb** Ytterbium 70	175 **Lu** Lutetium 71
232 **Th** Thorium 90	**Pa** Protactinium 91	238 **U** Uranium 92	**Np** Neptunium 93	**Pu** Plutonium 94	**Am** Americium 95	**Cm** Curium 96	**Bk** Berkelium 97	**Cf** Californium 98	**Es** Einsteinium 99	**Fm** Fermium 100	**Md** Mendelevium 101	**No** Nobelium 102	**Lr** Lawrencium 103

*58-71 Lanthanoid series
†90-103 Actinoid series

Key

a	a = relative atomic mass
X	**X** = atomic symbol
b	b = proton (atomic) number

The volume of one mole of any gas is 24 dm^3 at room temperature and pressure (r.t.p.).

www.PapaCambridge.com

Permission to reproduce items where third-party owned material protected by copyright is included has been sought and cleared where possible. Every reasonable effort has been made by the publisher (UCLES) to trace copyright holders, but if any items requiring clearance have unwittingly been included, the publisher will be pleased to make amends at the earliest possible opportunity.

University of Cambridge International Examinations is part of the Cambridge Assessment Group. Cambridge Assessment is the brand name of University of