www.PapaCambridge.com

UNIVERSITY OF CAMBRIDGE INTERNATIONAL EXAMINATIONS
International General Certificate of Secondary Education

CANDIDATE NAME	

CENTER NUMBER						CANDIDATE NUMBER				

PHYSICS (US) **0443/23**

Paper 2 Core **May/June 2013**

1 hour 15 minutes

Candidates answer on the Question Paper.

No Additional Materials are required.

READ THESE INSTRUCTIONS FIRST

Write your Center number, candidate number and name on all the work you hand in.
Write in dark blue or black pen.
You may use a pencil for any diagrams or graphs.
Do not use staples, paper clips, highlighters, glue or correction fluid.
DO **NOT** WRITE IN ANY BARCODES.

Answer **all** questions.
Electronic calculators may be used.
You may lose marks if you do not show your working or if you do not use appropriate units.
Take the weight of 1 kg to be 10 N (i.e. acceleration of free fall = 10 m/s^2).

At the end of the examination, fasten all your work securely together.
The number of marks is given in brackets [ ] at the end of each question or part question.

This document consists of **16** printed pages.

© UCLES 2013

UNIVERSITY of CAMBRIDGE International Examinations

www.PapaCambridge.com

1

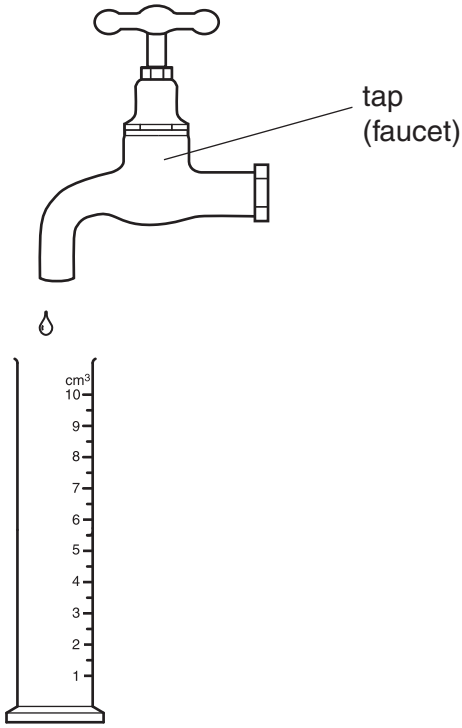

Fig. 1.1

Small drops of water fall at regular intervals from a leaking tap (faucet).

Immediately after a drop has fallen, a student puts an empty graduated cylinder under the tap, to catch the drops.

At the same time, her friend starts a stopwatch.

After 50 drops have fallen, she stops the stopwatch.

Fig. 1.2 shows the reading on the stopwatch at the start and finish of this experiment.

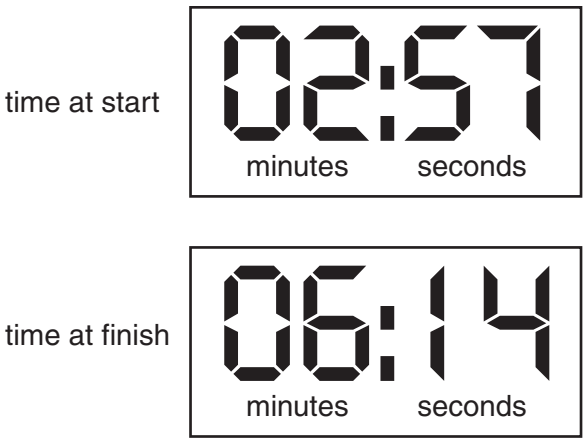

Fig. 1.2

© UCLES 2013

www.PapaCambridge.com

Fig. 1.3 shows the graduated cylinder at the finish.

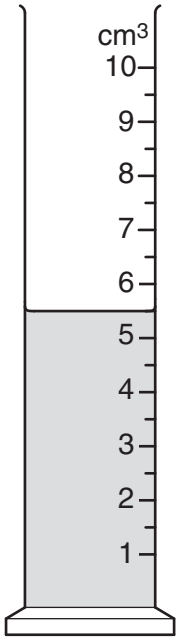

Fig. 1.3

(a) **(i)** For how many seconds did the girl catch drops from the tap?

number of seconds = ...[3]

(ii) Calculate the time interval between one drop and the next.

time interval = ... s [2]

(b) **(i)** What is the total volume of the 50 drops?

volume = ... cm^3

(ii) Calculate the volume of one drop.

volume = ... cm^3
[2]

[Total: 7]

© UCLES 2013

www.PapaCambridge.com

2

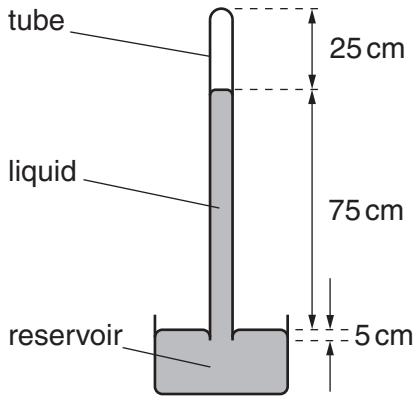

Fig. 2.1

Fig. 2.1 shows a simple barometer. The vertical tube is fixed in position.

(a) Suggest which liquid is contained in the barometer.

.....[1]

(b) What occupies the space in the tube, above the liquid?

.....[1]

(c) Three distances are marked on Fig. 2.1.

Which distance enables the atmospheric pressure to be deduced?

.....[1]

(d) The atmospheric pressure increases.

State **one** of the three marked distances that decreases.

.....[1]

(e) The tube is accidentally knocked at the top, so that a small crack is caused at the top of the tube. Air leaks in through the crack.

Describe what effect, if any, this has on the level of the liquid in the tube.

.....

.....

.....[2]

[Total: 6]

© UCLES 2013

www.PapaCambridge.com

3

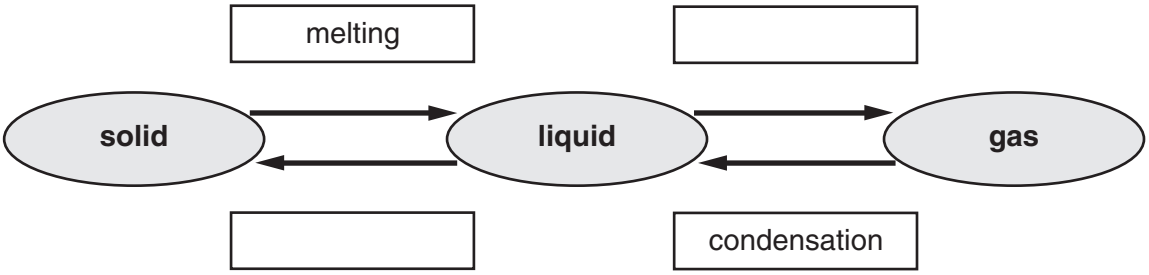

Fig. 3.1

The arrows on Fig. 3.1 indicate the changes between the three states of matter.

(a) On Fig. 3.1, two of the changes have been labeled. In the empty boxes, label the other two changes. [2]

(b) In terms of molecules and temperatures, describe what happens during melting.

.....

.....

.....

.....[3]

(c) Pure water turns from liquid to solid at 0 °C.

(i) What name do we give to this temperature?

.....

(ii) At what temperature does solid water (ice) turn back to liquid water?

.....
[2]

[Total: 7]

© UCLES 2013

www.PapaCambridge.com

4 **(a)** Explain why metals are able to conduct electricity well, whereas insulators, like p[illegible] are very poor conductors.

.....

.....

.....

.....

.....

..... [4]

(b)

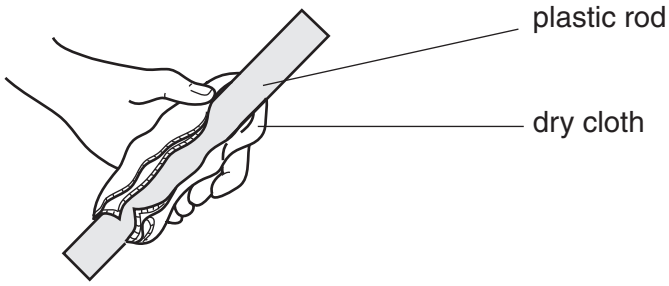

Fig. 4.1

A plastic rod is rubbed with a dry cloth, as shown in Fig. 4.1.

After this, the rod is held close to a girl's long hair. The hair is attracted to the rod.

Suggest why this happens.

.....

.....

..... [2]

[Total: 6]

© UCLES 2013

www.PapaCambridge.com

5

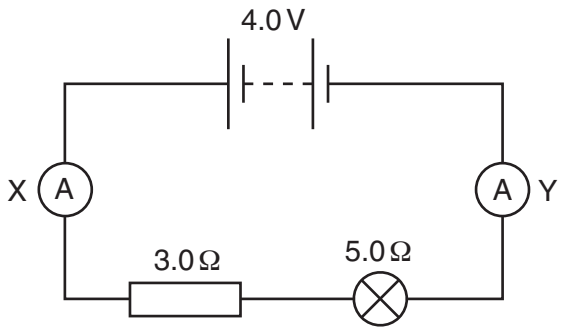

Fig. 5.1

Fig. 5.1 shows a circuit with two ammeters, X and Y.

(a) Name the component that has 5.0 Ω resistance.

.....[1]

(b) **(i)** Calculate the current in the circuit. Your answer must include the unit.

current = ...[5]

(ii) State the reading on

1. ammeter X, ...

2. ammeter Y. .....

[1]

(c) **(i)** On Fig. 5.1 show a voltmeter connected to record the potential difference across the resistor. Use the standard symbol for a voltmeter. [2]

(ii) Calculate the reading on the voltmeter.

reading = ... V [1]

[Total: 10]

© UCLES 2013

www.PapaCambridge.com

6 **(a)** A technician has an unmagnetised steel rod.

Describe how the technician can permanently magnetise the steel rod.

.....

.....

.....

.....

..... [2]

(b)

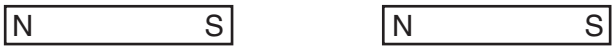

Fig. 6.1

The technician places two magnets on a bench, in the positions shown in Fig. 6.1.

Which of the following describes the magnetic force between the magnets? Tick one box.

attractive ☐

repulsive ☐

no force ☐ [1]

(c)

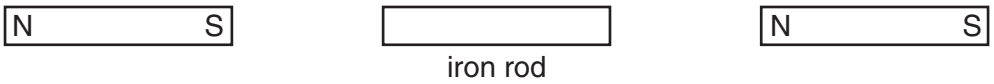

Fig. 6.2

The technician now places an unmagnetised iron rod between the magnets, as shown in Fig. 6.2.

On Fig. 6.2, label the N pole and the S pole induced on the iron rod. [1]

© UCLES 2013

www.PapaCambridge.com

(d)

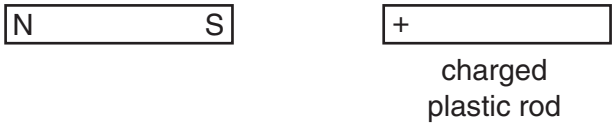

Fig. 6.3

Finally, the technician places one magnet and a charged plastic rod on the be shown in Fig. 6.3.

Which of the following describes the magnetic force between the magnet and the rod? Tick one box.

attractive ☐

repulsive ☐

no force ☐ [1]

[Total: 5]

7 Waves are either transverse or longitudinal.

Write either "transverse" or "longitudinal" in the space alongside each of the following descriptions.

description	type of wave
This type of wave has vibrations at right angles to the direction in which the wave energy is traveling.	
This type of wave has vibrations along the direction in which the wave energy is traveling.	
A sound wave is an example of this type of wave.	
A ripple on the surface of water is an example of this type of wave.	

[3]

[Total: 3]

© UCLES 2013

www.PapaCambridge.com

8

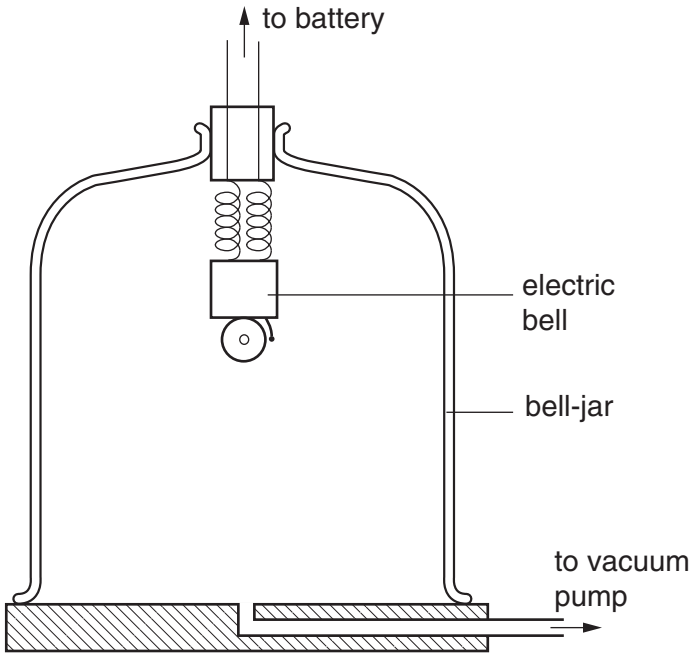

Fig. 8.1

(a) An electric bell hangs from flexible wires inside a glass bell-jar, as shown in Fig. 8.1.

(i) When air is present in the bell-jar, the electric bell can be heard ringing clearly.

What properties of sound does this observation illustrate? Tick the box alongside any appropriate answer.

sound travels through air	☐
sound travels through glass	☐
sound travels faster than light	☐
sound travels infinitely fast	☐

[2]

(ii) As the vacuum pump removes the air from the bell-jar, the sound becomes quieter. Eventually the sound cannot be heard at all, even though the bell can still be seen to be working.

Suggest what property of sound this observation demonstrates.

.....

..... [1]

© UCLES 2013

www.PapaCambridge.com

(b)

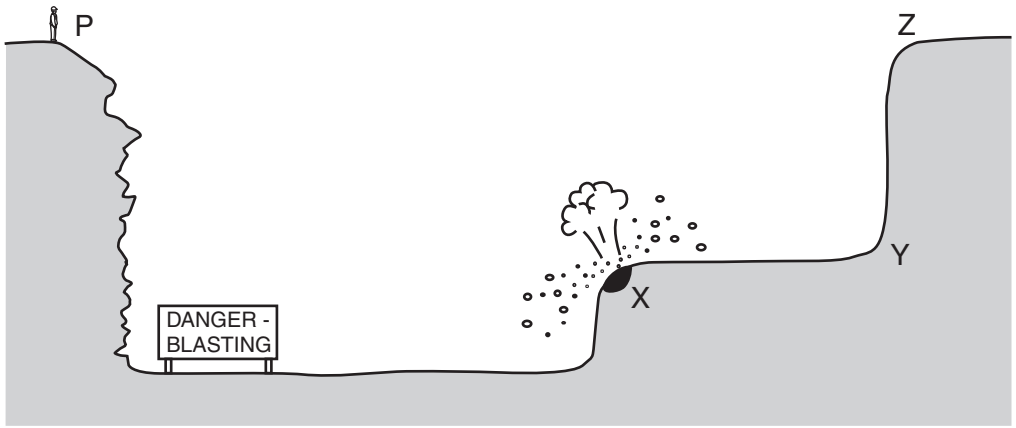

Fig. 8.2

Fig. 8.2 illustrates a quarry where rock blasting is being carried out.

An engineer at P sees the blast of an explosion at X, and after a short delay he hears two bangs separated by a very short interval.

(i) Explain why the engineer hears two bangs.

.....

.....

.....

..... [3]

(ii) The distance PX is 195 m and the short delay between seeing the blast and hearing the first bang is 0.60 s.

Calculate the speed of sound.

speed = ... m/s [3]

[Total: 9]

© UCLES 2013

www.PapaCambridge.com

9

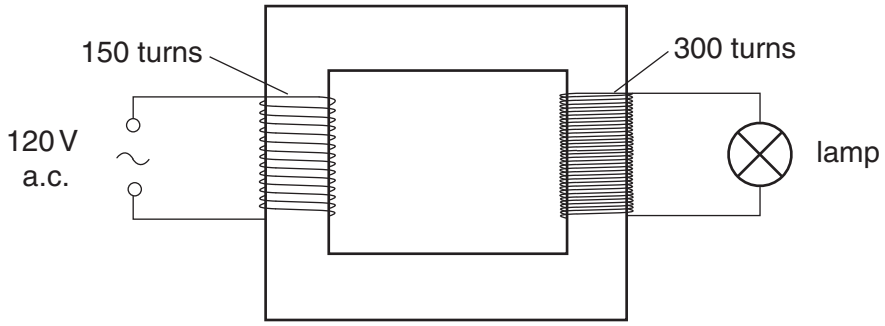

Fig. 9.1

(a) The transformer in Fig. 9.1 is being used in an attempt to light a lamp using a 12 mains supply. The lamp is designed for use in a country where the mains supp 240 V a.c.

(i) **1.** Calculate the voltage across the lamp in this arrangement.

voltage = ... V [3]

2. Comment on the brightness of the lamp in this arrangement.

.....

.....

.....[2]

(ii) The transformer is reversed, so that the 300 turn coil is connected to the 120 V a.c. supply and the 150 turn coil is connected to the lamp.

Comment on the brightness of the lamp in this arrangement. Explain your answer.

.....

.....

.....[2]

© UCLES 2013

www.PapaCambridge.com

(b)

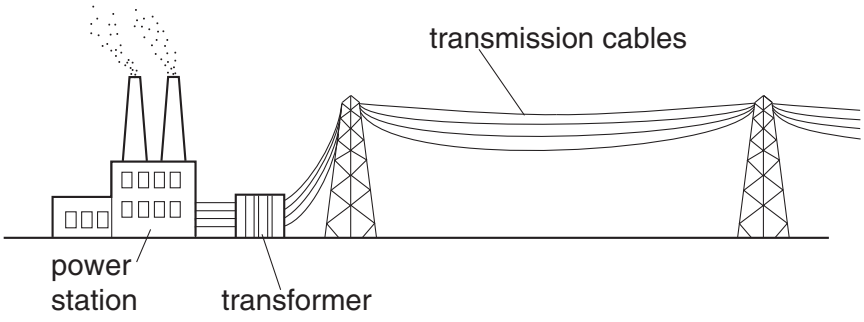

Fig. 9.2

In the National Grid system of electrical energy transmission, a transformer li[illegible] power station to the transmission cables, as shown in Fig. 9.2.

(i) Why is a transformer used here?

.....

.....[1]

(ii) What has to be done at the other end of the transmission cables, before connection is made to a factory in a town?

.....

.....[1]

[Total: 9]

www.PapaCambridge.com

10

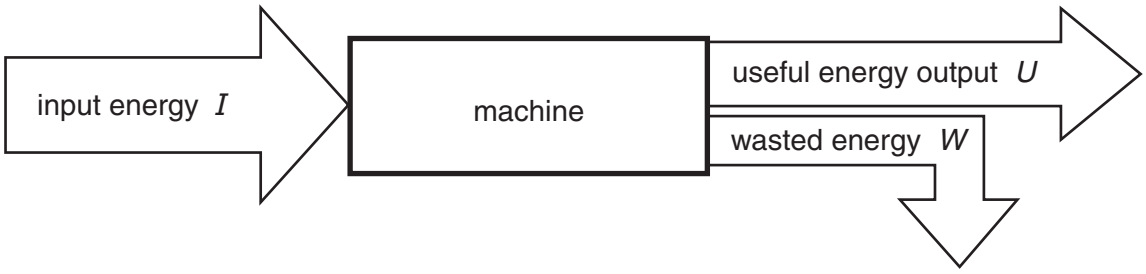

Fig. 10.1

Fig. 10.1 illustrates the energy into and out of a machine.

(a) Write an equation that links I, U and W.

[1]

(b) Which of these three quantities needs to be as low as possible in order to keep the efficiency of the machine as high as possible?

.....[1]

(c) The machine gets older and parts of it become worn.

Suggest what is likely to happen, for the same input energy I, to

(i) the useful energy output U, ...

(ii) the wasted energy W, ...

(iii) the efficiency of the machine. .....

[3]

[Total: 5]

© UCLES 2013

www.PapaCambridge.com

11

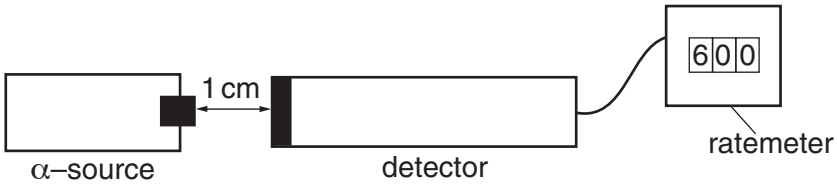

Fig. 11.1

(a) The α-particle source in Fig. 11.1 is placed 1 cm from a radiation detector conne a ratemeter. The ratemeter gives a count-rate reading of 600 counts / min.

The source is then moved to a distance of 50 cm from the detector and the count-rate reading on the ratemeter becomes 25 counts / min.

Predict what the count-rate will be when the source is moved to a distance of 100 cm from the detector. Explain your answer.

count-rate = ... counts / min

explanation .....

.....[2]

(b)

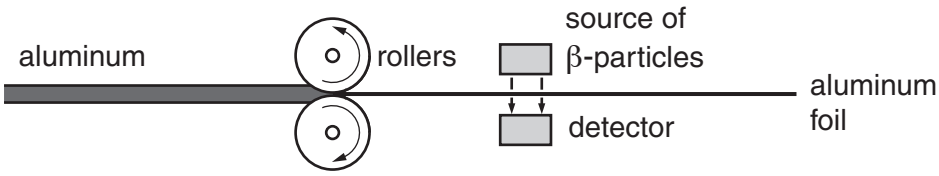

Fig. 11.2

Fig. 11.2 shows aluminum being rolled into a thin sheet suitable for cooking foil. β-particles are being used to monitor and control the thickness of the foil.

(i) An adjustment to the rollers is made and the foil becomes thicker.

What happens to the rate at which β-particles are detected?

.....[1]

(ii) Assuming that all suitable safety precautions are taken, explain

1. why α-particles would not be suitable in this application,

.....

.....

2. why γ-rays would not be suitable in this application.

.....

.....
[2]

[Total: 5]

© UCLES 2013

www.PapaCambridge.com

12 The nucleus of uranium-238 is represented in nuclide notation as $^{238}_{92}U$.

(a) **(i)** State the meaning of the *nucleon number* of a nuclide.

.....

.....

(ii) State the value of the nucleon number of $^{238}_{92}U$.

.....
[2]

(b) A nucleus of $^{238}_{92}U$ decays by emitting an α-particle. It becomes a nucleus of thorium (Th).

(i) State

1. the nucleon number of an α-particle, ...

2. the proton number of an α-particle. .....
[2]

(ii) In nuclide notation, the thorium nucleus formed is written as $^{X}_{Y}Th$.

State the values of

1. X ..... ,

2. Y ..... .
[2]

(c) **(i)** How many electrons are to be found in a neutral atom of $^{238}_{92}U$? .....

(ii) Where in the atom are these electrons to be found?

.....
[2]

[Total: 8]

Permission to reproduce items where third-party owned material protected by copyright is included has been sought and cleared where possible. Every reasonable effort has been made by the publisher (UCLES) to trace copyright holders, but if any items requiring clearance have unwittingly been included, the publisher will be pleased to make amends at the earliest possible opportunity.

University of Cambridge International Examinations is part of the Cambridge Assessment Group. Cambridge Assessment is the brand name of University of Cambridge Local Examinations Syndicate (UCLES), which is itself a department of the University of Cambridge.

© UCLES 2013