www.PapaCambridge.com

UNIVERSITY OF CAMBRIDGE INTERNATIONAL EXAMINATIONS
International General Certificate of Secondary Education

CANDIDATE NAME

CENTRE NUMBER

CANDIDATE NUMBER

6080480336

COMBINED SCIENCE **0653/02**

Paper 2 (Core) **May/June 2007**

1 hour 15 minutes

Candidates answer on the Question Paper.

No Additional Materials are required.

READ THESE INSTRUCTIONS FIRST

Write your Centre number, candidate number and name on all the work you hand in.
Write in dark blue or black pen.
You may use a soft pencil for any diagrams, graphs, tables or rough working.
Do not use staples, paper clips, highlighters, glue or correction fluid.
DO **NOT** WRITE IN ANY BARCODES.

Answer **all** questions.
A copy of the Periodic Table is printed on page 20.

At the end of the examination, fasten all your work securely together.
The number of marks is given in brackets [ ] at the end of each question or part question.

For Examiner's Use	
1	
2	
3	
4	
5	
6	
7	
8	
9	
Total	

This document consists of **18** printed pages and **2** blank pages.

© UCLES 2007

UNIVERSITY of CAMBRIDGE International Examinations

BLANK PAGE

www.PapaCambridge.com

www.PapaCambridge.com

For Examiner's Use

1

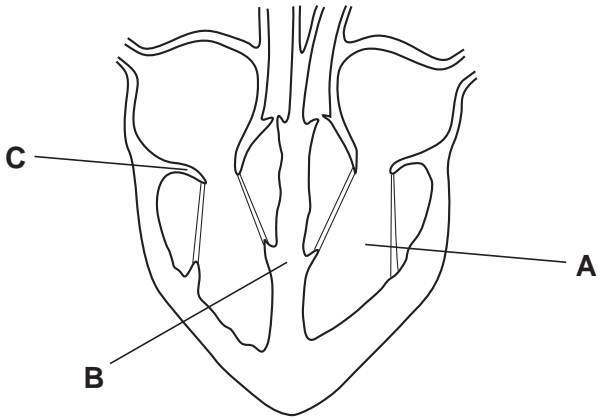

Fig. 1.1

Fig. 1.1 shows a vertical section through a human heart, drawn as though the pe
facing you.

(a) Name the parts of the heart labelled **A**, **B** and **C**.

A .....

B .....

C ..... [3]

(b) **(i)** Use a pencil to lightly shade in the places in Fig. 1.1 where there is oxygenated blood. [1]

(ii) Where does the blood become oxygenated?

..... [1]

(c) On the diagram, draw **two** arrows to show how blood travels through the left hand side of the heart. [1]

(d) The heart muscle is supplied with blood through the coronary arteries.

Explain why a blockage in these arteries can cause a heart attack.

.....

.....

..... [2]

www.PapaCambridge.com

For Examiner's Use

2

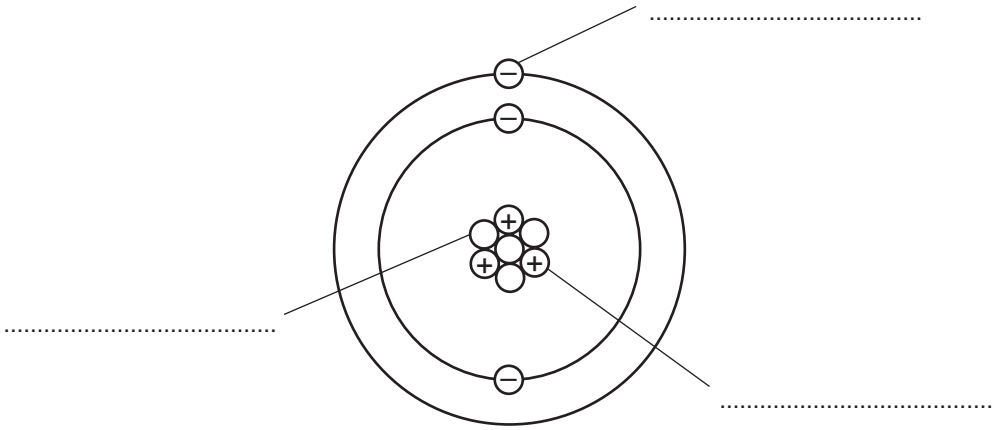

Fig. 2.1

Fig. 2.1 shows the structure of an atom of an element **Q**.

(a) **(i)** Label the particles shown in Fig. 2.1. [3]

(ii) Use the Periodic Table on page 20 to find the chemical symbol of element **Q**, and explain your answer.

chemical symbol of **Q** .....

explanation .....

..... [2]

(b)

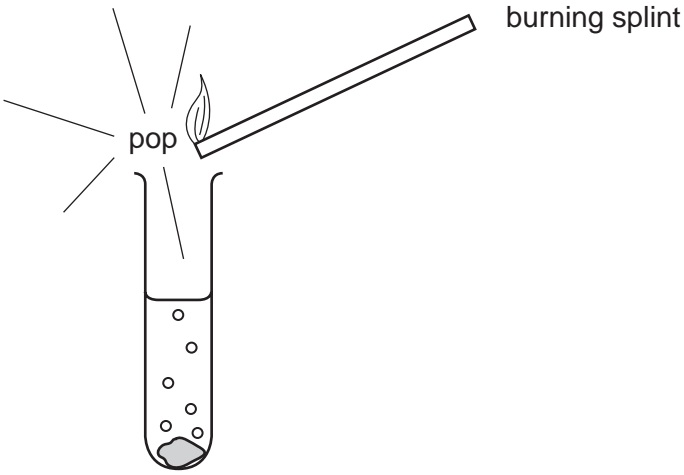

Fig. 2.2

Fig. 2.2 shows calcium metal reacting in water which contains Universal Indicator. The gas produced during the reaction was tested as shown.

(i) Name the gas produced in this reaction.

..... [1]

www.PapaCambridge.com

For Examiner's Use

(ii) State and explain the colour change of the Universal Indicator during the rea

.....

.....

..... [2]

(c)

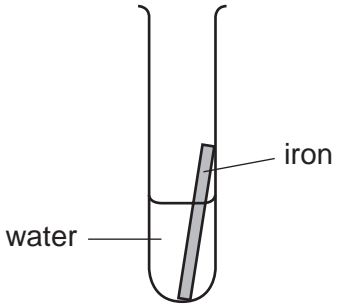

Fig. 2.3

The piece of iron in Fig. 2.3 will take part in a chemical reaction which involves water.

State two ways in which the reaction of iron in Fig. 2.3 is different from the reaction of calcium in Fig. 2.2.

1. .....

.....

2. .....

..... [2]

www.PapaCambridge.com

For Examiner's Use

3 **(a)** A model car is at rest. A force is applied and it starts to move.

(i) Complete the formula for calculating the work done on the model car using some of the words in the list.

acceleration **distance moved** **force applied** **speed** **time taken**

work done on model car = ... X ..... [2]

(ii) State **one** other way in which a force can affect an object.

..... [1]

(b)

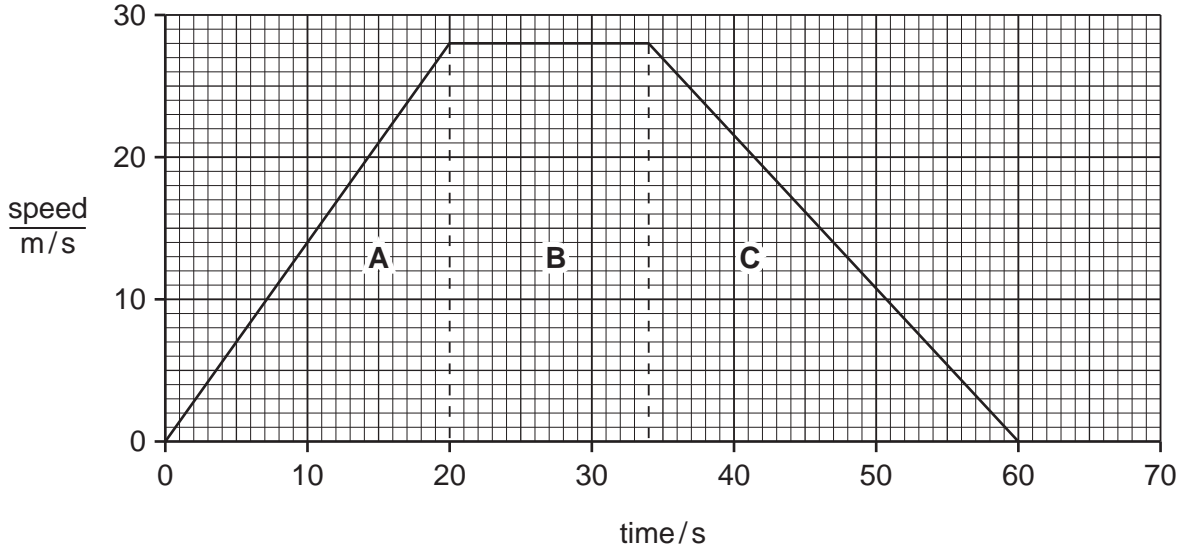

Fig. 3.1

Fig. 3.1 shows the speed-time graph for a car journey.

(i) Which section of the graph, **A**, **B**, or **C**, represents a constant speed?

Explain your answer.

.....

..... [1]

www.PapaCambridge.com

For Examiner's Use

(ii) Calculate the acceleration of the car during the first 20 seconds.

Show your working.

.....m/s^2 [2]

(c)

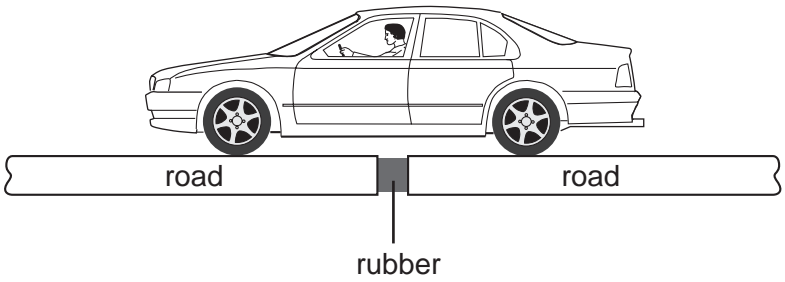

The car travels over a long bridge. The bridge is made in sections, with gaps between each section. The gaps are filled with rubber.

Suggest why

(i) these gaps are left,

.....

..... [1]

(ii) these gaps are filled with rubber.

.....

..... [1]

www.PapaCambridge.com

For Examiner's Use

4 In Mexico, some areas of tropical rainforest have been cleared for growing cacao. Beans from cacao trees are used for making chocolate. The beans are seeds, and develop from fertilised flowers.

Bats are flying mammals. Table 4.1 shows information about the numbers of bats found in an undisturbed tropical rainforest and in a cacao plantation.

Table 4.1

habitat	number of different species of bats	number of bat species found **only** in that habitat	number of individual bats
undisturbed rainforest	27	14	423
cacao plantation	21	1	644

(a) Which habitat has the higher species diversity of bats?

Explain your answer.

habitat .....

explanation ..... [1]

(b) Using the data in Table 4.1, suggest **one** reason, other than species diversity, why leaving some areas of tropical rainforests undisturbed is important for the conservation of bats.

.....

..... [1]

www.PapaCambridge.com

For Examiner's Use

(c)

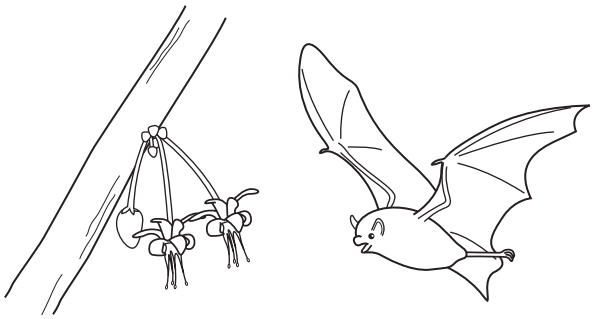

Some bats feed on nectar.

(i) How might this explain the results for the numbers of individual bats in the two habitats?

.....

..... [1]

(ii) Explain how bats could help to increase the yield of beans from a cacao plantation.

.....

.....

..... [2]

(d) Complete these sentences, using some of the words in the list.

clones genetically not sexually unhealthy zygotes

Cacao trees can reproduce ..... , using flowers and making seeds.

The new trees that are produced are ..... different from each other.

Farmers can propagate cacao trees asexually. The new trees that are produced are

..... [3]

(e) Farmers allow other plants to grow underneath the cacao trees.

Explain how this could help to reduce soil erosion.

.....

.....

..... [2]

www.PapaCambridge.com

For Examiner's Use

5

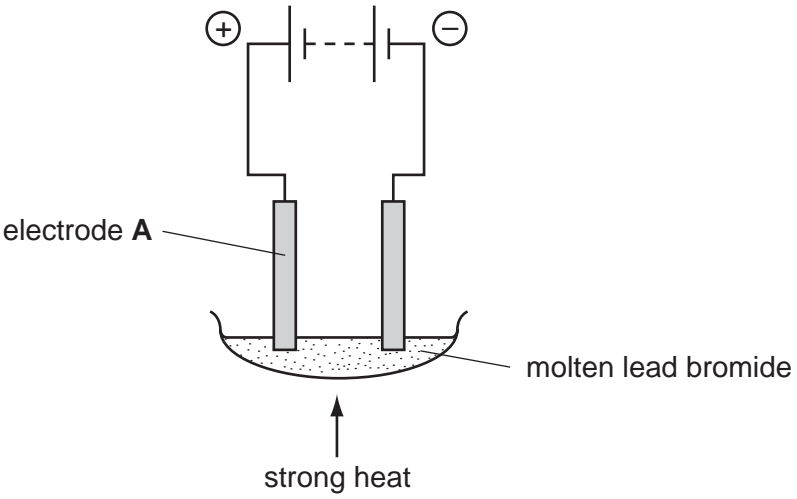

Fig. 5.1

Lead bromide is a compound. It can be broken down into its elements by usi apparatus shown in Fig. 5.1.

(a) **(i)** Name the process shown in Fig. 5.1.

..... [1]

(ii) Name the non-metallic element which is produced in this process.

..... [1]

(iii) Explain why the lead bromide shown in Fig. 5.1 has to be molten in order for the process to work.

.....

..... [1]

(iv) Is electrode **A** in Fig. 5.1 the anode or the cathode?

Explain your answer.

.....

..... [1]

www.PapaCambridge.com

For Examiner's Use

(b) A process similar to that in Fig. 5.1 is used in the chemical industry to produ important element chlorine.

(i) The formula of the molecules in chlorine gas is Cl_2.

Explain what is meant by this formula.

.....

.....

..... [2]

(ii) Chlorine is used to treat water supplies.

Explain this use of chlorine.

.....

..... [1]

(iii) Chlorine reacts with aluminium to form aluminium chloride.
The symbolic equation for this reaction is shown below.

Complete the balancing of this equation.

$$2\,Al + \ldots\ldots\ldots\ldots\ Cl_2 \longrightarrow 2\,AlCl_3$$

[1]

www.PapaCambridge.com

6

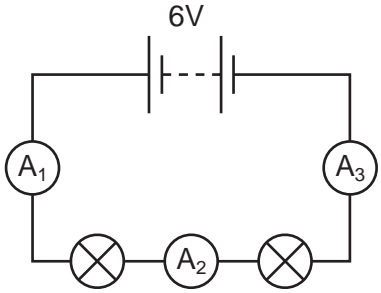

Fig. 6.1

(a) Fig. 6.1 shows a simple circuit containing two identical lamps.

Ammeter $\mathbf{A_1}$ reads 0.15 A.

Write down the readings on

ammeter $\mathbf{A_2}$, ...

ammeter $\mathbf{A_3}$. ..... [1]

(b)

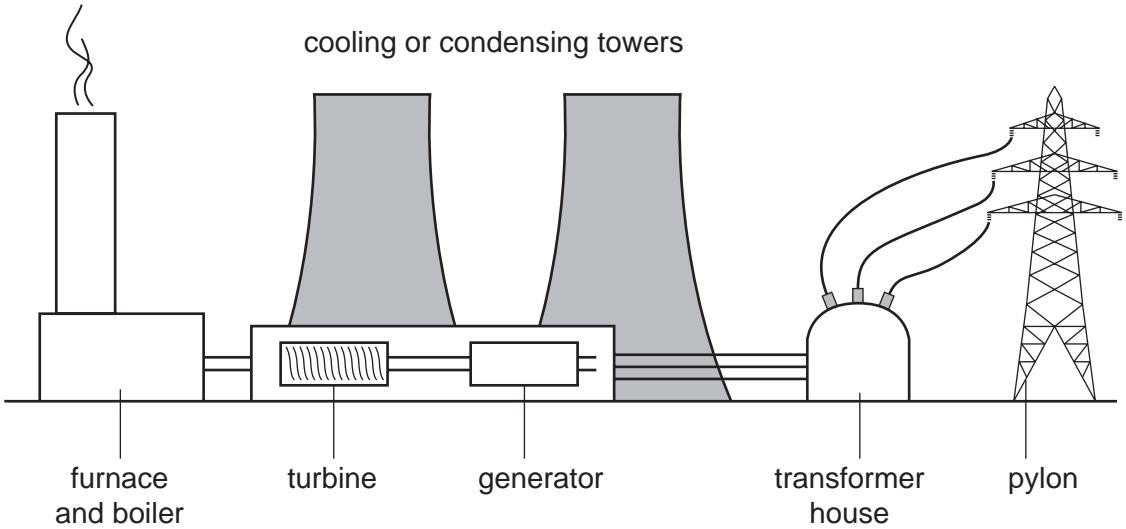

Fig. 6.2

Fig. 6.2 shows an electricity generating station.

(i) Name two fossil fuels which could be burned in the furnace to heat water in the boiler.

1. .....

2. ..... [2]

www.PapaCambridge.com

For Examiner's Use

(ii) Complete the energy transfer statements below.

In the furnace ..... energy is converted into heat energy.

In the turbine the energy in the steam is converted into the .....

energy of the turbine.

The generator converts kinetic energy into ..... energy. [3]

(iii) The electrical output from a power station is at 25 000 V. The voltage is stepped up to 400 000 V by a transformer. The number of turns on the primary coil is 20 000.

Calculate the number of turns on the secondary coil.

State the formula that you use and show your working.

formula used

working

.....turns [3]

(iv) Why does the electrical output from this power station have to be a.c.?

.....

..... [1]

www.PapaCambridge.com

For Examiner's Use

7

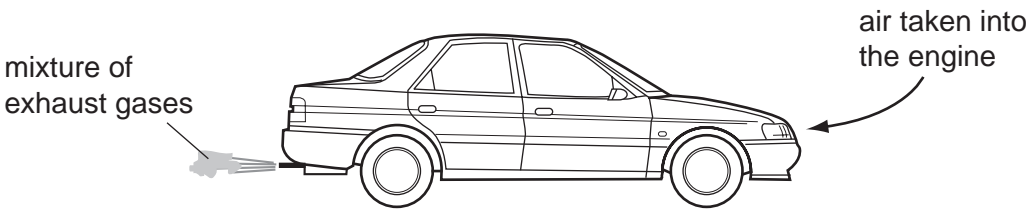

Fig. 7.1

Fig. 7.1 shows a car in motion. The energy which is needed to make the car move from the burning of a mixture of air and fuel in the engine.

(a) Air is a mixture of gases.

(i) Which gas makes up the greatest percentage of the air?

..... [1]

(ii) Describe **one** difference between a **mixture** of two gases and a **compound** formed from two gases.

.....

.....

..... [1]

(b) In some modern cars, two fuels are used. One of these is hydrogen gas and the other is gasoline, a mixture of hydrocarbons. Only one fuel is used at a time.

(i) Explain why the fuel is said to be oxidised in the engine.

.....

..... [1]

(ii) Suggest why, when hydrogen is used, the exhaust gases are not toxic (poisonous), but when gasoline is used the exhaust gases are toxic.

.....

.....

..... [2]

www.PapaCambridge.com

For Examiner's Use

(iii) Describe a chemical test which could be used to show that the exhaust contain carbon dioxide.

.....

.....

..... [2]

(c) The car battery contains sulphuric acid.

(i) State the chemical formula of sulphuric acid.

..... [1]

(ii) Underline **one** of the following substances to show which could be used to neutralise a spillage of sulphuric acid **safely**.

sodium **sodium carbonate** **sodium chloride** **sodium sulphate**

[1]

www.PapaCambridge.com

For Examiner's Use

8 **(a)** Explain why sound needs a medium to travel through.

.....

.....

..... [2]

(b)

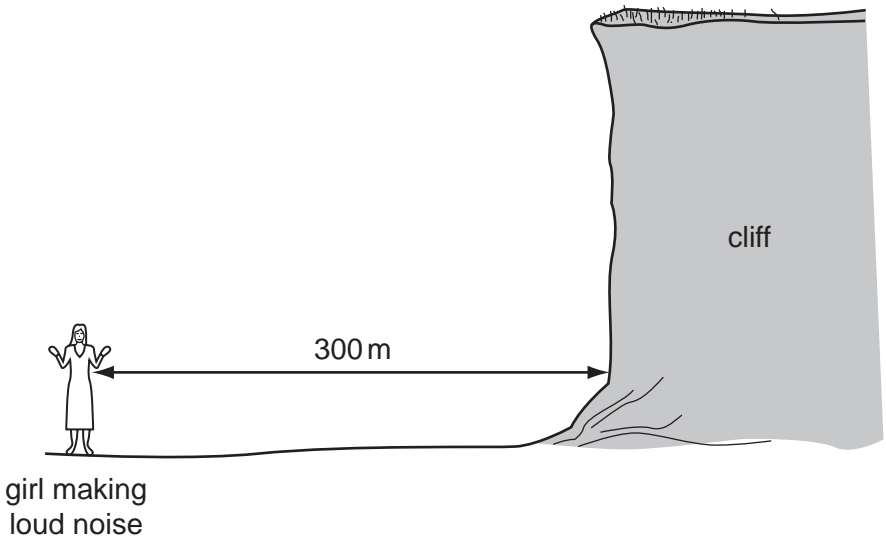

Fig. 8.1

Fig. 8.1 shows a student carrying out an experiment to find the speed of sound in air.

She stood 300 m from the edge of a cliff and made a loud noise. The echo reached her 2.0 s later.

Calculate the speed of sound in air using these results.

State the formula that you use and show your working.

formula used

working

..... m / s [2]

www.PapaCambridge.com

For Examiner's Use

(c) A sound has a frequency of 500 Hz.

(i) Explain the meaning of the term *frequency*.

.....

..... [1]

(ii) State the approximate range of audible frequencies detected by the normal human ear.

..... [1]

(d)

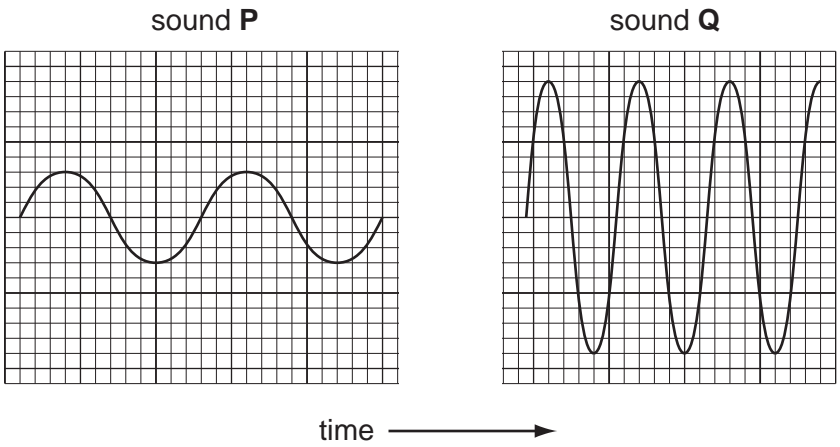

Fig. 8.2

Fig. 8.2 shows the oscilloscope trace of two different sounds, **P** and **Q**. The settings on the oscilloscope are exactly the same for both.

State two ways in which sound **P** differs from sound **Q**.

1. .....

.....

2. .....

..... [2]

www.PapaCambridge.com

For Examiner's Use

9 **(a)** Cells in all of our tissues need a constant supply of glucose. Glucose is trans around the body in the blood.

(i) Name the part of the blood in which glucose is transported.

..... [1]

(ii) Explain why cells in the human body need glucose.

.....

.....

..... [2]

(b) Plants make glucose in photosynthesis. They can then build the glucose into other substances, including cellulose and proteins.

(i) State the function of cellulose in a plant.

..... [1]

(ii) Describe how you would test part of a plant to see if it contains proteins.

.....

.....

.....

..... [3]

(c) All metabolic reactions in animals and plants are catalysed by enzymes. The temperature at which an enzyme works best is called its optimum temperature.

Plant enzymes are denatured at lower temperatures than human enzymes.

(i) Explain what is meant by the term *denatured*.

.....

..... [1]

(ii) Explain why it is an advantage to plants that their enzymes have a lower optimum temperature than human enzymes.

.....

..... [1]

BLANK PAGE

www.PapaCambridge.com

DATA SHEET
The Periodic Table of the Elements

Group I	Group II											Group III	Group IV	Group V	Group VI	Group VII	Group 0
							1 **H** Hydrogen 1										4 **He** Helium 2
7 **Li** Lithium 3	9 **Be** Beryllium 4											11 **B** Boron 5	12 **C** Carbon 6	14 **N** Nitrogen 7	16 **O** Oxygen 8	19 **F** Fluorine 9	20 **Ne** Neon 10
23 **Na** Sodium 11	24 **Mg** Magnesium 12											27 **Al** Aluminium 13	28 **Si** Silicon 14	31 **P** Phosphorus 15	32 **S** Sulphur 16	35.5 **Cl** Chlorine 17	40 **Ar** Argon 18
39 **K** Potassium 19	40 **Ca** Calcium 20	45 **Sc** Scandium 21	48 **Ti** Titanium 22	51 **V** Vanadium 23	52 **Cr** Chromium 24	55 **Mn** Manganese 25	56 **Fe** Iron 26	59 **Co** Cobalt 27	59 **Ni** Nickel 28	64 **Cu** Copper 29	65 **Zn** Zinc 30	70 **Ga** Gallium 31	73 **Ge** Germanium 32	75 **As** Arsenic 33	79 **Se** Selenium 34	80 **Br** Bromine 35	84 **Kr** Krypton 36
85 **Rb** Rubidium 37	88 **Sr** Strontium 38	89 **Y** Yttrium 39	91 **Zr** Zirconium 40	93 **Nb** Niobium 41	96 **Mo** Molybdenum 42	**Tc** Technetium 43	101 **Ru** Ruthenium 44	103 **Rh** Rhodium 45	106 **Pd** Palladium 46	108 **Ag** Silver 47	112 **Cd** Cadmium 48	115 **In** Indium 49	119 **Sn** Tin 50	122 **Sb** Antimony 51	128 **Te** Tellurium 52	127 **I** Iodine 53	131 **Xe** Xenon 54
133 **Cs** Caesium 55	137 **Ba** Barium 56	139 **La** Lanthanum 57 *	178 **Hf** Hafnium 72	181 **Ta** Tantalum 73	184 **W** Tungsten 74	186 **Re** Rhenium 75	190 **Os** Osmium 76	192 **Ir** Iridium 77	195 **Pt** Platinum 78	197 **Au** Gold 79	201 **Hg** Mercury 80	204 **Tl** Thallium 81	207 **Pb** Lead 82	209 **Bi** Bismuth 83	**Po** Polonium 84	**At** Astatine 85	**Rn** Radon 86
Fr Francium 87	226 **Ra** Radium 88	227 **Ac** Actinium 89 †															

140 **Ce** Cerium 58	141 **Pr** Praseodymium 59	144 **Nd** Neodymium 60	**Pm** Promethium 61	150 **Sm** Samarium 62	152 **Eu** Europium 63	157 **Gd** Gadolinium 64	159 **Tb** Terbium 65	162 **Dy** Dysprosium 66	165 **Ho** Holmium 67	167 **Er** Erbium 68	169 **Tm** Thulium 69	173 **Yb** Ytterbium 70	175 **Lu** Lutetium 71
232 **Th** Thorium 90	**Pa** Protactinium 91	238 **U** Uranium 92	**Np** Neptunium 93	**Pu** Plutonium 94	**Am** Americium 95	**Cm** Curium 96	**Bk** Berkelium 97	**Cf** Californium 98	**Es** Einsteinium 99	**Fm** Fermium 100	**Md** Mendelevium 101	**No** Nobelium 102	**Lr** Lawrencium 103

*58-71 Lanthanoid series
†90-103 Actinoid series

Key

a	
X	a = relative atomic mass
	X = atomic symbol
b	b = proton (atomic) number

The volume of one mole of any gas is 24 dm^3 at room temperature and pressure (r.t.p.).

www.PapaCambridge.com

Permission to reproduce items where third-party owned material protected by copyright is included has been sought and cleared where possible. Every reasonable effort has been made by the publisher (UCLES) to trace copyright holders, but if any items requiring clearance have unwittingly been included, the publisher will be pleased to make amends at the earliest possible opportunity.

University of Cambridge International Examinations is part of the Cambridge Assessment Group. Cambridge Assessment is the brand name of University of