www.PapaCambridge.com

UNIVERSITY OF CAMBRIDGE INTERNATIONAL EXAMINATIONS
International General Certificate of Secondary Education

COMBINED SCIENCE **0653/01**

Paper 1 Multiple Choice **May/June 2008**

45 minutes

Additional Materials: Multiple Choice Answer Sheet
Soft clean eraser
Soft pencil (type B or HB is recommended)

READ THESE INSTRUCTIONS FIRST

Write in soft pencil.
Do not use staples, paper clips, highlighters, glue or correction fluid.
Write your name, Centre number and candidate number on the Answer Sheet in the spaces provided unless this has been done for you.

There are **forty** questions on this paper. Answer **all** questions. For each question there are four possible answers **A**, **B**, **C** and **D**.
Choose the **one** you consider correct and record your choice in **soft pencil** on the separate Answer Sheet.

Read the instructions on the Answer Sheet very carefully.

Each correct answer will score one mark. A mark will not be deducted for a wrong answer.
Any rough working should be done in this booklet.
A copy of the Periodic Table is printed on page 20.

This document consists of **18** printed pages and **2** blank pages.

© UCLES 2008
UNIVERSITY of CAMBRIDGE International Examinations

www.PapaCambridge.com

1 Which part of a plant cell is formed from cellulose?

A cell surface membrane

B cell wall

C chloroplasts

D cytoplasm

2

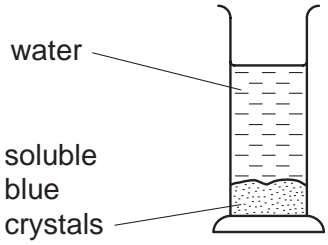

An experiment is set up as shown.

After several hours, the water turns blue.

Which process causes this colour change to take place?

A absorption

B diffusion

C digestion

D evaporation

3 The enzyme catalase is found in liver cells. A cube of boiled liver and a cube of raw liver are added to solutions of hydrogen peroxide.

Which shows the result of this experiment?

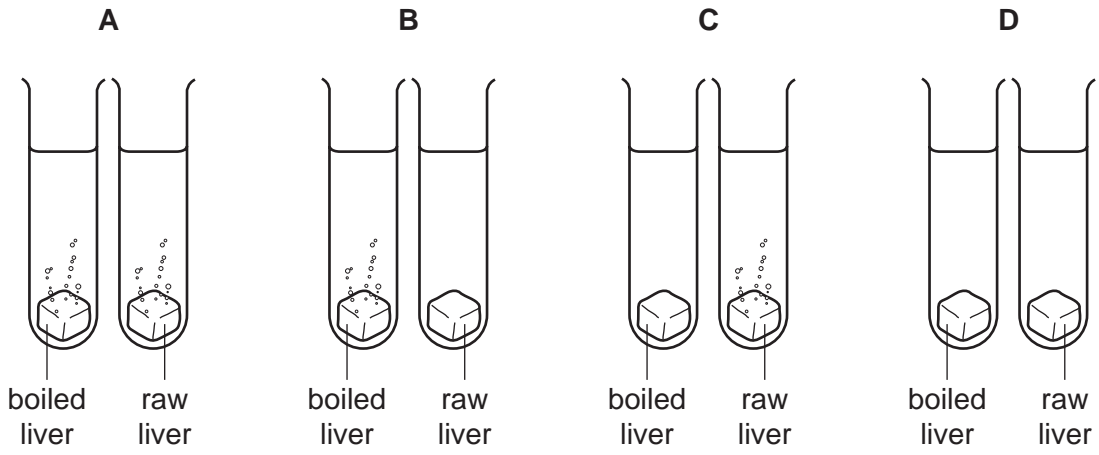

www.PapaCambridge.com

4 Which two chemical substances are required for photosynthesis?

A carbon dioxide and glucose

B glucose and oxygen

C oxygen and water

D water and carbon dioxide

5

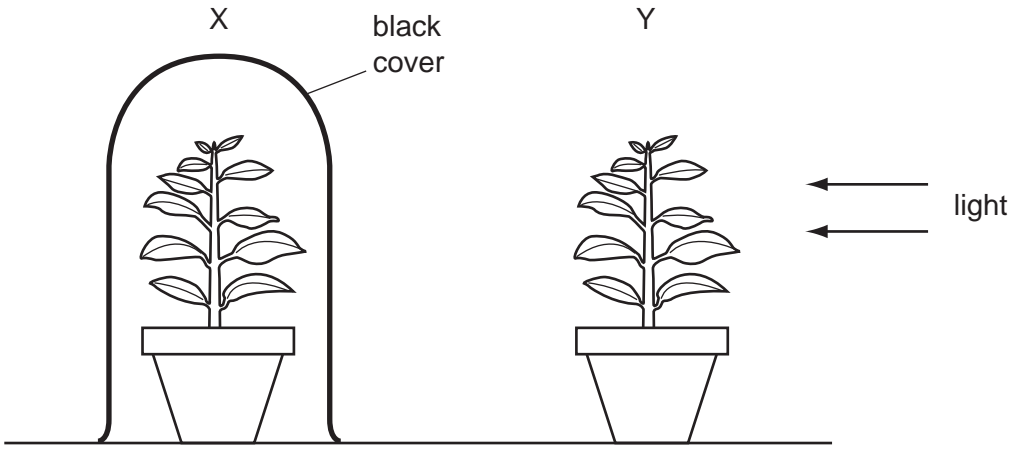

The diagram shows two identical plants in different conditions.

Which processes occur in plant X and in plant Y?

	X		Y	
	photosynthesis	respiration	photosynthesis	respiration
A	✓	✗	✓	✗
B	✗	✓	✓	✓
C	✗	✓	✓	✗
D	✗	✗	✓	✓

key
✓ = process occurs
✗ = process does not occur

6 The blockage of which blood vessel causes a heart attack?

A aorta

B coronary artery

C pulmonary artery

D pulmonary vein

www.PapaCambridge.com

7

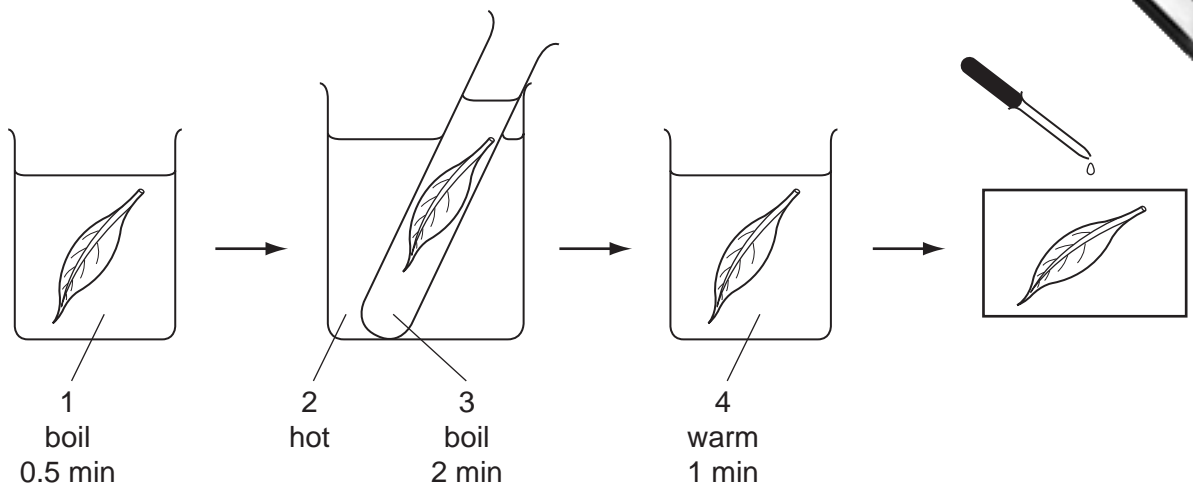

The flow chart shows a green leaf being tested for the presence of starch.

What are substances 1, 2, 3 and 4?

	1	2	3	4
A	alcohol	water	iodine	water
B	water	alcohol	water	iodine
C	water	water	alcohol	iodine
D	water	water	alcohol	water

8 How does drinking alcohol affect the nervous system?

	time taken for impulse to pass from receptor to CNS	time taken for impulse to pass from CNS to effector
A	decreases	decreases
B	decreases	increases
C	increases	decreases
D	increases	increases

www.PapaCambridge.com

9

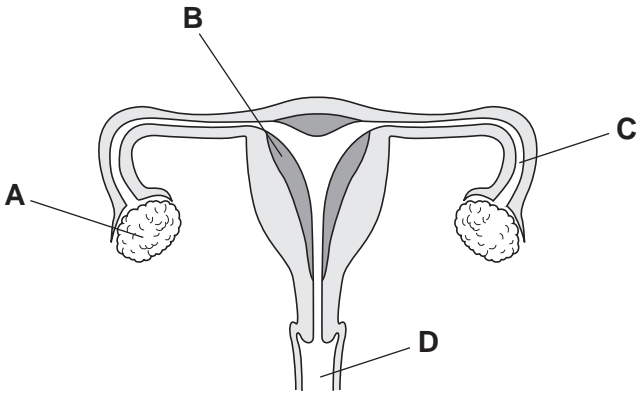

The diagram shows a section through the female reproductive system.

Where is the fertilised ovum implanted?

10

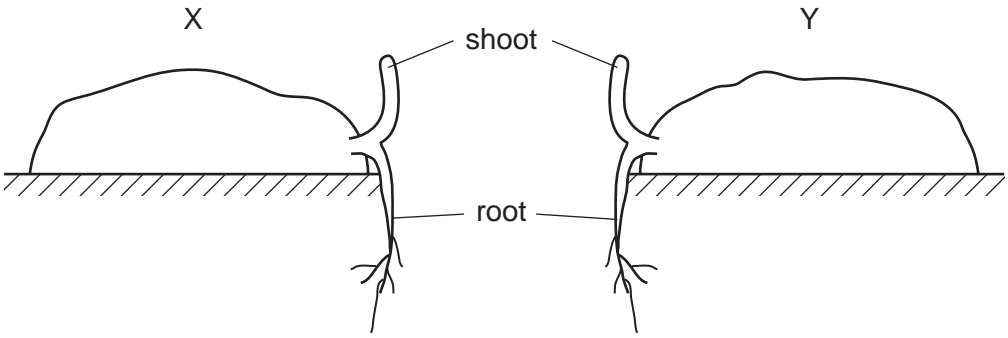

A potato is cut into two portions, X and Y. Both portions produce shoots that grow into new plants.

Which statement about the two new plants is **not** true?

A They are clones.

B They come from different zygotes.

C They contain identical genes in each cell.

D They have the same parent.

11 Which type of variation can be inherited by offspring?

	variation caused by genes	variation caused by environment
A	✓	✓
B	✓	✗
C	✗	✓
D	✗	✗

key

✓ = variation can be inherited

✗ = variation cannot be inherited

www.PapaCambridge.com

12

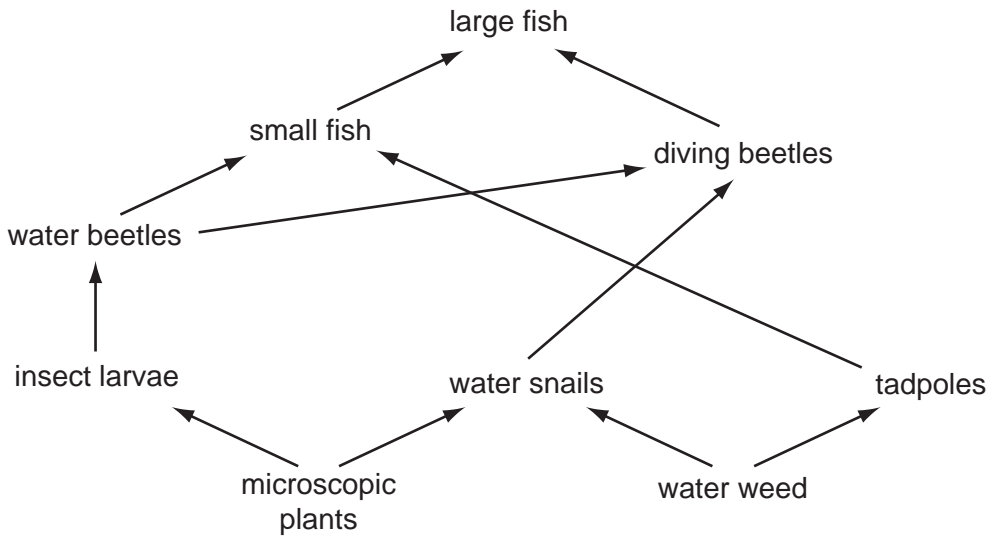

The diagram shows a food web for a lake.

Which is a food chain from this web?

A microscopic plants → tadpoles → small fish → large fish

B microscopic plants → insect larvae → water beetles → tadpoles

C microscopic plants → water snails → diving beetles → large fish

D microscopic plants → water snails → water weed → tadpoles

13 Which procedure would reduce soil erosion?

A allowing large numbers of sheep to graze on grassland

B changing sloping farmland into terraced fields

C cutting down rainforests for agricultural use

D reducing the number of trees on hillsides

14 Which method of separation can be used to obtain pure water from aqueous potassium chloride?

A chromatography

B crystallisation

C distillation

D filtration

www.PapaCambridge.com

15 Which diagrams correctly show the displayed formula of ammonia and of carbon diox

	ammonia	carbon dioxide
A	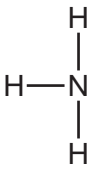	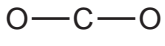
B	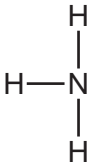	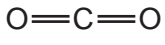
C	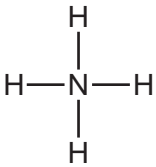	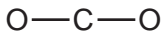
D	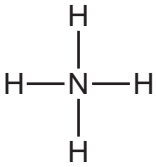	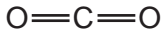

16 The numbers of neutrons and protons present in the nuclei of four atoms are shown.

atom	number of neutrons	number of protons
1	11	12
2	12	11
3	13	13
4	13	11

Which two atoms are of the same element?

A 1 and 2 **B** 2 and 3 **C** 2 and 4 **D** 3 and 4

www.PapaCambridge.com

17 How many atoms are present in each of the molecules of the following components i

	nitrogen	noble gases	oxygen	water vapour
A	1	1	1	2
B	2	1	2	3
C	2	2	2	2
D	2	2	2	3

18

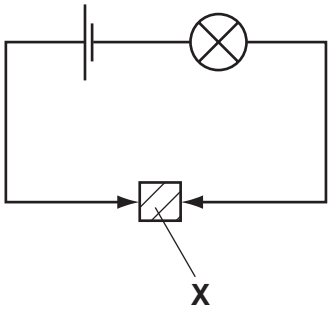

A solid **X** is placed in the circuit shown. The lamp lights.

What could solid **X** be?

	steel	graphite
A	✓	✓
B	✓	✗
C	✗	✓
D	✗	✗

19 Which metal reacts dangerously when added to dilute sulphuric acid?

A copper

B magnesium

C sodium

D zinc

www.PapaCambridge.com

20

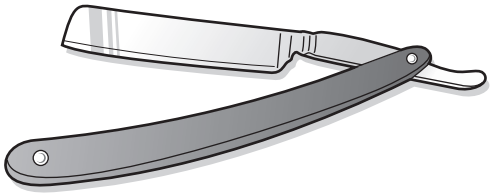

The diagram shows a razor used in shaving.

Why is the razor made of stainless steel and **not** pure iron?

A It is a compound but iron is an element.

B It is easier to polish than is iron.

C It is more brittle than iron.

D It is more resistant to rusting than is iron.

21

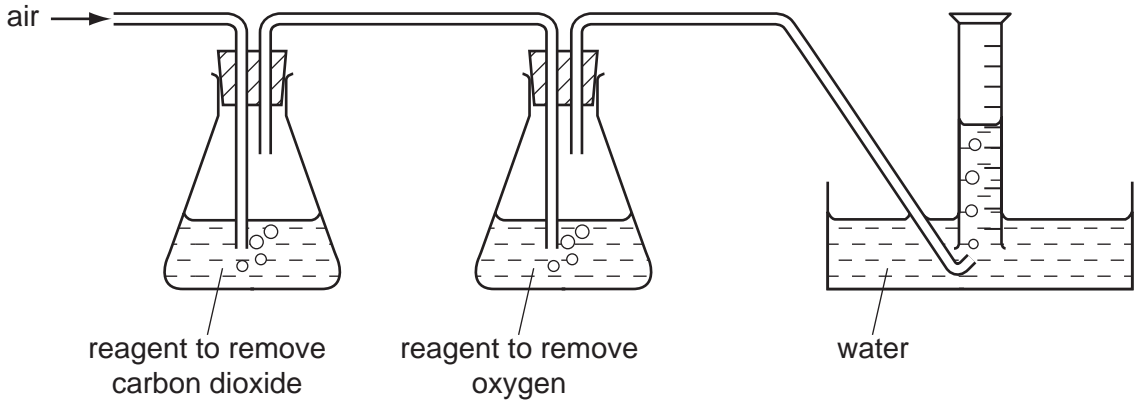

The diagram shows an experiment on the composition of air.

The volume of the air that passes into the apparatus is 100 cm^3.

What is the volume and the composition of the gas collected in the measuring cylinder?

	volume / cm^3	composition
A	20	pure nitrogen
B	20	nitrogen and other gases
C	80	pure nitrogen
D	80	nitrogen and other gases

www.PapaCambridge.com

22 Which aqueous reagents give a white precipitate when added to aqueous zinc chlorid

	sodium hydroxide	barium nitrate	silver nitrate
A	✓	✓	✓
B	✓	✓	✗
C	✓	✗	✓
D	✗	✓	✓

23 Some calcium carbonate and hydrochloric acid start to react. Water is then added to the reaction mixture.

What happens to the speed of the reaction?

A It decreases.

B It increases.

C It stays the same.

D It stops.

24

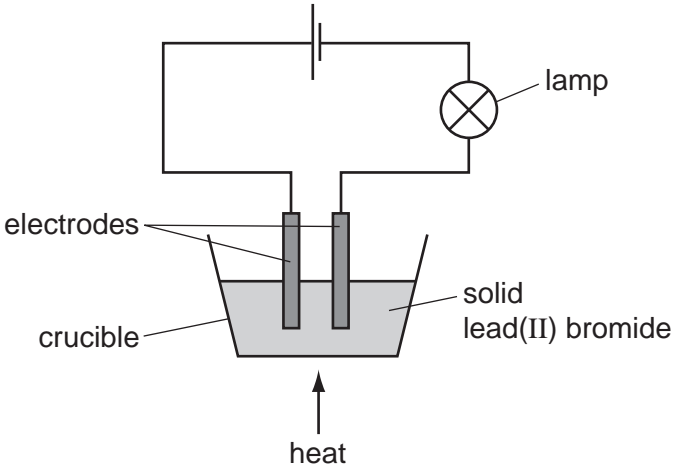

The apparatus shown is set up.

The crucible needs to be heated for the bulb to give out light.

Why is heat needed?

A An exothermic reaction takes place in the crucible.

B Electrodes only conduct electricity when hot.

C Heat causes the lead(II) bromide to react with air.

D The lead(II) bromide has to be melted.

www.PapaCambridge.com

25 Crude oil (petroleum) is a source of hydrocarbon fuels.

Other fuels are coal and wood.

Are coal, wood and crude oil described as ‘fossil fuels’?

	coal	wood	crude oil
A	yes	yes	no
B	yes	no	yes
C	no	yes	yes
D	yes	yes	yes

26 Why is water often used to extinguish fires?

A The boiling point of water is 100 °C

B Water is a compound containing oxygen and hydrogen.

C Water removes heat from the fire.

D Water reacts with most fuels.

27 The sentence about making long chain molecules is incomplete.

When a ……1…… number of molecules called ……2…… combine, the larger molecule formed is a ……3…… .

Which words correctly complete gaps 1, 2 and 3?

	1	2	3
A	large	monomers	polymer
B	large	polymers	monomer
C	small	monomers	polymer
D	small	polymers	monomer

www.PapaCambridge.com

28

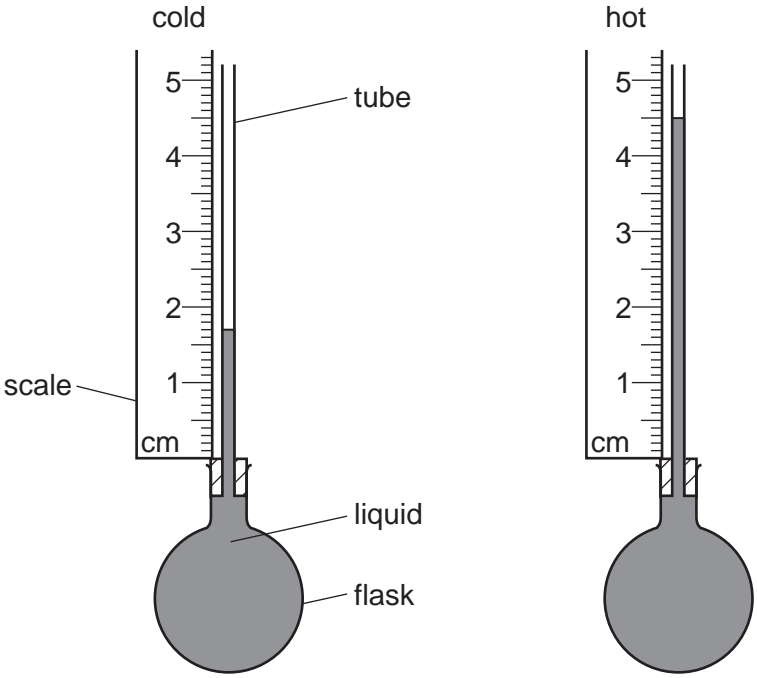

Some liquid is heated in a flask.

The diagrams show the height of the liquid in the tube when the liquid is cold and when it is hot.

What is the difference in the heights?

A 1.7 cm **B** 2.8 cm **C** 3.2 cm **D** 4.5 cm

29

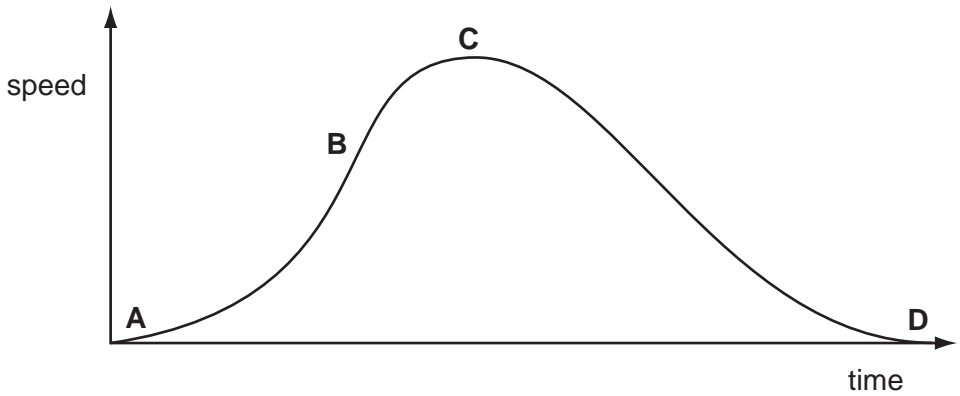

The speed-time graph shown is for a bus travelling between stops.

Where on the graph is the acceleration of the bus the greatest?

www.PapaCambridge.com

30 The circuit of a motor racing track is 3 km in length. In a race, a car goes 25 times the circuit in 30 minutes.

What is the average speed of the car?

A 75 km / hour

B 90 km / hour

C 150 km / hour

D 750 km / hour

31

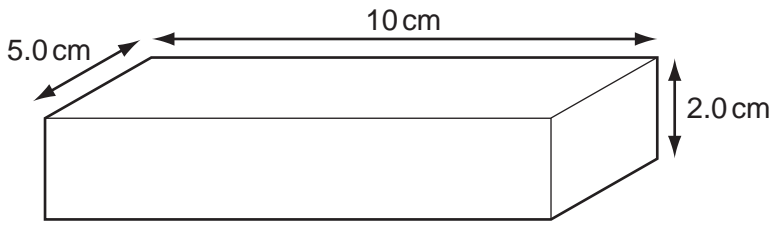

The diagram shows a rectangular metal block measuring 10 cm × 5.0 cm × 2.0 cm.

Its mass is 250 g.

What is the density of the metal?

A 0.20 g / cm^3 **B** 0.40 g / cm^3 **C** 2.5 g / cm^3 **D** 5.0 g / cm^3

32

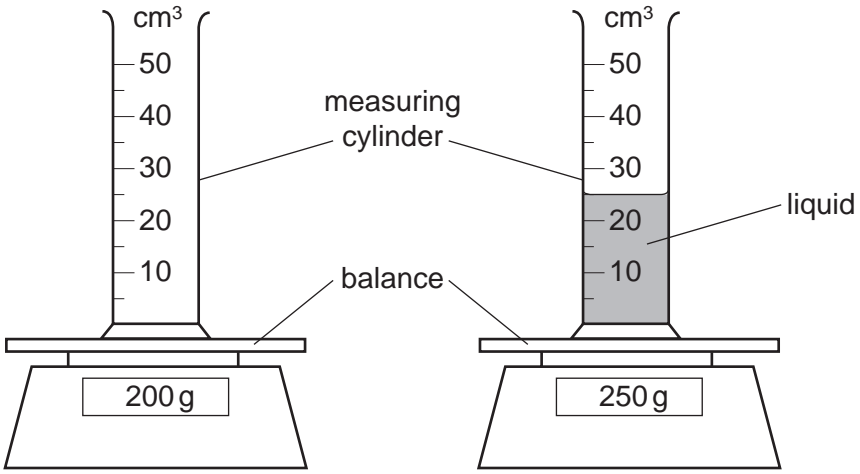

The diagram shows an experiment to find the density of a liquid.

What is the density of the liquid?

A 0.5 g / cm^3 **B** 2.0 g / cm^3 **C** 8.0 g / cm^3 **D** 10.0 g / cm^3

www.PapaCambridge.com

33

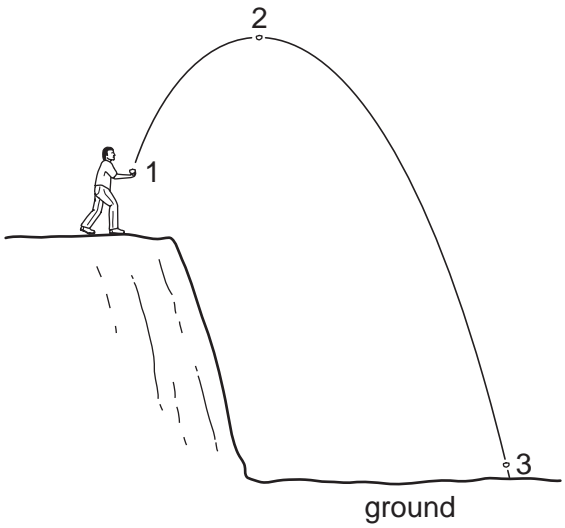

A stone is thrown from the edge of a cliff. Its path is shown in the diagram.

In which position does the stone have its greatest kinetic energy and in which position does it have its lowest potential energy?

	greatest kinetic energy	lowest potential energy
A	1	2
B	2	3
C	3	1
D	3	3

www.PapaCambridge.com

34

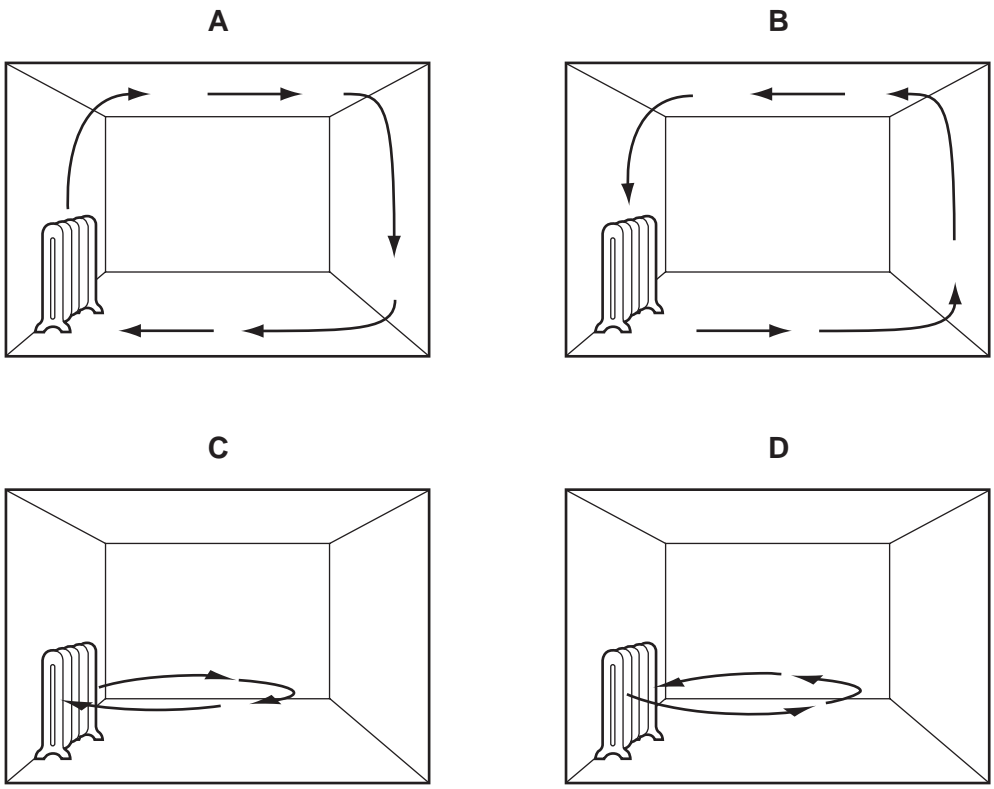

A heater is placed in a room.

Which diagram shows the movement of air as the room is heated?

35

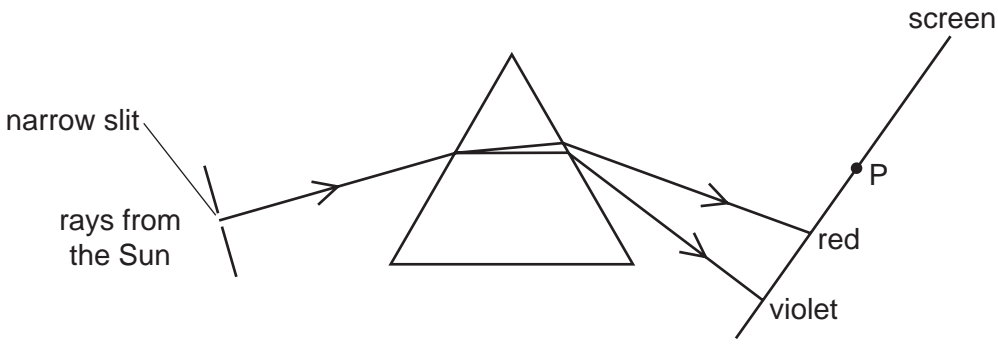

Rays from the Sun pass through a prism and a spectrum is produced on a screen.

A thermometer placed at P shows a large temperature rise.

Which type of radiation causes this?

A infra-red

B microwave

C ultra-violet

D visible light

www.PapaCambridge.com

36

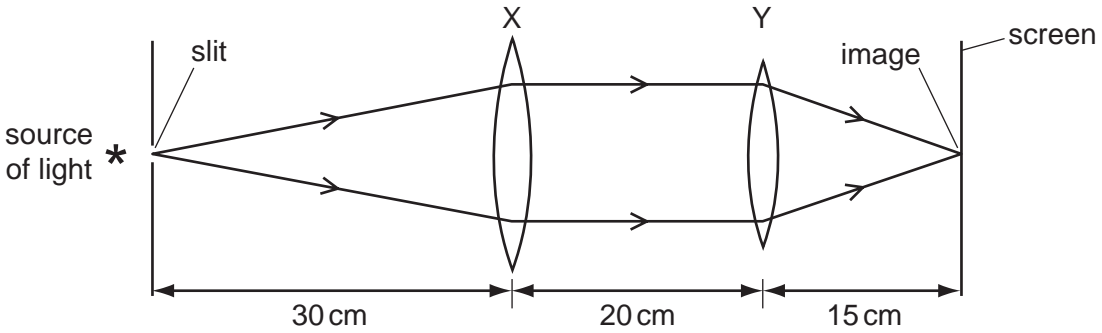

Two thin converging lenses, X and Y, are used as shown to give a focused image of an illuminated slit. The rays shown are parallel between X and Y.

What are the correct values for the focal lengths of X and of Y?

	focal length of X / cm	focal length of Y / cm
A	50	35
B	30	20
C	30	15
D	20	20

37

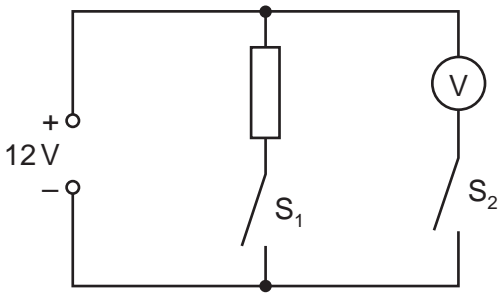

In the circuit shown, the switches S_1 and S_2 may be open (off) or closed (on).

switches shown open (off)

Which line in the table shows the voltmeter reading for the switch positions given?

	S_1	S_2	voltmeter reading / V
A	open	open	12
B	closed	closed	12
C	open	closed	0
D	closed	open	12

www.PapaCambridge.com

38

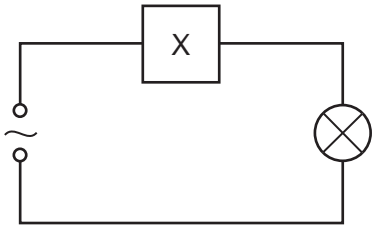

The device X in this circuit is designed to cut off the electricity supply if too much curr

What is device X?

A a fuse

B a relay

C a resistor

D an ammeter

39

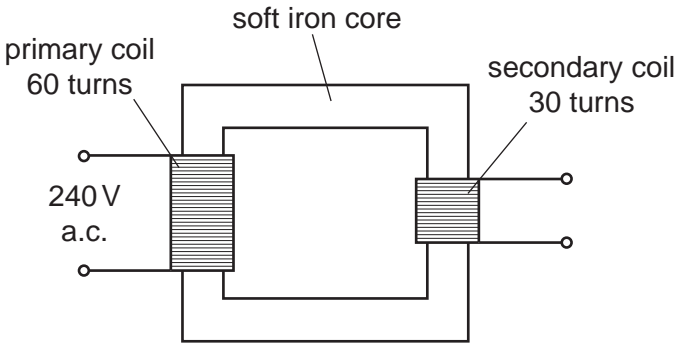

The diagram shows a transformer connected to a 240 V a.c. supply.

What is the potential difference across the secondary coil of the transformer?

A 30 V **B** 120 V **C** 240 V **D** 480 V

40 There are three types of emission from radioactive substances.

Which types carry an electric charge?

A alpha-particles and beta-particles only

B alpha-particles and gamma-rays only

C beta-particles and gamma-rays only

D all three types

BLANK PAGE

www.PapaCambridge.com

BLANK PAGE

www.PapaCambridge.com

DATA SHEET
The Periodic Table of the Elements

Group I	Group II											Group III	Group IV	Group V	Group VI	Group VII	Group 0
							1 **H** Hydrogen 1										4 **He** Helium 2
7 **Li** Lithium 3	9 **Be** Beryllium 4											11 **B** Boron 5	12 **C** Carbon 6	14 **N** Nitrogen 7	16 **O** Oxygen 8	19 **F** Fluorine 9	20 **Ne** Neon 10
23 **Na** Sodium 11	24 **Mg** Magnesium 12											27 **Al** Aluminium 13	28 **Si** Silicon 14	31 **P** Phosphorus 15	32 **S** Sulphur 16	35.5 **Cl** Chlorine 17	40 **Ar** Argon 18
39 **K** Potassium 19	40 **Ca** Calcium 20	45 **Sc** Scandium 21	48 **Ti** Titanium 22	51 **V** Vanadium 23	52 **Cr** Chromium 24	55 **Mn** Manganese 25	56 **Fe** Iron 26	59 **Co** Cobalt 27	59 **Ni** Nickel 28	64 **Cu** Copper 29	65 **Zn** Zinc 30	70 **Ga** Gallium 31	73 **Ge** Germanium 32	75 **As** Arsenic 33	79 **Se** Selenium 34	80 **Br** Bromine 35	84 **Kr** Krypton 36
85 **Rb** Rubidium 37	88 **Sr** Strontium 38	89 **Y** Yttrium 39	91 **Zr** Zirconium 40	93 **Nb** Niobium 41	96 **Mo** Molybdenum 42	**Tc** Technetium 43	101 **Ru** Ruthenium 44	103 **Rh** Rhodium 45	106 **Pd** Palladium 46	108 **Ag** Silver 47	112 **Cd** Cadmium 48	115 **In** Indium 49	119 **Sn** Tin 50	122 **Sb** Antimony 51	128 **Te** Tellurium 52	127 **I** Iodine 53	131 **Xe** Xenon 54
133 **Cs** Caesium 55	137 **Ba** Barium 56	139 **La** Lanthanum 57 *	178 **Hf** Hafnium 72	181 **Ta** Tantalum 73	184 **W** Tungsten 74	186 **Re** Rhenium 75	190 **Os** Osmium 76	192 **Ir** Iridium 77	195 **Pt** Platinum 78	197 **Au** Gold 79	201 **Hg** Mercury 80	204 **Tl** Thallium 81	207 **Pb** Lead 82	209 **Bi** Bismuth 83	**Po** Polonium 84	**At** Astatine 85	**Rn** Radon 86
Fr Francium 87	226 **Ra** Radium 88	227 **Ac** Actinium 89 †															

140 **Ce** Cerium 58	141 **Pr** Praseodymium 59	144 **Nd** Neodymium 60	**Pm** Promethium 61	150 **Sm** Samarium 62	152 **Eu** Europium 63	157 **Gd** Gadolinium 64	159 **Tb** Terbium 65	162 **Dy** Dysprosium 66	165 **Ho** Holmium 67	167 **Er** Erbium 68	169 **Tm** Thulium 69	173 **Yb** Ytterbium 70	175 **Lu** Lutetium 71
232 **Th** Thorium 90	**Pa** Protactinium 91	238 **U** Uranium 92	**Np** Neptunium 93	**Pu** Plutonium 94	**Am** Americium 95	**Cm** Curium 96	**Bk** Berkelium 97	**Cf** Californium 98	**Es** Einsteinium 99	**Fm** Fermium 100	**Md** Mendelevium 101	**No** Nobelium 102	**Lr** Lawrencium 103

*58-71 Lanthanoid series
†90-103 Actinoid series

Key

a	
X	a = relative atomic mass
b	**X** = atomic symbol
	b = proton (atomic) number

The volume of one mole of any gas is 24 dm^3 at room temperature and pressure (r.t.p.).

www.PapaCambridge.com

Permission to reproduce items where third-party owned material protected by copyright is included has been sought and cleared where possible. Every reasonable effort has been made by the publisher (UCLES) to trace copyright holders, but if any items requiring clearance have unwittingly been included, the publisher will be pleased to make amends at the earliest possible opportunity.
University of Cambridge International Examinations is part of the Cambridge Assessment Group. Cambridge Assessment is the brand name of University of