www.PapaCambridge.com

UNIVERSITY OF CAMBRIDGE INTERNATIONAL EXAMINATIONS
International General Certificate of Secondary Education

| | |
|---|---|
| CANDIDATE NAME | |

| | | | | | | | | | | |
|---|---|---|---|---|---|---|---|---|---|---|
| CENTRE NUMBER | | | | | | CANDIDATE NUMBER | | | | |

* 5 5 9 7 7 5 8 9 8 9 *

**COMBINED SCIENCE** **0653/51**

Paper 5 Practical Test **October/November 2011**

**1 hour 30 minutes**

Candidates answer on the Question Paper.

Additional Materials: As listed in Instructions to Supervisors.

**READ THESE INSTRUCTIONS FIRST**

Write your Centre number, candidate number and name on all the work you hand in.
Write in dark blue or black pen.
You may use a pencil for any diagrams, graphs or rough working.
Do not use staples, paper clips, highlighters, glue or correction fluid.
DO **NOT** WRITE IN ANY BARCODES.

Answer **all** questions.
Chemistry practical notes for this paper are printed on page 12.

At the end of the examination, fasten all your work securely together.
The number of marks is given in brackets [ ] at the end of each question or part question.

| For Examiner's Use | |
|---|---|
| 1 | |
| 2 | |
| 3 | |
| Total | |

This document consists of **9** printed pages and **3** blank pages.


© UCLES 2011

www.PapaCambridge.com

For Examiner's

**1** **(a)** You are going to compare the activity of the enzyme *catalase* in raw and boiled [illegible] *Catalase* accelerates the decomposition of hydrogen peroxide and is found in [illegible] living cells.

- Label 5 large test-tubes **A**, **B**, **C**, **D**, and **E**. Use the permanent marker to draw a line on each tube 1 cm below the top.
- Place the large test-tubes into a rack and measure out 20 $cm^3$ of hydrogen peroxide solution into each tube.

**(i)**
- Place a few drops of the **fresh** yeast suspension into the hydrogen peroxide in test-tube **A**.
- Place a glowing splint into test-tube **A**, just above the hydrogen peroxide and yeast mixture.
- Record your observation and state the name of the gas that has been produced.

observation .....

.....

name of gas produced ..... [2]

**(ii)**
- Add two drops of detergent to the hydrogen peroxide in test-tubes **B**, **C** and **D**.
- Measure out 5 $cm^3$ of **fresh** yeast suspension into a syringe or dropping pipette. Place the yeast into the hydrogen peroxide in test-tube **B**.
- Start the stop-clock as soon as the yeast makes contact with the hydrogen peroxide.
- In Table 1.1, record the time taken **in seconds** for the foam to reach the pen line.
- Repeat for tubes **C** and **D**. [2]

**Table 1.1**

| **yeast type** | **fresh** | | | **boiled** |
|---|---|---|---|---|
| tube | **B** | **C** | **D** | **E** |
| time taken / s | | | | |

**(iii)** Calculate the average time, **in seconds**, for the fresh yeast (tubes **B**, **C** and **D**).

[1]

www.PapaCambridge.com

For Examiner's

**(b) (i)**
- Measure out 5 $cm^3$ of **boiled** yeast into a syringe or dropping pipette.
- Place the yeast suspension into the hydrogen peroxide in large test-tube **E**.
- Start the stop-clock and record, in Table 1.1, the time taken, in seconds, for the foam (if any) to reach the pen line on the test-tube.
- If no foam is produced, or the foam has not reached the line after two minutes, record 'No reaction' in Table 1.1. [1]

**(ii)** Compare the results for the fresh and boiled yeast.

Explain the difference in the activity of the enzyme *catalase* in the fresh and boiled yeast.

.....

.....

.....

..... [2]

**(c) (i)** Are the results for tubes **B**, **C** and **D** reliable?

Explain your answer.

.....

..... [1]

**(ii)** Suggest **one** possible source of error in this experiment.

.....

..... [1]

www.PapaCambridge.com

For Examiner's Use

**2** You are going to investigate the thermal decomposition of three metal carbonates and identify an unknown metal.

**(a)**

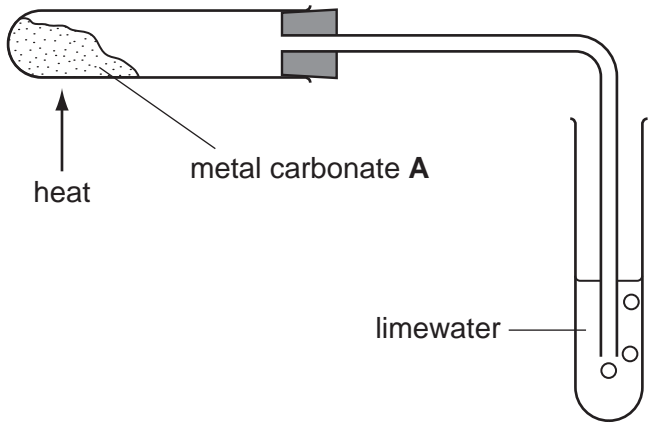

**Fig. 2.1**

**(i)** Place compound **A**, which is a metal carbonate, in a clean hard glass test-tube. Place about 3 $cm^3$ of limewater in a second test-tube. Connect the bung of the delivery tube to the test-tube containing **A** and place the delivery tube into the limewater as shown in Fig. 2.1.

**(ii)** Heat the tube containing compound **A** with a hot flame, starting the clock as you do so. When the limewater becomes milky, stop the clock and **immediately** remove the delivery tube from the limewater.

Record the time taken, in seconds, for the limewater to become milky, as well as any colour change to the carbonate, in Table 2.1.

**Table 2.1**

| compound | name and formula | time / s | colour change |
|---|---|---|---|
| **A** | zinc carbonate, $ZnCO_3$ | | |
| **B** | magnesium carbonate, $MgCO_3$ | | |
| **C** | unknown metal carbonate, **X**$CO_3$ | | |

[1]

**(iii)** Repeat **(a)(i)** and **(a)(ii)** with the compounds **B** and **C**, using fresh limewater each time. Record the results in Table 2.1. [2]

**Keep the test-tube containing the result of heating compound C for part (b)**.

www.PapaCambridge.com

For Examiner's

**(iv)** List the metal carbonates in order of their speed of turning limewater milky (of thermal decomposition).

1 (fastest) .....

2 .....

3 (slowest) ..... [1]

**(v)** Name the gas produced by the thermal decomposition of a metal carbonate.

name ..... [1]

**(b)** Empty the contents of the test-tube in which compound **C** was heated into a beaker. Add about 10 $cm^3$ of dilute sulfuric acid and stir well. Filter the resulting mixture into **two** clean test-tubes. Keep the filtrate for parts **(b)(i)** and **(b)(ii)**.

**(i)** Carefully add dilute sodium hydroxide to the filtrate in one of the test-tubes until there is no further change.

Record your observation.

.....

..... [1]

**(ii)** To the other test-tube containing the filtrate, add a piece of zinc.

Record your observations.

.....

.....

..... [2]

**(iii)** Identify metal **X** and state **two** pieces of evidence to support this.

metal **X** is .....

evidence 1 .....

.....

evidence 2 .....

..... [2]

www.PapaCambridge.com

For Examiner's

**3** You are going to investigate how the angle of swing, **θ**, affects the time period for one oscillation, **T**, of a simple pendulum. You will also use your results to calculate the acceleration due to gravity, **g**.

**(a)**

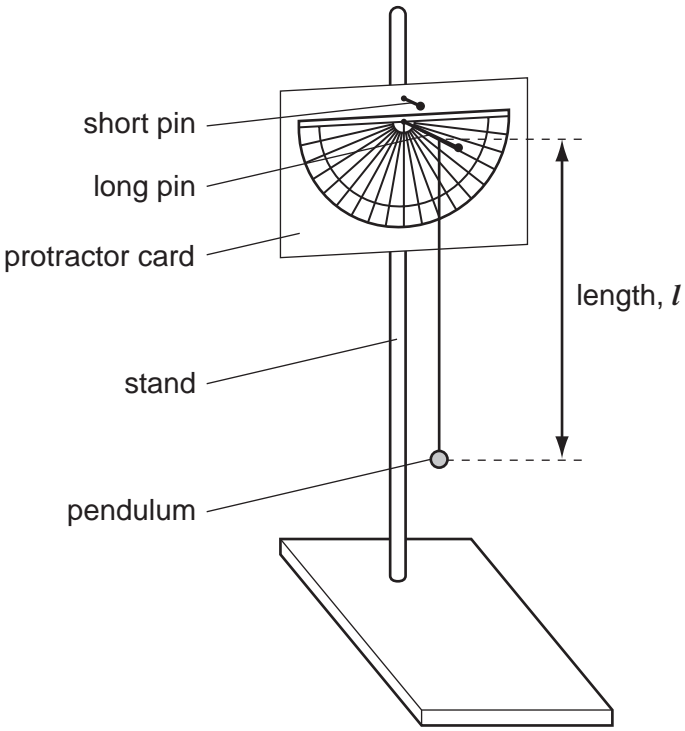

**Fig. 3.1**

Set up your pendulum as in Fig. 3.1, using the apparatus provided, such that the length, $l$, is 30 cm.

Clamp the cork and secure the protractor card to the cork with the short pin. Attach the protractor to the card as shown, using the long pin. Suspend the pendulum from the long pin.

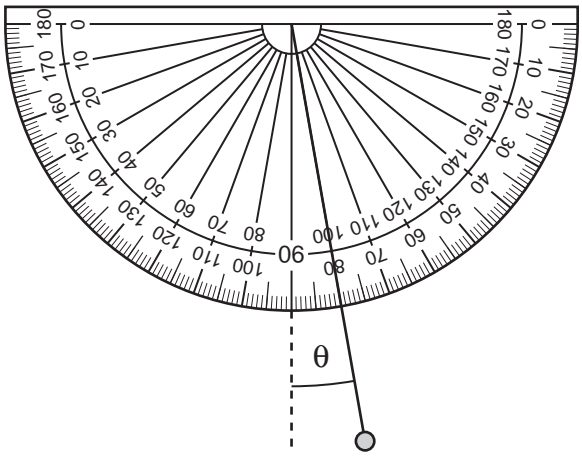

**Fig. 3.2**

Displace the pendulum by **θ** = 10° as shown in Fig. 3.2.

**(i)** Release the pendulum and start the clock at the same time. Stop the clock when the pendulum has completed ten oscillations. (One oscillation is swinging away from and back to the release point). Record the time in Table 3.1 to 0.1 second.

www.PapaCambridge.com

For Examiner's

**(ii)** Repeat the experiment for **θ** = 10° a further four times and record the results in Table 3.1.

**(iii)** Now carry out the experiment five times each for angles of swing **θ** = 20° and **θ** = 30° recording all results in Table 3.1.

**Table 3.1**

| | **time for 10 oscillations / s** | | |
|---|---|---|---|
| | **θ = 10°** | **θ = 20°** | **θ = 30°** |
| **1** | | | |
| **2** | | | |
| **3** | | | |
| **4** | | | |
| **5** | | | |
| **average for 10 oscillations / s** | | | |
| **period, T / s** | | | |

[5]

**(b) (i)** Calculate the average time for 10 oscillations for each angle of swing, **θ**. Record your averages in Table 3.1. [1]

**(ii)** Calculate the period, **T** (the time for one oscillation), from the average for 10 oscillations for each angle of swing, **θ**. Record values of **T** in Table 3.1. [1]

www.PapaCambridge.com

For Examiner's

**(c)** Use the period **T** for **θ** = 10° in Table 3.1 to calculate the acceleration due to gra
using the formula below.
(the length of the pendulum, ***l***, must be in metres).

$$\mathbf{g} = \frac{39.5 \times \boldsymbol{l}}{\mathbf{T}^2}$$

**g** = ..... $m/s^2$ [2]

**(d)** Explain why you timed 10 oscillations in your experiments rather than timing just one oscillation to obtain the period, **T**, directly.

.....

..... [1]

BLANK PAGE

www.PapaCambridge.com

BLANK PAGE

www.PapaCambridge.com

BLANK PAGE

www.PapaCambridge.com

www.PapaCambridge.com

## CHEMISTRY PRACTICAL NOTES

### Test for anions

| *anion* | *test* | *test result* |
|---|---|---|
| carbonate ($CO_3^{2-}$) | add dilute acid | effervescence, carbon dioxide produced |
| chloride ($Cl^-$) [in solution] | acidify with dilute nitric acid, then add aqueous silver nitrate | white ppt. |
| nitrate ($NO_3^-$) [in solution] | add aqueous sodium hydroxide then aluminium foil; warm carefully | ammonia produced |
| sulfate ($SO_4^{2-}$) [in solution] | acidify then add aqueous barium chloride *or* aqueous barium nitrate | white ppt. |

### Test for aqueous cations

| *cation* | *effect of aqueous sodium hydroxide* | *effect of aqueous ammonia* |
|---|---|---|
| ammonium ($NH_4^+$) | ammonia produced on warming | - |
| copper(II) ($Cu^{2+}$) | light blue ppt., insoluble in excess | light blue ppt., soluble in excess giving a dark blue solution |
| iron(II) ($Fe^{2+}$) | green ppt., insoluble in excess | green ppt., insoluble in excess |
| iron(III) ($Fe^{3+}$) | red-brown ppt., insoluble in excess | red-brown ppt., insoluble in excess |
| zinc ($Zn^{2+}$) | white ppt., soluble in excess giving a colourless solution | white ppt., soluble in excess giving a colourless solution |

### Test for gases

| *gas* | *test and test results* |
|---|---|
| ammonia ($NH_3$) | turns damp red litmus paper blue |
| carbon dioxide ($CO_2$) | turns limewater milky |
| chlorine ($Cl_2$) | bleaches damp litmus paper |
| hydrogen ($H_2$) | “pops” with a lighted splint |
| oxygen ($O_2$) | relights a glowing splint |

Permission to reproduce items where third-party owned material protected by copyright is included has been sought and cleared where possible. Every reasonable effort has been made by the publisher (UCLES) to trace copyright holders, but if any items requiring clearance have unwittingly been included, the publisher will be pleased to make amends at the earliest possible opportunity.

University of Cambridge International Examinations is part of the Cambridge Assessment Group. Cambridge Assessment is the brand name of University of