www.PapaCambridge.com

UNIVERSITY OF CAMBRIDGE INTERNATIONAL EXAMINATIONS
International General Certificate of Secondary Education

CANDIDATE NAME

CENTRE NUMBER

CANDIDATE NUMBER

6016235304

COMBINED SCIENCE **0653/21**

Paper 2 (Core) **May/June 2013**

1 hour 15 minutes

Candidates answer on the Question Paper.

No Additional Materials are required.

READ THESE INSTRUCTIONS FIRST

Write your Centre number, candidate number and name on all the work you hand in.
Write in dark blue or black pen.
You may use a pencil for any diagrams or graphs.
Do not use staples, paper clips, glue or correction fluid.
DO **NOT** WRITE IN ANY BARCODES.

Answer **all** questions.
Electronic calculators may be used.
You may lose marks if you do not show your working or if you do not use appropriate units.
A copy of the Periodic Table is printed on page 24.

At the end of the examination, fasten all your work securely together.
The number of marks is given in brackets [ ] at the end of each question or part question.

This document consists of **23** printed pages and **1** blank page.

© UCLES 2013

UNIVERSITY of CAMBRIDGE International Examinations

[Turn over

www.PapaCambridge.com

For Examiner's

1 **(a)** Table 1.1 shows the numbers of protons, neutrons and electrons in four atoms, **A**, **B**, **C** and **D**.

Table 1.1

atom	protons	neutrons	electrons
A	1	0	1
B	8	8	8
C	1	1	1
D	15	16	15

(i) Name the central part of an atom that contains protons and neutrons.

..... [1]

(ii) Explain which one of the atoms, **A**, **B**, **C** or **D**, has a nucleon number (mass number) of 16.

atom .....

explanation .....

..... [2]

(iii) Use the information in Table 1.1 to explain why atoms do **not** have an overall electrical charge.

.....

.....

..... [2]

© UCLES 2013

www.PapaCambridge.com

For Examiner's

(b)

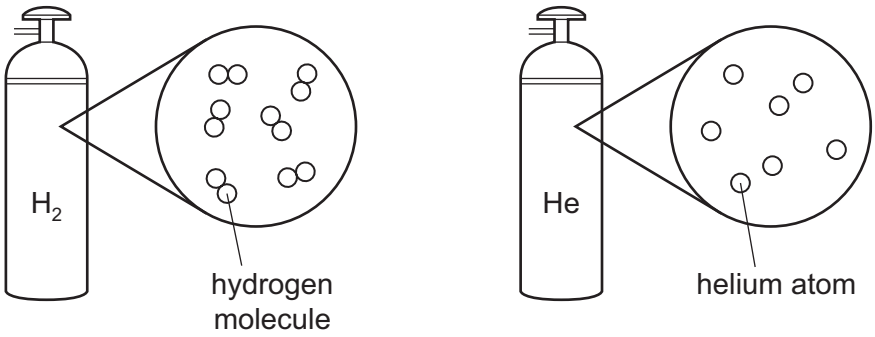

Fig. 1.1

Fig. 1.1 shows containers of hydrogen and helium.

(i) Hydrogen is usually described as a non-metal.

Name the type of chemical bond joining the atoms in a hydrogen molecule.

..... [1]

(ii) Suggest why helium exists as uncombined atoms.

.....

..... [1]

(c)

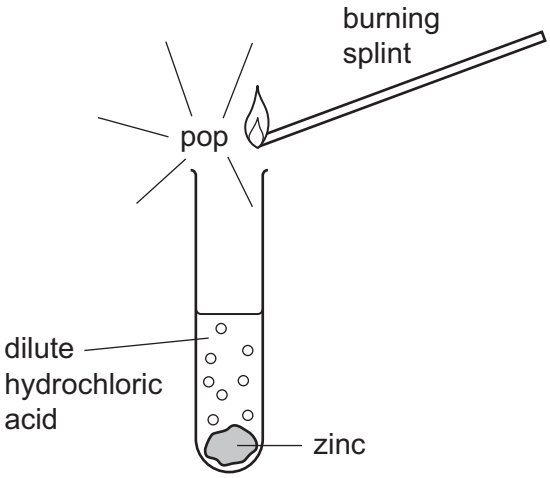

Fig. 1.2

Hydrogen is often included in the reactivity series of metals.

Use the idea of reactivity to explain the observations shown in Fig. 1.2.

.....

.....

.....

..... [2]

© UCLES 2013

www.PapaCambridge.com

For Examiner's

2 **(a)** A fishing boat is floating on the sea.

A fisherman drops a heavy anchor from the boat. The anchor accelerates as it falls through the water.

(i) Name the downward force which makes the anchor accelerate.

..... [1]

(ii) Complete the sentence below to describe the main energy change that happens to the anchor during its fall.

..... energy is changed into .....

energy. [2]

(b)

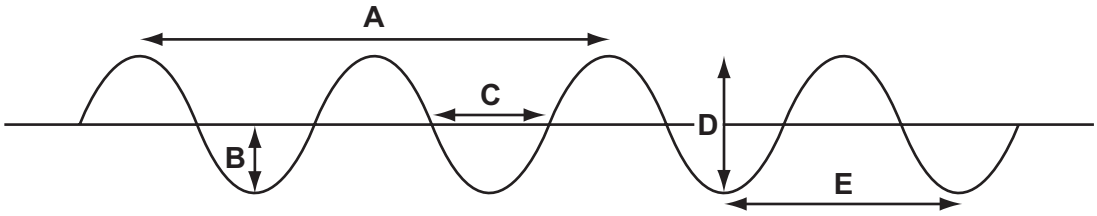

Fig. 2.1

Fig. 2.1 shows a diagram of a water wave.

Which measurement **A**, **B**, **C**, **D** or **E** is

(i) the wavelength of the wave? ..... [1]

(ii) the amplitude of the wave? ..... [1]

© UCLES 2013

www.PapaCambridge.com

For Examiner's

(c) Water waves are a renewable energy resource.

Fig. 2.2 shows how water waves can be used to produce electricity.

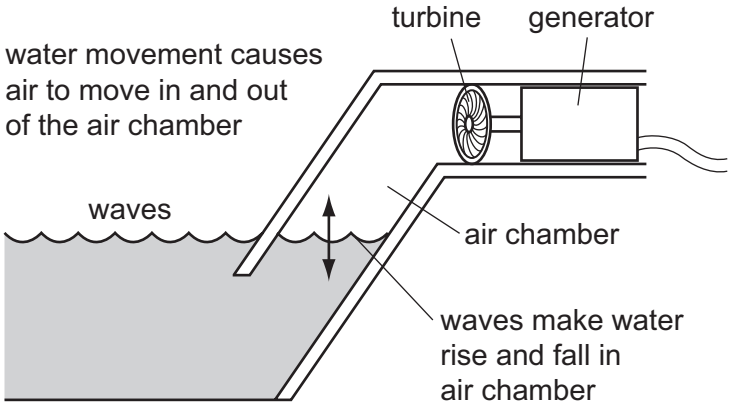

Fig. 2.2

Complete the sentences below to describe how the kinetic energy of the waves is changed into electrical energy.

The kinetic energy of the waves is transferred into the gravitational potential energy of the water.

This causes the air to move and make the ..... spin.

Electrical energy is produced in the ..... . [2]

www.PapaCambridge.com

For Examiner's

3

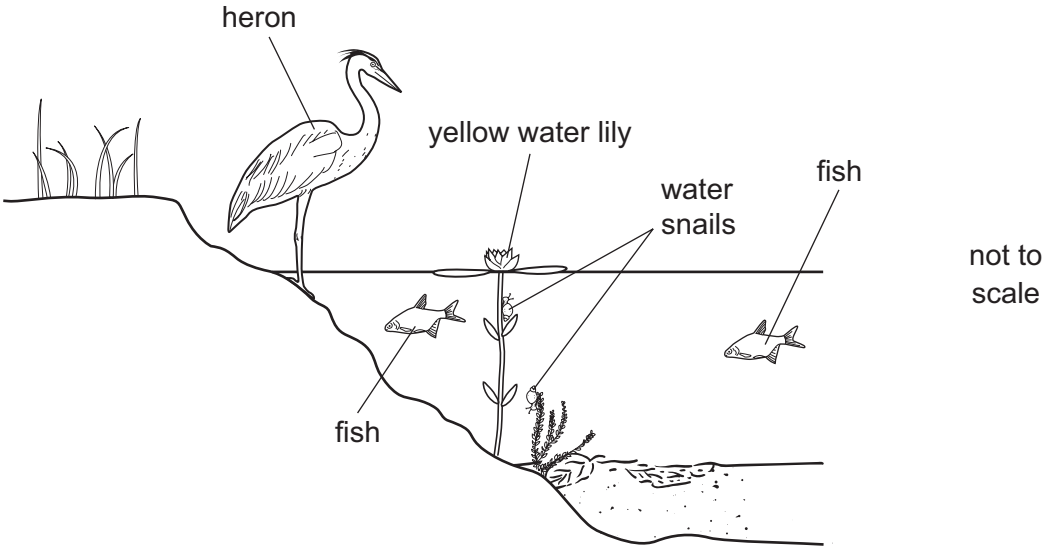

Fig. 3.1

Fig. 3.1 shows some organisms that live in and around a pond.

(a) Herons eat fish. Water snails eat water plants, such as yellow water lilies.

Tick **all** the boxes that correctly describe each organism.

	producer	consumer	carnivore	herbivore
heron				
water snail				
yellow water lily				

[3]

(b) The addition of a harmful substance to the environment is called pollution. Two examples of pollution caused by human activities are

- untreated sewage entering a pond,
- the release of methane into the atmosphere.

(i) Explain why untreated sewage entering a pond may cause fish to die.

.....

.....

.....

..... [2]

© UCLES 2013

www.PapaCambridge.com

For Examiner's Use

(ii) Methane is produced by bacteria and other decomposers breaking down o waste material in rubbish dumps.

Describe how air pollution by methane can harm the environment.

.....

.....

.....

..... [2]

www.PapaCambridge.com

For Examiner's

4 Petroleum (crude oil) and rock salt occur naturally in the Earth's crust.

(a) Petroleum is a mixture that contains thousands of different compounds. Many of these compounds are alkanes.

(i)

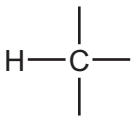

Complete the diagram of the alkane molecule that contains two carbon atoms.

[2]

(ii)

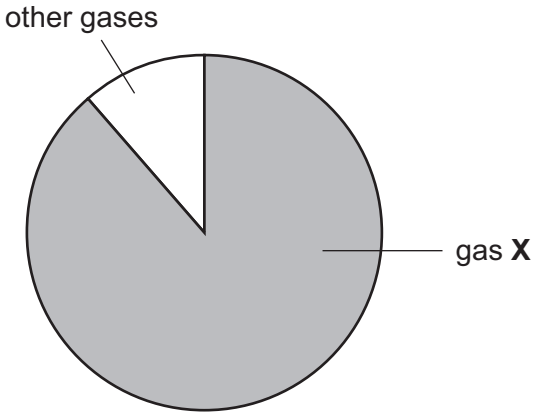

Fig. 4.1

Fig. 4.1 shows a simple pie chart of the composition of natural gas.

Name gas **X**. ..... [1]

© UCLES 2013

www.PapaCambridge.com

For Examiner's

(b) When petroleum is refined, it is separated into fractions.

Fig. 4.2 shows a simplified diagram of apparatus that is used to refine petroleum.

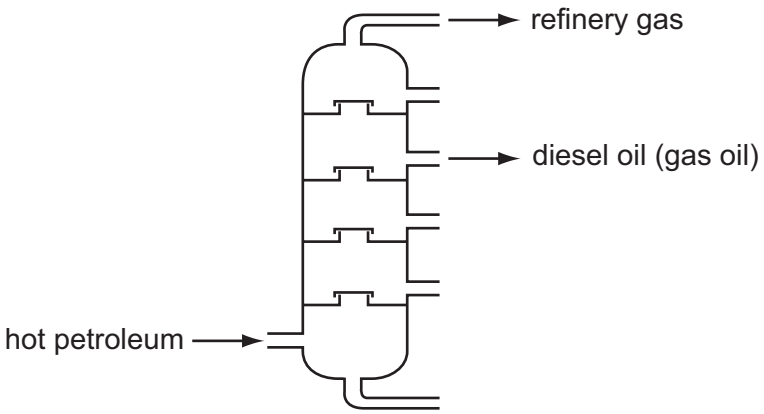

Fig. 4.2

(i) State the full name of the process shown in Fig. 4.2.

..... [1]

(ii) Refinery gas and diesel oil are used as fuels.

Name the **two** compounds that are formed when alkanes in these fuels undergo complete combustion.

..... and ..... [2]

(c) Rock salt contains mainly sodium chloride which is a compound of the alkali metal, sodium, and the halogen, chlorine.

(i) Explain why the uncombined elements sodium and chlorine are **not** found in the Earth's crust.

.....

..... [1]

© UCLES 2013

www.PapaCambridge.com

For Examiner's

(ii)

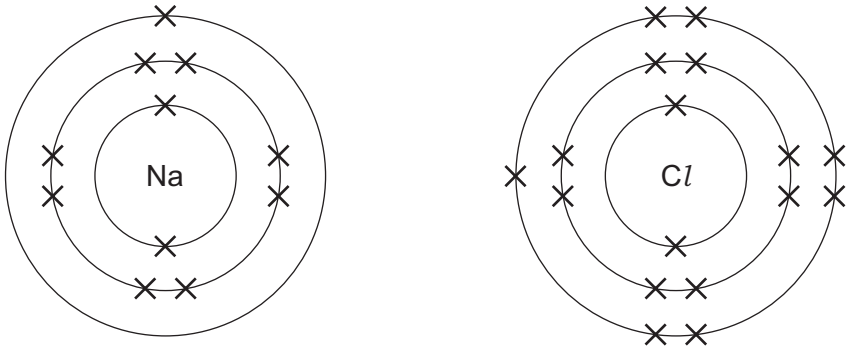

Fig. 4.3

Fig. 4.3 shows diagrams of a sodium atom and a chlorine atom.

When sodium reacts with chlorine, the atoms shown in Fig. 4.3 first change into electrically charged atoms known as ions.

Describe briefly what happens when sodium atoms and chlorine atoms are changed into ions.

.....

.....

..... [2]

© UCLES 2013

www.PapaCambridge.com

For Examiner's

5 Milk is a liquid produced by cows and other mammals, on which they feed their young.

Table 5.1 shows the mass of some of the substances in 100 g samples of milk from two mammals.

Table 5.1

substance	cow's milk	water-buffalo's milk
protein / g	3.2	4.5
fat / g	3.9	8.0
carbohydrate / g	4.8	4.9
calcium / mg	120	195

(a) Which substance shown in Table 5.1 is present in the samples of milk in the smallest quantity?

..... [1]

(b) Suggest which substance, **not** shown in Table 5.1, is present in the samples of milk in the largest quantity.

..... [1]

(c) Explain why both cow's milk and water-buffalo's milk produce a violet colour when tested with biuret solution.

..... [1]

(d) Predict the colour you would see if you added iodine solution to cow's milk.

Explain your answer.

colour .....

explanation ..... [2]

(e) List the components of milk, shown in Table 5.1, that provide energy.

..... [1]

(f) Explain **one** way in which drinking water-buffalo's milk might be better for a person's health than drinking cow's milk.

.....

..... [2]

© UCLES 2013

www.PapaCambridge.com

For Examiner's

6 **(a)** In a store, two workers are lifting 5 kg bags of flour onto the shelves. There a shelves, 0.5 m apart. The lowest shelf is 0.5 m from the floor.

Fig. 6.1 shows the two workers.

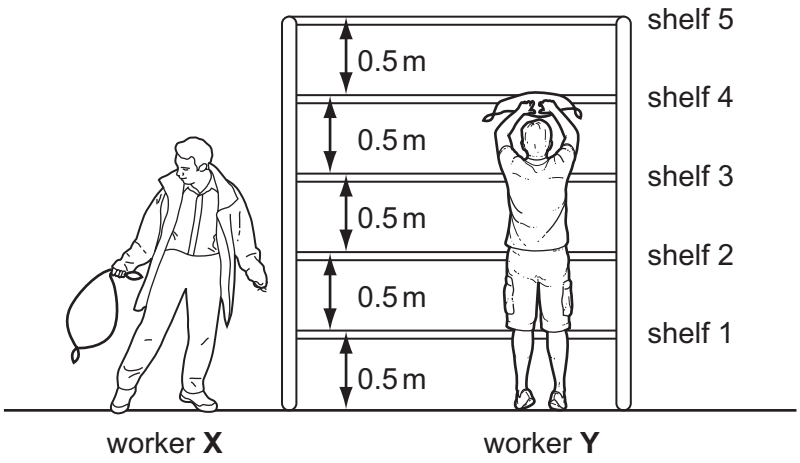

Fig. 6.1

(i) Worker **X** lifts a bag of flour onto shelf 2. Worker **Y** lifts a bag of flour onto shelf 4.

Which worker has done more work?

Explain your answer.

worker ..... because .....

..... [1]

(ii) State the unit in which work and energy are measured. ..... [1]

(iii) State the mass of each 5 kg bag of flour in grams. ..... g [1]

(iv) Each 5 kg bag of flour has a volume of 5500 cm^3.

Calculate the average density of the bag of flour. State your answer in g/cm^3.

State the formula that you use and show your working.

formula

working

..... g/cm^3 [2]

© UCLES 2013

www.PapaCambridge.com

For Examiner's

(b)

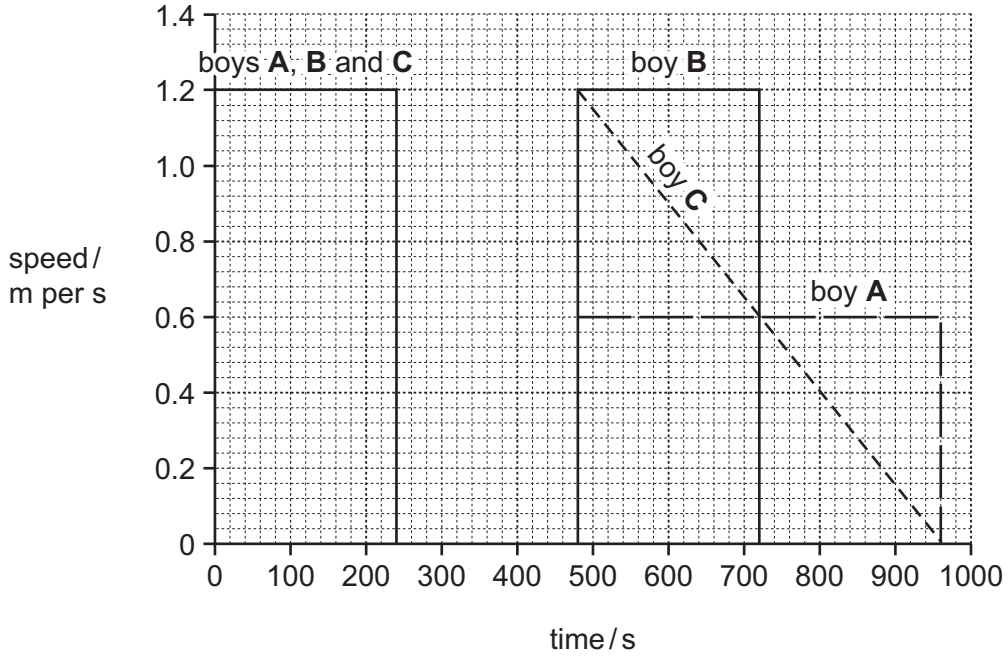

Fig. 6.2

Three boys, **A**, **B** and **C**, walk together from their school to a store. They stay store for a few minutes and then return to school.

When they leave the store,

- one boy walks back to school at a steady pace,
- one boy walks back to school at a slower steady pace,
- one boy slows down gradually as he walks back to school.

The graph in Fig. 6.2 shows how their speeds vary with time during the whole journey to the store and back again.

(i) Calculate the distance of the store from the school.

Show your working.

..... m [2]

(ii) For how many seconds do the boys stay in the store?

..... s [1]

(iii) Which boy slowed down on his way back to school?

State a reason for your answer.

boy ..... because .....

..... [2]

www.PapaCambridge.com

For Examiner's

7 **(a)** Sodium hydrogencarbonate, $NaHCO_3$, is a white solid compound.

State the number of different elements that are shown combined in the formula $NaHCO_3$.

..... [1]

(b)

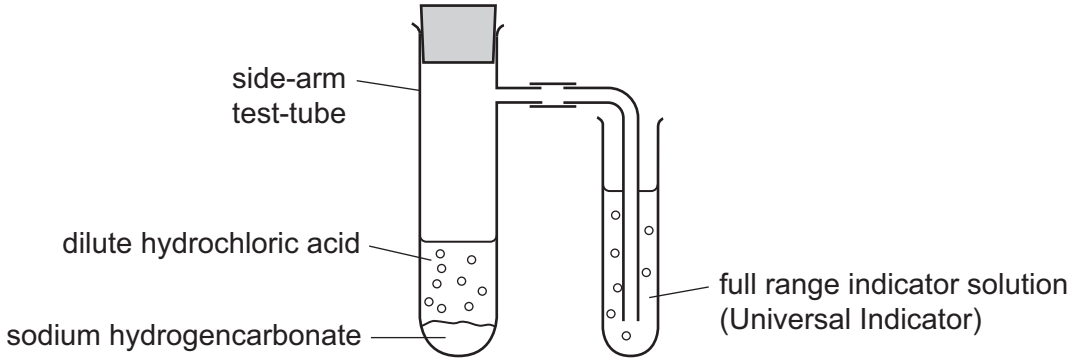

Fig. 7.1

Fig. 7.1 shows apparatus a student used to investigate the reaction between sodium hydrogencarbonate and dilute hydrochloric acid.

The student observed that the indicator changed colour from green to orange.

Explain this observation.

.....

.....

..... [2]

© UCLES 2013

www.PapaCambridge.com

For Examiner's

(c) The student investigated the temperature change when sodium hydrogencarbonate was added to excess dilute hydrochloric acid.

Fig. 7.2 shows the apparatus she used.

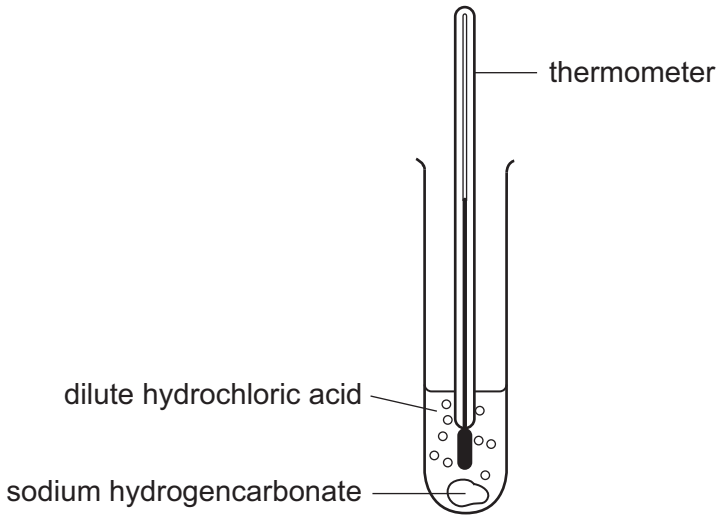

Fig. 7.2

Table 7.1 shows the temperature measurements the student made.

Table 7.1

temperature of the acid before the reaction / °C	19.0
temperature of the reaction mixture after reaction / °C	12.0

(i) Calculate the temperature change that occurred during the reaction.

..... °C [2]

(ii) State the term that is used to describe chemical reactions that cause this **type** of temperature change.

..... [1]

(d) A soluble calcium compound can be made by reacting lemon juice with finely powdered egg shells, which are made mainly of calcium carbonate.

Lemon juice contains a relatively low concentration of acid.

State the effect on the rate of reaction of

using a relatively low acid concentration,

.....

using egg shells in the form of a fine powder.

..... [2]

© UCLES 2013

www.PapaCambridge.com

For Examiner's

8

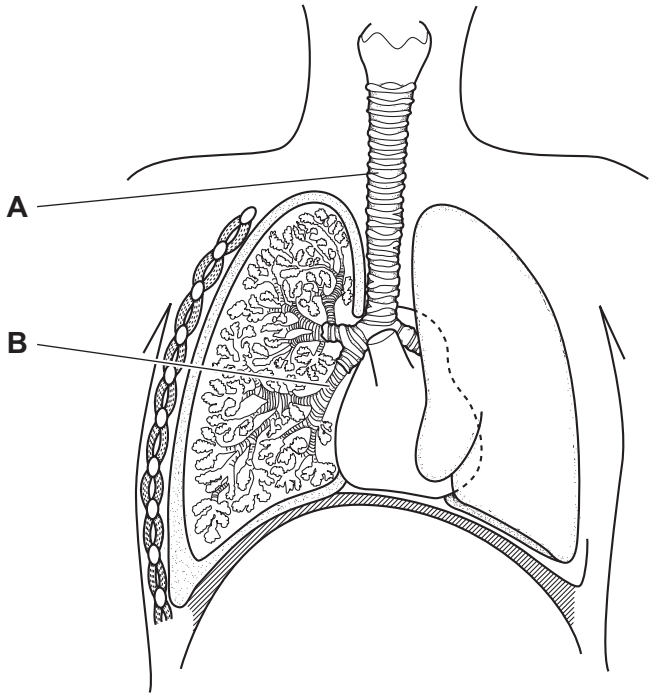

Fig. 8.1

Fig. 8.1 shows the human gas exchange system.

(a) Name structures **A** and **B**.

A .....

B ..... [2]

(b) Table 8.1 shows the differences in the composition of inspired and expired air.

Table 8.1

gas	percentage in inspired air	percentage in expired air
nitrogen	78	
oxygen	21	17
carbon dioxide	0.04	4
noble gases	1	

(i) Complete Table 8.1. [1]

(ii) Name **one** noble gas that is present in air.

..... [1]

© UCLES 2013

www.PapaCambridge.com

For Examiner's

(iii) Explain why the air that we breathe out (expired air) contains less oxygen and more carbon dioxide than the air we breathe in.

.....

.....

.....

..... [2]

(iv) Describe how you could show that expired air contains more carbon dioxide than inspired air. You can use a diagram if it helps your answer.

.....

.....

.....

..... [3]

www.PapaCambridge.com

For Examiner's

(c)

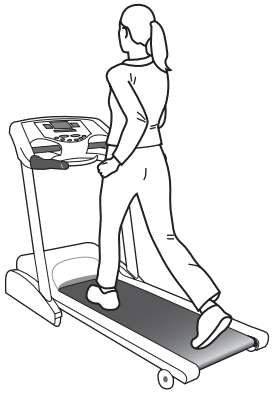

An athlete exercised on a treadmill. The treadmill measured her power output, in
The faster she ran, the greater her power output.

(i) Explain why the athlete's power output was greater when she ran faster.

.....

.....

.....

..... [2]

© UCLES 2013

www.PapaCambridge.com

For Examiner's

(ii) The athlete was connected to a machine that measured the rate and depth breathing.

Fig. 8.2 shows how her depth of breathing changed when she ran with different power outputs.

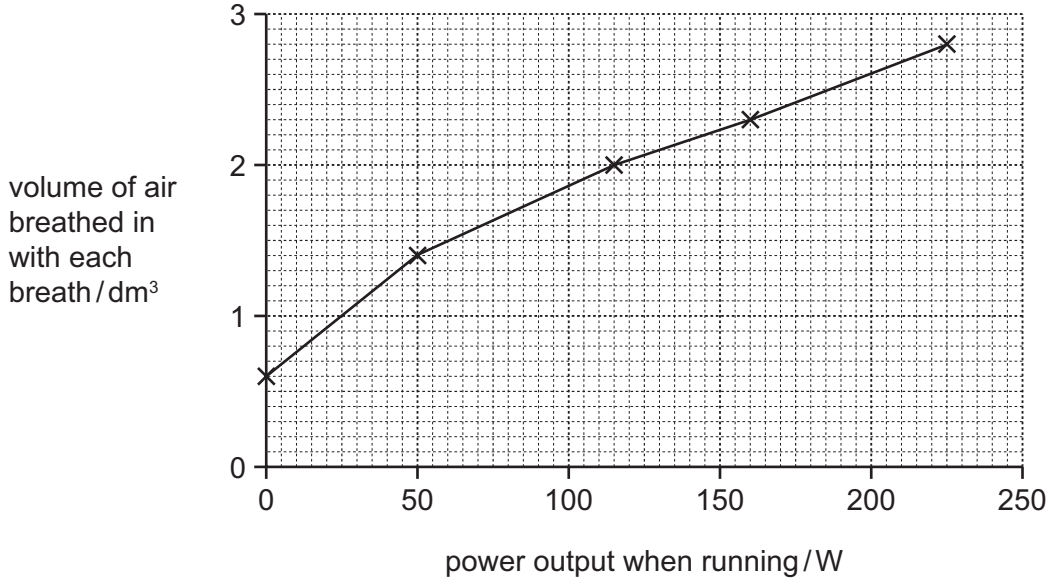

Fig. 8.2

Describe how the athlete's depth of breathing changed when she ran with a greater power output.

.....

.....

.....

..... [2]

(iii) State **one** other way in which her breathing would change when she ran with a greater power output.

..... [1]

© UCLES 2013

www.PapaCambridge.com

For Examiner's Use

9 **(a)** Complete the following sentences choosing from the terms below.

Each term may be used once, more than once or not at all.

current **parallel** **potential difference**

resistance **series** **watt**

A flow of electric charge is called a ..... .

An ammeter is used to measure ..... . [2]

© UCLES 2013

www.PapaCambridge.com

For Examiner's Use

(b)

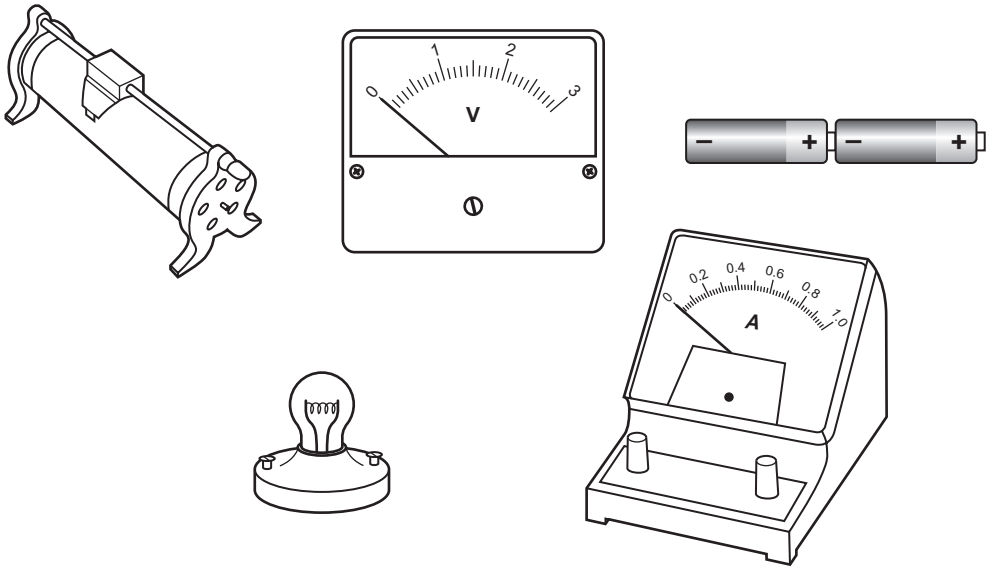

Fig. 9.1

A student investigated how a change in potential difference across a lamp affec current flowing through the lamp.

She used wires to connect the components shown in Fig. 9.1 to make a circuit.

Using the correct circuit symbols, draw a diagram to show the circuit she used.

[4]

www.PapaCambridge.com

For Examiner's

(c)

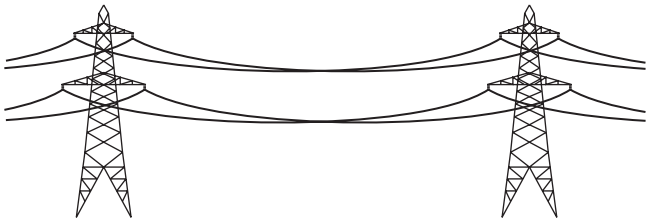

Fig. 9.2

Electricity is often transmitted through overhead power cables hung from pylons. When these cables are put up on a hot summer day, they are hung loosely from the pylons as shown in Fig. 9.2.

Suggest why the cables are hung loosely.

.....

.....

..... [2]

© UCLES 2013

BLANK PAGE

www.PapaCambridge.com

© UCLES 2013

DATA SHEET
The Periodic Table of the Elements

Group I	Group II											Group III	Group IV	Group V	Group VI	Group VII	Group 0
							1 **H** Hydrogen 1										4 **He** Helium 2
7 **Li** Lithium 3	9 **Be** Beryllium 4											11 **B** Boron 5	12 **C** Carbon 6	14 **N** Nitrogen 7	16 **O** Oxygen 8	19 **F** Fluorine 9	20 **Ne** Neon 10
23 **Na** Sodium 11	24 **Mg** Magnesium 12											27 **Al** Aluminium 13	28 **Si** Silicon 14	31 **P** Phosphorus 15	32 **S** Sulfur 16	35.5 **Cl** Chlorine 17	40 **Ar** Argon 18
39 **K** Potassium 19	40 **Ca** Calcium 20	45 **Sc** Scandium 21	48 **Ti** Titanium 22	51 **V** Vanadium 23	52 **Cr** Chromium 24	55 **Mn** Manganese 25	56 **Fe** Iron 26	59 **Co** Cobalt 27	59 **Ni** Nickel 28	64 **Cu** Copper 29	65 **Zn** Zinc 30	70 **Ga** Gallium 31	73 **Ge** Germanium 32	75 **As** Arsenic 33	79 **Se** Selenium 34	80 **Br** Bromine 35	84 **Kr** Krypton 36
85 **Rb** Rubidium 37	88 **Sr** Strontium 38	89 **Y** Yttrium 39	91 **Zr** Zirconium 40	93 **Nb** Niobium 41	96 **Mo** Molybdenum 42	**Tc** Technetium 43	101 **Ru** Ruthenium 44	103 **Rh** Rhodium 45	106 **Pd** Palladium 46	108 **Ag** Silver 47	112 **Cd** Cadmium 48	115 **In** Indium 49	119 **Sn** Tin 50	122 **Sb** Antimony 51	128 **Te** Tellurium 52	127 **I** Iodine 53	131 **Xe** Xenon 54
133 **Cs** Caesium 55	137 **Ba** Barium 56	139 **La** Lanthanum 57 *	178 **Hf** Hafnium 72	181 **Ta** Tantalum 73	184 **W** Tungsten 74	186 **Re** Rhenium 75	190 **Os** Osmium 76	192 **Ir** Iridium 77	195 **Pt** Platinum 78	197 **Au** Gold 79	201 **Hg** Mercury 80	204 **Tl** Thallium 81	207 **Pb** Lead 82	209 **Bi** Bismuth 83	**Po** Polonium 84	**At** Astatine 85	**Rn** Radon 86
Fr Francium 87	226 **Ra** Radium 88	227 **Ac** Actinium 89 †															

140 **Ce** Cerium 58	141 **Pr** Praseodymium 59	144 **Nd** Neodymium 60	**Pm** Promethium 61	150 **Sm** Samarium 62	152 **Eu** Europium 63	157 **Gd** Gadolinium 64	159 **Tb** Terbium 65	162 **Dy** Dysprosium 66	165 **Ho** Holmium 67	167 **Er** Erbium 68	169 **Tm** Thulium 69	173 **Yb** Ytterbium 70	175 **Lu** Lutetium 71
232 **Th** Thorium 90	**Pa** Protactinium 91	238 **U** Uranium 92	**Np** Neptunium 93	**Pu** Plutonium 94	**Am** Americium 95	**Cm** Curium 96	**Bk** Berkelium 97	**Cf** Californium 98	**Es** Einsteinium 99	**Fm** Fermium 100	**Md** Mendelevium 101	**No** Nobelium 102	**Lr** Lawrencium 103

*58-71 Lanthanoid series
†90-103 Actinoid series

Key

a	
X	a = relative atomic mass
	X = atomic symbol
b	b = proton (atomic) number

The volume of one mole of any gas is 24 dm^3 at room temperature and pressure (r.t.p.).

Permission to reproduce items where third-party owned material protected by copyright is included has been sought and cleared where possible. Every reasonable effort has been made by the publisher (UCLES) to trace copyright holders, but if any items requiring clearance have unwittingly been included, the publisher will be pleased to make amends at the earliest possible opportunity.

University of Cambridge International Examinations is part of the Cambridge Assessment Group. Cambridge Assessment is the brand name of University of Cambridge Local Examinations Syndicate (UCLES), which is itself a department of the University of Cambridge.

© UCLES 2013

www.PapaCambridge.com