www.PapaCambridge.com

UNIVERSITY OF CAMBRIDGE INTERNATIONAL EXAMINATIONS
International General Certificate of Secondary Education

CANDIDATE NAME

CENTRE NUMBER

CANDIDATE NUMBER

*6301329277*

**COMBINED SCIENCE** **0653/61**

Paper 6 Alternative to Practical **May/June 2013**

**1 hour**

Candidates answer on the Question paper.

No Additional Materials are required.

**READ THESE INSTRUCTIONS FIRST**

Write your Centre number, candidate number and name on all the work you hand in.
Write in dark blue or black pen.
You may use a soft pencil for any diagrams or graphs.
Do not use staples, paper clips, glue or correction fluid.
DO **NOT** WRITE IN ANY BARCODES.

Answer **all** questions.
Electronic calculators may be used.
You may lose marks if you do not show your working or if you do not use appropriate units.

At the end of the examination, fasten all your work securely together.
The number of marks is given in brackets [ ] at the end of each question or part question.

| For Examiner's Use | |
|---|---|
| 1 | |
| 2 | |
| 3 | |
| 4 | |
| 5 | |
| 6 | |
| Total | |

This document consists of **20** printed pages.


© UCLES 2013

UNIVERSITY of CAMBRIDGE International Examinations

www.PapaCambridge.com

For Examiner's Use

**1**

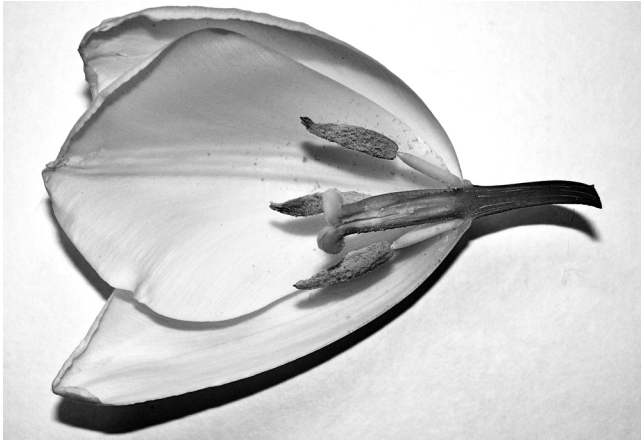

**Fig. 1.1**

**(a)** Fig. 1.1 shows a flower seen in longitudinal section.

**(i)** Make a large, clear pencil drawing of this flower, in the space below.

[2]

**(ii)** On your drawing, label a stamen and the carpel. Next to each of these labels, state (in brackets) whether the part is male or female. [2]

© UCLES 2013

www.PapaCambridge.com

For Examiner's

**(b)** A student took a petal of a different flower and tested it for the presence of re sugar, using Benedict's test.

Fig. 1.2 shows the appearance of the petal before and after carrying out the Benedict's test.

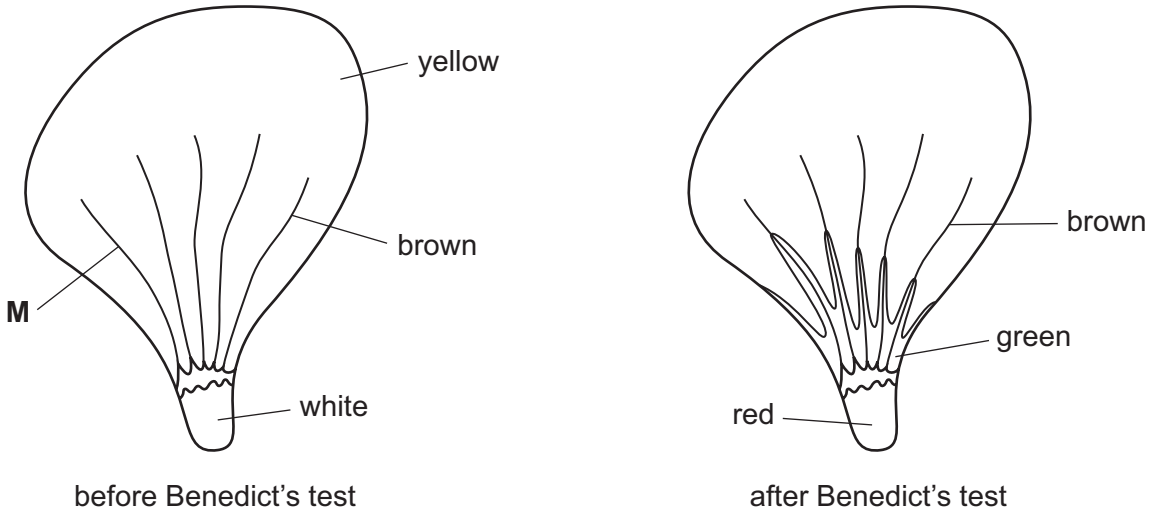


**Fig. 1.2**

**(i)** Describe how you would carry out the Benedict's test.

.....

..... [1]

**(ii)** State the function of the petals of this flower.

.....

..... [1]

**(iii)** Suggest how the following features help the function of the flower,

the colour of the petal, before carrying out the Benedict's test,

.....

.....

the lines and markings, labelled **M**.

.....

..... [2]

© UCLES 2013

www.PapaCambridge.com

For Examiner's

**(iv)** State your conclusion from the results of the Benedict's test. Explain the significance of this in relation to your answers to **(ii)** and **(iii)**.

conclusion .....

.....

significance .....

..... [2]

© UCLES 2013

www.PapaCambridge.com

For Examiner's Use

**2**

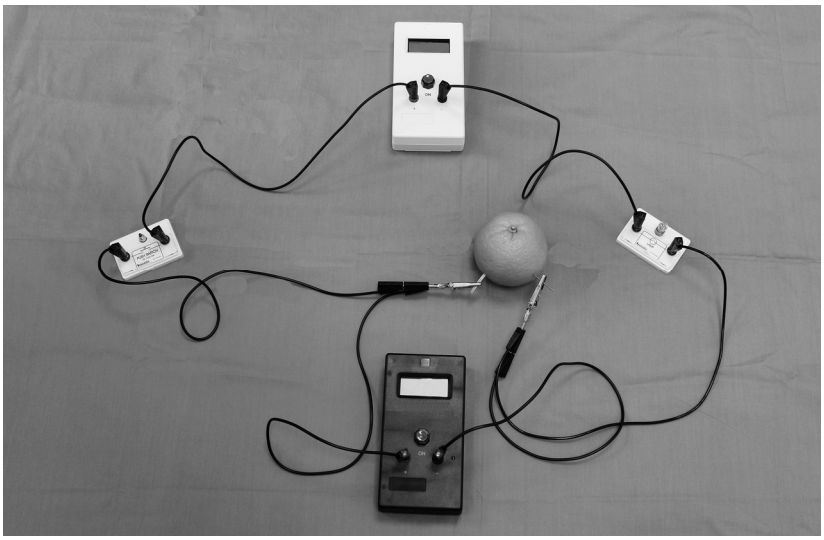

**Fig. 2.1**

**(a)** A student is making a fruit battery. She makes two small cuts in an orange and p a small piece of copper into one of the cuts, and a length of magnesium ribbon into other as in Fig. 2.1.

**(i)** Using a ruler, draw a circuit diagram to show the apparatus used in Fig. 2.1. Use the correct symbols to draw your diagram and label the meters.

[3]

**(ii)** She notices that when the switch is closed a current flows through the circuit. Give **two** observations that would prove a current is flowing.

.....

..... [1]

© UCLES 2013

www.PapaCambridge.com

For Examiner's

**(iii)**

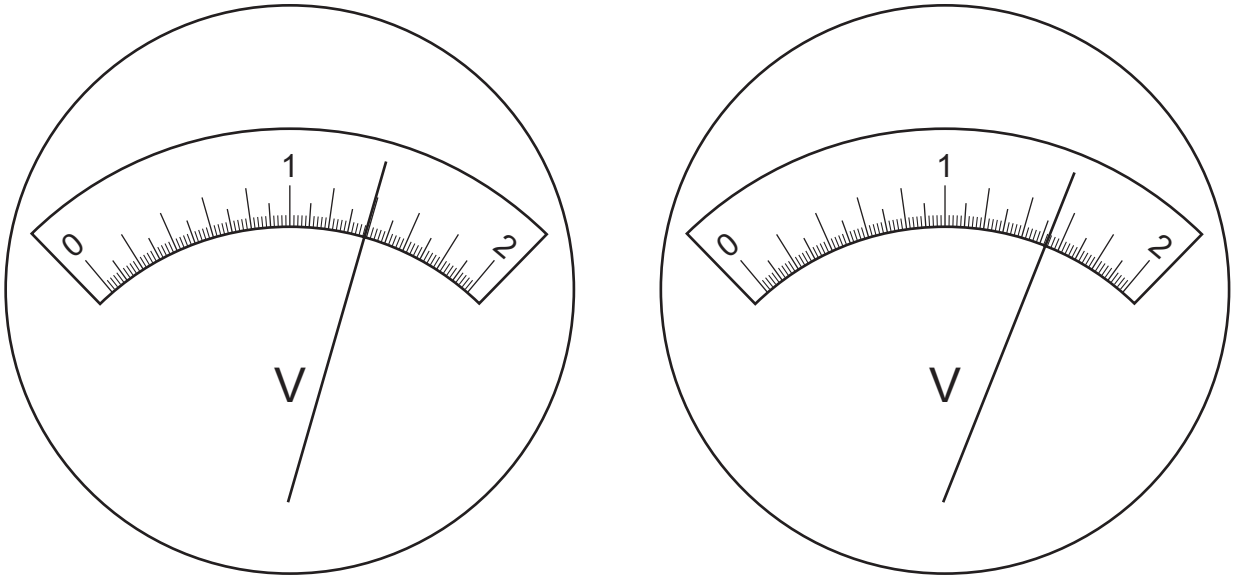

When the electrodes are magnesium and copper the reading on the voltmeter is 1.80 V.

She removes the copper electrode and replaces it with a piece of aluminium. The reading changes to 1.26 V.

She keeps the magnesium electrode and replaces the aluminium first with iron and then with lead.

Read and record the values shown on the voltmeters in Fig. 2.2 in the space provided.

electrodes: magnesium and iron

electrodes: magnesium and lead

**Fig. 2.2**

..... V ..... V [2]

© UCLES 2013

www.PapaCambridge.com

For Examiner's Use

**(b)** Use the information given in **(a)(iii)** and your answer to **(a)(iii)** to construct a [illegible] showing the voltages produced with the four sets of electrodes.

[2]

**(c)** The teacher tells the student that the order of reactivity of all the metals used in the experiment can be deduced using the information from the table.

Explain how this is possible, and list the metals in order of reactivity.

explanation .....

.....

order of reactivity

..... ..... ..... ..... .....

most reactive least reactive

[2]

© UCLES 2013

www.PapaCambridge.com

For Examiner's

**3** A student is investigating how the concentration of a reactant affects the rate of a rea

In this reaction potassium iodate reacts with a reducing agent to produce iodine. Th reaction can be followed using starch solution as an indicator; it turns blue-black when iodine is present.

**(a)**

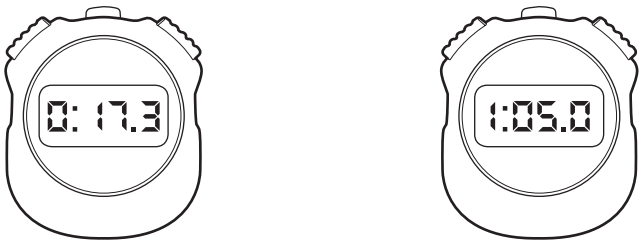

- She places 10 $cm^3$ potassium iodate solution into a conical flask.
- She adds 5 $cm^3$ starch solution to the conical flask.
- She starts the timer as she adds 5 $cm^3$ of the reducing agent to the conical flask.
- She stops the timer when the mixture goes blue-black.
- She records the time taken, to the nearest second, for the mixture to go blue-black in Table 3.1.
- She repeats the experiment four more times varying the volumes of potassium iodate solution and water as shown in Table 3.1.

**Table 3.1**

| volume potassium iodate solution / $cm^3$ | volume water / $cm^3$ | time / s | $\frac{1}{\text{time}}$ |
|---|---|---|---|
| 10 | 0 | 10 | 0.100 |
| 8 | 2 | 13 | 0.077 |
| 6 | 4 | | |
| 4 | 6 | 30 | 0.033 |
| 2 | 8 | | |

Read the stop clocks in Fig. 3.1 and record the times to the nearest second in Table 3.1.

6 $cm^3$ potassium iodate solution

2 $cm^3$ potassium iodate solution

**Fig. 3.1**

[2]

**(b) (i)** Calculate $\frac{1}{\text{time}}$ (rate) for the missing values and enter the results in the last column of Table 3.1.

[1]

© UCLES 2013

www.PapaCambridge.com

For Examiner's Use

**(ii)**

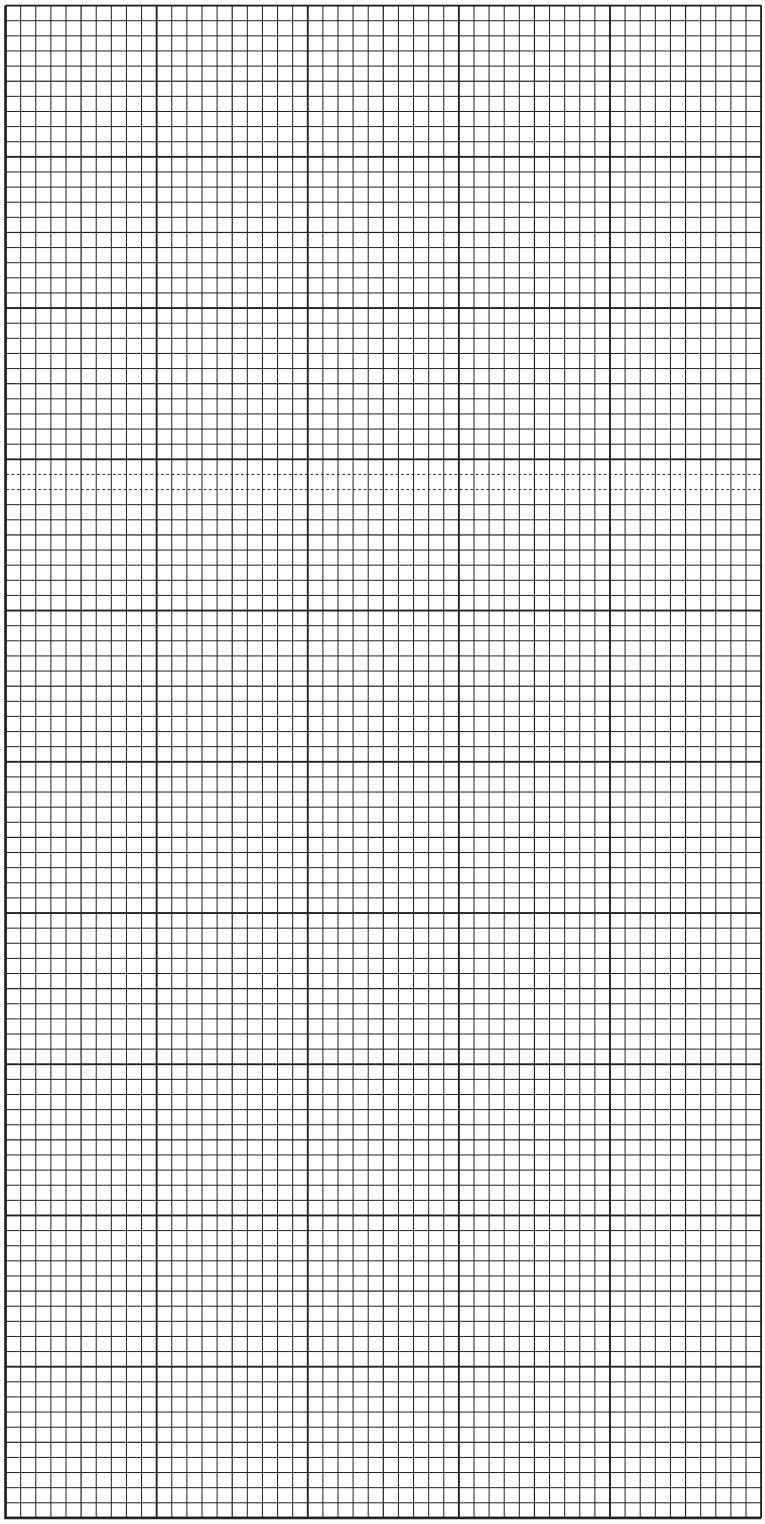

Plot a graph of $\frac{1}{\text{time}}$ (vertical axis) against the volume of potassium iodate(V) solution / $cm^3$ drawing the best straight line through the origin.

[4]

www.PapaCambridge.com

For Examiner's

**(c)** **(i)** State what your graph tells you about how the rate of the reaction depends on the volume of potassium iodate solution present.

.....

..... [1]

**(ii)** When the potassium iodate is reduced iodine is formed. What observation made by the student confirms this?

.....

..... [1]

**(iii)** Why are different volumes of water used in each experiment?

.....

..... [1]

© UCLES 2013

www.PapaCambridge.com

**Please turn over for Question 4.**

© UCLES 2013

www.PapaCambridge.com

For Examiner's

**4** The enzyme pectinase is used in the production of fruit juices. It speeds the breakd the walls of plant cells. This helps to release juice from the cells.

A student did an experiment in which she investigated the action of pectinase on apples. She wanted to find the optimum pH for the enzyme. This value would produce the greatest volume of fruit juice.

- The student made up solutions of enzyme at different pH values.
- She prepared small cubes of apple, all the same size, and placed equal masses of cubes into five dishes.
- She added 1 $cm^3$ pectinase solution to the dishes of apple so that each dish contained pectinase at a different pH.
- She thoroughly mixed the enzyme and apple in each dish.
- After 10 minutes the contents of each dish were filtered.

The filtrate was the juice from the apples. It dripped into the measuring cylinder. The volume of juice produced was a measure of how reactive the enzyme was.

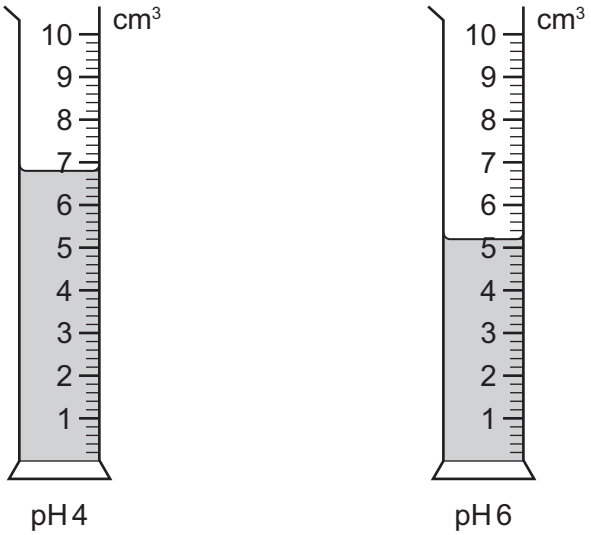


**Fig. 4.1**

**(a) (i)** Read the scales of the measuring cylinders in Fig. 4.1 and enter the missing volumes of juice for pH values 4 and 6 in Table 4.1. [2]

**Table 4.1**

| pH of enzyme solution | volume of juice produced / $cm^3$ |
|---|---|
| 3 | 4.6 |
| 4 | |
| 5 | 9.6 |
| 6 | |
| 7 | 2.2 |

© UCLES 2013

www.PapaCambridge.com

For Examiner's

**(ii)**

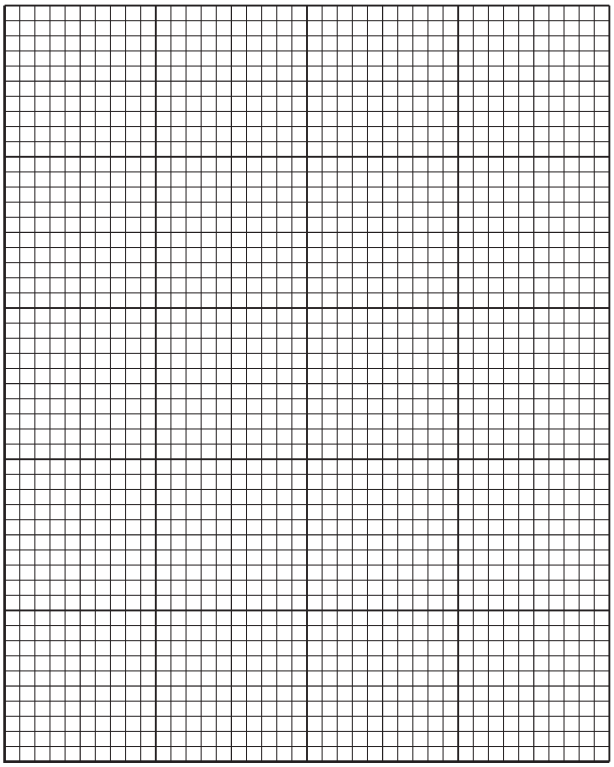

Plot a graph of volume of juice produced / $cm^3$ against pH of enzyme solu
the grid provided. Draw the best curve.

[3]

**(iii)** Suggest the optimum pH for the enzyme.

optimum pH = ..... [1]

**(iv)** Explain why you cannot be sure of the exact optimum pH value.

.....

..... [1]

**(b)** Describe a control experiment the student could do to prove that the enzyme was responsible for the production of fruit juice.

.....

..... [1]

© UCLES 2013

www.PapaCambridge.com

For Examiner's Use

**(c)** Use your knowledge of the activity of enzymes to suggest **one** different met increasing the activity of the enzyme.

Explain why it would work.

.....

.....

..... [2]

© UCLES 2013

www.PapaCambridge.com

**Please turn over for Question 5.**

© UCLES 2013

www.PapaCambridge.com

For Examiner's Use

**5** You are going to draw labelled diagrams to show the arrangement of apparatus for the following experiments.

Large diagrams should be drawn carefully and labelled clearly.

**(a)** A student separates insoluble copper oxide from a mixture of copper oxide with water.

[2]

**(b)** A student separates the colours in the ink from a felt-tip (marker) pen.

[2]

© UCLES 2013

www.PapaCambridge.com

For Examiner's

**(c)** A student measures the volume of ammonia gas evolved when a mixture of two are gently warmed.

[2]

**(d)** A student separates pure water from a salt solution.

[2]

**(e)** Describe in detail how you would separate a mixture of two liquids with different boiling points.

.....

.....

..... [2]

www.PapaCambridge.com

For Examiner's

**6**

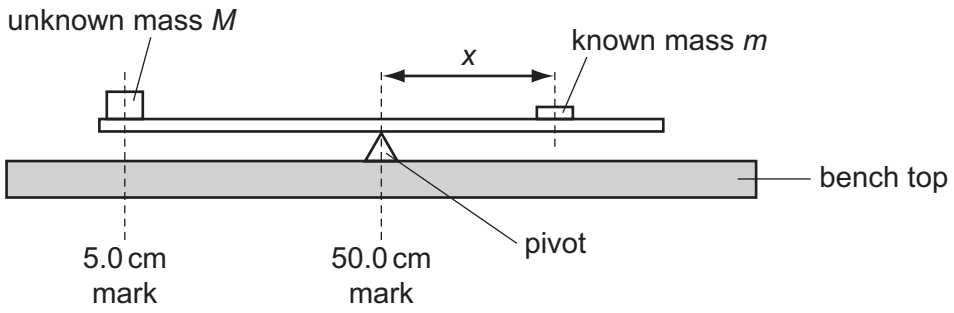

**Fig. 6.1**

**(a)** A student is finding the value of an unknown mass, *M*, of a fixed load by balancing against a range of known masses on a metre rule.

The apparatus is set up as shown in Fig 6.1.

The unknown load of mass *M*, is fixed at the 5.0 cm position. The student places a 60 g mass, *m*, on the ruler. He adjusts the position of mass *m*, until the ruler is balanced. He records the distance, *x* cm, from the 50.0 cm balance point in Table 6.1.

**Table 6.1**

| mass *m* / g | distance *x* / cm | $\frac{1}{x}$ |
|---|---|---|
| 60 | 37.4 | |
| 70 | 31.9 | |
| 80 | | |
| 90 | | |
| 100 | 22.7 | |

**(i)**

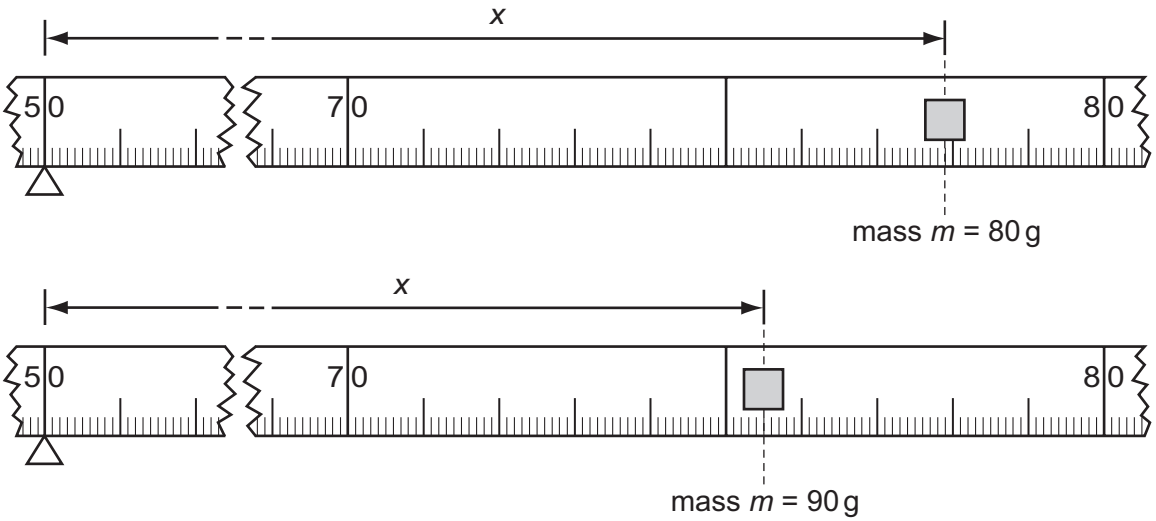

**Fig. 6.2**

Use Fig 6.2 to find the distance, *x*, for masses equal to 80 g and 90 g and complete column 2 of Table 6.1. Measure to the centre of the mass. [2]

© UCLES 2013

www.PapaCambridge.com

For Examiner's

**(ii)** Calculate $\frac{1}{x}$ for each value of $x$ and record your answers to 3 decimal plac
Table 6.1. [2]

**(b)**

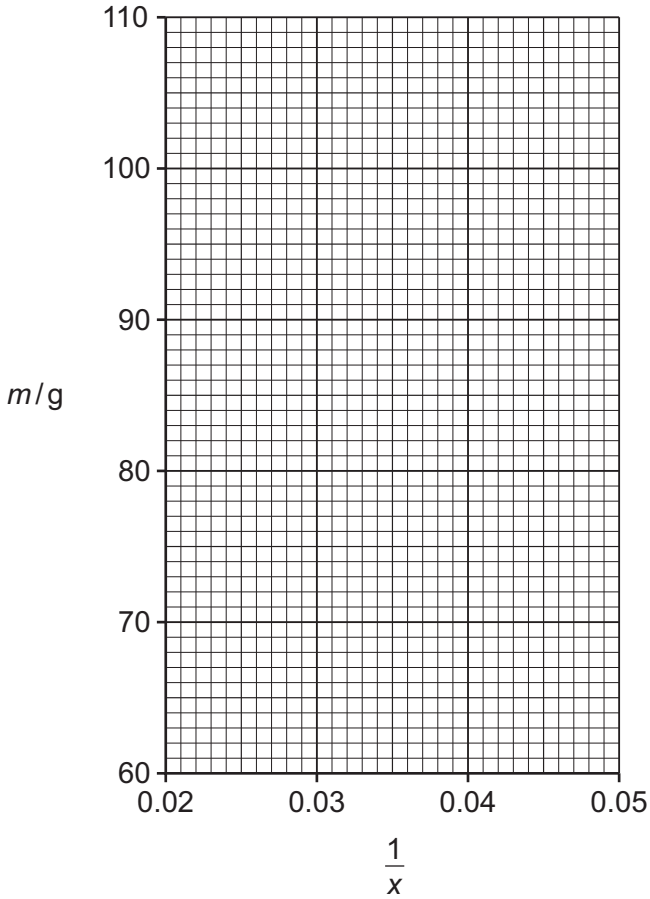

**(i)** On the grid provided, plot a graph of mass, $m$, (vertical axis) against $\frac{1}{x}$.
Draw the best straight line.

[2]

**(ii)** Calculate the gradient of the line. Show clearly, on the graph, how you did this.

gradient of the line ..... [2]

**(c)** Calculate the value of the unknown load of mass $M$, using the equation

$$M = \frac{\text{gradient}}{45}$$

$M$ = ..... g [1]

www.PapaCambridge.com

For Examiner's Use

**(d)** This method of finding unknown masses is unsuitable for very small or very large masses.

Suggest a reason for either of these.

..... [1]

Permission to reproduce items where third-party owned material protected by copyright is included has been sought and cleared where possible. Every reasonable effort has been made by the publisher (UCLES) to trace copyright holders, but if any items requiring clearance have unwittingly been included, the publisher will be pleased to make amends at the earliest possible opportunity.

University of Cambridge International Examinations is part of the Cambridge Assessment Group. Cambridge Assessment is the brand name of University of Cambridge Local Examinations Syndicate (UCLES), which is itself a department of the University of Cambridge.

© UCLES 2013